




Trouve les deux multiplications:




Two empty dashed rectangular boxes for writing the multiplication equation.




Two empty dashed rectangular boxes for writing the multiplication equation.




Two empty dashed rectangular boxes for writing the multiplication equation.



Two empty dashed rectangular boxes for writing the multiplication equation.



Two empty dashed rectangular boxes for writing the multiplication equation.



Two empty dashed rectangular boxes for writing the multiplication equation.