Nom_____

Calcule les opérations.

25 + 10 = ☐

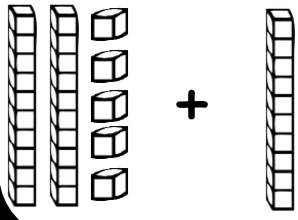

22 + 1 = ☐

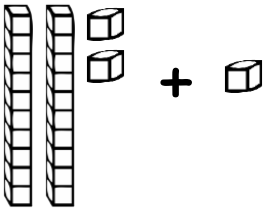

47 + 10 = ☐

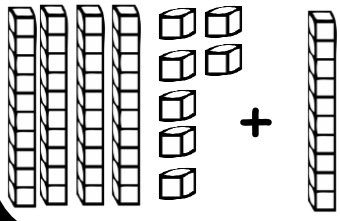

33 + 10 = ☐

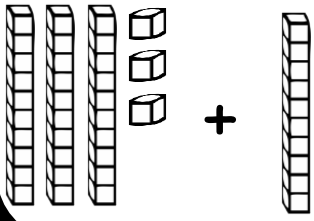

54 + 1 = ☐

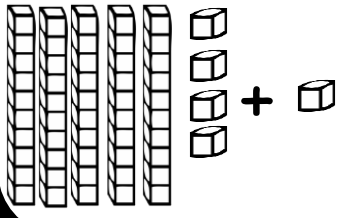

17 + 1 = ☐

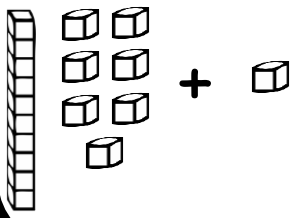

69 + 10 = ☐

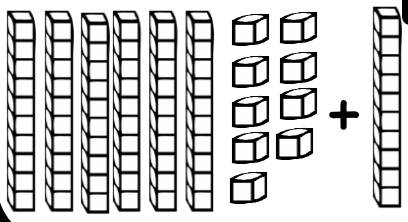

76 + 1 = ☐

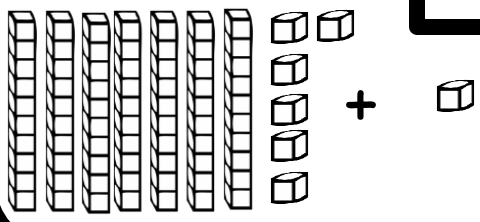

Nom_____

Calcule les opérations.

36 + 10 = ☐

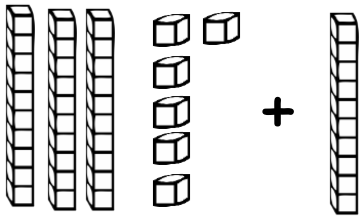

13 + 1 = ☐

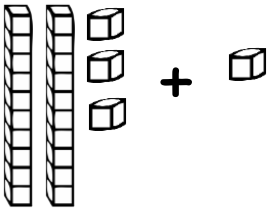

52 + 10 = ☐

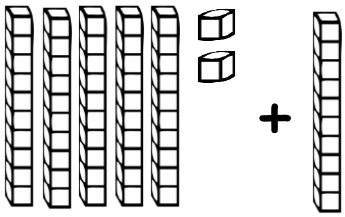

81 + 1 = ☐

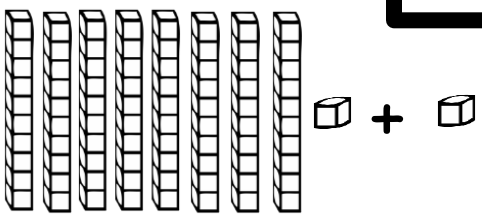

49 + 1 = ☐

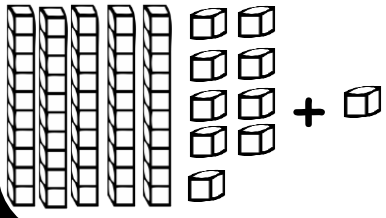

80 + 10 = ☐

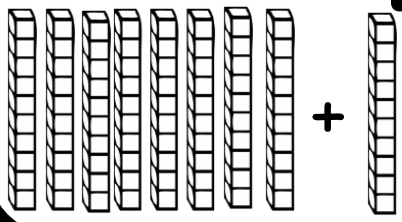

65 + 10 = ☐

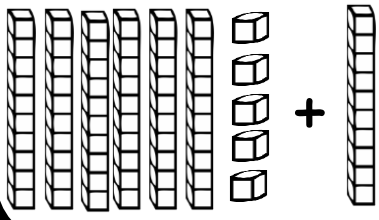

78 + 1 = ☐

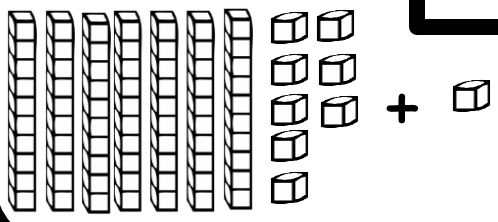