Prénom : …… Date : ……

Evaluation de Géométrie: droites parallèles

Compétences évaluées	Acquis	En voie d'acquisition	Non acquis
Reconnaître des droites parallèles			
Tracer des droites parallèles			

1. Vérifie dans chaque cas si les droites et segments sont parallèles ou non.

(AB) et [CD] .....

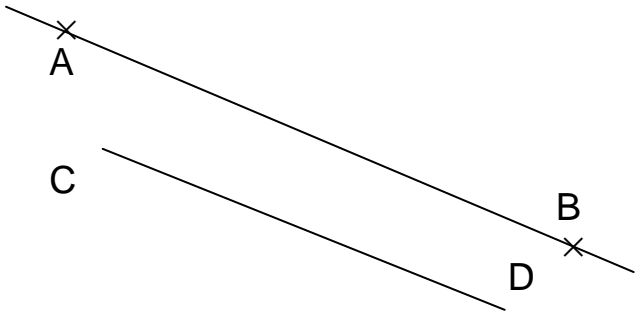

(EF) et (GH) .....

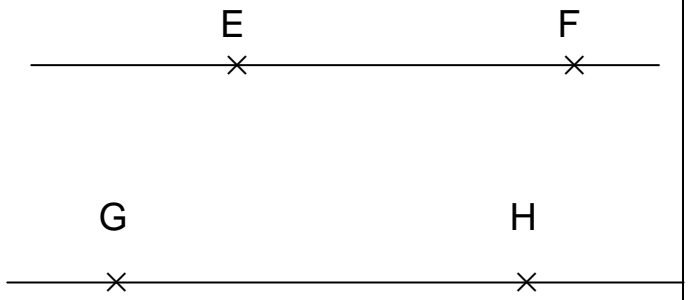

[MN] et [OP] .....

[MP] et [NO] .....

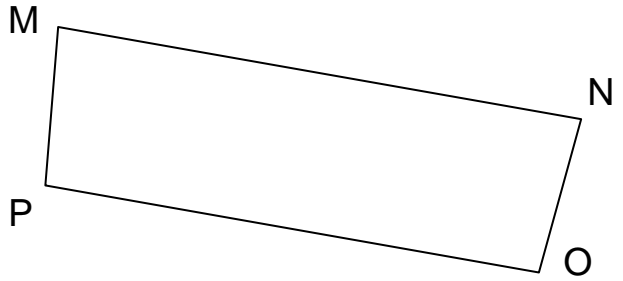

[IJ] et [KL] .....

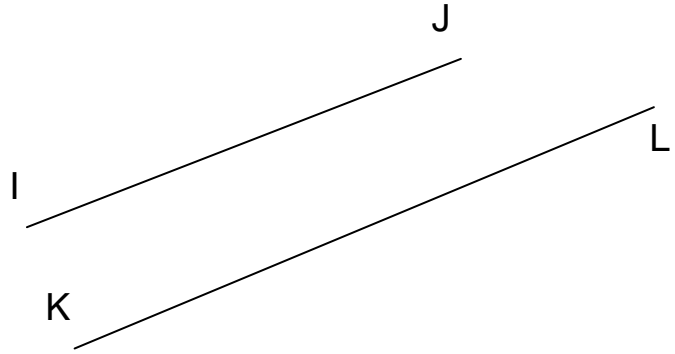

2.

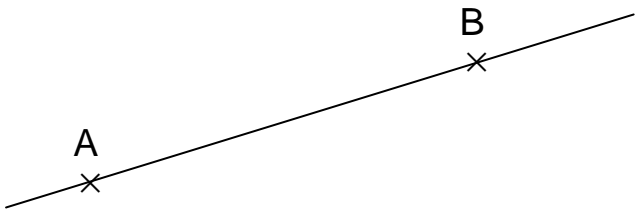

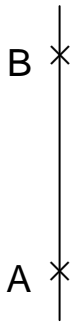

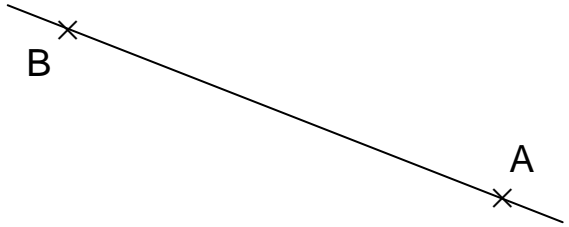

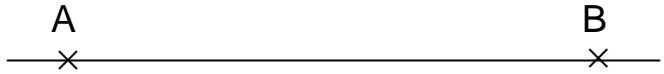

Dans chaque cas, trace une droite parallèle à (AB).