fiche N1 a

Quel est ce nombre ?

A

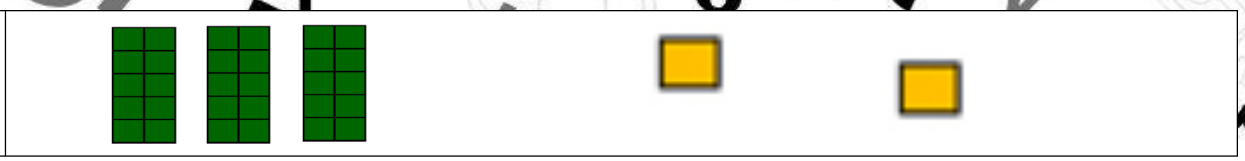

B

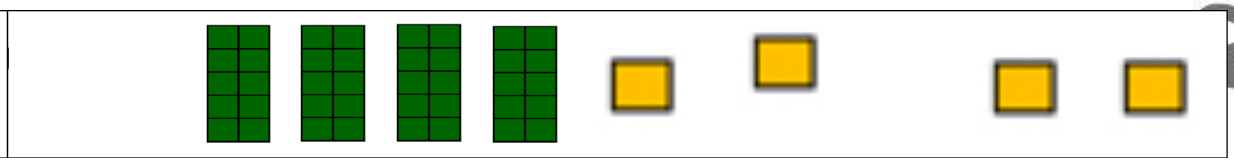

C

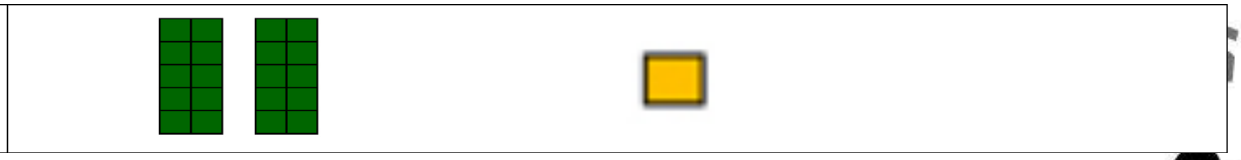

D

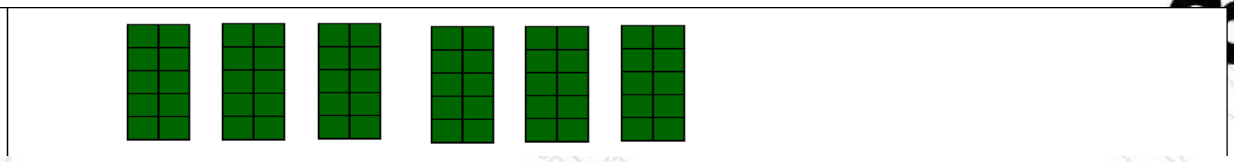

E

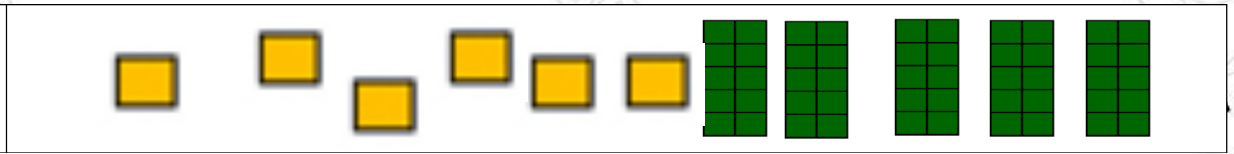

F

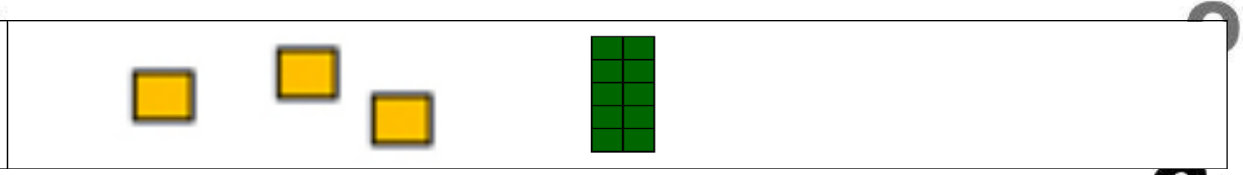

G

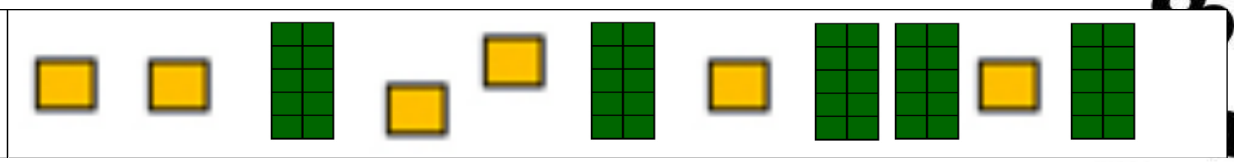

H

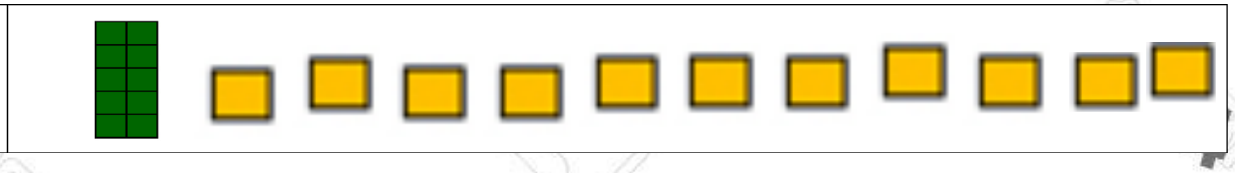

I

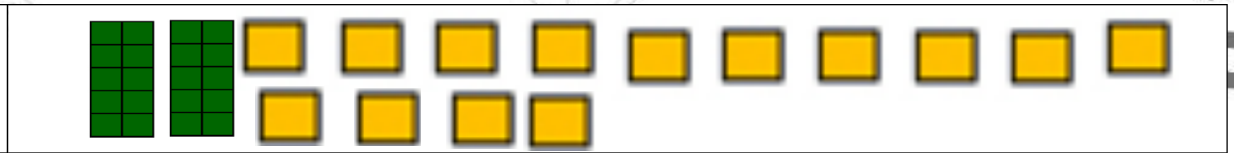

J

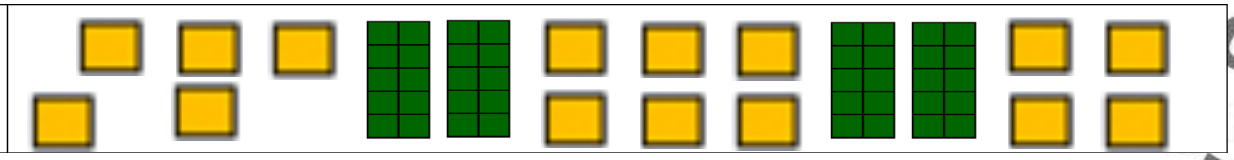

K

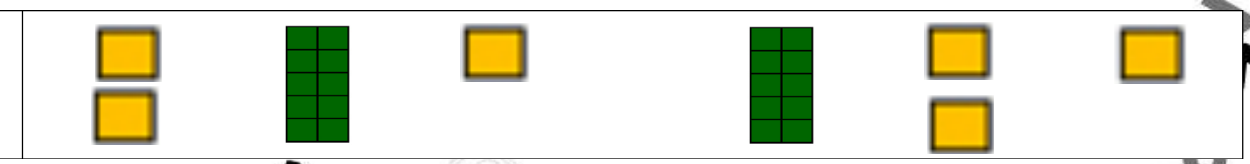

L

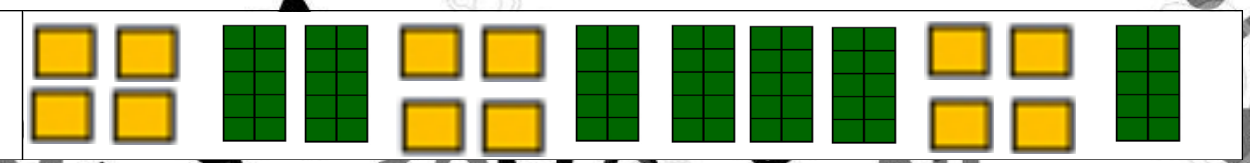

fiche N1 a

Quel est ce nombre ?

A

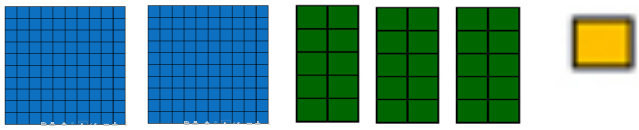

B

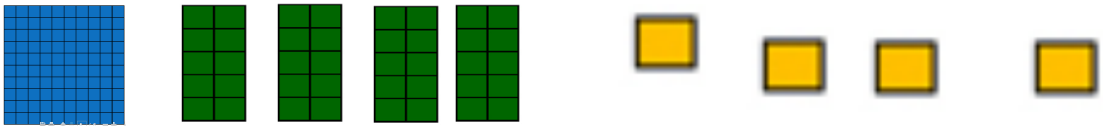

C

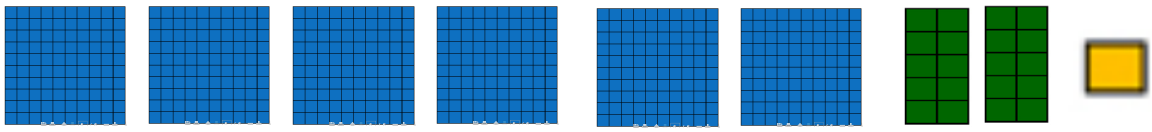

D

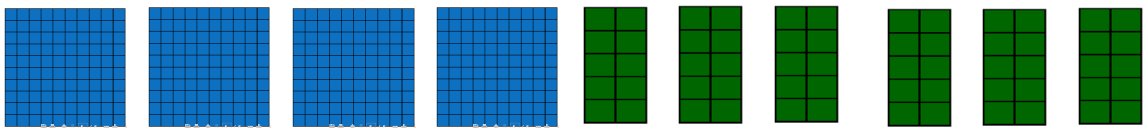

E

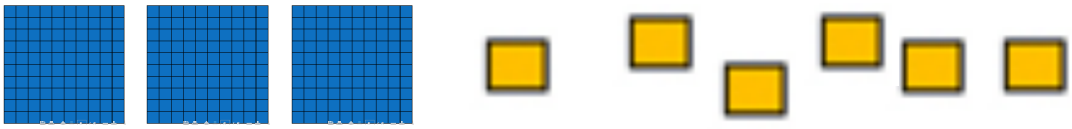

F

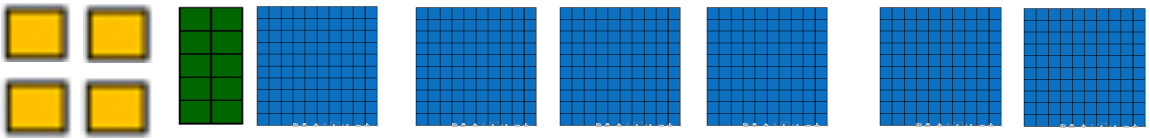

G

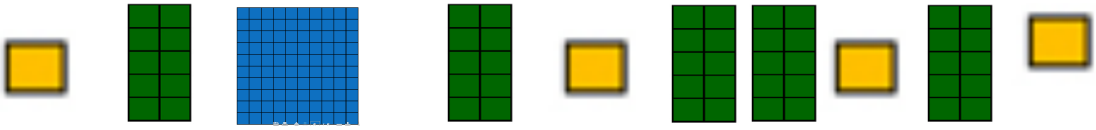

H

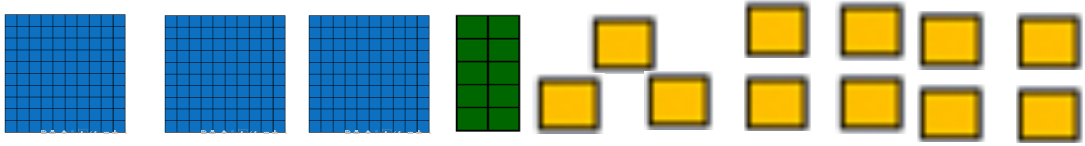

I

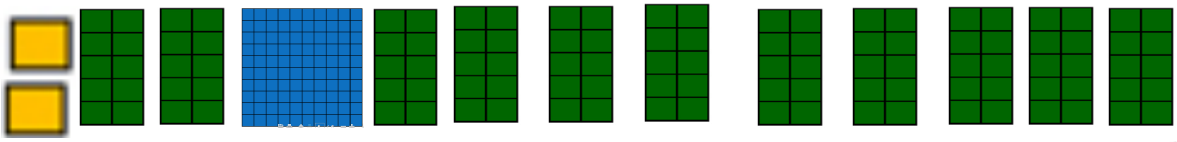

J

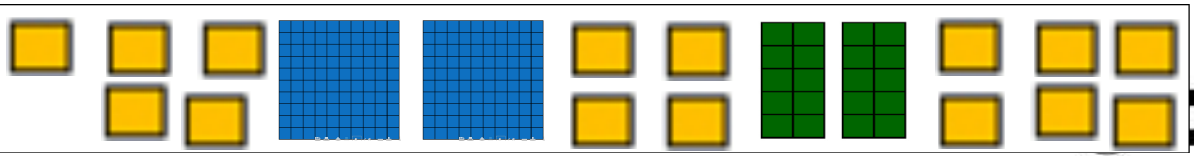

K

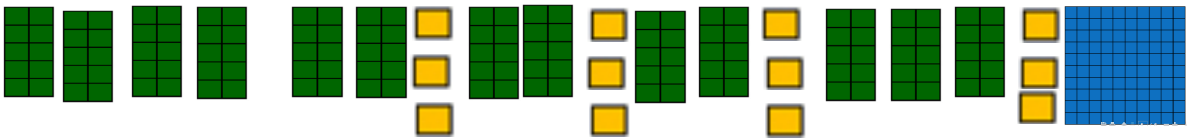

L

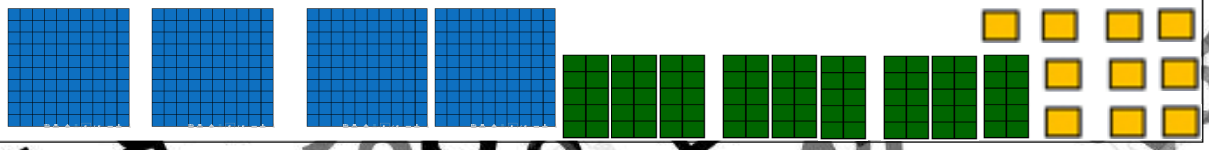

fiche N1 a

Quel est ce nombre ?

A

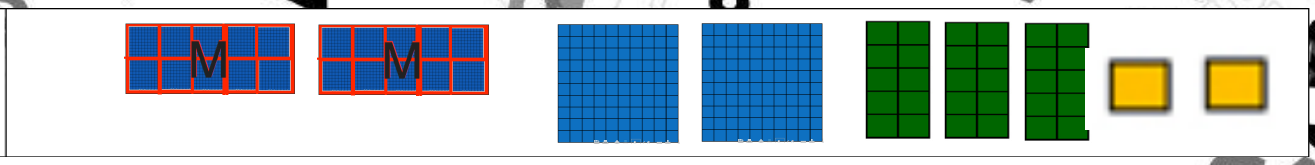

B

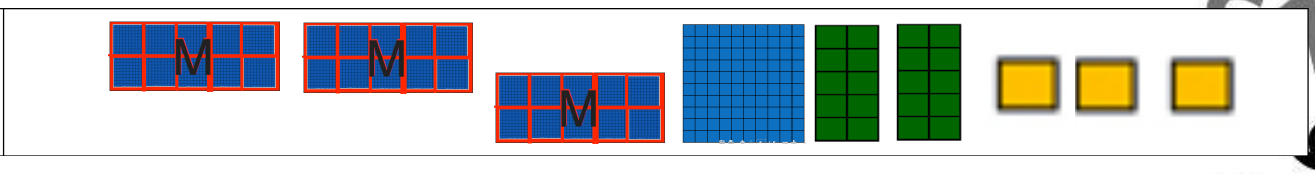

C

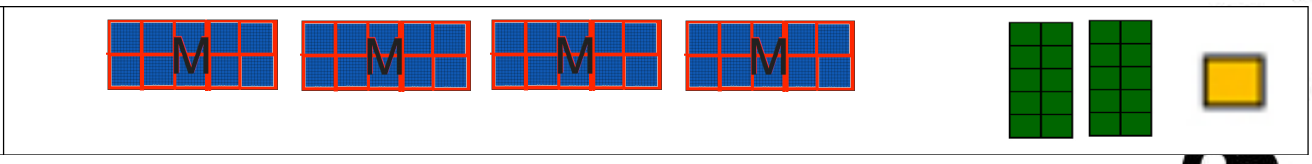

D

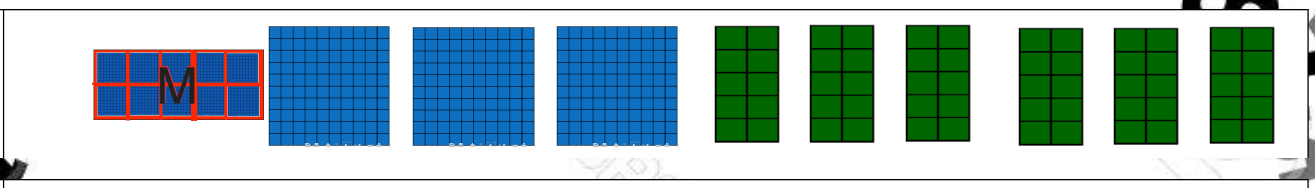

E

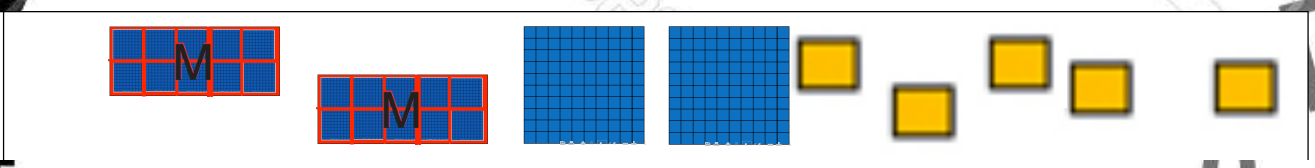

F

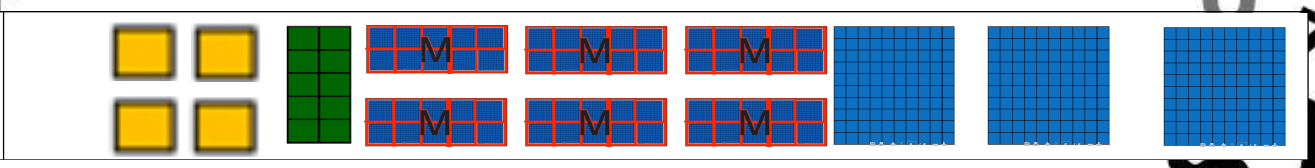

G

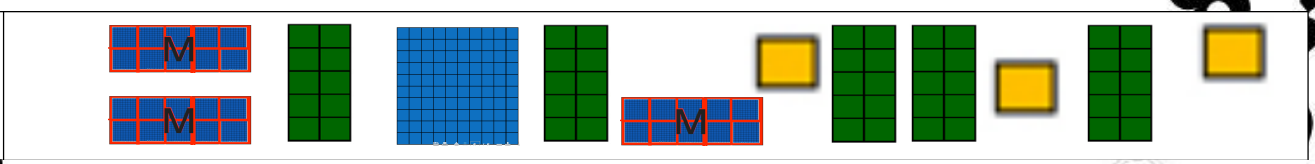

H

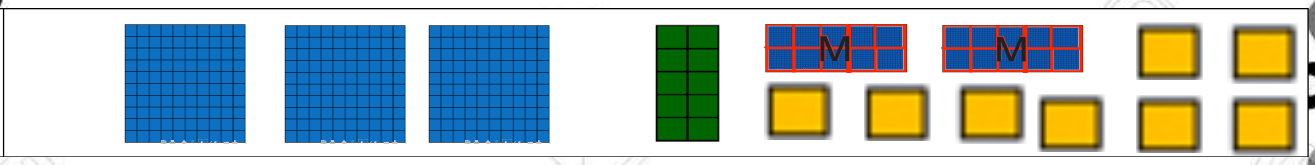

I

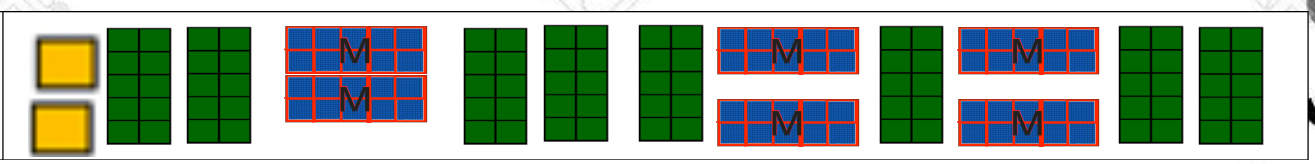

J

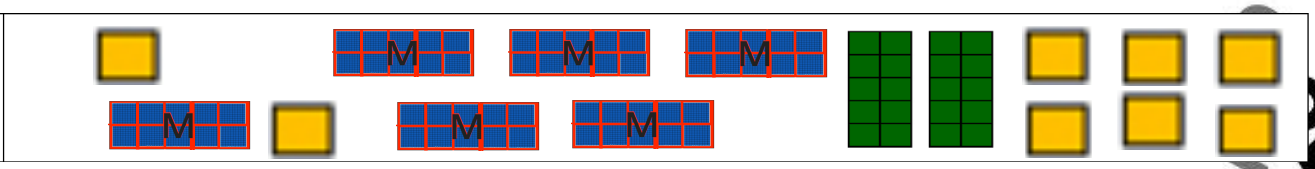

K

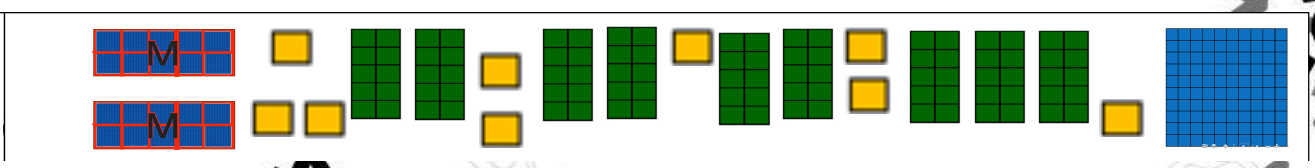

L

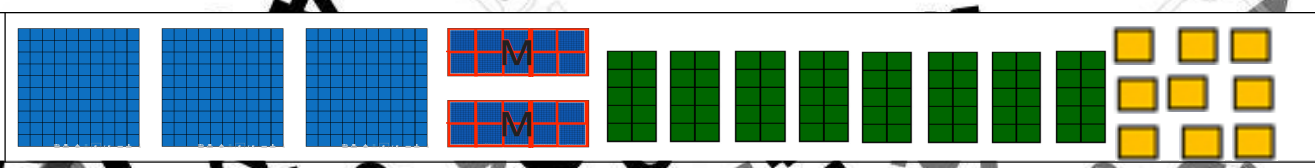

Fiche N1 a
Prénom :…….

A	B	C	D	E	F	G	H	I	J	K	L

Fiche N1 a
Prénom :…….

A	B	C	D	E	F	G	H	I	J	K	L

Fiche N1 a
Prénom :…….

A	B	C	D	E	F	G	H	I	J	K	L

Fiche N1 a
Prénom :…….

A	B	C	D	E	F	G	H	I	J	K	L

Fiche N1 a
Prénom :…….

A	B	C	D	E	F	G	H	I	J	K	L

Fiche N1 a
Prénom :…….

A	B	C	D	E	F	G	H	I	J	K	L

Fiche N1 a
Prénom :…….

A	B	C	D	E	F	G	H	I	J	K	L

Fiche N1 a
Prénom :…….

A	B	C	D	E	F	G	H	I	J	K	L

Fiche N1 a
Prénom :…….

A	B	C	D	E	F	G	H	I	J	K	L

Fiche N1 a
Prénom :…….

A	B	C	D	E	F	G	H	I	J	K	L