Mathématiques – CE1 **La multiplication**

Ecrits les produits correspondant aux nombres de fenêtres des immeubles et trouve le résultat.

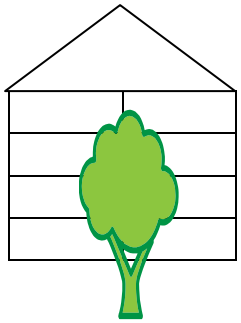

…… x …… = ……

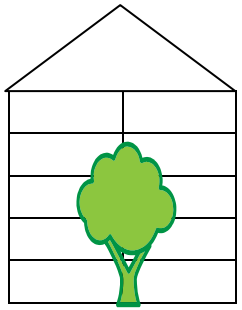

…… x …… = ……

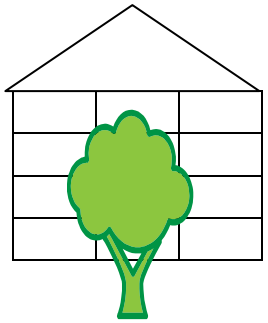

…… x …… = ……

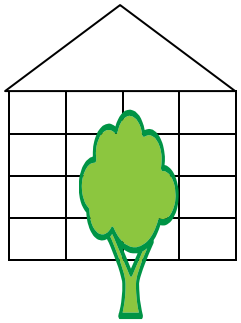

…… x …… = ……

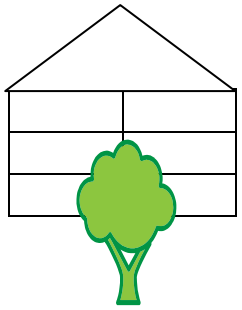

…… x …… = ……

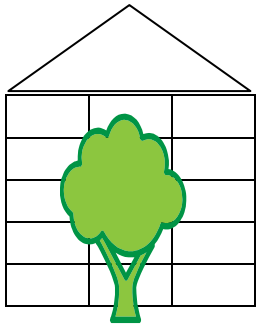

…… x …… = ……

Mathématiques – CE1 **La multiplication**

Ecrits les produits correspondant aux nombres de fenêtres des immeubles et trouve le résultat.

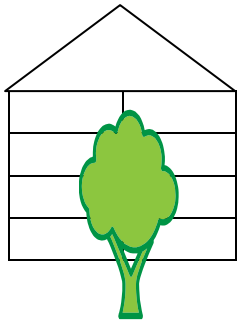

…… x …… = ……

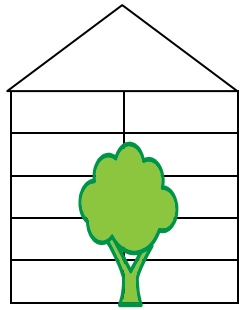

…… x …… = ……

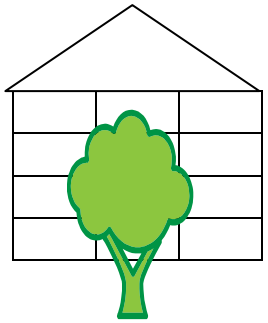

…… x …… = ……

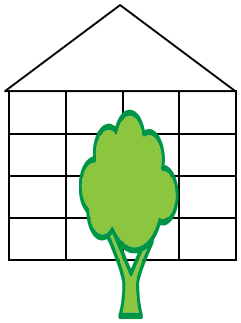

…… x …… = ……

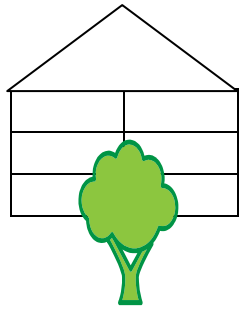

…… x …… = ……

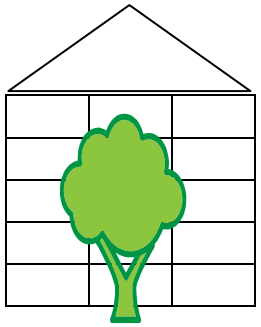

…… x …… = ……

www.latroussemagique.eklablog.com