les nombres : le nombre 100

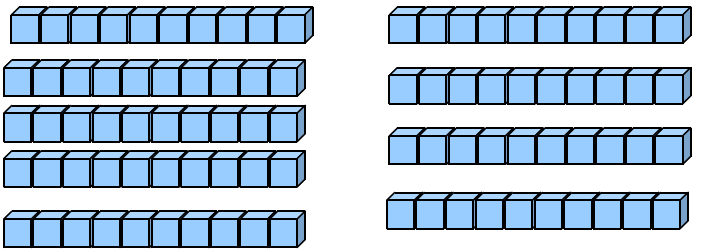

90+ …. = 100

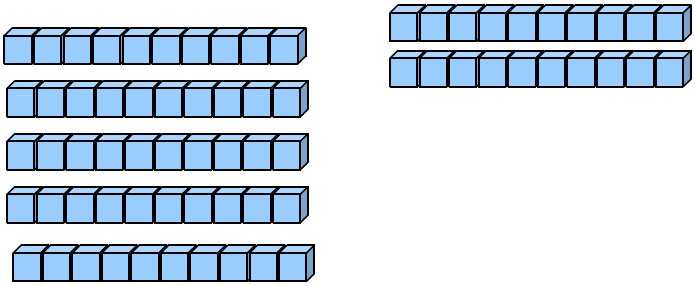

70+ …. = 100

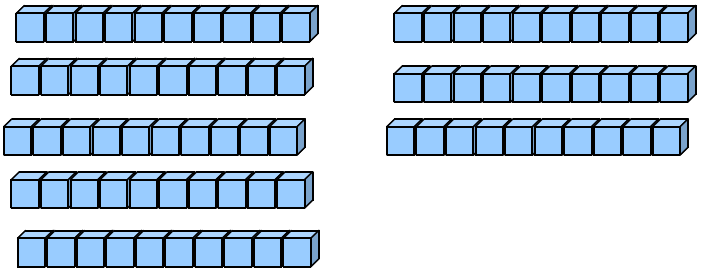

80+ …. = 100

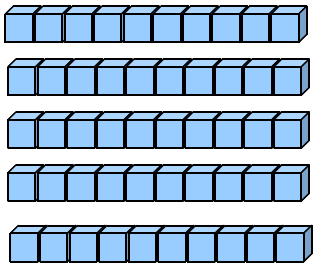

50+ …. = 100

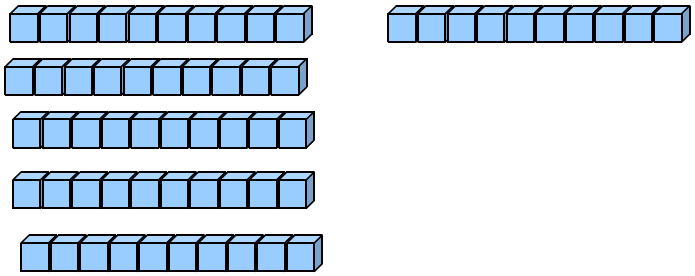

60+ …. = 100

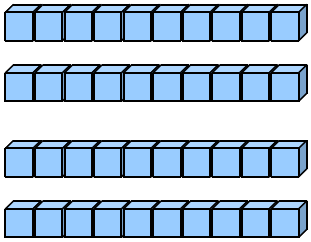

40+ …. = 100