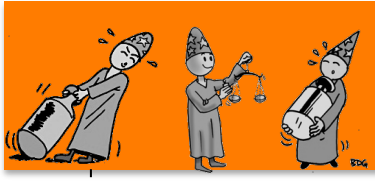

Mesures

Fiche 1

Les masses

1 Je colorie l'objet le plus lourd quand c'est possible.

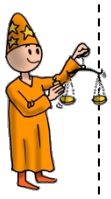

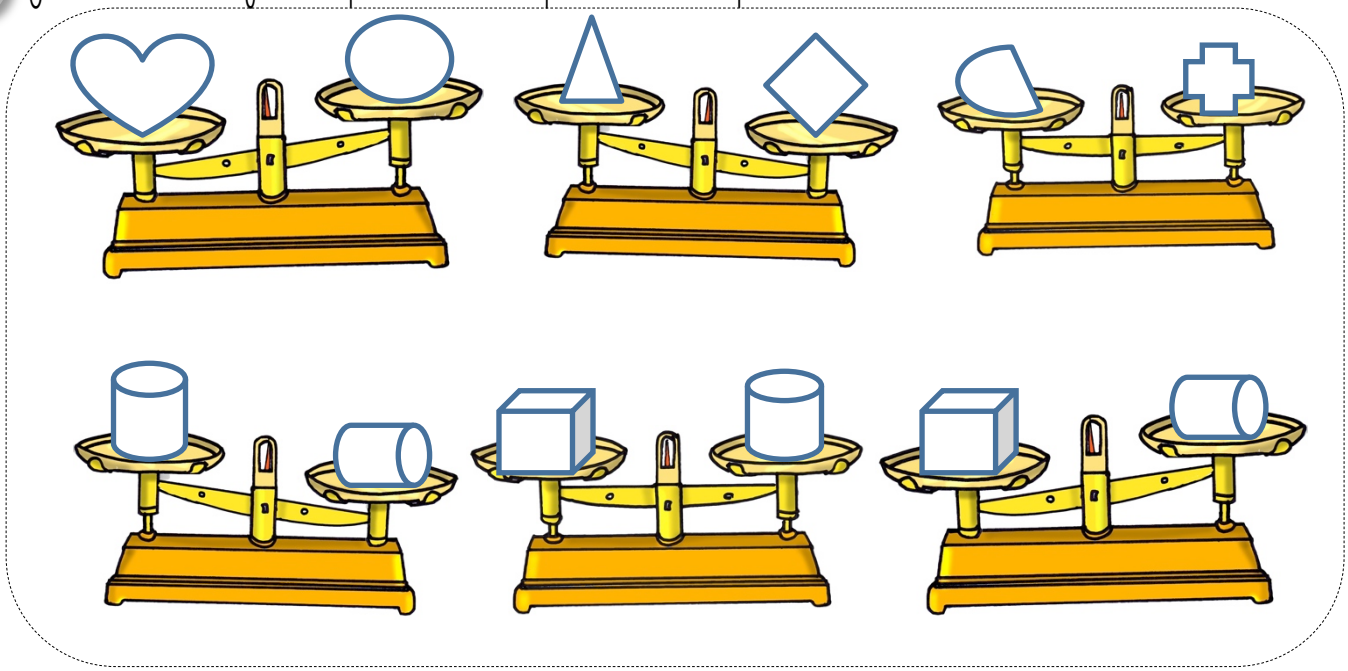

2 J'entoure la bonne réponse.

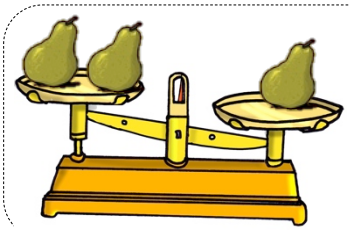

possible

impossible

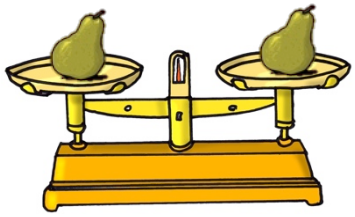

possible

impossible

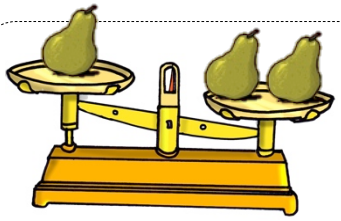

possible

impossible

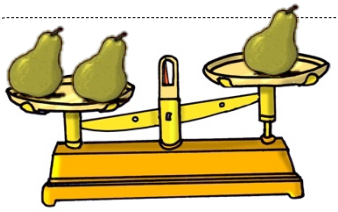

possible

impossible

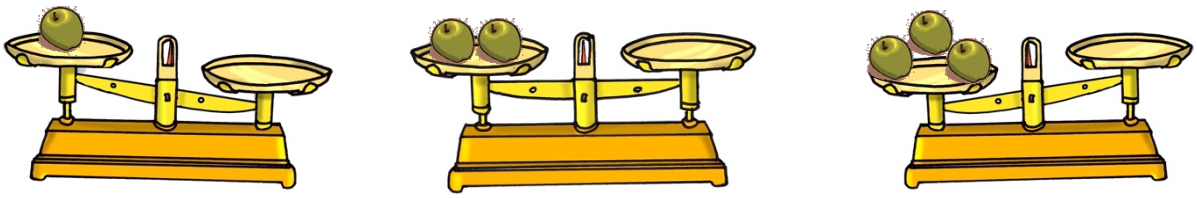

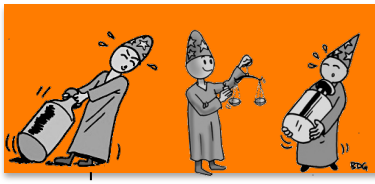

3 Je complète les plateaux vides en dessinant des pommes.

Mesures

Fiche 2

Les masses

1 Je colorie l'objet le plus léger quand c'est possible.

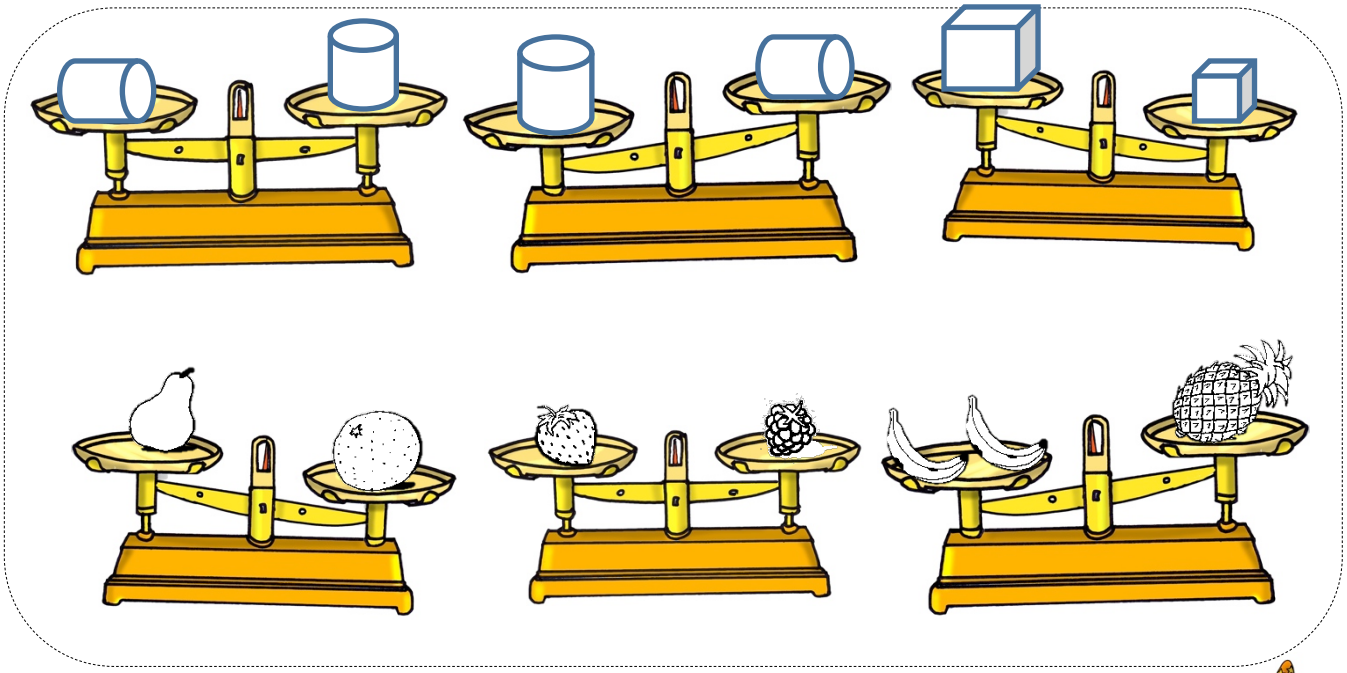

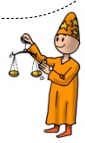

2 J'entoure la bonne réponse.

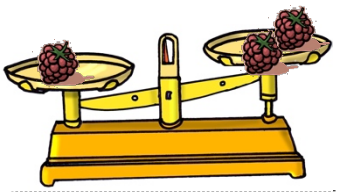

possible

impossible

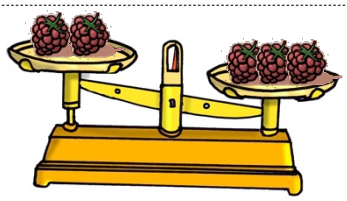

possible

impossible

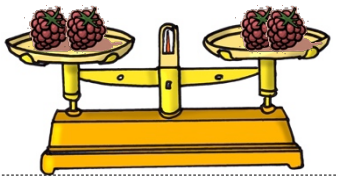

possible

impossible

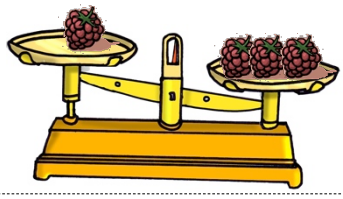

possible

impossible

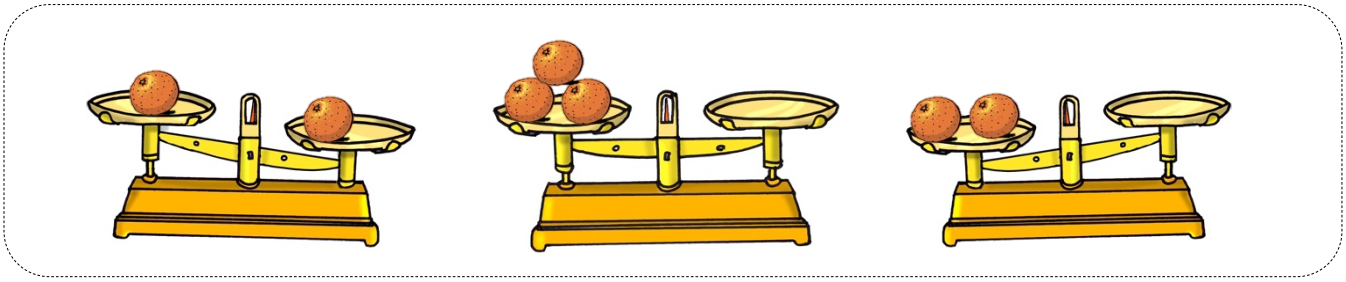

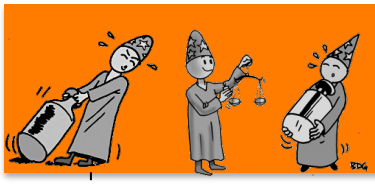

3 Je complète les plateaux en dessinant des oranges pour que la balance soit juste.

Mesures

Fiche 3

Les masses

1 Je colorie la bonne réponse.

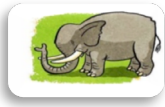 g kg	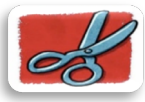 g kg	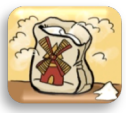 g kg
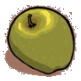 g kg	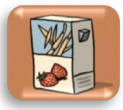 g kg	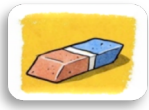 g kg

2

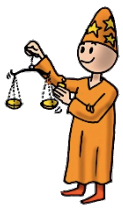

J'entoure la masse la plus vraisemblable.

Une baguette de pain	800 g	1 kg	250 g
Un bébé	8 g	3 kg	25 kg
Une pièce de 2€	3 kg	7 g	100 g
Un homme	80 kg	10 g	750 g

3

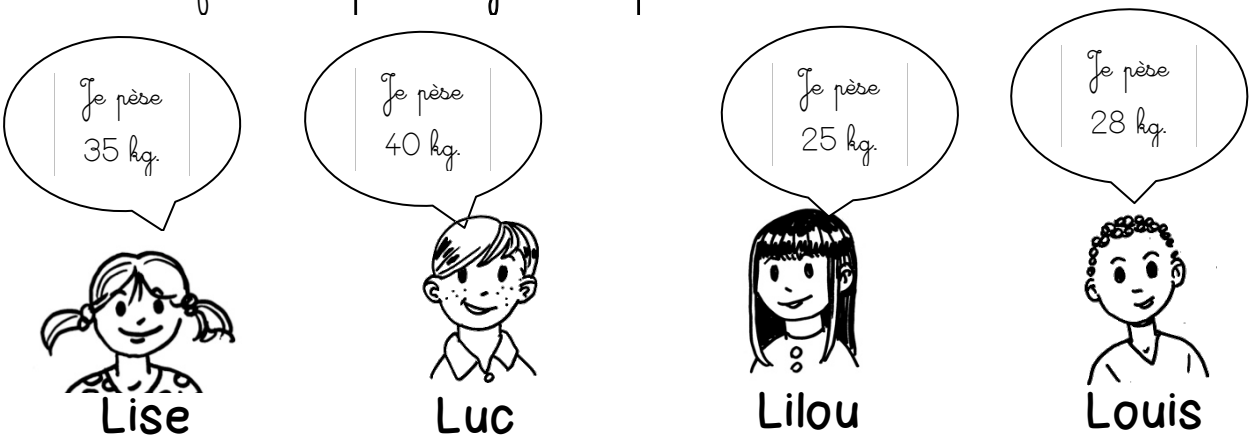

Je classe les enfants du **plus léger** au **plus lourd**.

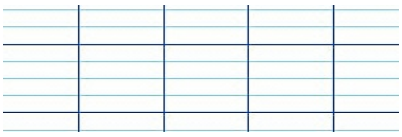

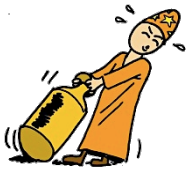

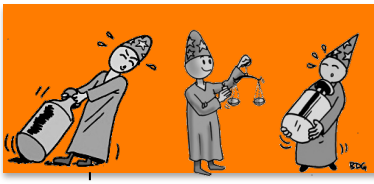

Qui pèse 10 kg de moins que Lise ?

Mesures

Fiche 4

Les masses

1 Je colorie la bonne réponse.

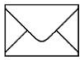 g kg	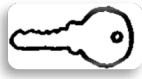 g kg	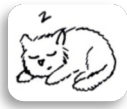 g kg
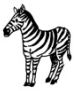 g kg	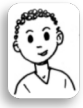 g kg	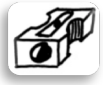 g kg

2 Je calcule la masse de chaque objet.

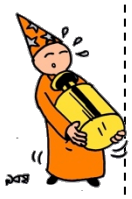

_____ g

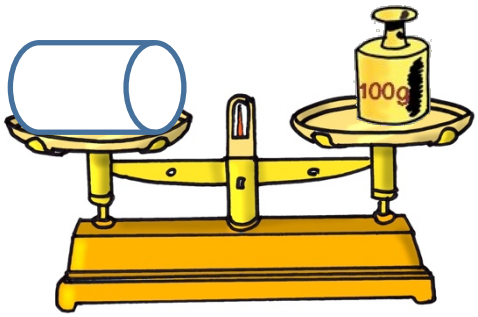

_____ g

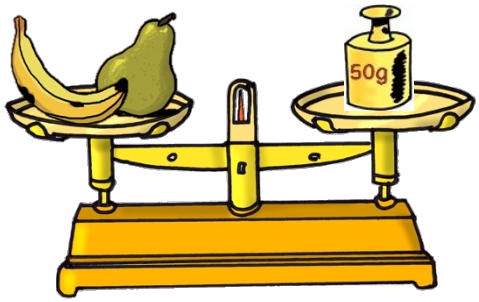

_____ g

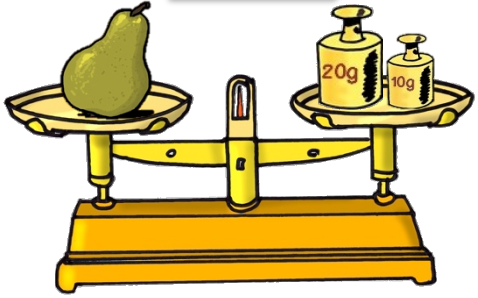

_____ g

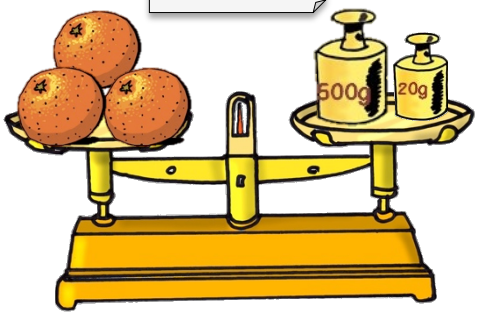

_____ g

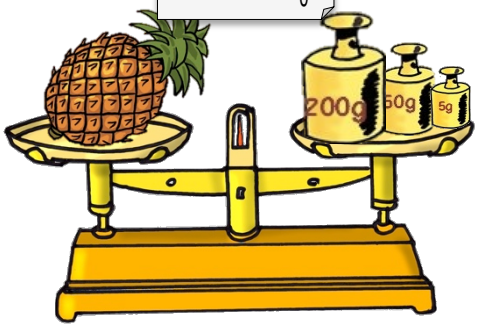

_____ g

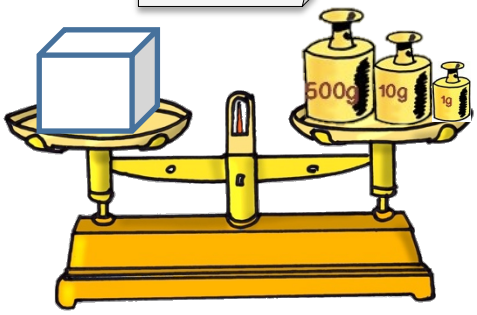

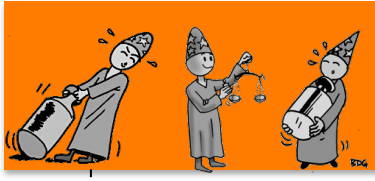

Mesures

Fiche 5

Les masses

1

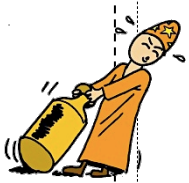

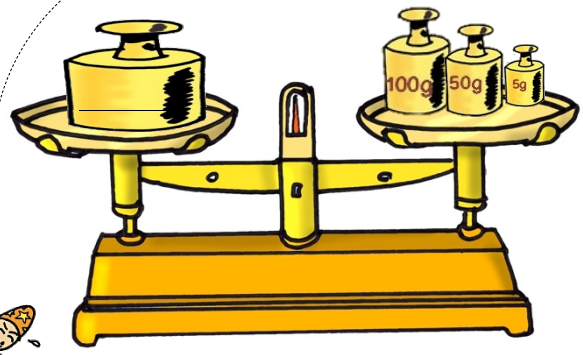

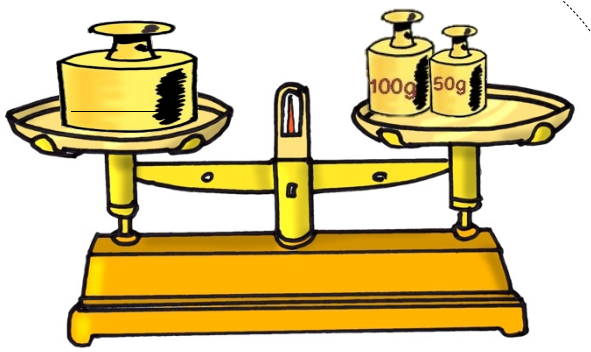

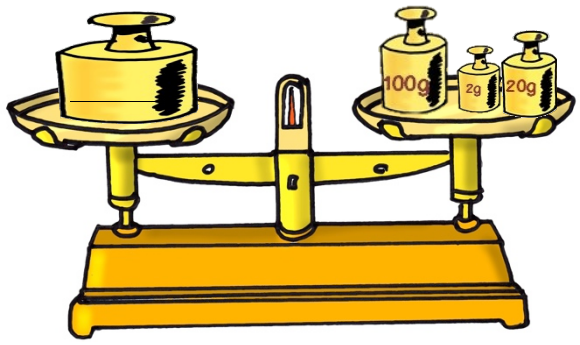

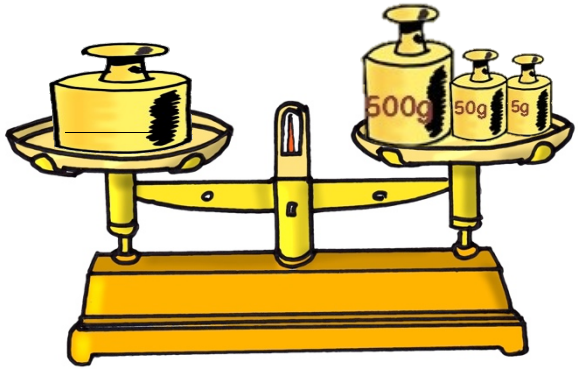

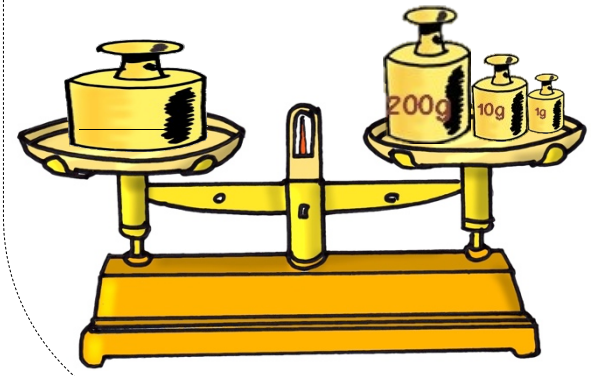

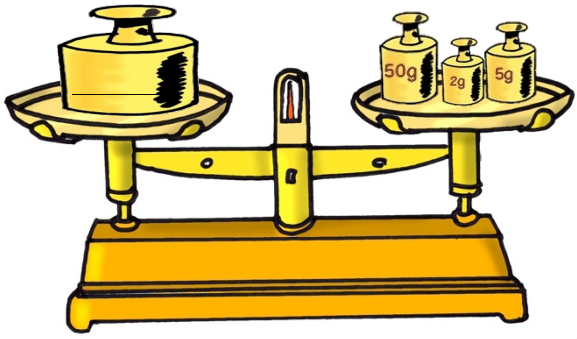

Je calcule la masse du plateau et je la note dans l'autre plateau.

2

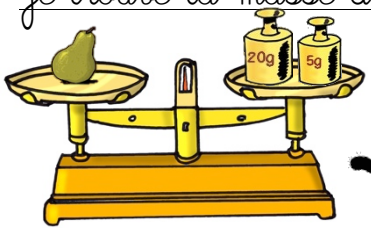

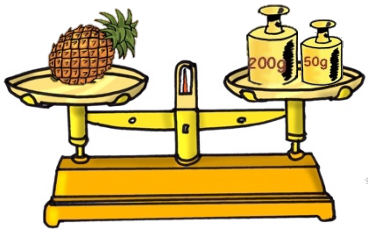

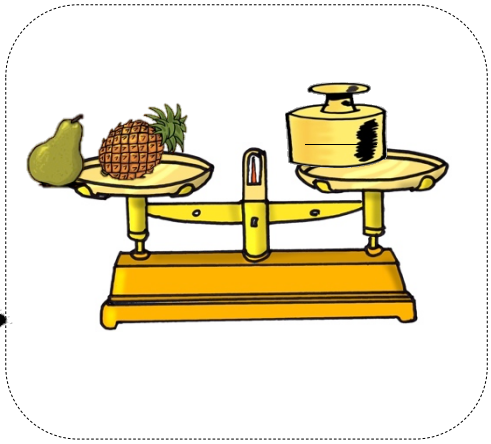

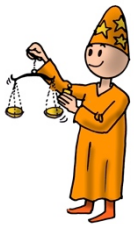

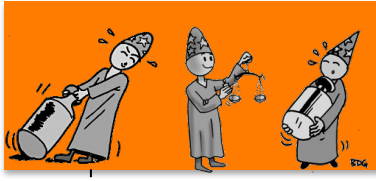

Je trouve la masse du plateau.

Mesures

Fiche 6

Atten

Les masses

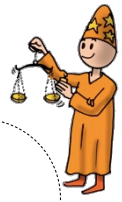

1

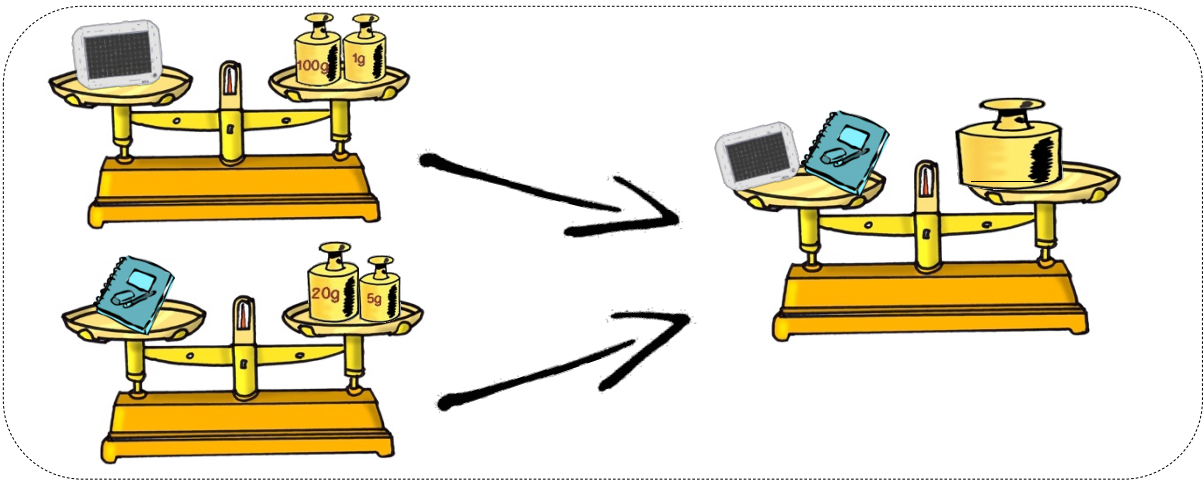

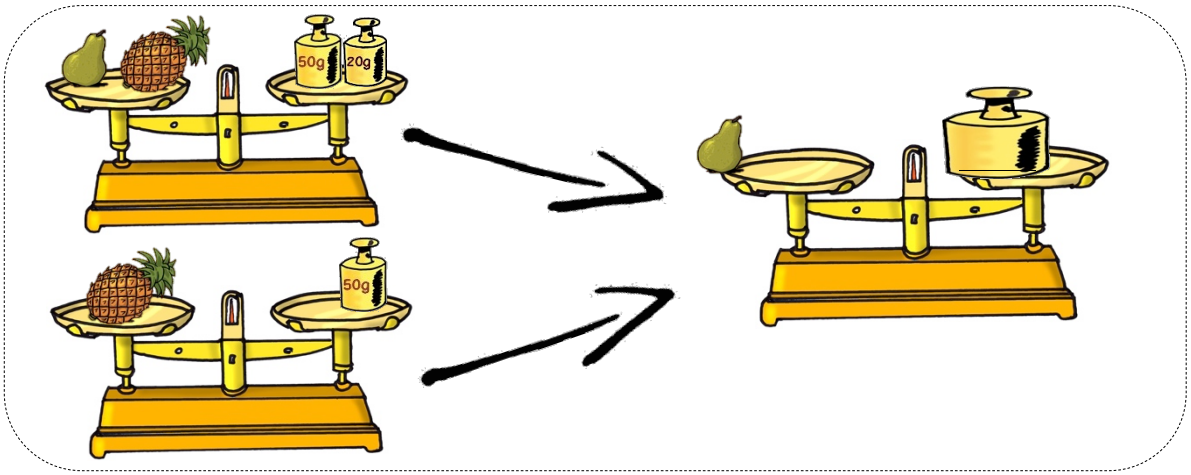

Je trouve la masse du plateau.

2

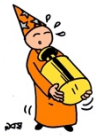

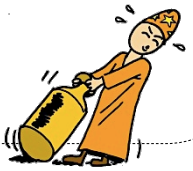

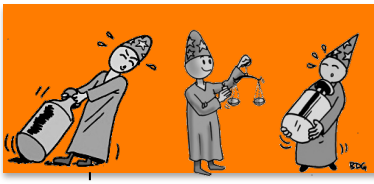

Je résous le problème.

J'achète 534g de poires, 200 grammes de poireaux, 105 grammes de pommes, 78 grammes de cerise. Quelle est la masse des fruits achetés ?

Mesures

Fiche 7

Les masses

1

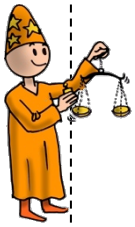

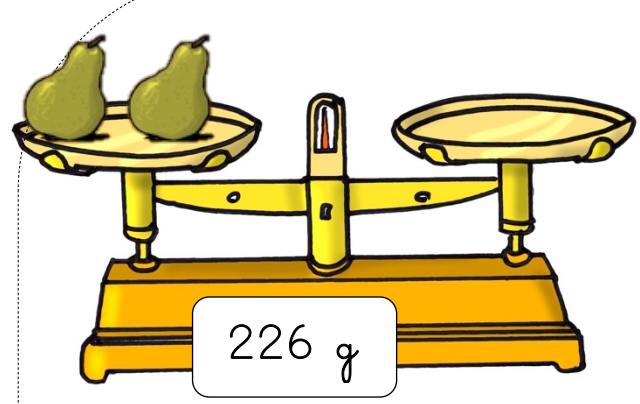

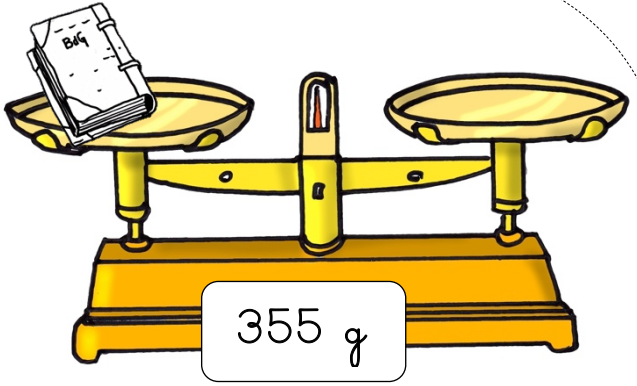

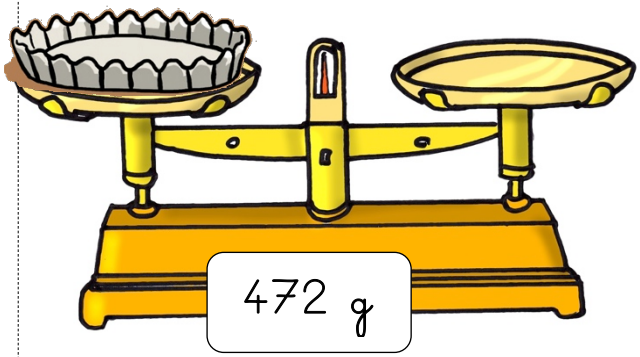

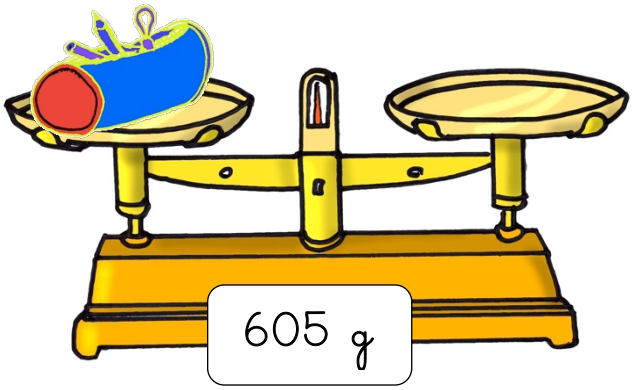

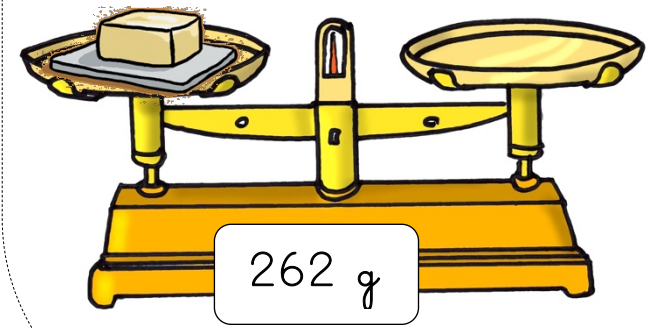

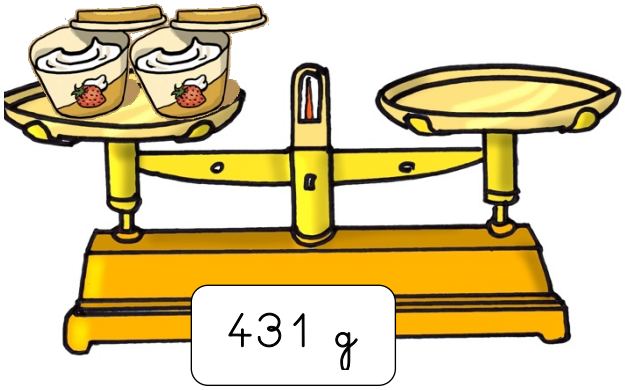

Je dessine les masses marquées pour équilibrer le plateau.

2

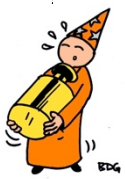

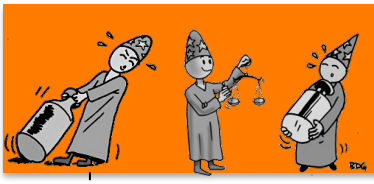

Je complète.

1 kg 782 g = ☐ g 1 kg 213 g = ☐ g

1 kg 25 g = ☐ g 1 390 g = ☐ kg ☐ g

1 102 g = ☐ kg ☐ g 1 405 g = ☐ kg ☐ g

Mesures

Fiche 8

Les masses

1

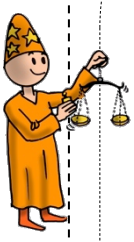

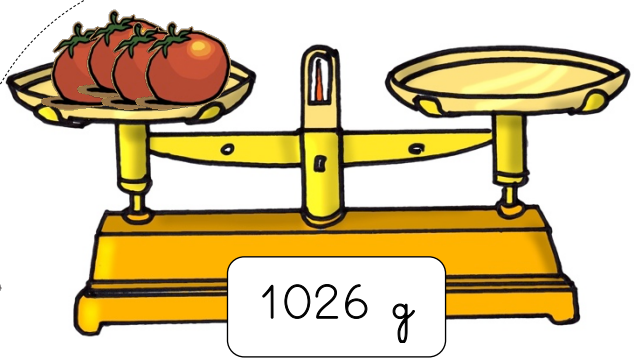

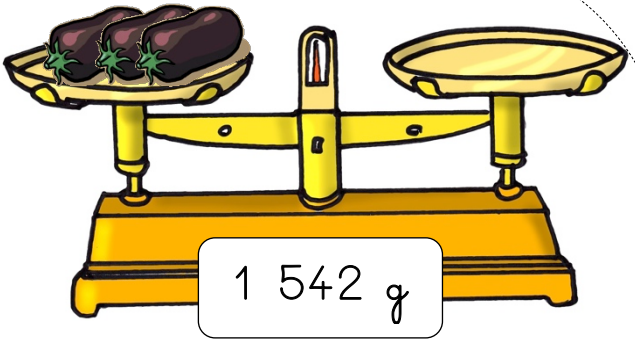

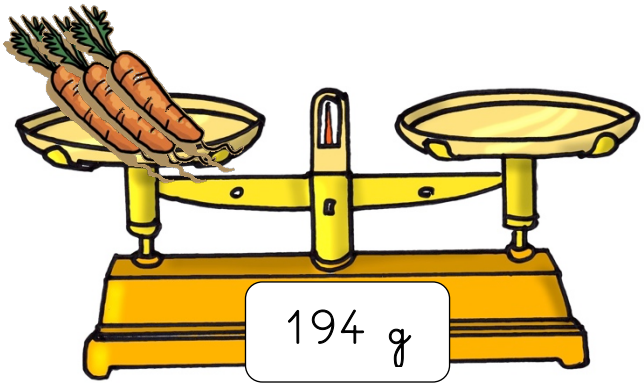

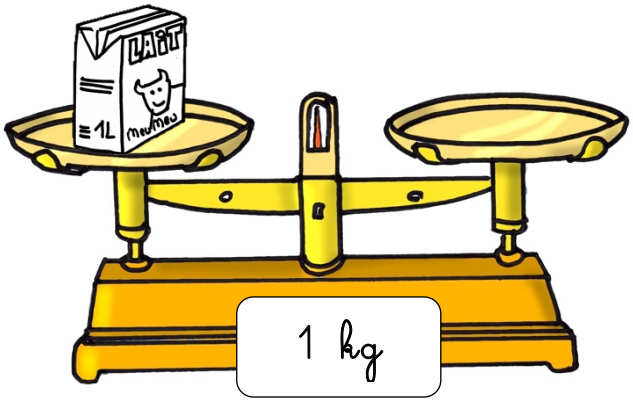

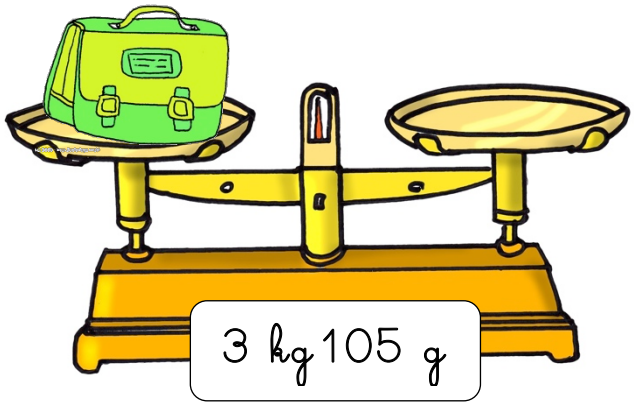

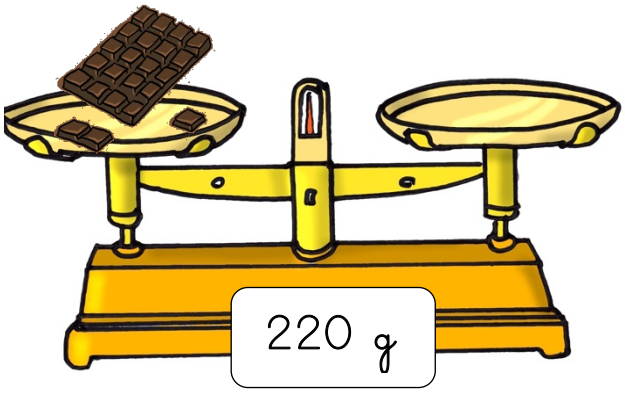

Je dessine les masses marquées pour équilibrer le plateau.

2

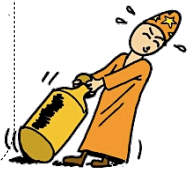

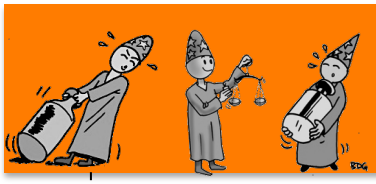

Je complète.

2 kg 104 g = ☐ g

1 kg 70 g = ☐ g

1 kg 295 g = ☐ g

2 225 g = ☐ kg ☐ g

3 024 g = ☐ kg ☐ g

1 836 g = ☐ kg ☐ g

Mesures

Fiche 9

Les masses

1 Je résous le problème.

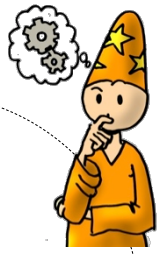

Lisa doit ranger les livres dans la bibliothèque.

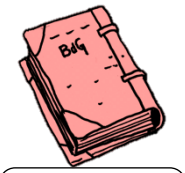

142 g

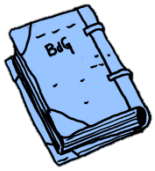

187g

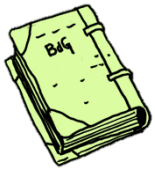

108 g

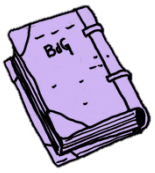

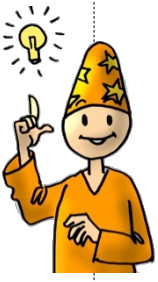

231 g

Quelle est la masse totale des livres ?

Opération :

La masse totale des livres est

L'étagère peut supporter une masse de 850 g. Lisa pourra-t-elle ranger tous les livres ? Justifie ta réponse.

2 Je classe ces masses de la plus légère à la plus lourde.

121 g	189g	1kg 82	2 kg	201 g	935 g

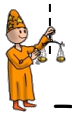

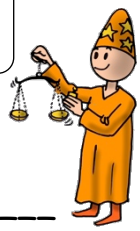

_____<_____<_____<_____<_____<_____

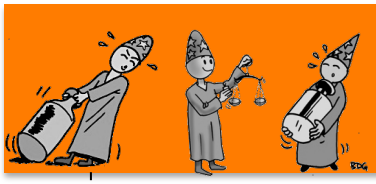

Mesures

Fiche 10

Les masses

1 Je choisis l'unité de mesure : g ou kg.

Un cochon :	un ordinateur :	un crayon :
Un cahier :	un chien :	une télévision :
Un champignon :	un dé :	une armoire :

2 Je classe ces masses de la plus lourde à la plus légère.

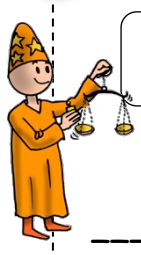

11 g	819g	14kg	8 kg	100 g	35 g

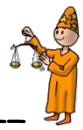

_____>_____>_____>_____>_____>_____

3 Je colorie le plus lourd sur chaque ligne.

10 kg	10 g
800 kg	900g
13 kg	25 kg
200 g	200 kg
300 g	30 kg

24 kg	24 g
96 g	90 g
36 g	15 kg
20 g	20 kg
700 g	70 kg

4 Je colorie les masses nécessaires.

786 g

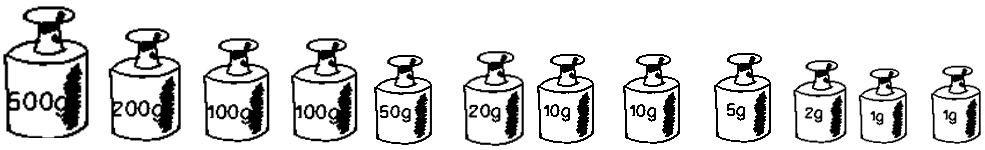

498 g

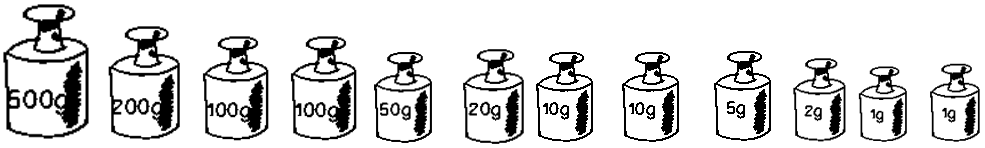

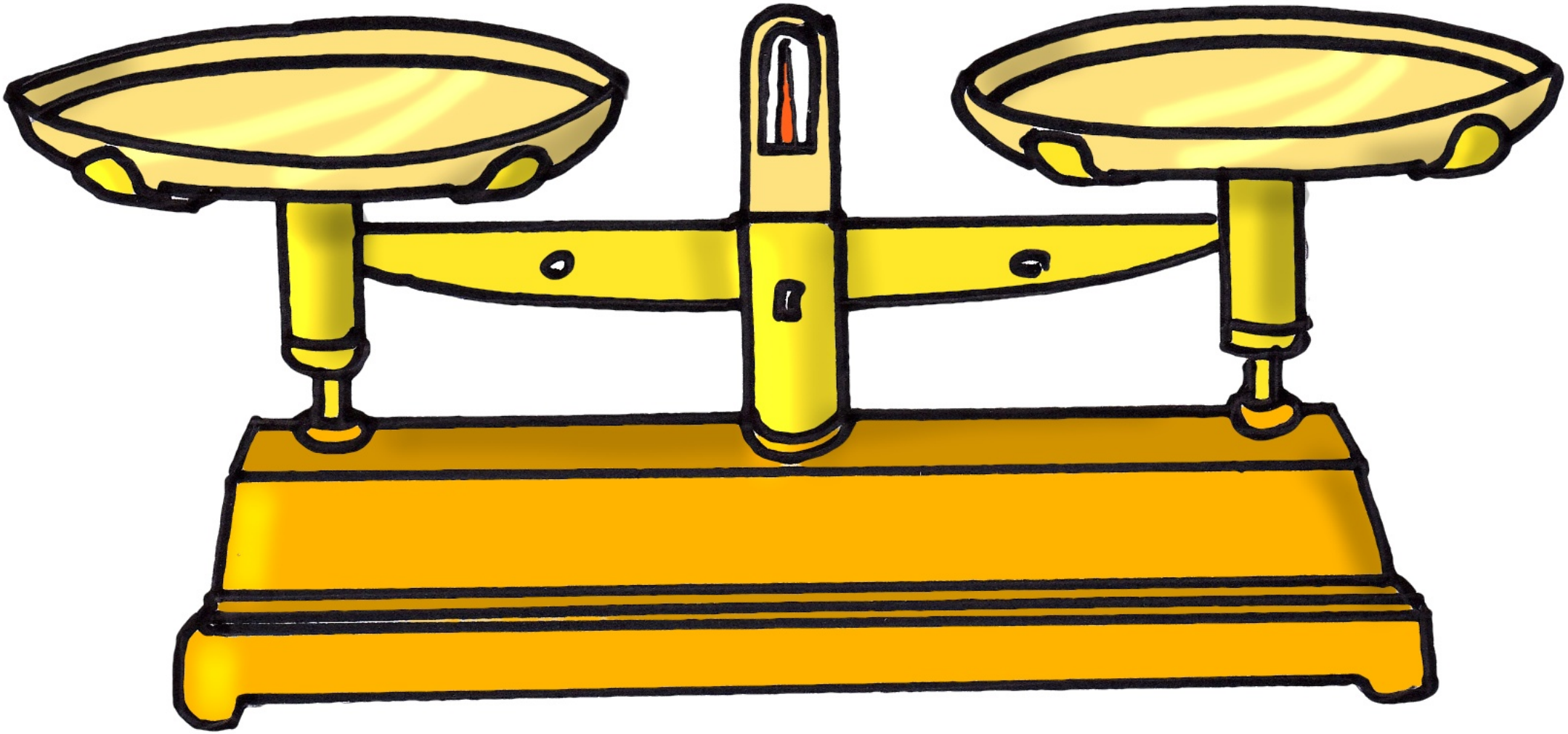

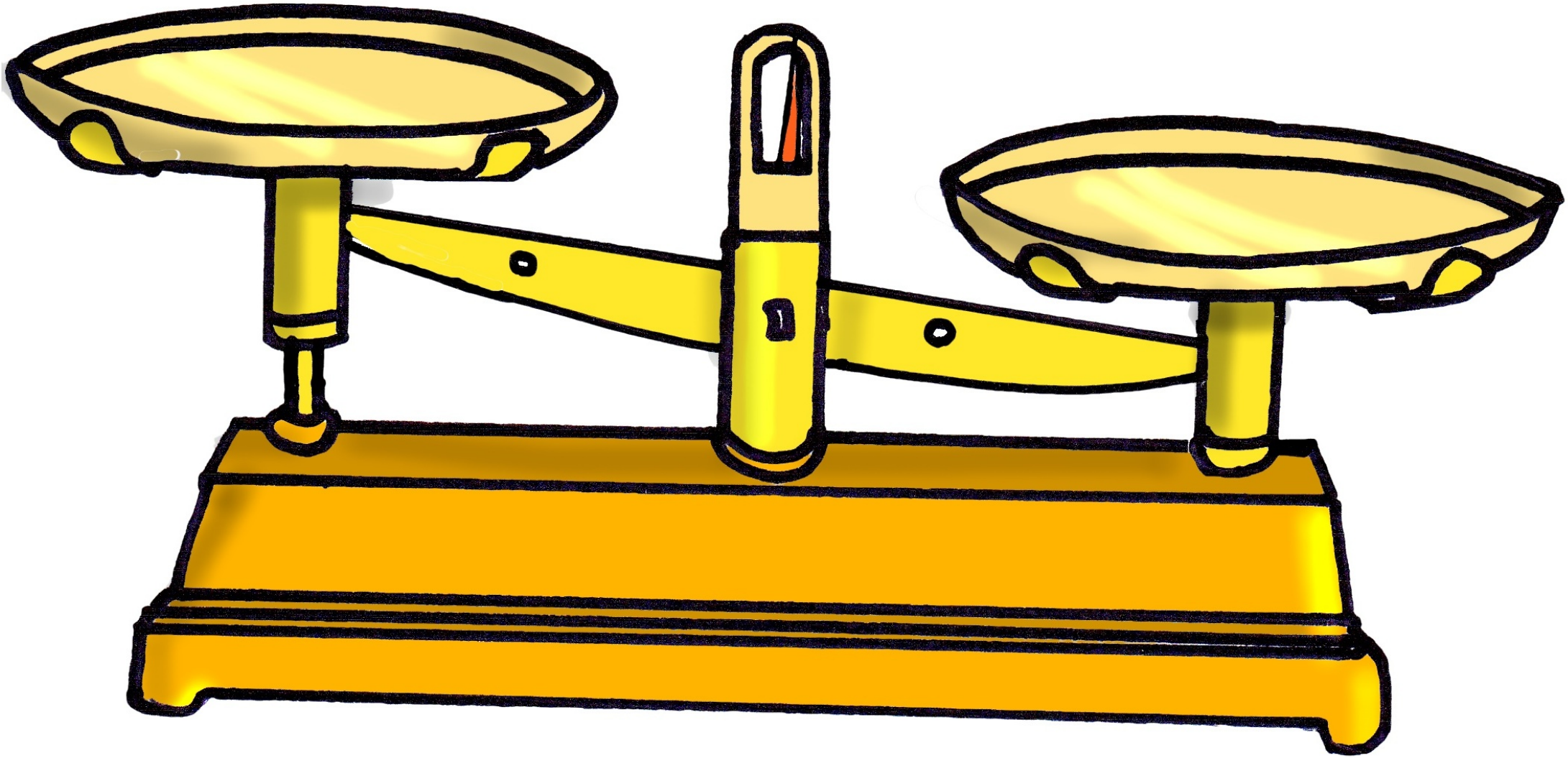

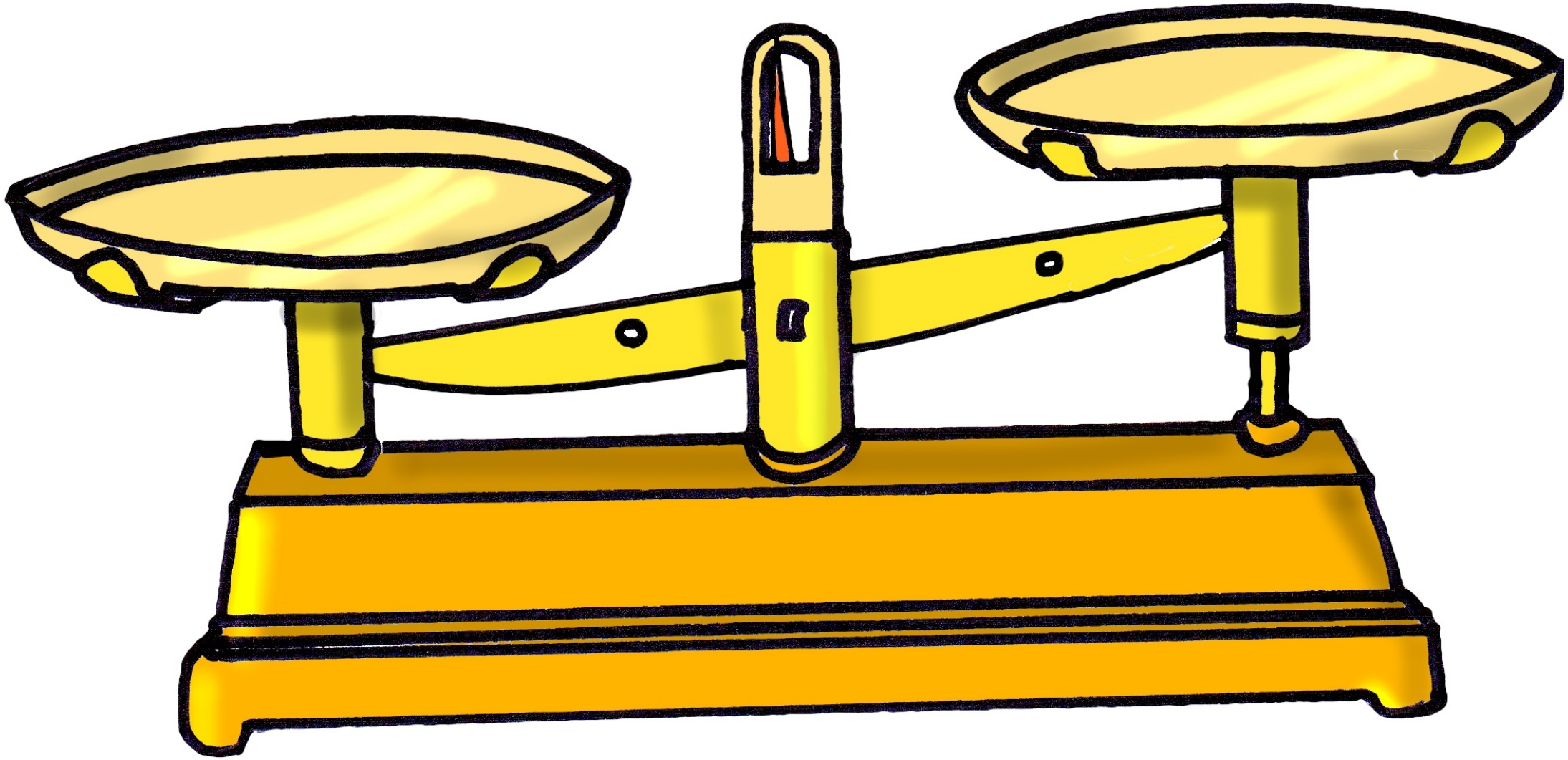

Le plus léger

Le plus lourd

Le plus léger

Le plus lourd

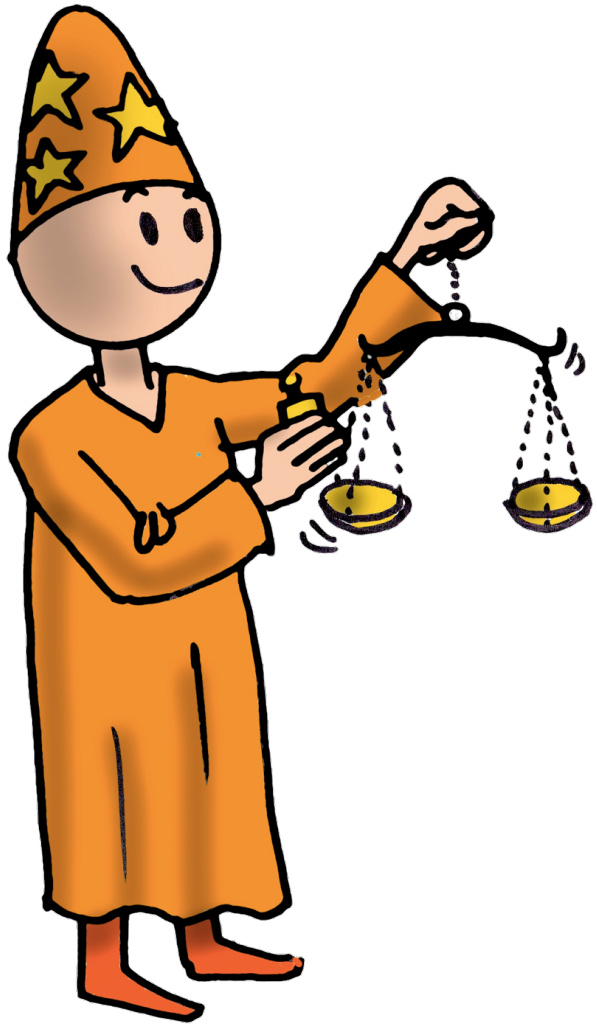

Les masses

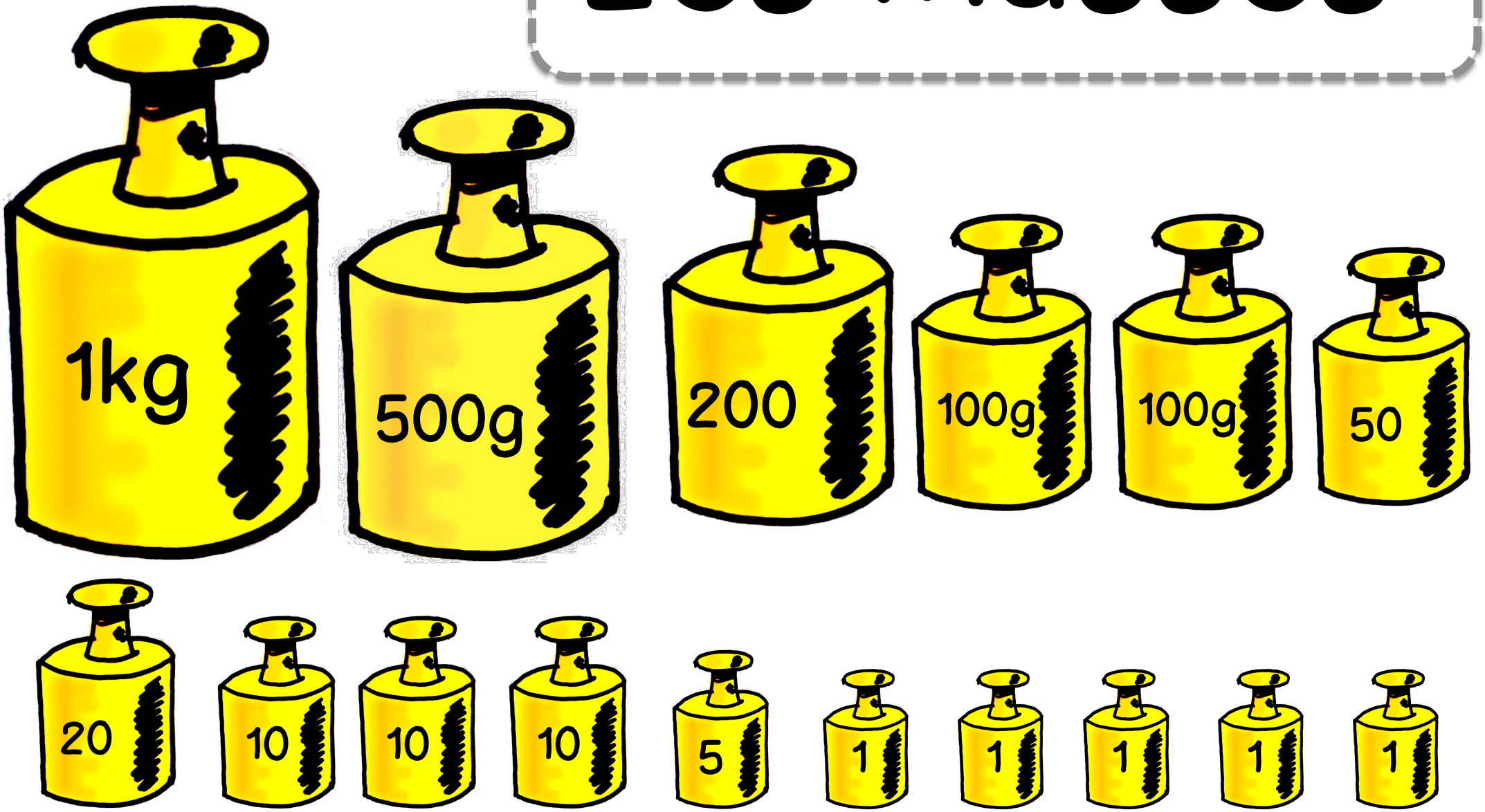