LES AIRES (02)

Exercices

1./ Calcule l'aire de ces figures en fonction de l'unité donnée :

Aire de A= 16 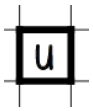

Aire de A= 32 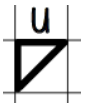

Aire de A= 8 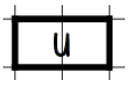

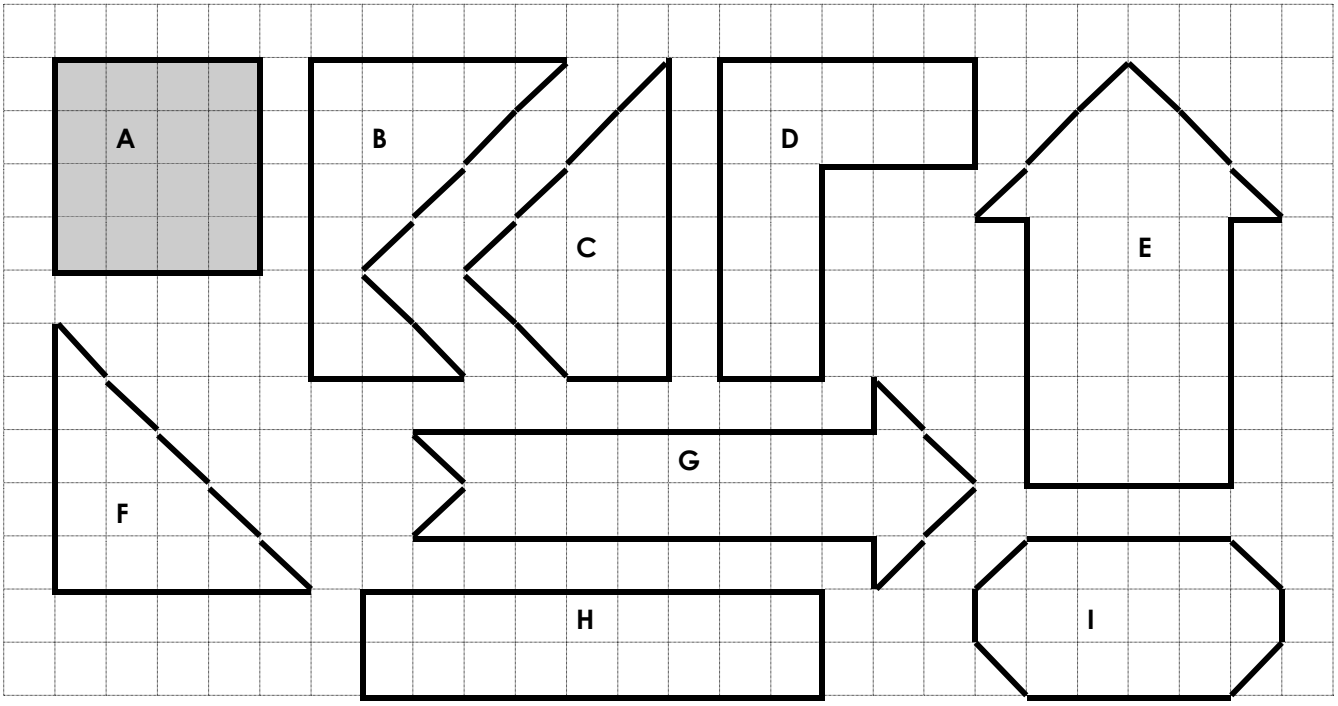

Unité	A	B	C	D	E	F	G	H	I
u	**16**	.....	.....	.....	.....	.....	.....	.....	.....
u	**32**	.....	.....	.....	.....	.....	.....	.....	.....
u	**8**	.....	.....	.....	.....	.....	.....	.....	.....

2./ Trace sur le quadrillage ci-dessous des figures correspondant aux mesures suivantes :

A = 16 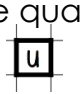

B = 20 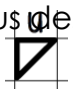

C = 9 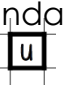

D = 4 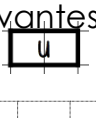

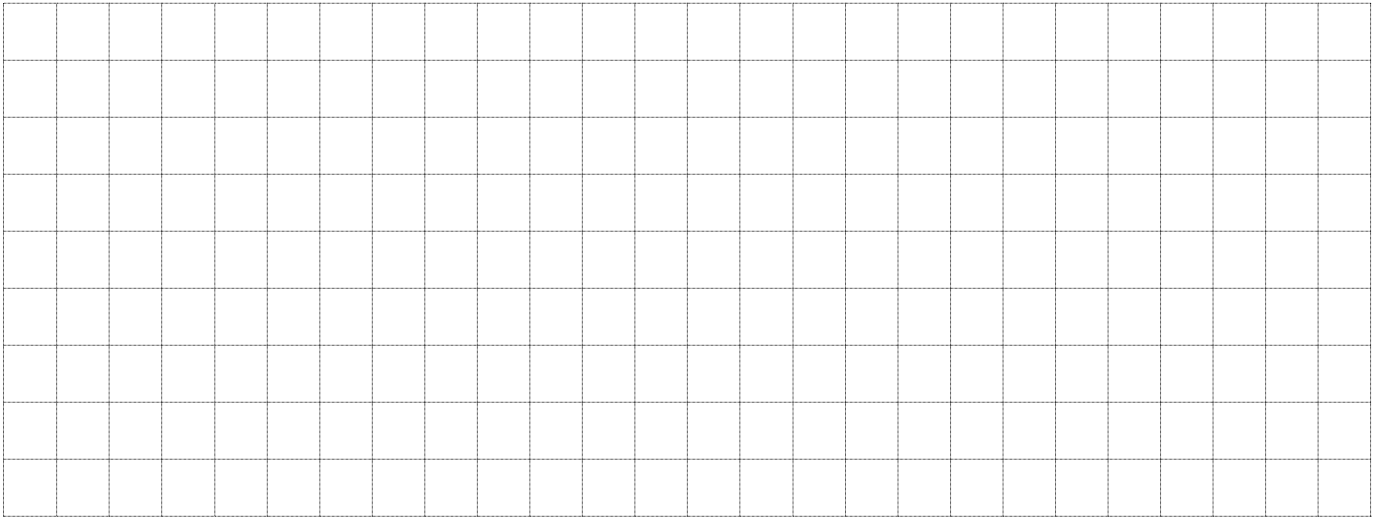