



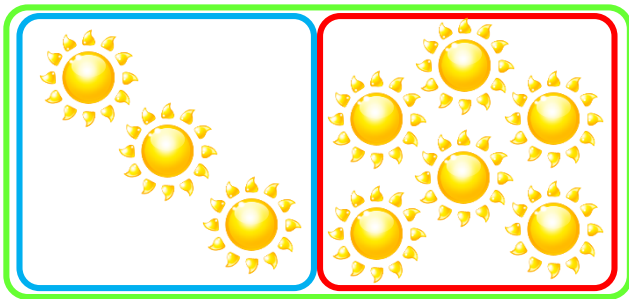
# Je découvre les additions




$$\square + \square = \square$$




$$\square + \square = \square$$



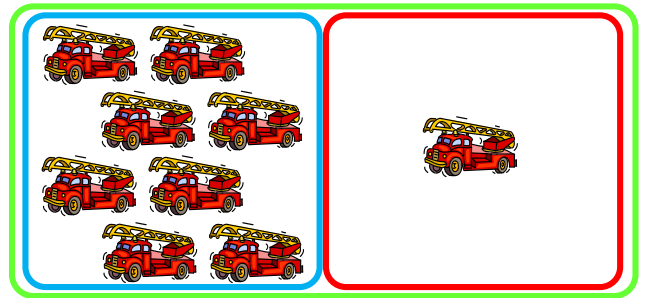
$$\square + \square = \square$$



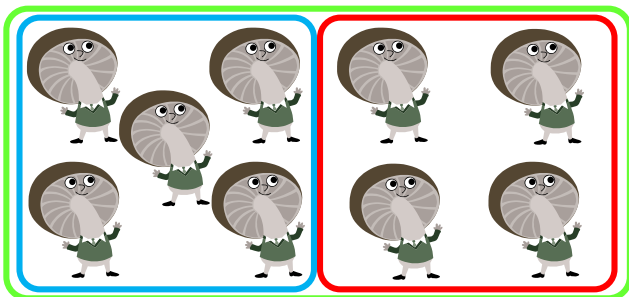
$$\square + \square = \square$$




$$\square + \square = \square$$



$$\square + \square = \square$$



$$\square + \square = \square$$



$$\square + \square = \square$$