

Nom :

Approche des mathématiques

GS

Numération









Date :

Compléments à 5



Forme des équipes de 5 joueurs.



Nom :

Approche des mathématiques

N°3

GS

Numération



Date :

Compléments à 6



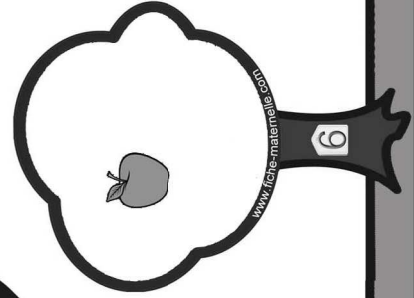


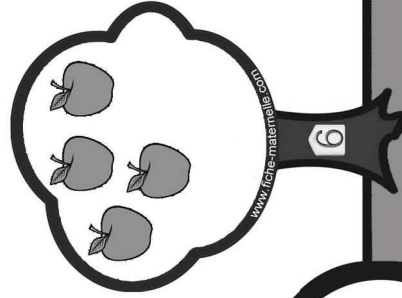
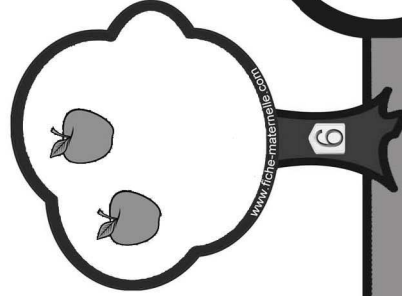
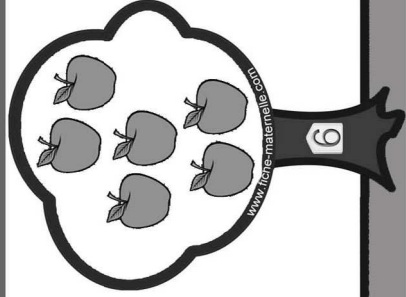

Forme des équipes de 6 nounours.



Prénom : \_\_\_\_\_




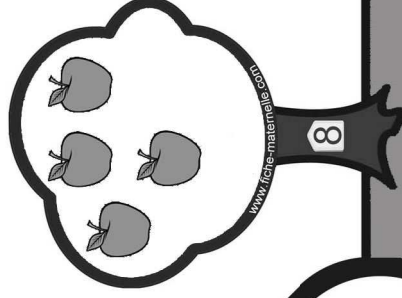
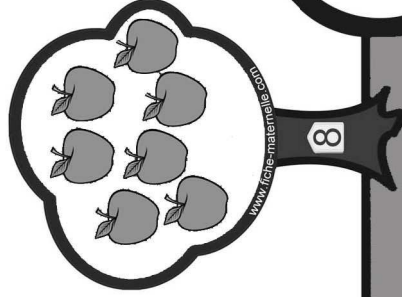
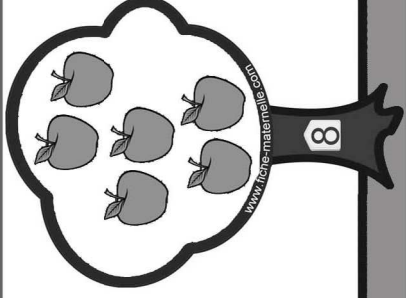

# 6

Je complète à hauteur de 6 pommes



# 8

Je complète à hauteur de 8 pommes



Nom : .....

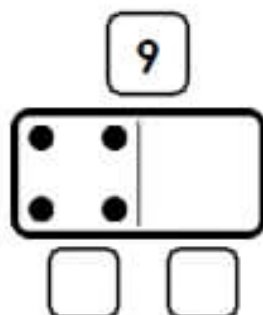
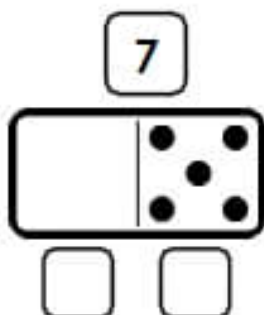
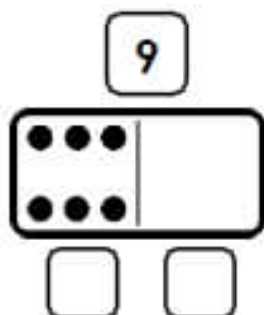
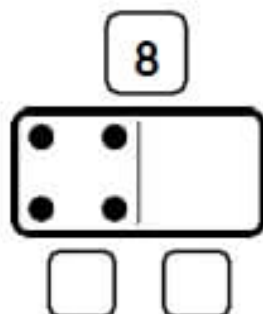
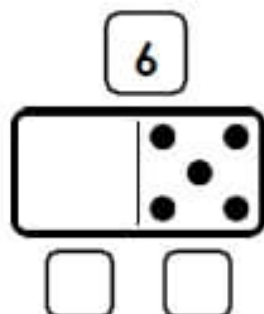
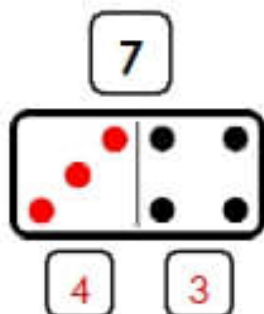
Date : .....



- Complément d'une collection de cardinal inférieur à 10

Numération : Les compléments  $\rightarrow 9$ 

Dessine les points manquants et écris les nombres.



Dessine les points manquants et écris les nombres.

