















Compte et écris le nombre qui convient

1 2 3 4 5 6 7 8 9 10







	
	
	
	
	
	
	
	
	
	
	



Combien de billet de 10 €



Colle les pièces de 2€



CAHIER



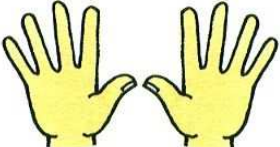
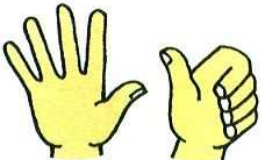

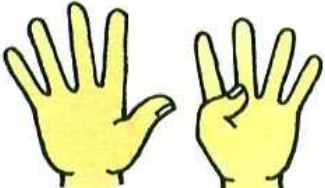
de

MATH

n°4

prénom :

Compte les doigts 1 2 3 4 5 6 7 8 9 10



b Colle les configurations de doigts qui conviennent

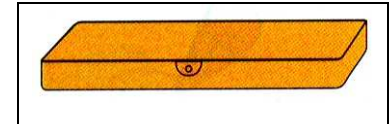
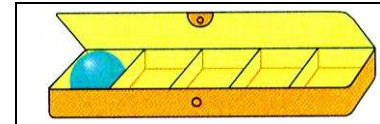
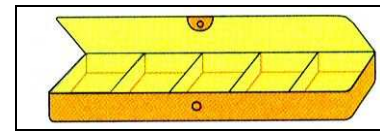
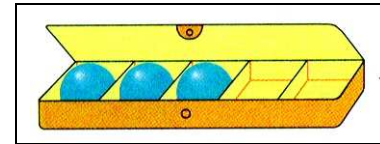

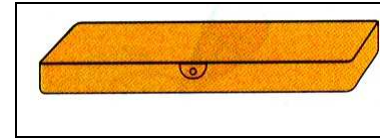

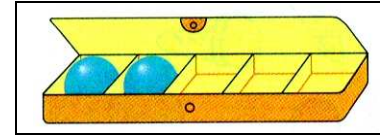
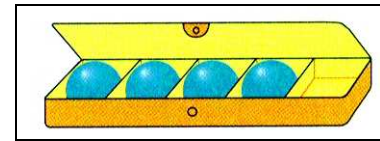
4	
8	
5	
9	
6	
3	
10	






h Range dans l'ordre croissant









Colorie de la même couleur les chariots et les boîtes représentant le même nombre






Dictée de nombre

		
y	u	v

		
c	x	k

		
g	p	i

		
f	d	s




Reproduis le tableau


f					
				v	
		x			
				b	
t					



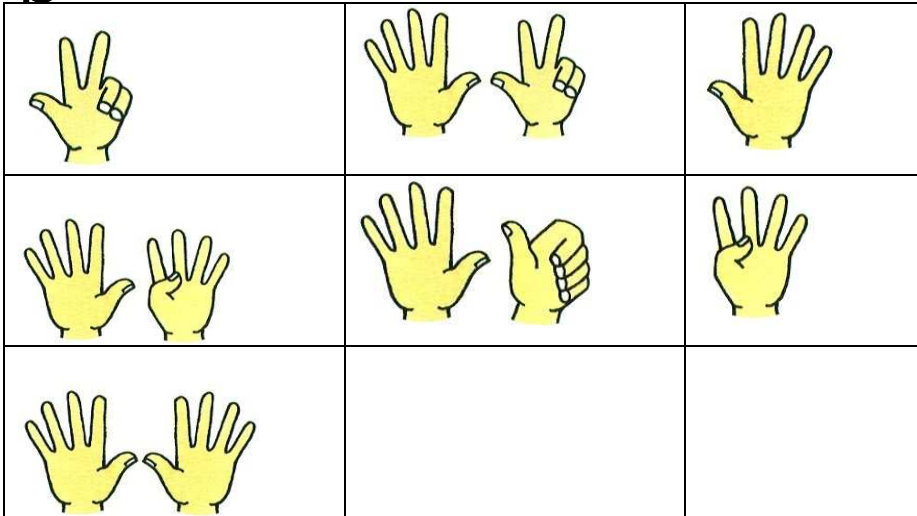
r



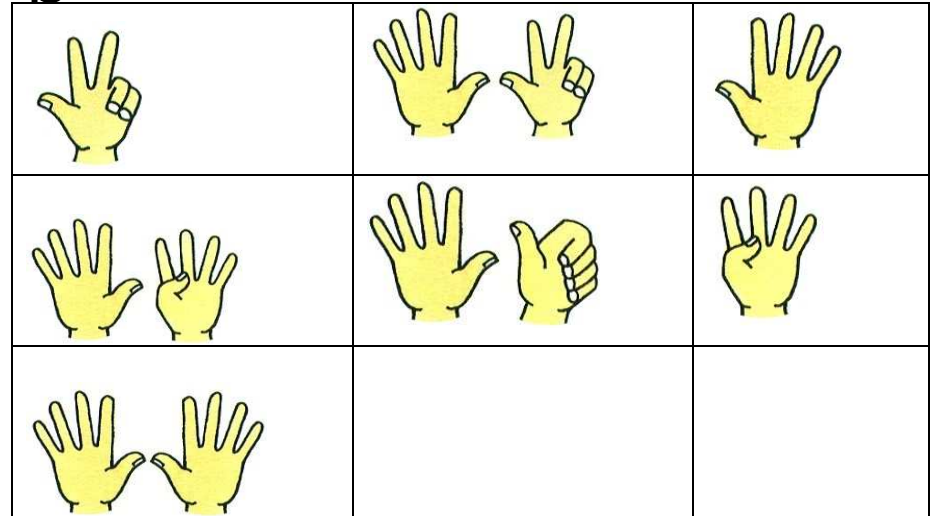
r



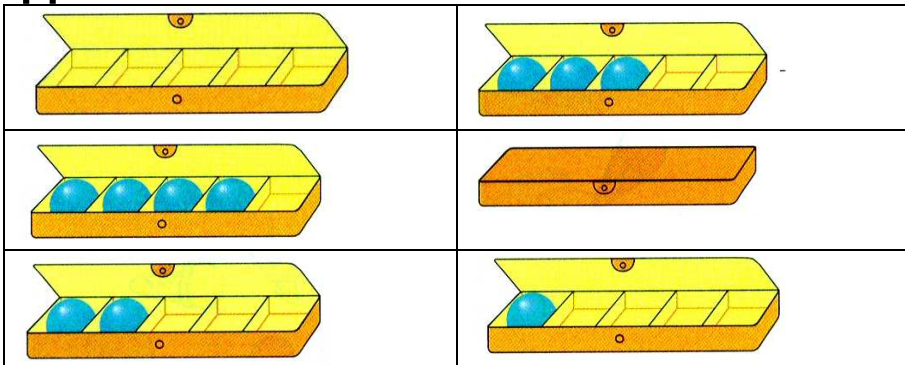
b



b



h



h

