CE1 Evaluation Géométrie

1 Ecris en dessous de chaque objet de quel solide il s'agit. (sphère, cylindre, cube, pavé, pyramide ou cône)

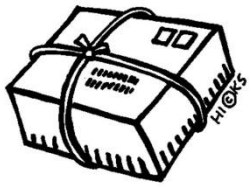
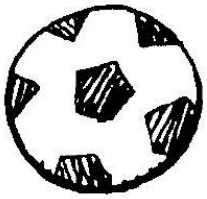
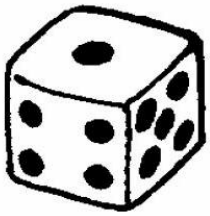
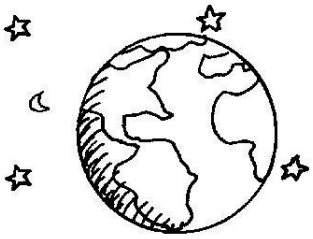

....

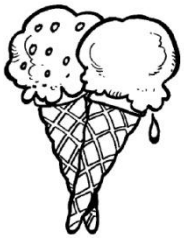
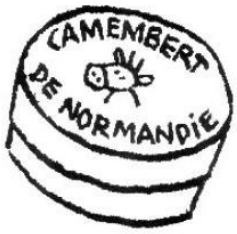

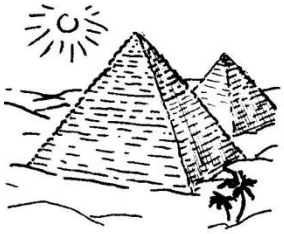
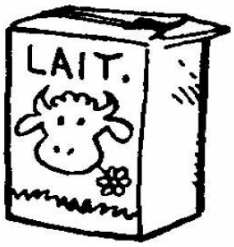

....

2 Ecris les noms indiqués par les flèches : sommet – arête - face

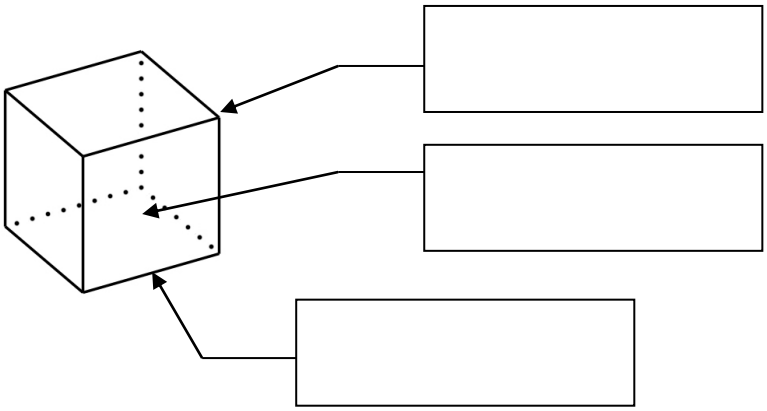

3 Colorie les figures qui sont des solides

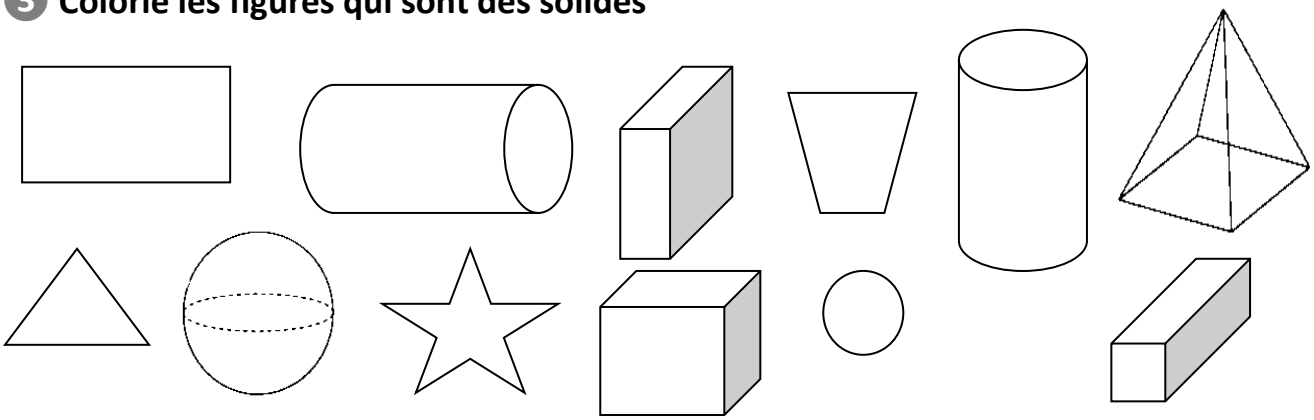

CE1 Evaluation Géométrie

1 Ecris en dessous de chaque objet de quel solide il s'agit. (sphère, cylindre, cube, pavé, pyramide ou cône)

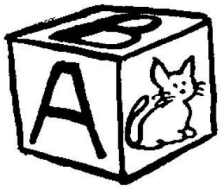
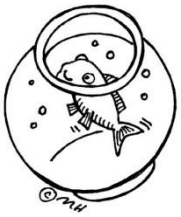
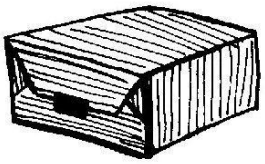
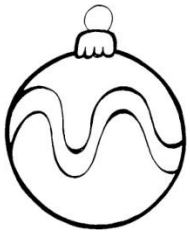

....

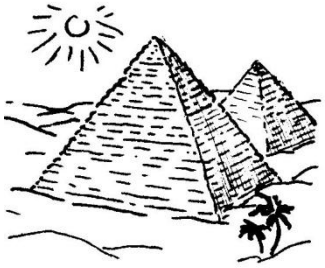
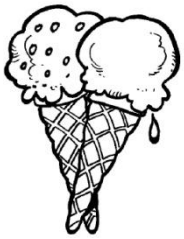
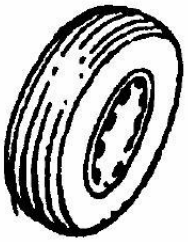
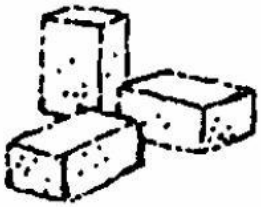

....

2 Ecris les noms indiqués par les flèches : sommet – arête - face

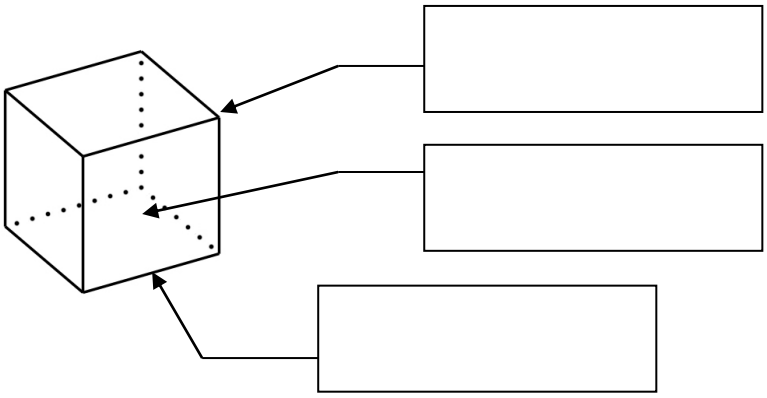

3 Colorie les figures qui sont des solides

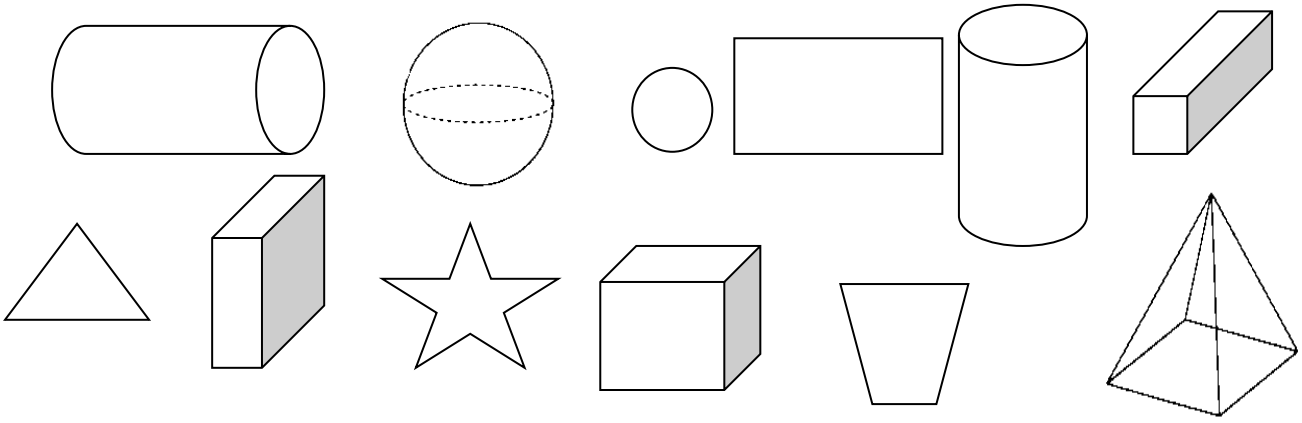