MATH

mouton

.....

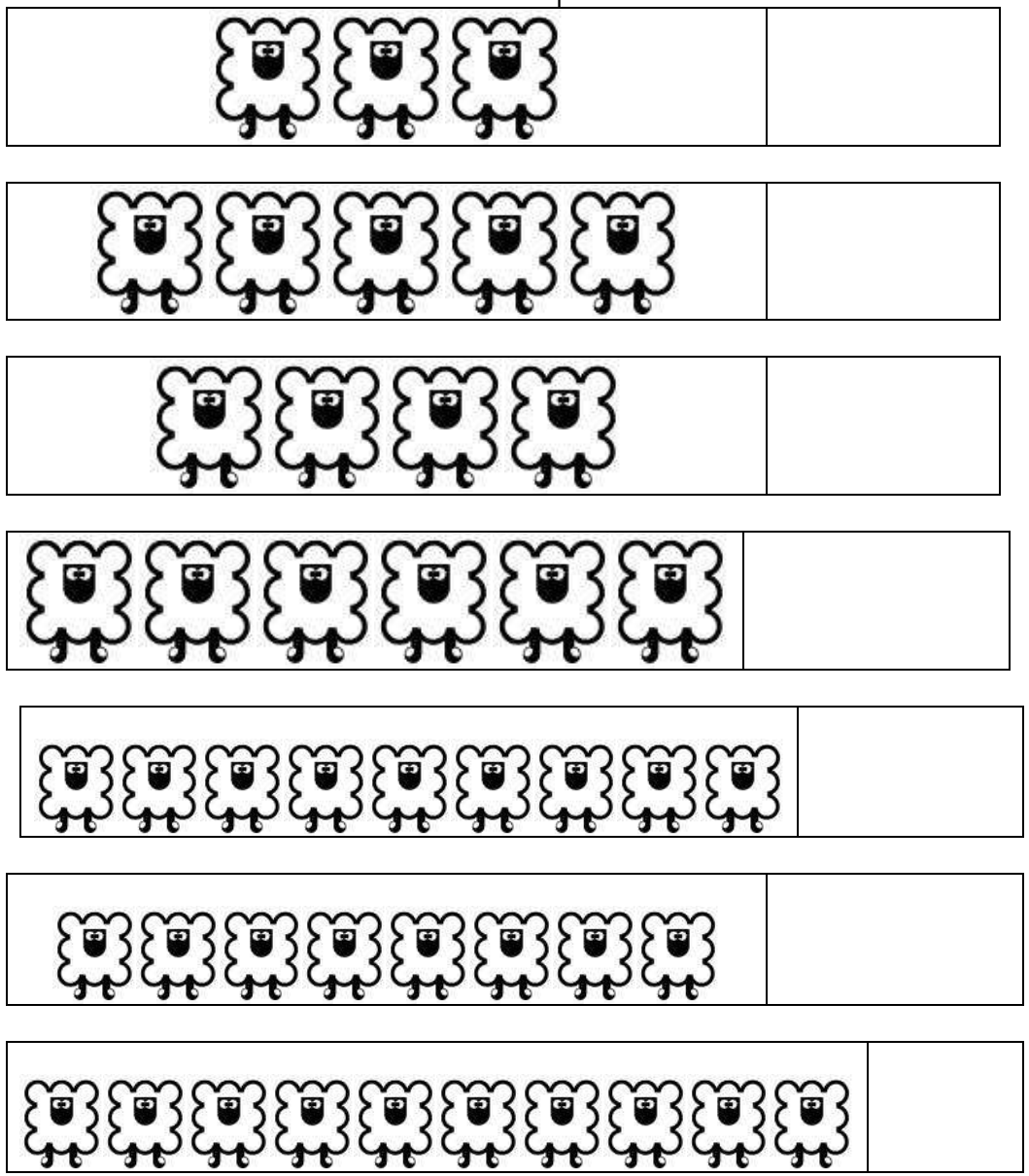

Ecris le nombre qui convient

1 2 3 4 5 6 7 8 9 10

☺ 😐 ☹

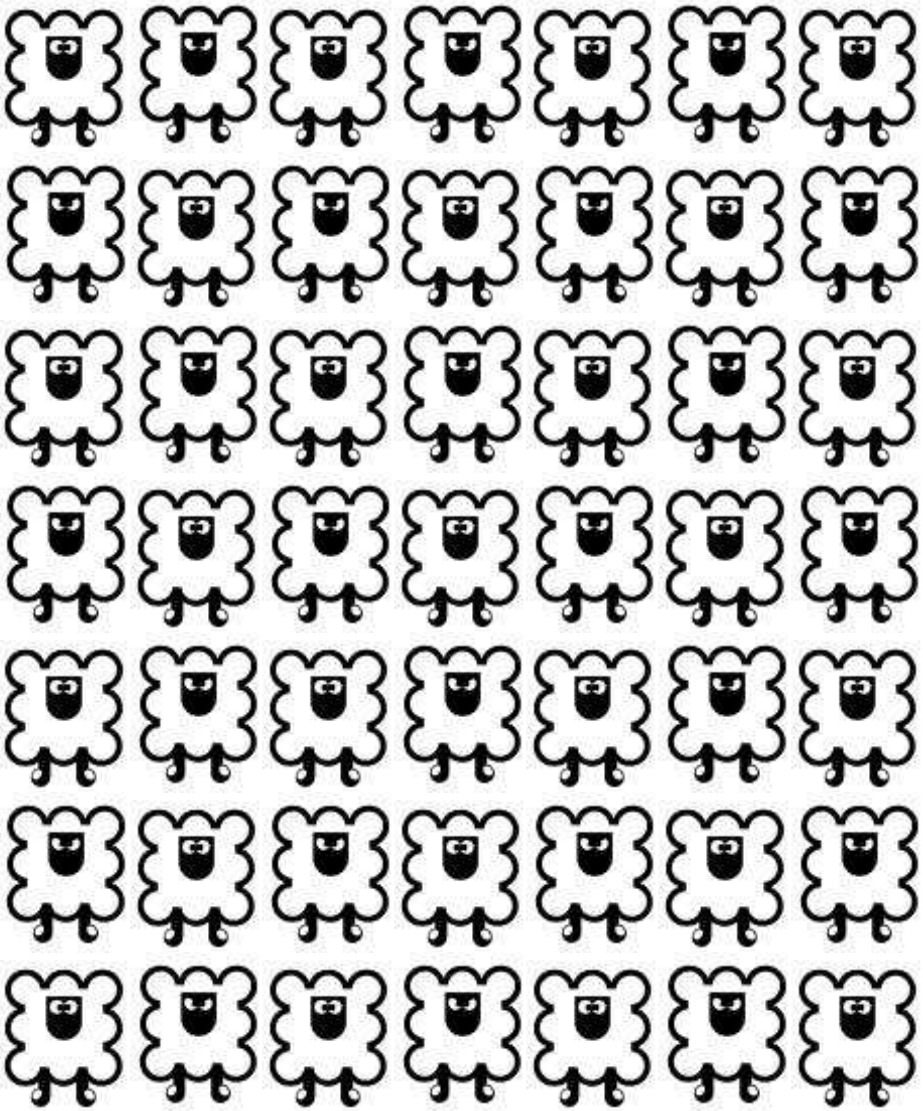

colorie chaque ensemble de 10 moutons d'une couleur différente

combien as-tu trouver de paquets de moutons ?

Dessine autant de fleurs que de moutons

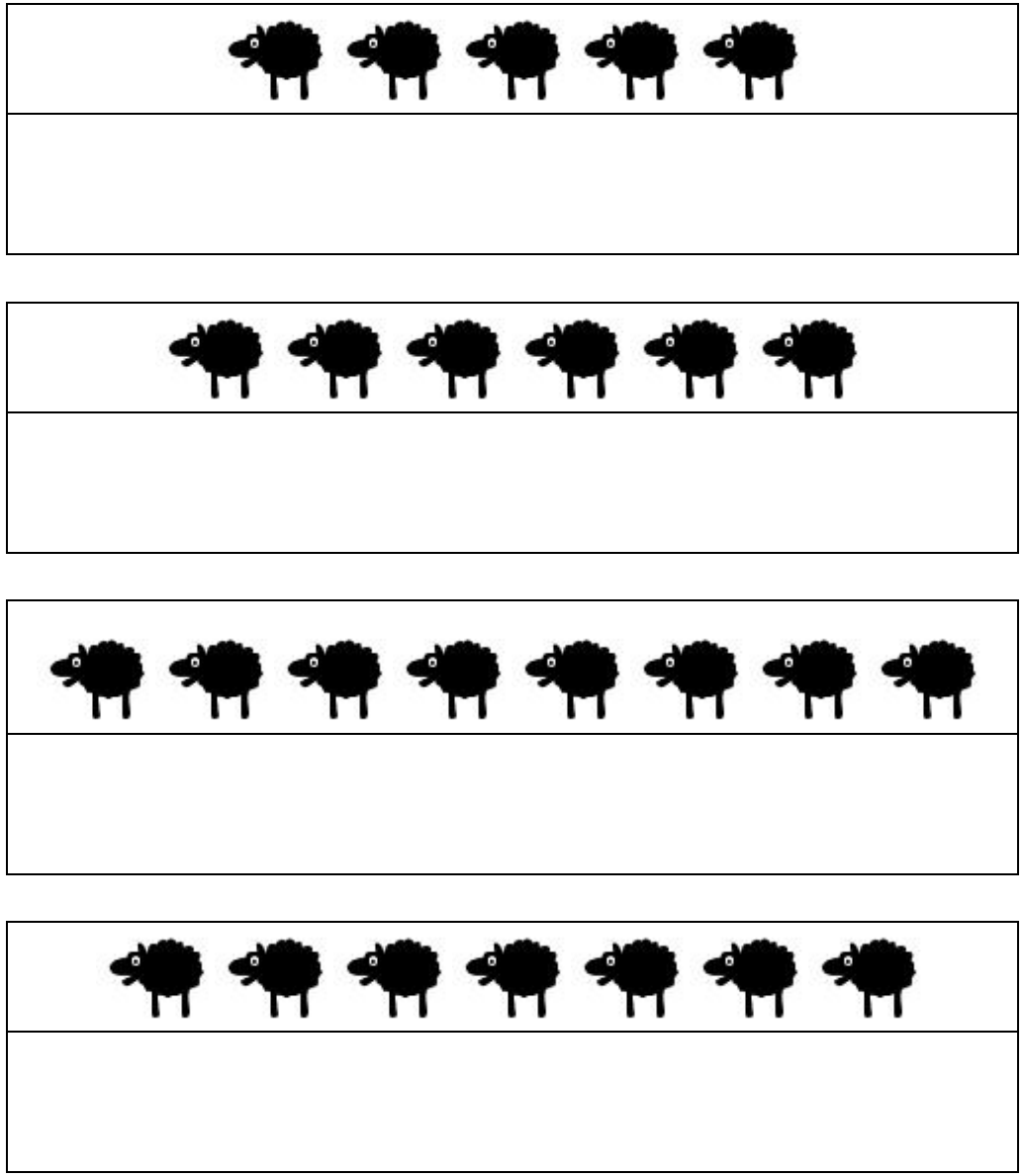

$ Replace au bon endroit

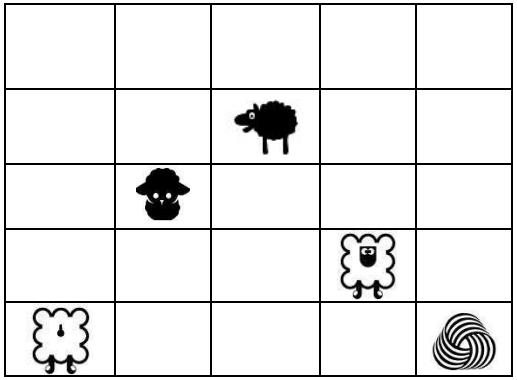

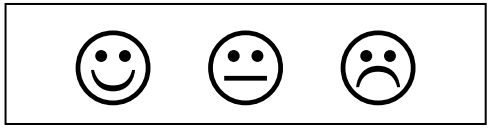

£ colle le nombre de moutons qui convient

	8
	5
	6
	9
	10
	7

1 2 3 4 5 6 7 8 9 10

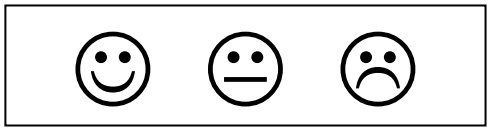

Complète

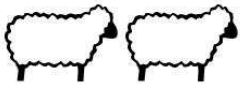	5
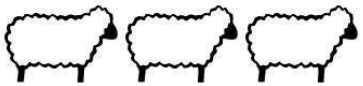	4
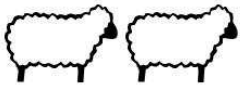	6
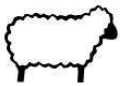	4
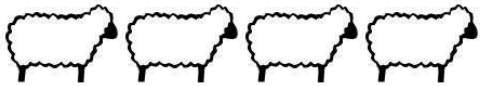	6
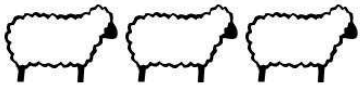	7
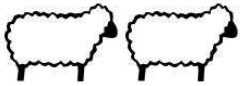	5

1 2 3 4 5 6 7 8 9 10

☺ 😐 ☹

% complète le tableau

	3	5	2	4
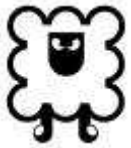				
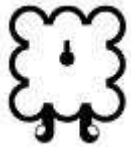				
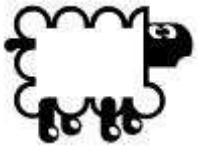				
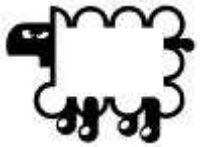				

☺ 😐 ☹

Colorie l'image où il y a le plus de moutons

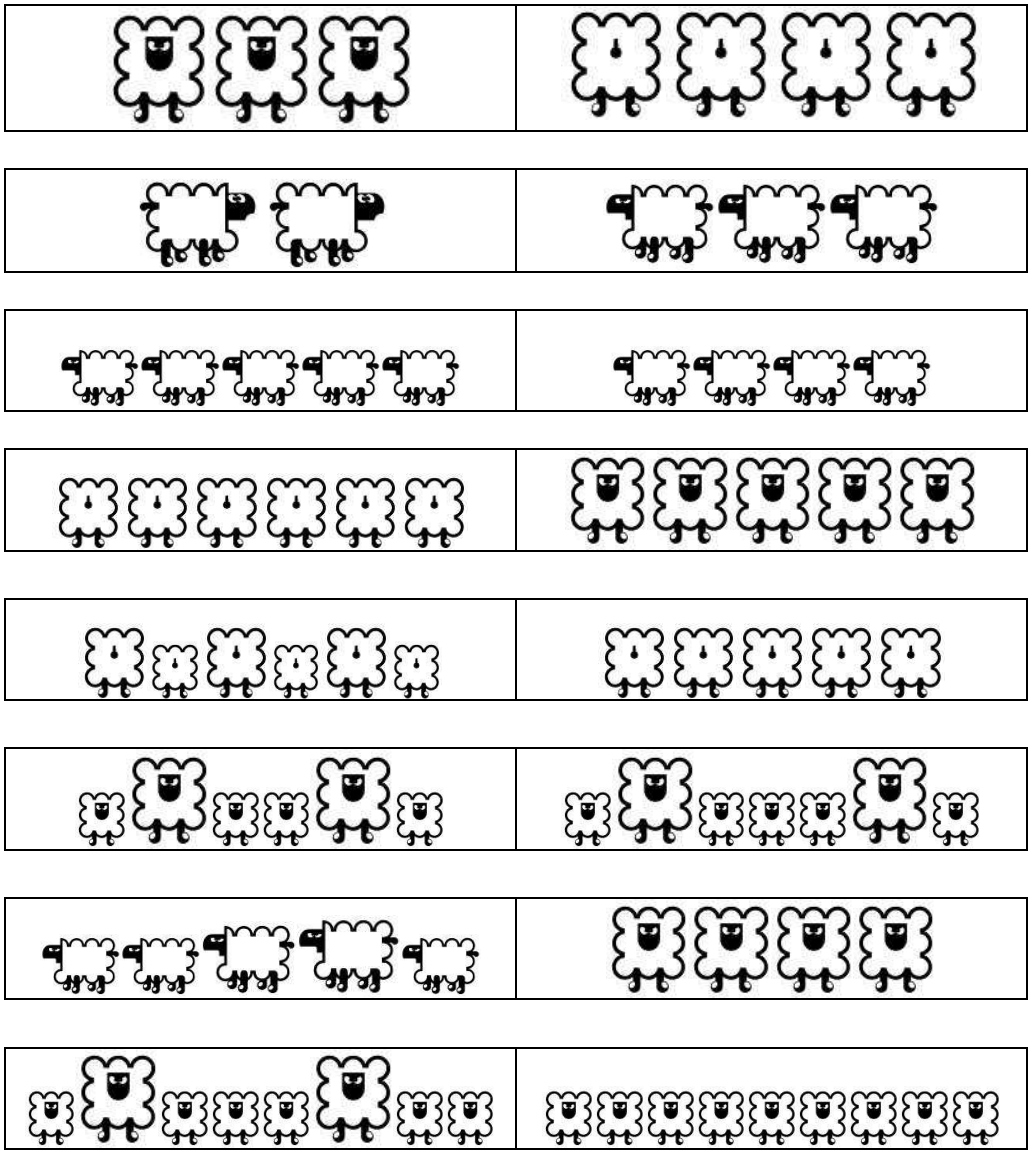

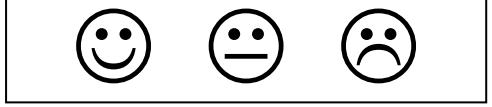

Algorithmes

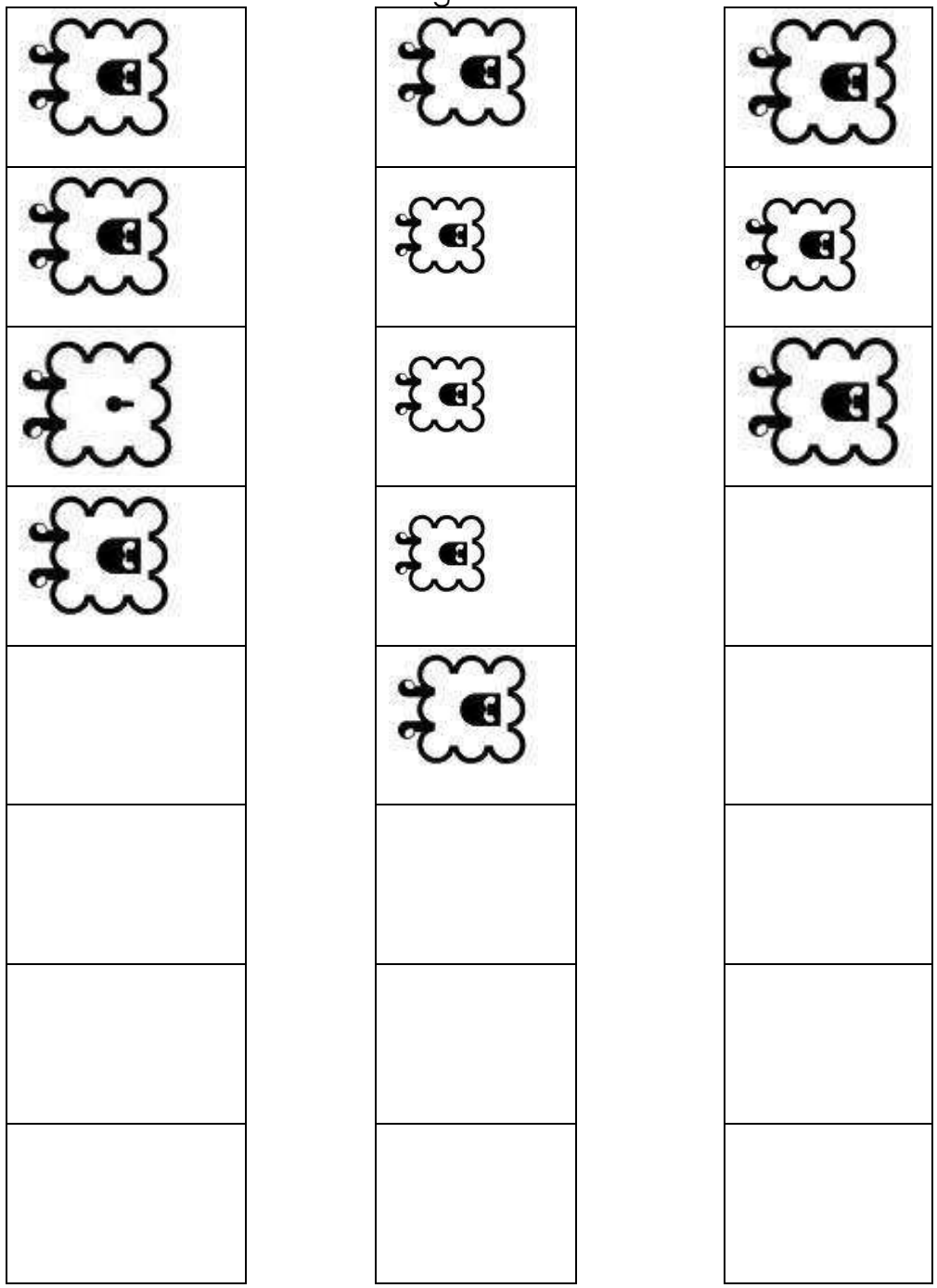

Colorie les moutons à l'extérieur des clôtures

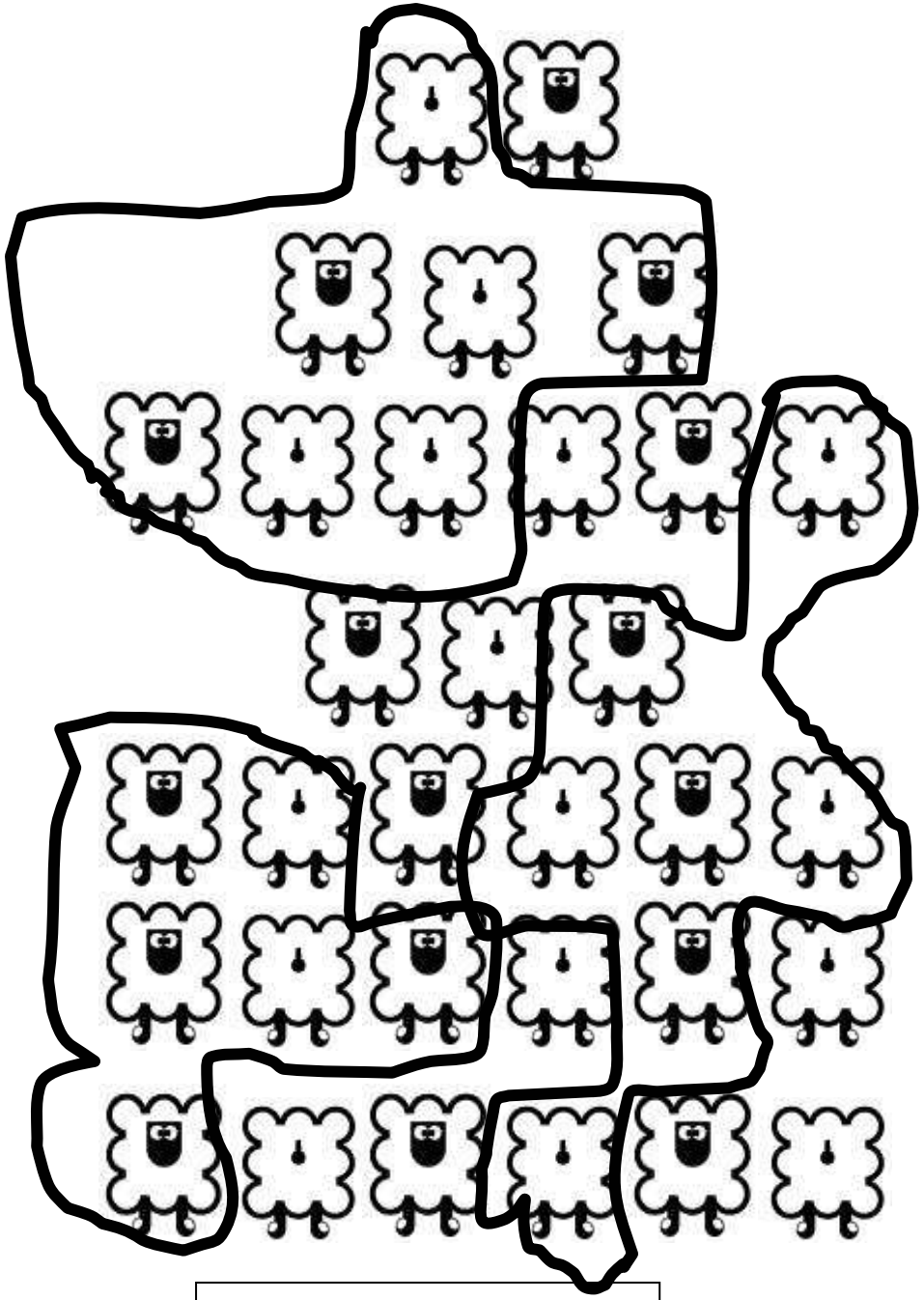

☺ 😐 ☹

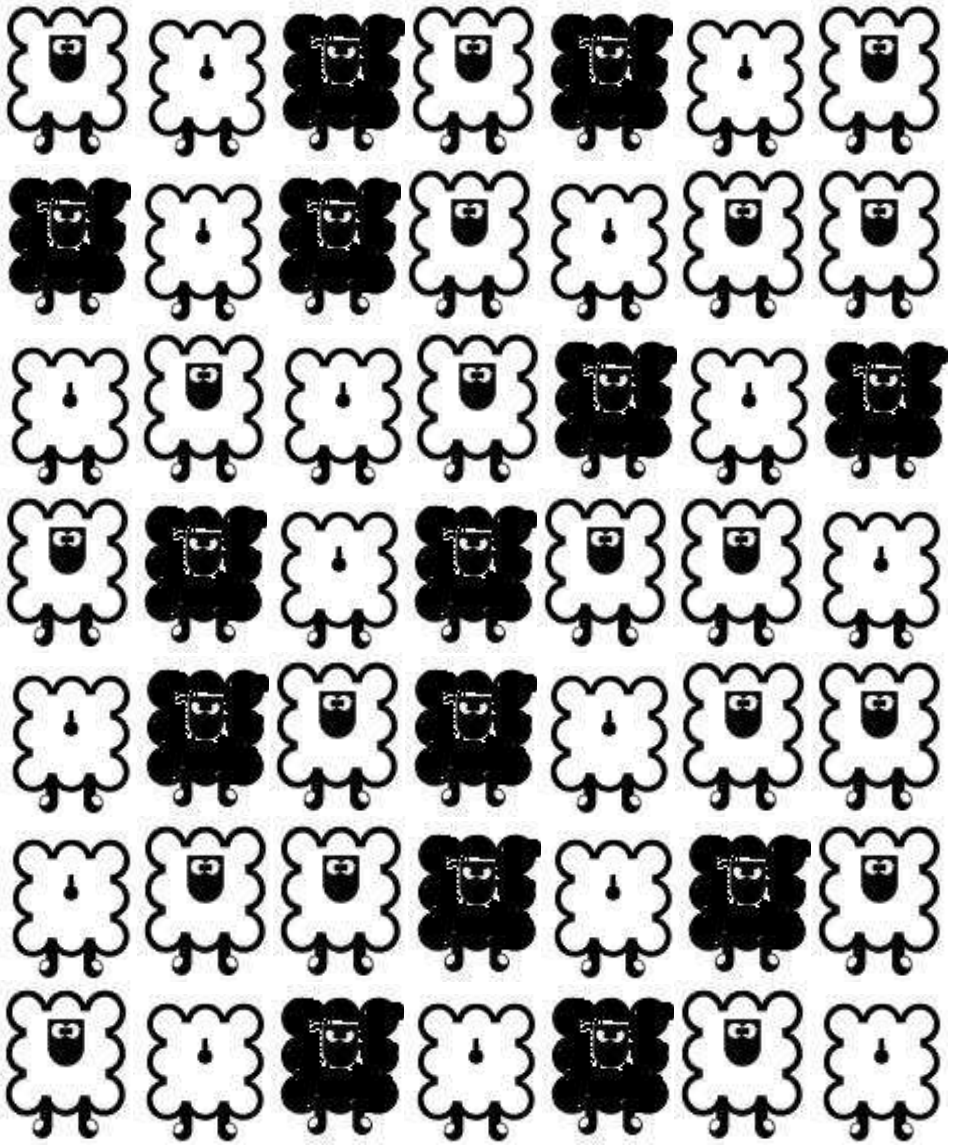

Colorie le mouton placé entre deux moutons noirs

☺ 😐 ☹

$

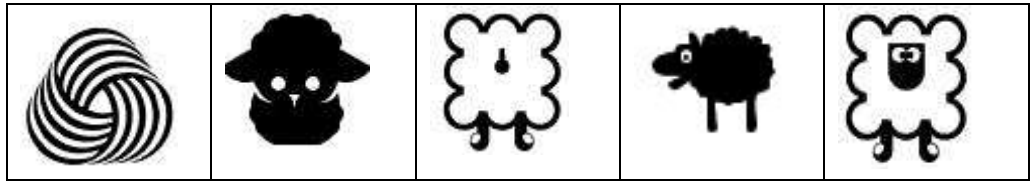

£

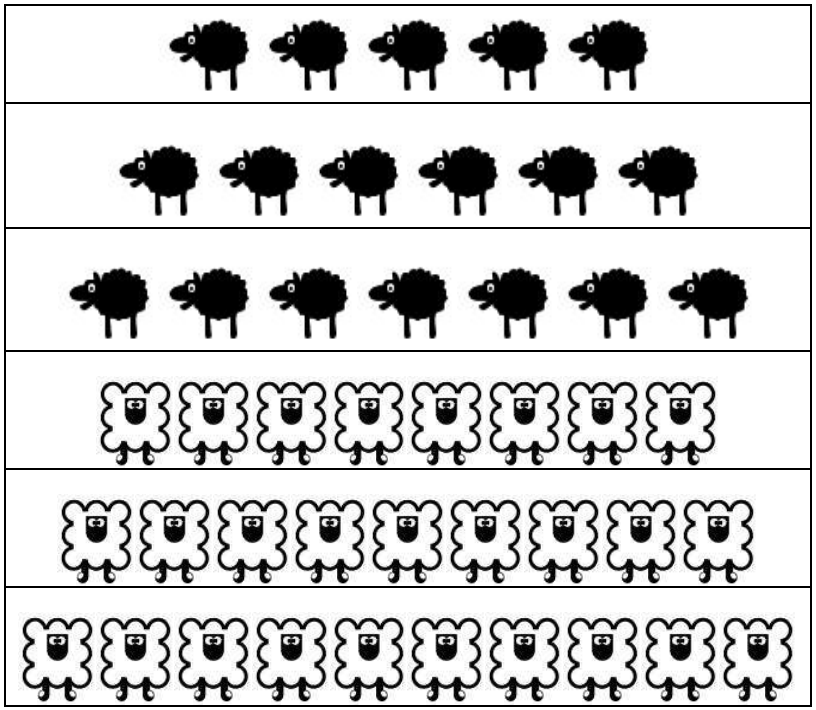

%

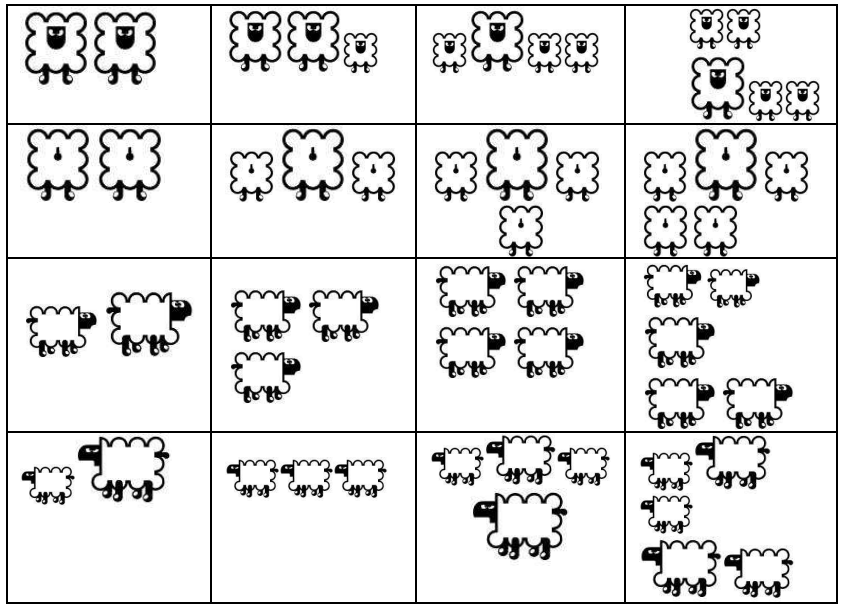

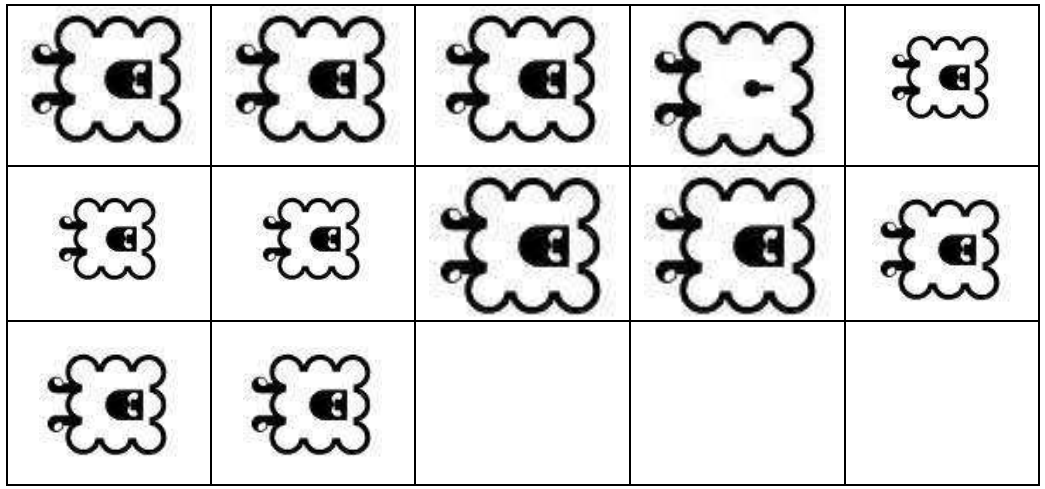