Chaque jour compte

□□□ + □□ + □

_ c	_ d	_ u

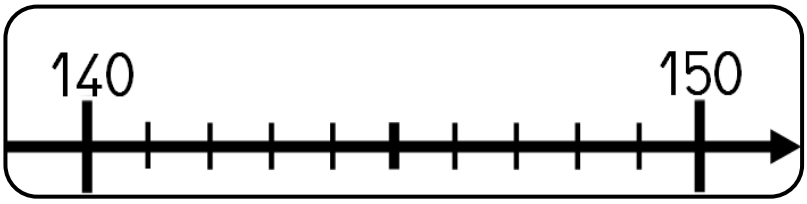

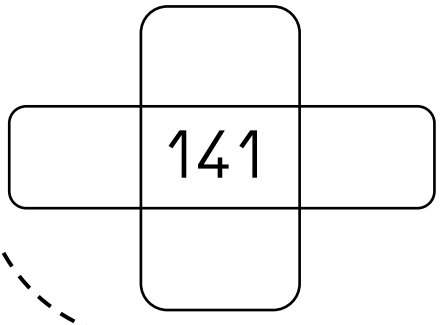

IMPAIR PAIR

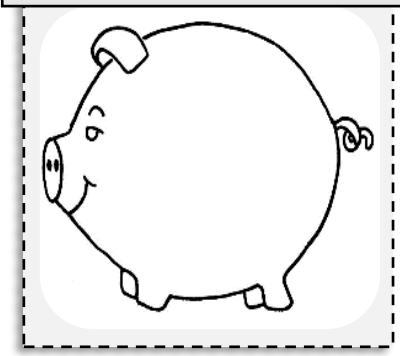

Chaque jour compte

□□□ + □□ + □

_ c	_ d	_ u

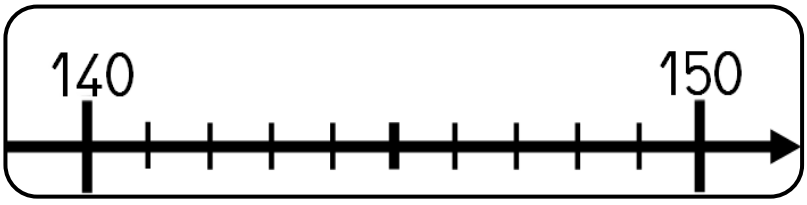

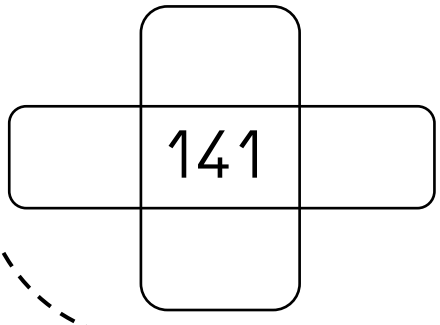

IMPAIR PAIR

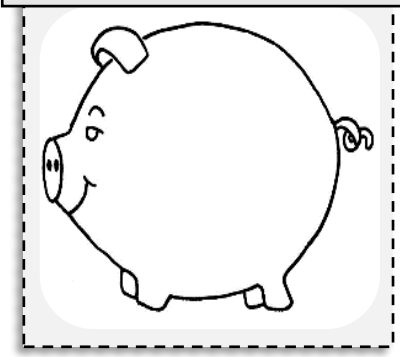

Chaque jour compte

□□□ + □□ + □

_ d	_ u	_ c

140 150

142

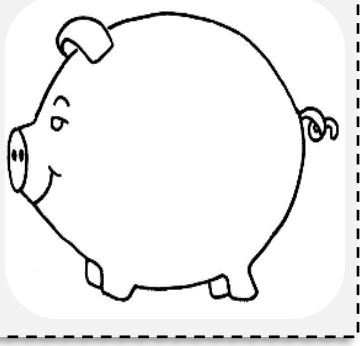

IMPAIR PAIR

Chaque jour compte

□□□ + □□ + □

_ d	_ u	_ c

140 150

142

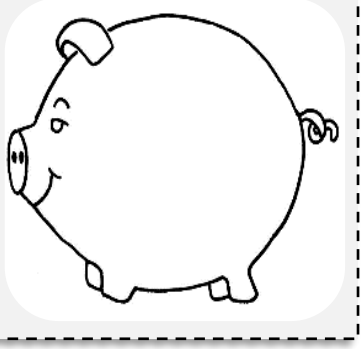

IMPAIR PAIR

Chaque jour compte

□□□ + □□ + □

_ c	_ u	_ d

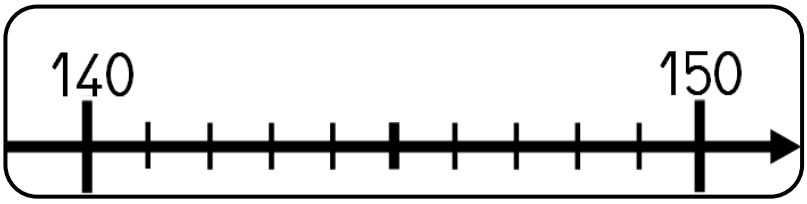

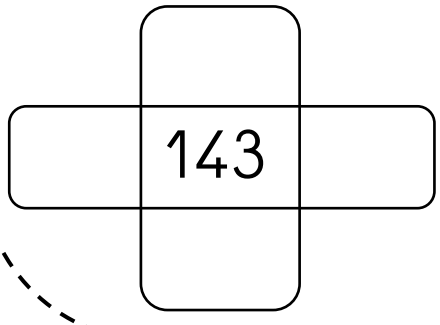

IMPAIR PAIR

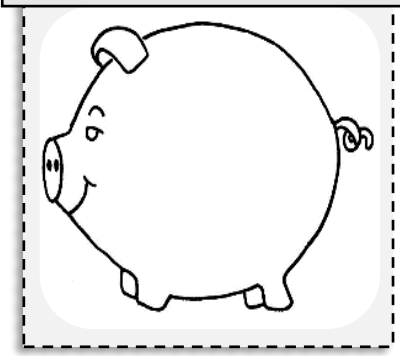

Chaque jour compte

□□□ + □□ + □

_ c	_ u	_ d

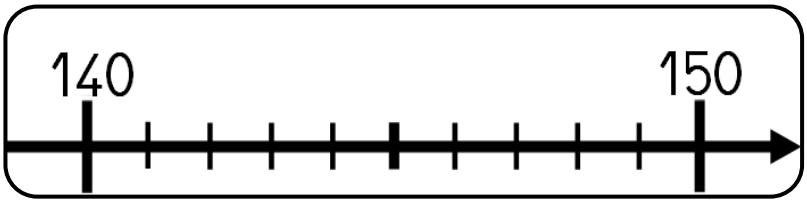

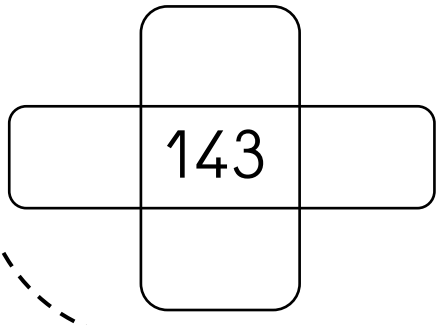

IMPAIR PAIR

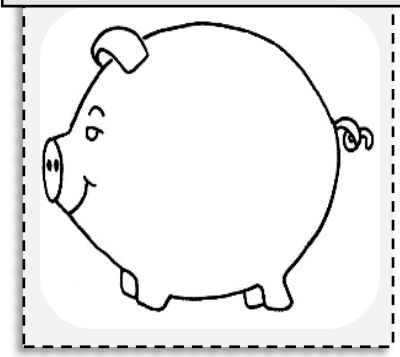

Chaque jour compte

□□□ + □□ + □

_ d	_ u	_ c

140 150

144

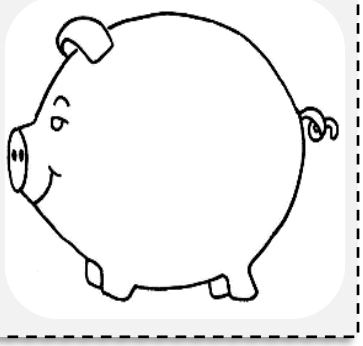

IMPAIR PAIR

Chaque jour compte

□□□ + □□ + □

_ d	_ u	_ c

140 150

144

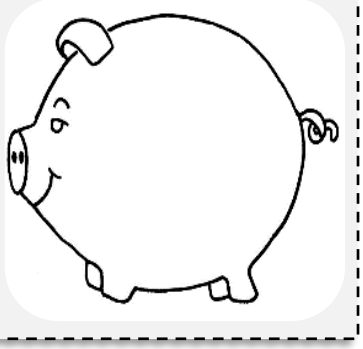

IMPAIR PAIR

Chaque jour compte

□□□ + □□ + □

_ c	_ d	_ u

140 150

145

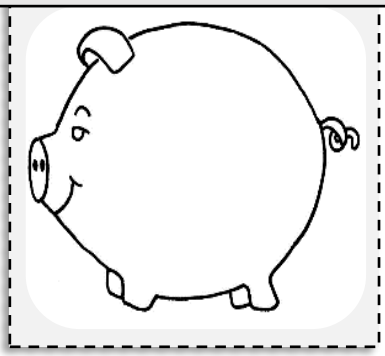

IMPAIR PAIR

Chaque jour compte

□□□ + □□ + □

_ c	_ d	_ u

140 150

145

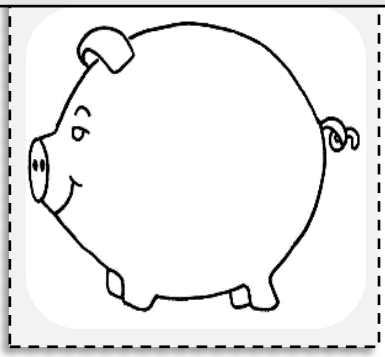

IMPAIR PAIR

Chaque jour compte

□□□ + □□ + □

_ u	_ c	_ d

140 150

146

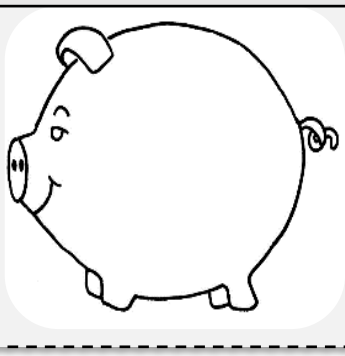

IMPAIR PAIR

Chaque jour compte

□□□ + □□ + □

_ u	_ c	_ d

140 150

146

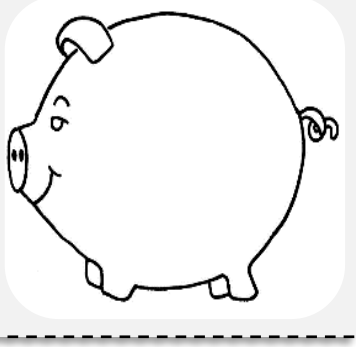

IMPAIR PAIR

Chaque jour compte

□□□ + □□ + □

_ c	_ d	_ u

140 150

147

IMPAIR PAIR

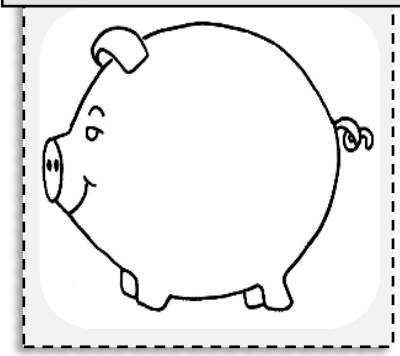

Chaque jour compte

□□□ + □□ + □

_ c	_ d	_ u

140 150

147

IMPAIR PAIR

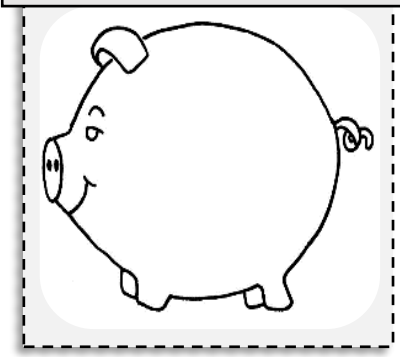

Chaque jour compte

□□□ + □□ + □

_ d	_ c	_ u

140 150

148

IMPAIR PAIR

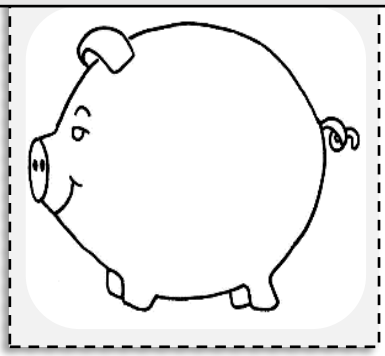

Chaque jour compte

□□□ + □□ + □

_ d	_ c	_ u

140 150

148

IMPAIR PAIR

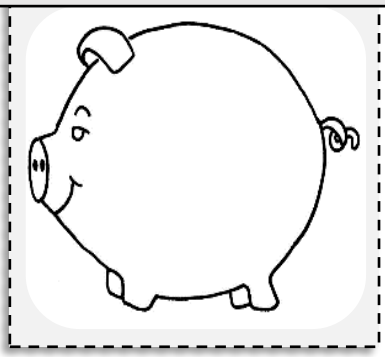

Chaque jour compte

□□□ + □□ + □

_ c	_ u	_ d

140 150

149

IMPAIR PAIR

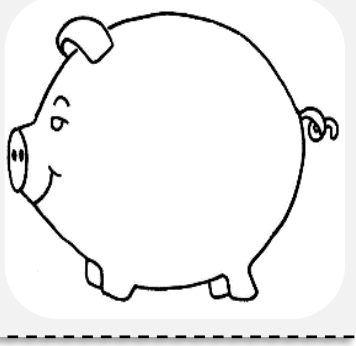

Chaque jour compte

□□□ + □□ + □

_ c	_ u	_ d

140 150

149

IMPAIR PAIR

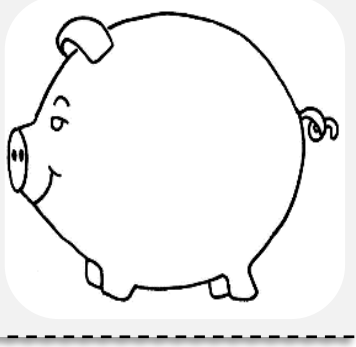

Chaque jour compte

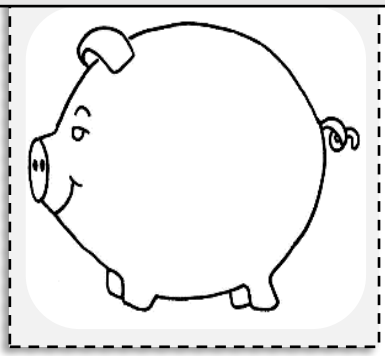

□□□ + □□ + □

_ d	_ u	_ c

140 150

150

IMPAIR PAIR

Chaque jour compte

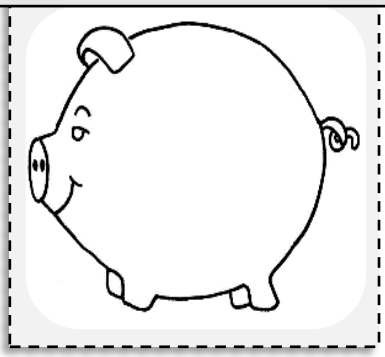

□□□ + □□ + □

_ d	_ u	_ c

140 150

150

IMPAIR PAIR