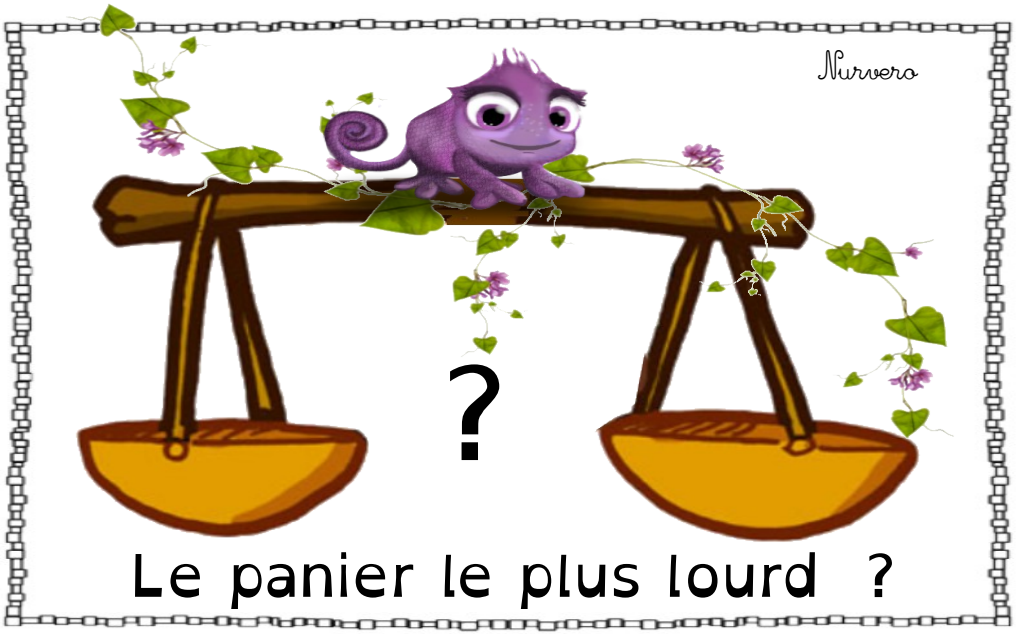
Nurvero

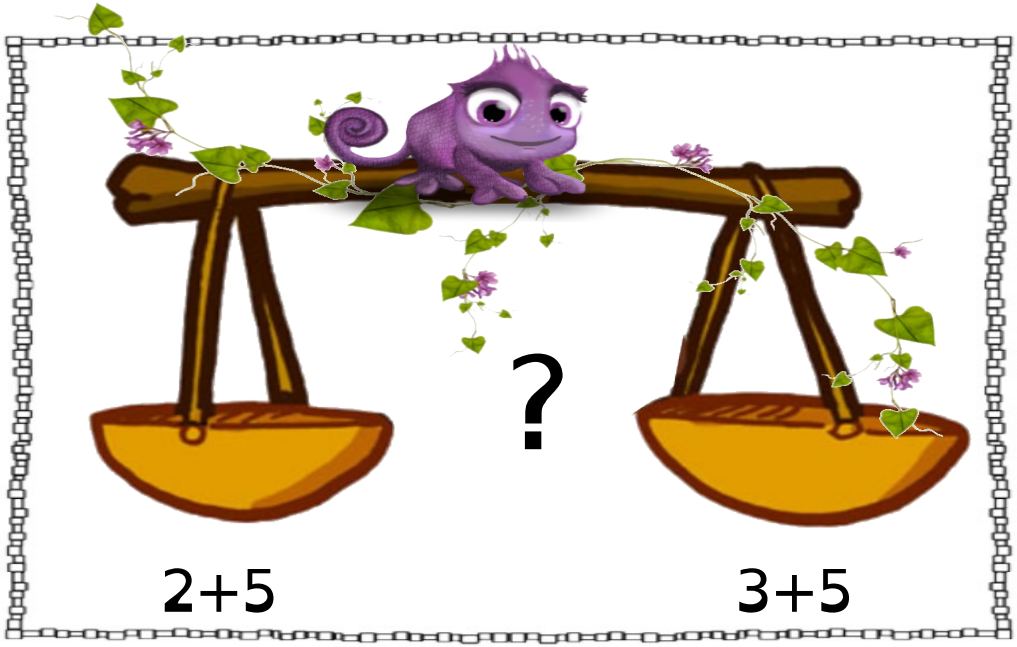

?
Le panier le plus lourd ?

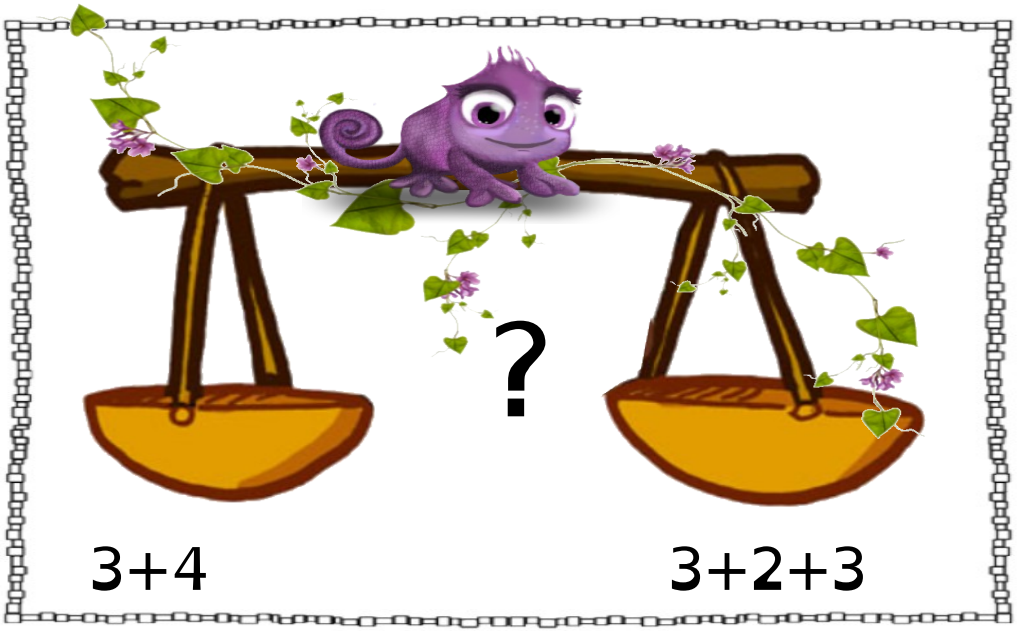

?
2+5
3+5

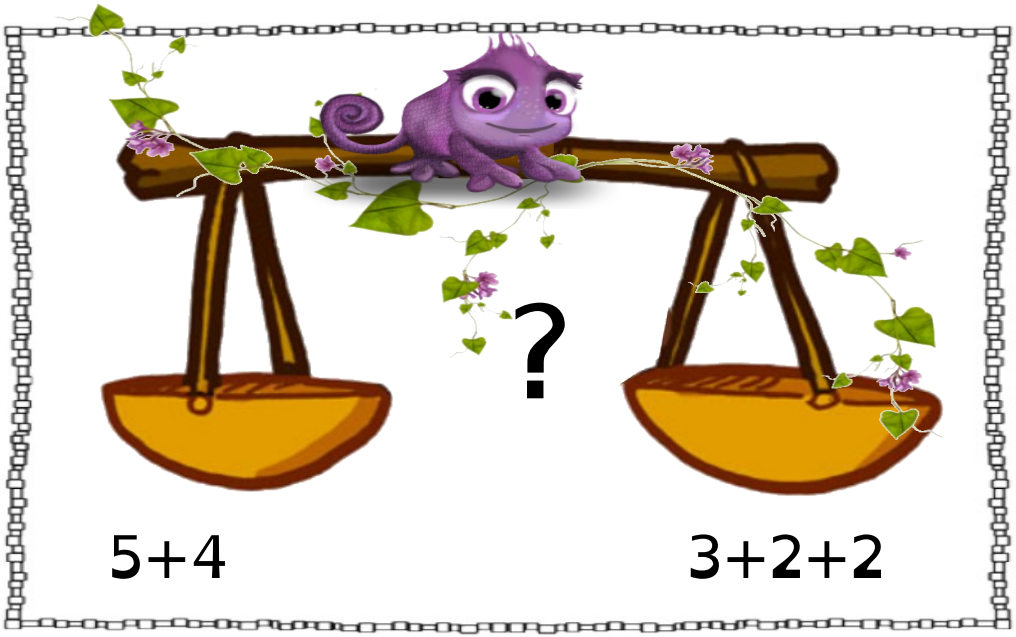

?
3+4
3+2+3

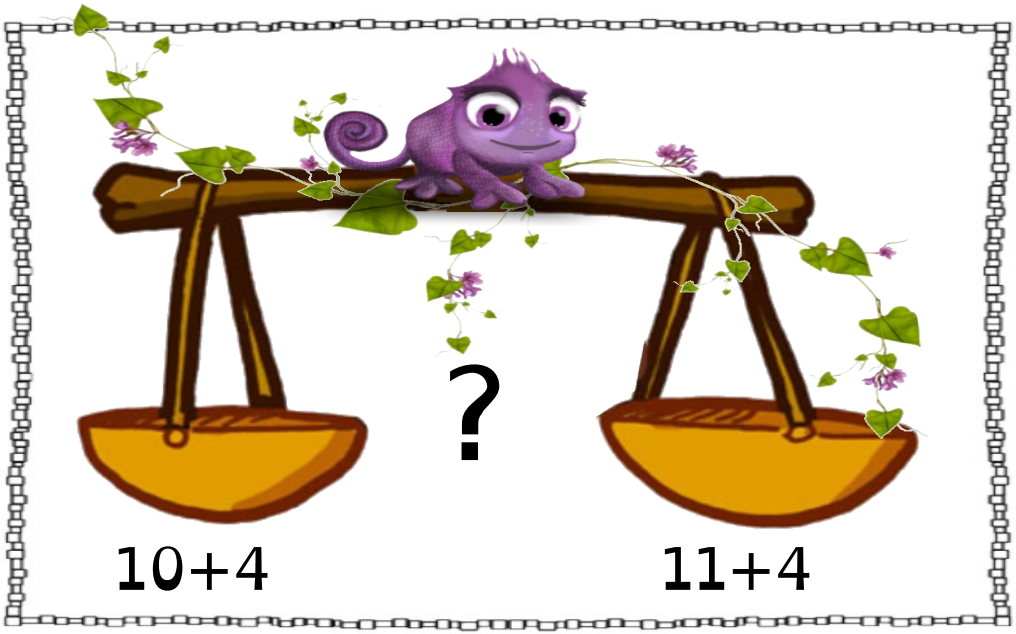

?
5+4
3+2+2

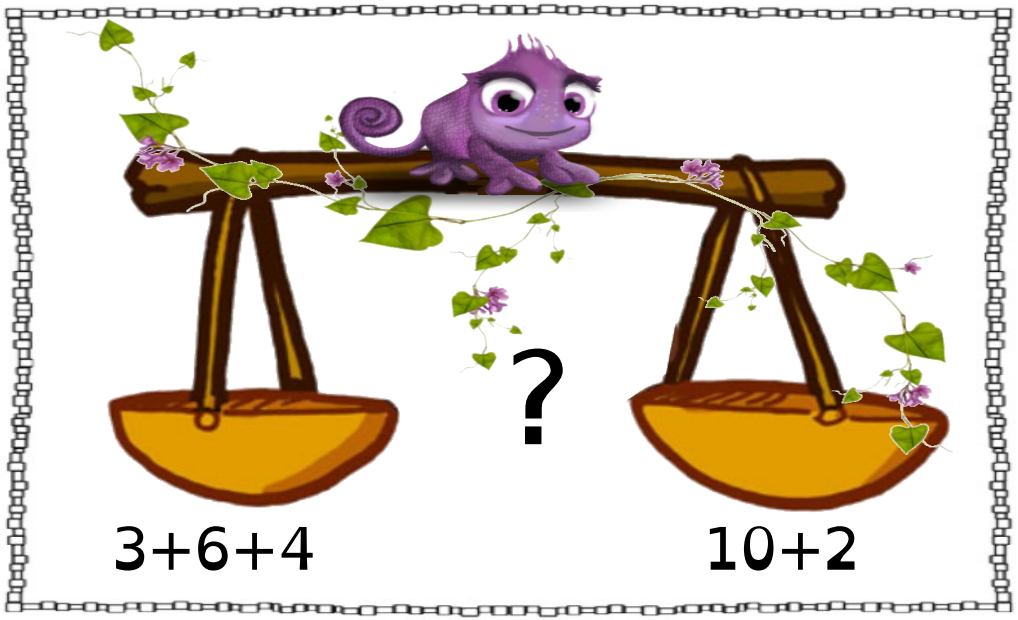

?
10+4
11+4

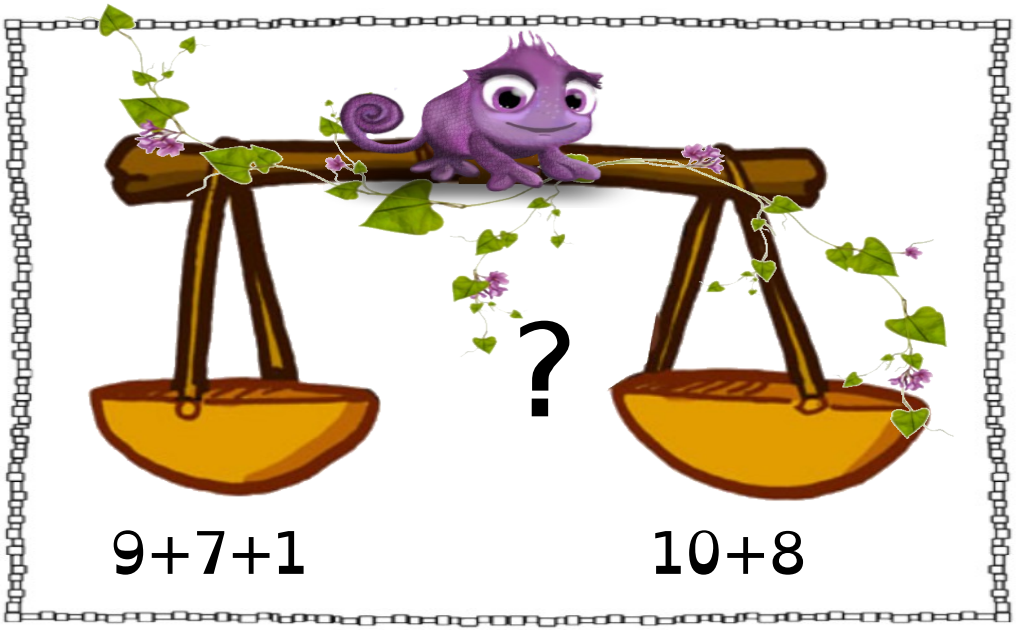

?
3+6+4
10+2

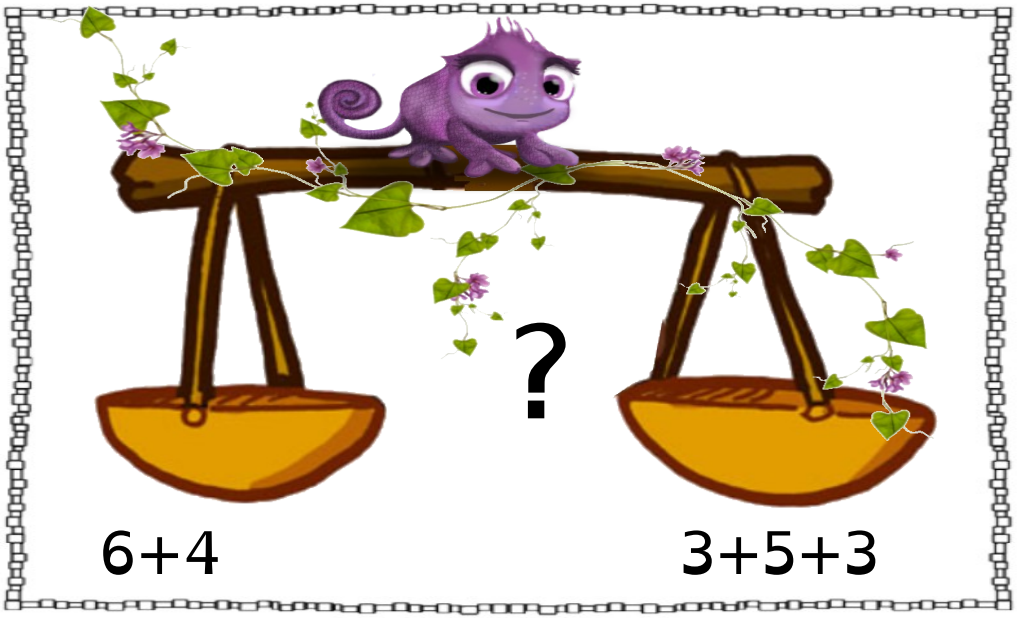

?
9+7+1
10+8

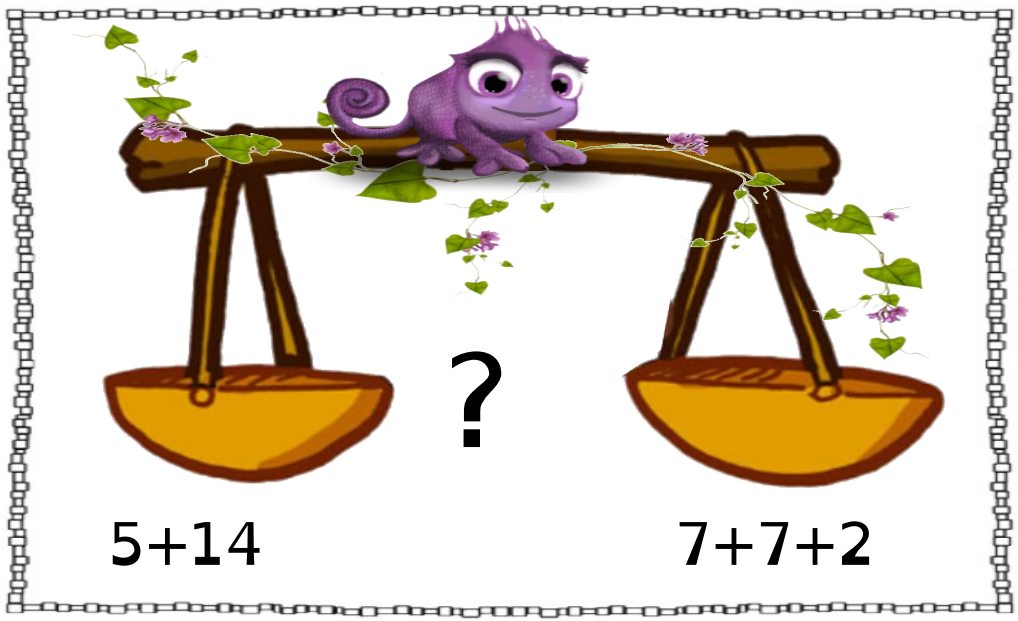

?
6+4
3+5+3

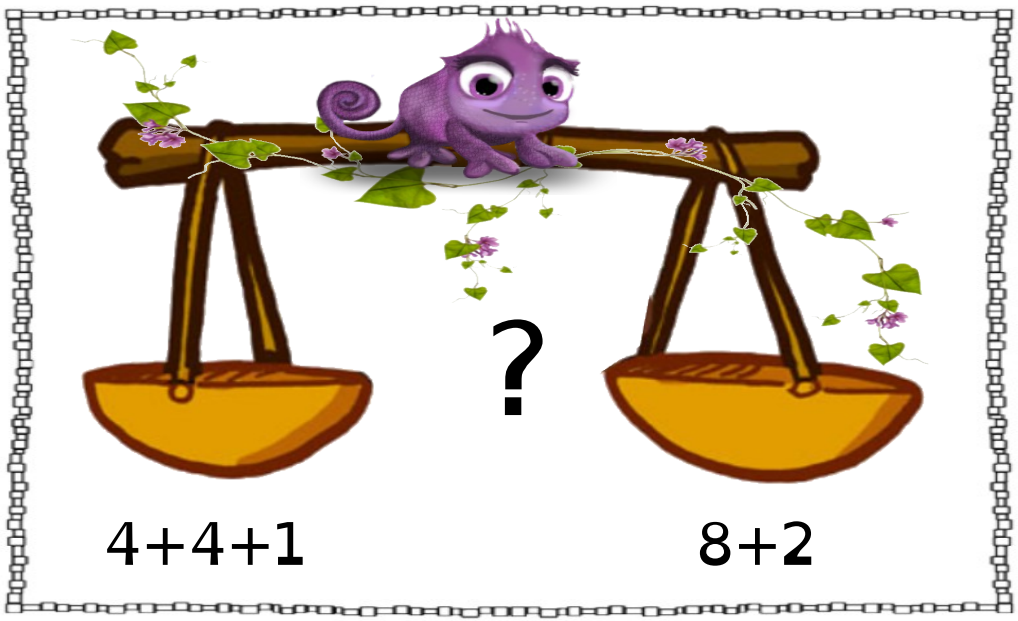

?
5+14
7+7+2

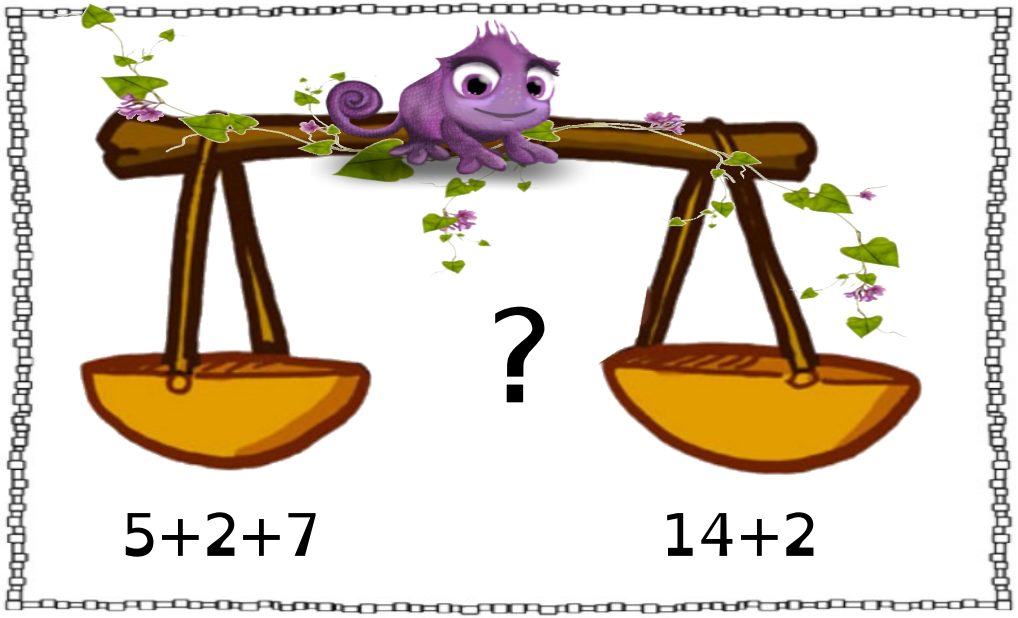

?
4+4+1
8+2

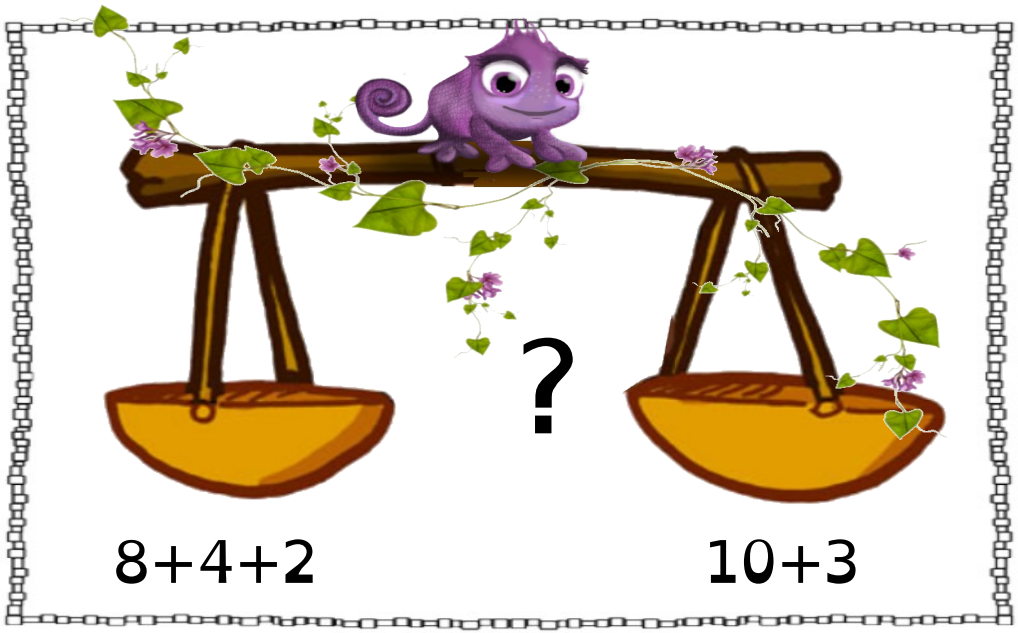

?
5+2+7
14+2

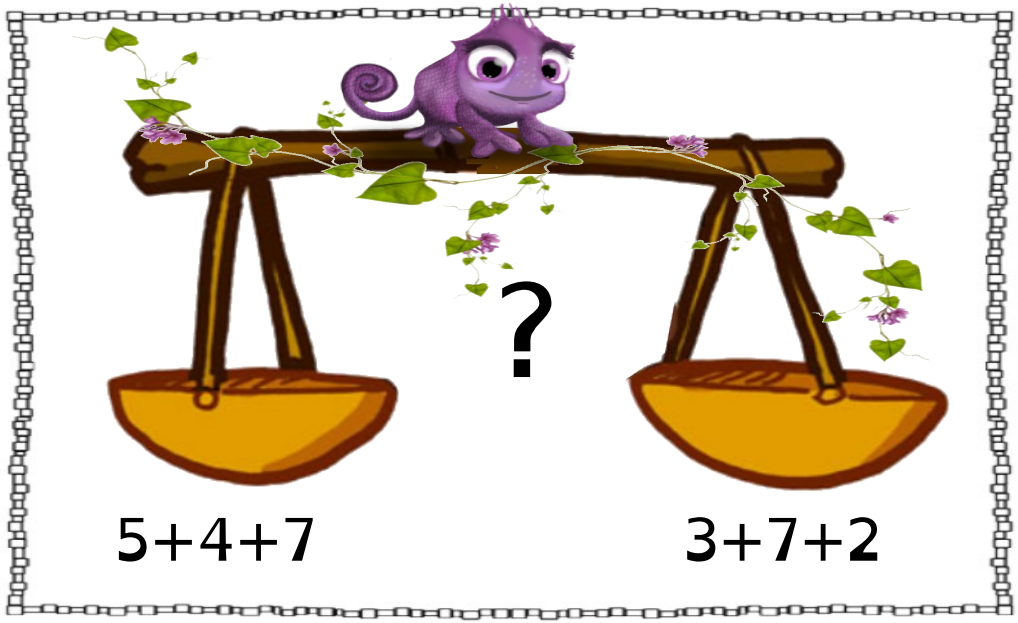

?
8+4+2
10+3

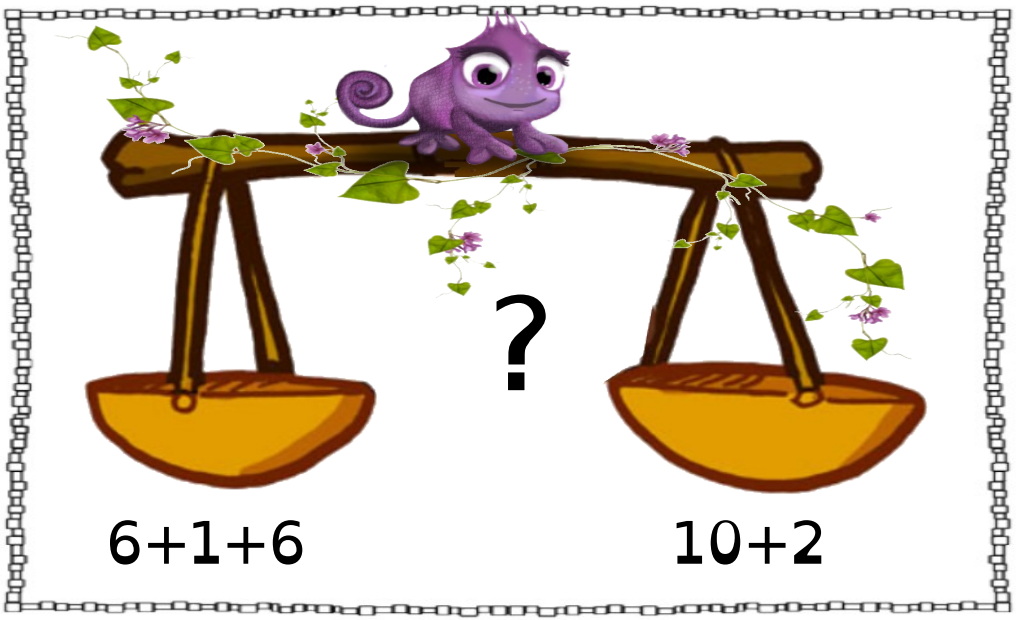

?
5+4+7
3+7+2

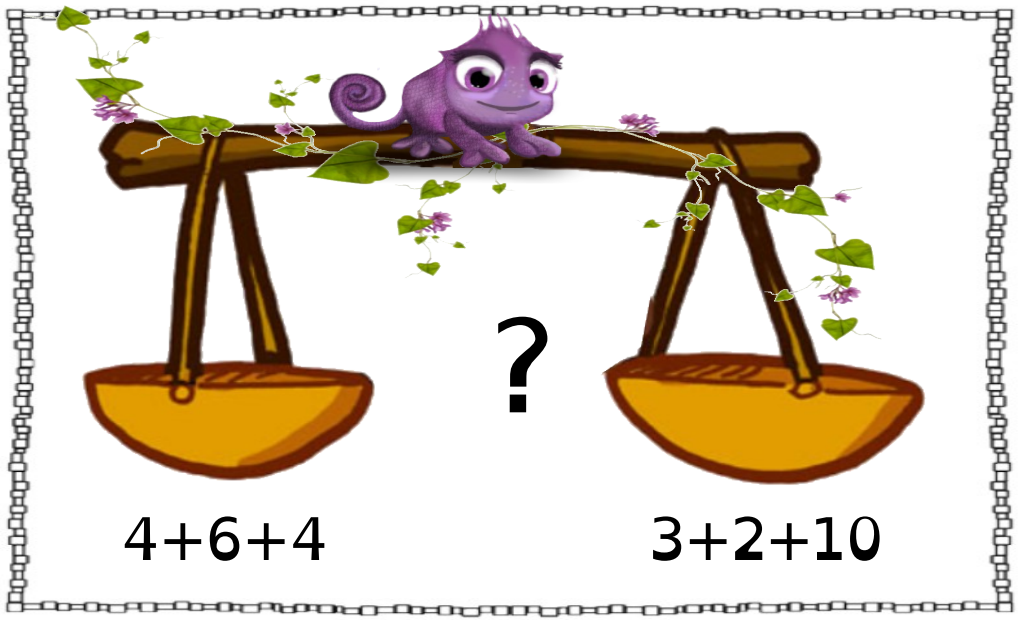

?
6+1+6
10+2

?

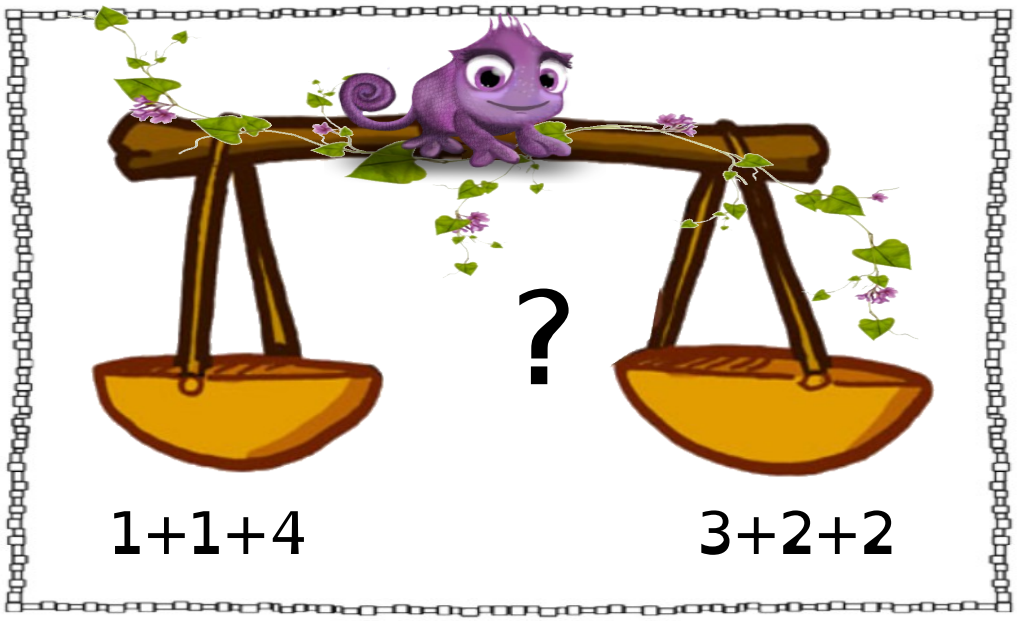

4+6+4
3+2+10

?
1+1+4
3+2+2