
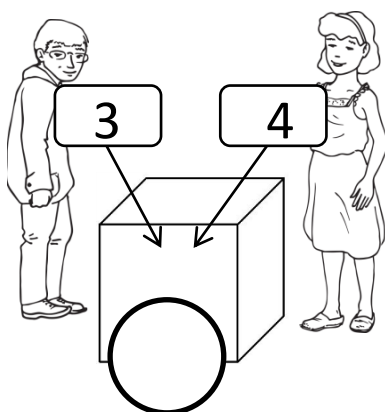




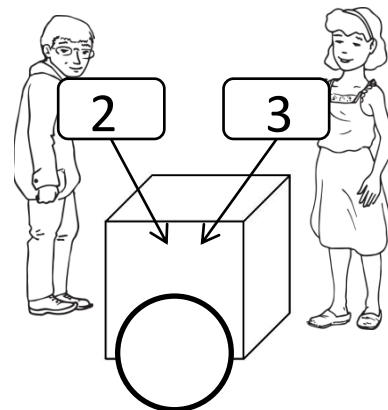
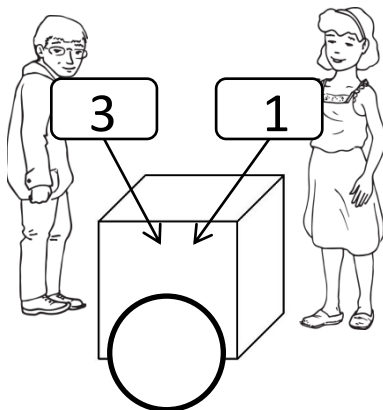






Maths Période 5

Approche des quantités et des nombres

1






1 Ecris le nombre de billes dans la boîte.



Décomposition des nombres en base 5

1

Quand une partie de la boîte est fermée, c'est qu'il y a 5 jetons.
 Ecris le nombre de jetons dans les boîtes.



2

Je m'entraîne à écrire.

6