Géom.7 : Je sais reconnaître et nommer des solides

Observer

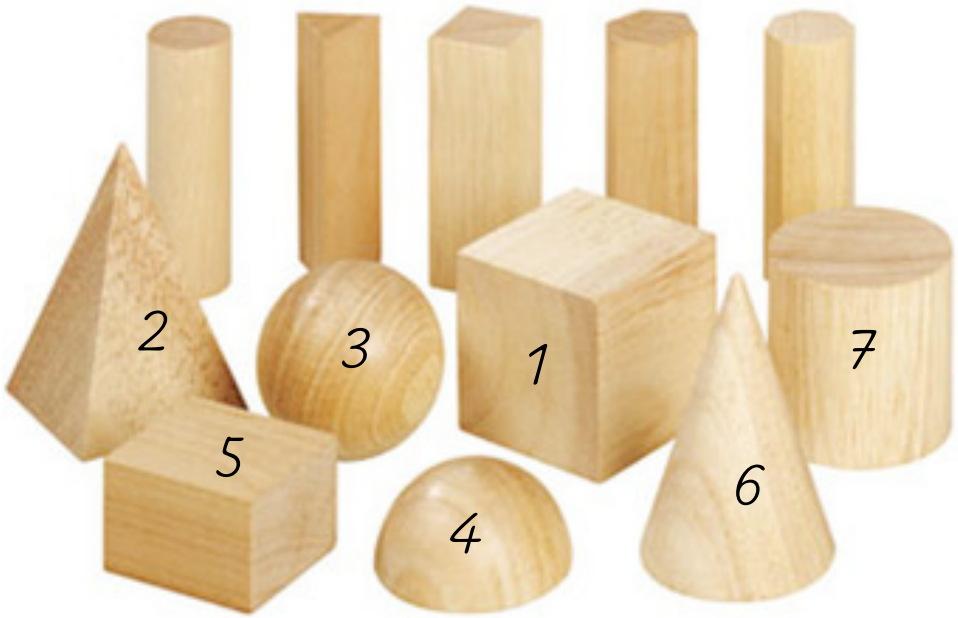

Connais-tu le nom de ces solides en bois ?

Géom.7 : Je sais reconnaître et nommer des solides

Retenir

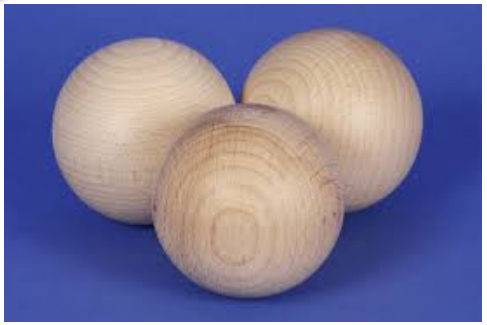

SPHÈRE

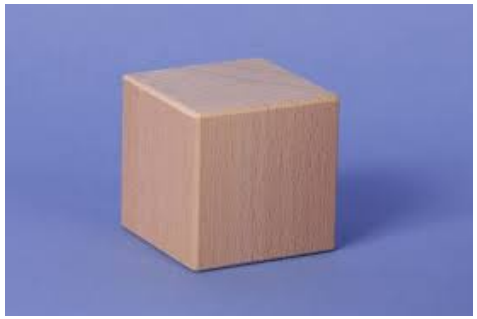

CUBE

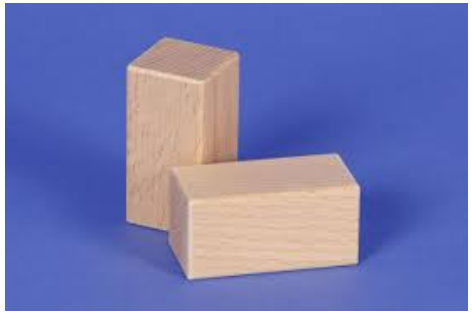

PAVÉ

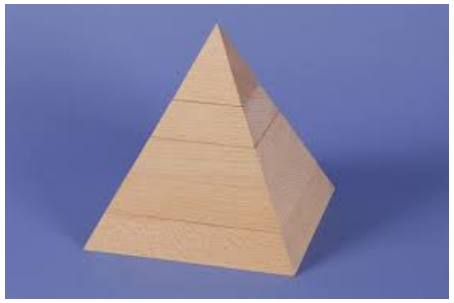

PYRAMIDE

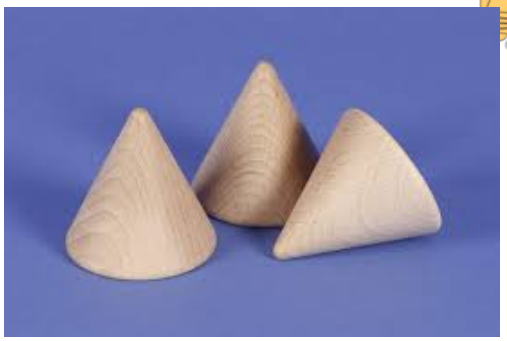

CÔNE

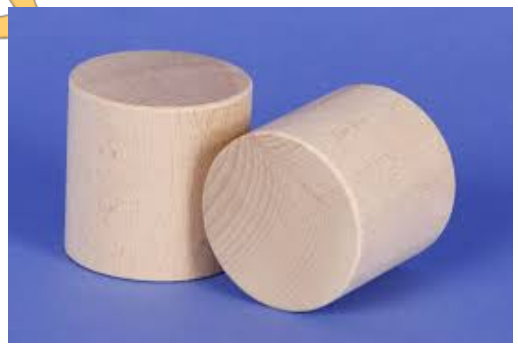

CYLINDRE

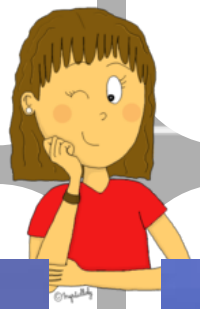

http://lecartabledeseverine.fr

Retenir

Géom.7 : Je sais reconnaître et nommer des solides

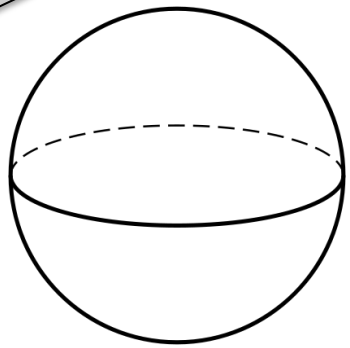

SPHÈRE

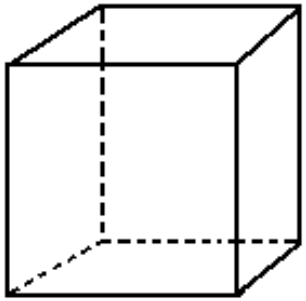

CUBE

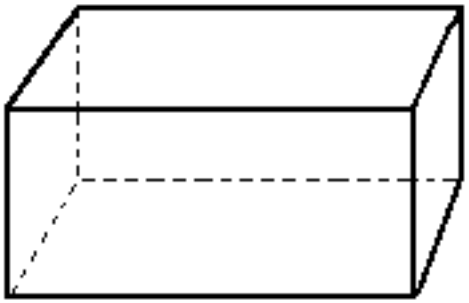

PAVÉ

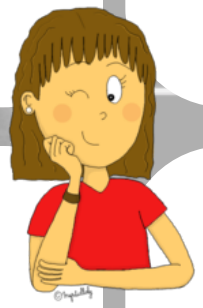

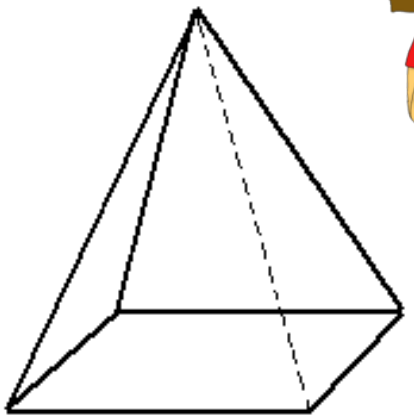

PYRAMIDE

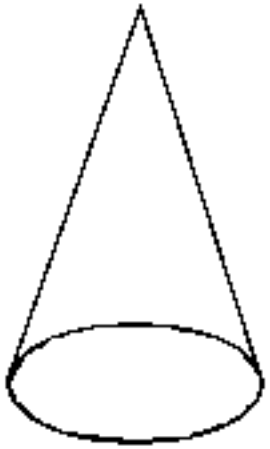

CÔNE

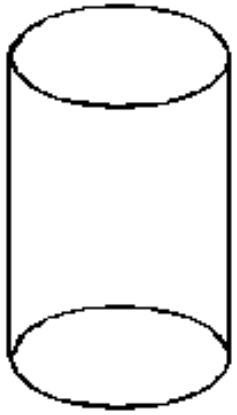

CYLINDRE

http://lecartabledeseverine.fr

S'exercer

Géom.7 : Je sais reconnaître et nommer des solides

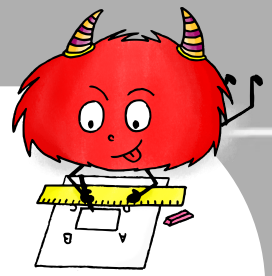

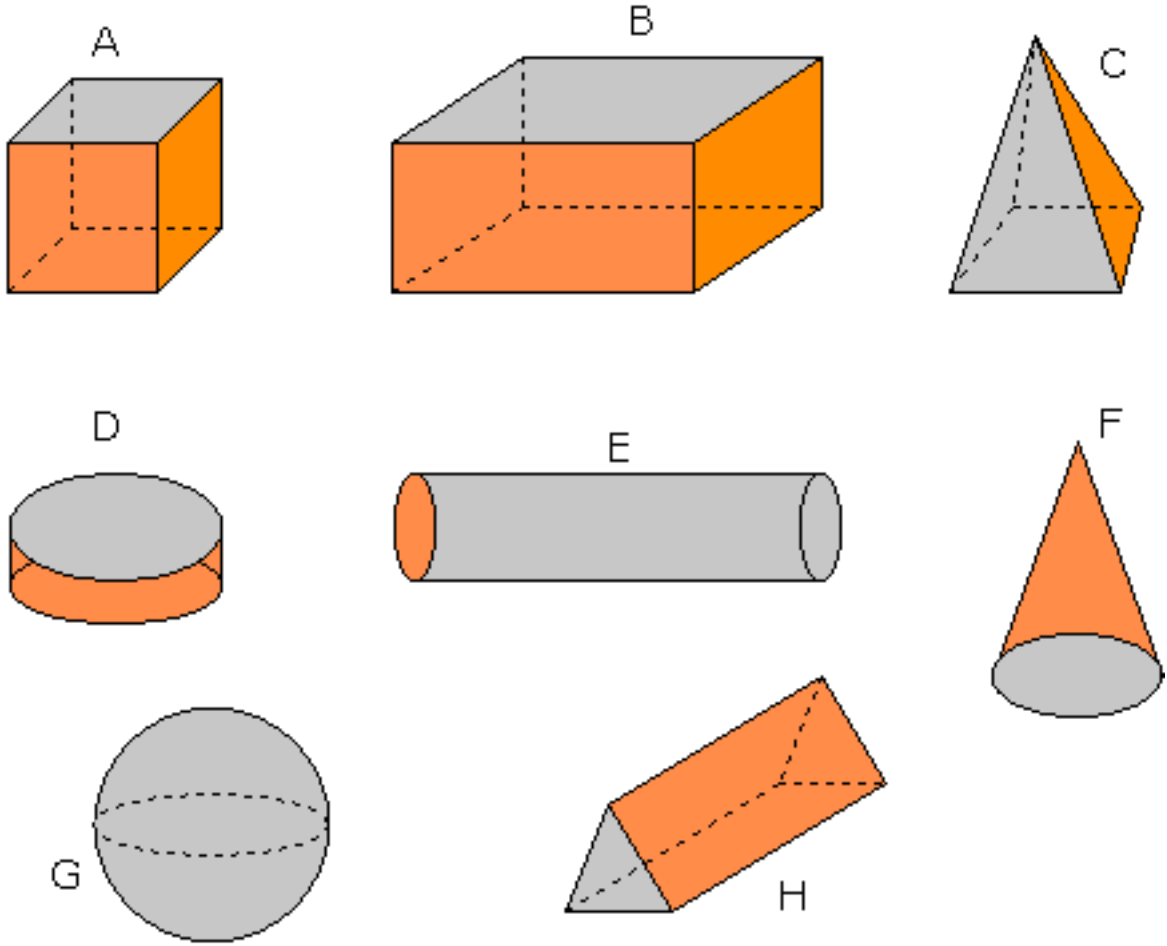

Donne le nom de ces solides :

A : _____

B : _____

C : _____

D : _____

E : _____

F : _____

G : _____

H : _____

S'exercer

Géom.7 : Je sais reconnaître et nommer des solides

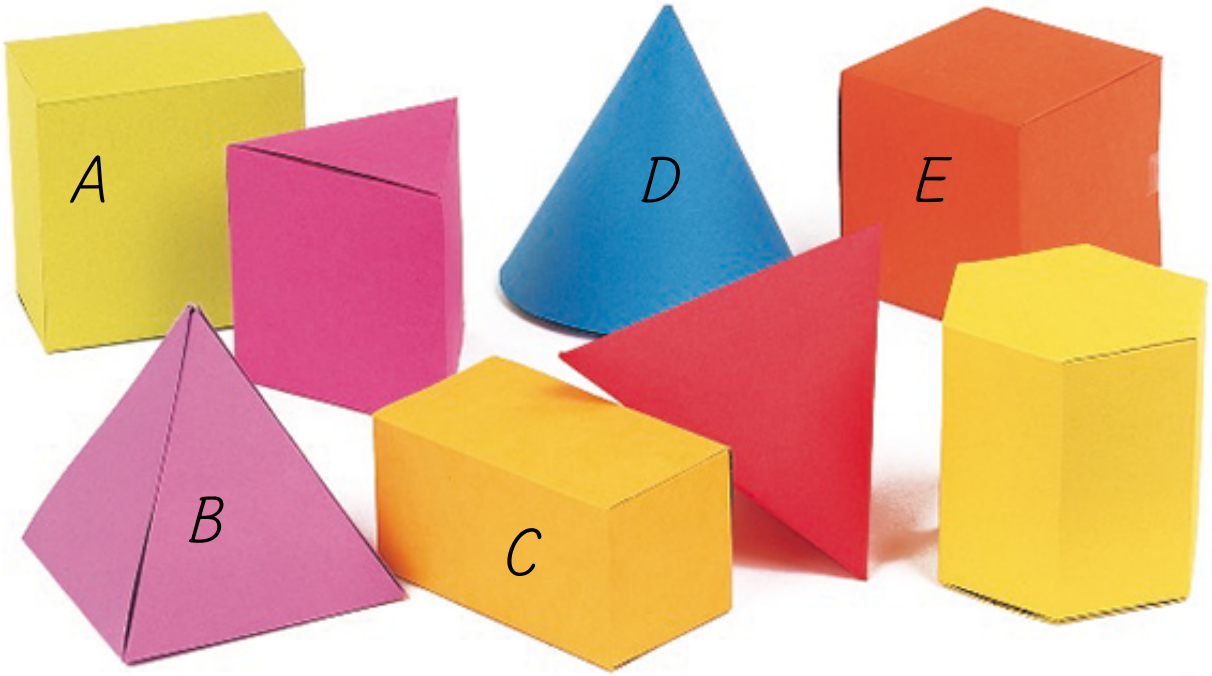

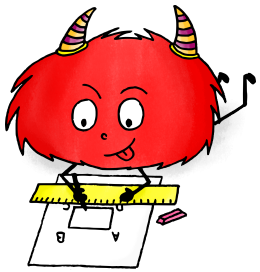

Donne le nom de ces solides fabriqués en papier :

A : _____

B : _____

C : _____

D : _____

E : _____

S'évaluer

Géom.7 : Je sais reconnaître et nommer des solides

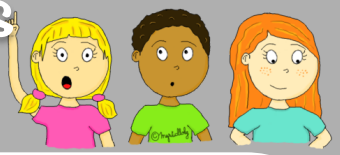

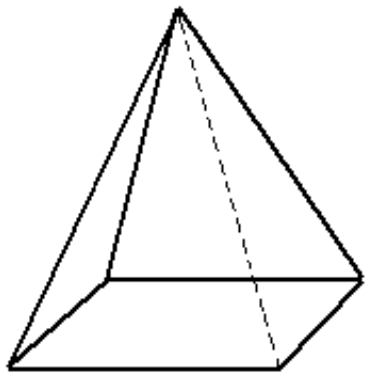

_____

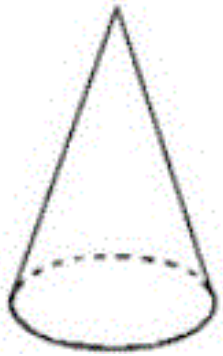

_____

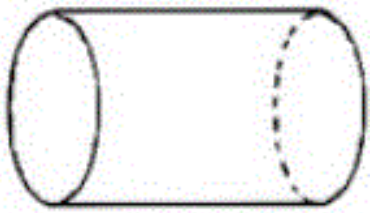

_____

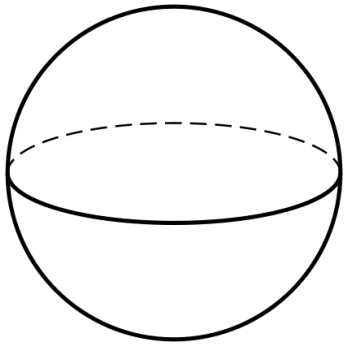

_____

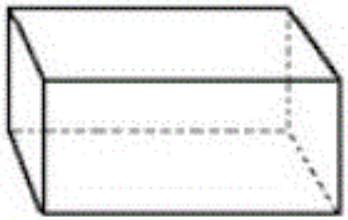

_____

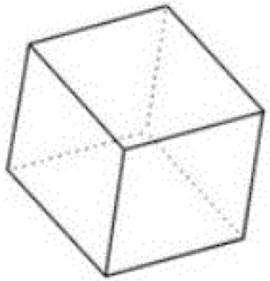

_____

S'évaluer

Géom.7 : Je sais reconnaître et nommer des solides

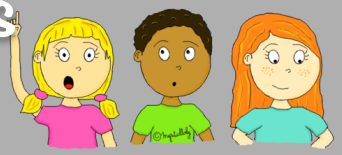

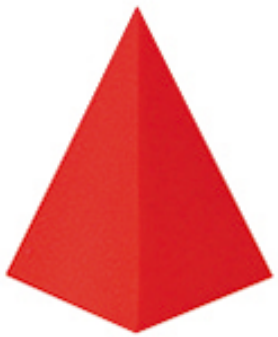

_____

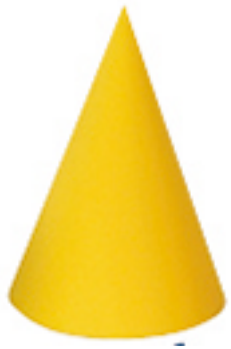

_____

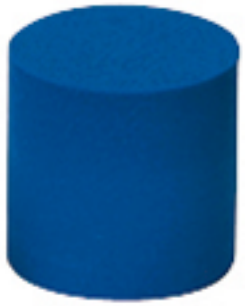

_____

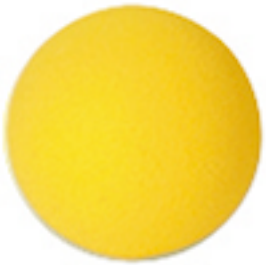

_____

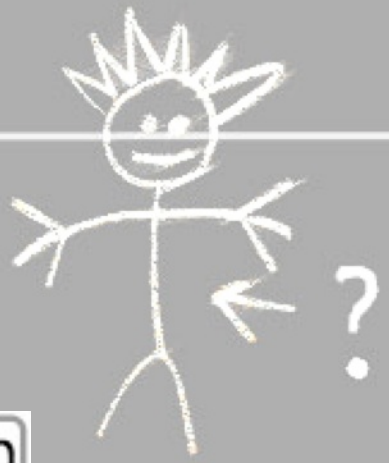

..../ 10