Evaluation

Prénom : ..... Date : .....

Note :

Evaluation : mathématiques

1.

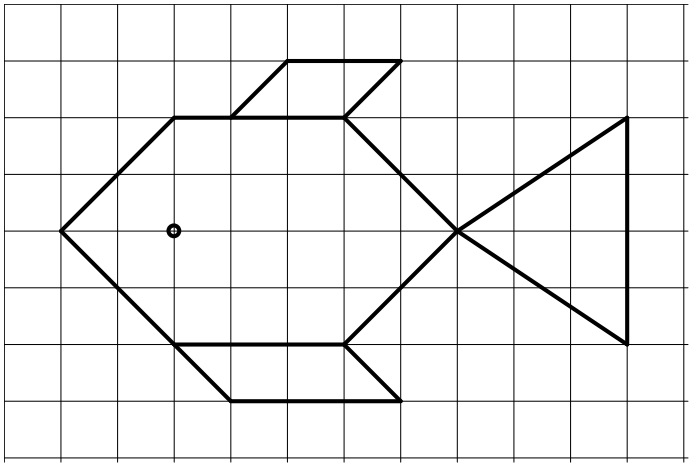

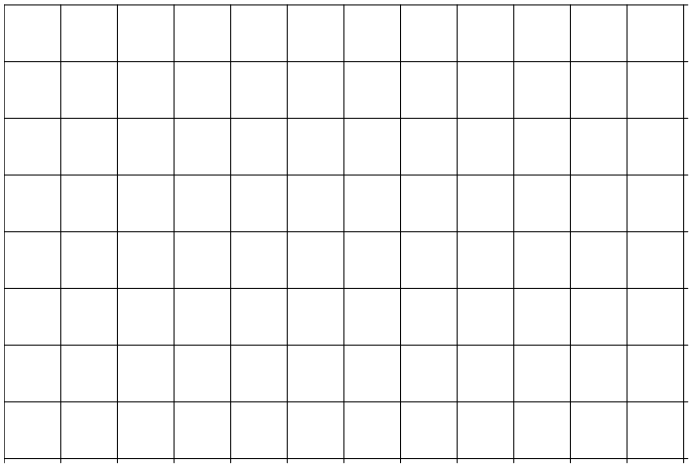

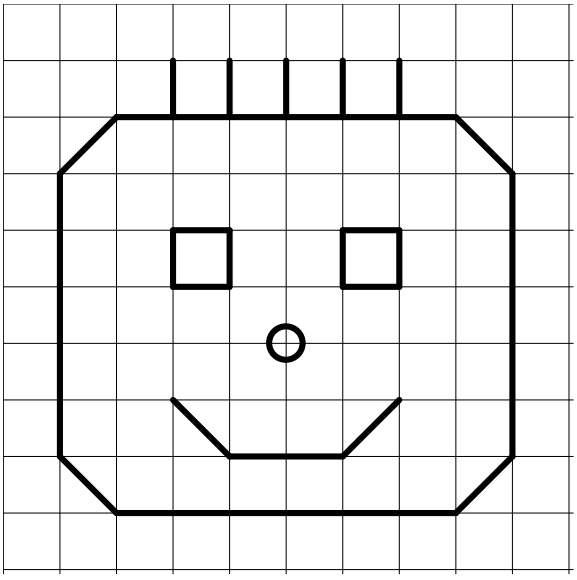

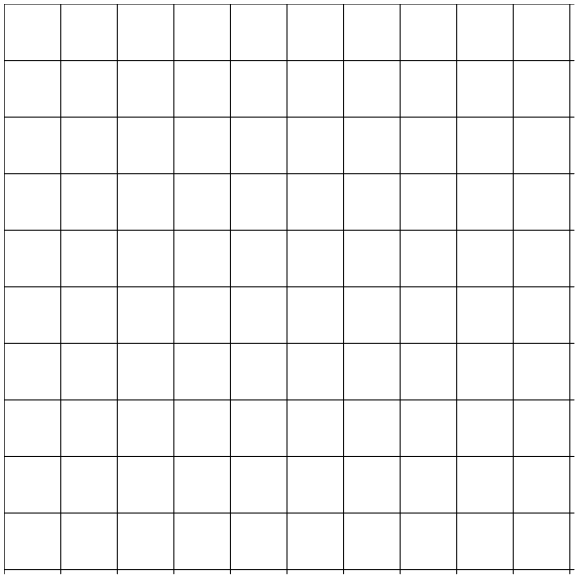

Reproduis ces figures dans les quadrillages de droite.

2. Complète :

1 m = ... cm

700 cm = ... m

1 km = ... m

15 m = ... cm

45 mm = ... cm ..... mm

50 mm = ... cm ..... mm

3 m 75 cm = ... cm + ... cm = ... cm

6 m 87 cm = ... cm + ... cm = ... cm

589 cm = ... m ..... cm

859 cm = ... m .....cm