Prénom:…… Date:……..

MATHÉMATIQUES

Mesure: compter les centimes pour faire des euros.

Entoure les pièces pour faire des paquets de 100centimes, puis écris la somme en euros et en centimes d'euros.

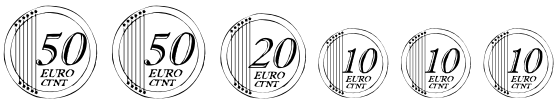

……€……c

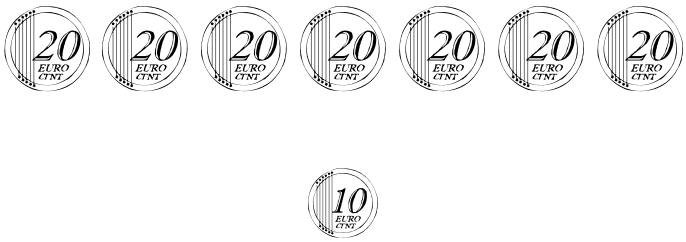

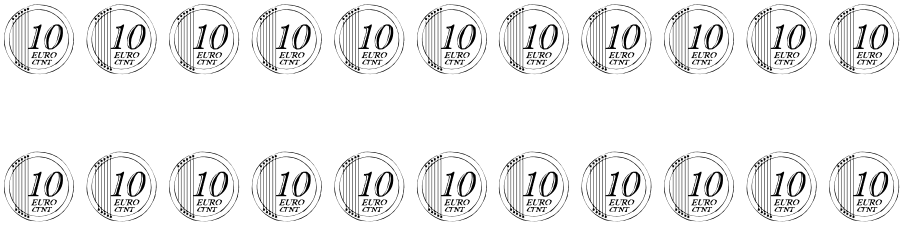

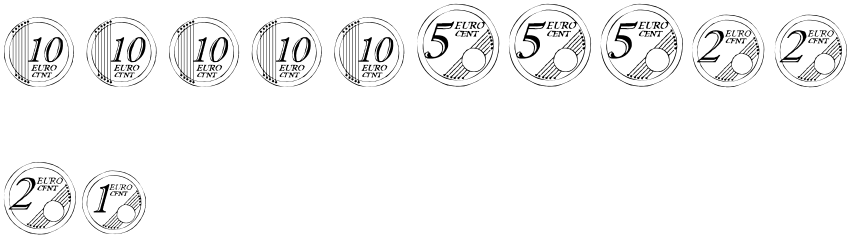

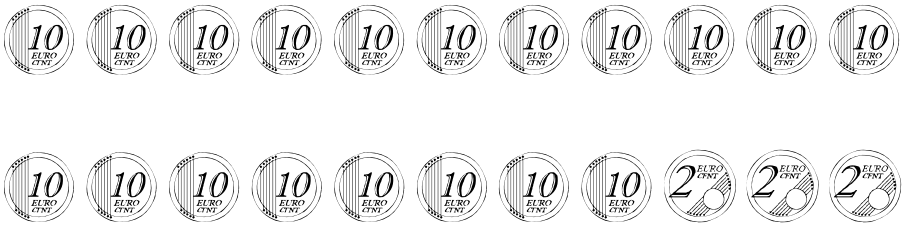

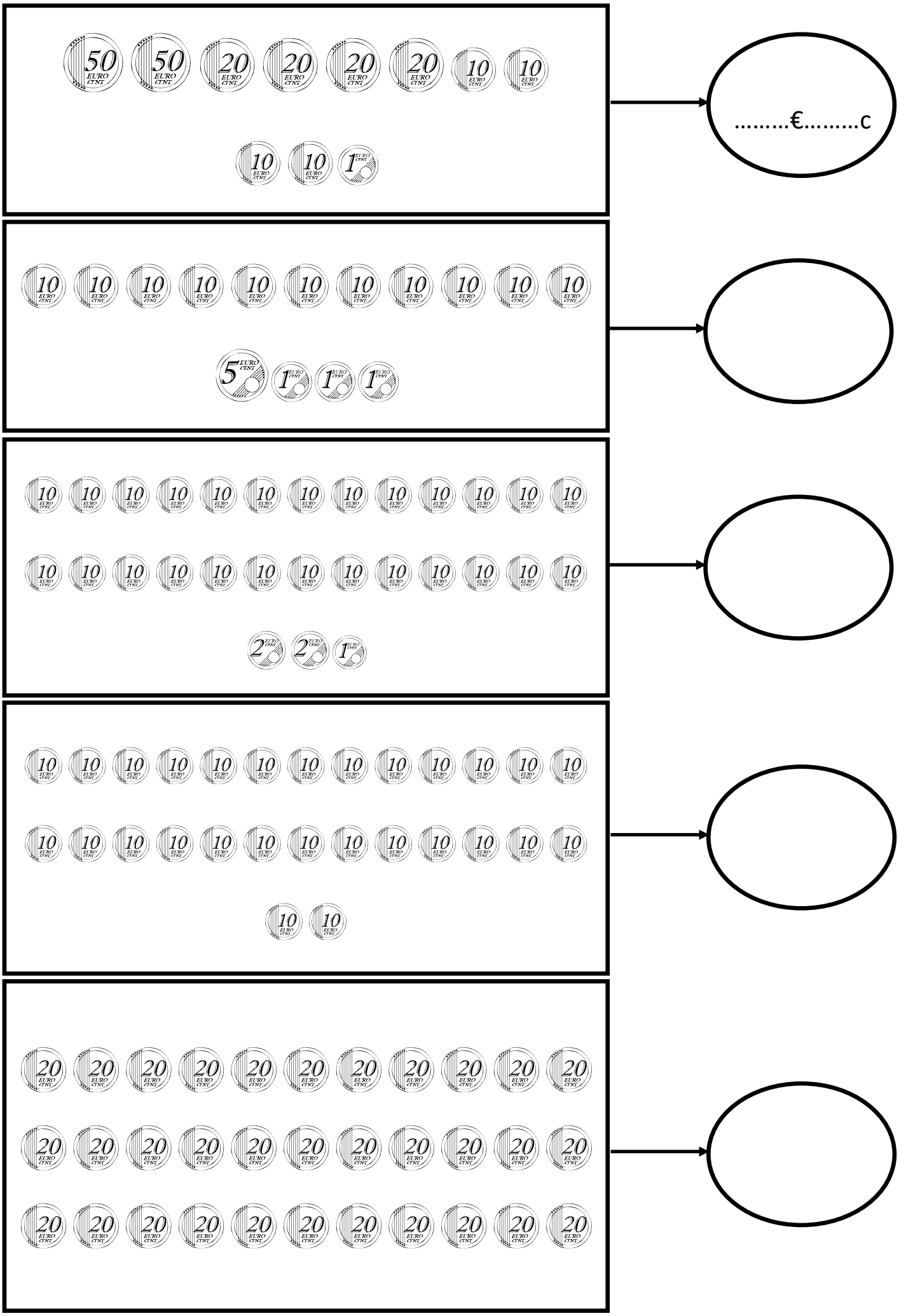
.....€.....c

Prénom:…… Date:……

MATHÉMATIQUES

Mesure: faire l'appoint pour rendre la monnaie.

Dessine les pièces qui manquent pour faire la somme écrite dans la bulle.

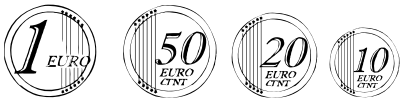

3€

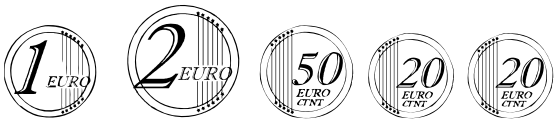

5€

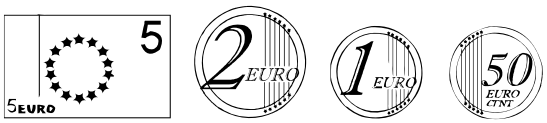

10€

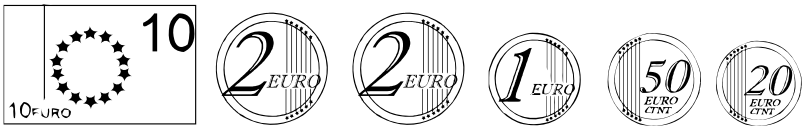

20€

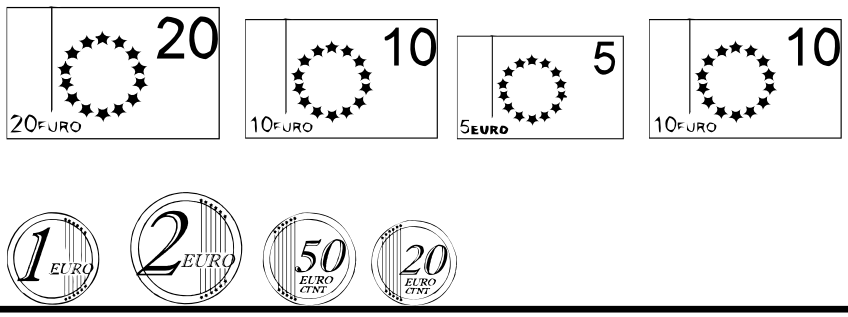

50€

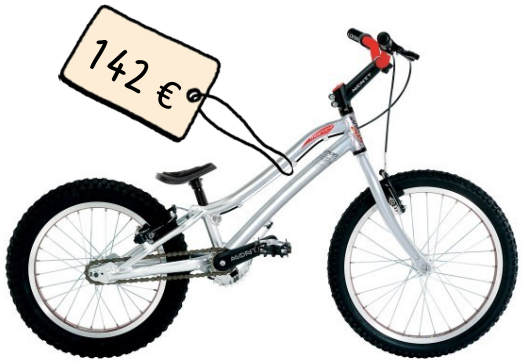

Calcule la monnaie qui doit être rendue dans chaque cas: (tu peux dessiner les billets et les pièces pour t'aider).

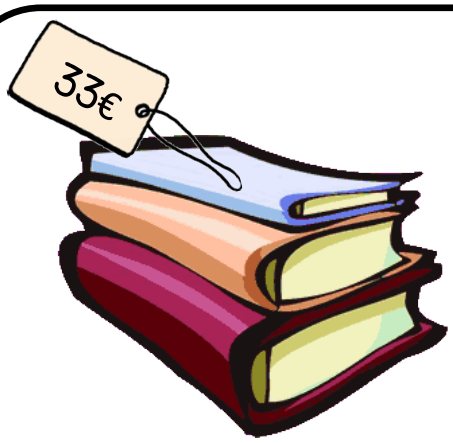

Pierre achète un vélo. Il donne 200 €.Combien va lui redonner le marchand?

……

……

……

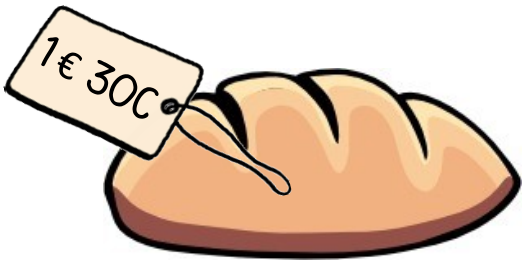

Léa achète des livres. Elle donne 50 €.Combien va lui redonner le marchand?

……

……

……

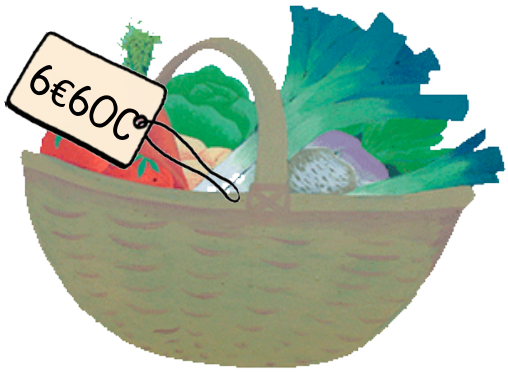

Papa achète un pain. Il donne un billet de 5 euros à la boulangère. Combien lui rend-elle?

……

……

……

Papy achète des légumes au marché. Il donne un billet de 10 €.Combien lui rend-on?

……

……

……