								...../...../.....	**Nombres**
lundi	mardi	mercredi	jeudi	vendredi	samedi	dimanche	**Fiche n°15 b**		

1 Fais des paquets de 10 puis complète le tableau

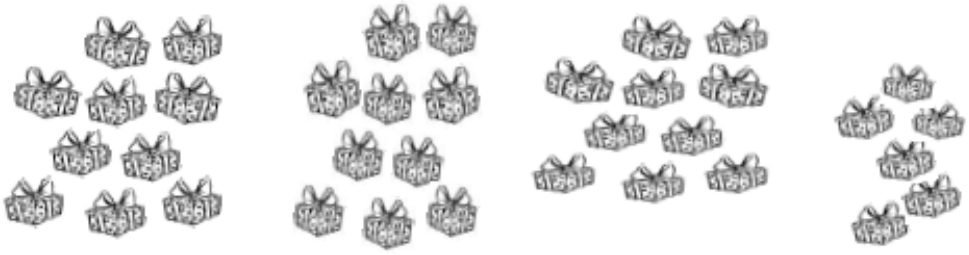

d	u

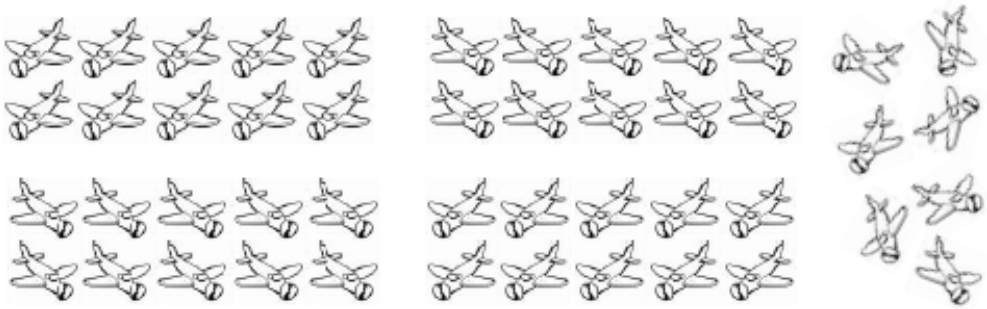

d	u

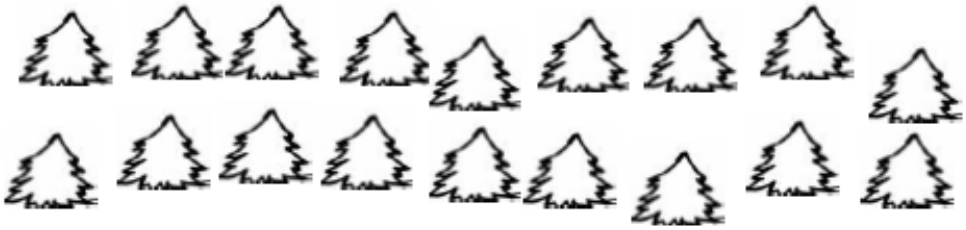

d	u

2 Colorie les dizaines et les unités

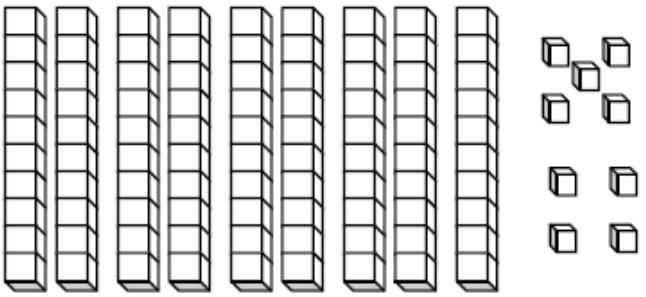

19

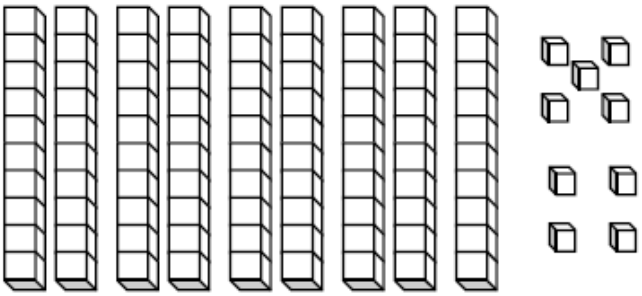

25

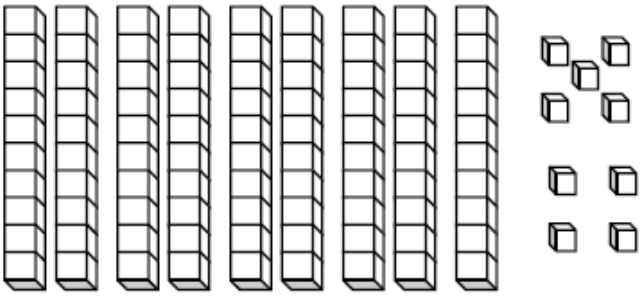

48

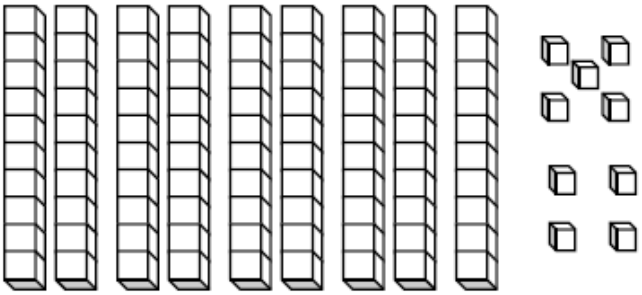

31

3 Complète comme dans l'exemple

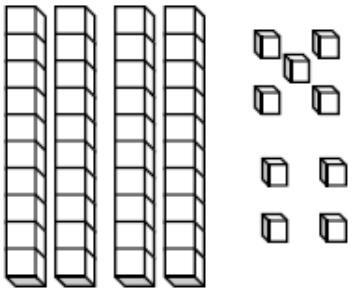

d	u
4	9

4 dizaines 9 unités

10 + 10 + 10 + 10 + 9 = 49

Il y a 49 cubes

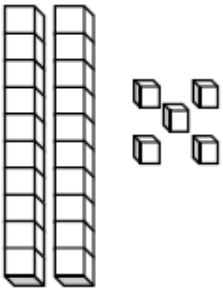

d	u

..... dizaines .....unités

..... + ... + ... = ...

Il y a …… cubes

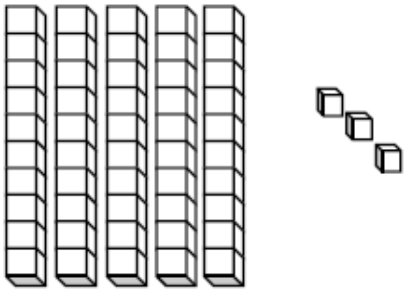

d	u

..... dizaines .....unités

.....+.....+.....+.....+.....+..... = ...

Il y a …… cubes

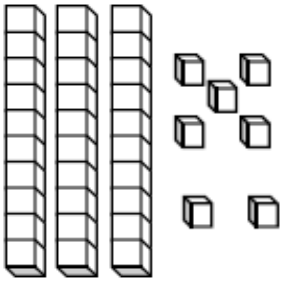

d	u

..... dizaines .....unités

..... = ...

Il y a …… cubes

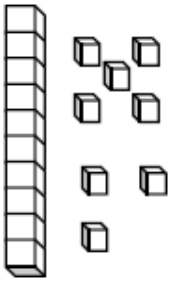

d	u

..... dizaines .....unités

..... = ...

Il y a …… cubes