2

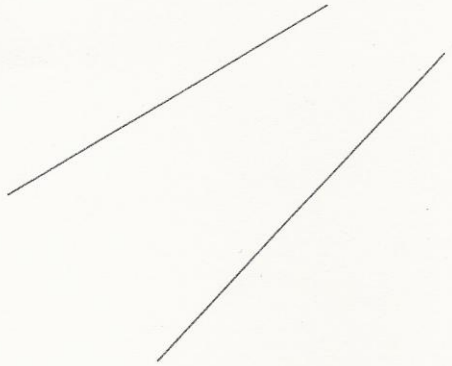

Figure 1

Quelles sont les figures où les droites sont parallèles ?

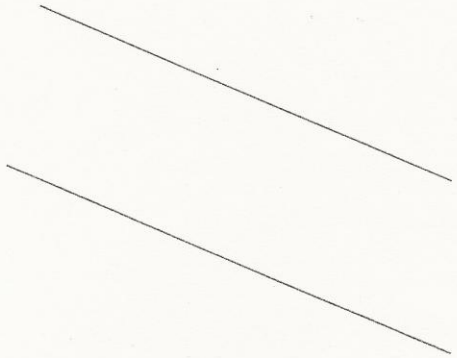

Figure 2

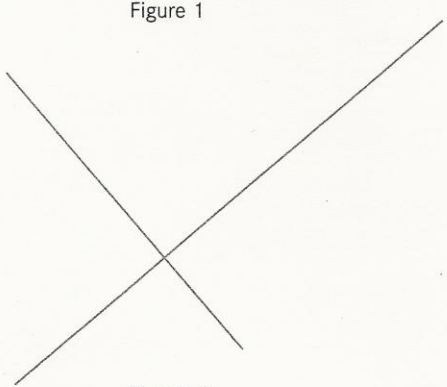

Figure 3

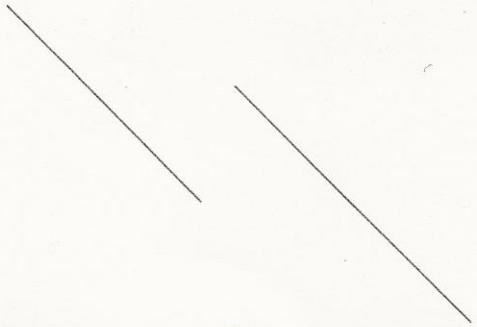

Figure 4

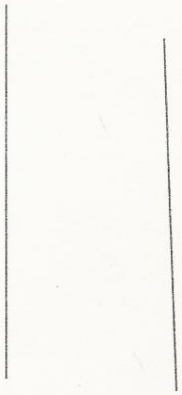

Figure 5

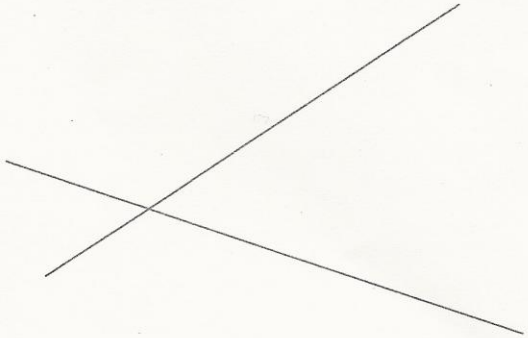

Figure 6

6

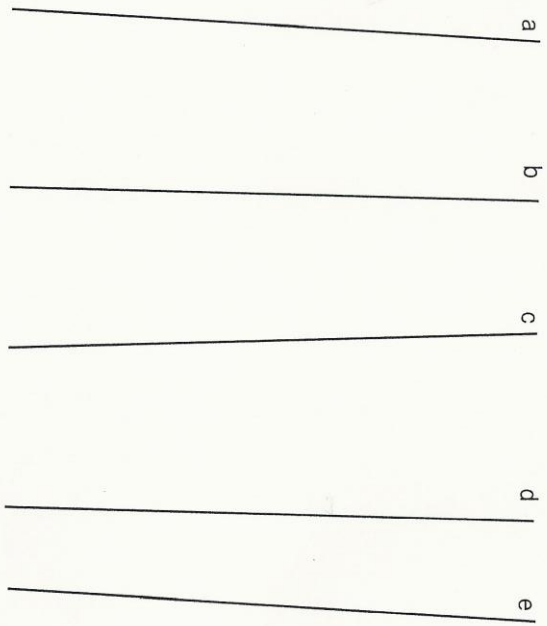

Quelles sont les droites qui sont parallèles ?
Vérifie avec tes instruments.