Maths Période 2
Le nombre 5

1

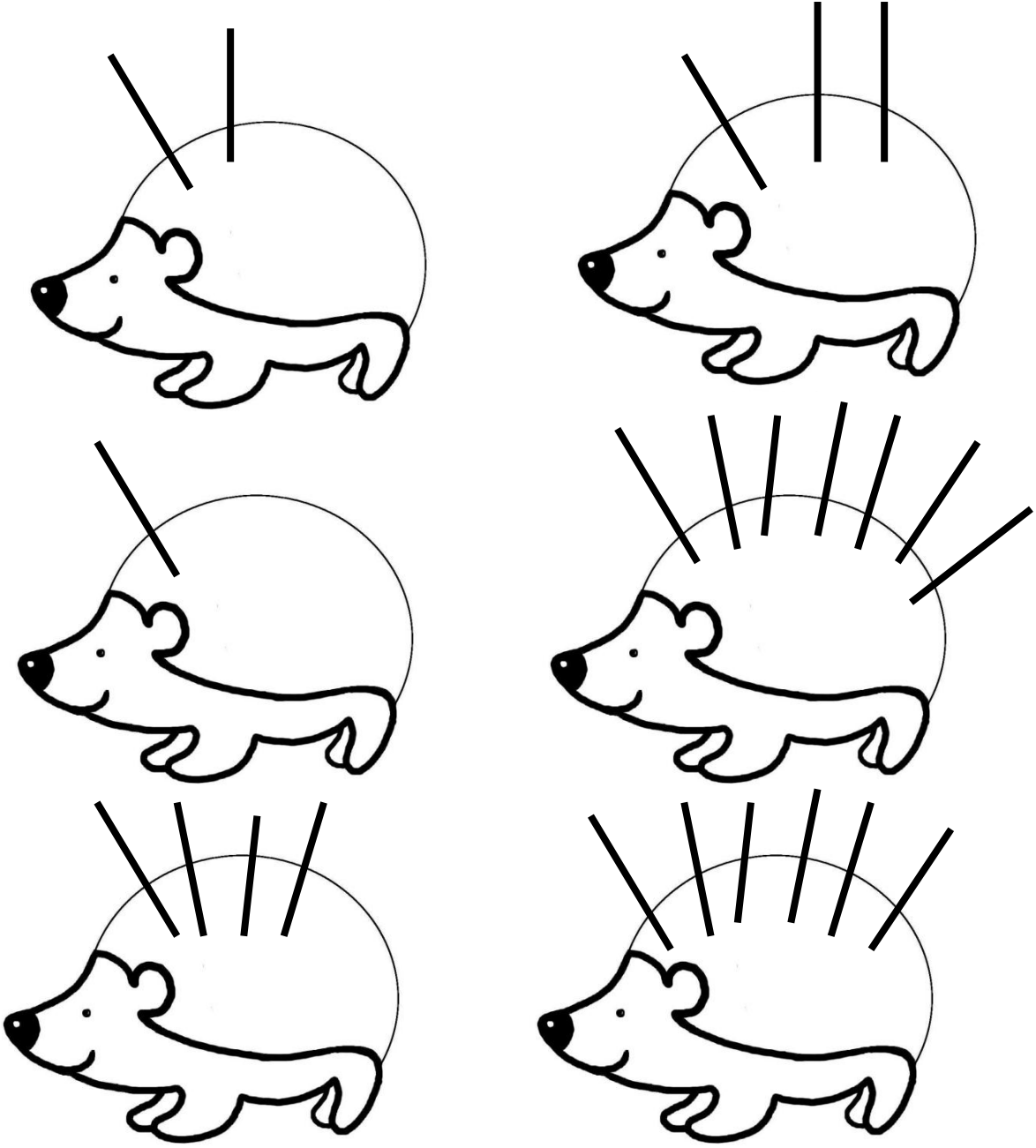

Le hérisson a 5 pics. Dessine ou barre les pics.

2 Je m'entraine à écrire.

5

www.maitresseautableau.eklablog.com

Maths Période 2
Le nombre 5

1

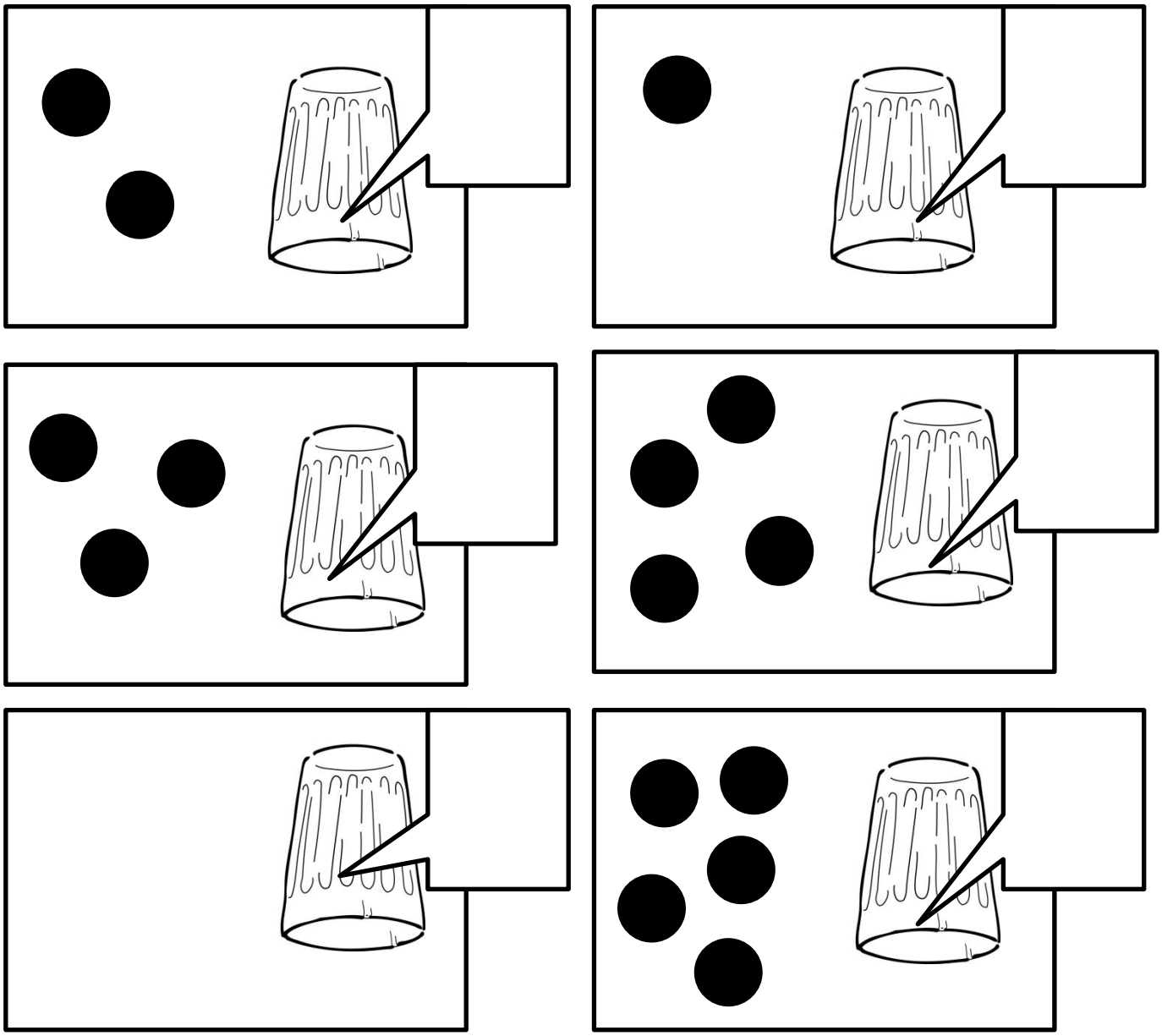

En tout il y a 5 jetons Ecris le nombre de jetons cachés sous le verre.

2 Je m'entraine à écrire.

5

www.maitresseautableau.eklablog.com

Maths Période 2
Les nombres de 5 à 10

1 Colorie le bon nombre.

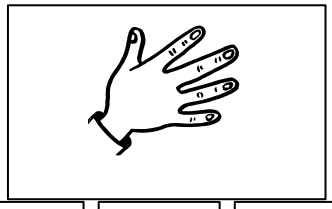

2 5 4

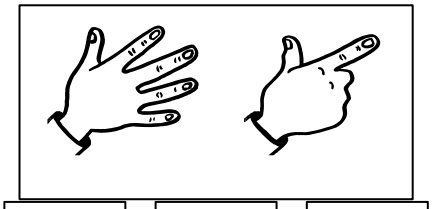

7 6 8

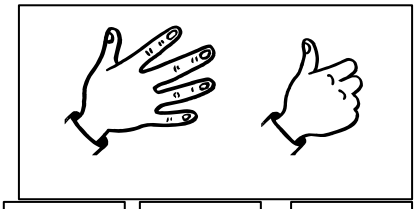

5 6 8

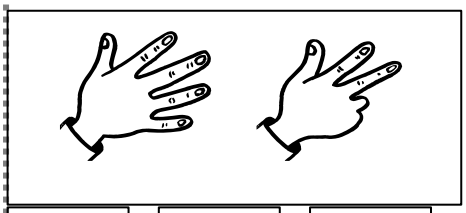

7 9 8

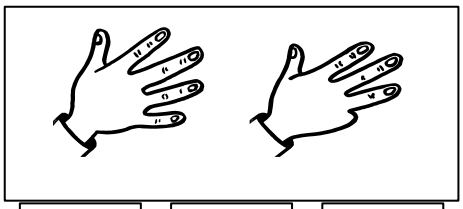

7 9 8

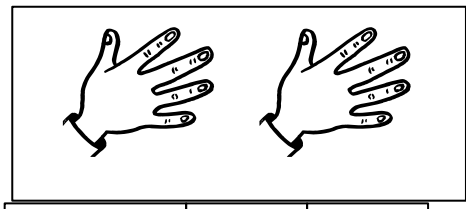

10 1 8

2 Colle les points manquants.

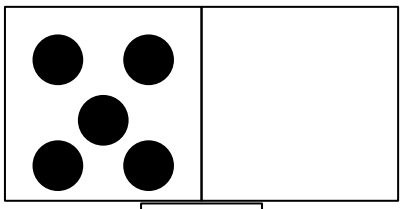

6

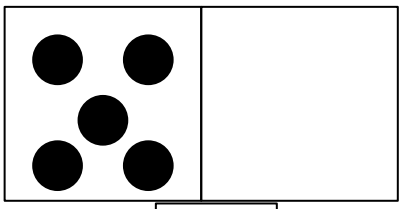

8

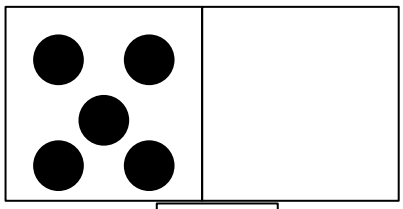

7

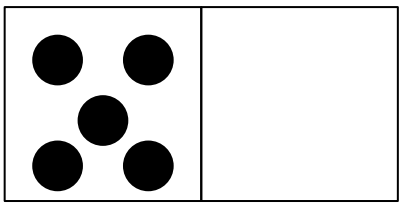

9

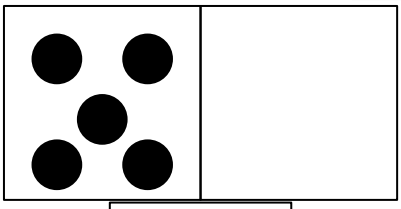

10

www.maitresseautableau.eklablog.com

www.maitresseautableau.eklablog.com

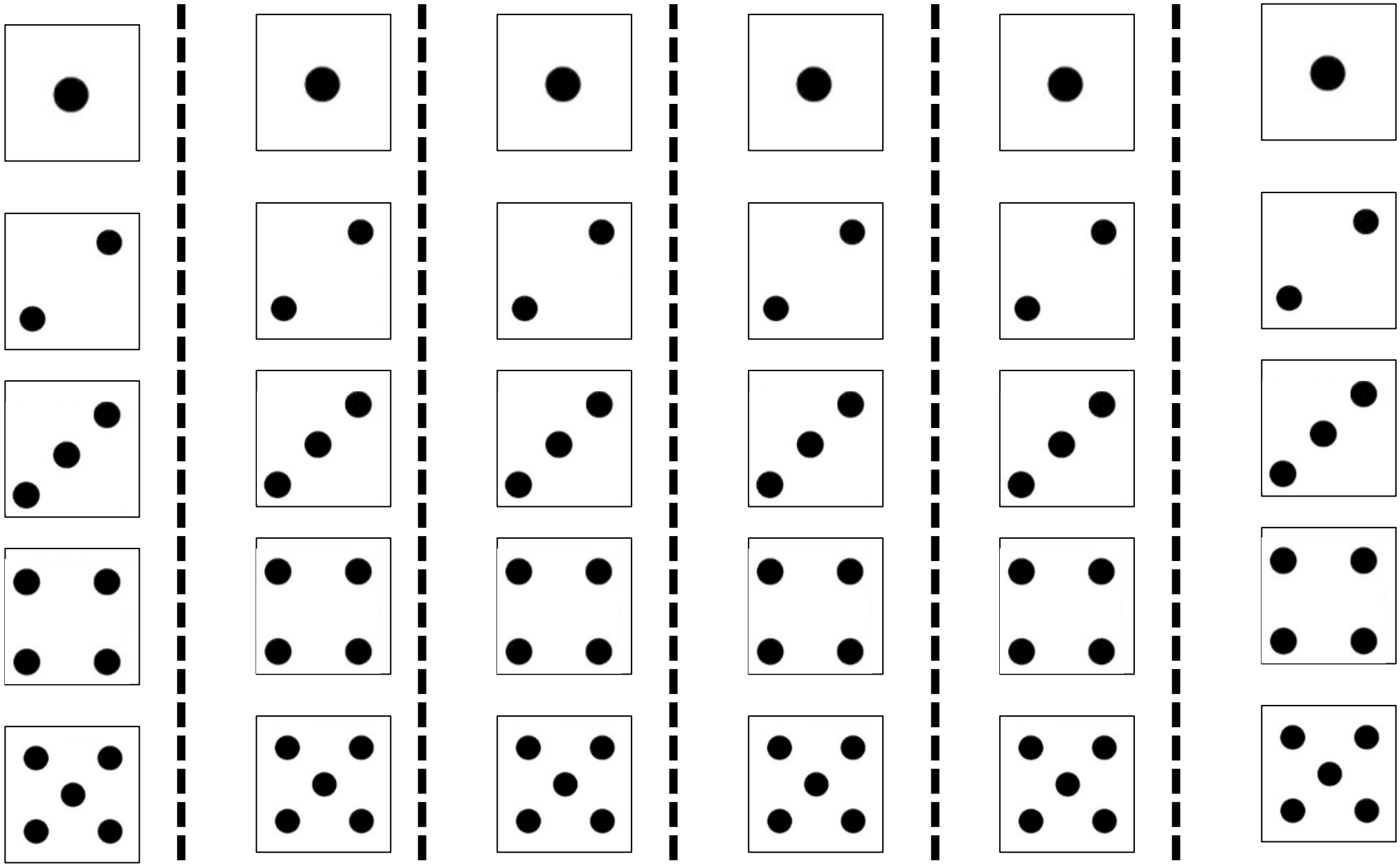

Maths Période 2
Les nombres de 5 à 10

1 Colorie le nombre demandé.

8	
7	
5	
4	
10	
6	
9	

2

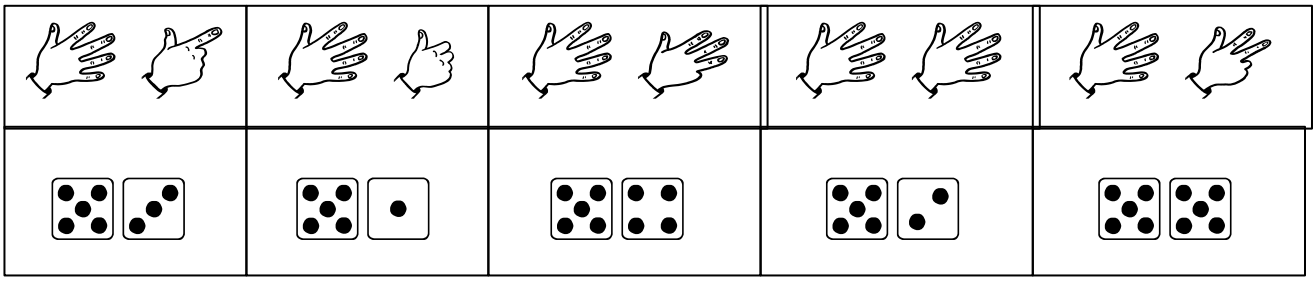

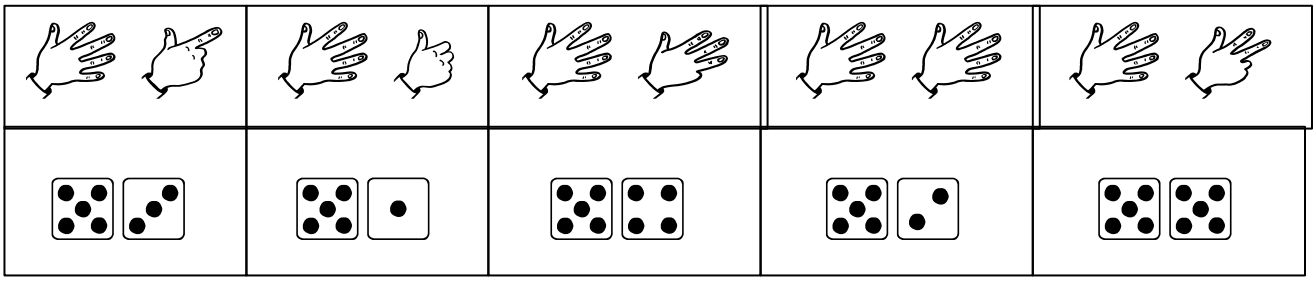

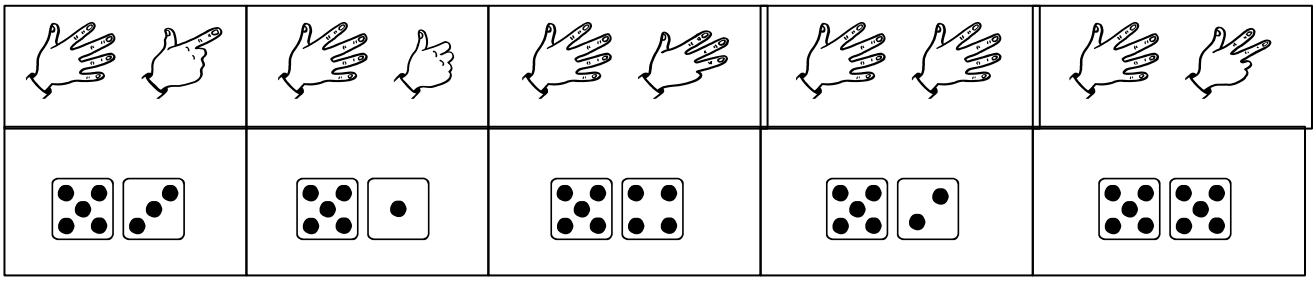

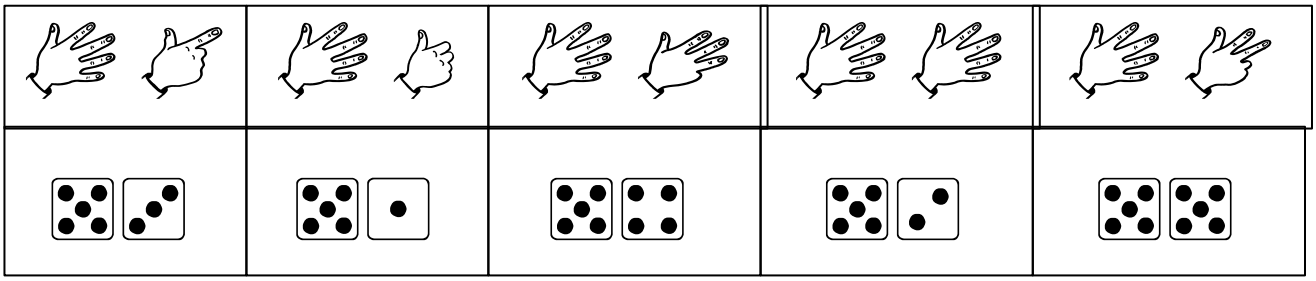

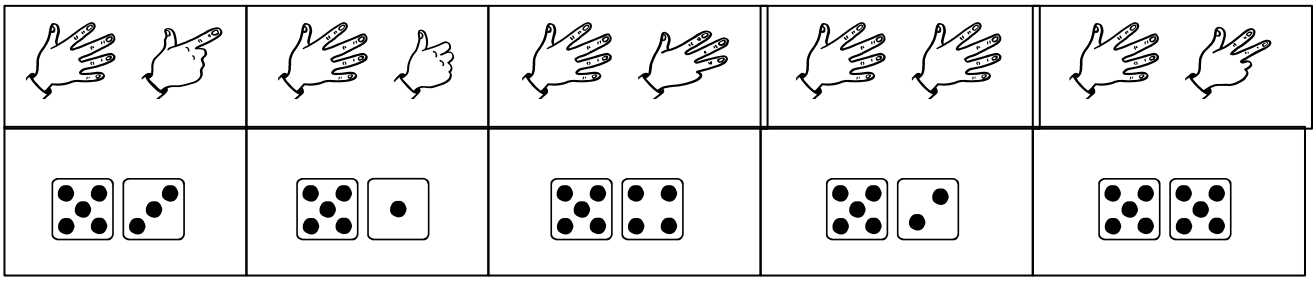

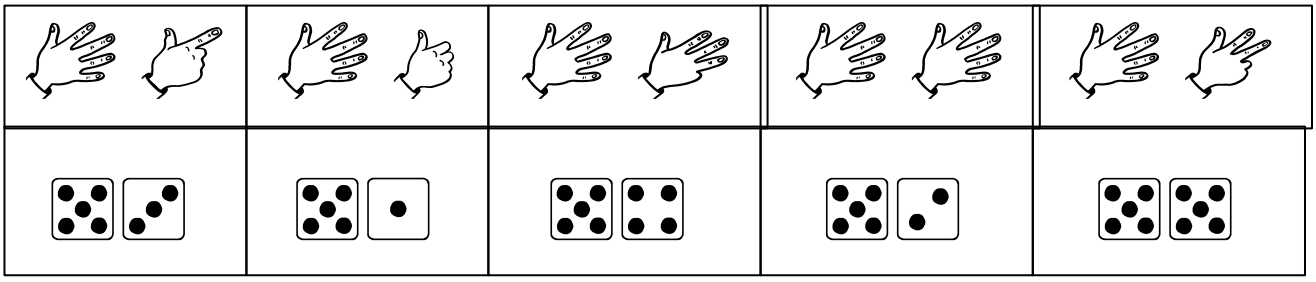

Colle les représentations des nombres.

6	7	8	9	10

www.maitresseautableau.eklablog.com

www.maitresseautableau.eklablog.com

Maths Période 2
Manipuler les quantités

1

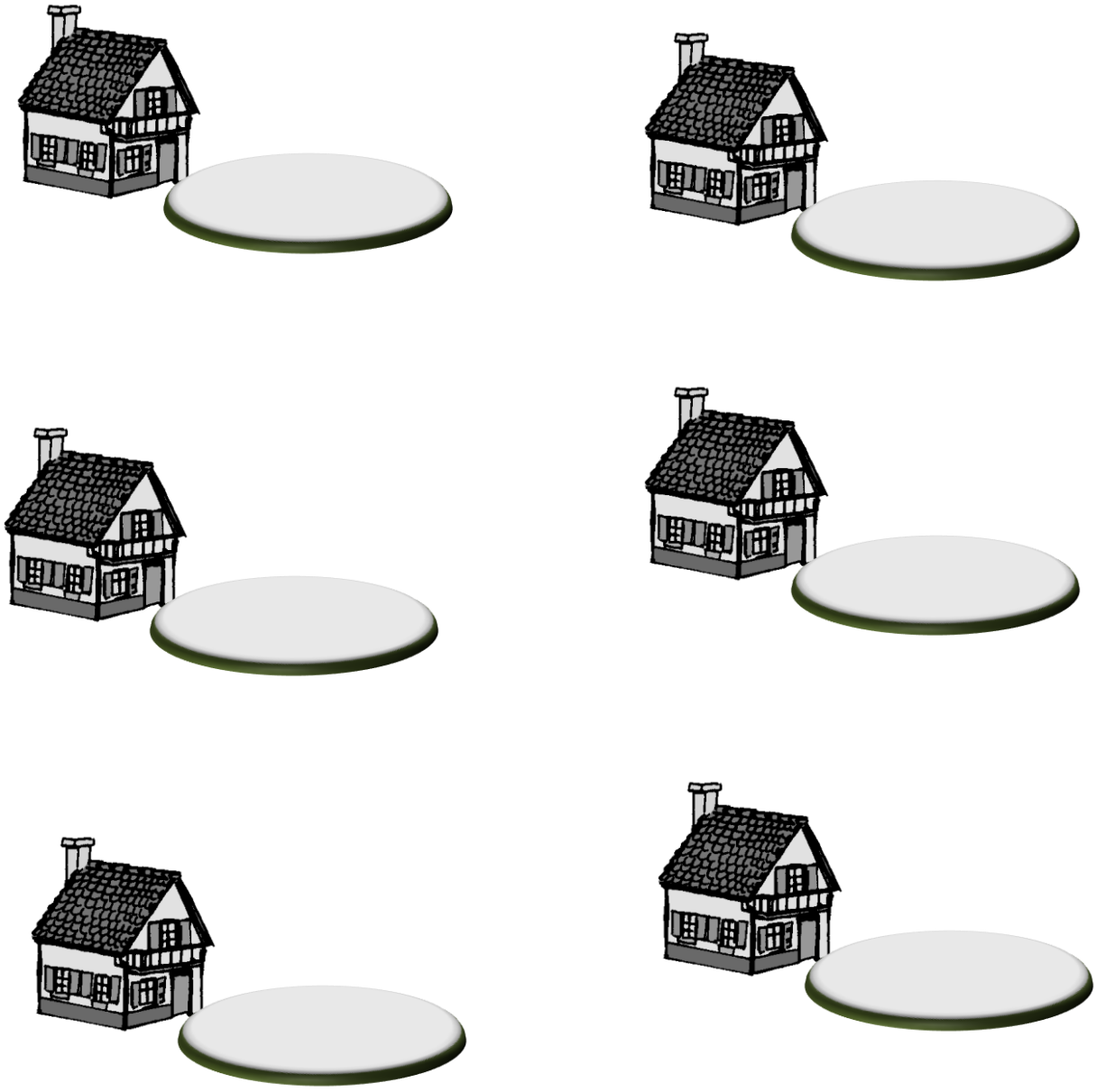

Va chercher juste ce qu'il faut de gommettes pour qu'il y ait 2 arbres dans chaque maison. Essaie de faire le moins de voyages possible.

colle

Nombre d'essais :

www.maitresseautableau.eklablog.com

Maths Période 2
Manipuler les quantités

1

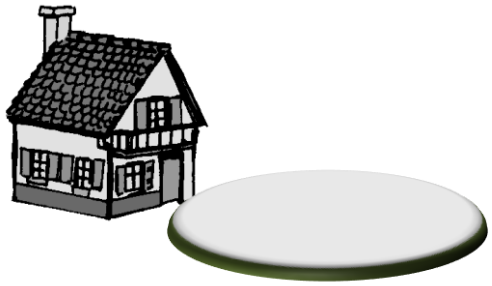

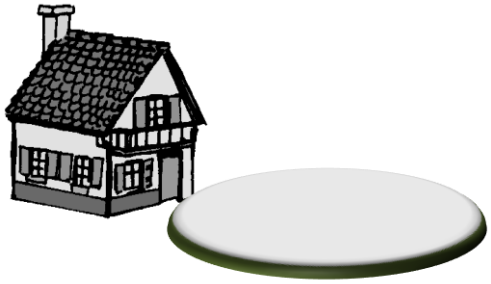

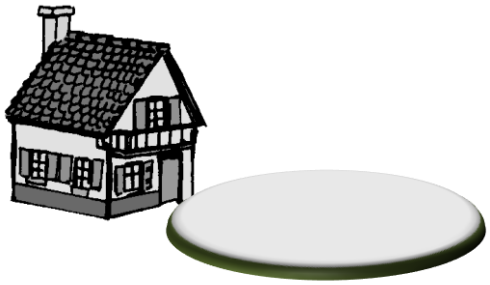

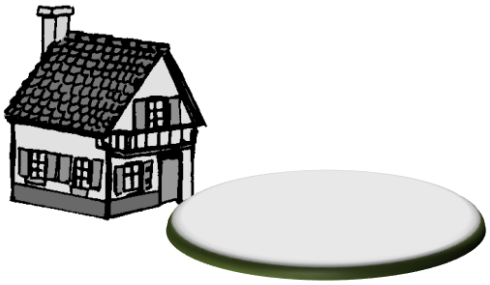

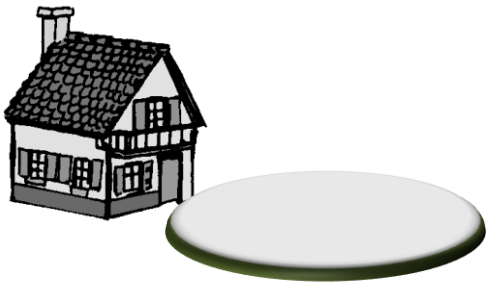

Combien faut-il d'arbres pour qu'il y en ait 2 par jardin?

www.maitresseautableau.eklablog.com

Maths Période 2
Les nombres de 5 à 10

1

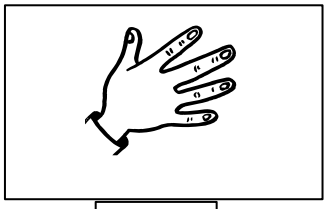

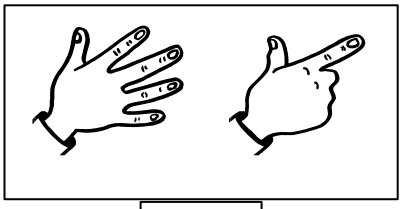

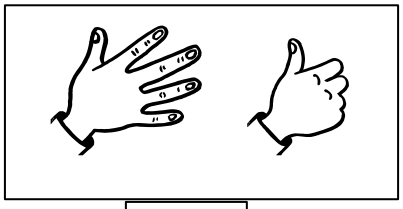

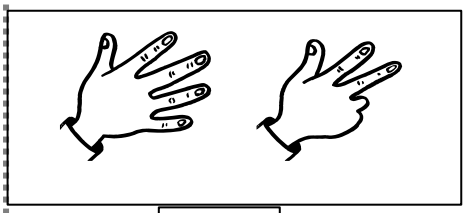

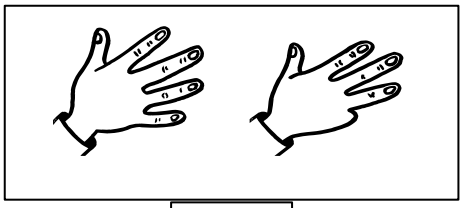

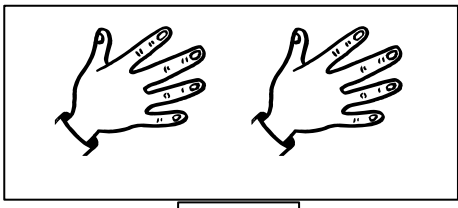

Ecris le bon nombre.

2 Colle les dominos ou les chiffres.

colle

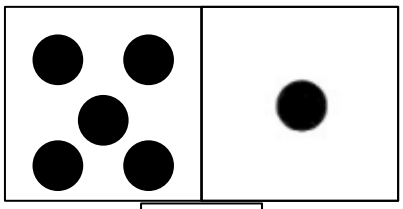

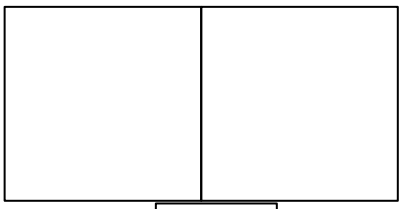

8

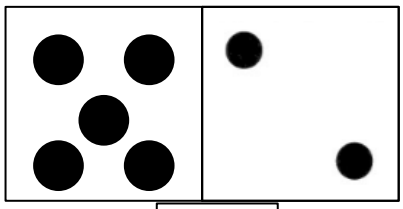

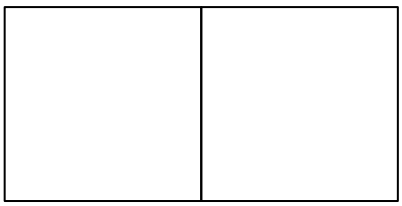

9

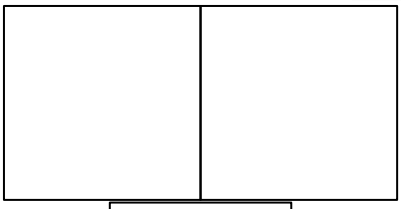

10

www.maitresseautableau.eklablog.com

6 7 8 9

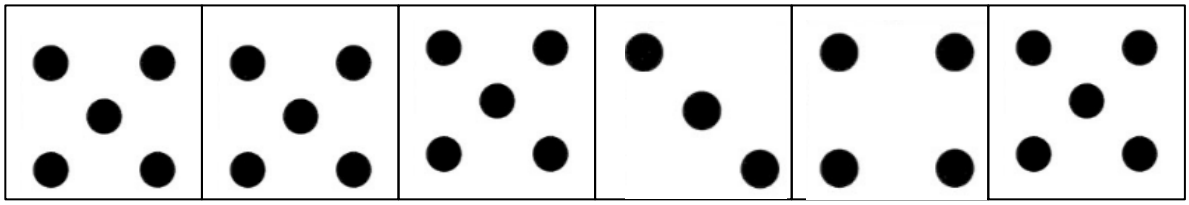

6 7 8 9

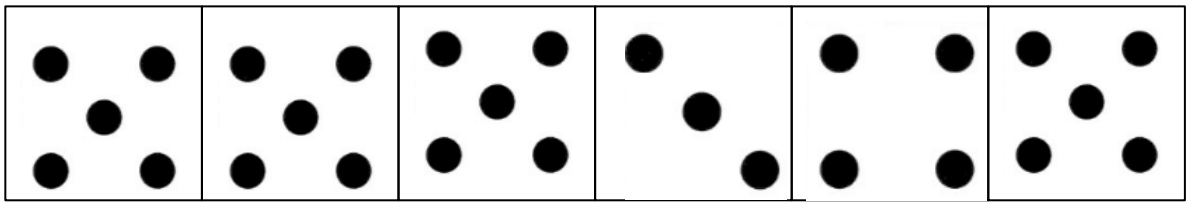

6 7 8 9

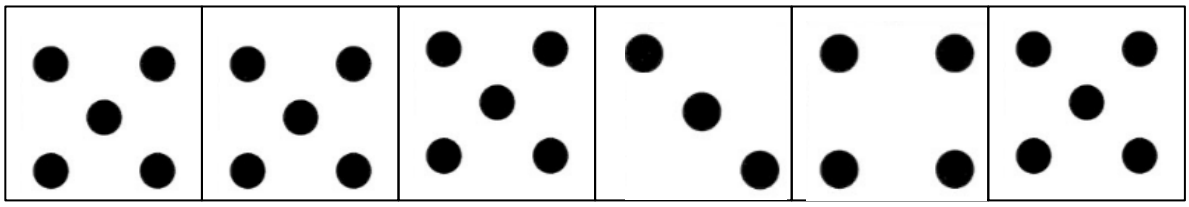

6 7 8 9

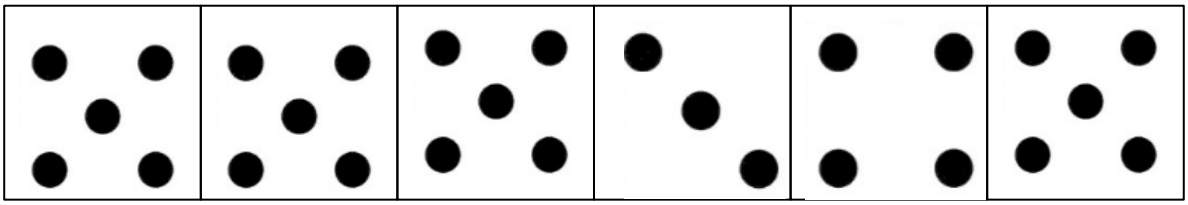

www.maitresseautableau.eklablog.com

Maths Période 2
Les nombres de 5 à 10

1

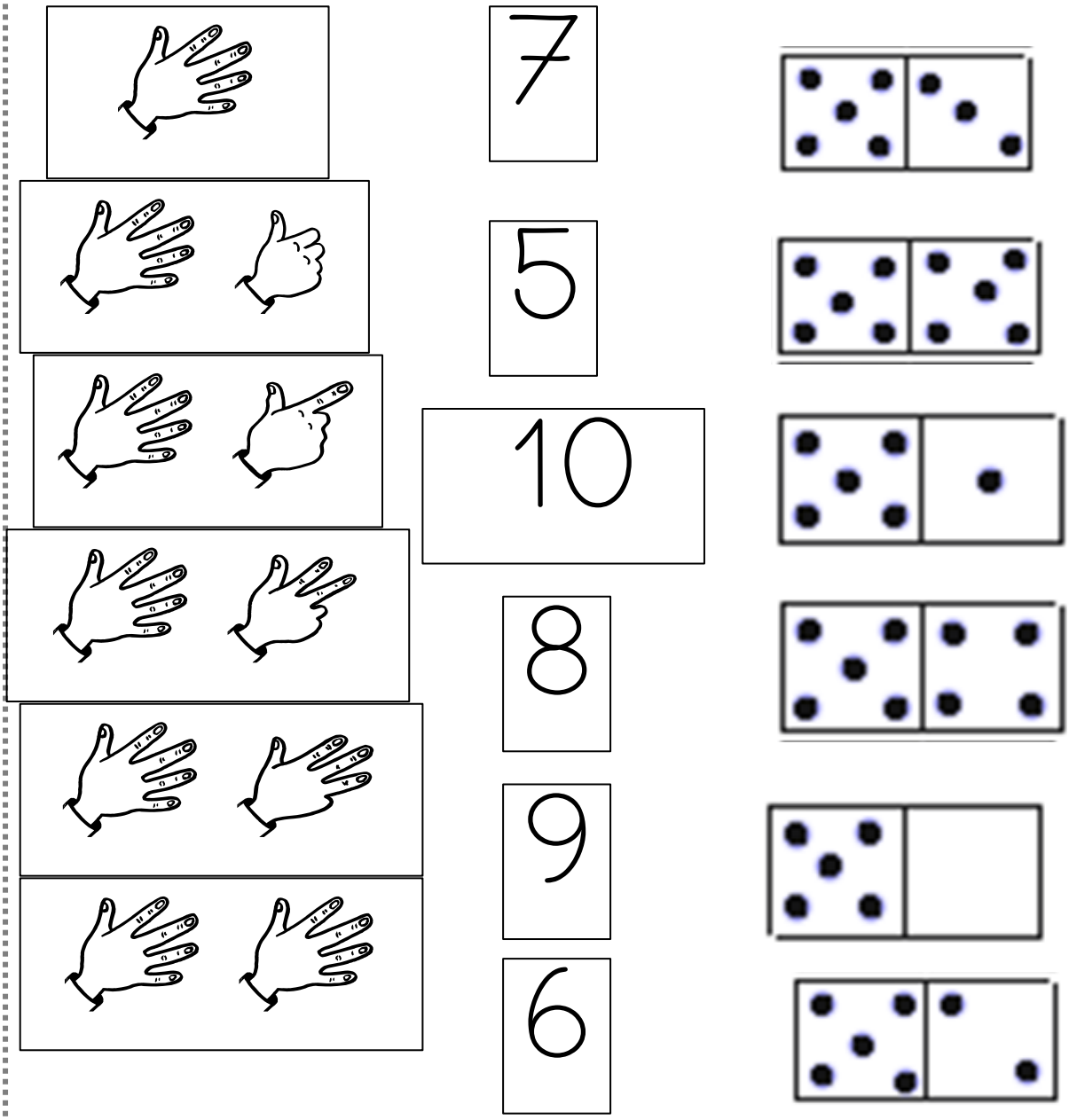

Colorie les étiquettes identiques de la même couleur.

2

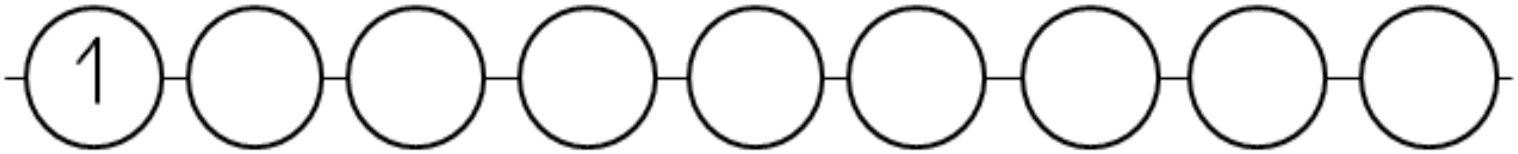

Complète la bande numérique.

www.maitresseautableau.eklablog.com

Maths Période 2

Quantités identiques

1

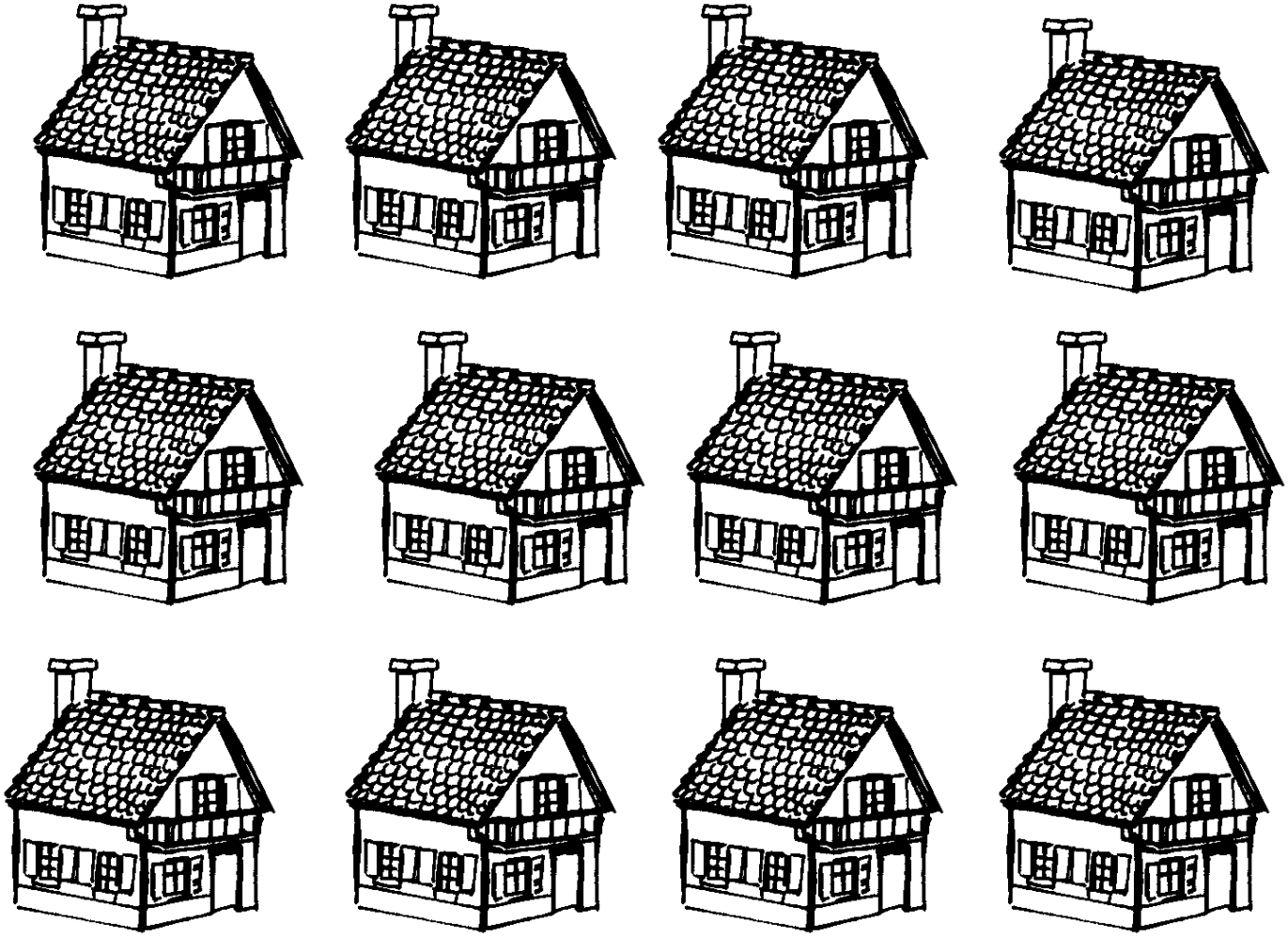

Va chercher le bon nombre de gommettes pour qu'il y en ait une sur chaque maison.

colle

2 Je m'entraine à écrire.

1

2

3

www.maitresseautableau.eklablog.com

Maths Période 2
Quantités identiques

1

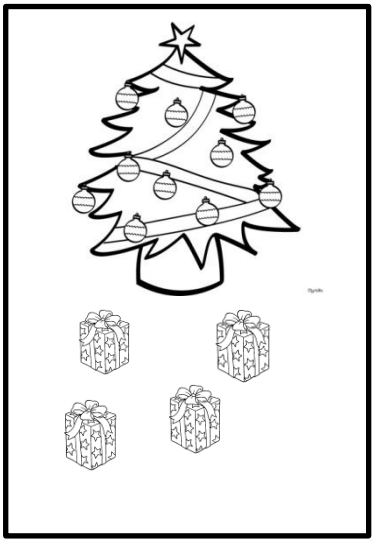

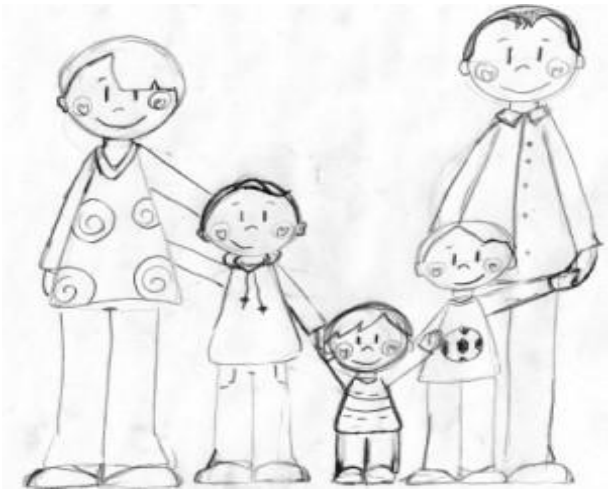

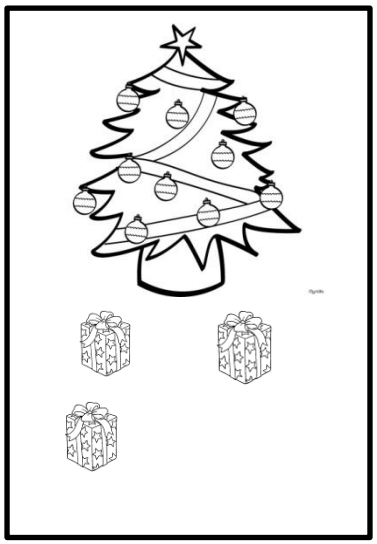

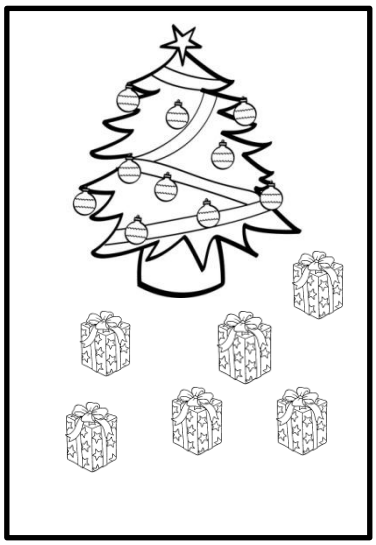

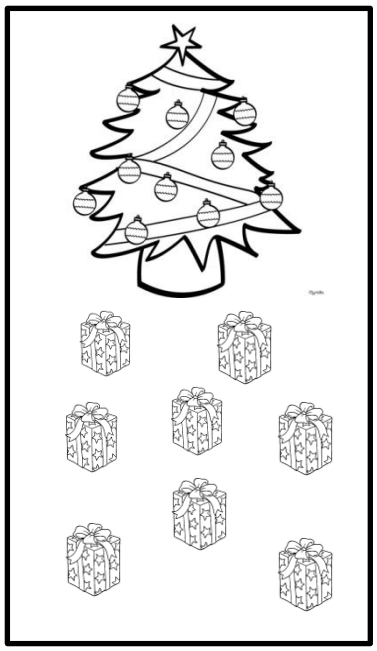

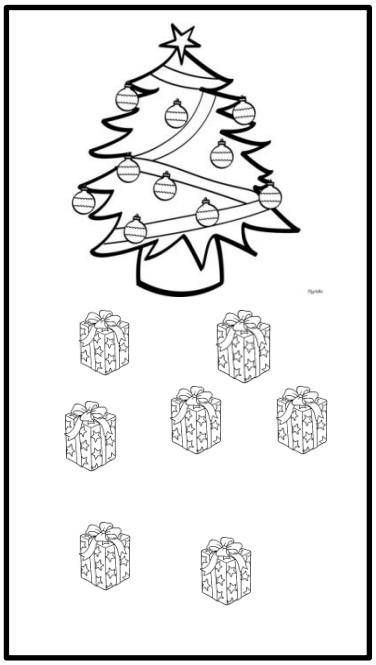

Barre ou dessine des cadeaux pour que chaque membre de la famille ait un cadeau.

2 Je m'entraine à écrire.

5

www.maitresseautableau.eklablog.com

Maths Période 2
Le nombre 6

1

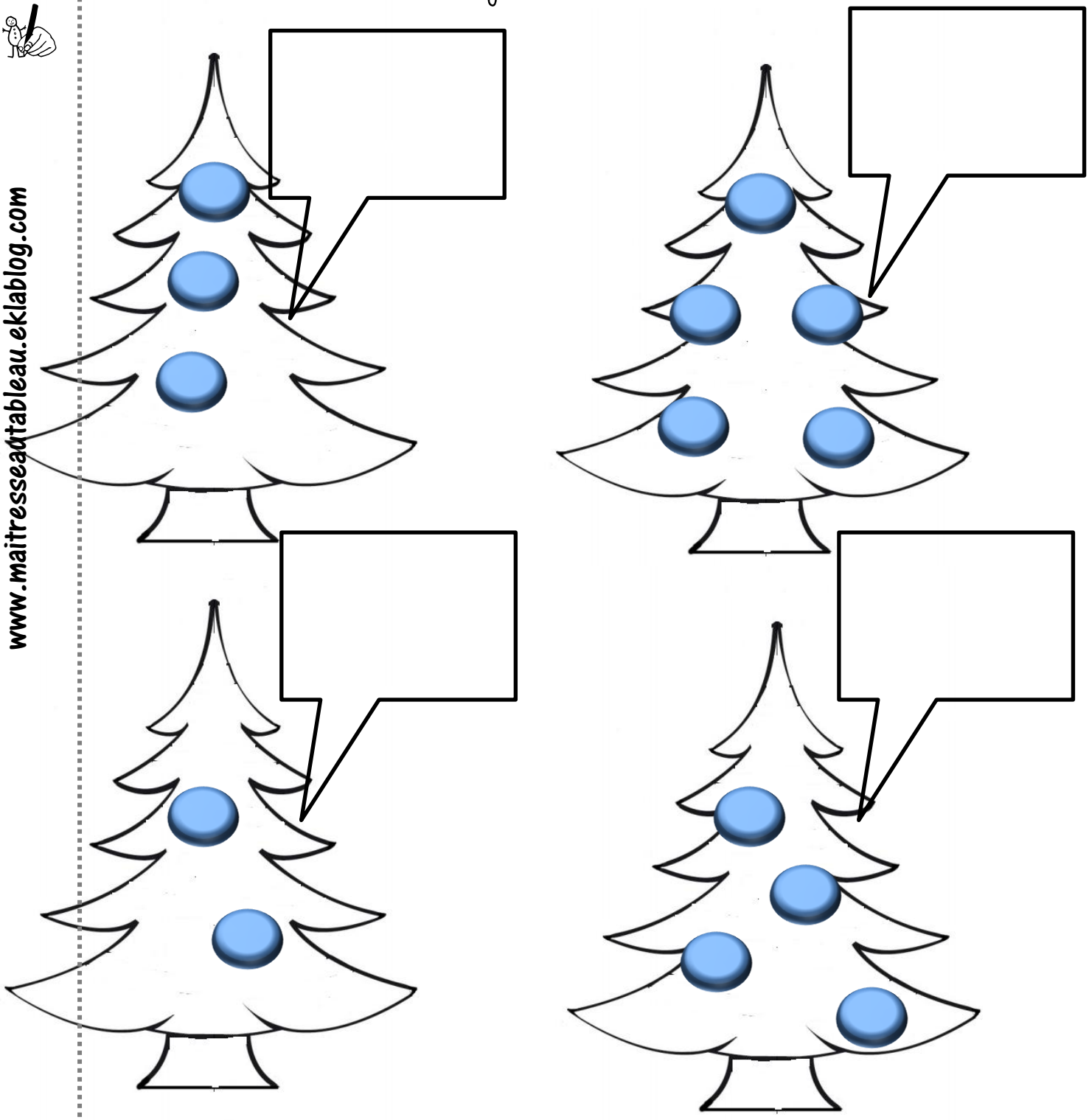

Sur le sapin il y a 6 boules mais on ne voit que celles de devant. Combien y'en a-t-il derrière? Dessine les.

www.maitresseautableau.eklablog.com

2 Je m'entraine à écrire.

6

Maths Période 2
Le nombre 6

1

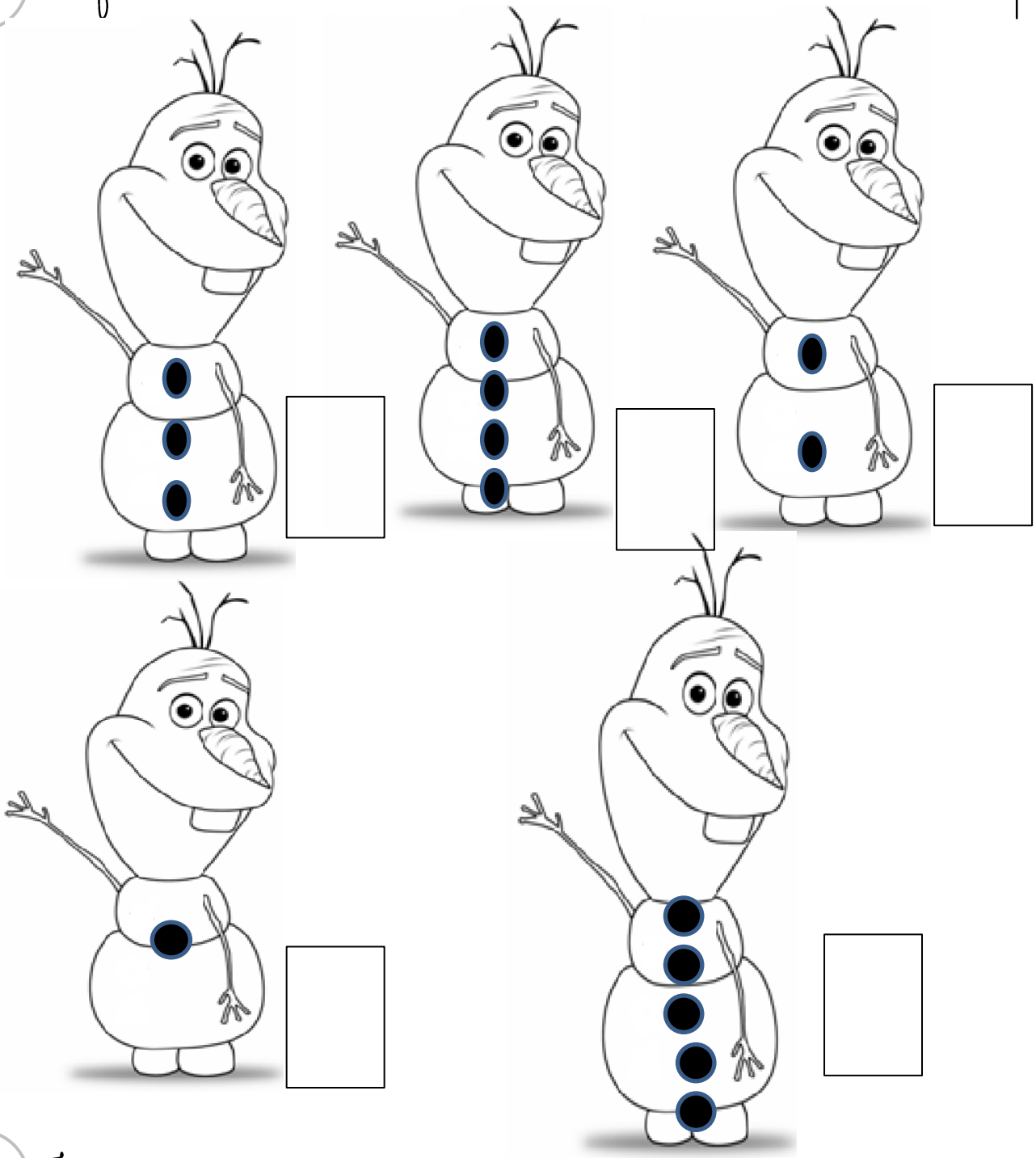

Olaf a 6 boutons. Ecris le nombre de boutons manquants

2 Je m'entraine à écrire.

6

www.maitresseautableau.eklablog.com