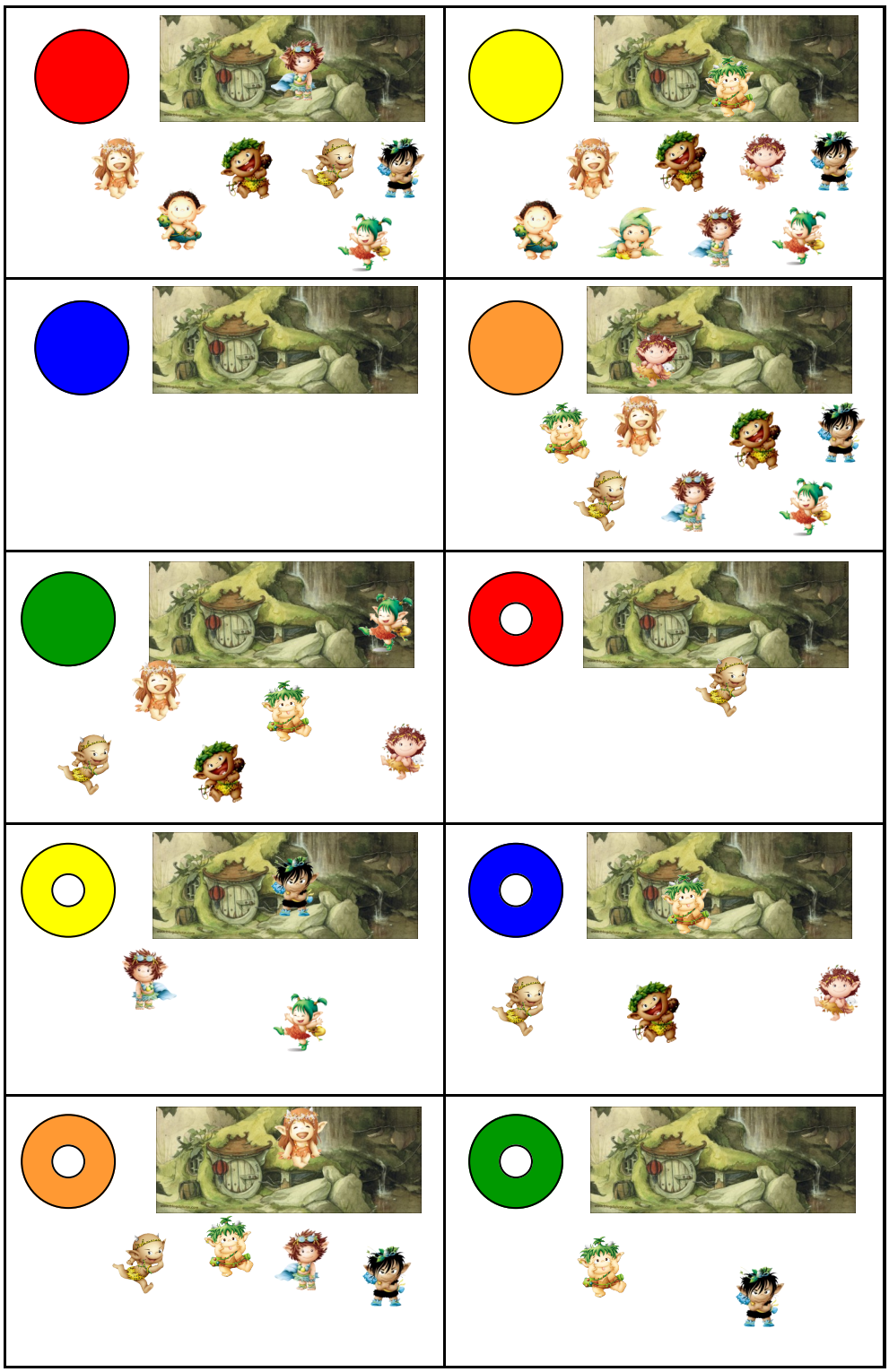

Parmi les 10 lutins combien se sont cachés ?

1	
2	
3	
4	
5	
6	
7	
8	
9	
10	

http://chezlulu.eklablog.fr

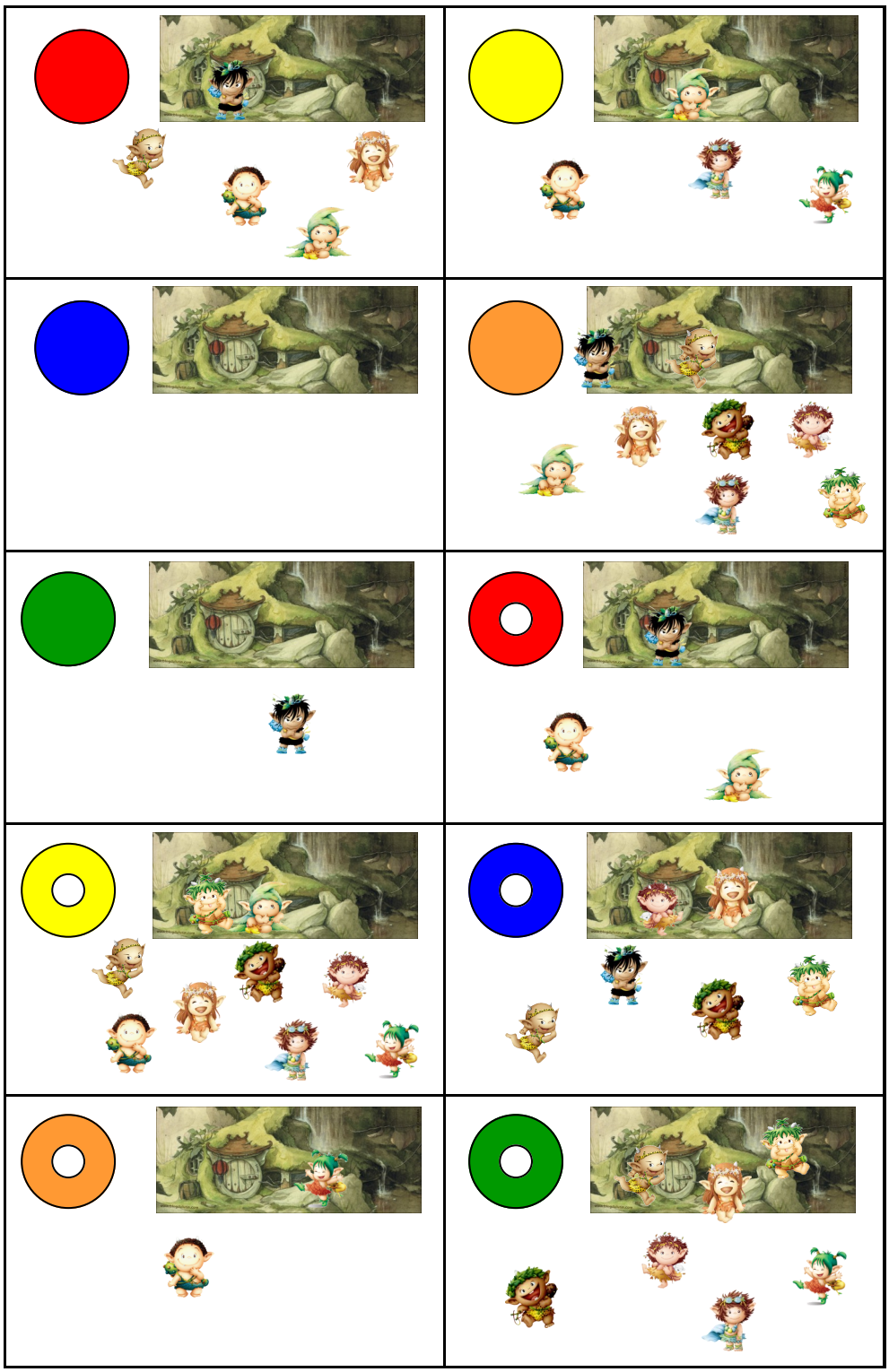

Parmi les 10 lutins combien se sont cachés ?

1	
2	
3	
4	
5	
6	
7	
8	
9	
10	

http://chezlulu.eklablog.fr

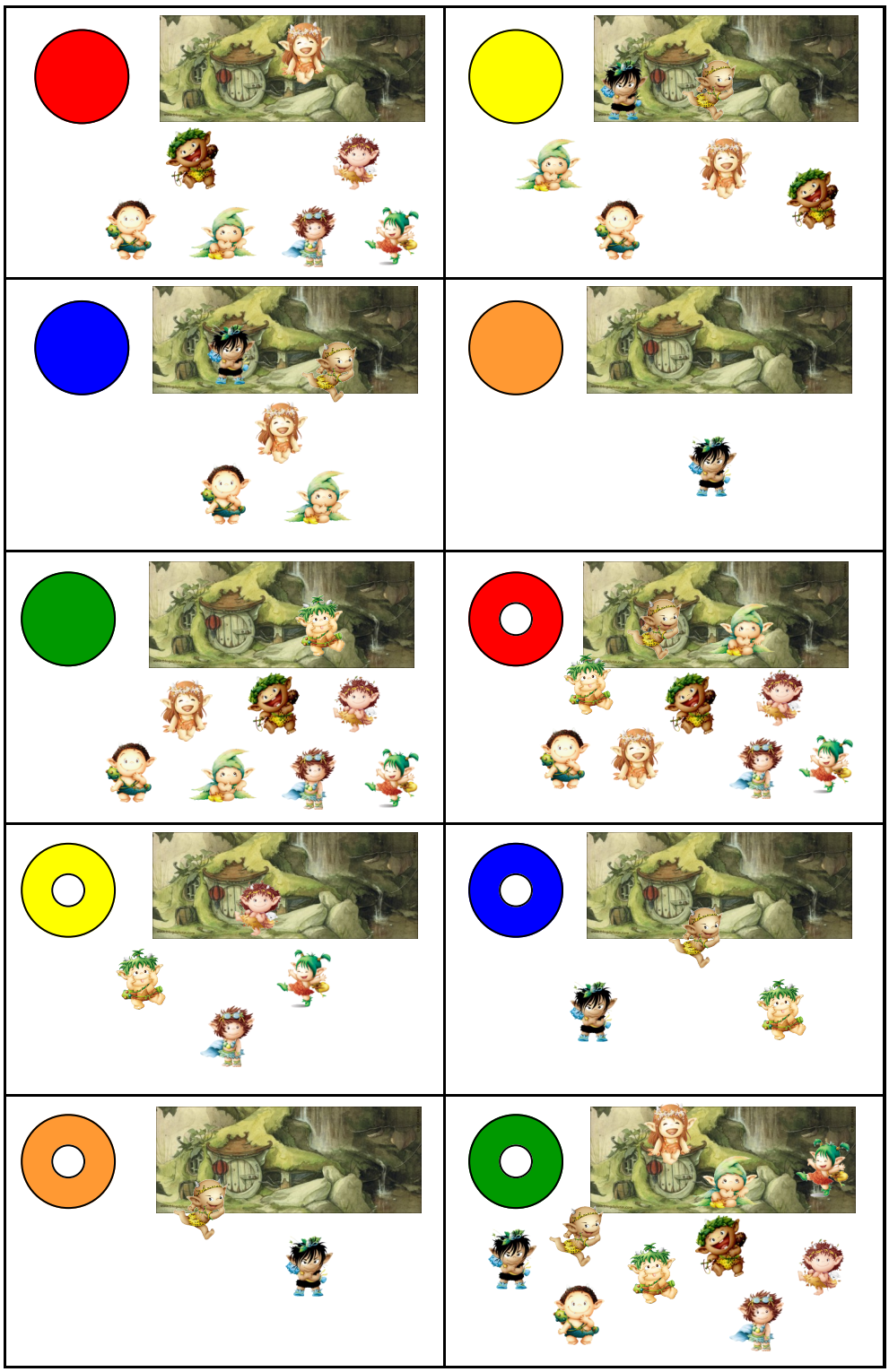

Parmi les 10 lutins combien se sont cachés ?

0	
1	
2	
3	
4	
5	
6	
7	
8	
9	

http://chezlulu.eklablog.fr

Parmi les 10 lutins combien se sont cachés ?

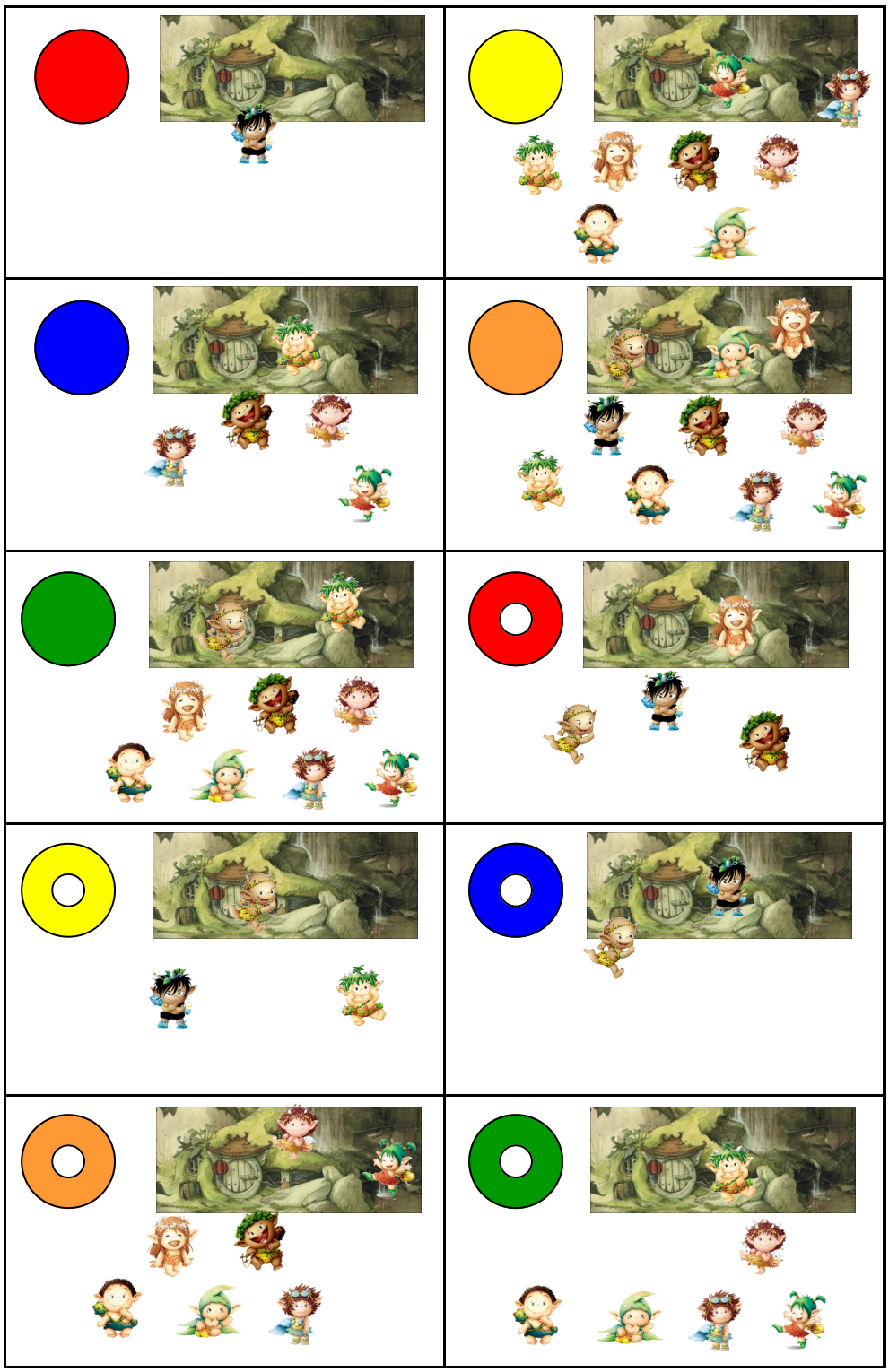

0
1
2
3
4
5
6
7
8
9

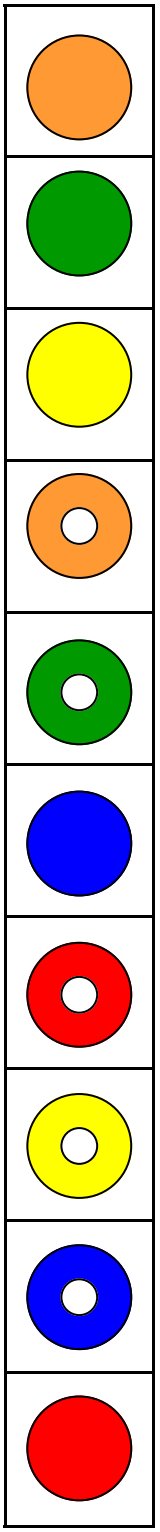

http://chezlulu.eklablog.fr

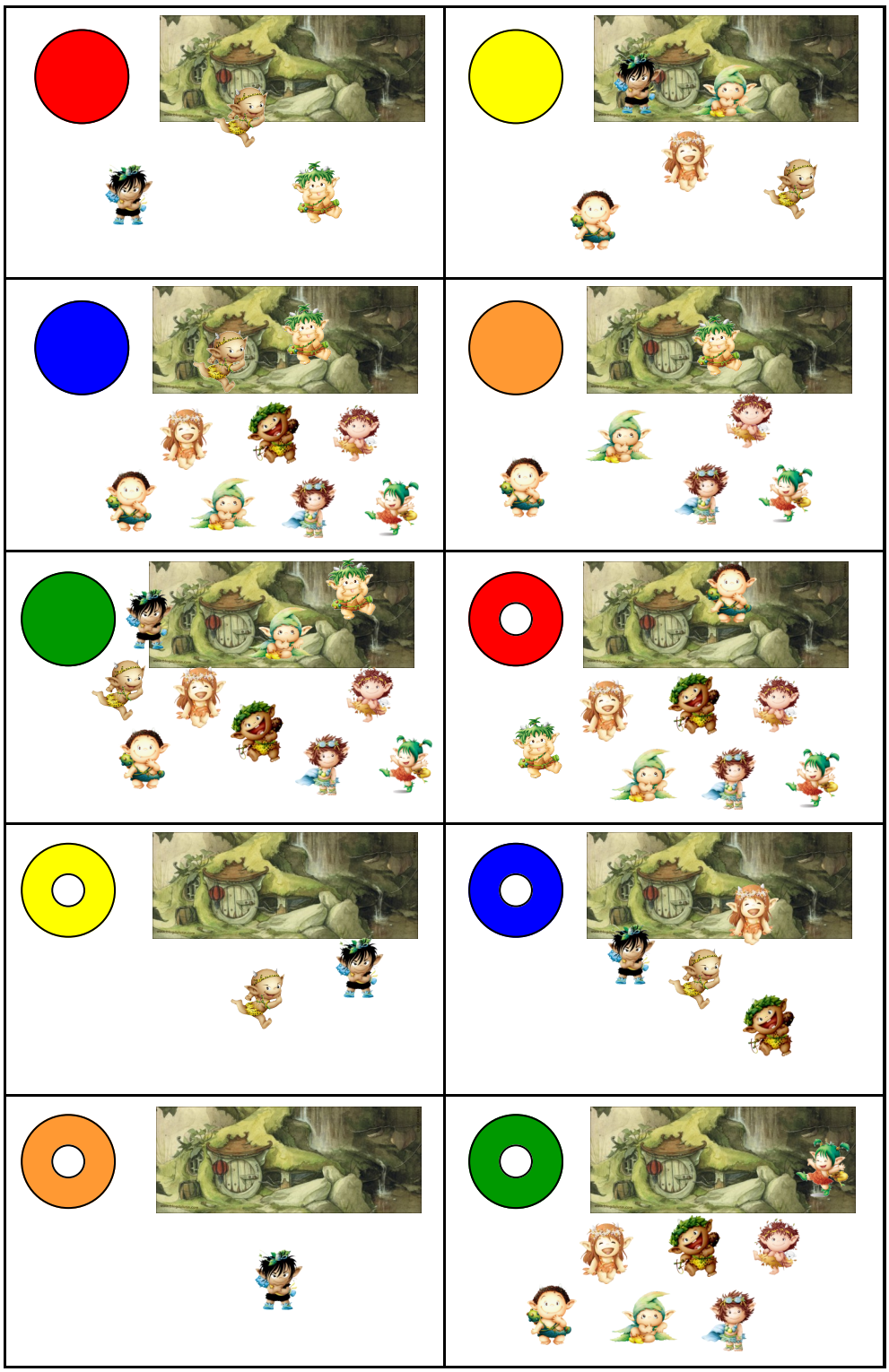

Parmi les 10 lutins combien se sont cachés ?

9	
8	
7	
6	
5	
4	
3	
2	
1	
0	

http://chezlulu.eklablog.fr

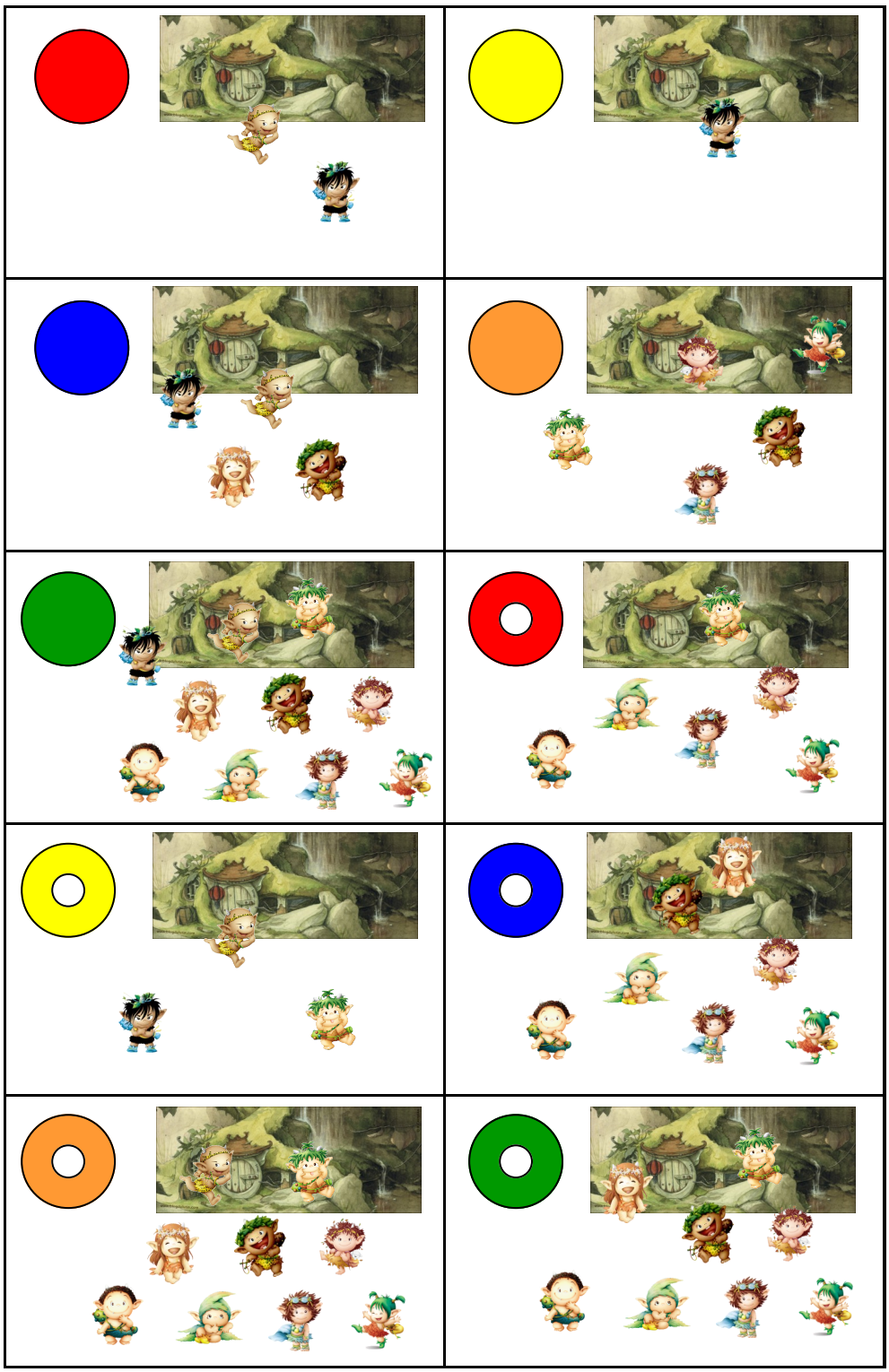

Parmi les 10 lutins combien se sont cachés ?

9	
8	
7	
6	
5	
4	
3	
2	
1	
0	

http://chezlulu.eklablog.fr

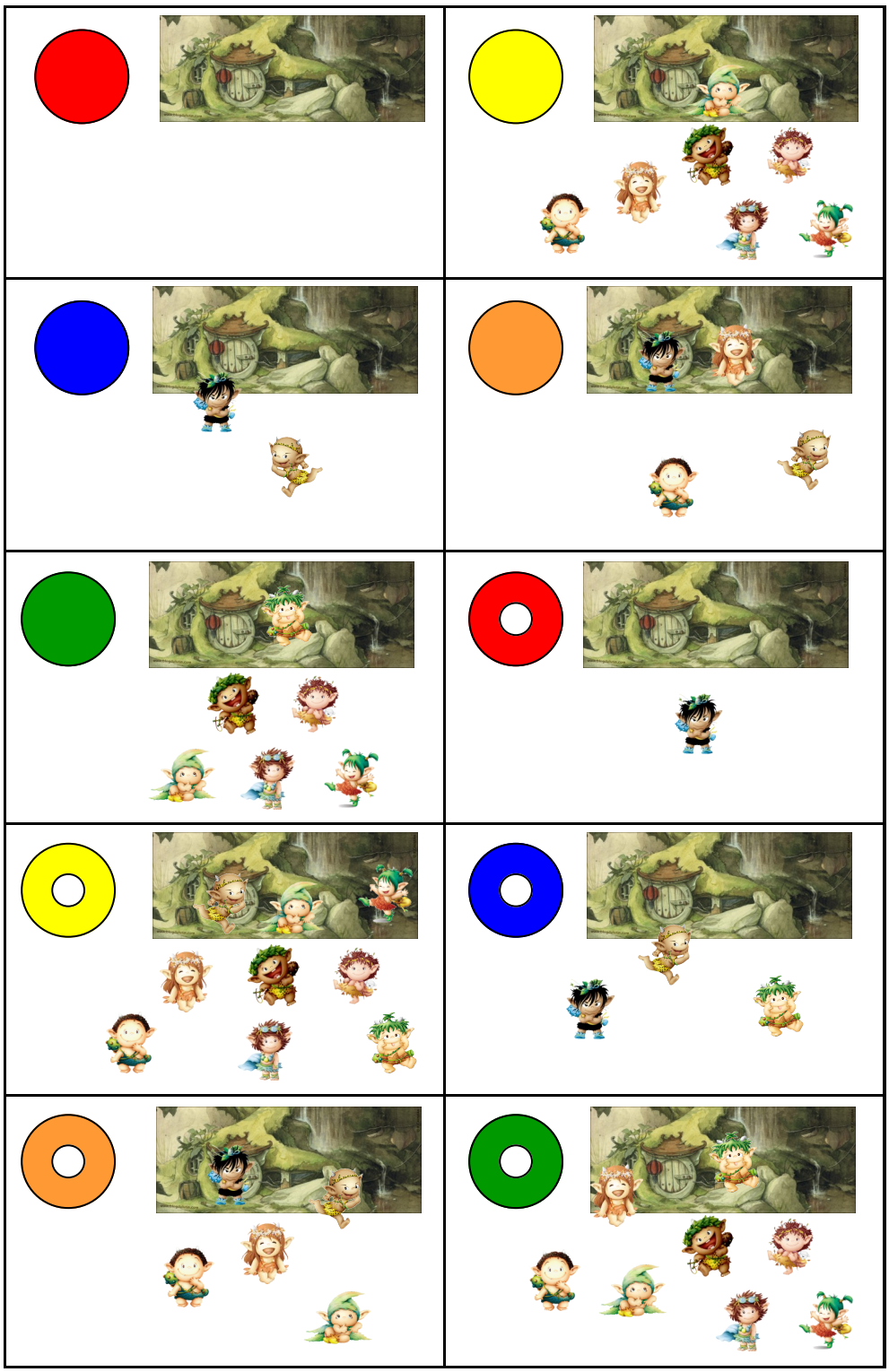

Parmi les 10 lutins combien se sont cachés ?

10	
9	
8	
7	
6	
5	
4	
3	
2	
1	

http://chezlulu.eklablog.fr

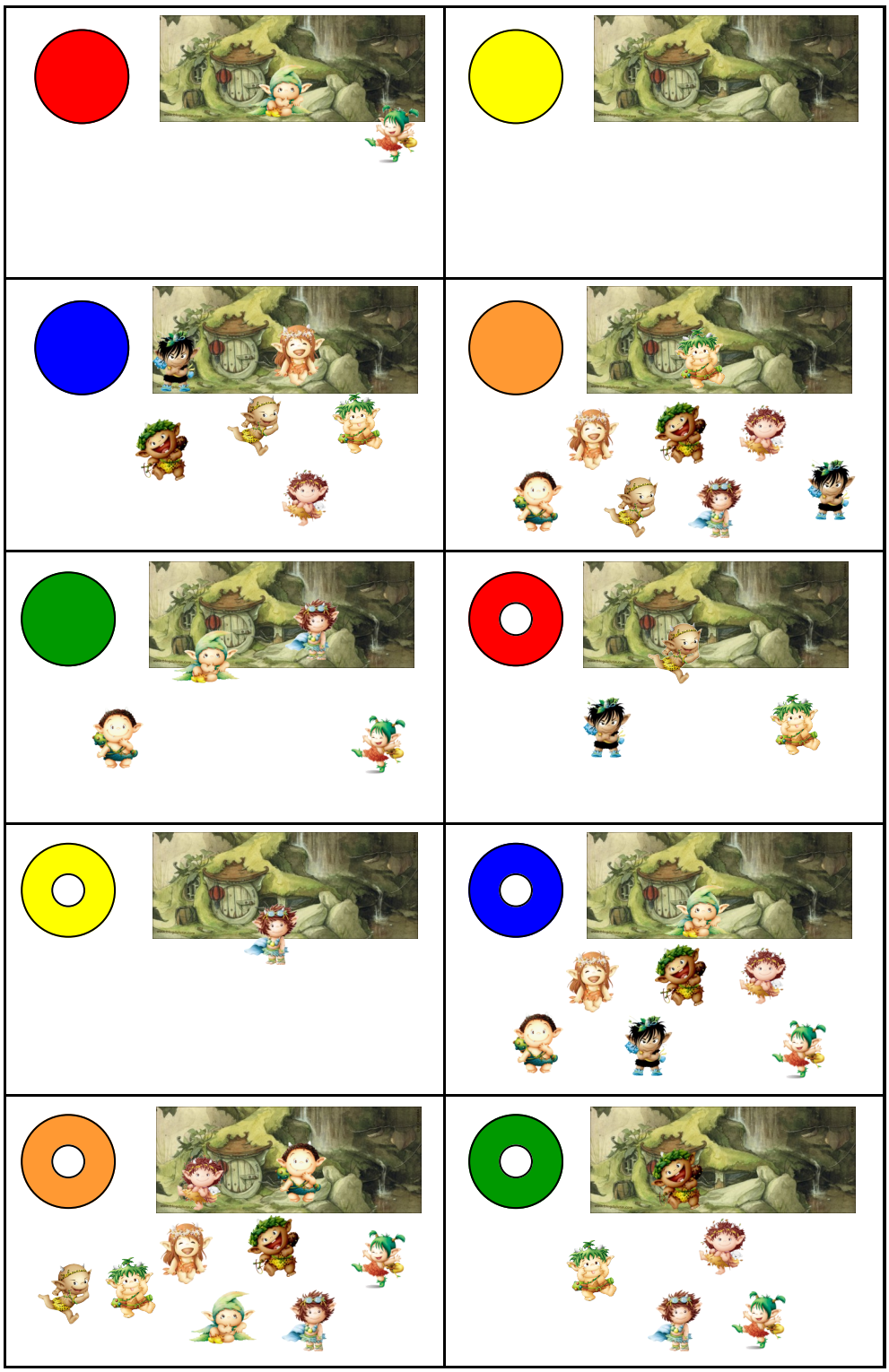

Parmi les 10 lutins combien se sont cachés ?

10	
9	
8	
7	
6	
5	
4	
3	
2	
1	

http://chezlulu.eklablog.fr