1 Complète la bande numérique.

1			4					9			12					17			2

2 Écris les nombres donnés.

11 16 3 7 14 18

1				5					10					15					

3 Écris le nombre de points.

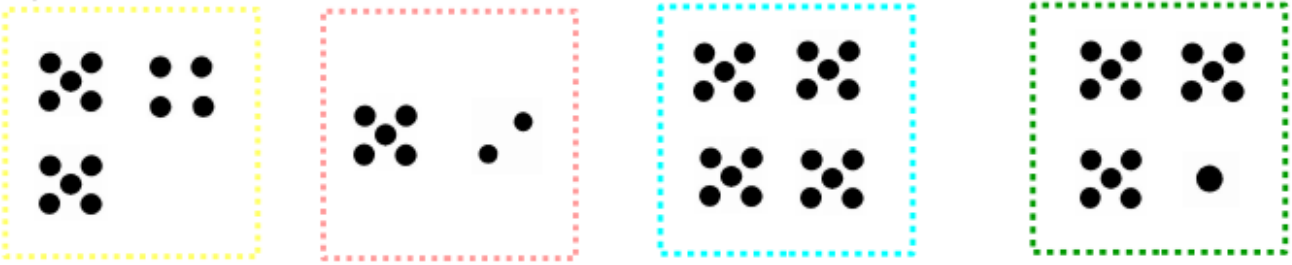

....

4 Dessine les points qui manquent.

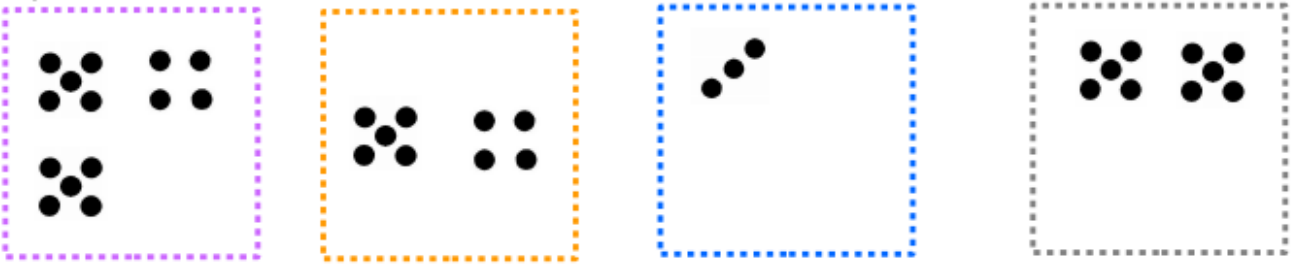

18 12 9 15

5 Barre les points en trop.

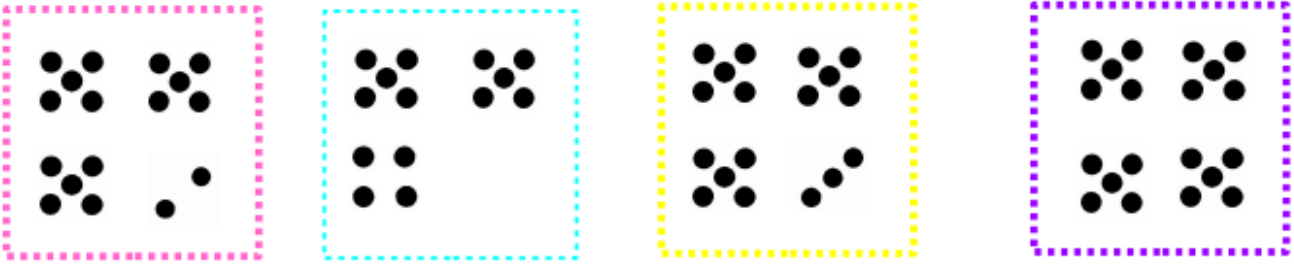

14 8 11 17