MATHS CEI GEOM2A

Exercice 1 :

A	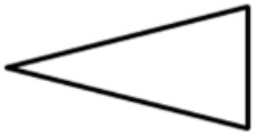	_____ côtés, _____ sommets, _____ angles droits
B	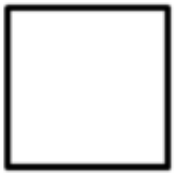	_____ côtés, _____ sommets, _____ angles droits
C	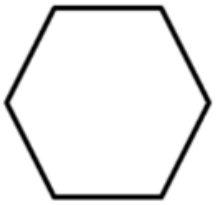	_____ côtés, _____ sommets, _____ angles droits
D	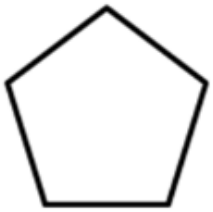	_____ côtés, _____ sommets, _____ angles droits

Exercice 2 : Ecris sur ton cahier quels sont les polygones.

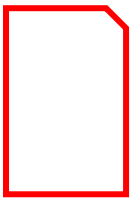	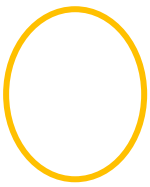	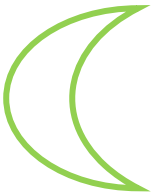	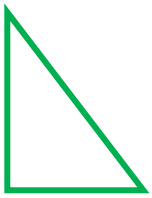	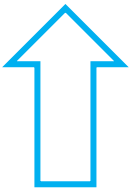	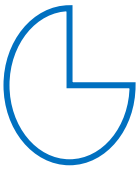	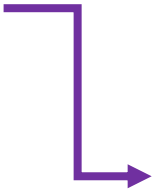	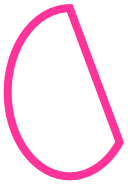
A	B	C	D	E	F	G	H

Exercice 3 : Ecris sur ton cahier quels sont les quadrilatères.

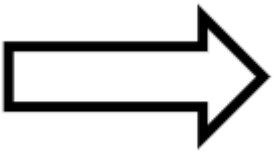	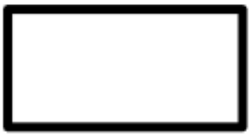	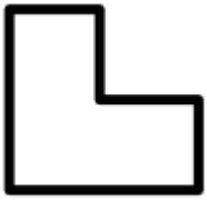	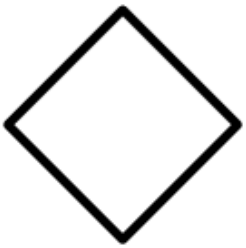	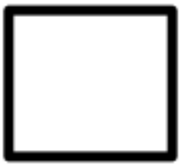
A	B	C	D	E

MATHS CEI GEOM2B

Exercice 1 :

A	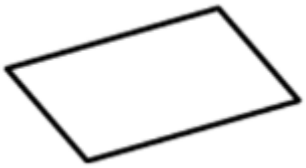	_____ côtés, _____ sommets, _____ angles droits
B	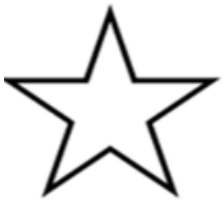	_____ côtés, _____ sommets, _____ angles droits
C	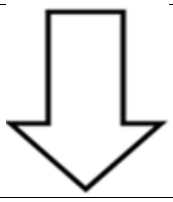	_____ côtés, _____ sommets, _____ angles droits
D	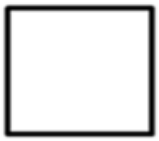	_____ côtés, _____ sommets, _____ angles droits

Exercice 2 : Ecris sur ton cahier quels sont les polygones.

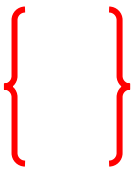	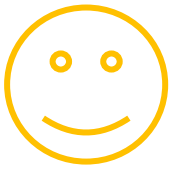	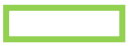	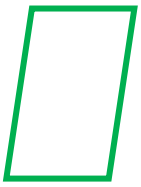	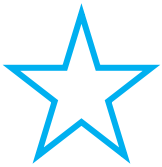	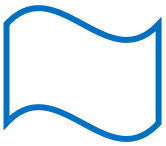	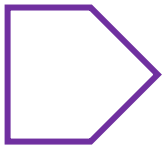	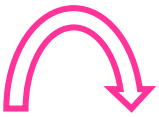
A	B	C	D	E	F	G	H

Exercice 3 : Ecris sur ton cahier quels sont les quadrilatères.

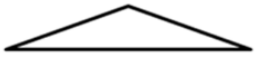	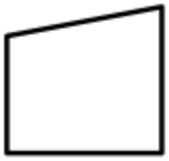	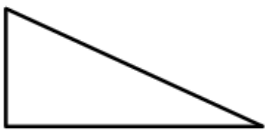	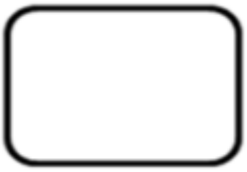	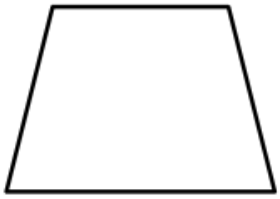
A	B	C	D	E

MATHS CEI GEOM2C

Exercice 1 :

A	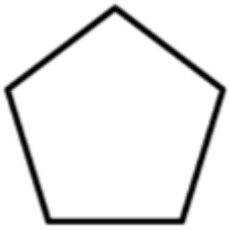	_____ côtés, _____ sommets, _____ angles droits
B	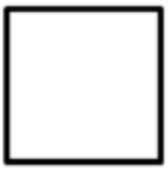	_____ côtés, _____ sommets, _____ angles droits
C	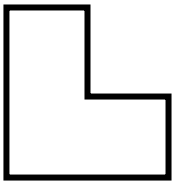	_____ côtés, _____ sommets, _____ angles droits
D	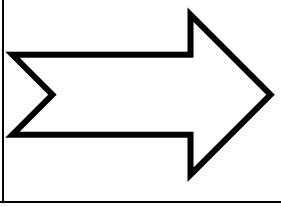	_____ côtés, _____ sommets, _____ angles droits

Exercice 2 : Ecris sur ton cahier quels sont les polygones.

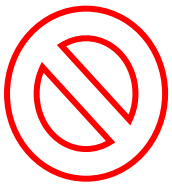	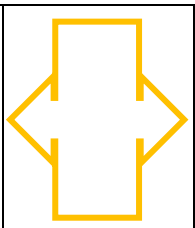	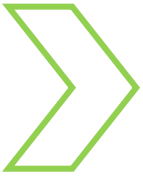	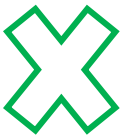	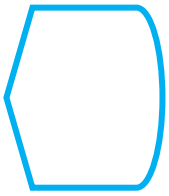	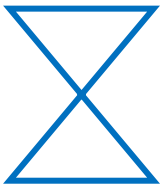	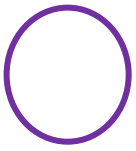	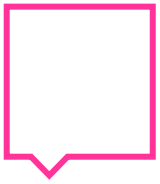
A	B	C	D	E	F	G	H

Exercice 3 : Ecris sur ton cahier quels sont les quadrilatères.

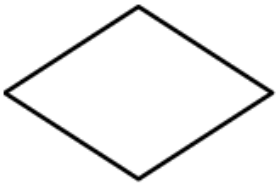	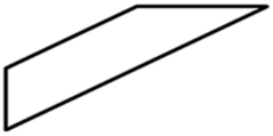	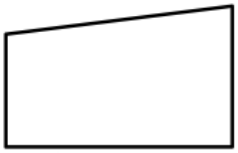	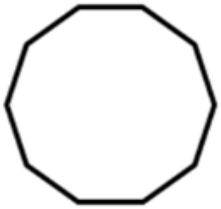	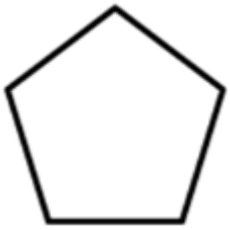
A	B	C	D	E

MATHS CEI GEOM2D

Exercice 1 :

A	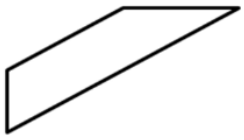	_____ côtés, _____ sommets, _____ angles droits
B	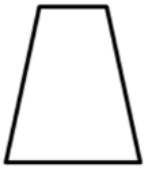	_____ côtés, _____ sommets, _____ angles droits
C	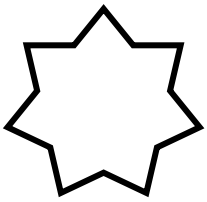	_____ côtés, _____ sommets, _____ angles droits
D	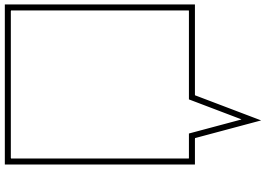	_____ côtés, _____ sommets, _____ angles droits

Exercice 2 : Ecris sur ton cahier quels sont les polygones.

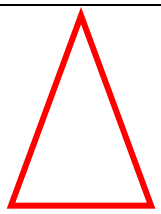	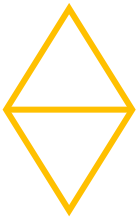	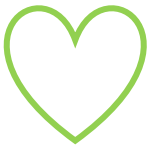	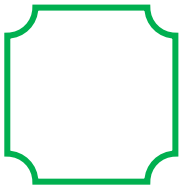	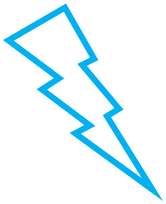	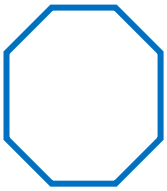	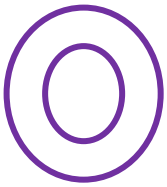	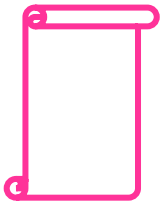
A	B	C	D	E	F	G	H

Exercice 3 : Ecris sur ton cahier quels sont les quadrilatères.

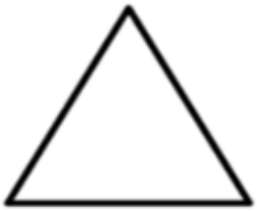	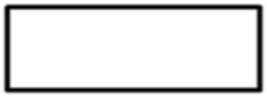	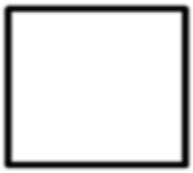	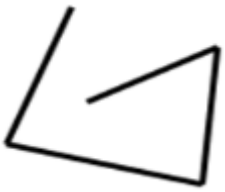	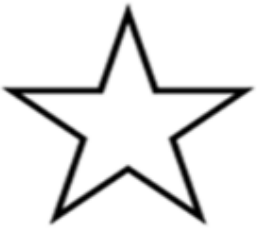
A	B	C	D	E

ÉVALUATION CEI GEOM2

Compétence : Identifier des polygones + connaitre le vocabulaire spécifique (angle, côté, sommet)

Exercice 1 : Complète.

A 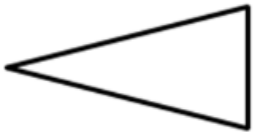 _____ côtés, _____ sommets, _____ angles droits

B 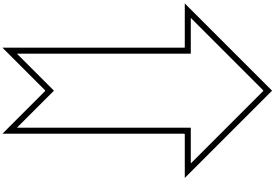 _____ côtés, _____ sommets, _____ angles droits

C 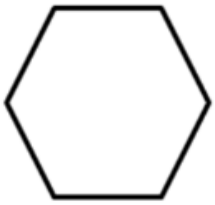 _____ côtés, _____ sommets, _____ angles droits

D 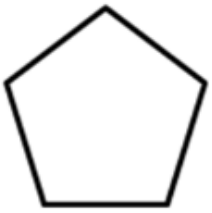 _____ côtés, _____ sommets, _____ angles droits

Exercice 2

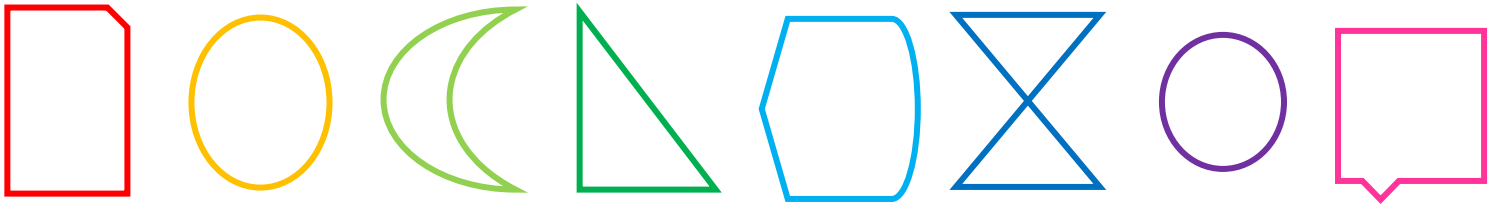

: Entoure les polygones.