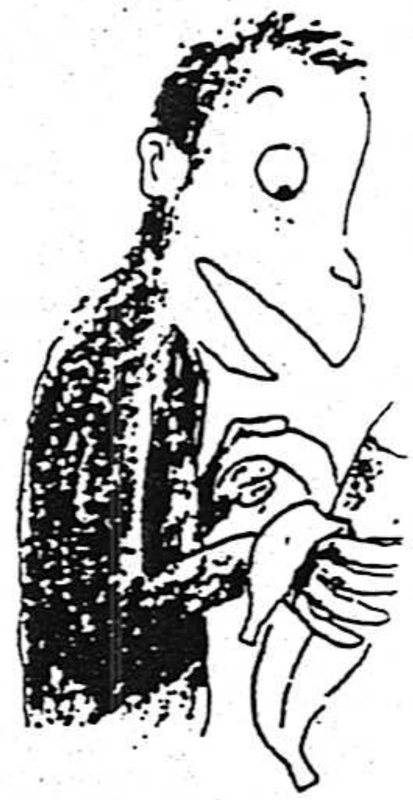

NO 4+1

●	1 un	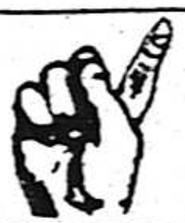
● ●	2 deux	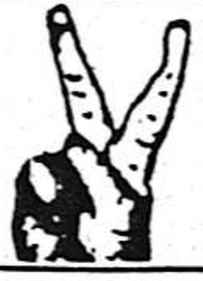
● ● ●	3 trois	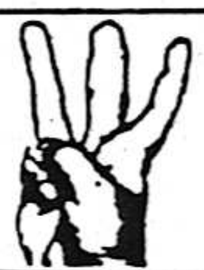
● ● ● ●	4 quatre	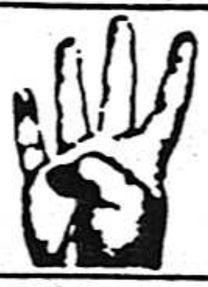
● ● ● ● ●	5 cinq	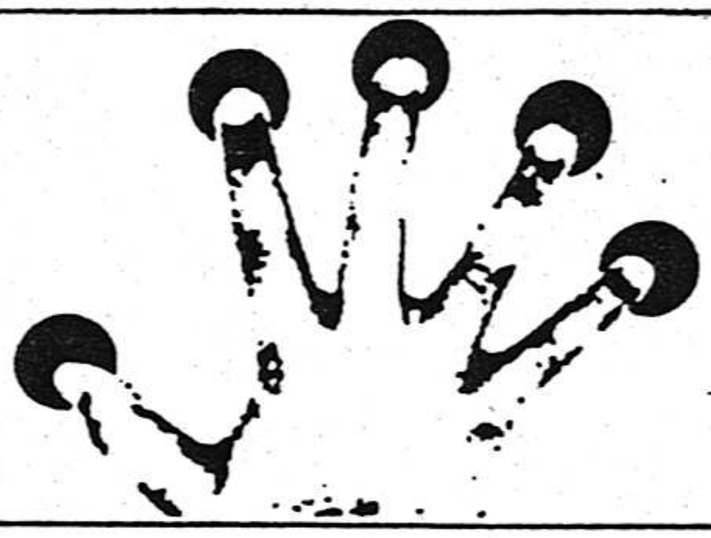

Entoure le chiffre correct avec un crayon de couleur.

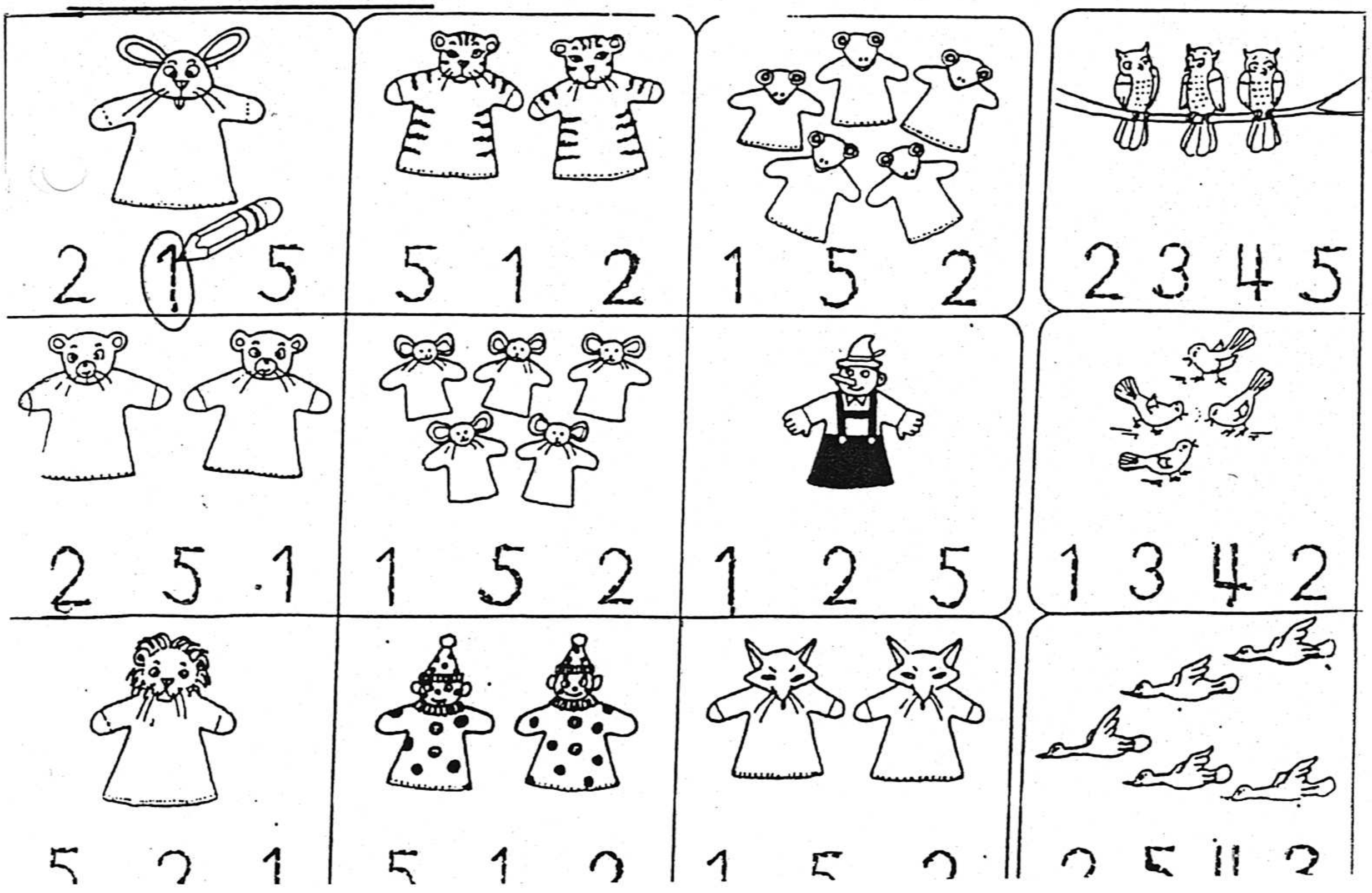

zéro	un	deux	trois	quatre	cinq

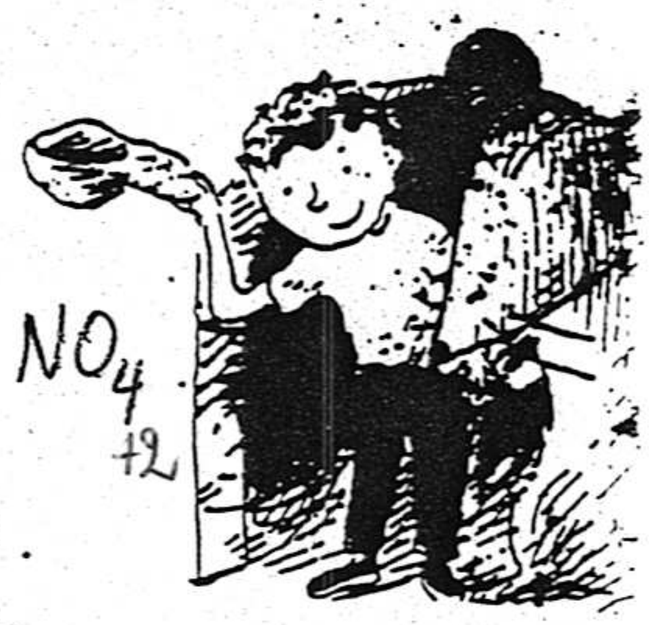

NO4
+2

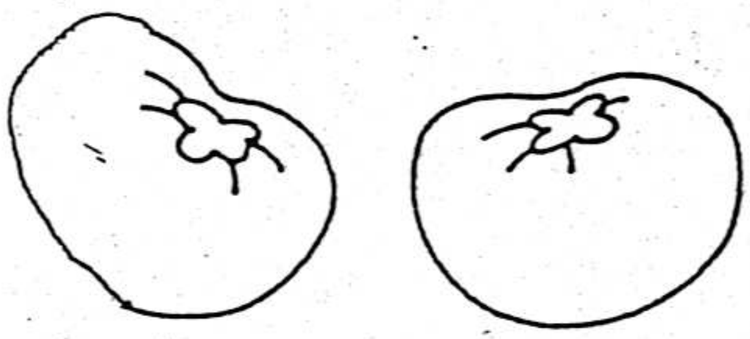

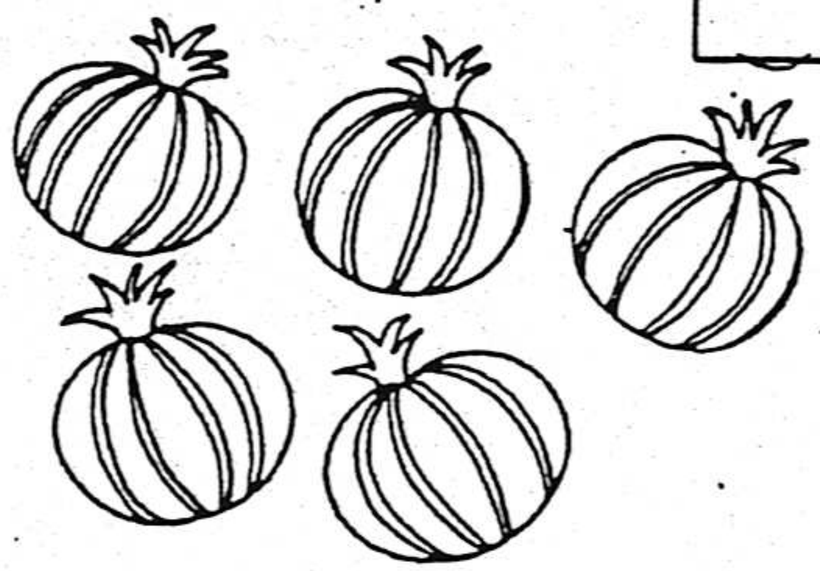

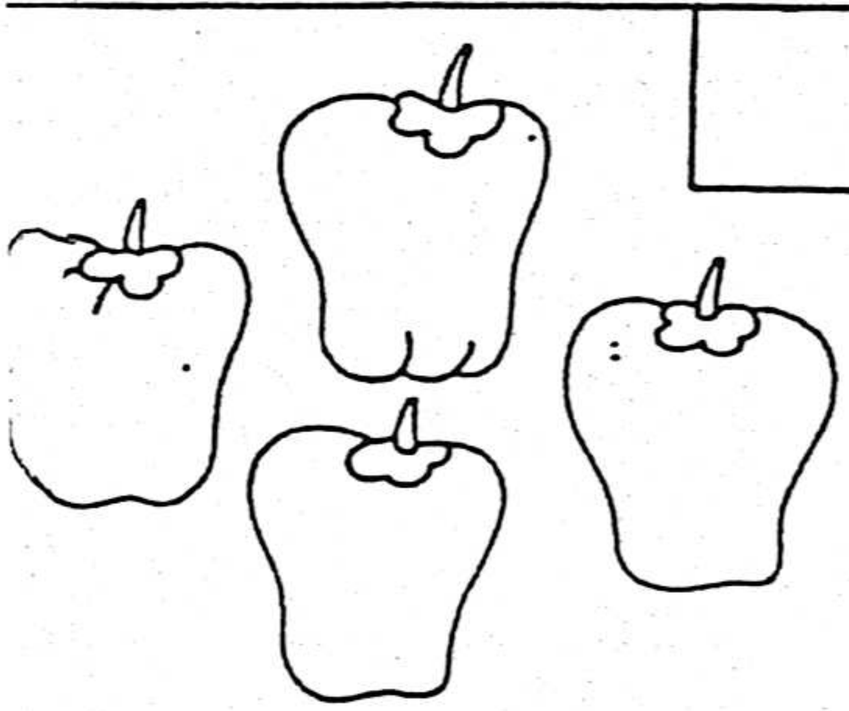

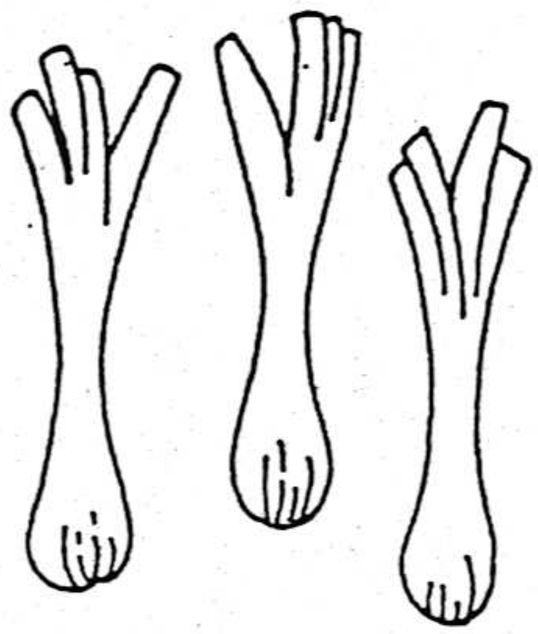

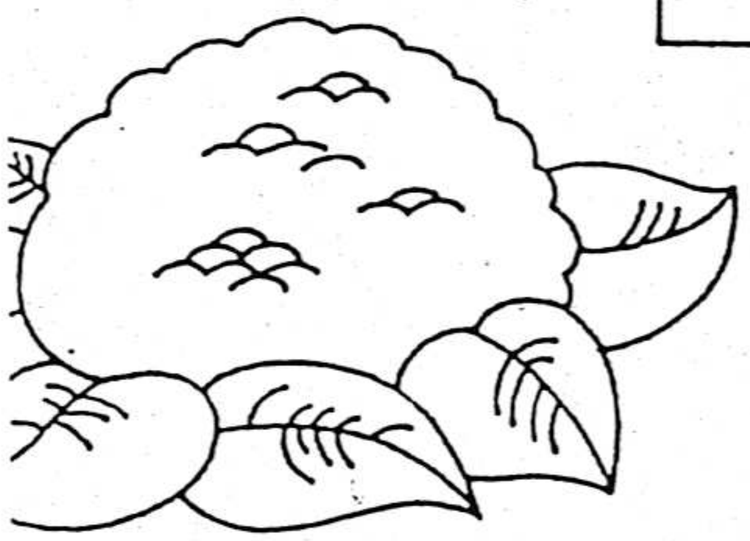

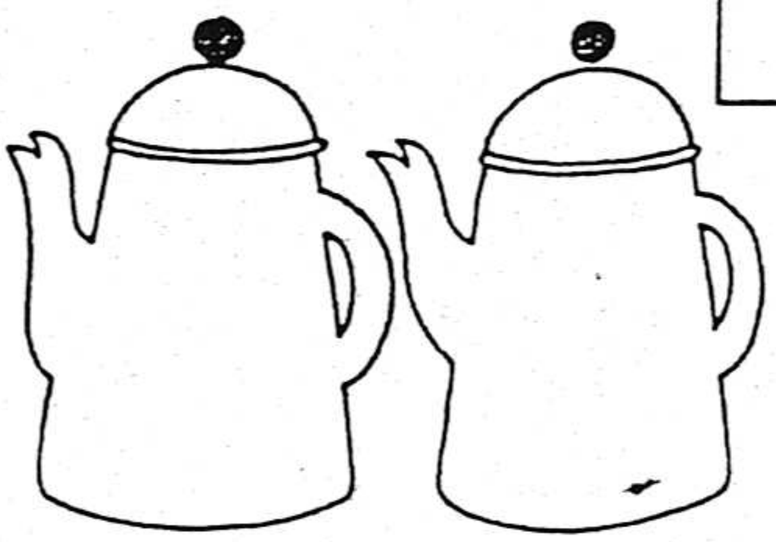

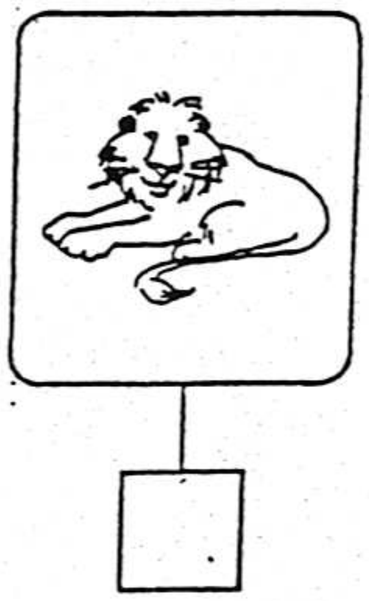

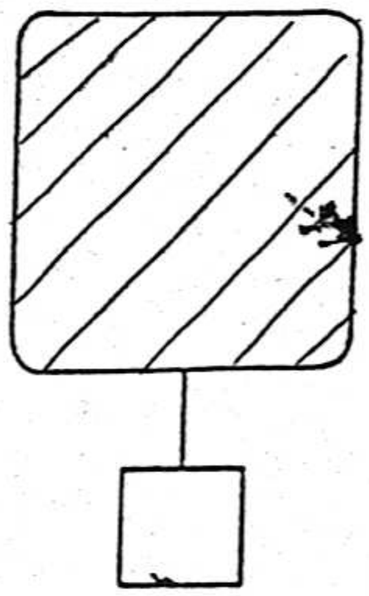

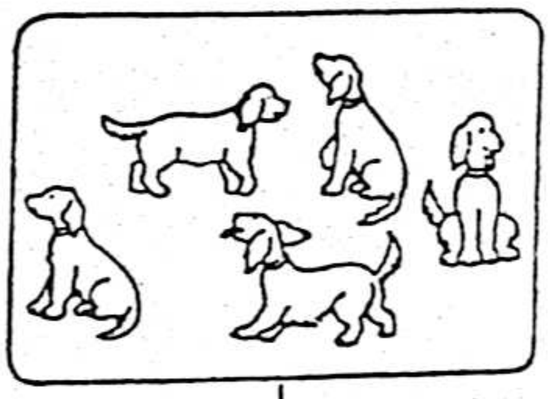

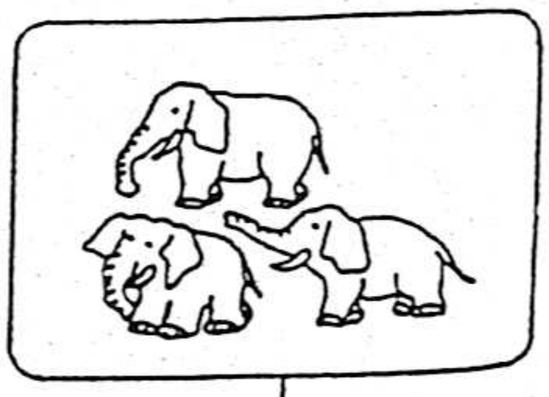

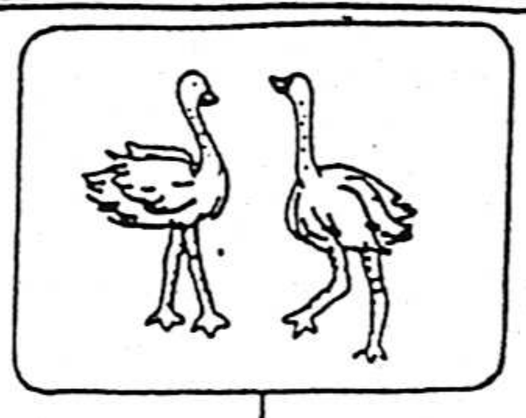

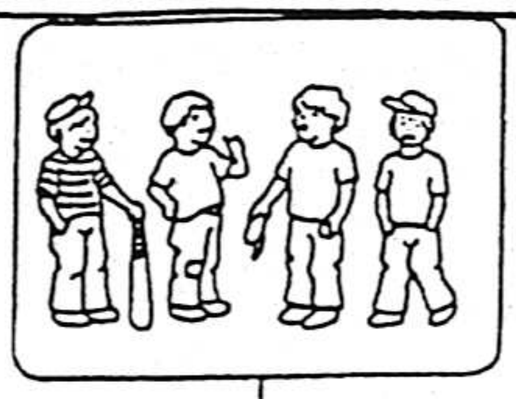

Écris les chiffres, puis complète.

Je compte ... Je choisis ... Je colorie. No4 +3

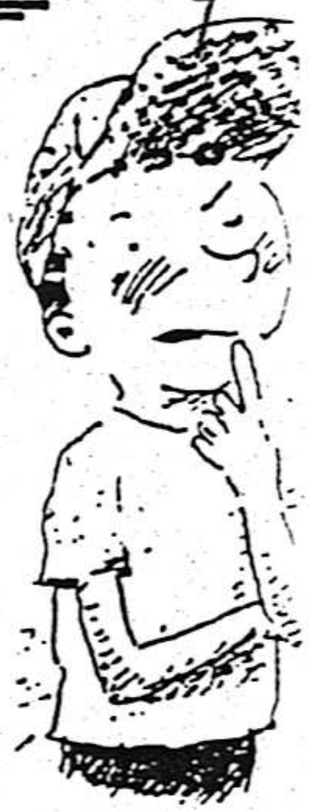

1.

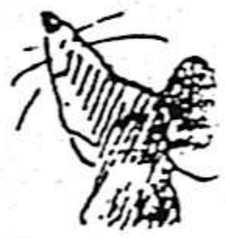

Colorie la quantité demandée.

	4
	3
	2
	5
	4
	3
	5

2. Choisis le chiffre correct

3 4 5	1 2 3 4 5	1 2 3 4 5	1 2 3 4 5

N04+6

3★ Les nombres de 1 à 5

Nom : .....

Date : .....

1

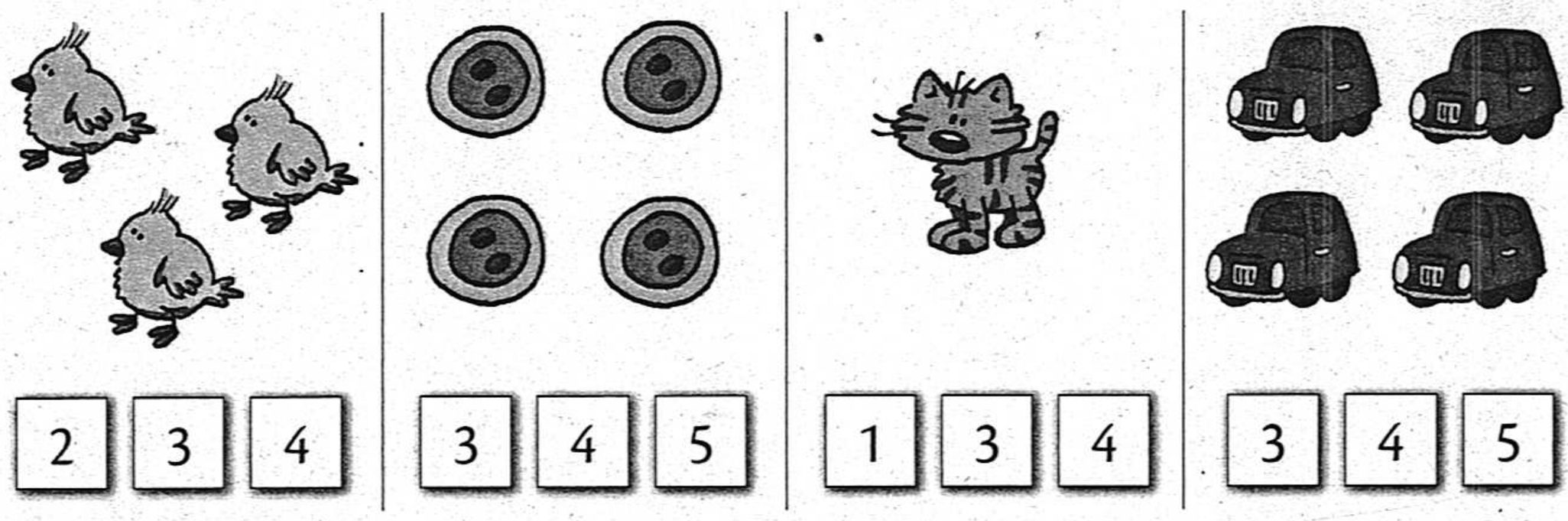

Barre les nombres qui ne correspondent pas au dessin.

2

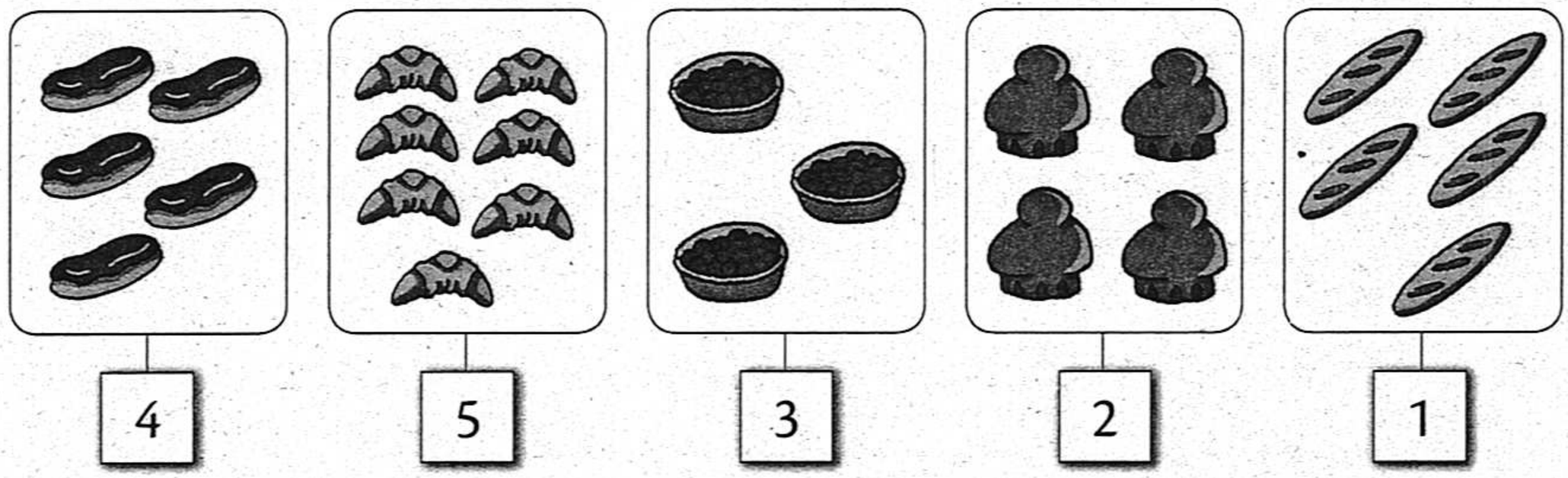

Barre les objets en trop.

3

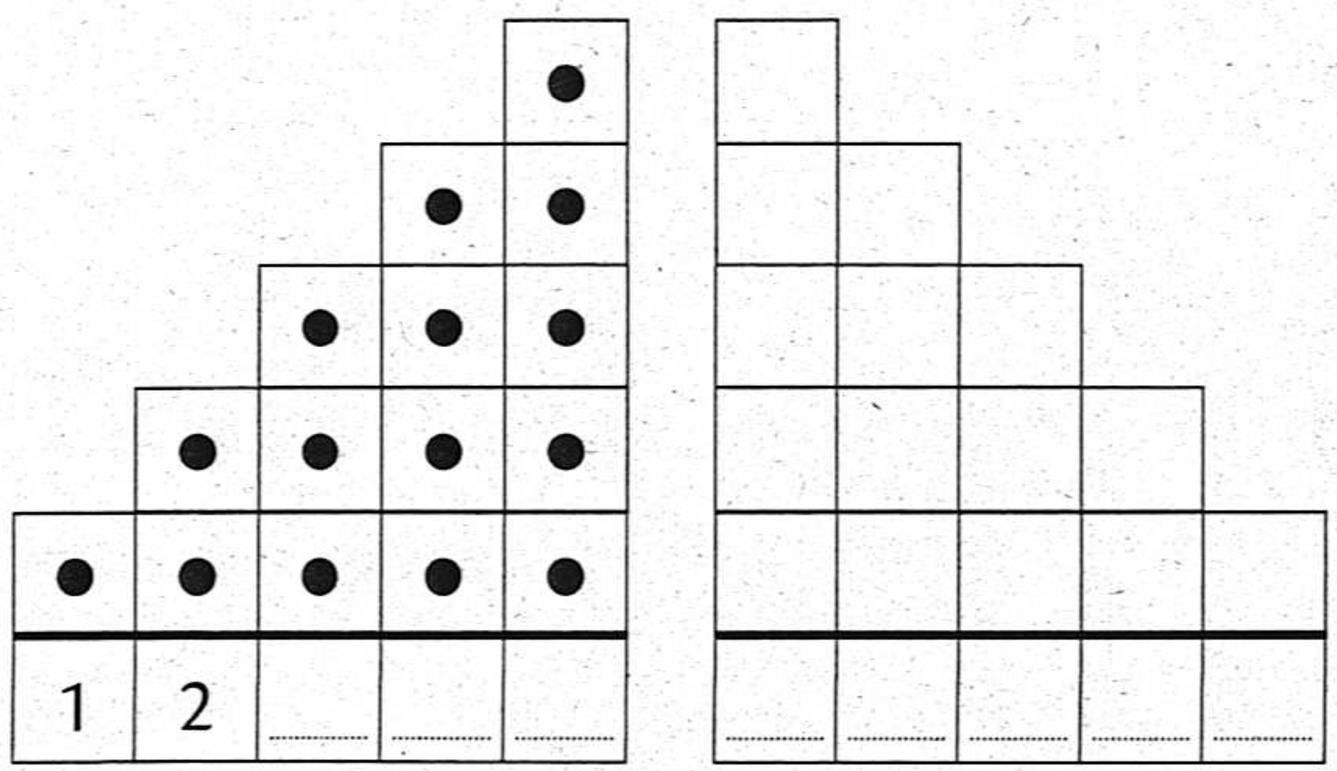

Complète avec des nombres et des billes.

© BORDAS/SEJER — Photocopie autorisée pour une classe seulement.

Les nombres de 1 à 5

F1

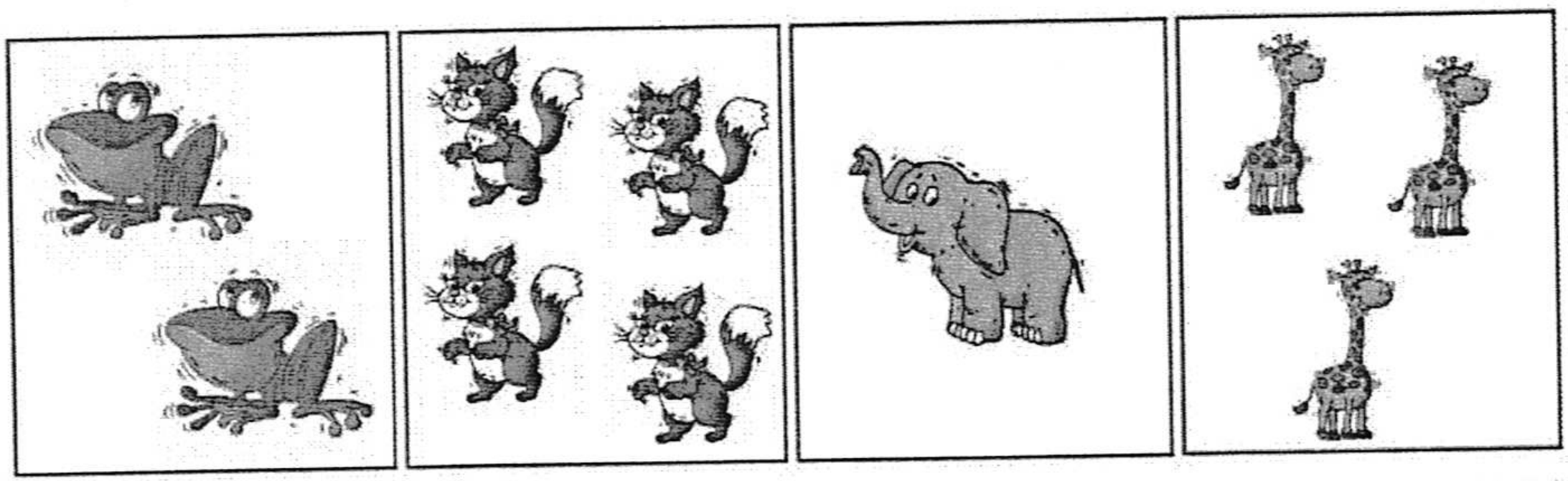

Relie chaque carte au bon nombre

1 — 2 — 3 — 4 — 5

Dessine le bon nombre de ronds.

4 | 2 | 5

Compte et coche le bon nombre.

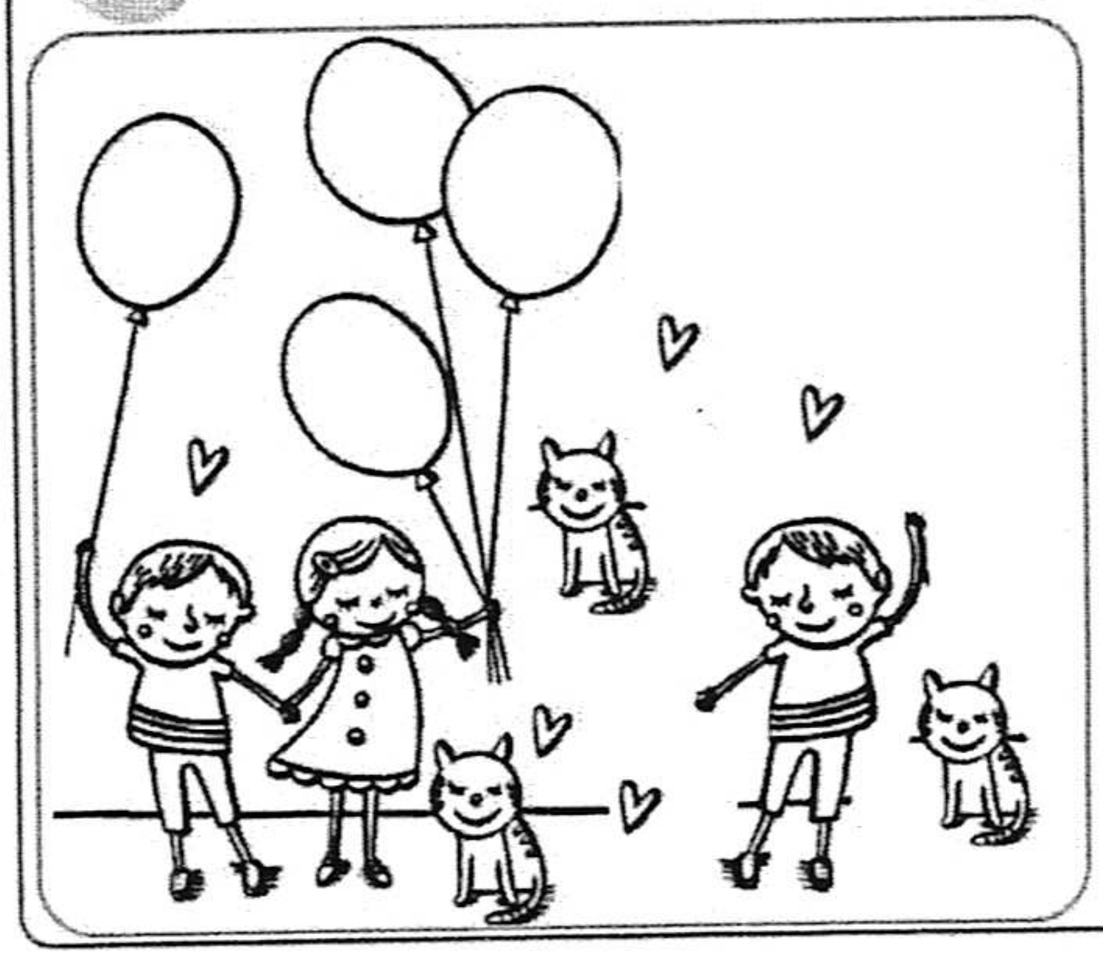

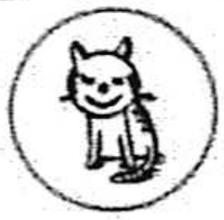

1	2	3	4	5

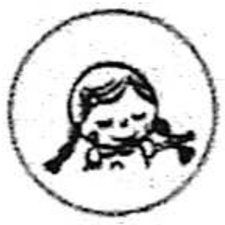

1	2	3	4	5

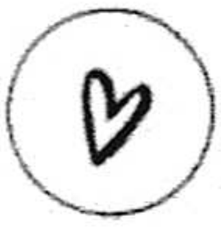

1	2	3	4	5

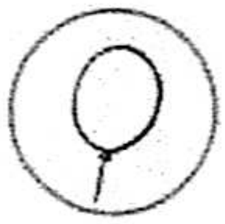

1	2	3	4	5

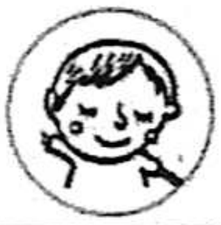

1	2	3	4	5

Les nombres de 1 à 5

F2

Compte et coche le bon nombre.

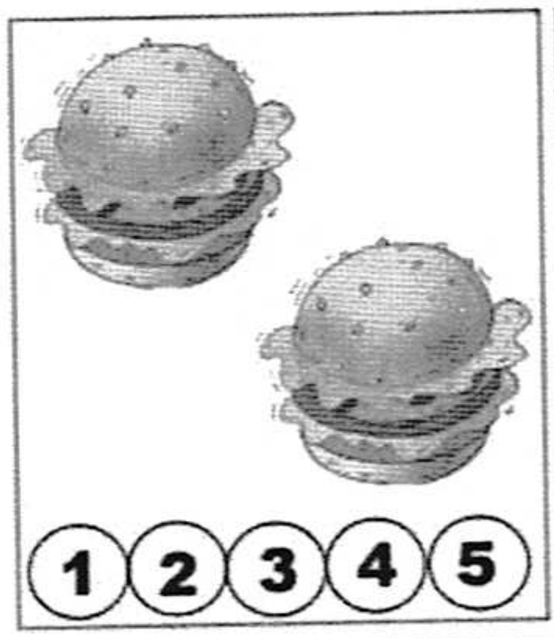

1 2 3 4 5

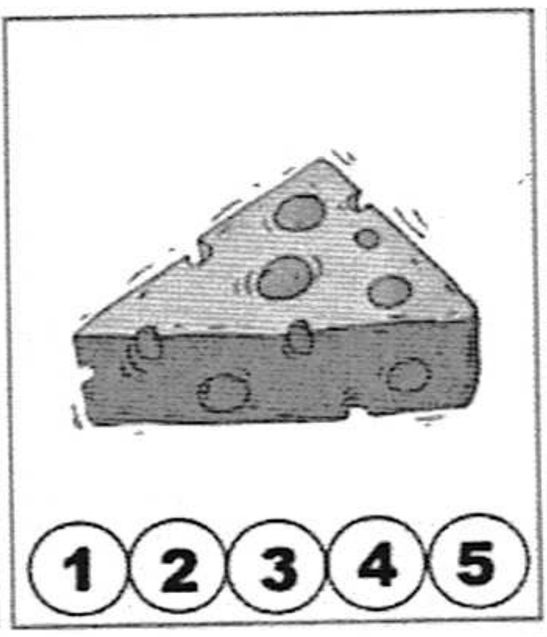

1 2 3 4 5

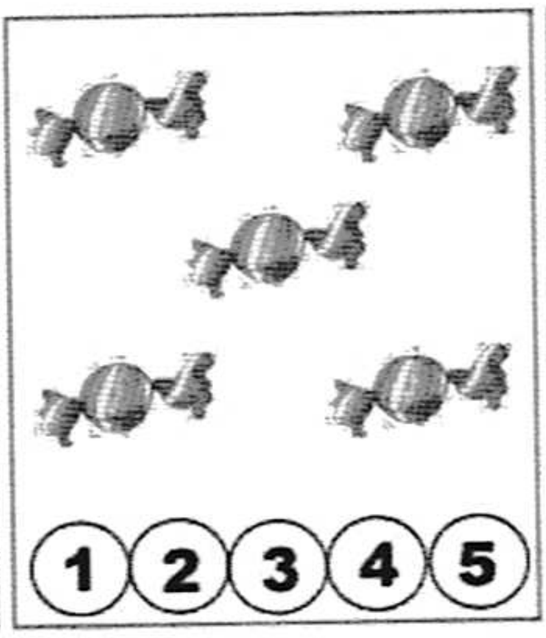

1 2 3 4 5

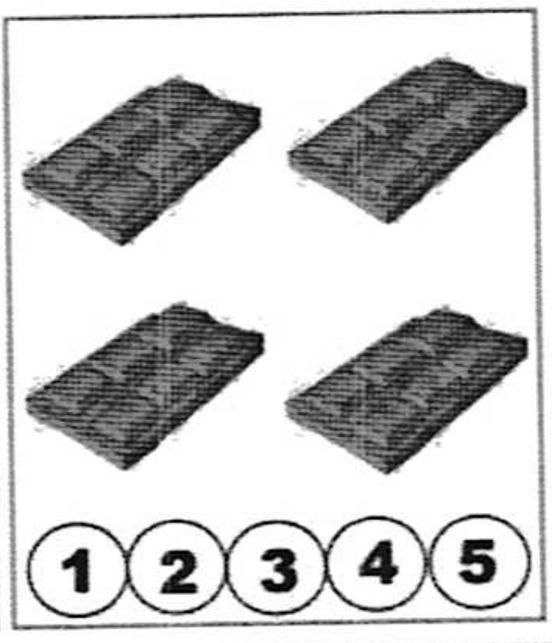

1 2 3 4 5

Complète les suites de nombres.

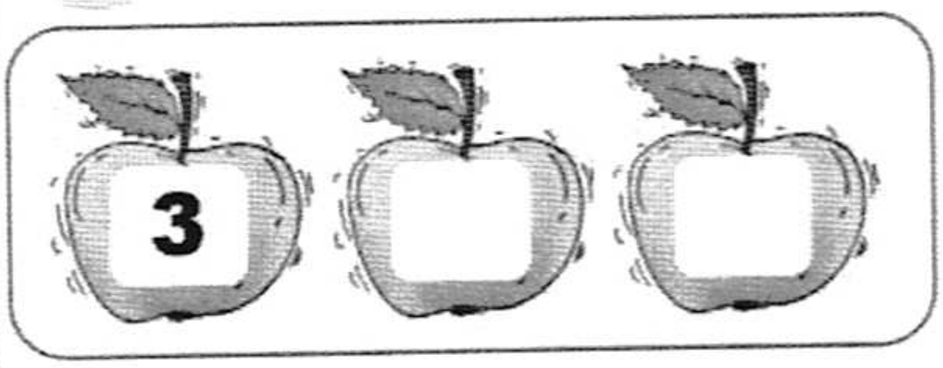

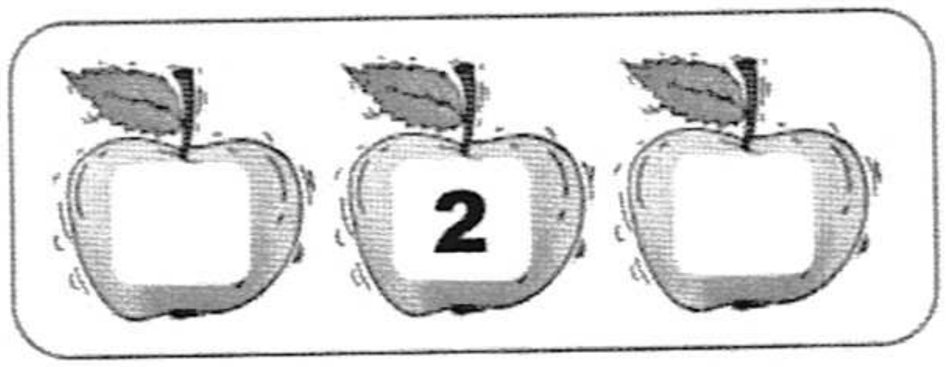

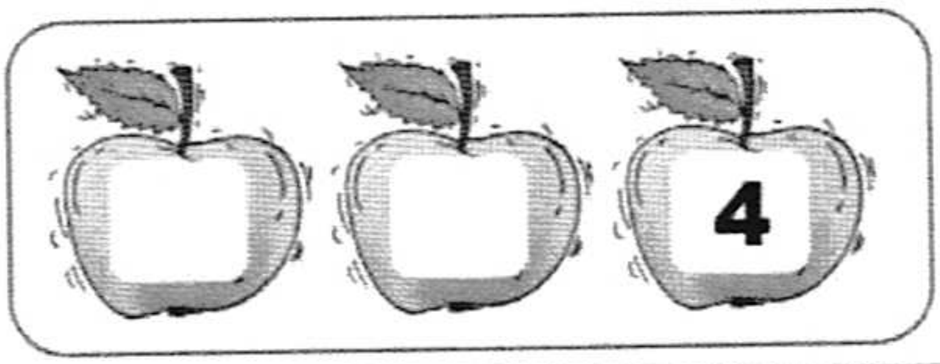

Compte et coche le bon nombre.

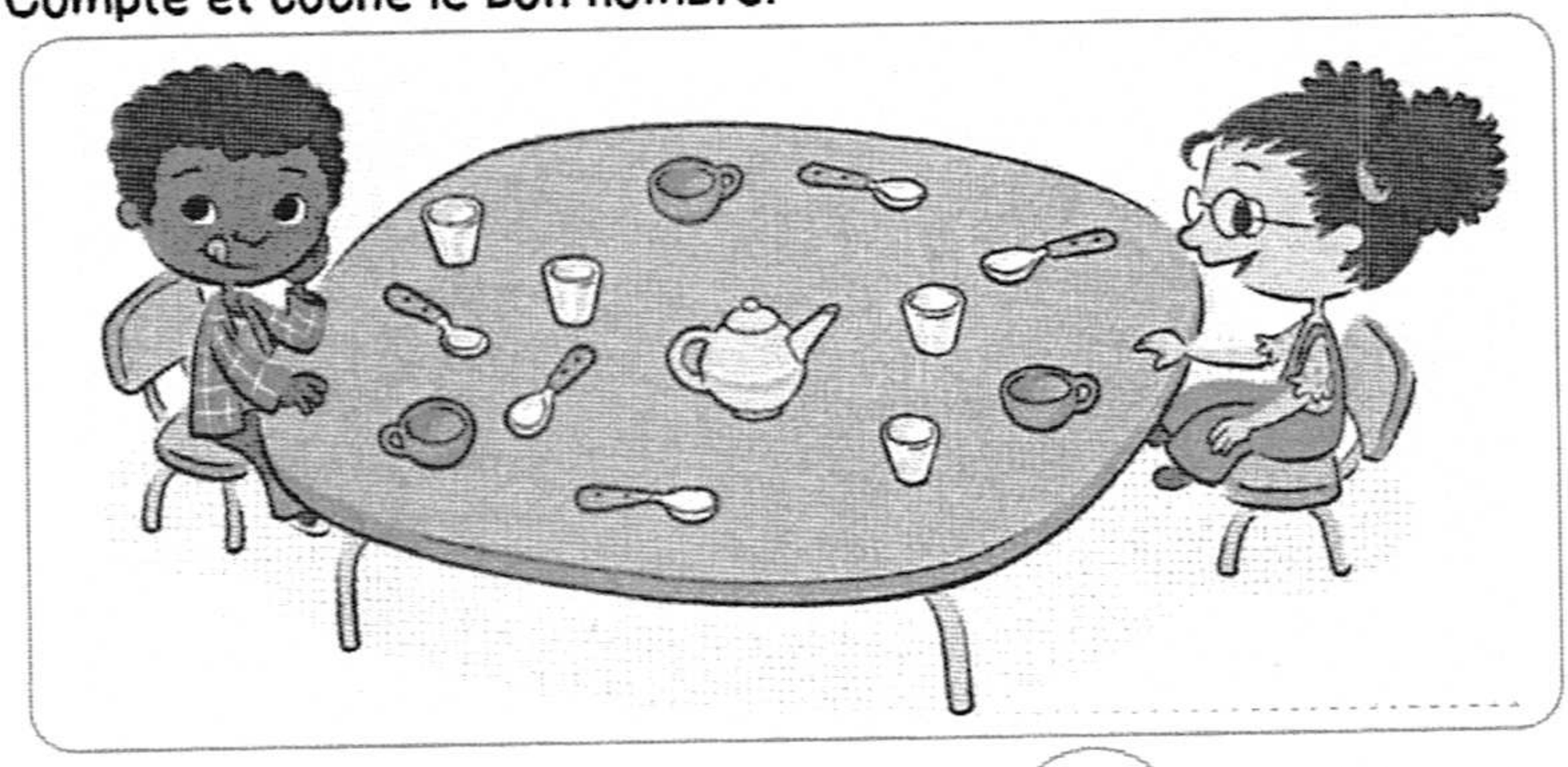

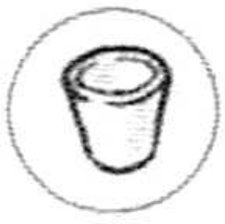

1	2	3	4	5

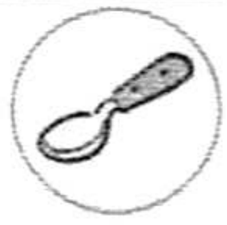

1	2	3	4	5

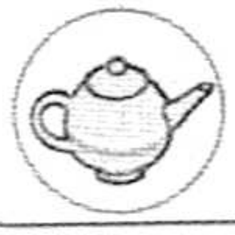

1	2	3	4	5

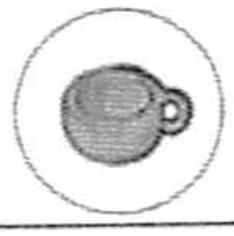

1	2	3	4	5

3★★ Les nombres de 1 à 5

Nom : .....

Date : .....

1

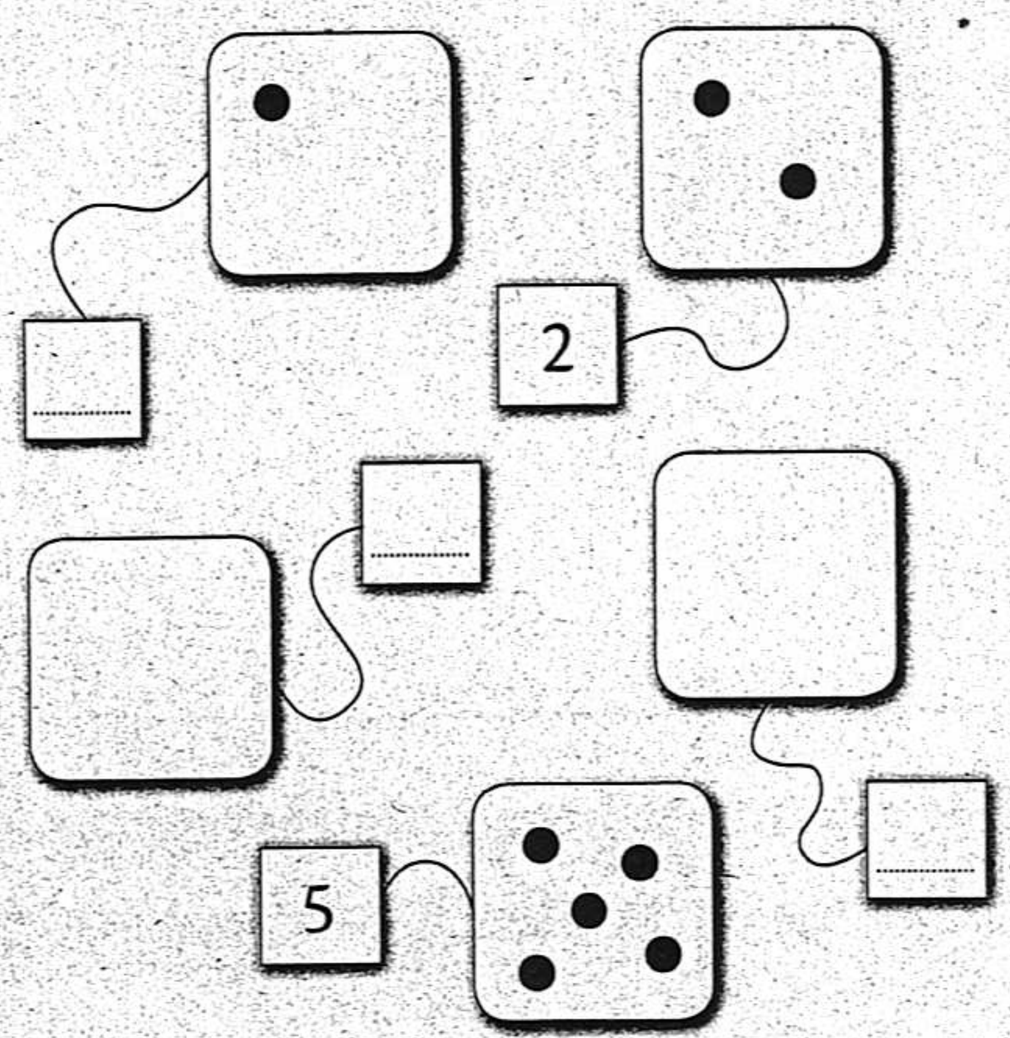

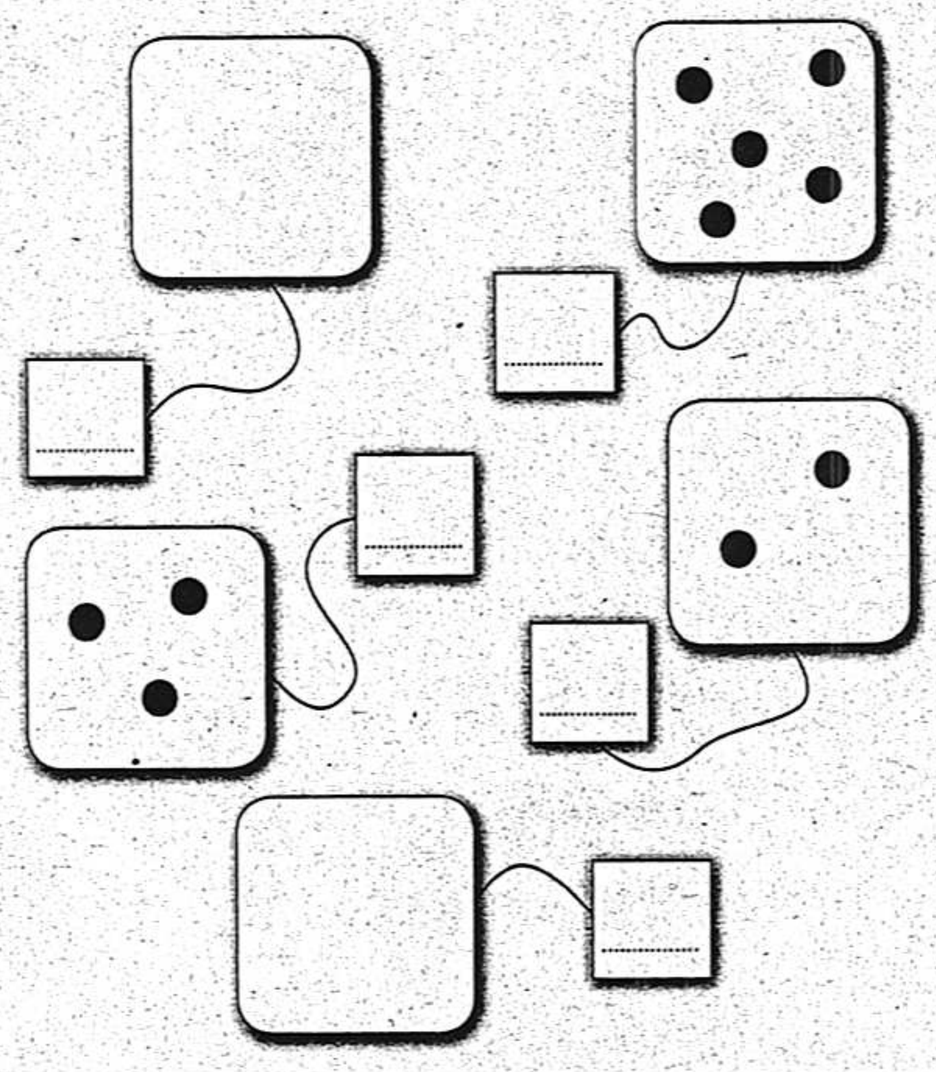

Dans chaque collection, il y a 5 jetons de 1 à 5 points.
Dessine les points qui manquent et **écris** les nombres.

2 **Écris** les nombres qui manquent entre 1 et 5.

2	5	4	3	.....	4	2	1	.....	.....

3

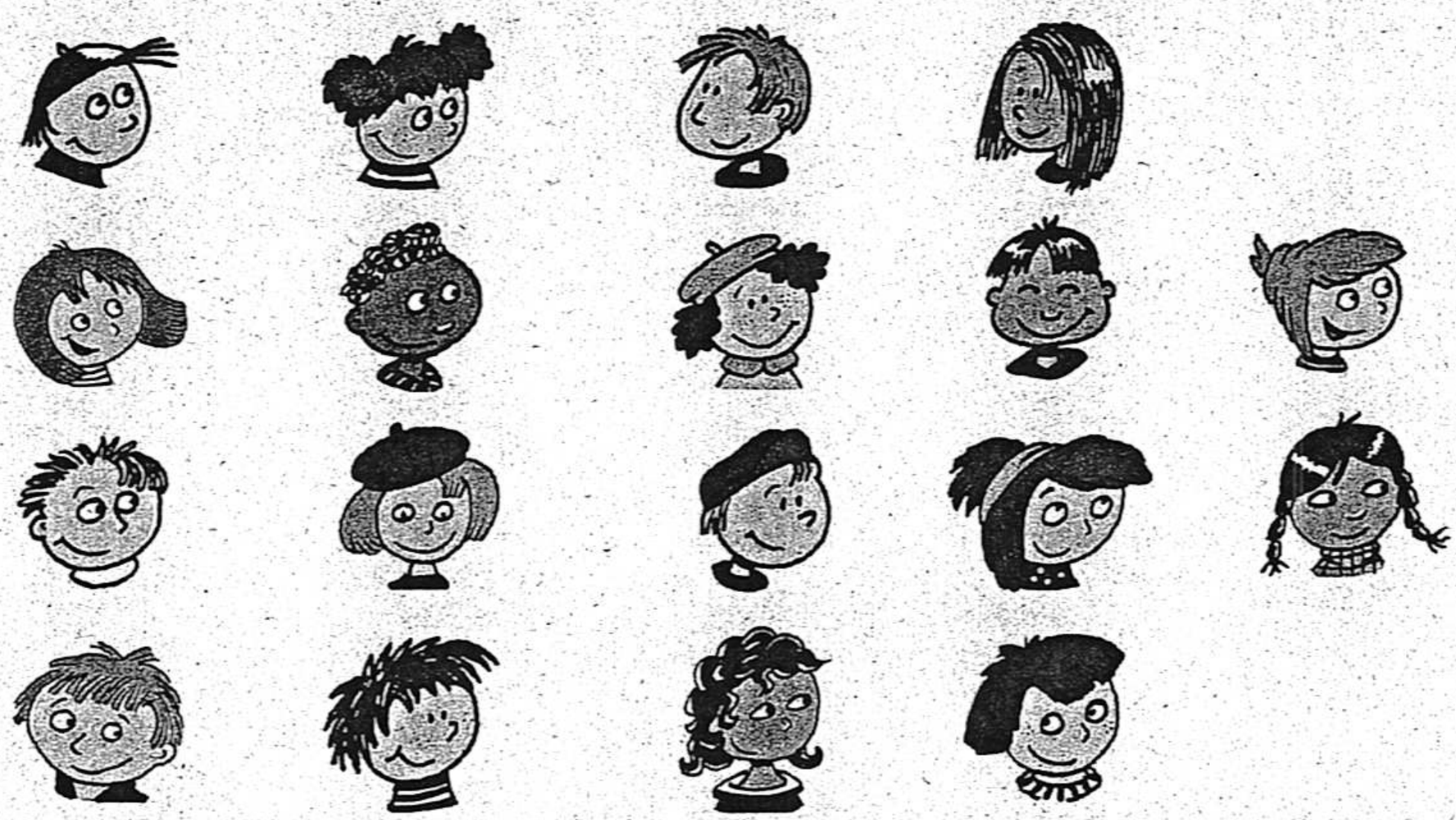

Entoure 5 filles, puis **entoure** 4 garçons. Attention, les traits ne doivent pas se croiser.

© BORDAS/SEJER — Photocopie autorisée pour une classe seulement.

Prénom : .....

lundi	MARDI	mercredi	jeudi	vendredi	samedi	dimanche

le .....

Mathématiques	Les nombres de 0 à 5

Devoir

1. Colorier les chiffres.

0 1 2 3 4 5

2.

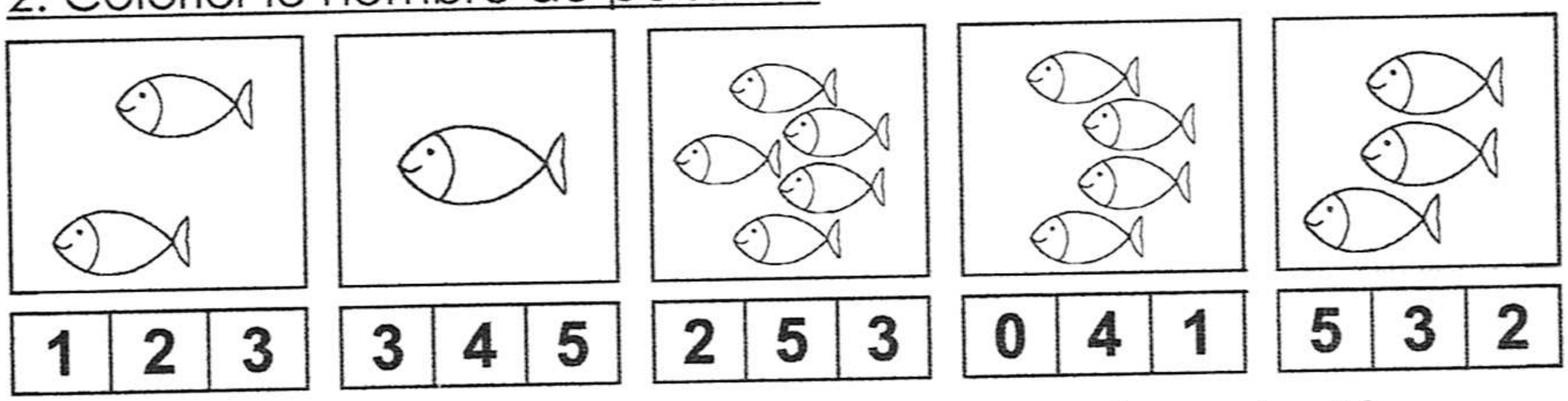

Colorier le nombre de poissons.

1 2 3	3 4 5	2 5 3	0 4 1	5 3 2

3.

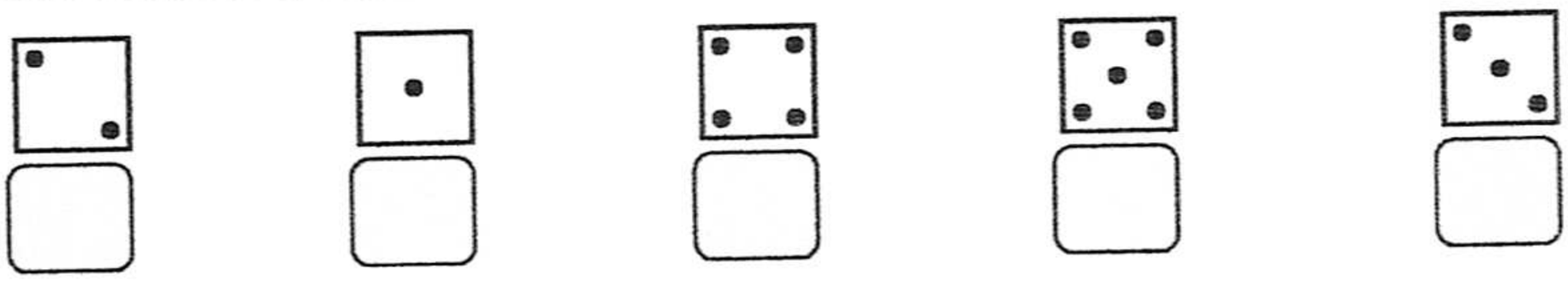

Ecrire le nombre correspondant à chaque face du dé.

4. Relier chaque collection au nombre d'objets.

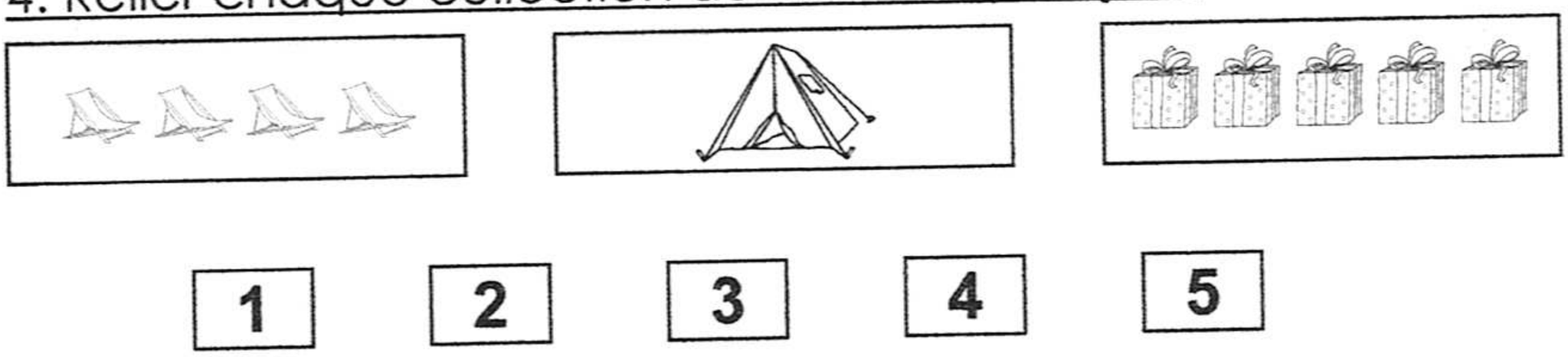

1 2 3 4 5

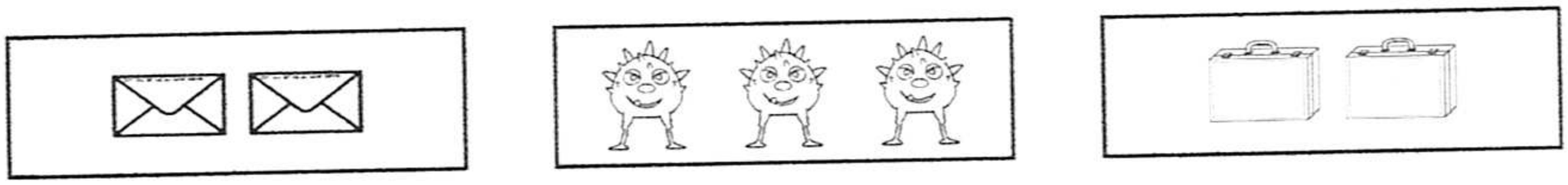

5.

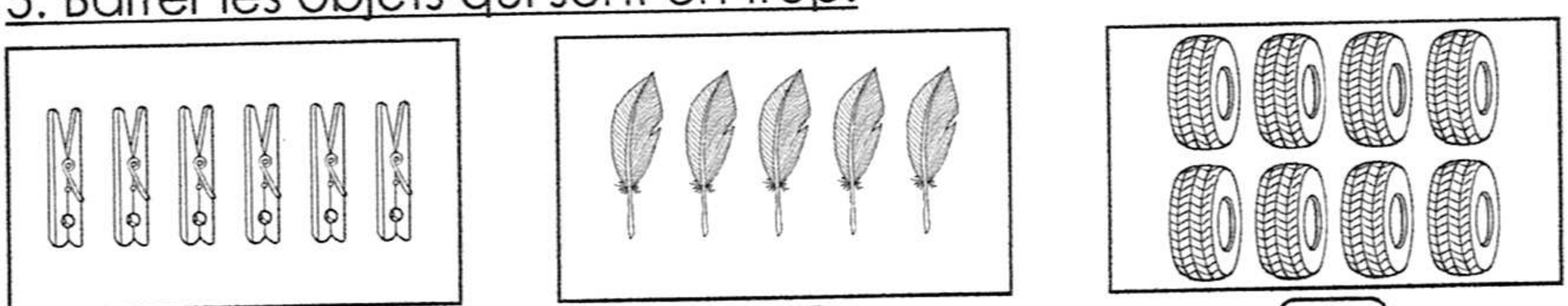

Barrer les objets qui sont en trop.

4 3 5

NO 4 44

Combien en vois-tu?

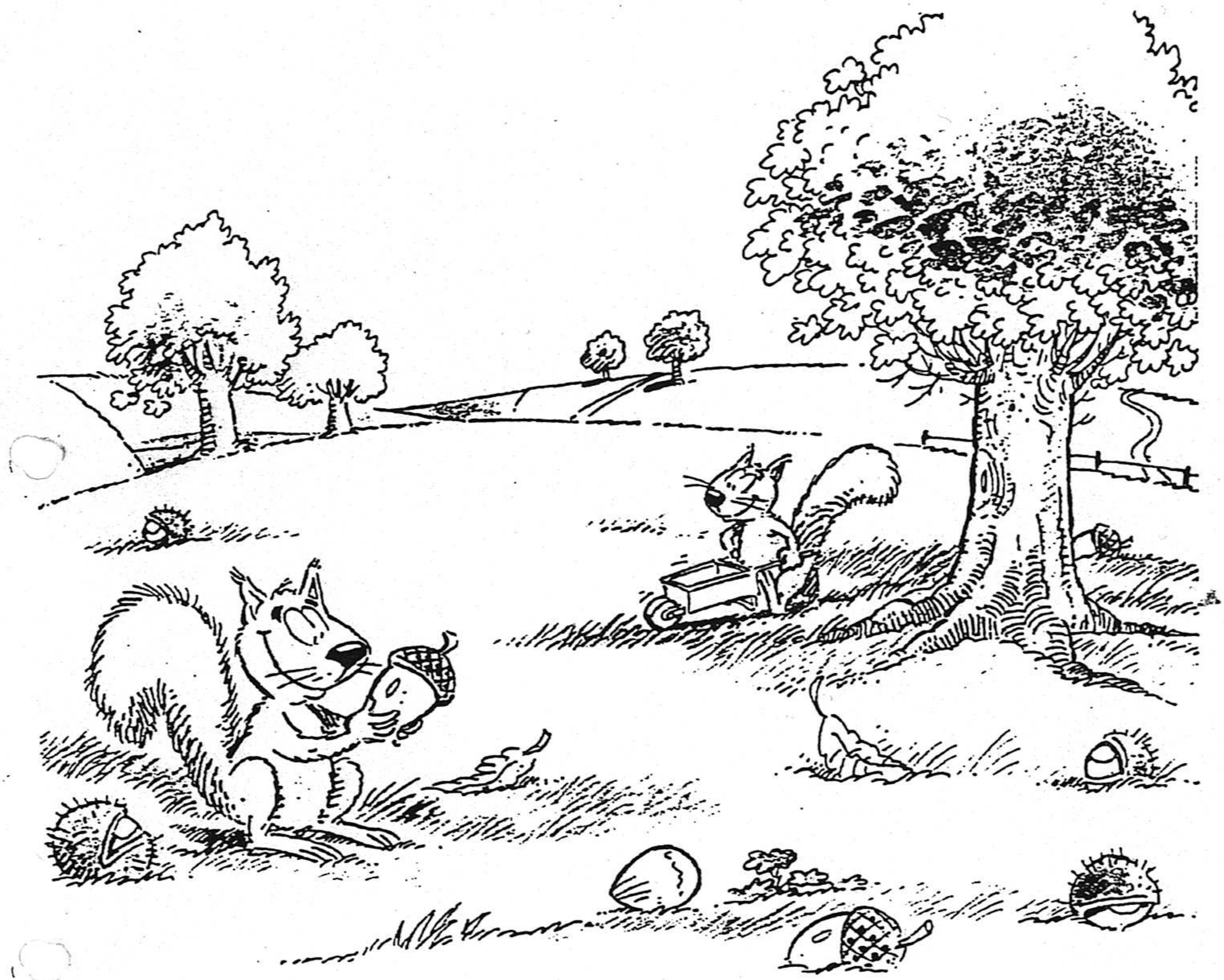

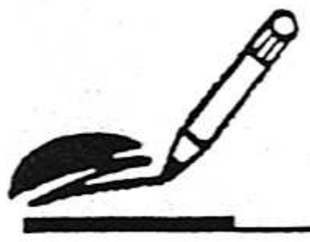

Colorie le bon total.

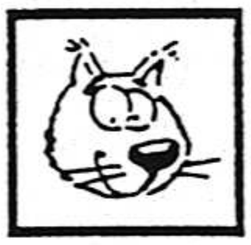

0 1 2 3 4 5

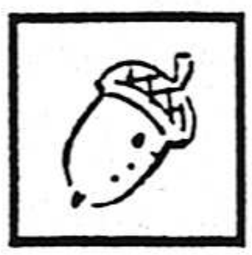

0 1 2 3 4 5

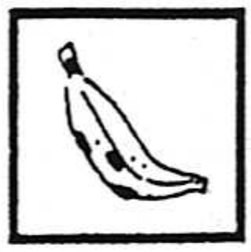

0 1 2 3 4 5

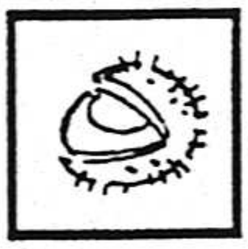

4 0 3 5 2 1

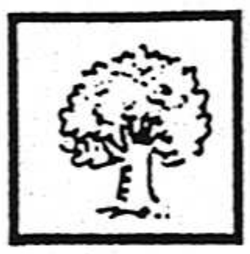

2 4 1 3 5 0

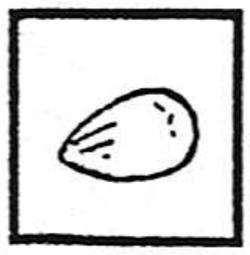

5 2 1 0 4 3

Prénom : .....

Soin : /1

lundi	MARDI	mercredi	jeudi	vendredi	samedi	dimanche

le .....

/20

Evaluation : les nombres de 0 à 5

Ecris le nombre correspondant à chaque face du dé.

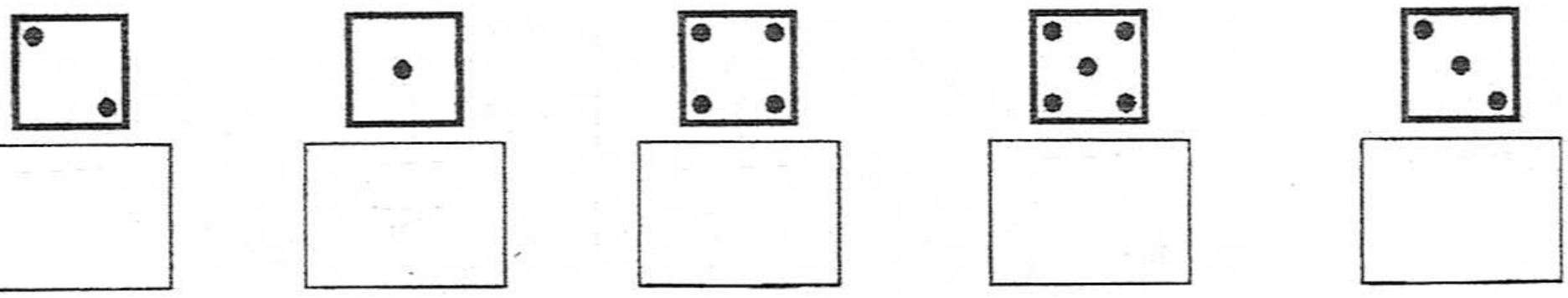

Dessine le nombre d'objets indiqué.

5					

4					

3					

2					

Compte les objets.

	●				
	●	●			

	●	●	●		
	●	●			

	●	●			
	●	●			

	●				
	●				

Relie chaque collection au nombre d'objets

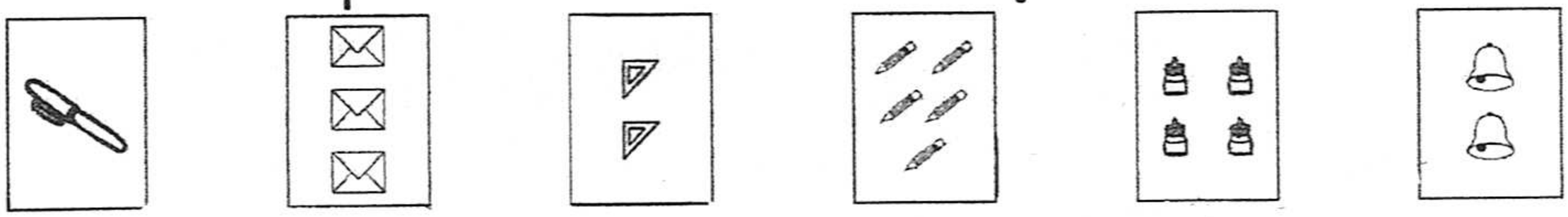

1 2 3 4 5

Je compte vite ... 1 -> 5 : contrôle

NO 4+8

1)

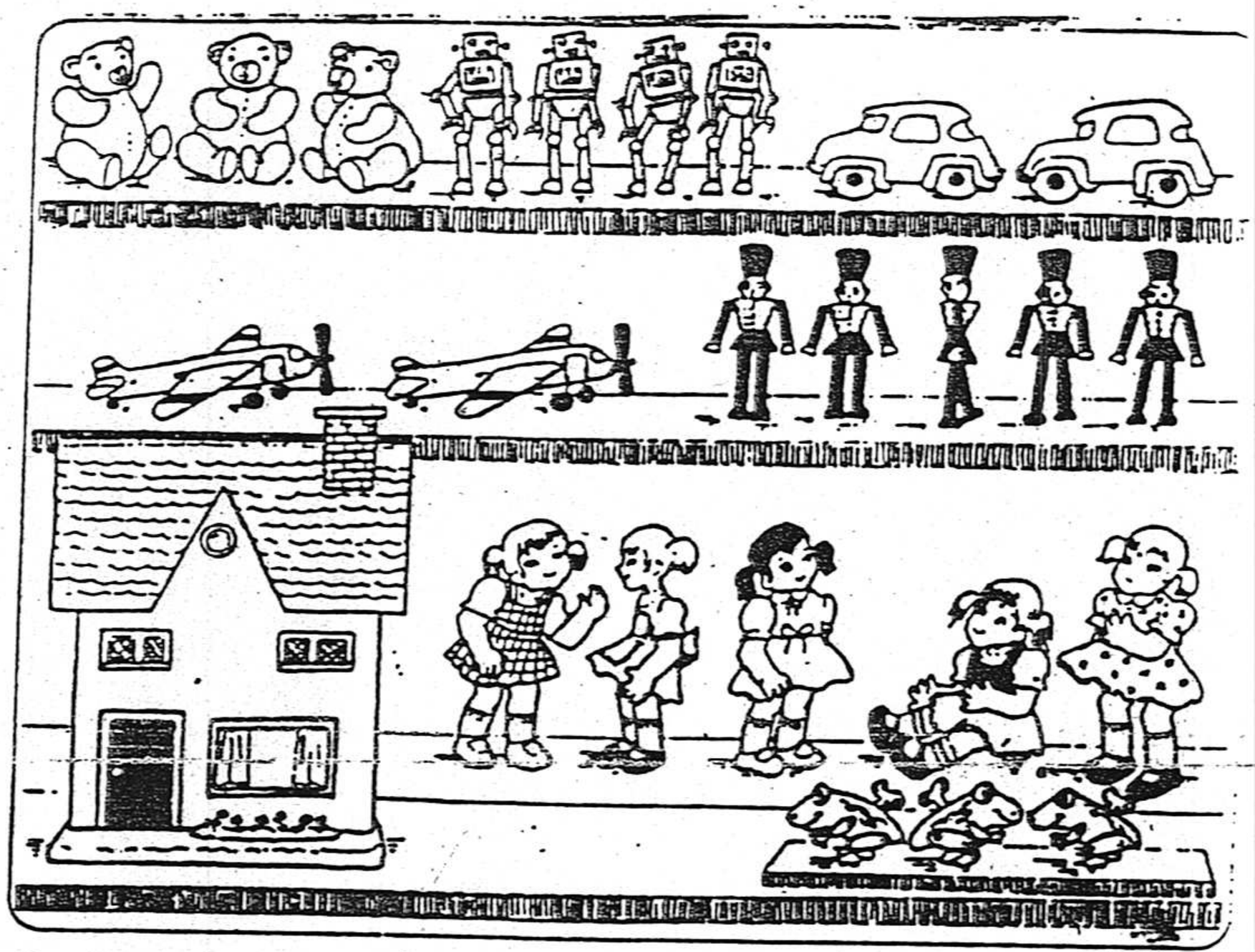

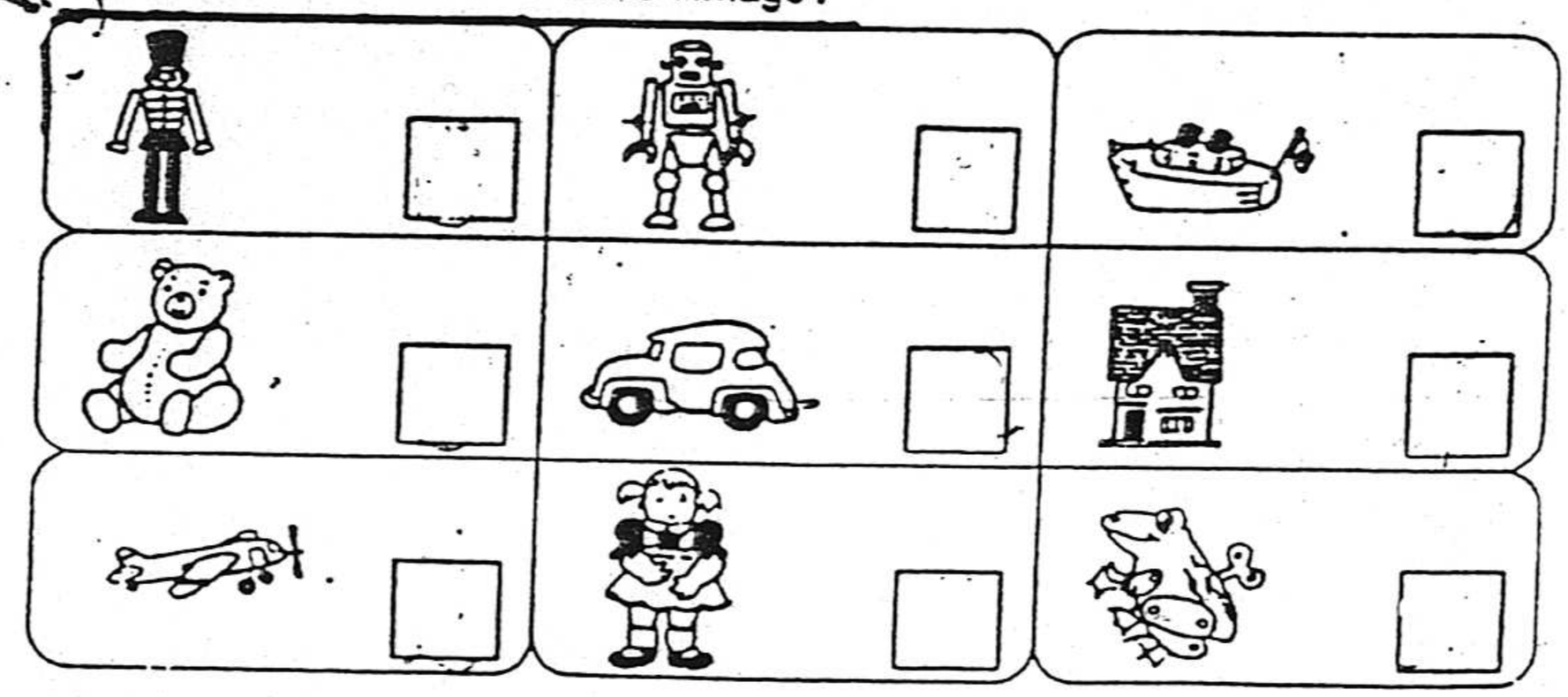

Observe et complète.

/10

Combien en retrouves-tu dans l'image ?

2) Complète

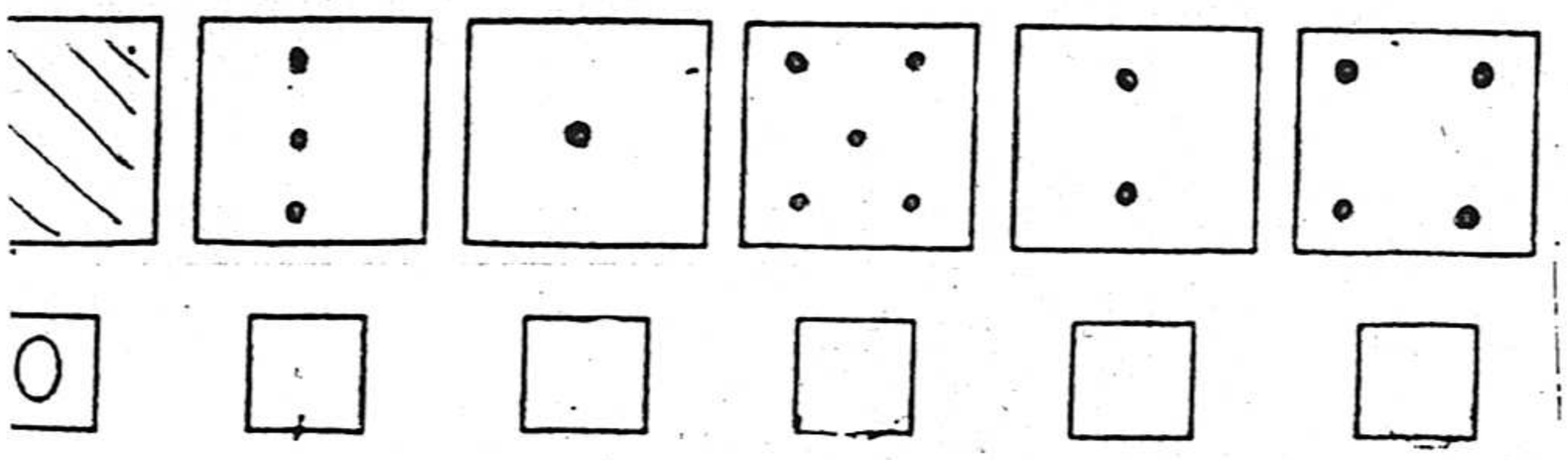

0

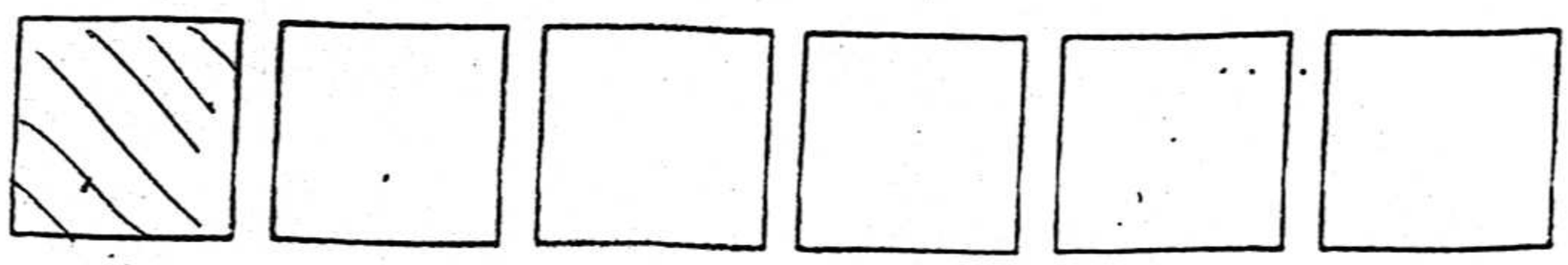

0 5 2 4 3 1

Nom : ..... Date : ..... Dépassement

Dénombrer de 1 à 5

1

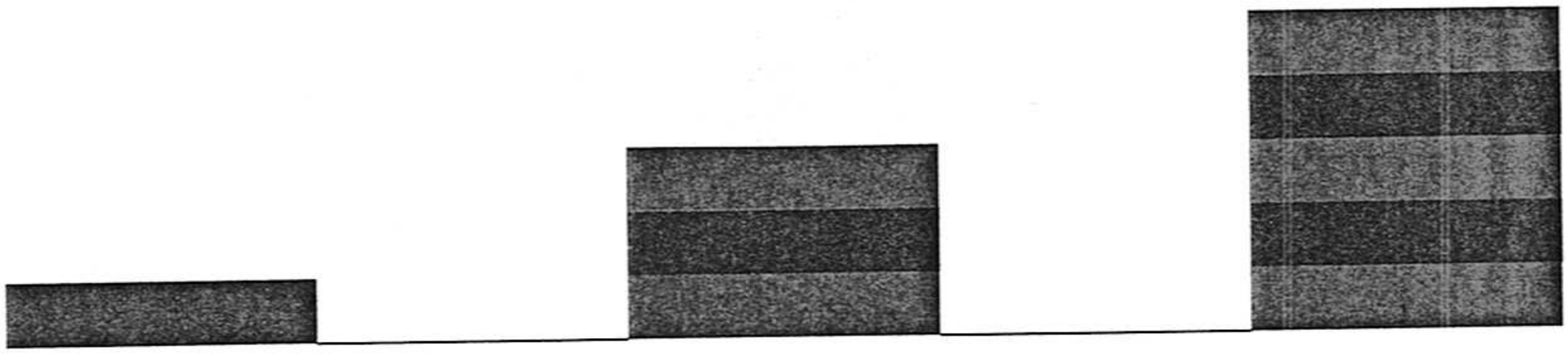

Construis les deux tours qui doivent se placer entre les deux autres.

2

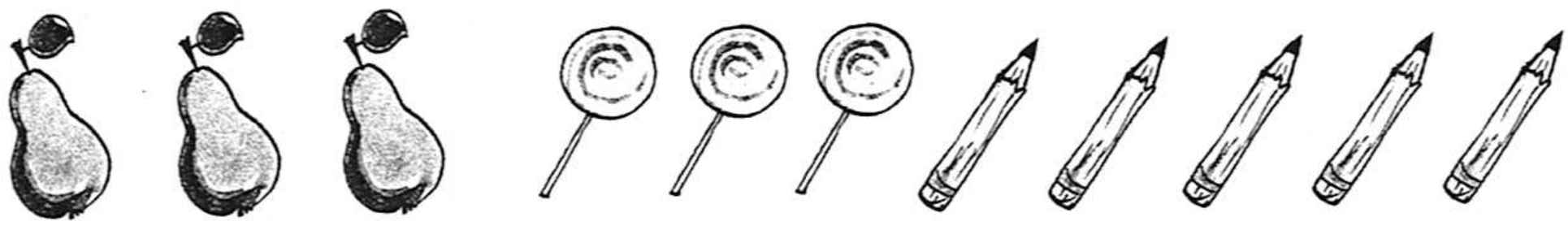

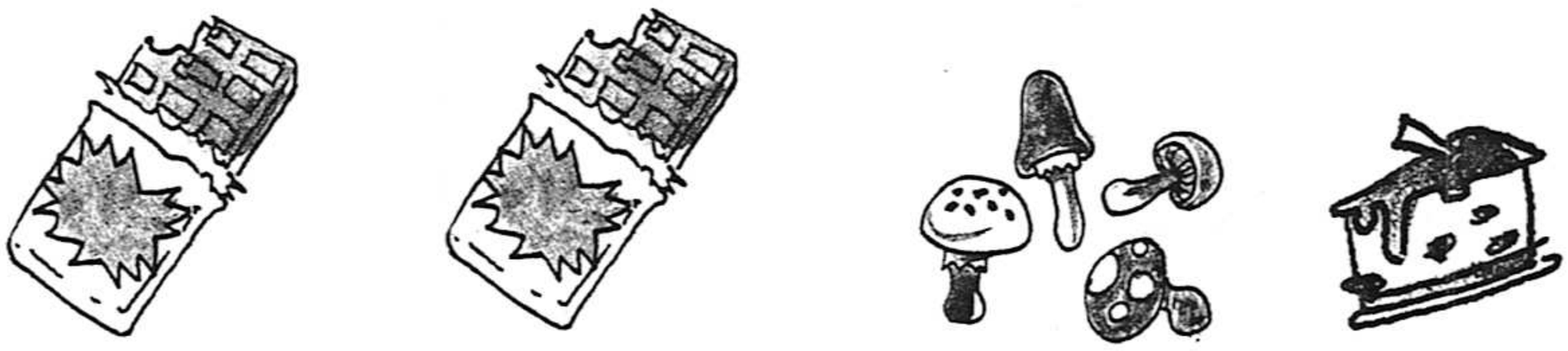

Regarde bien ce que papa a mis dans le caddie au magasin. Explique en écrivant avec des mots.

Dans le caddie, il y a trois poires.

.....

.....

.....

.....

.....

.....

.....

.....

.....

.....

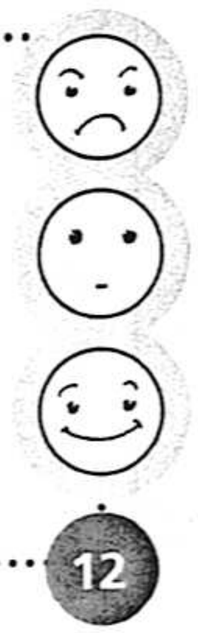