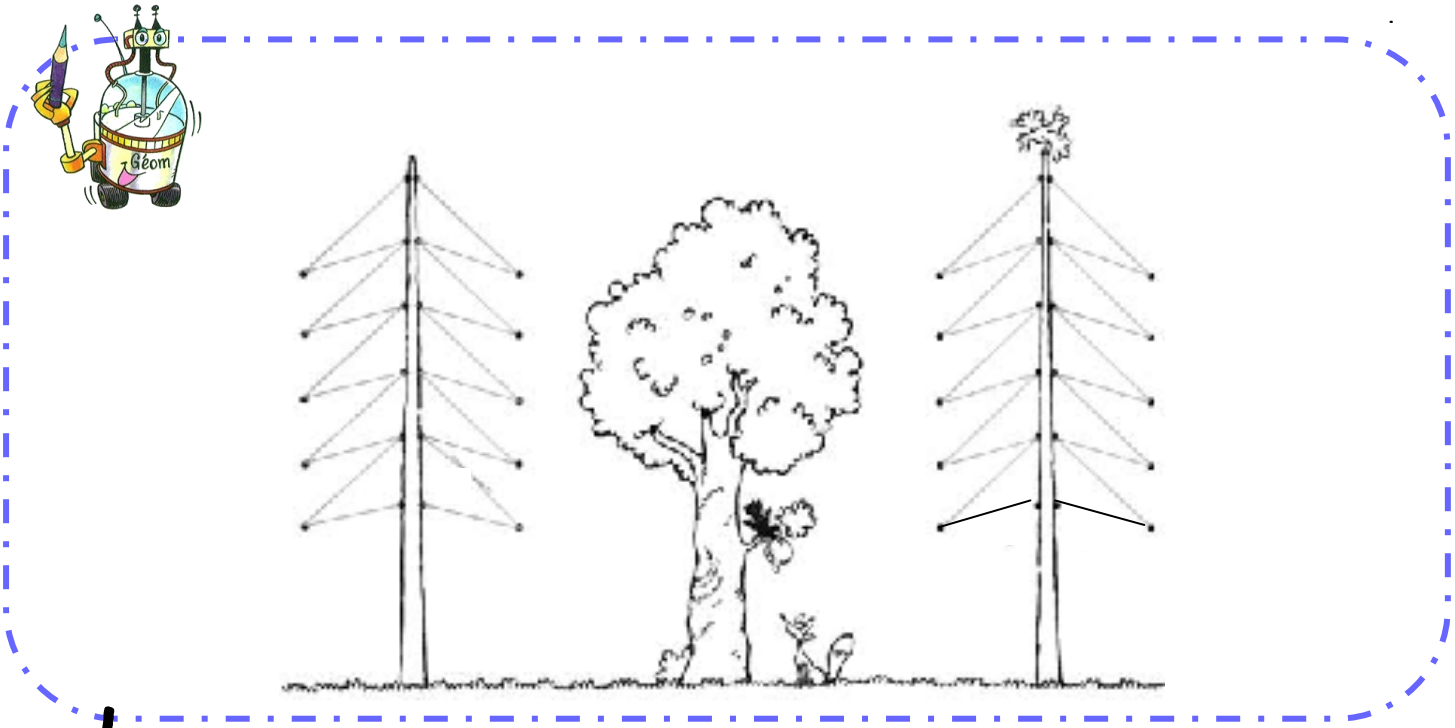

Trace à la règle comme le modèle de Géom.

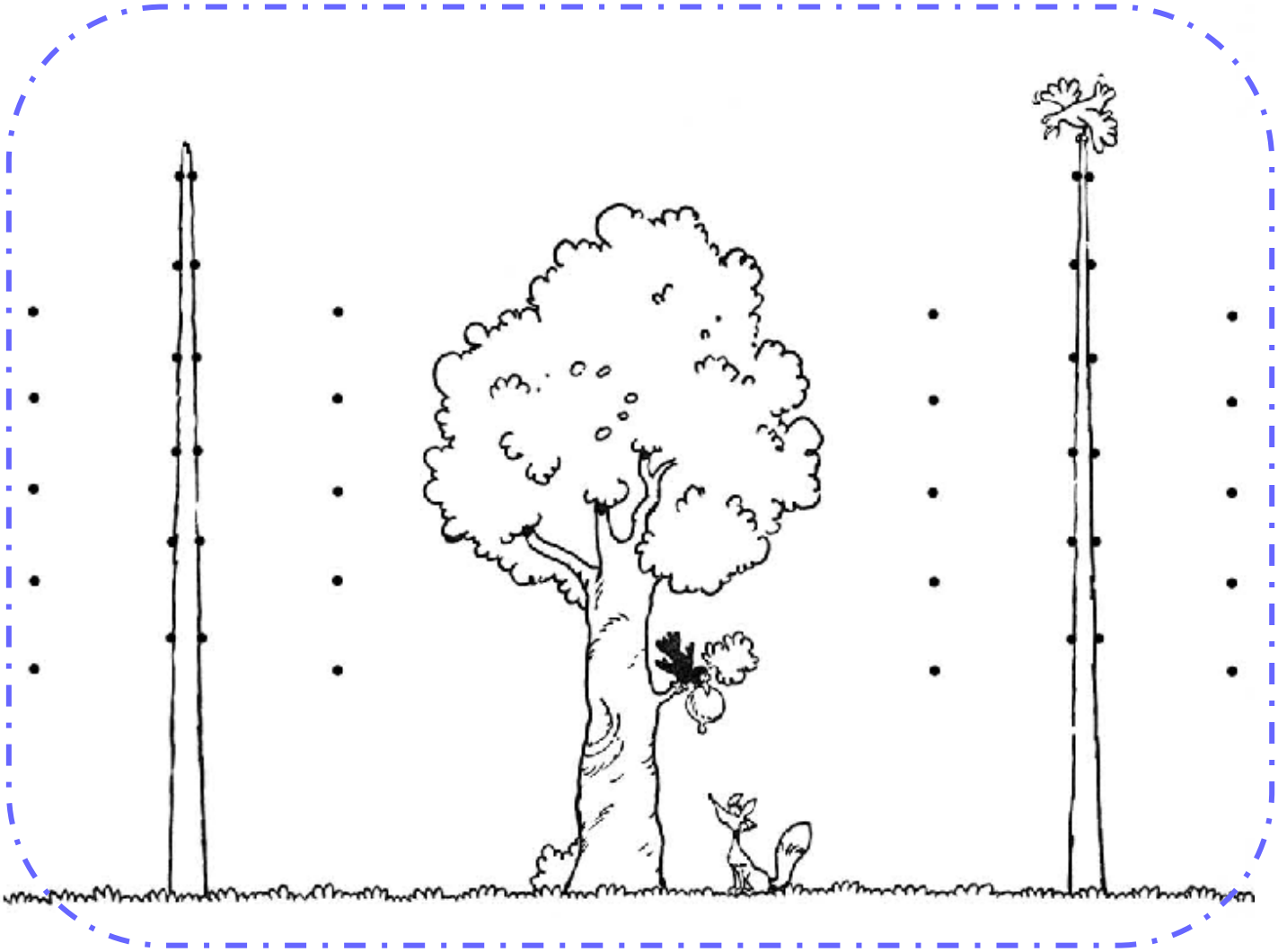

Dessine comme les points comme Dédé

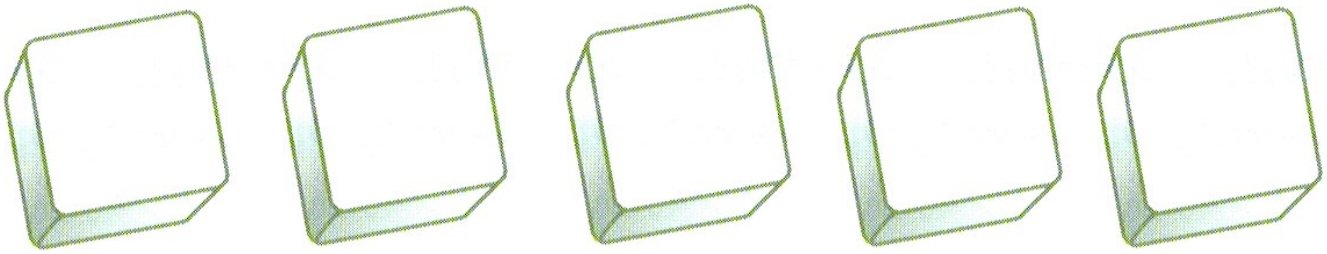

1 2 3 4 5

Imagine ce que voit la maitresse et complète l'égalité.

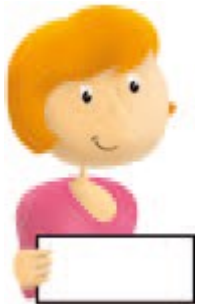

5 - 1 =	6 - 3 =
6 - 2 =	5 - 4 =
4 - 1 =	6 - 1 =

Ecris et Calcule.

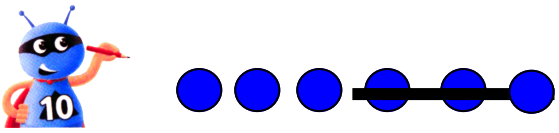

..... - ..... = ...

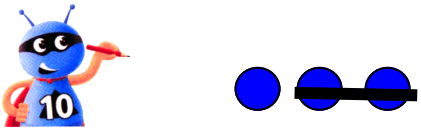

..... - ..... = ...

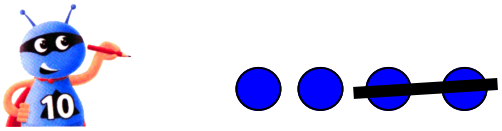

..... - ..... = ...

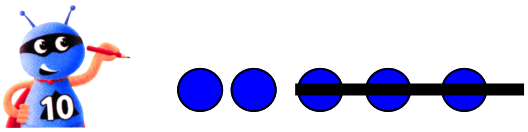

..... - ..... = ...