5 lapins 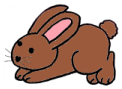

Combien de lapins sont dans la cabane ? 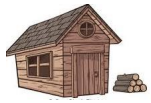

1

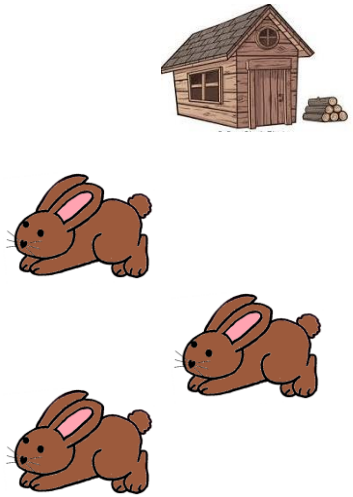

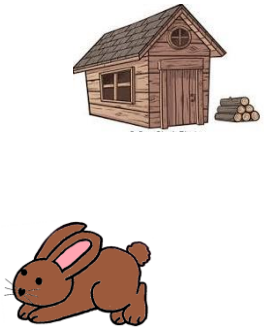

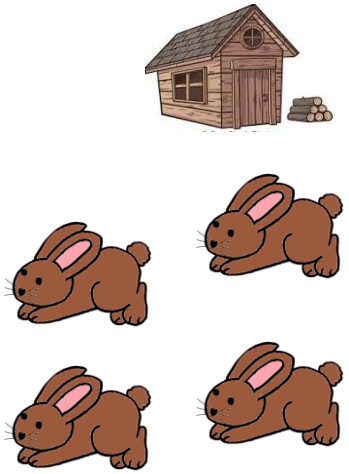

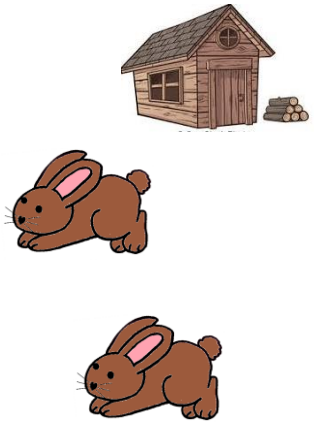

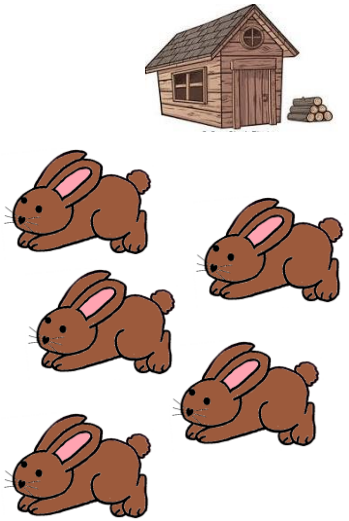

5 lapins 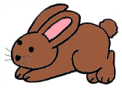

Combien de lapins sont dans la cabane ? 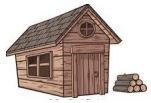

2

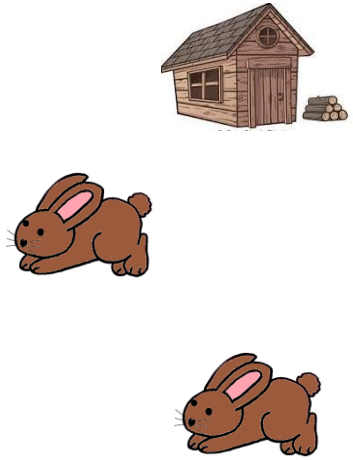

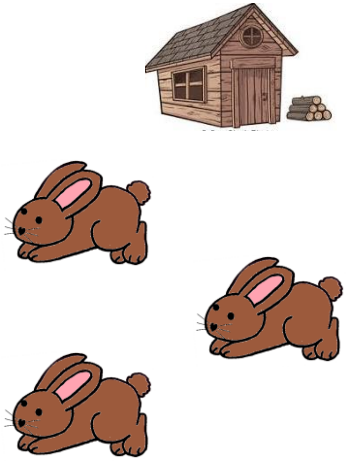

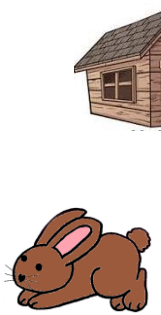

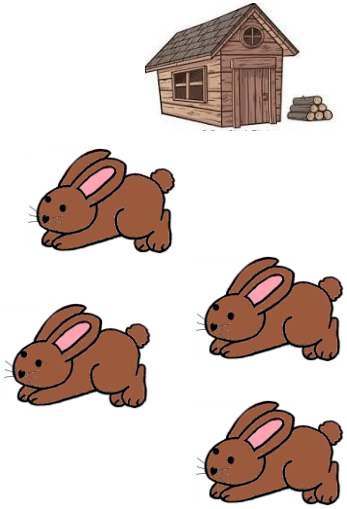

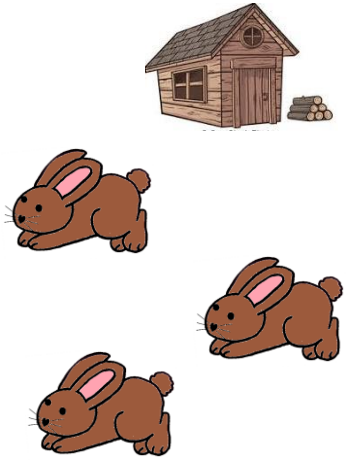

5 lapins 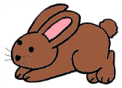

Combien de lapins sont dans la cabane ? 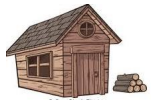

3

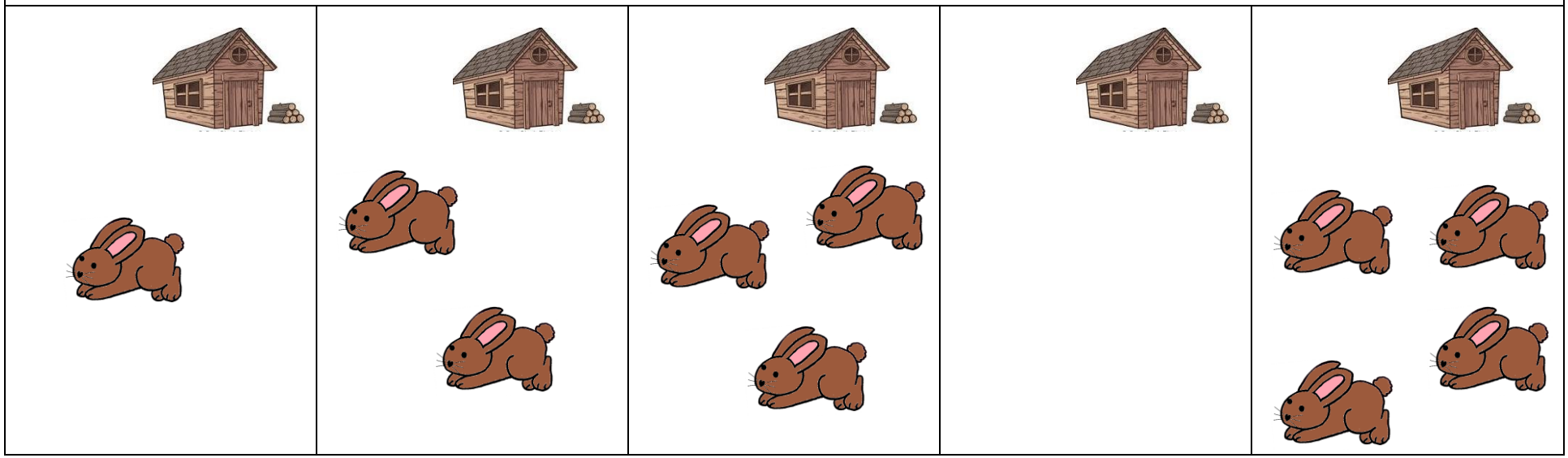

5 lapins 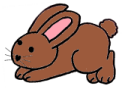

Combien de lapins sont dans la cabane ? 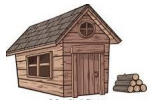

4

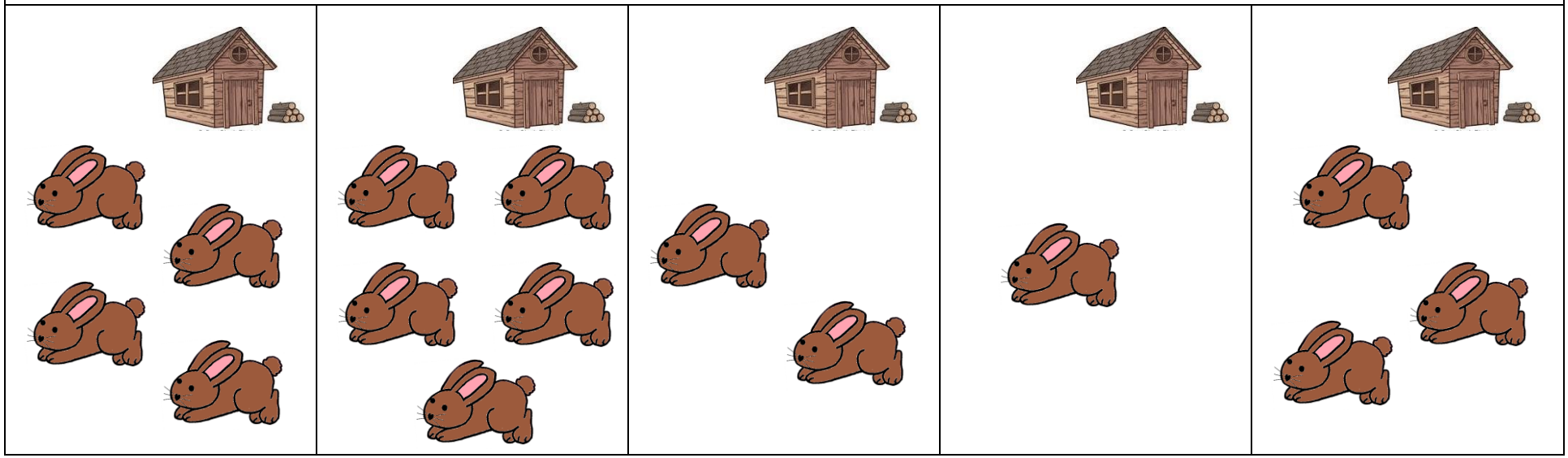

5 lapins 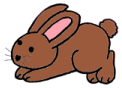

Combien de lapins sont dans la cabane ? 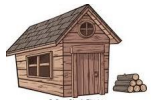

5

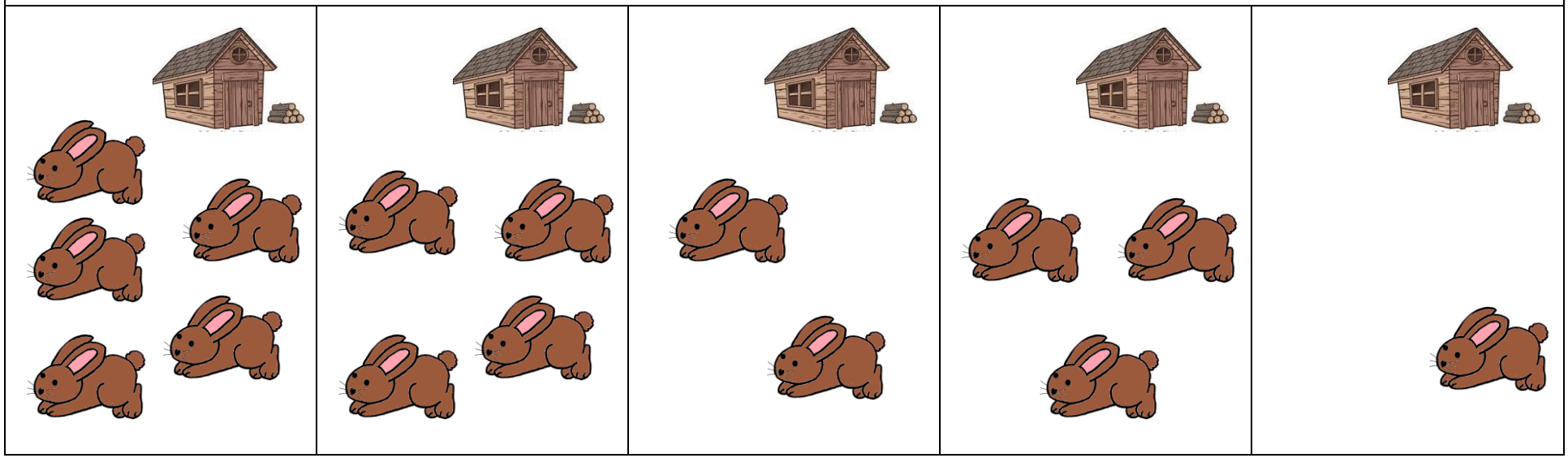

5 lapins 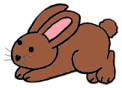

Combien de lapins sont dans la cabane ? 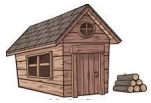

6

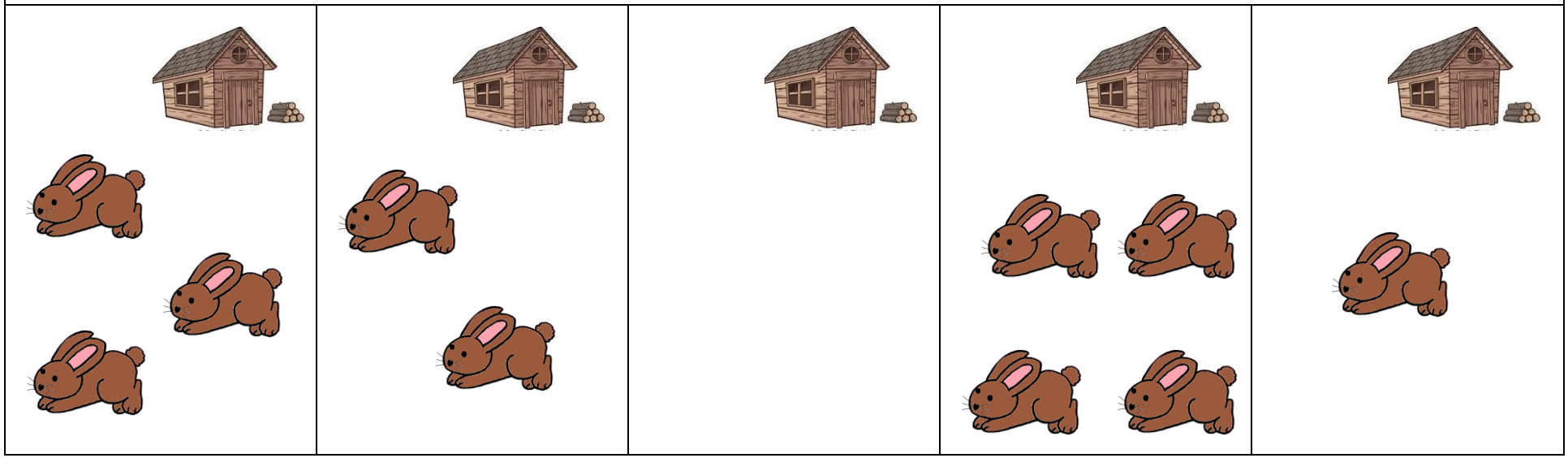

5 lapins 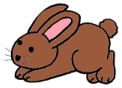

Combien de lapins sont dans la cabane ? 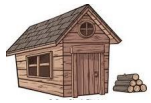

7

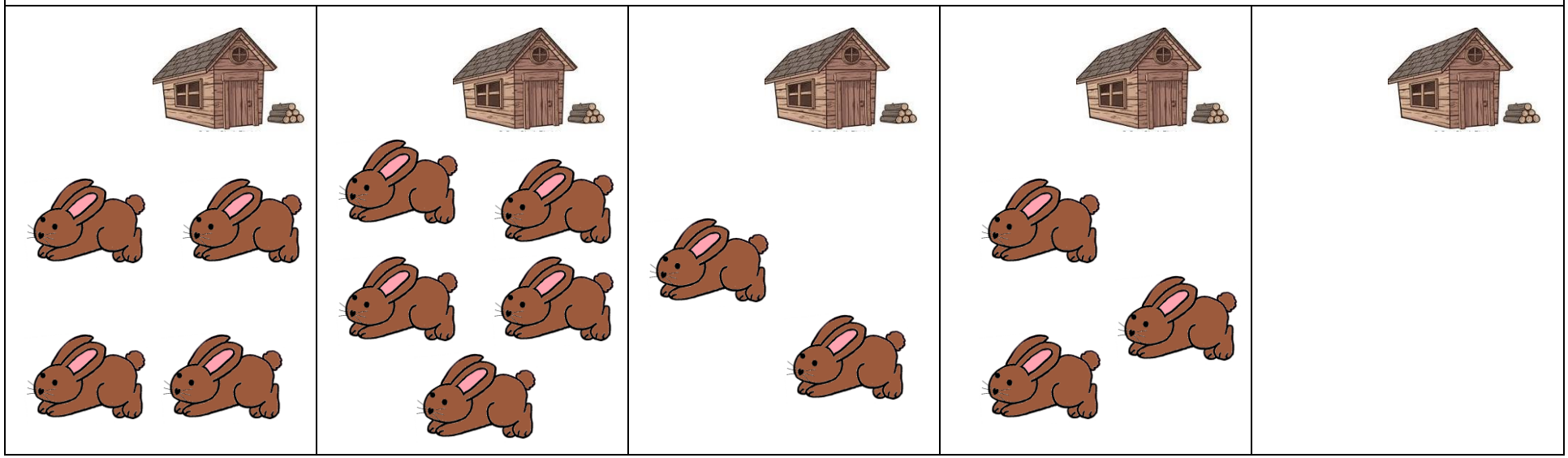

5 lapins 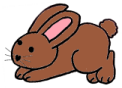

Combien de lapins sont dans la cabane ? 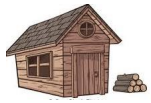

8

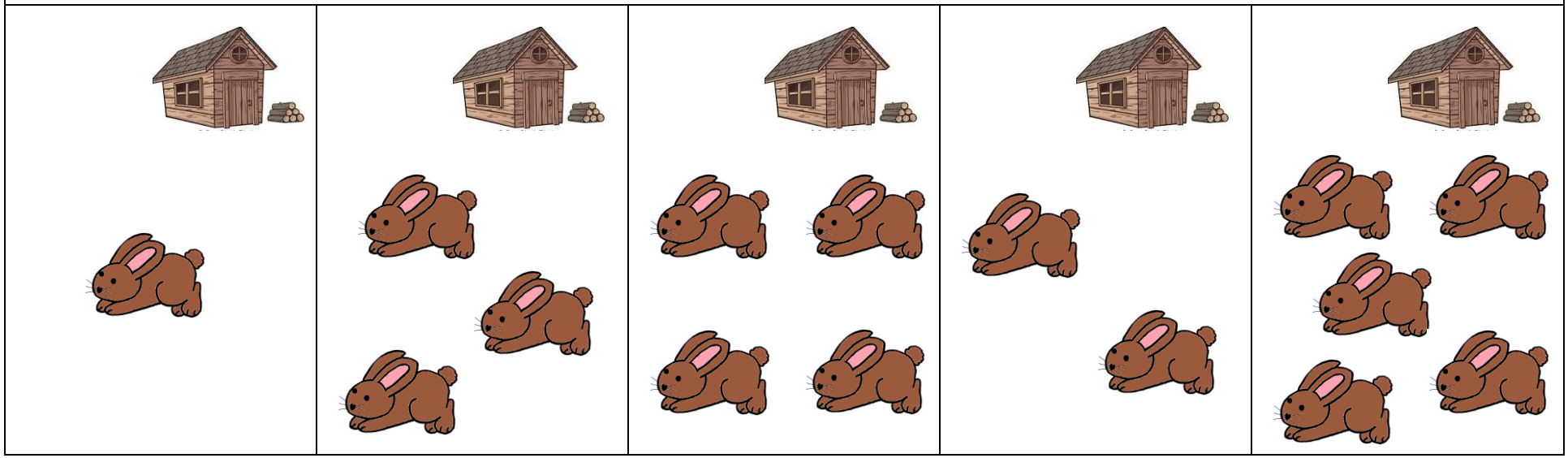

5 lapins 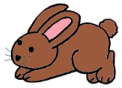

Combien de lapins sont dans la cabane ? 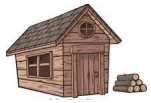

9

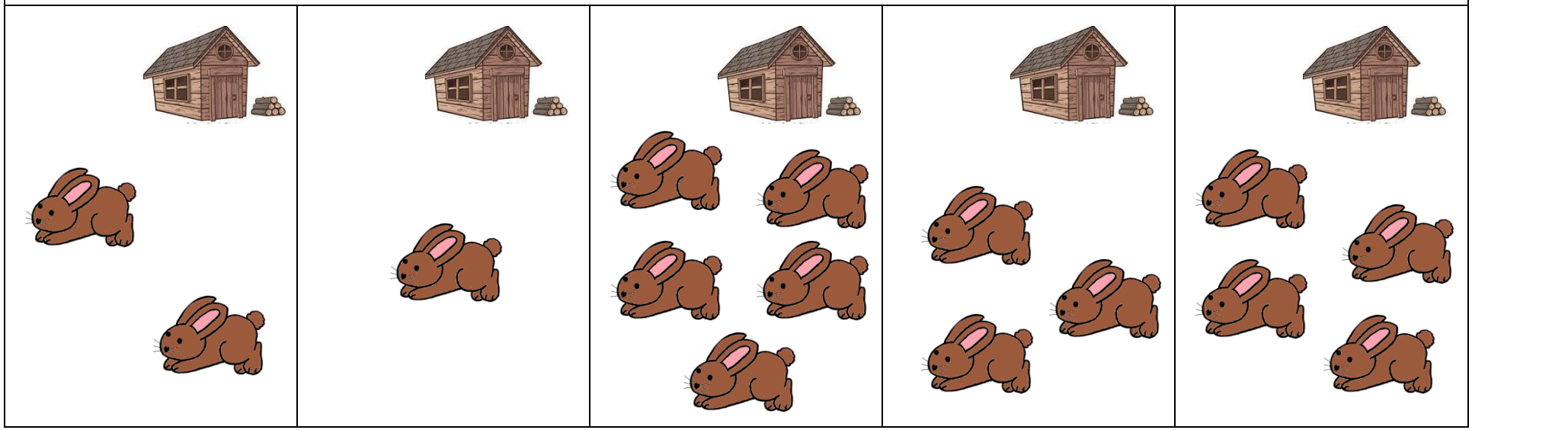

5 lapins 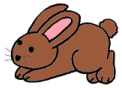

Combien de lapins sont dans la cabane ? 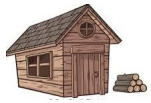

10

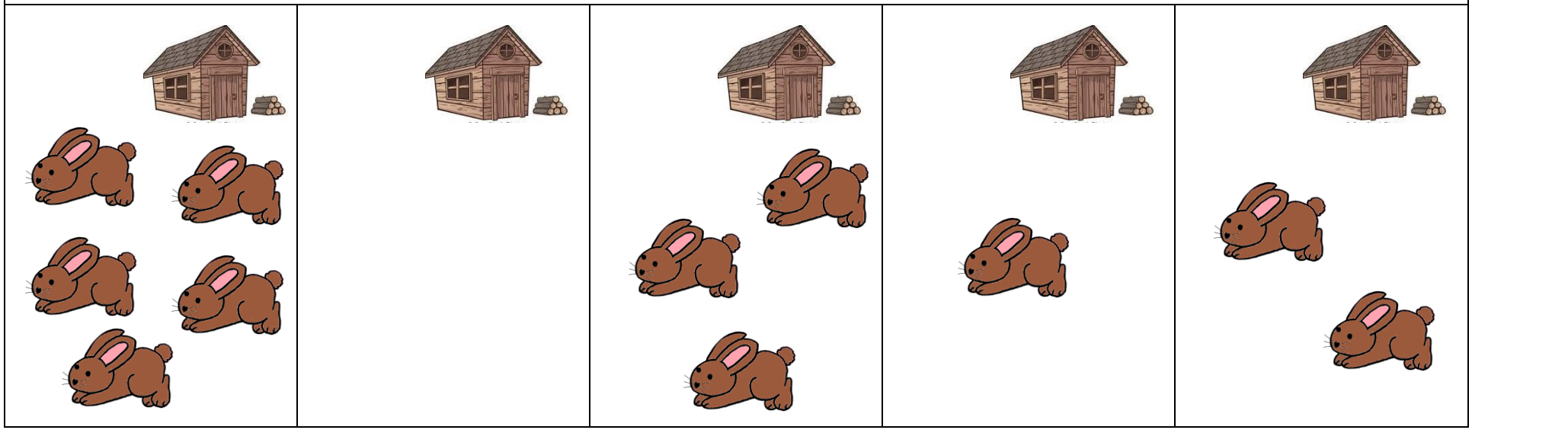