Matériel individuel élèves

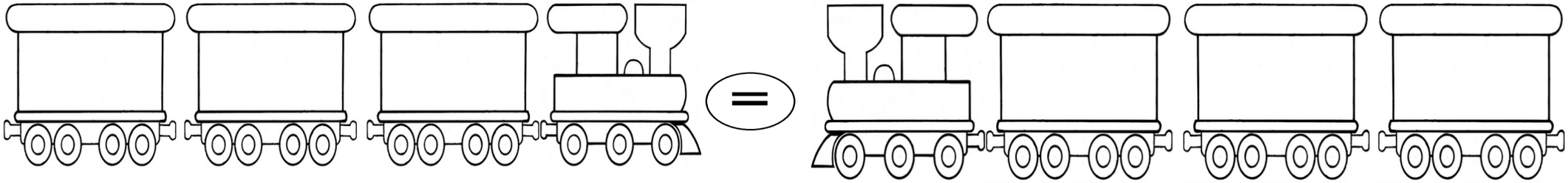

+ + =

+ + =

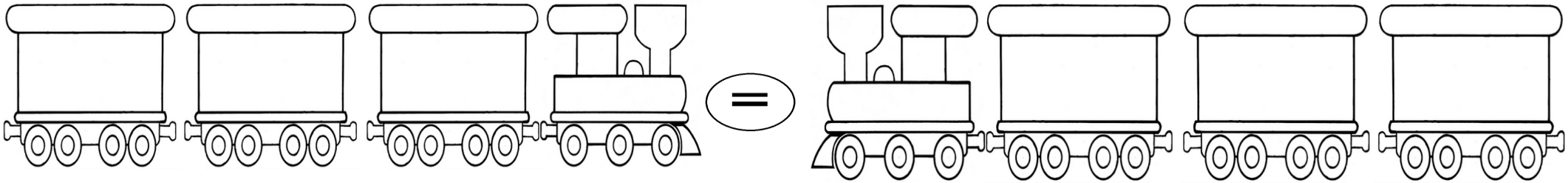

+ + =

+ + =

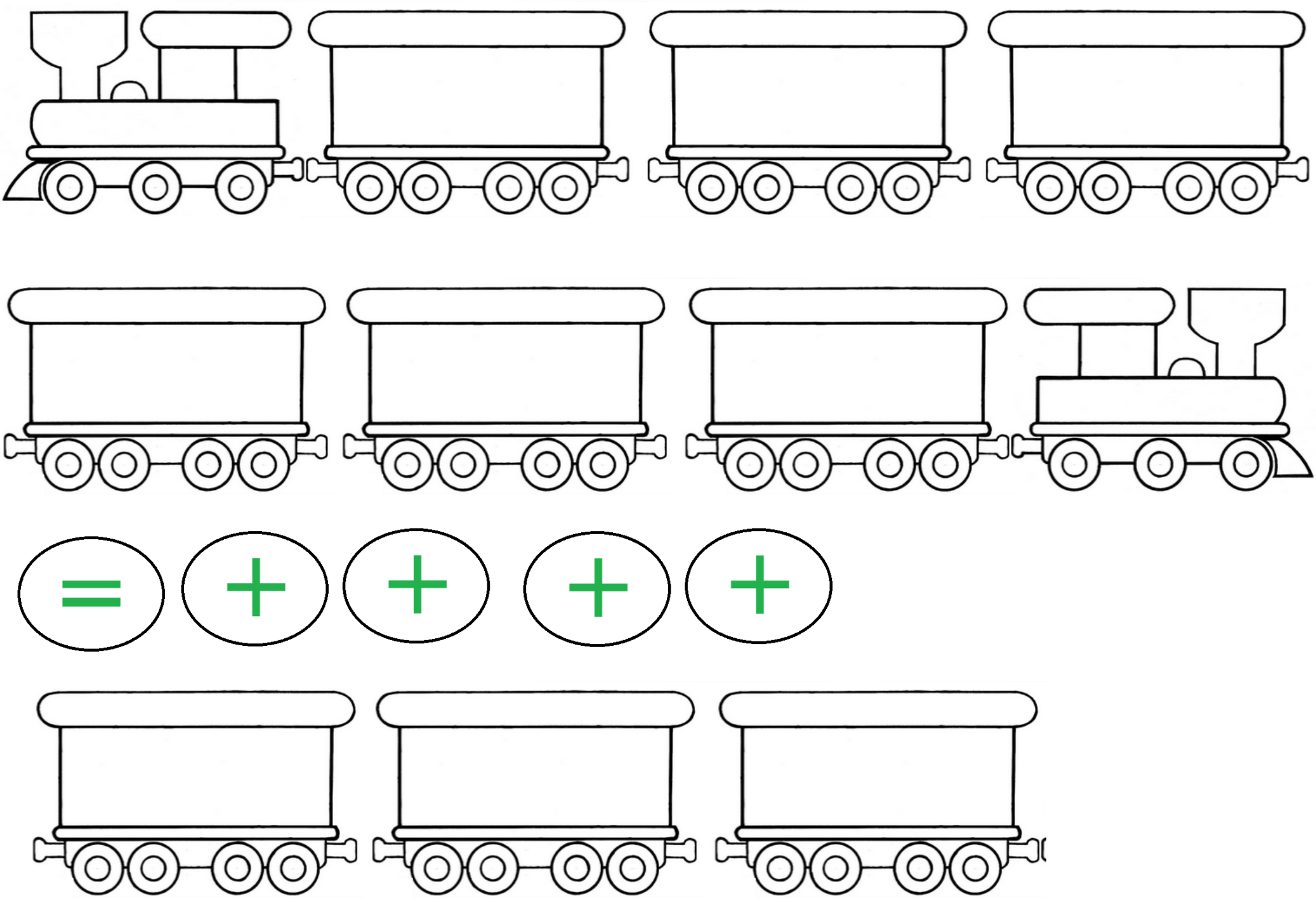

Prénom :

Semaine du 27 mai

MATHEMATIQUES

Calcul : Les sommes égales

Calcul - Comparer des sommes

- Additionner de petites quantités
- Associer deux sommes égales

Retrouve les paires de trains qui transportent la même quantité de marchandise.
Découpe les étiquettes et colle-les dans la colonne de droite.

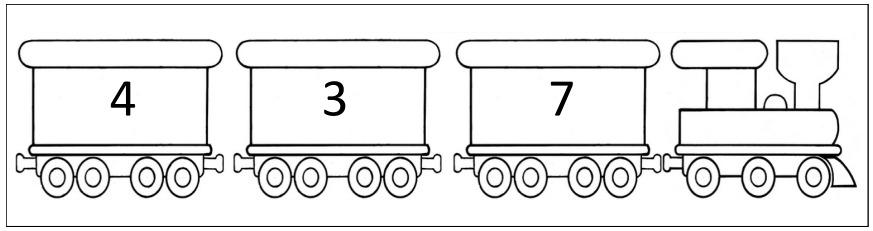

=

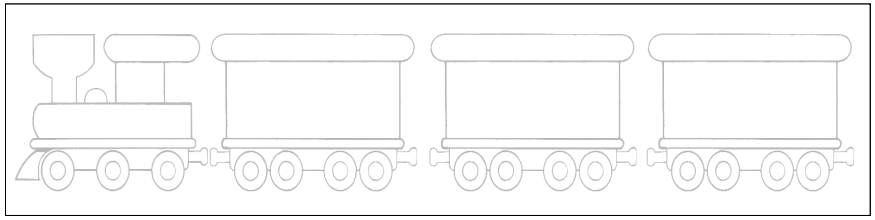

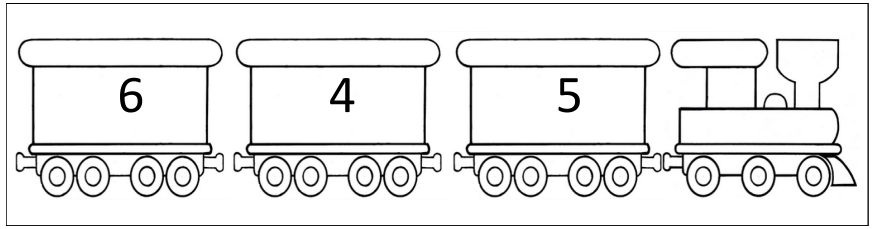

=

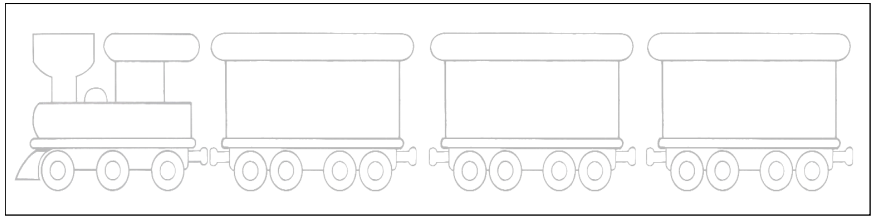

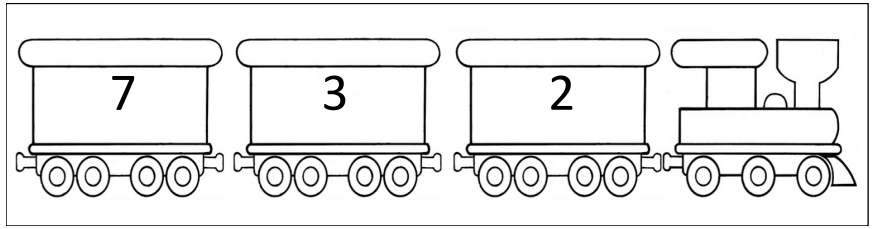

=

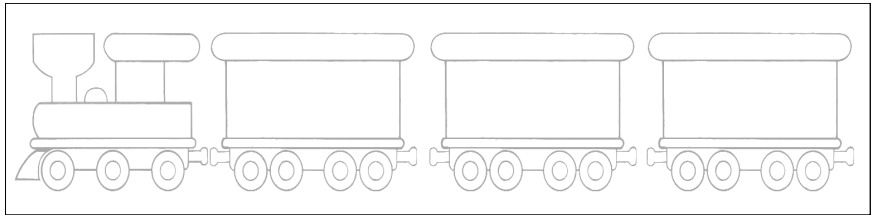

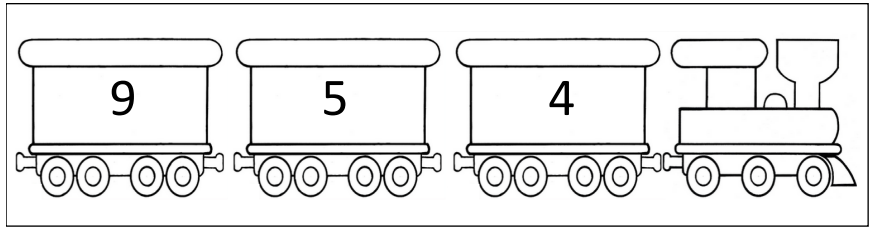

=

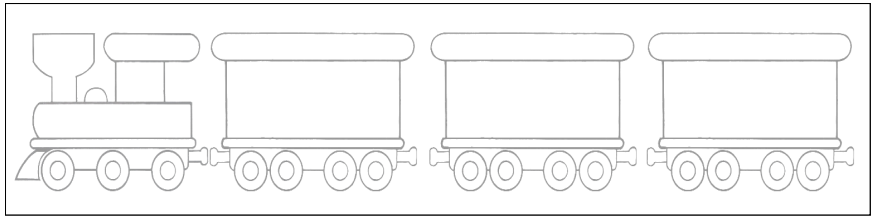

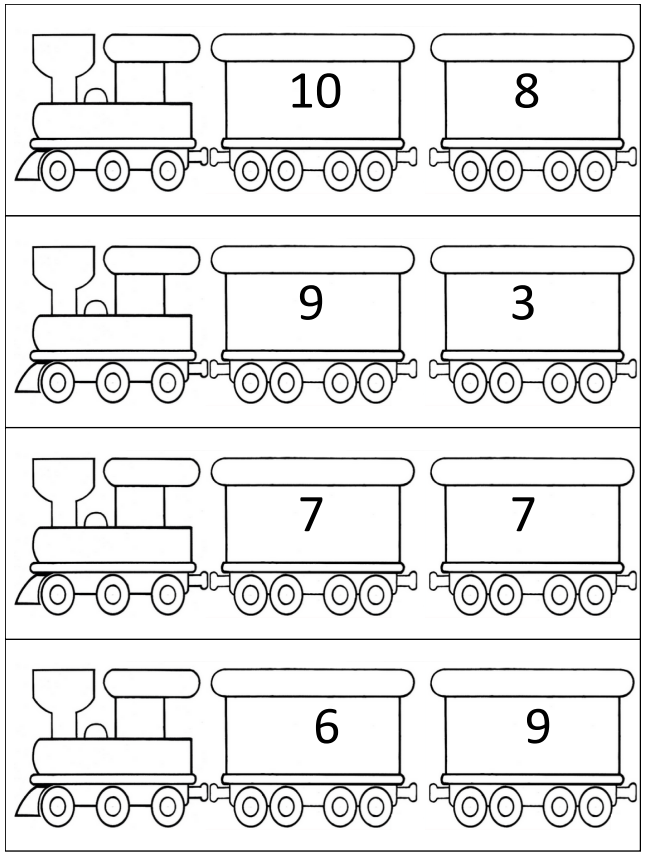
10
8
9
3
7
7
6
9

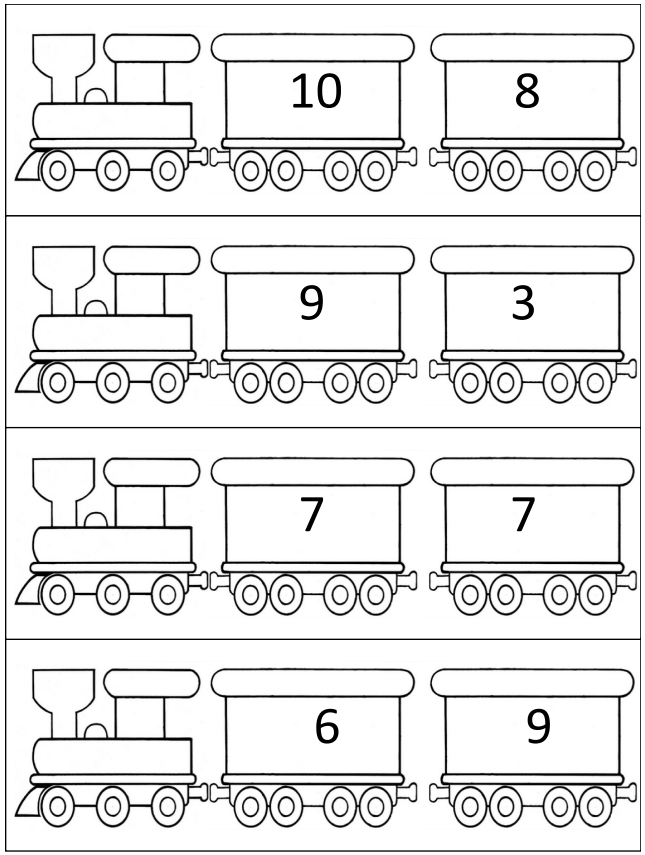
10
8
9
3
7
7
6
9

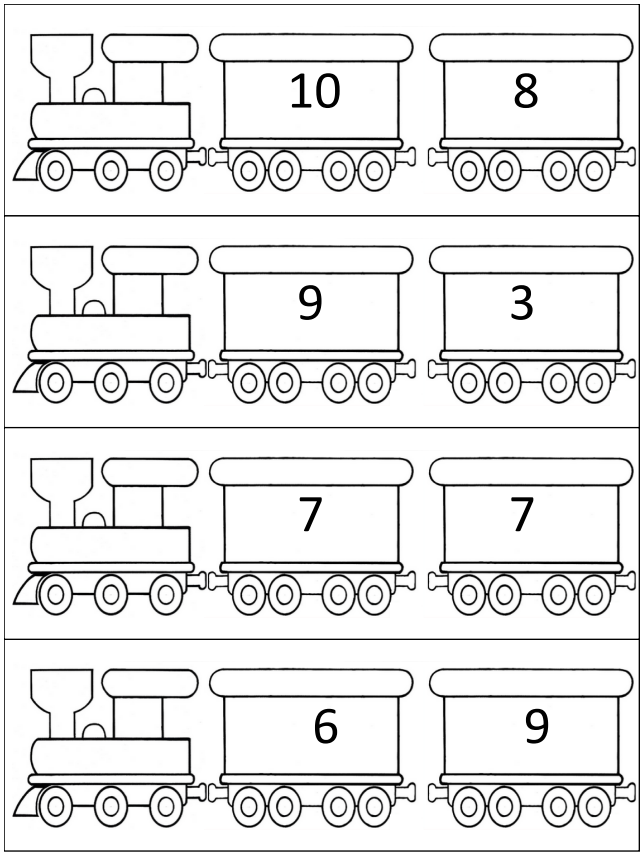
10
8
9
3
7
7
6
9

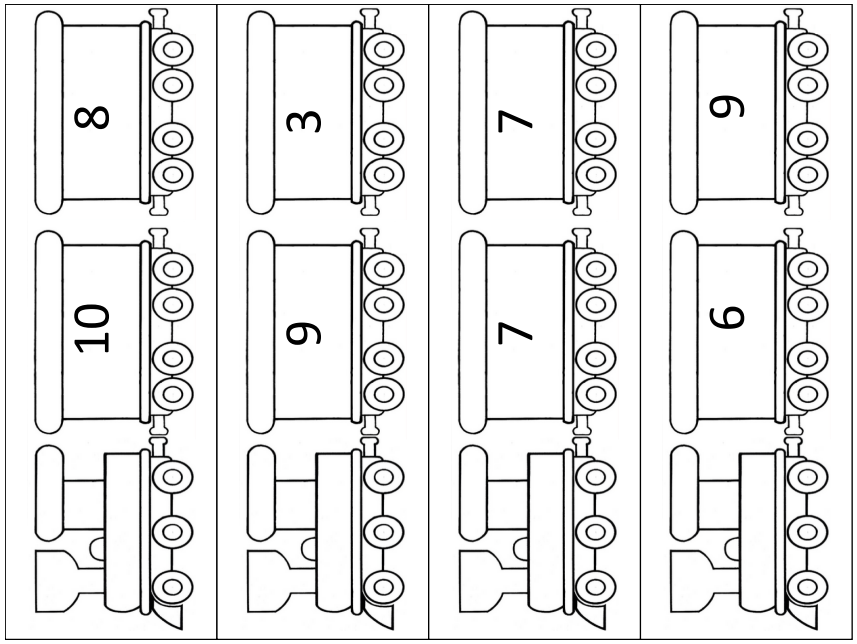
8
10
3
9
7
7
9
6

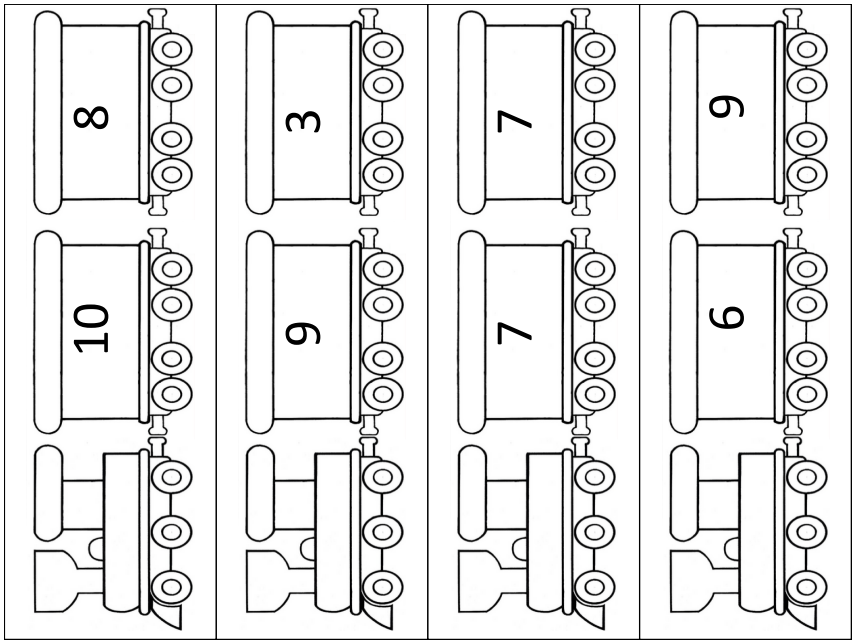
8
10
3
9
7
7
9
6

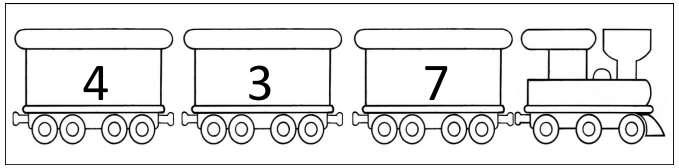
4
3
7

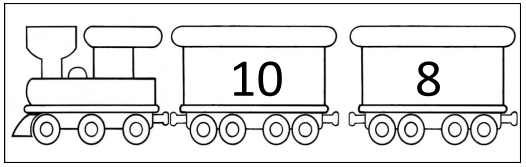
10
8

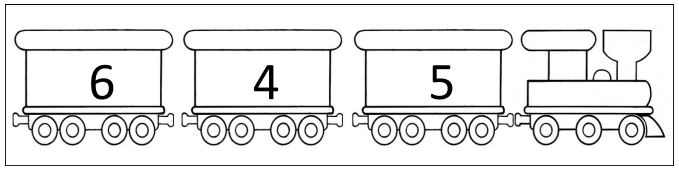
6
4
5

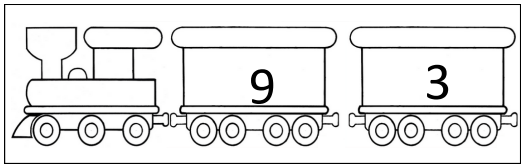
9
3

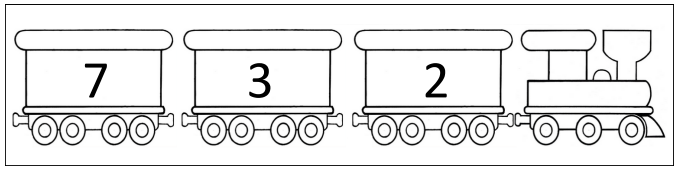
7
3
2

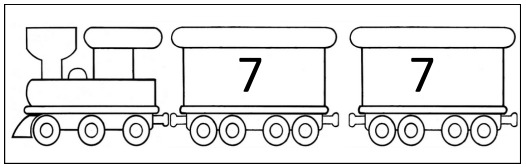
7
7

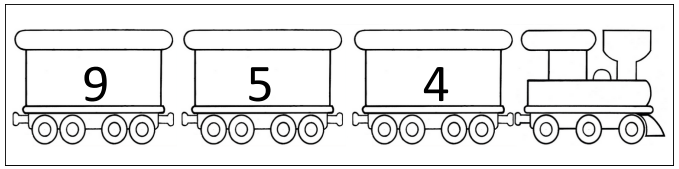
9
5
4

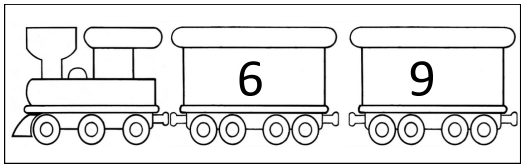
6
9