Maths Période 5

Approche des quantités et des nombres

1

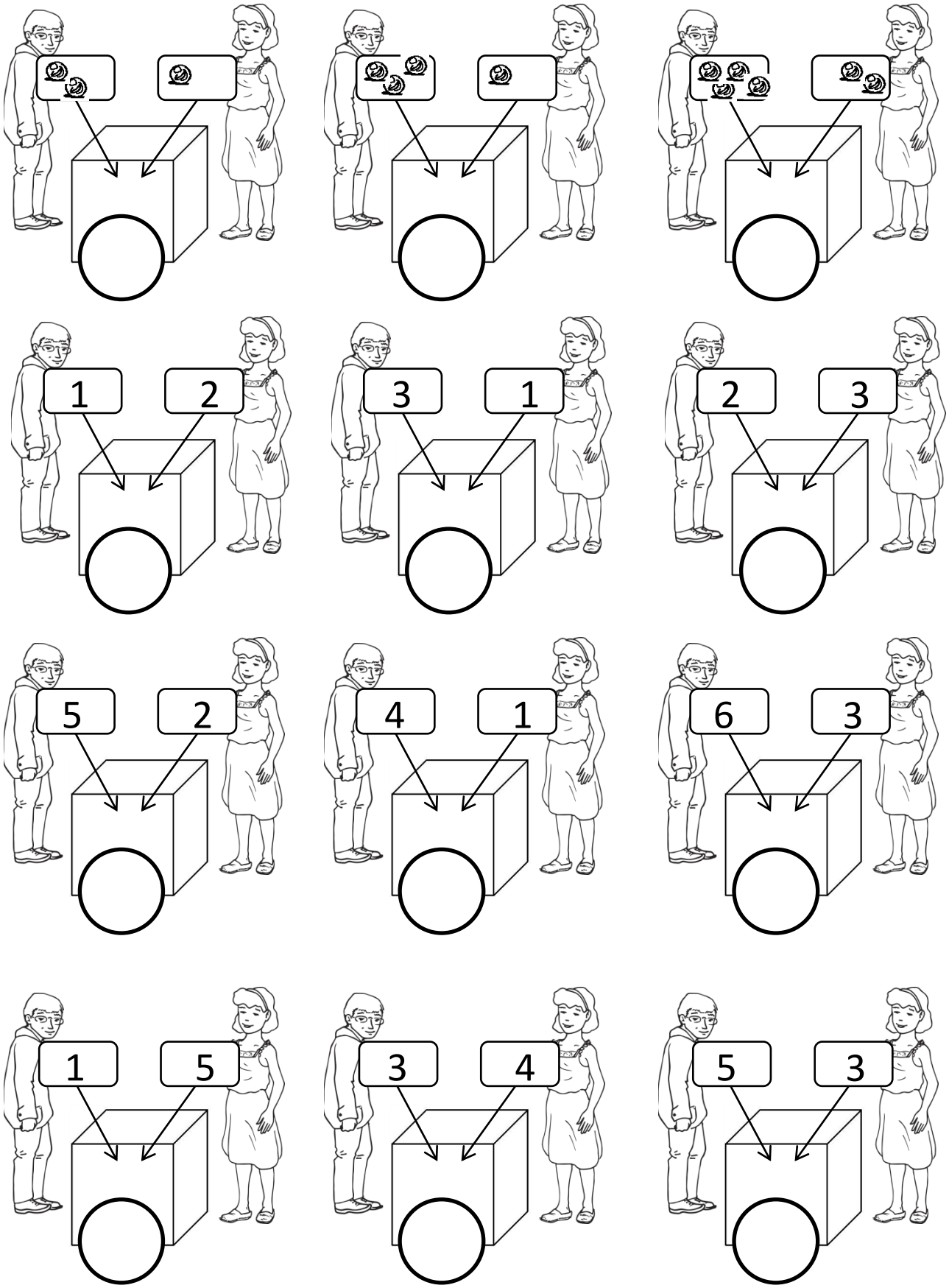

Ecris le nombre de billes dans la boite.

www.maitresseautableau.eklablog.com

Maths Période 5

Décomposition des nombres en base 5

1

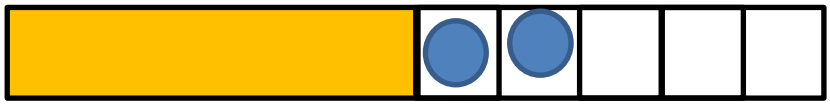

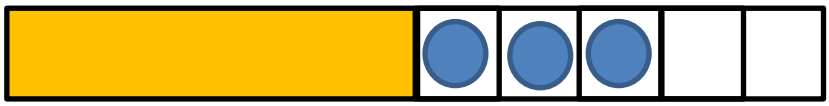

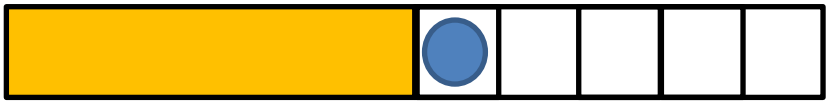

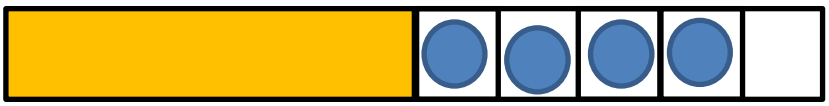

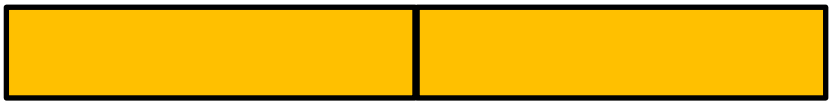

Quand une partie de la boîte est fermée, c'est qu'il y a 5 jetons.
Ecris le nombre de jetons dans les boites.

2 Je m'entraine à écrire.

6

www.maitresseautableau.eklablog.com

Maths Période 5

Décomposition des nombres en base 5

1

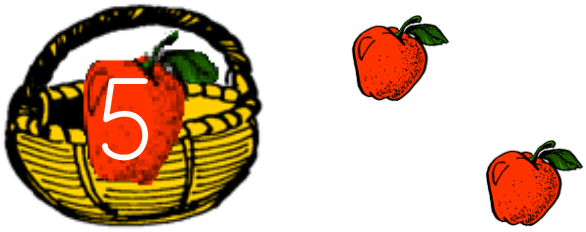

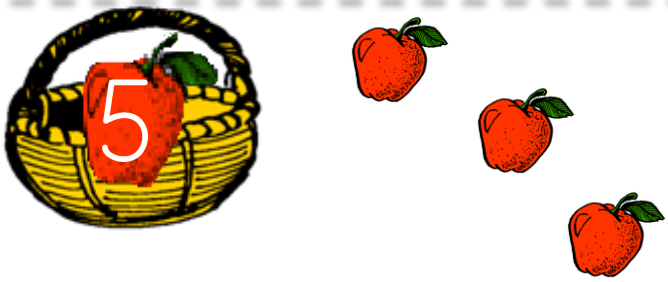

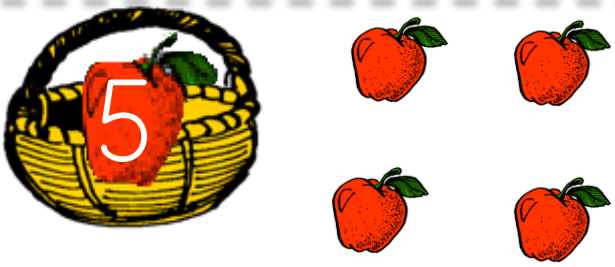

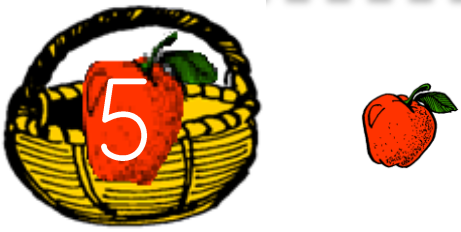

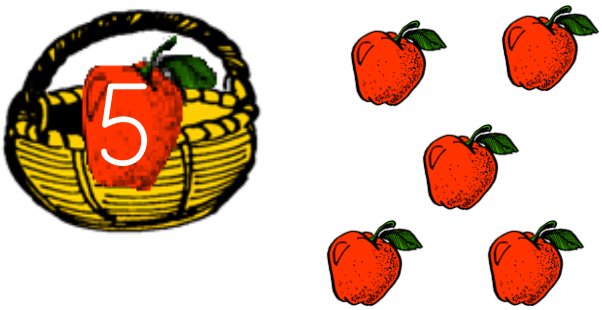

Il y a 5 pommes dans le panier, et des pommes à l'extérieur.
Ecris le nombre total de pommes.

www.maitresseautableau.eklablog.com

Maths Période 5
Calculs

1 Les enfants font les courses. Combien vont ils payer ?

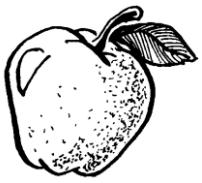
2 €

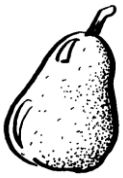
3 €

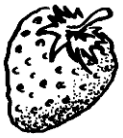
1 €

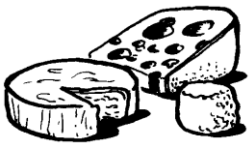
5 €

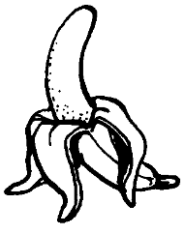
4 €

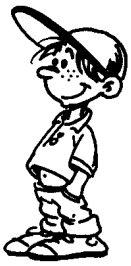
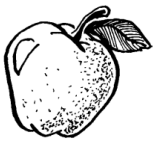
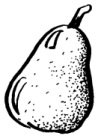

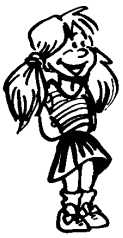
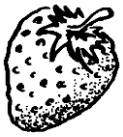
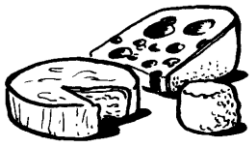

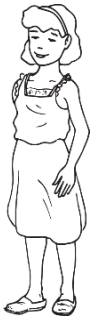
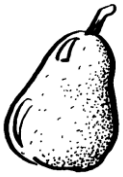
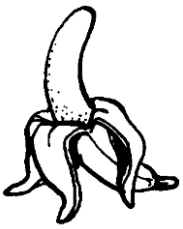

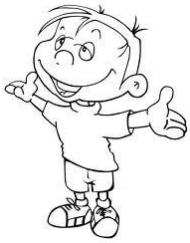
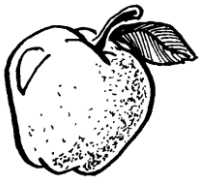
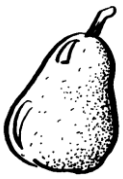
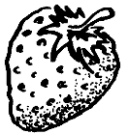

www.maitresseautableau.eklablog.com

Maths Période 5
Calculs

1 Les enfants font les courses. Combien vont ils payer ?

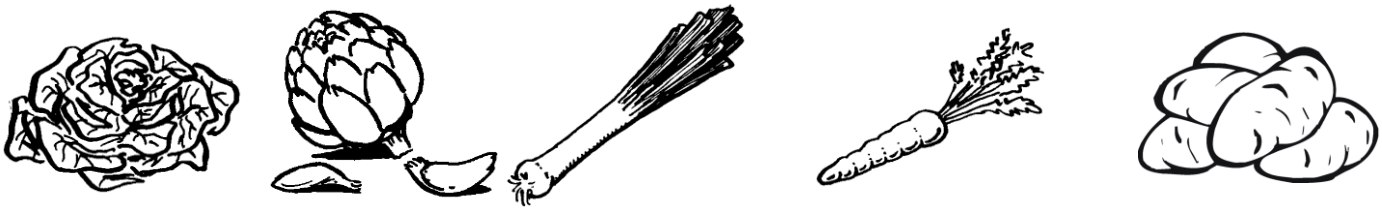

2 € 3 € 1 € 5 € 4 €

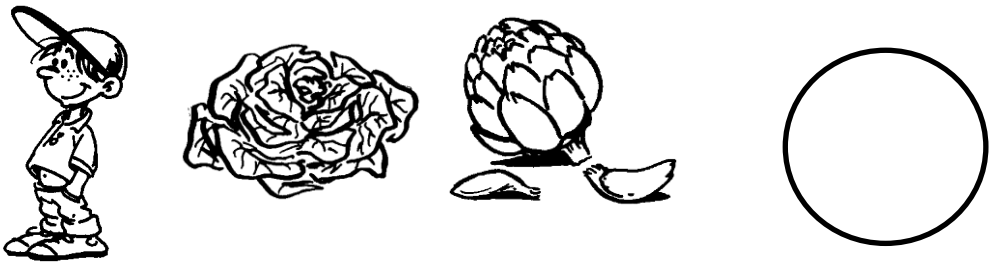

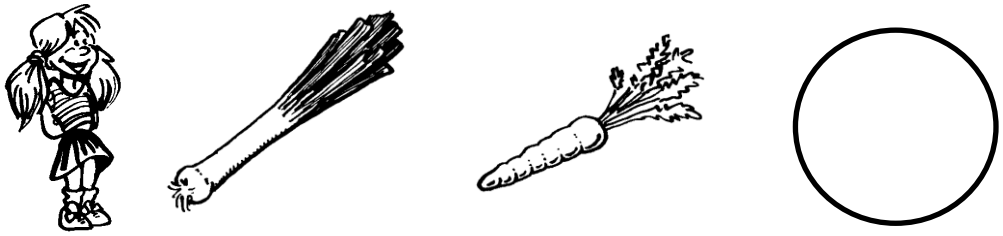

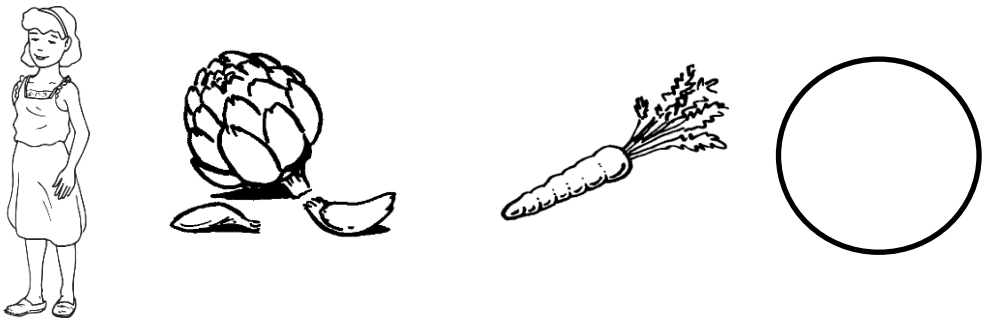

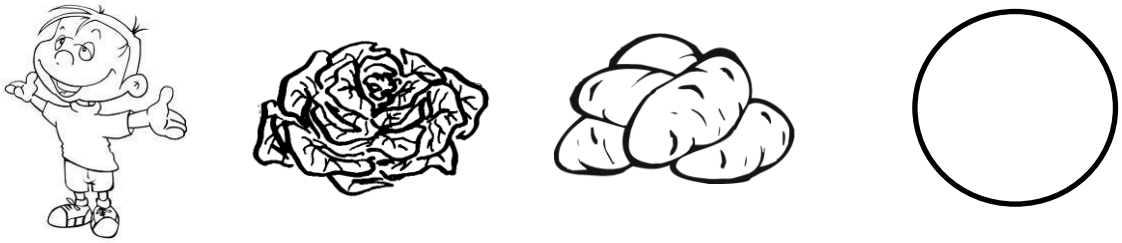

www.maitresseautableau.eklablog.com

Maths Période 5
Partages d'objets manipulables

1

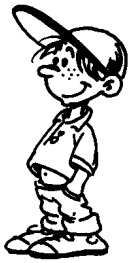

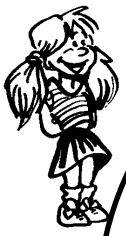

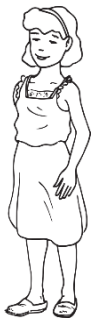

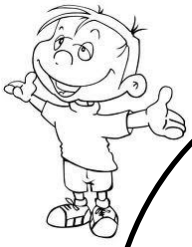

Tu as reçu 16 gommettes. Partage les entre les 4 enfants.

2

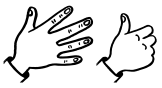

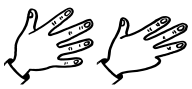

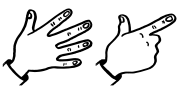

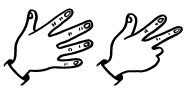

Ecris le nombre de doigts.

www.maitresseautableau.eklablog.com

Maths Période 5
Partages

1

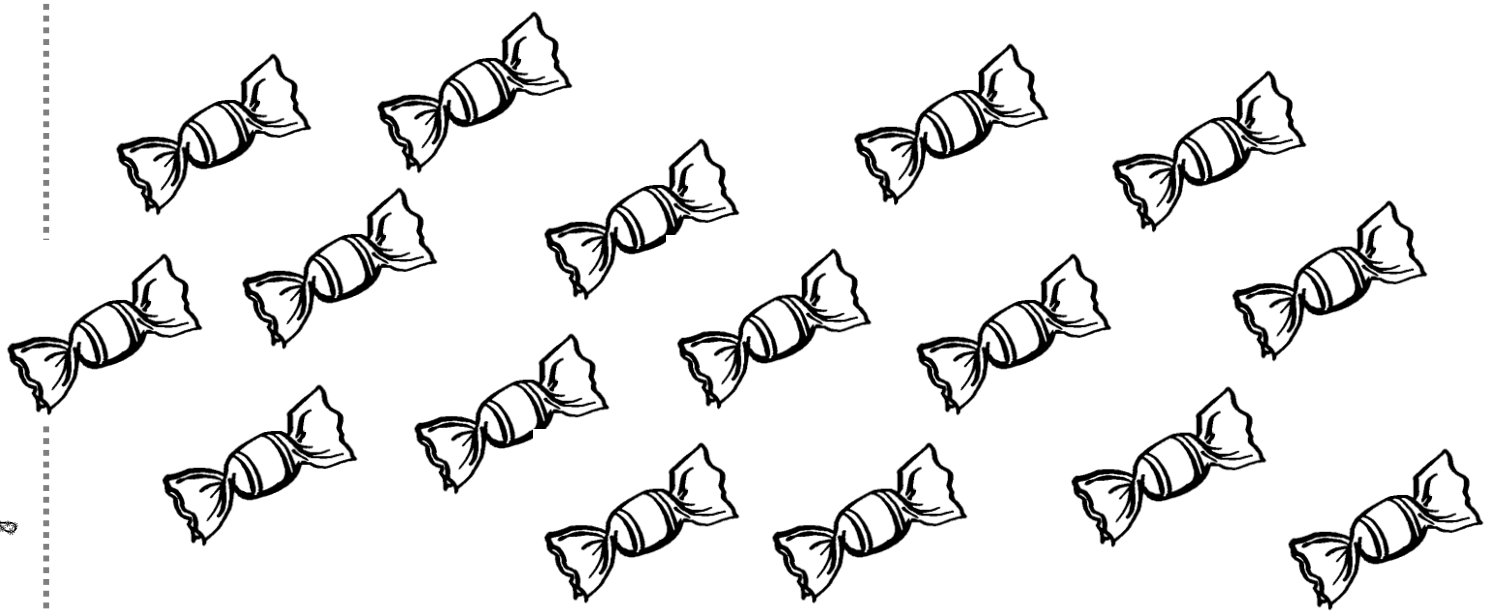

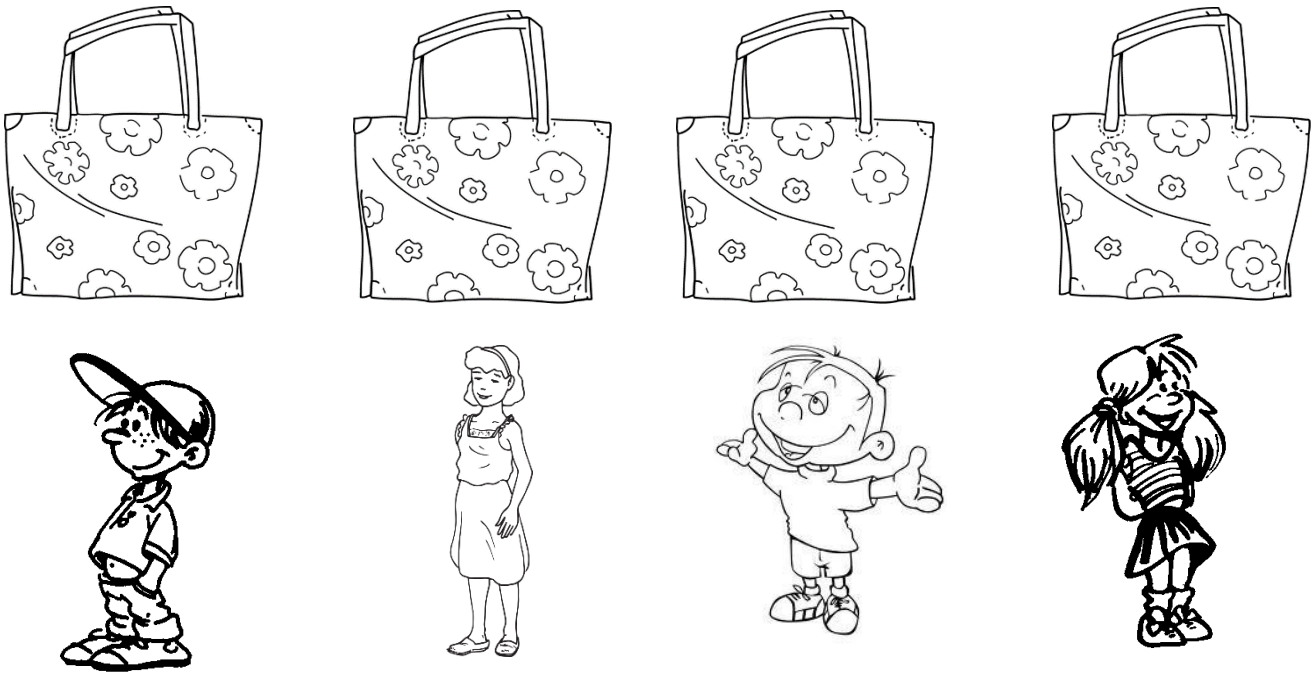

Trace des traits pour partager les bonbons entre les enfants.

2

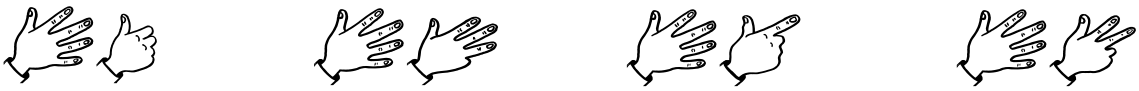

Ecris le nombre de doigts.

www.maitresseautableau.eklablog.com

Maths Période 5
Partages

1

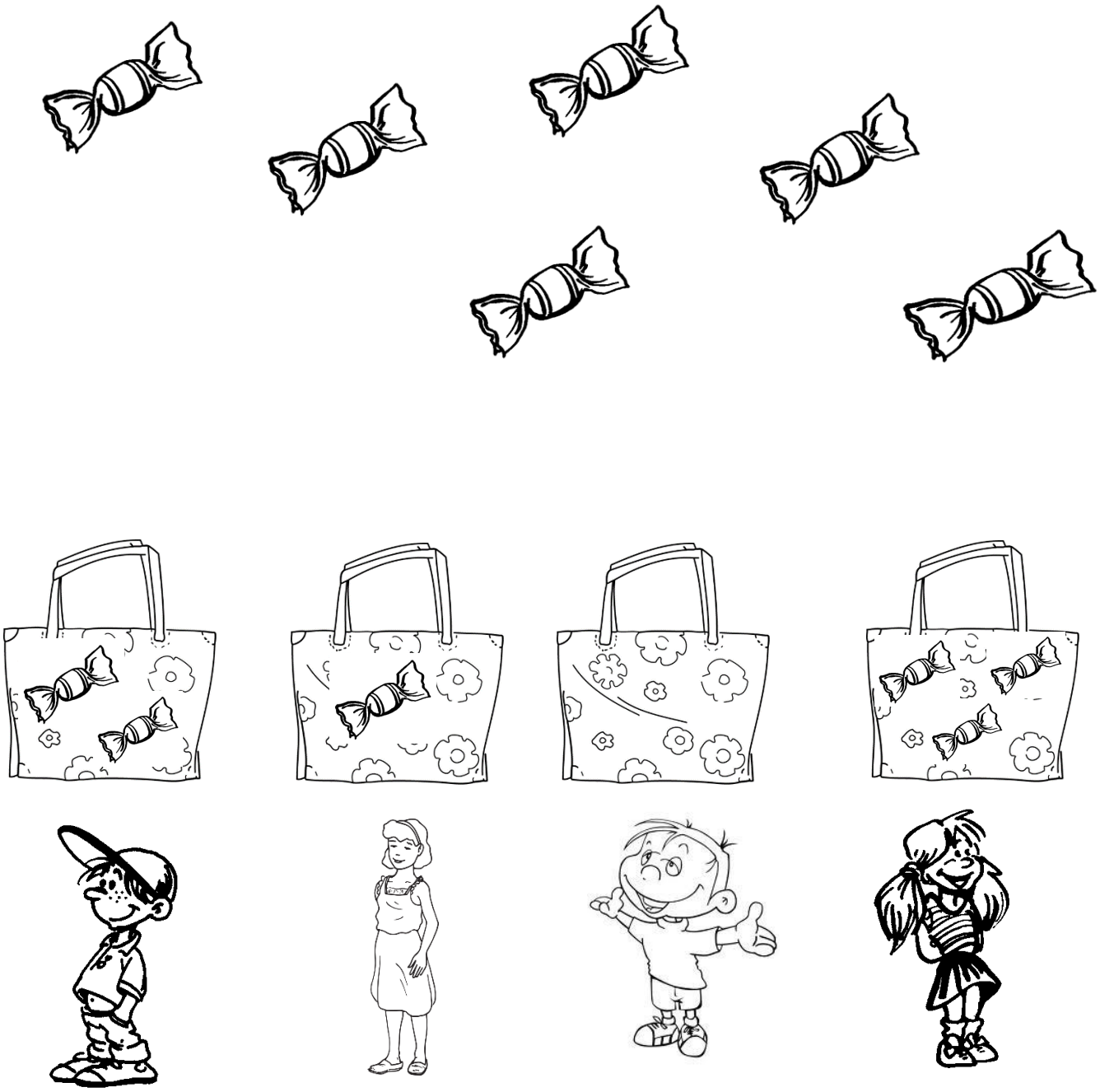

Termine le partage des bonbons.

www.maitresseautableau.eklablog.com

2

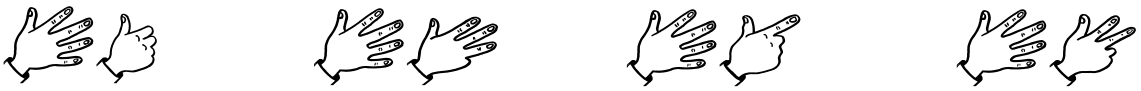

Ecris le nombre de doigts.

Maths Période 5
Compléments à 10

1

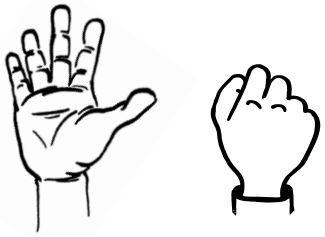

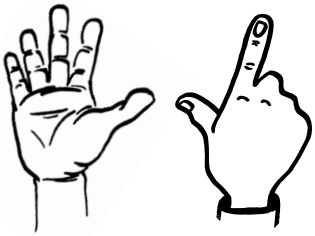

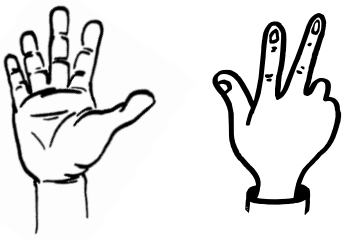

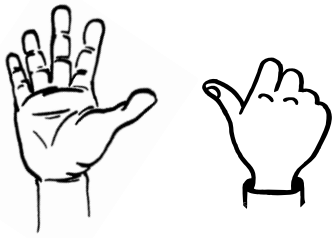

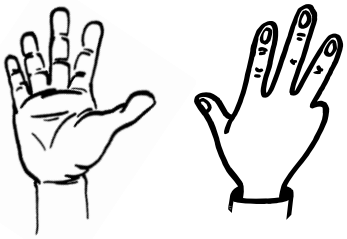

Dessine les doigts manquants pour faire 10.

2 Je m'entraine à écrire.

10

www.maitresseautableau.eklablog.com

Maths Période 5
Compléments à 10

1 Colle les éléphants manquants pour qu'il y en ait 10 dans le troupeau..

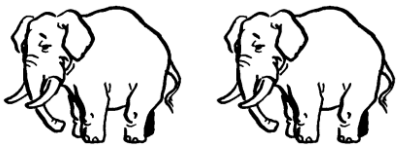

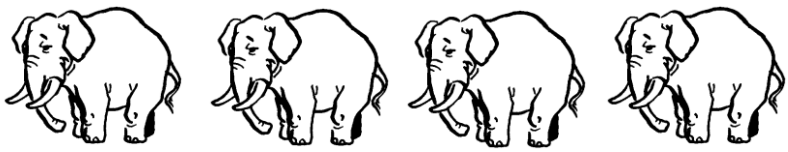

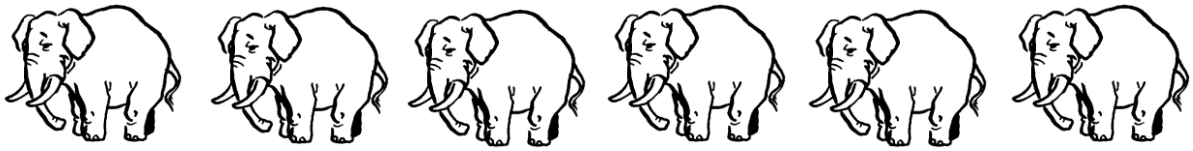

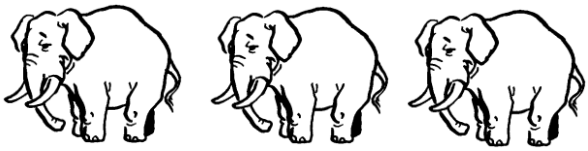

www.maitresseautableau.ekablog.com

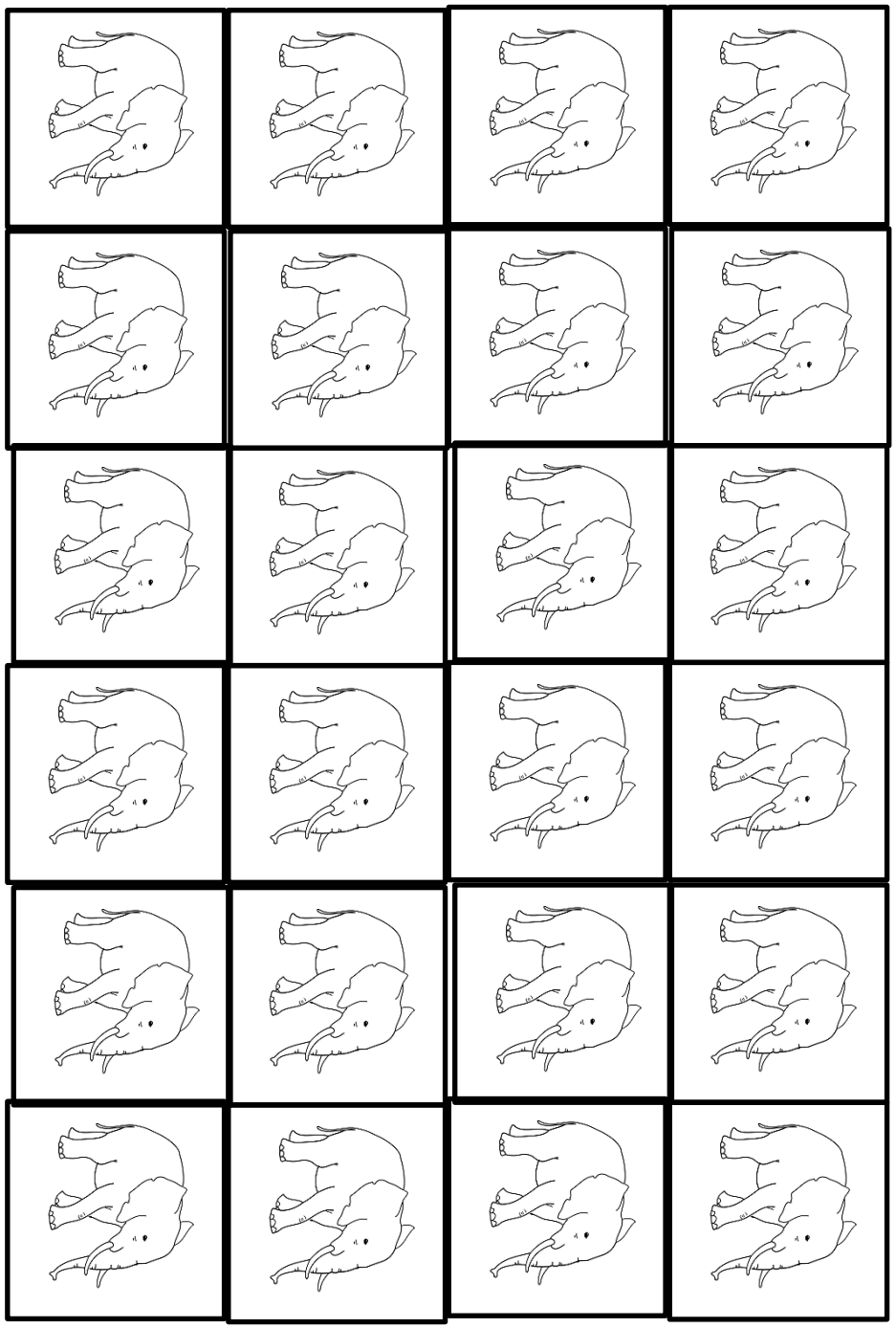

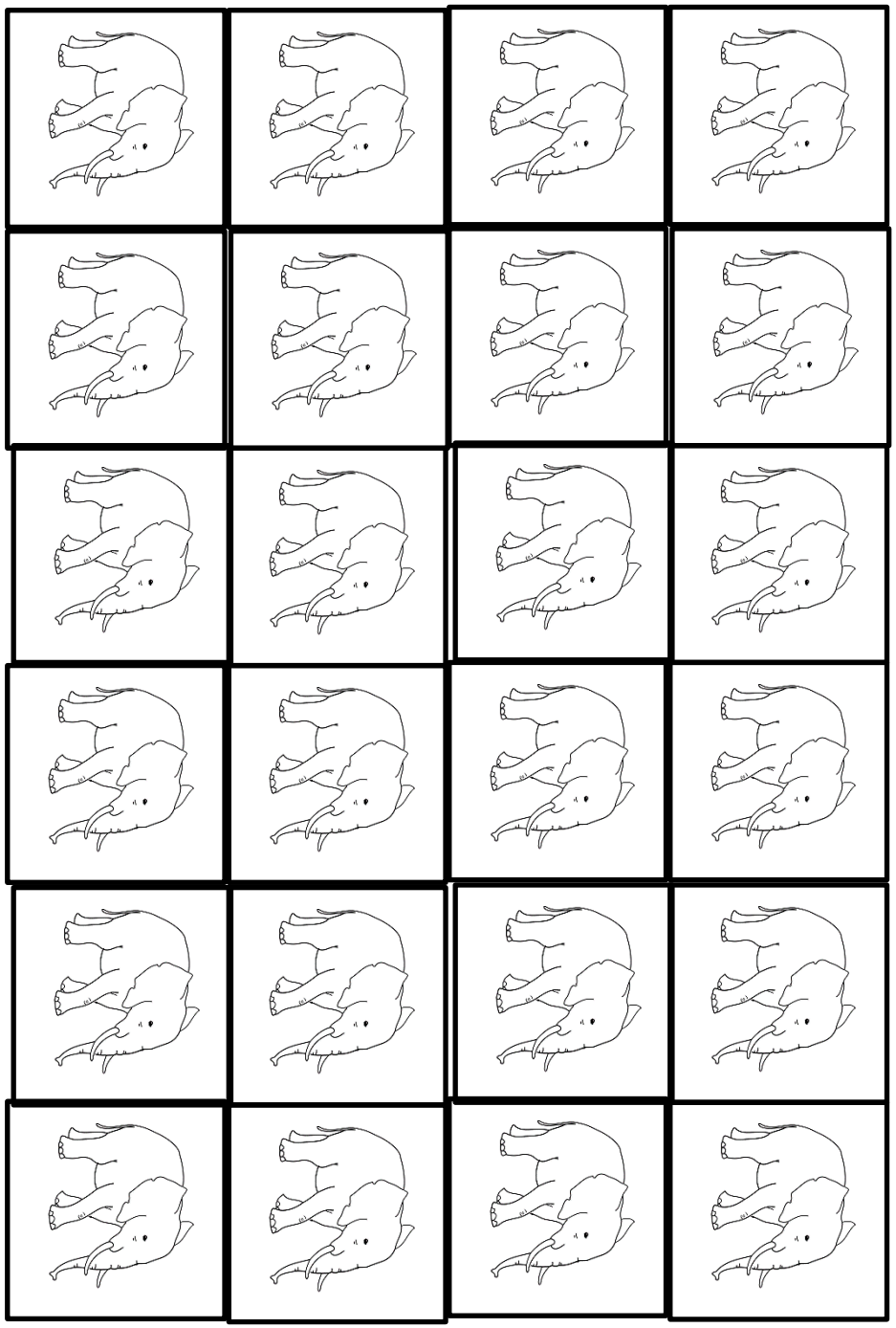

Maths Période 5
Compléments à 10

1

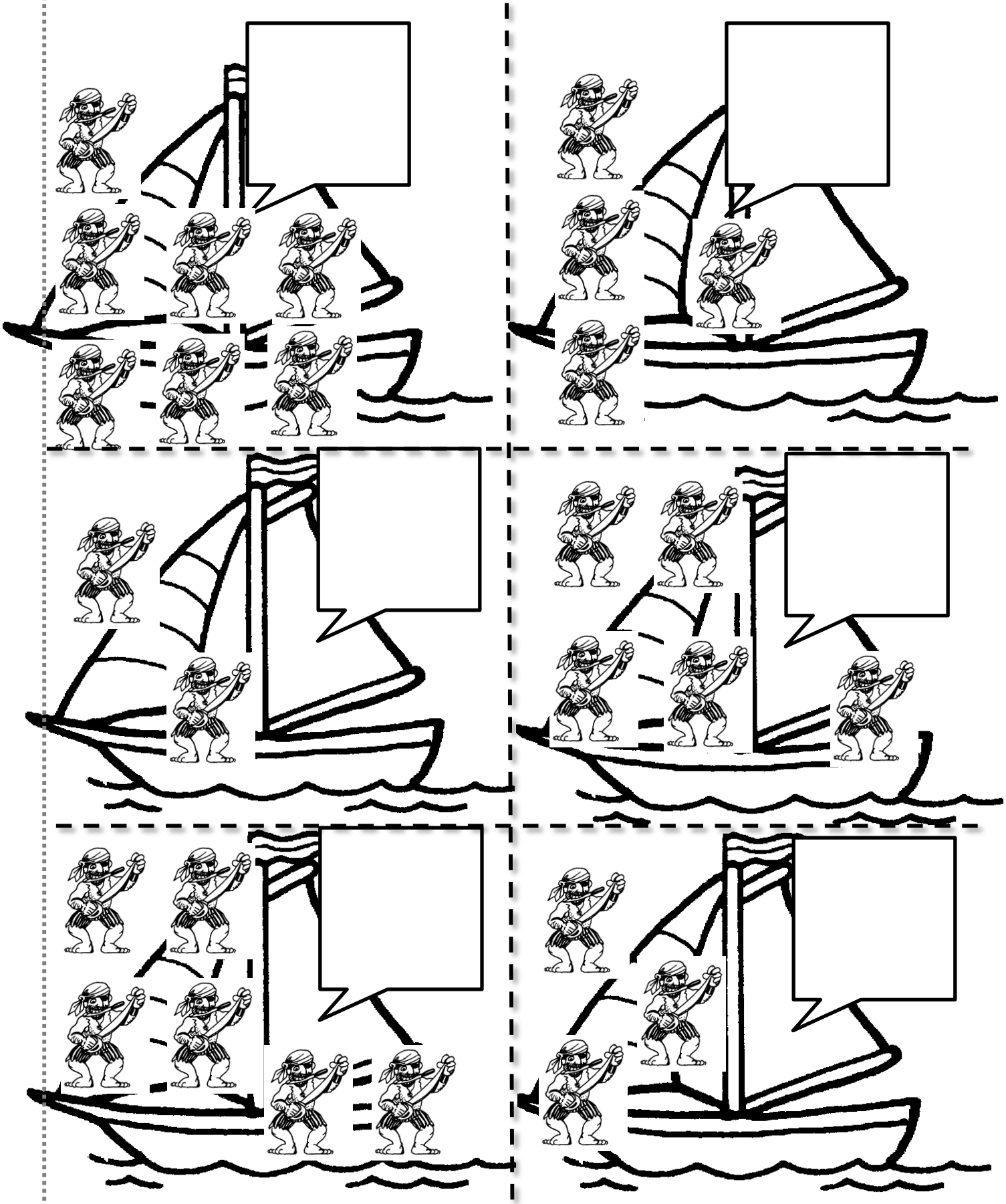

Il y a 10 pirates. Combien sont cachés derrière le bateau.?