Prénom : ……. Date : ……

Les solides

1. colorie les faces qui appartiennent au solide :

Solides	Faces
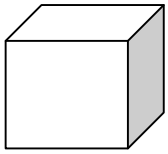	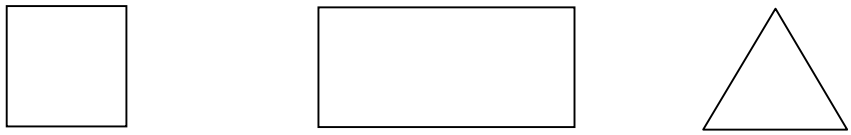
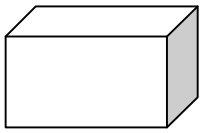	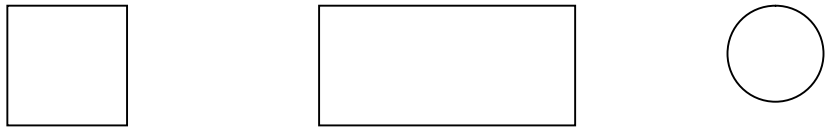
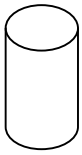	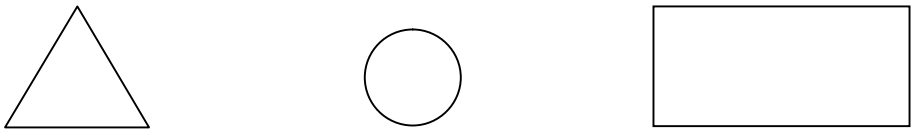
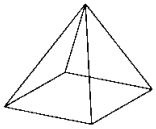	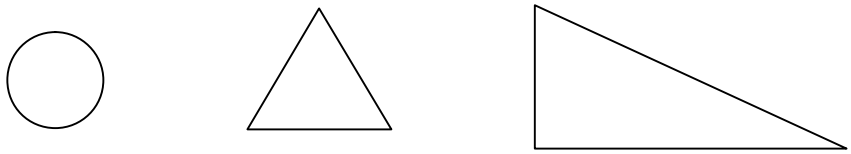

2. ces solides peuvent-ils rouler ?

	Peut rouler	Ne peut pas rouler
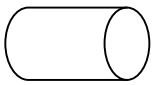		
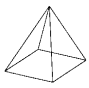		
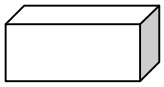		
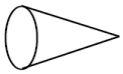		

3.

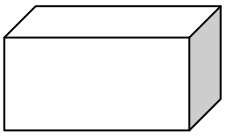

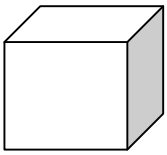

Pour chaque solide, dessine une empreinte possible :