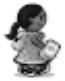

_____

Numération: les nombres
de à

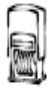

CONSIGNE 1: Colorie le nombre de coccinelles demandées.

	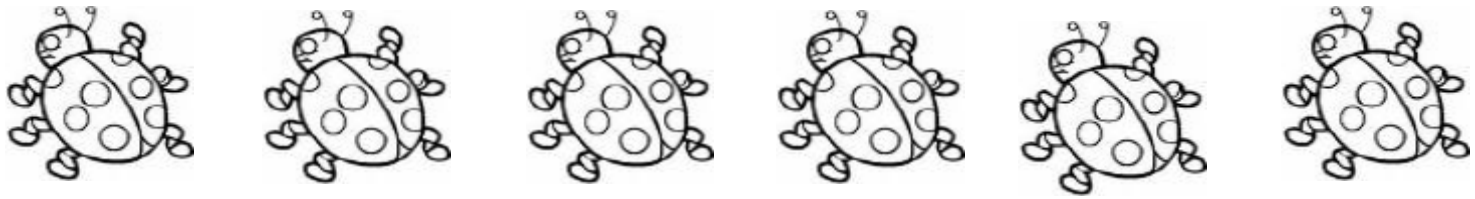
	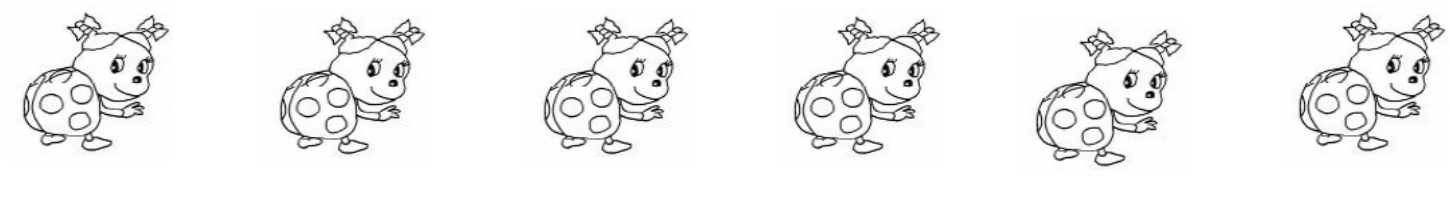
	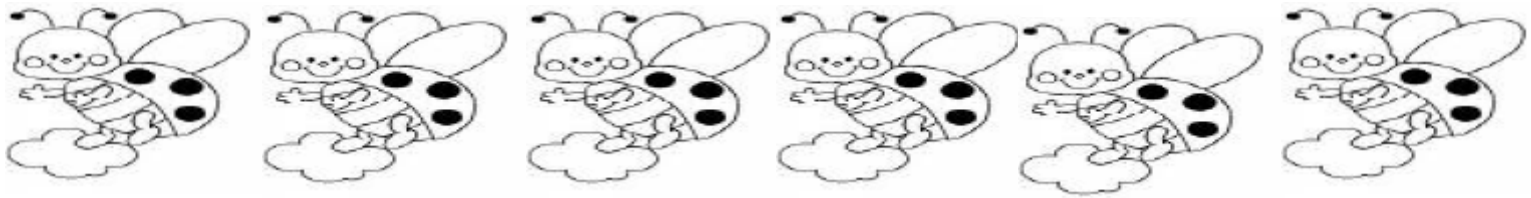
	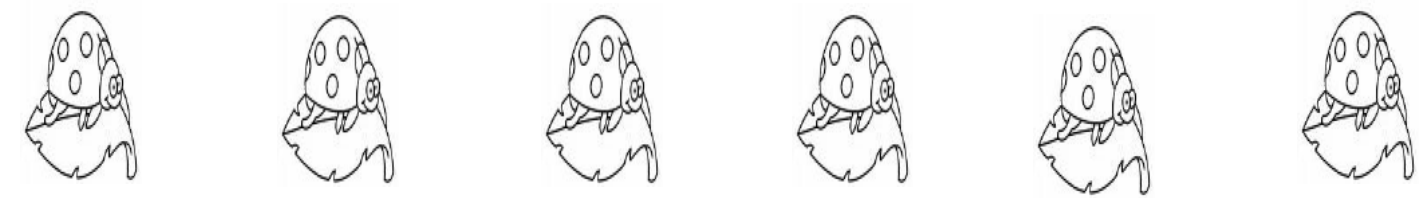
	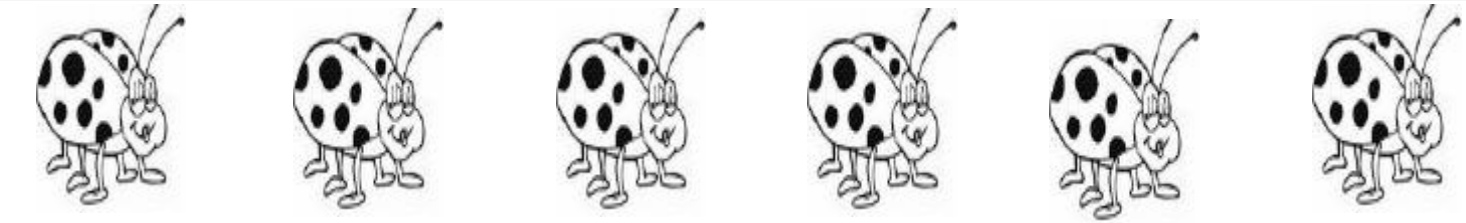

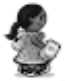

_____

Numération: les nombres de 1 à 4

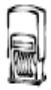

CONSIGNE 1: Colorie le nombre de coccinelles demandées.

1	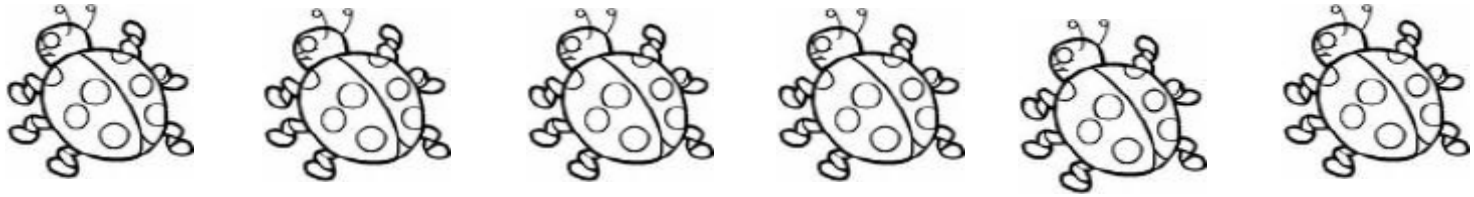
3	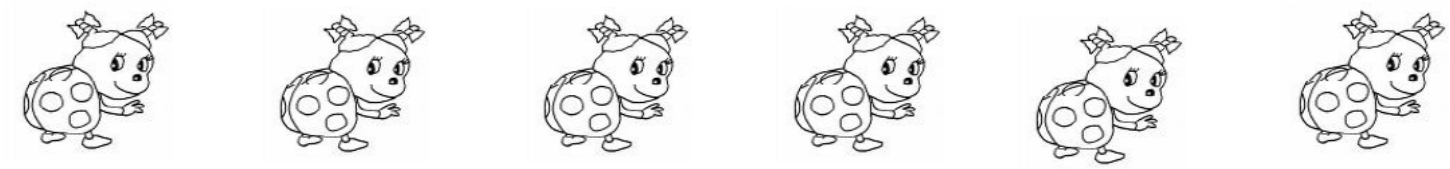
4	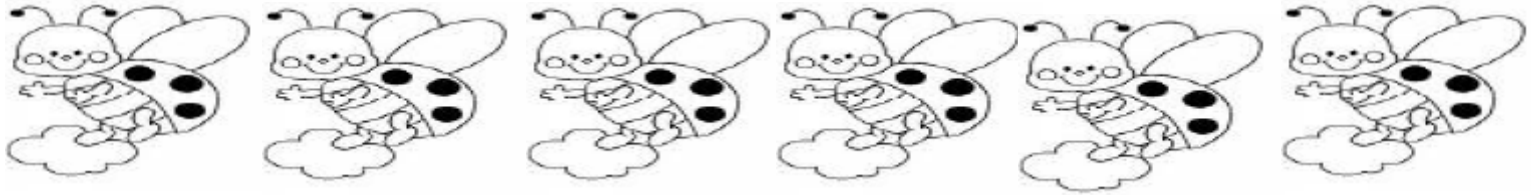
2	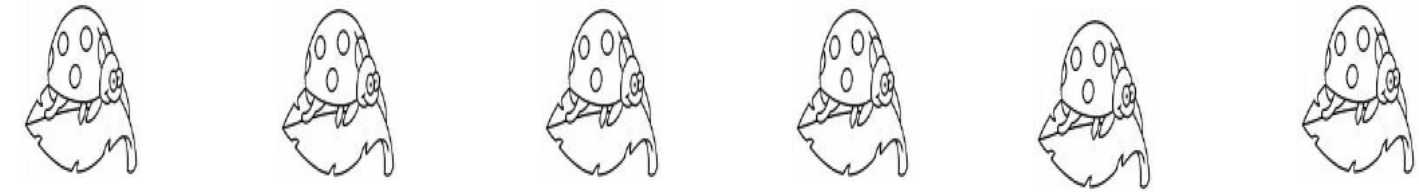
3	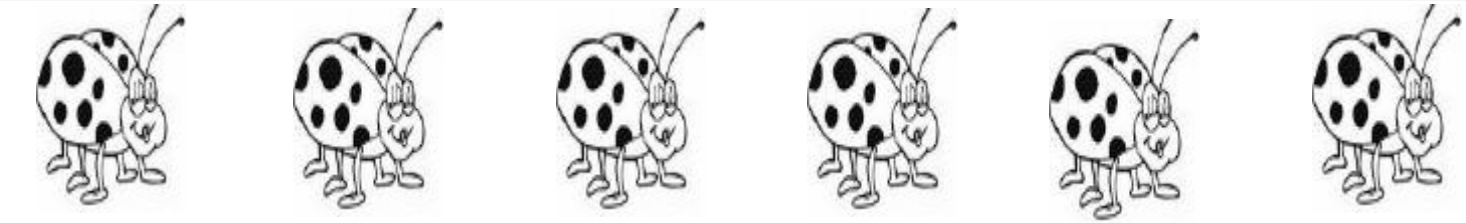

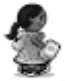

_____

Numération: la correspondance terme à terme

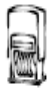

CONSIGNE 1: Dessine sur le dos des coccinelles le nombre de point demandé.

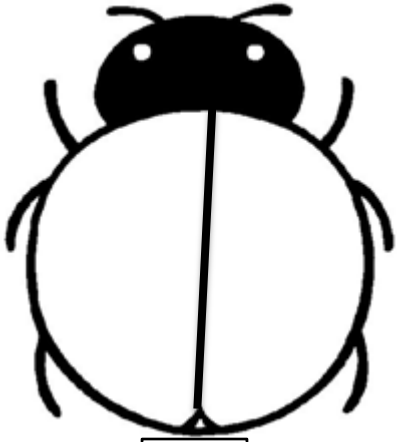

3

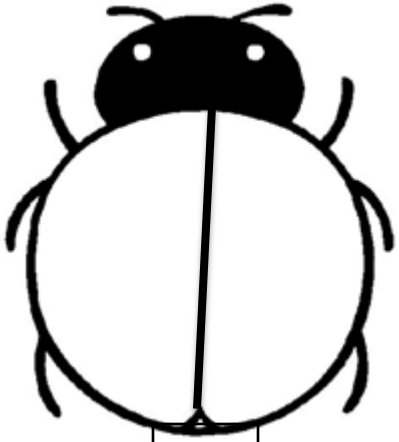

4

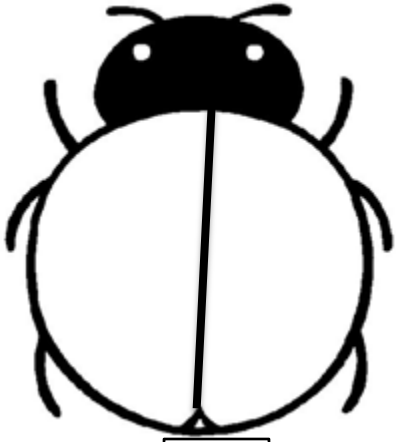

2

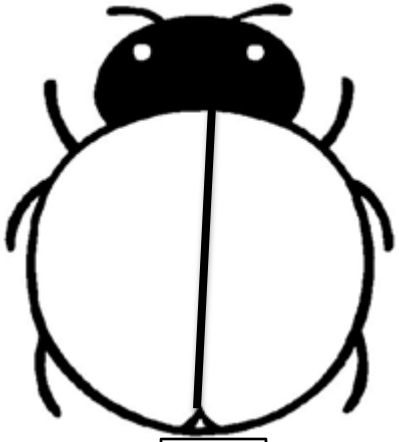

1

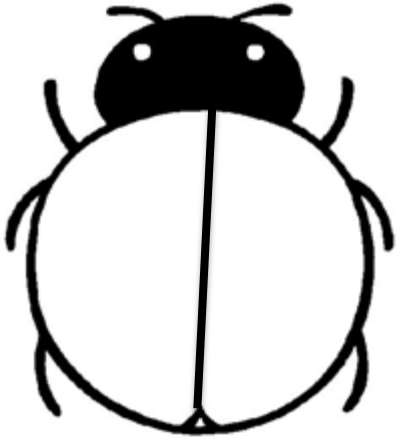

2

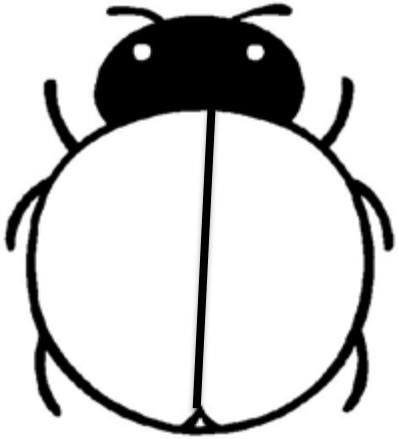

3

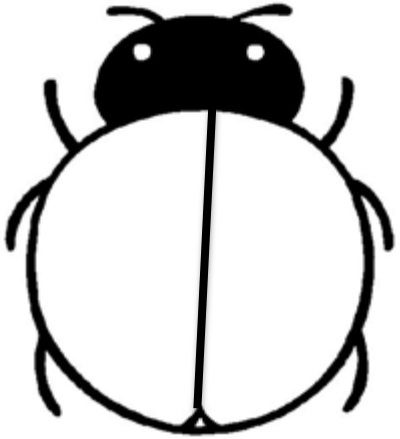

4

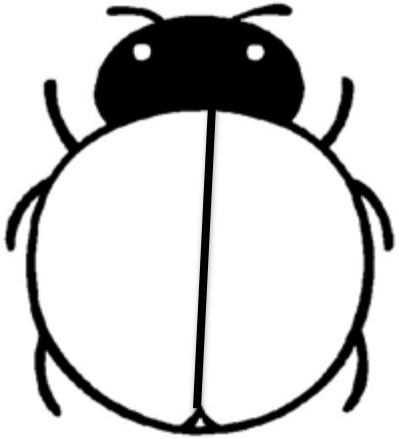

1

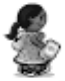

_____

Numération: la correspondance terme à terme

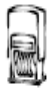

CONSIGNE 1: Dessine sur le dos des coccinelles le nombre de point demandé.

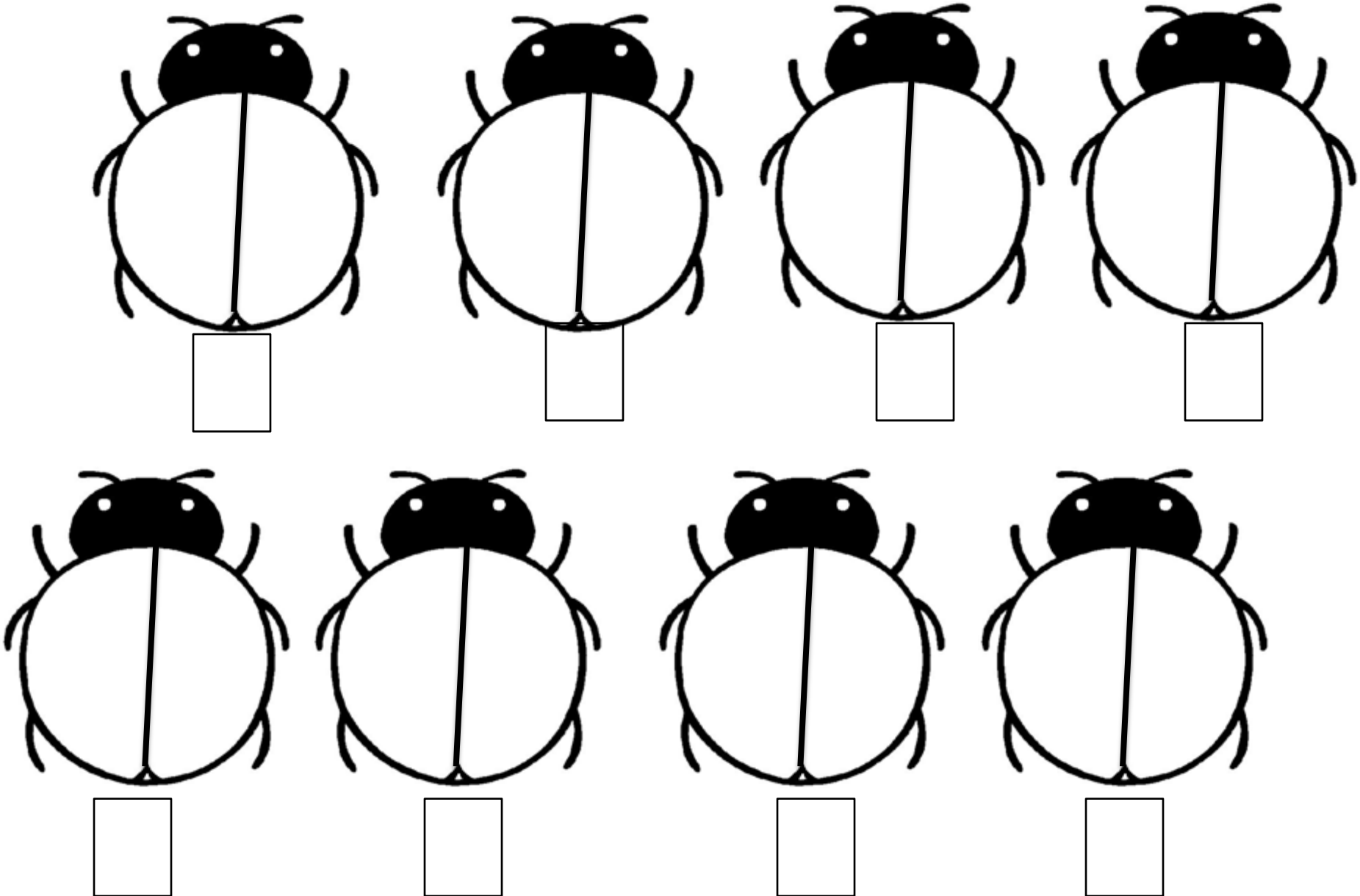

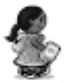

_____

Numération: la correspondance terme à terme

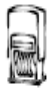

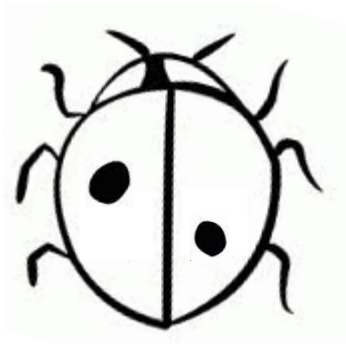

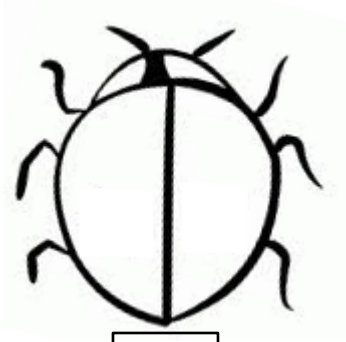

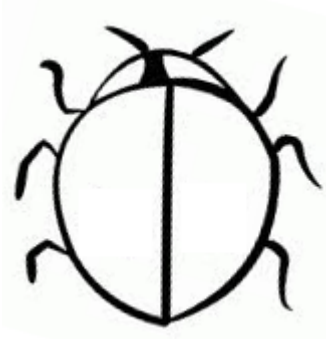

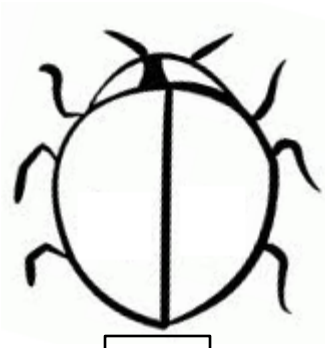

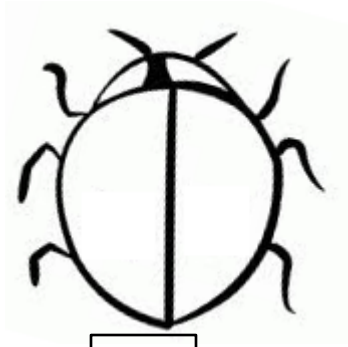

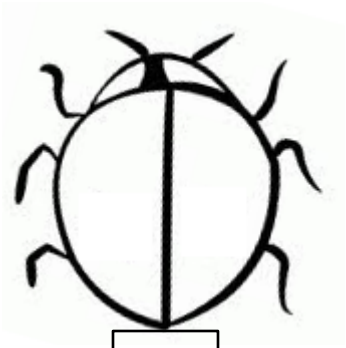

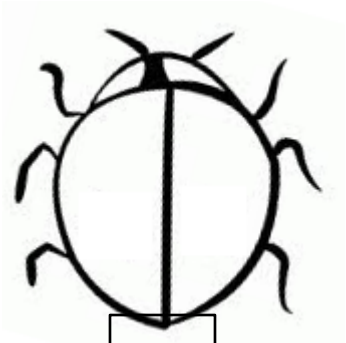

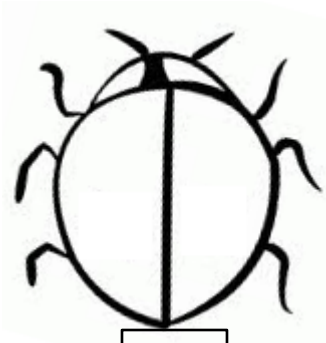

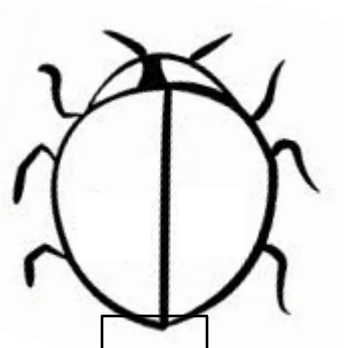

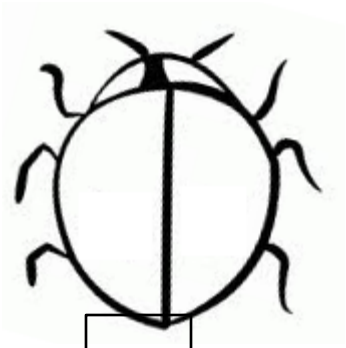

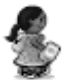

CONSIGNE 1: Compte le nombre de points sur chaque coccinelle et écris ce nombre dans la case du bas.

_____

Numération: la correspondance terme à terme

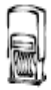

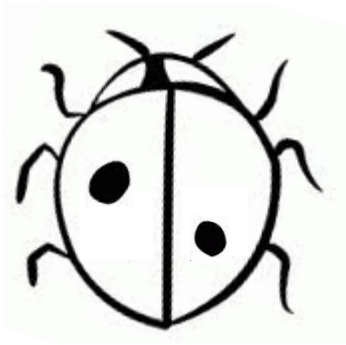

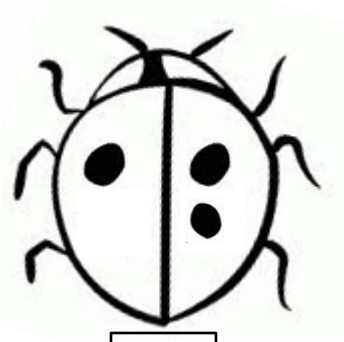

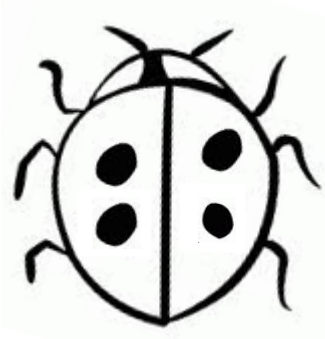

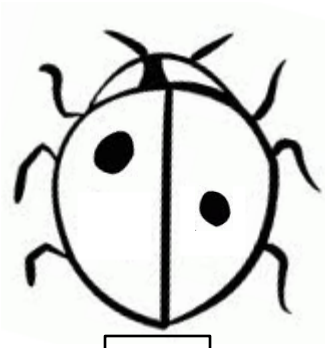

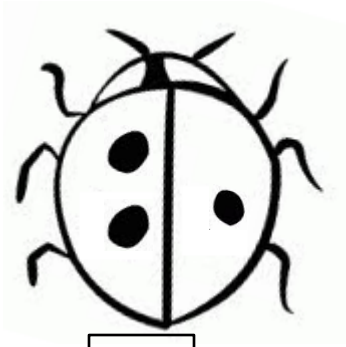

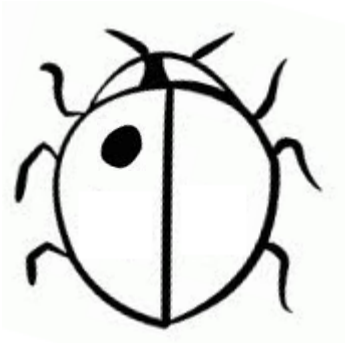

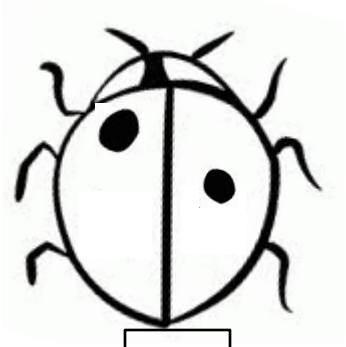

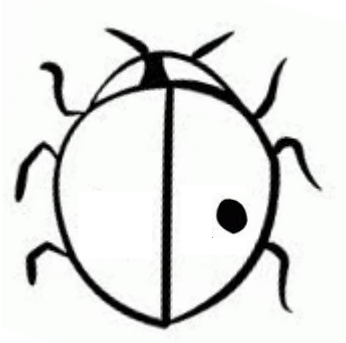

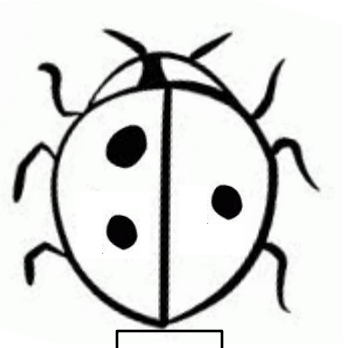

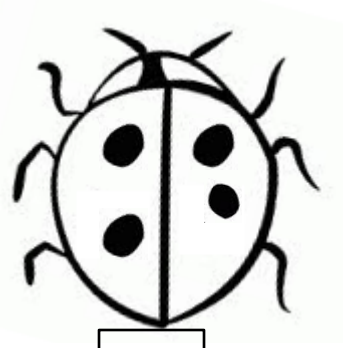

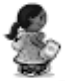

CONSIGNE 1: Compte le nombre de points sur chaque coccinelle et écris ce nombre dans la case du bas.

_____

Numération: la correspondance terme à terme

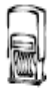

CONSIGNE 1: Ecris les nombre de 1 à 6 comme le modèle.

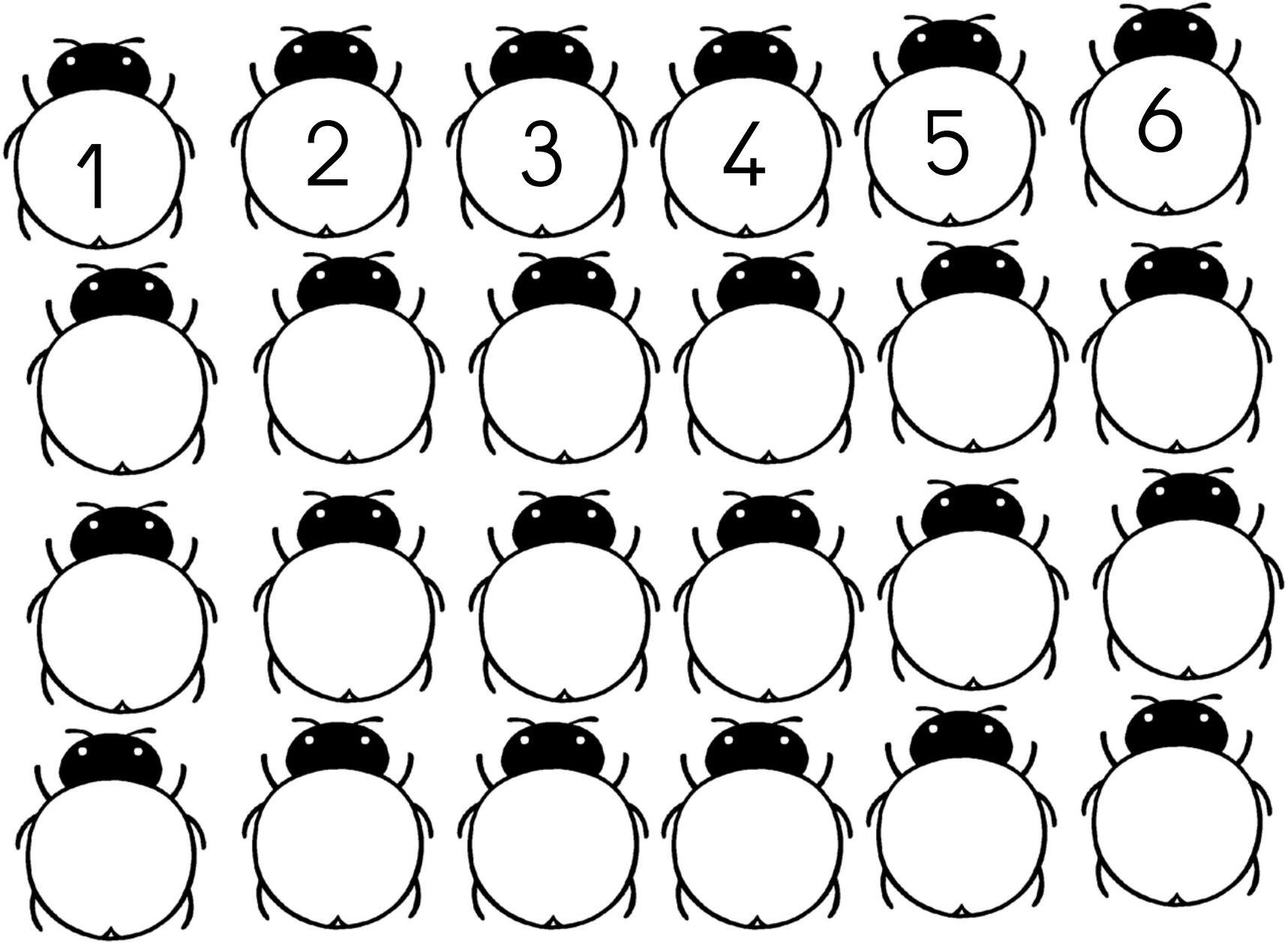

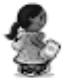

_____

Numération: la correspondance terme à terme

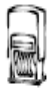

CONSIGNE 1: Complète pour que les coccinelles aient toutes points sur le dos

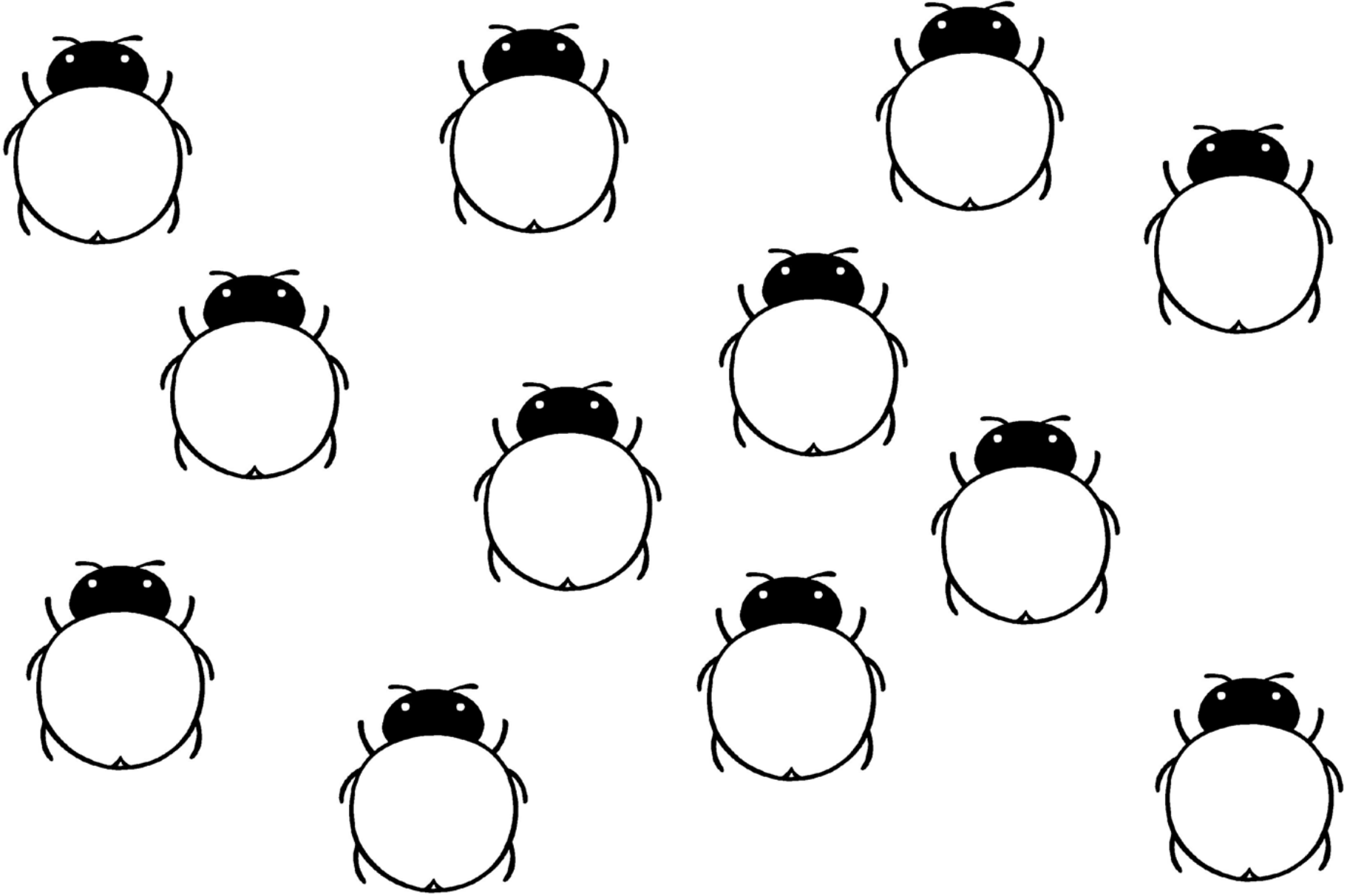

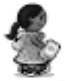

_____

Numération: la correspondance terme à terme

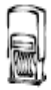

CONSIGNE 1: Complète pour que les coccinelles aient toutes 4 points sur le dos

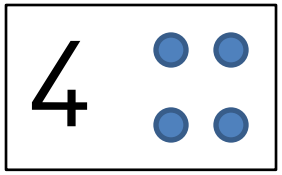

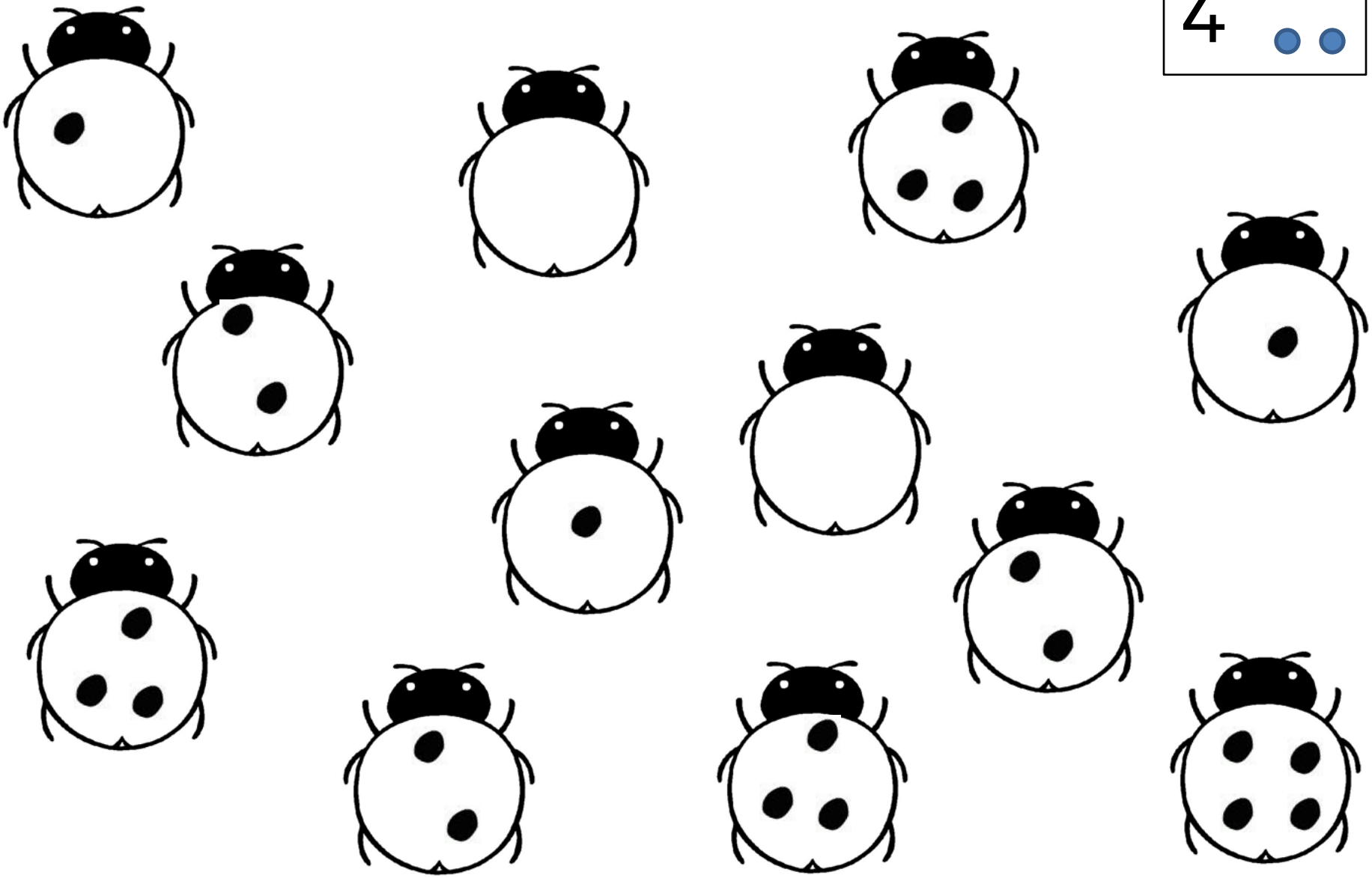

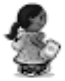

_____

Numération: le nombre

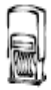

CONSIGNE 1: Colorie les cartes où il y a 3 coccinelles.

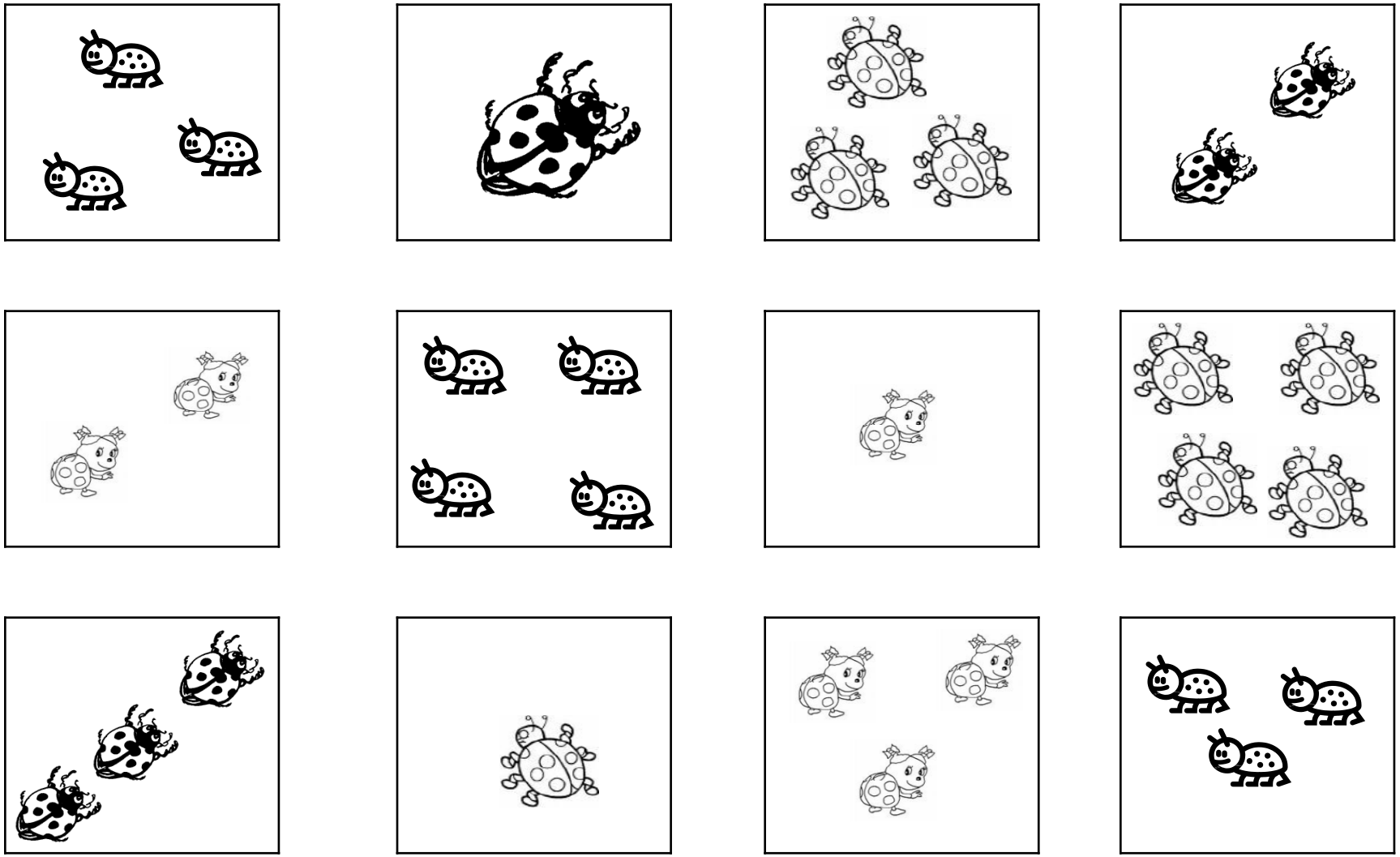

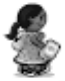

_____

Numération: le nombre

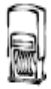

CONSIGNE 1: Relie les cartes au nombre correspondant.

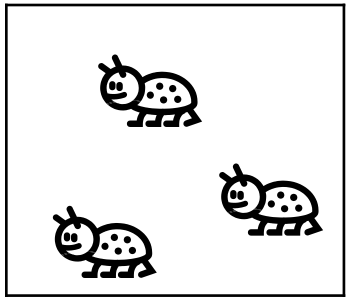

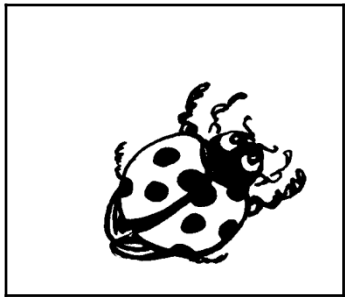

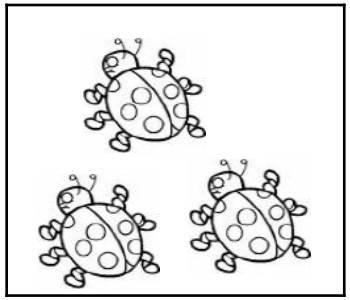

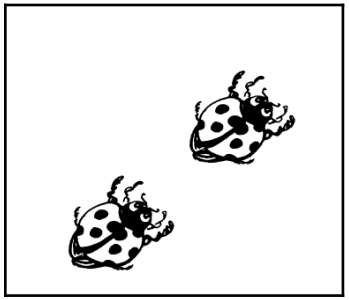

1

2

3

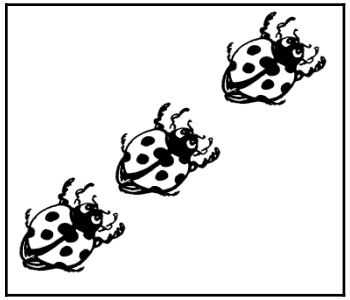

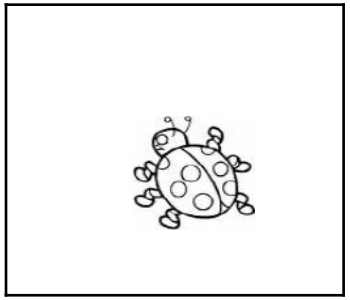

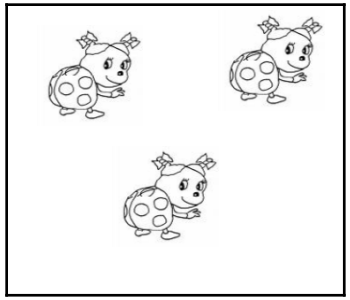

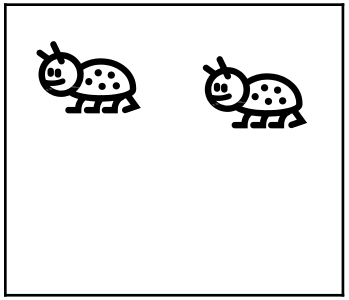