Semaine 1 Sept2016

# Les nombres de 0 à 20

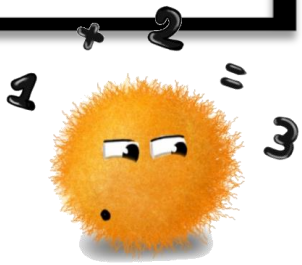


## ❶ Compte et écris le résultat:

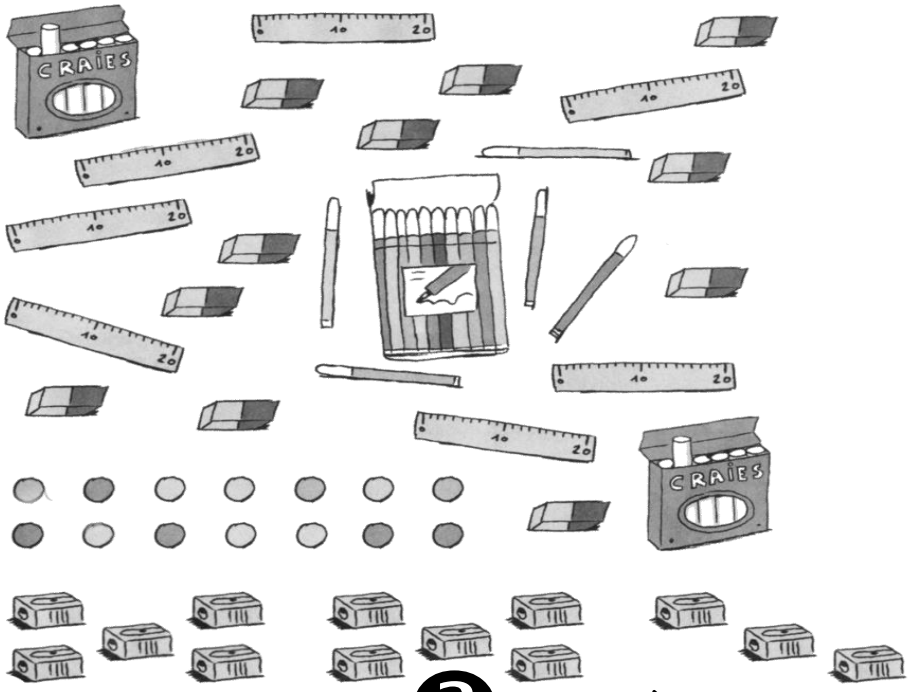


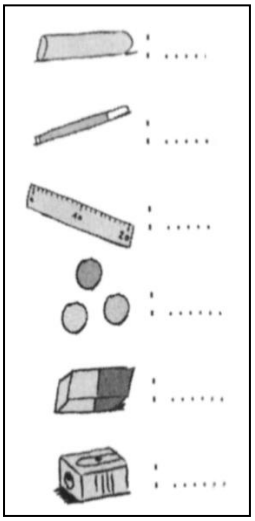

## ❷ Complète

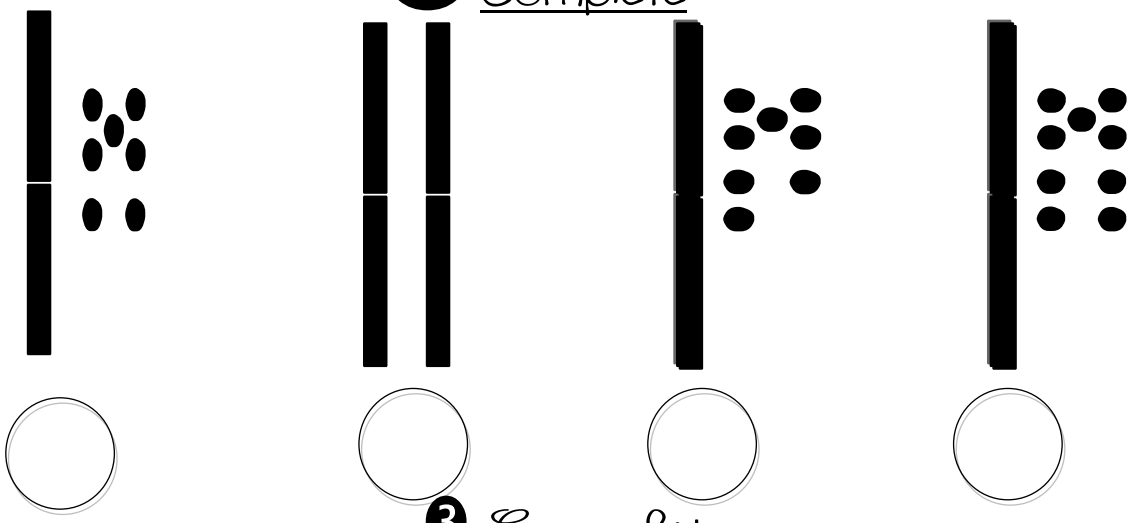

## ❸ Complète:

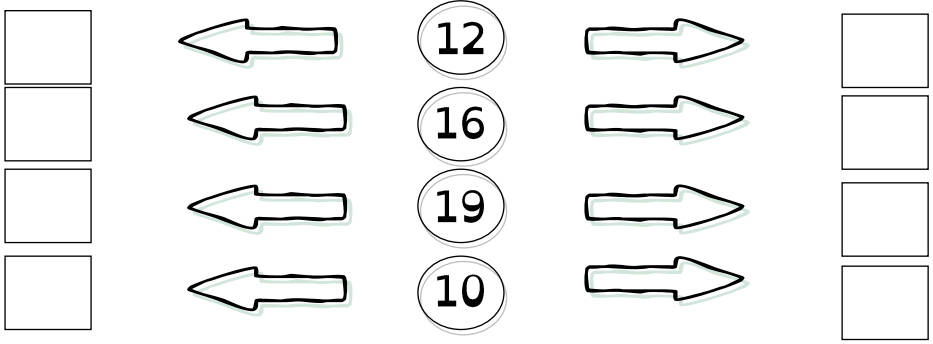


## ❹ Complète la bande numérique :

| | | | | | | | | | | | | | | | | | | | |
|---|---|---|---|---|---|---|---|---|---|---|---|---|---|---|---|---|---|---|---|
| 5 | | | | | 10 | | | | | 15 | | | | | | | | | 20 |

Semaine 1 Sept2016

## 1 Compte

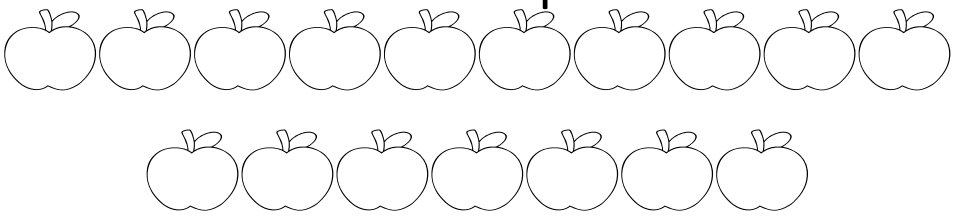

10 + .....

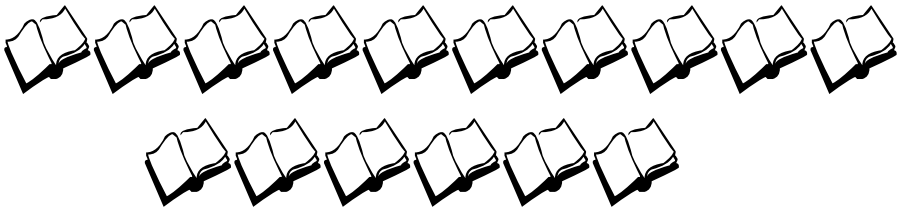

10 + .....

## 2 Complète:

| | | |
|---|---|---|
| 12 | → | 10+2 |
| 14 | → | 10 + ..... |
| 17 | → | 10 + ..... |
| 11 | → | 10 + ..... |

| | | |
|---|---|---|
| 15 | ← | 10+5 |
| ..... | ← | 10+3 |
| ..... | ← | 10+6 |
| ..... | ← | 10+9 |

## 3 Relie

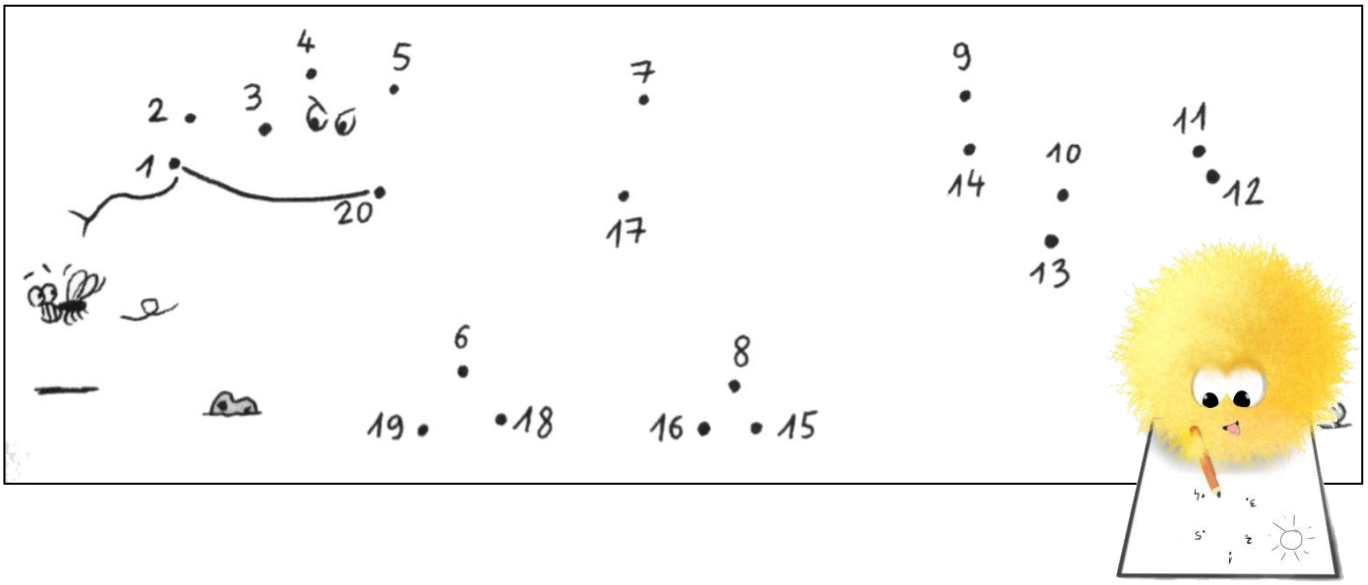


## Continue:

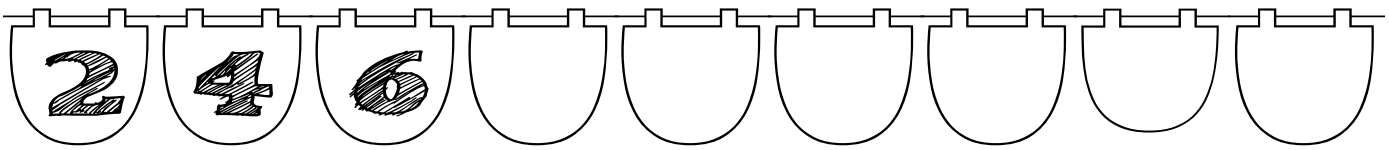

# Se repérer sur un quadrillage:

Semaine 1 Sept2016

**Consigne :** repère les dessins sur le quadrillage grâce à leur code.

❶

| | | | | | | | |
|---|---|---|---|---|---|---|---|
| 7 | | ♣ | | | | | |
| 6 | | | | | ◆ | | |
| 5 | ♥ | | | | | | |
| 4 | | | | ♠ | | | |
| 3 | | | | | | | ● |
| 2 | | ▲ | | | | | |
| 1 | | | | | | | |
| | A | B | C | D | E | F | G |

| | |
|---|---|
| ♣ | B,7 |
| ♠ | |
| ▲ | |
| ● | |
| ♥ | |
| ◆ | |

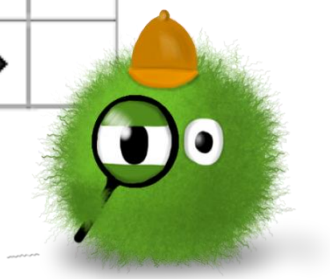

❷

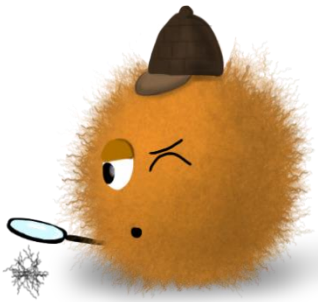

| | |
|---|---|
| ♣ | B,4 |
| ◆ | A,1 |
| ♥ | G,3 |
| ♠ | F,7 |
| ▲ | C,6 |
| ● | D,2 |

| | | | | | | | |
|---|---|---|---|---|---|---|---|
| 7 | | | | | | | |
| 6 | | | | | | | |
| 5 | | | | | | | |
| 4 | | | | | | | |
| 3 | | | | | | | |
| 2 | | | | | | | |
| 1 | | | | | | | |
| | A | B | C | D | E | F | G |

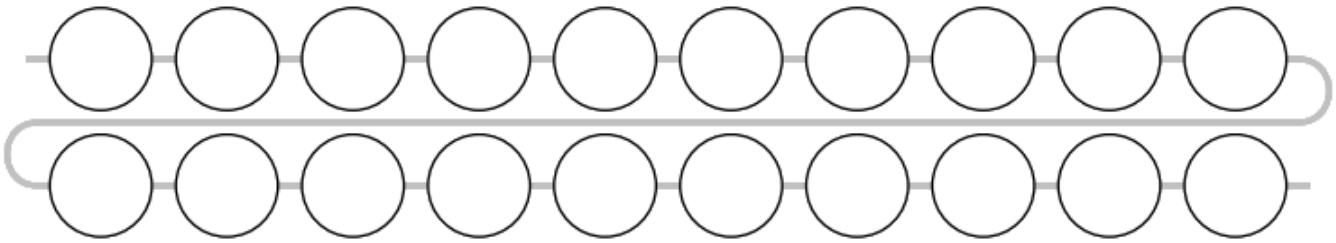

❸ Continue:

# Ecriture et calculs simples

Semaine 1 Sept2016

## 1 Repasse sur chaque nombre en couleur:

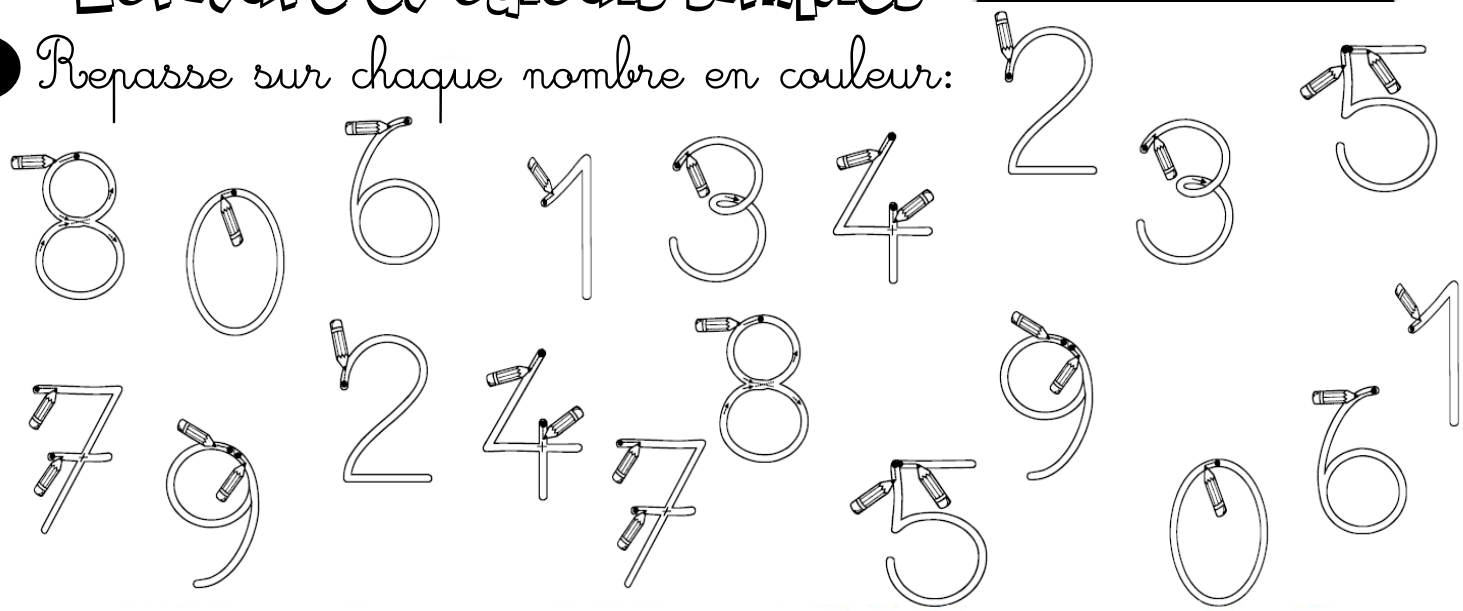

## 2 Complète les boîtes avec le nombre noté:

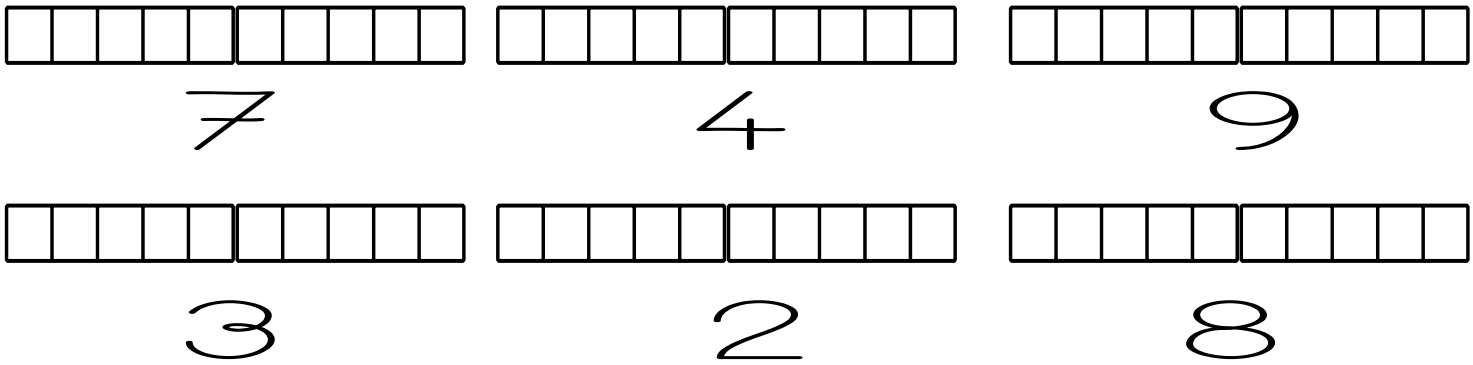


## 3 Complète et calcule

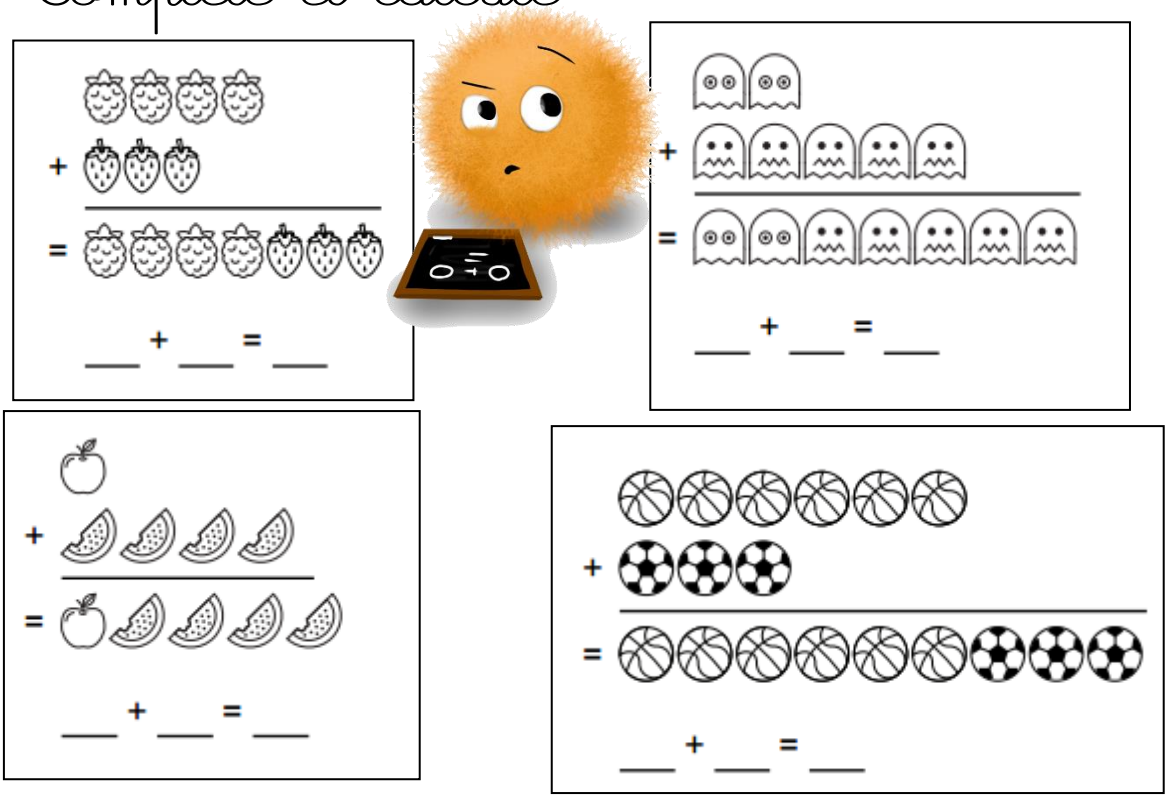