# Révisons les polygones et les polyèdres

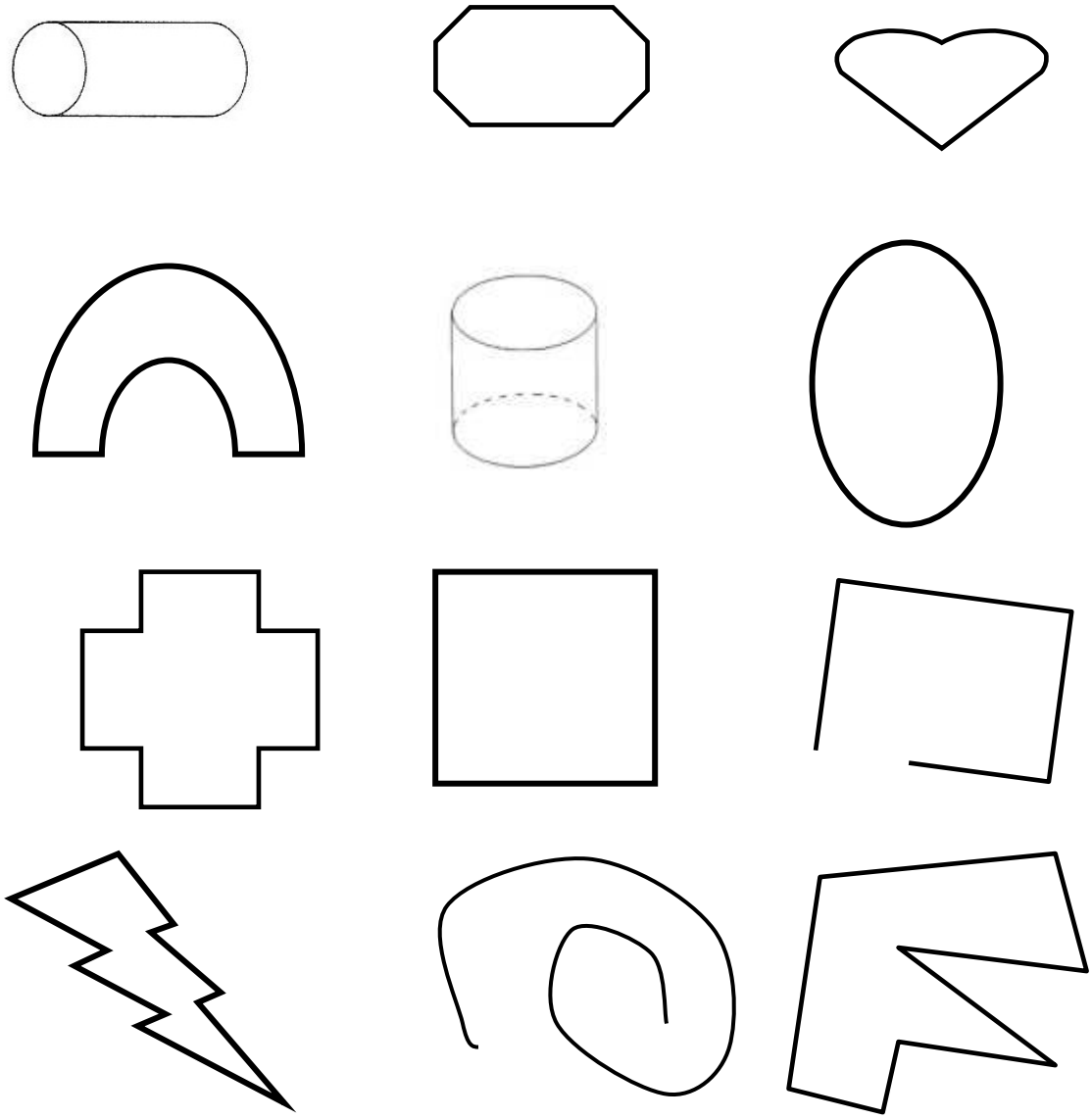

***Parmi les figures géométriques suivantes, colorie les polygones***

***Complète la définition du polyèdre***

Un polyèdre est un _____ dont toutes les _____sont _____ _____, il ne _____ pas.

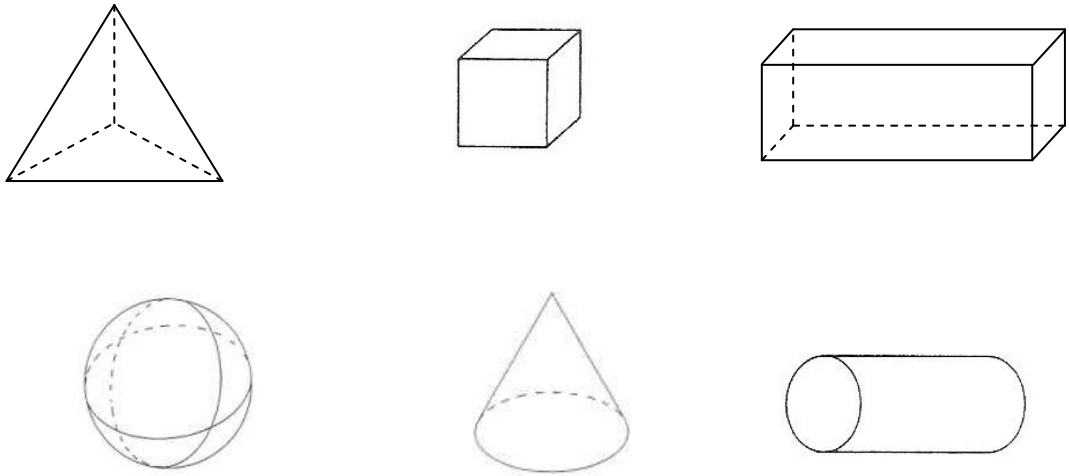

***Colorie les polyèdres en jaune et les non-polyèdres en bleu.***

***Complète la définition du polygone***

Un polygone est une_____(forme)_____, _____et dont tous les_____sont tracés _____ _____.

***Replace les éléments du solide sur le dessin***

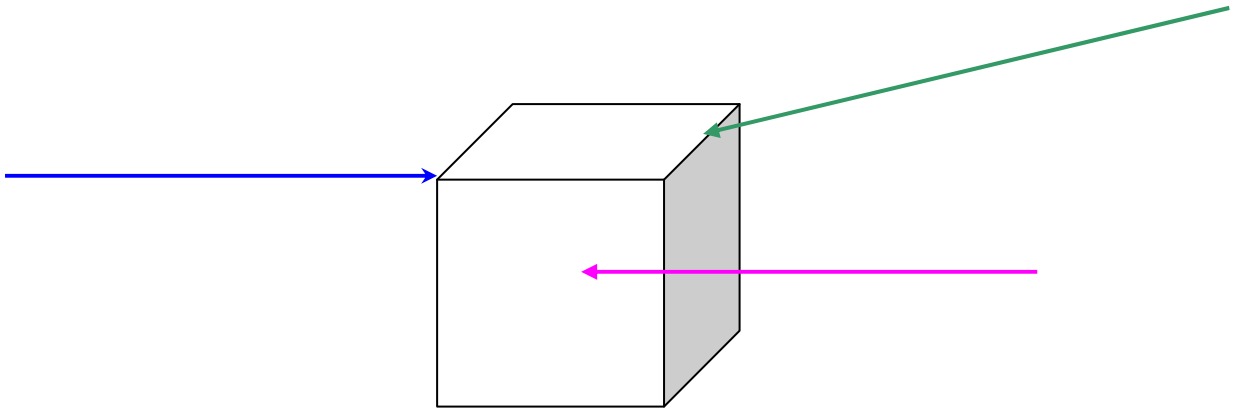

***Classe les polygones***

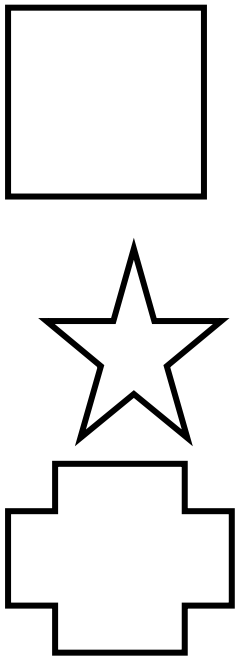

| Nombre de côtés | Nombre de sommets |
|---|---|
| | |
| | |
| | |

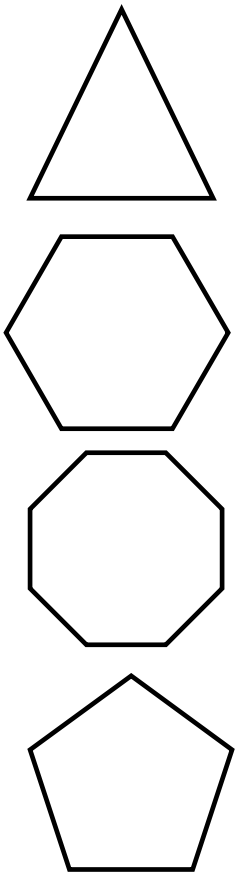

| | |
|---|---|
| | |
| | |
| | |
| | |

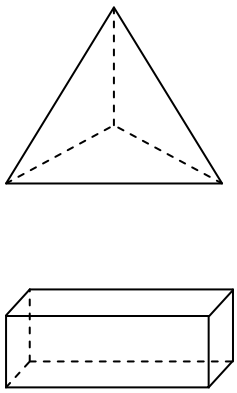

***Classe les polyèdres***

| Nombre de faces | Nombre d'arêtes | Nombre de sommets |
|---|---|---|
| | | |
| | | |

| | | | |
|---|---|---|---|
| 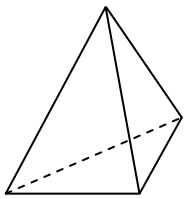 | | | |
| 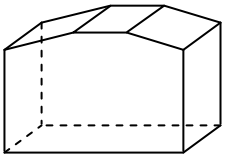 | | | |
| 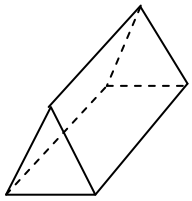 | | | |
| 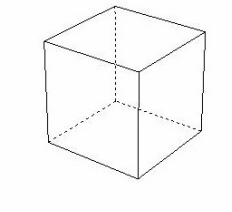 | | | |
| 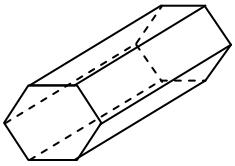 | | | |