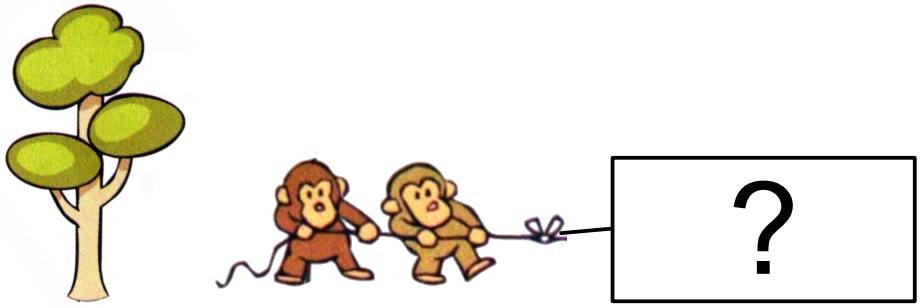

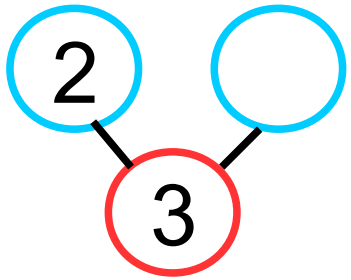

Combien derrière le cache ?

*

Nurvero

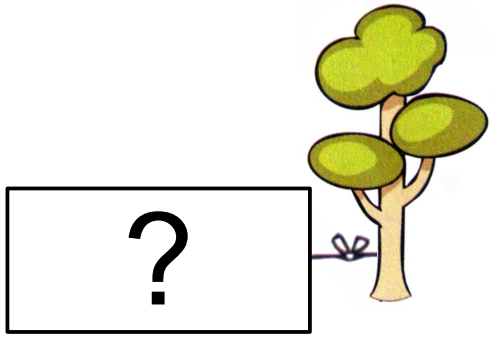

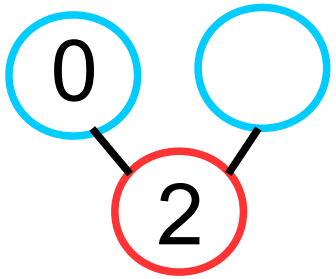

Combien derrière le cache ?

Nurvero

*

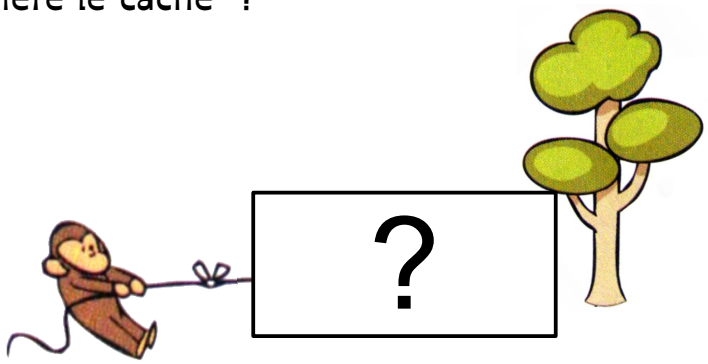

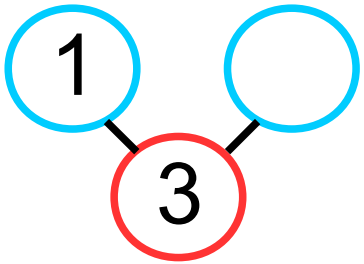

Combien derrière le cache ?

*

Nurvero

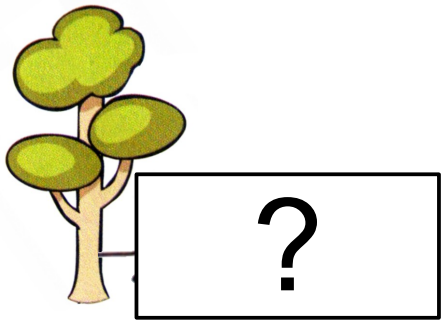

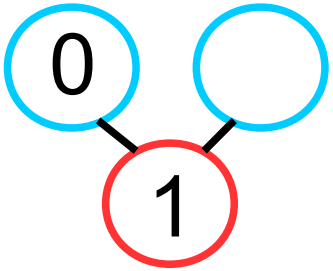

Combien derrière le cache ?

Nurvero

*

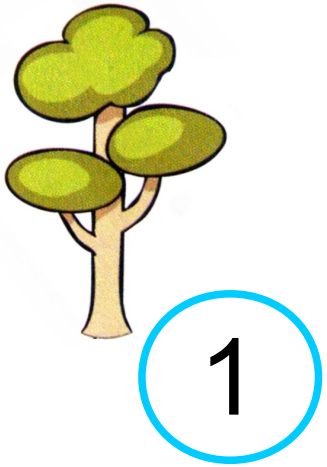

Derrière le cache, il y a

singe.

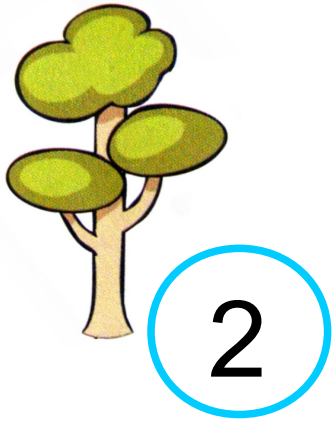

Derrière le cache, il y a

singes.

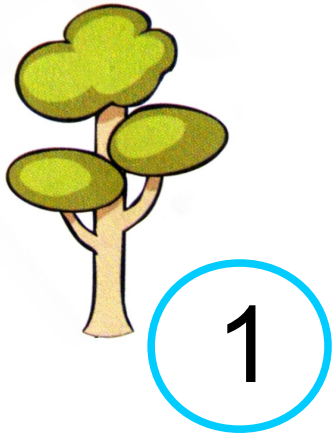

Derrière le cache, il y a

singe.

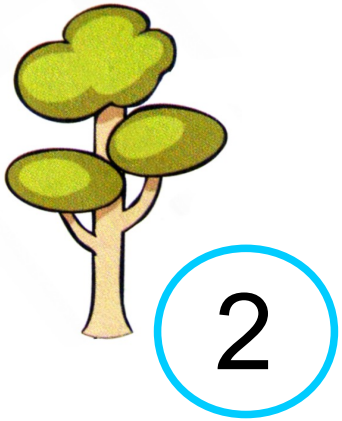

Derrière le cache, il y a

singes.

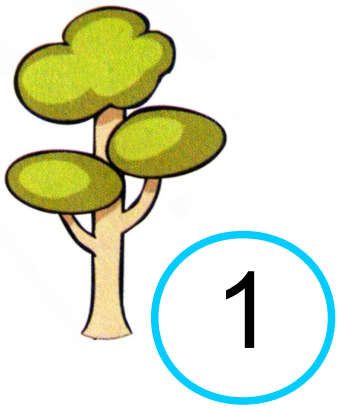

Derrière le cache, il y a

singe.

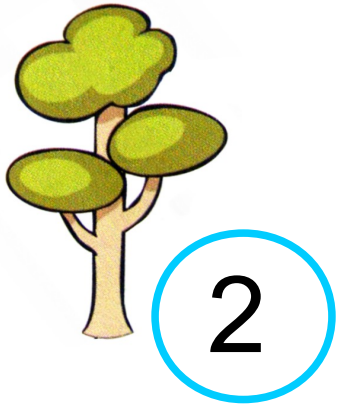

Derrière le cache, il y a

singes.

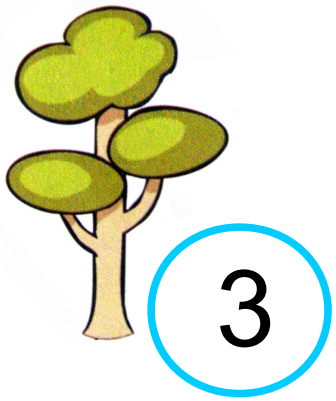

Derrière le cache, il y a

singes.

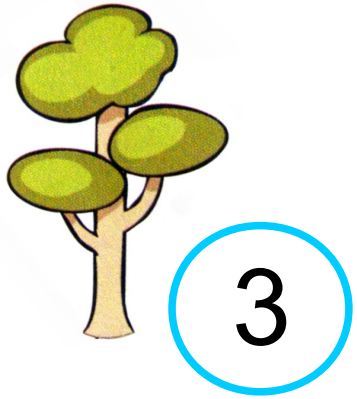

Derrière le cache, il y a

singes.

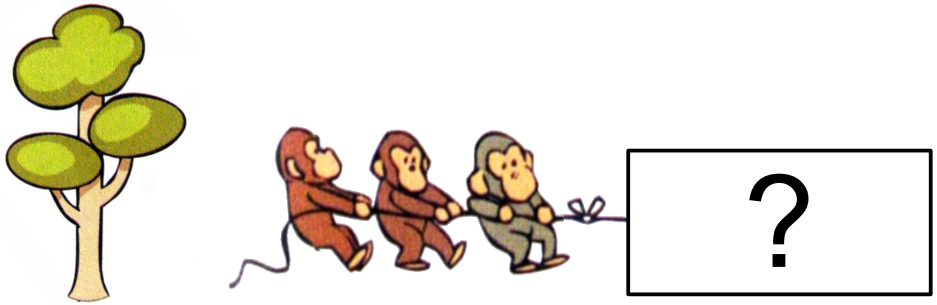

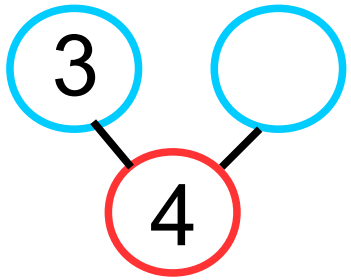

Combien derrière le cache ?

*

Nurvero

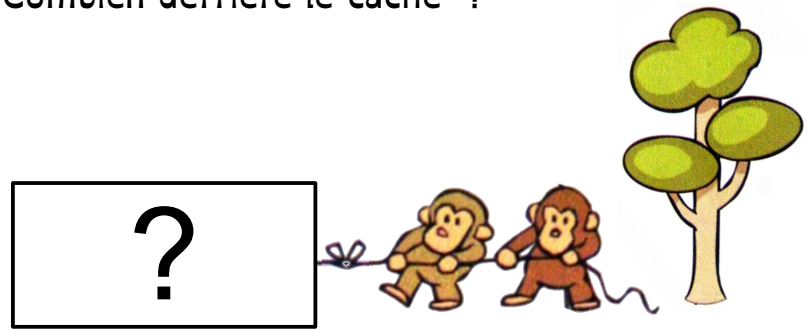

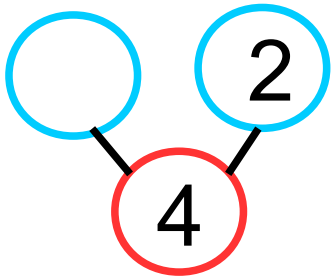

Combien derrière le cache ?

Nurvero

*

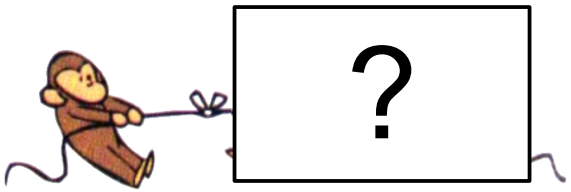

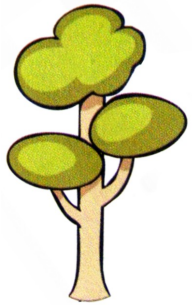

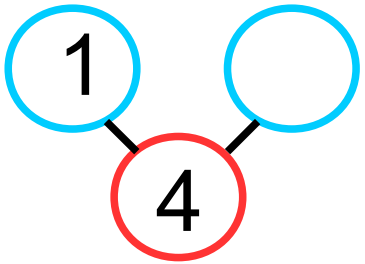

Combien derrière le cache ?

*

Nurvero

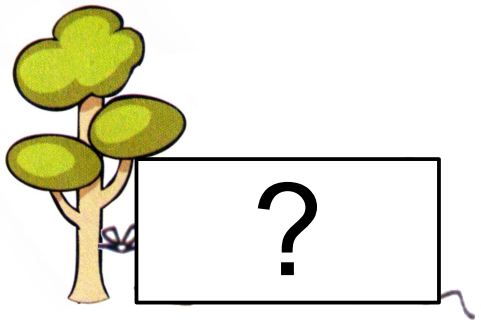

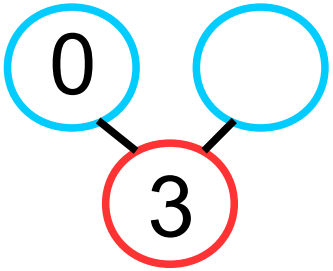

Combien derrière le cache ?

Nurvero

*

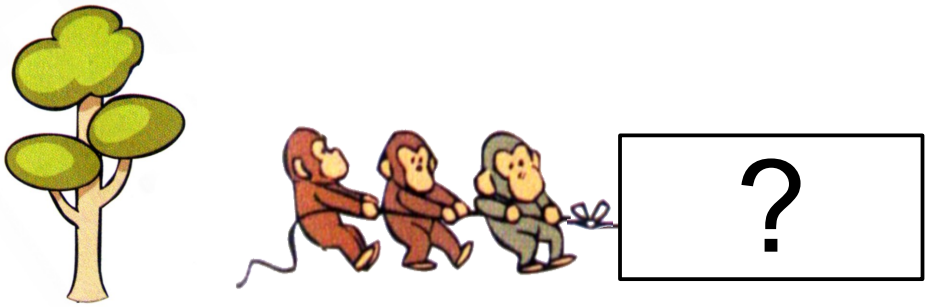

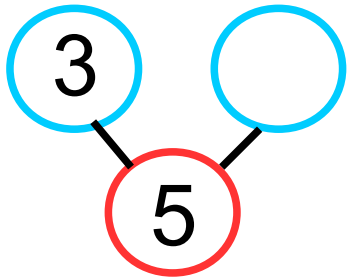

Combien derrière le cache ?

*

Nurvero

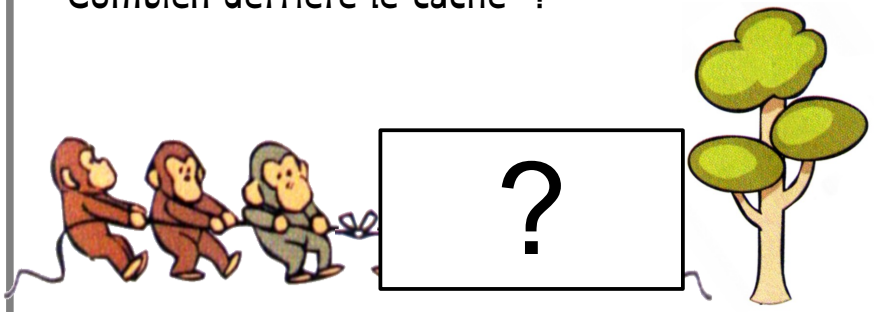

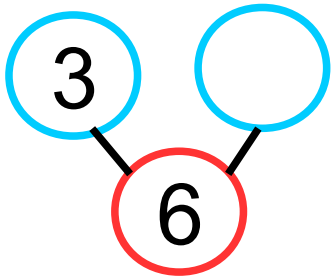

Combien derrière le cache ?

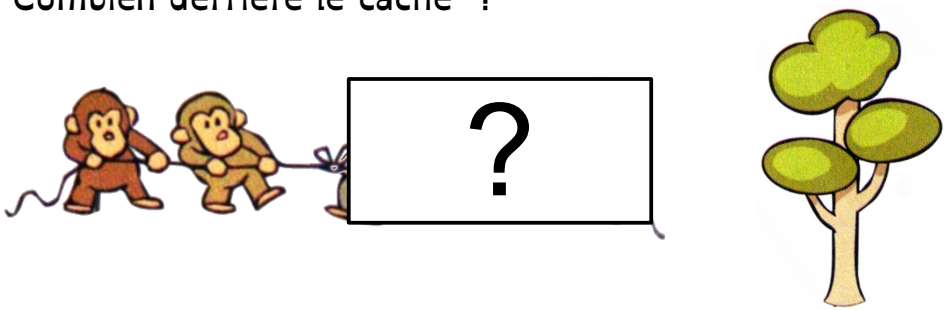

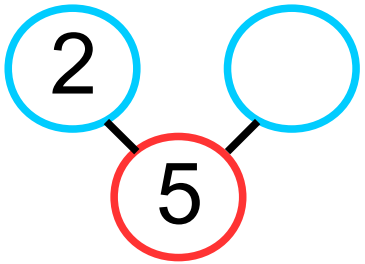

Nurvero

*

Combien derrière le cache ?

*

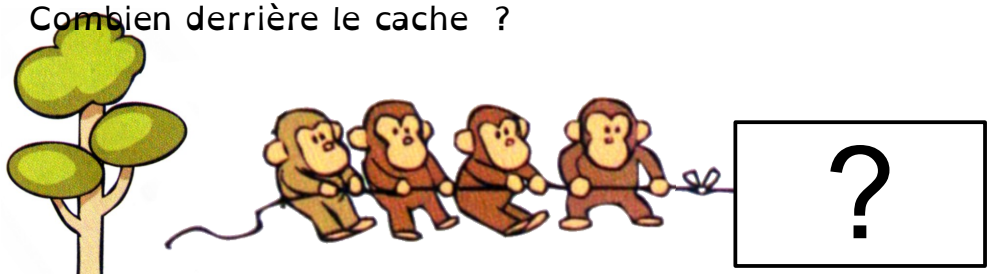

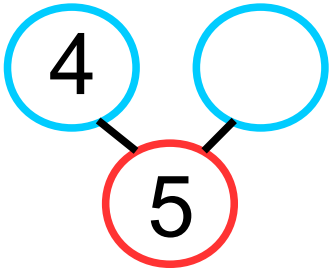

Nurvero

Combien derrière le cache ?

Nurvero

*

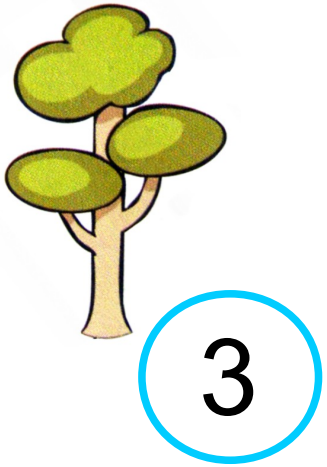

Derrière le cache, il y a

singes.

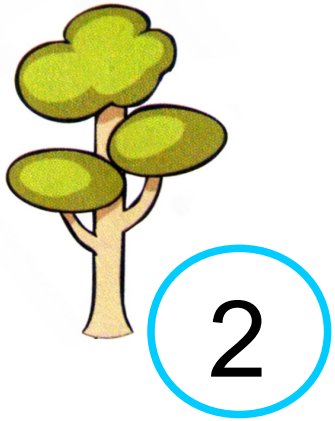

Derrière le cache, il y a

singes.

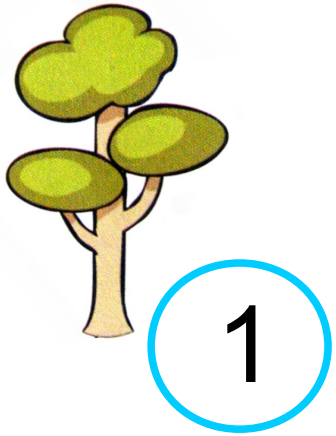

Derrière le cache, il y a

singe.

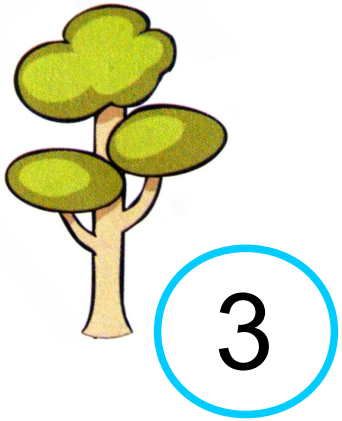

Derrière le cache, il y a

singes.

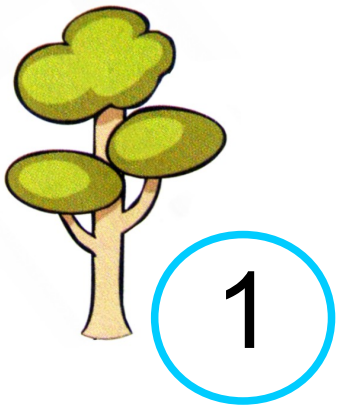

Derrière le cache, il y a

singe.

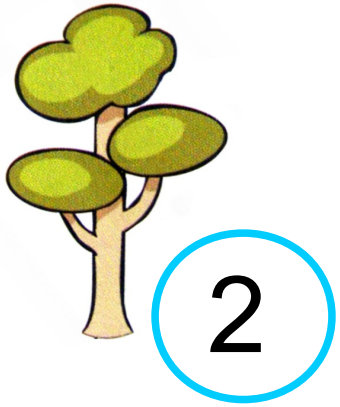

Derrière le cache, il y a

singes.

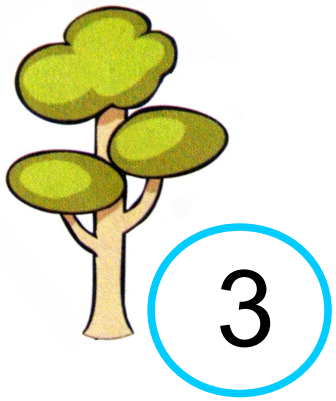

Derrière le cache, il y a

singes.

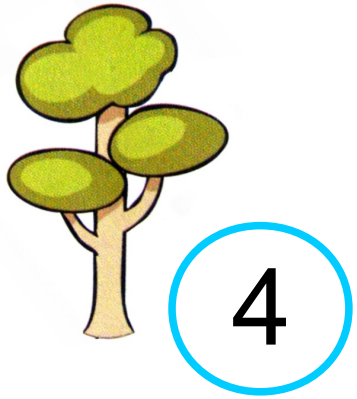

Derrière le cache, il y a

singes.

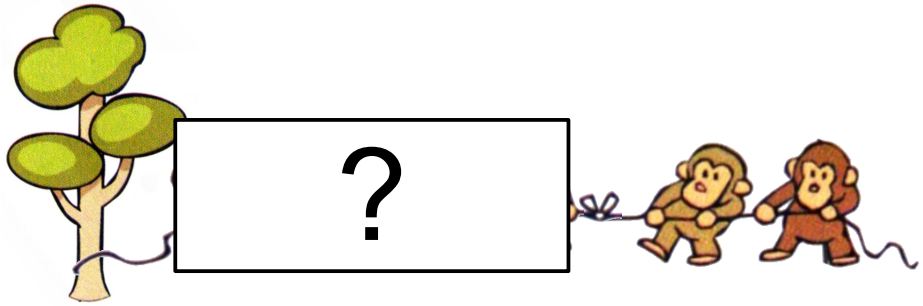

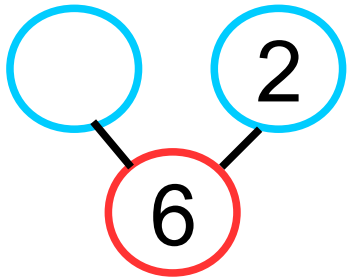

Combien derrière le cache ?

*

Nurvero

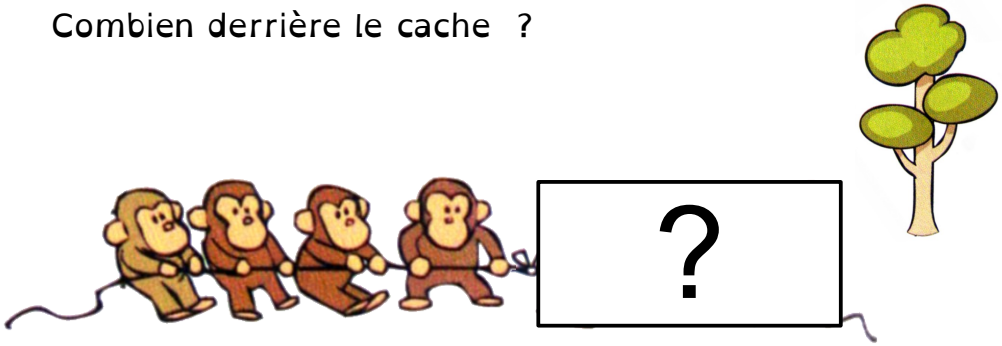

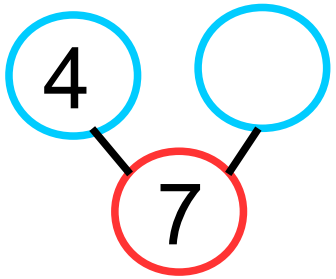

Combien derrière le cache ?

Nurvero

**

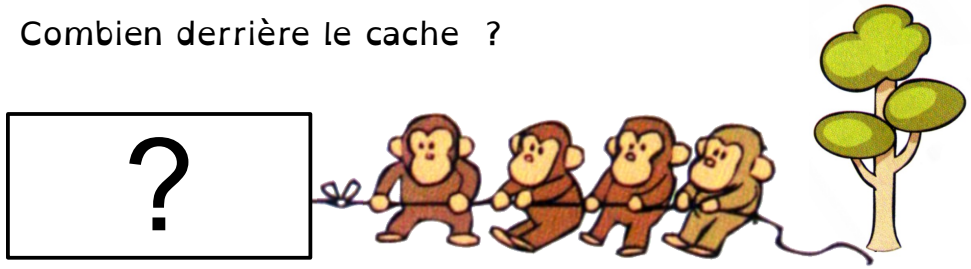

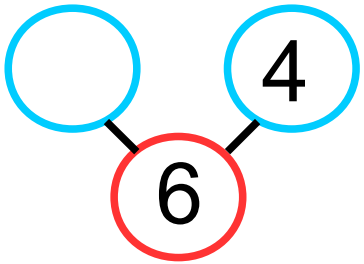

Combien derrière le cache ?

*

Nurvero

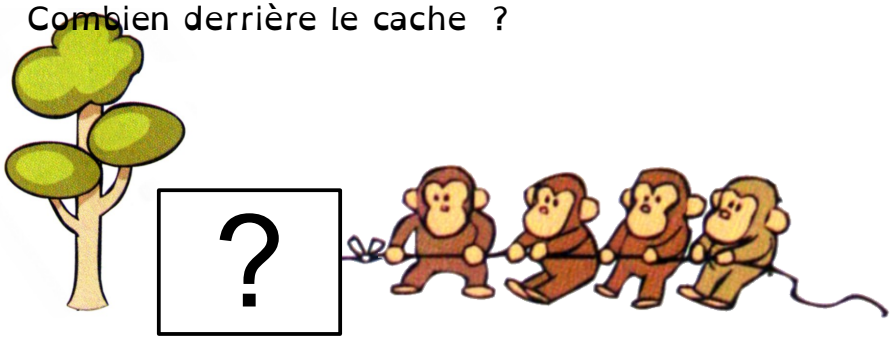

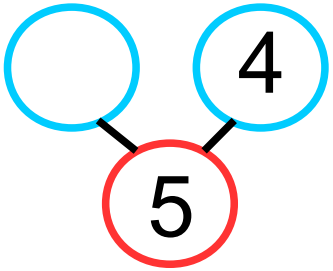

Combien derrière le cache ?

Nurvero

*

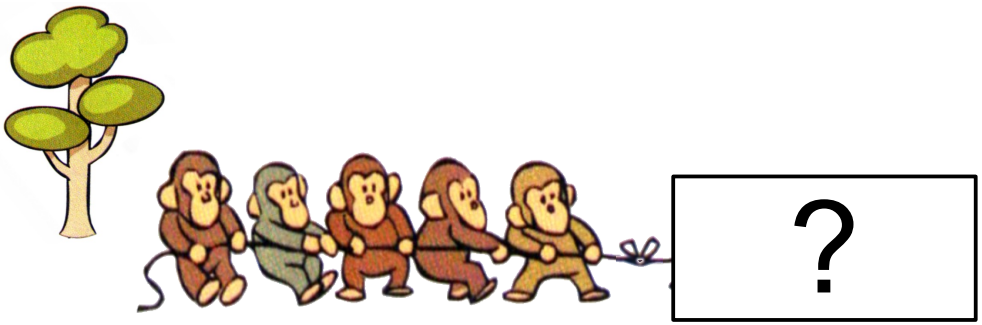

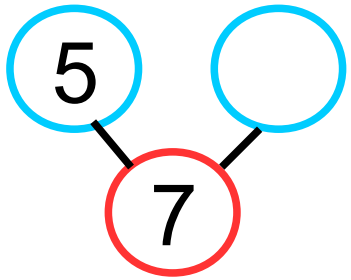

Combien derrière le cache ?

**

Nurvero

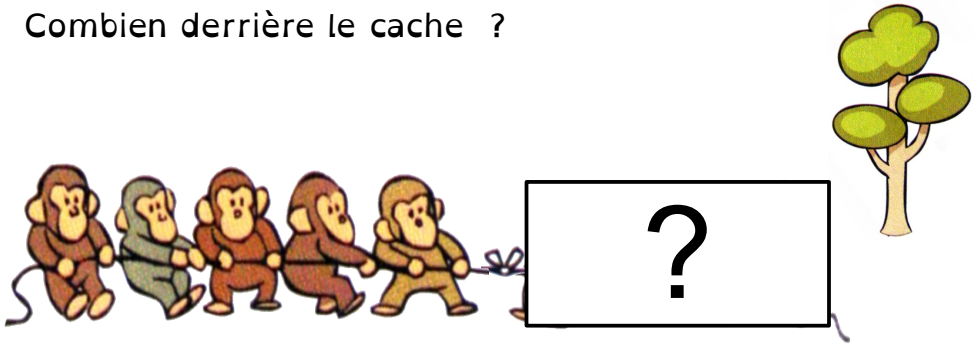

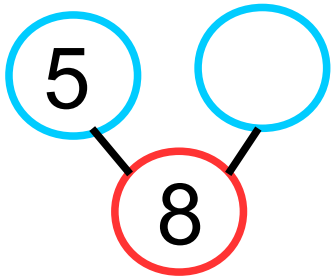

Combien derrière le cache ?

Nurvero

**

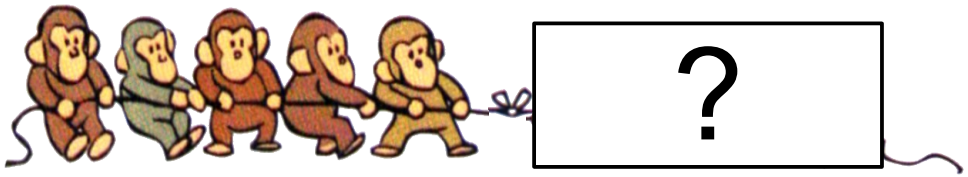

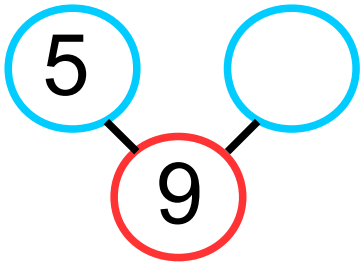

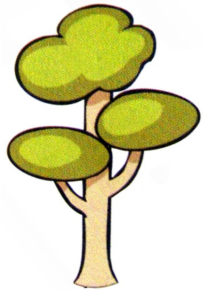

Combien derrière le cache ?

**

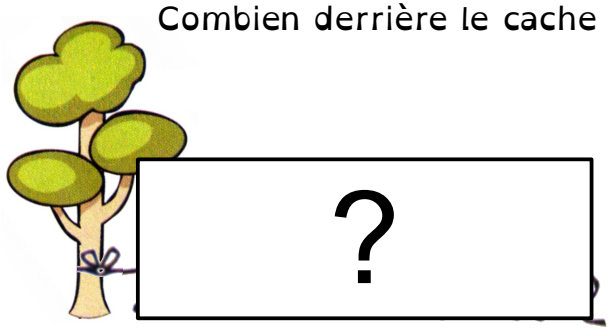

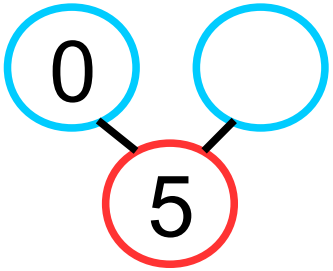

Nurvero

Combien derrière le cache ?

Nurvero

*

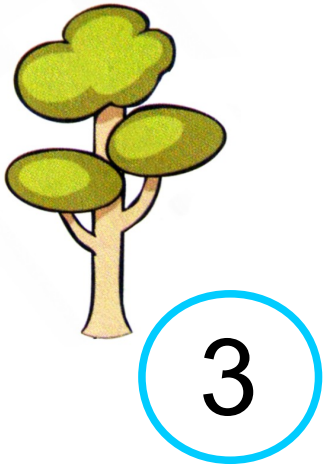

Derrière le cache, il y a

singes.

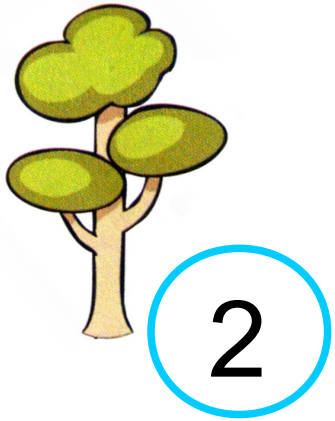

Derrière le cache, il y a

singes.

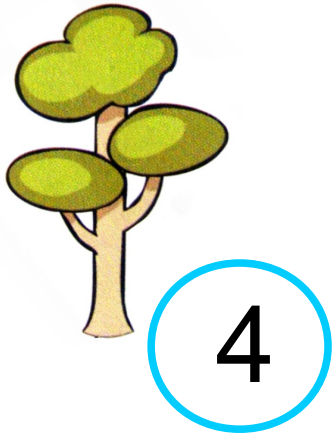

Derrière le cache, il y a

singes.

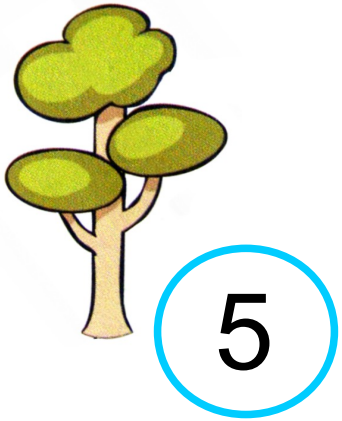

Derrière le cache, il y a

singes.

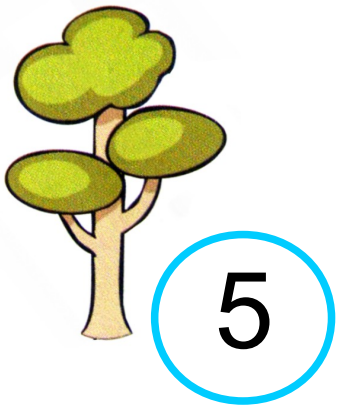

Derrière le cache, il y a

singes.

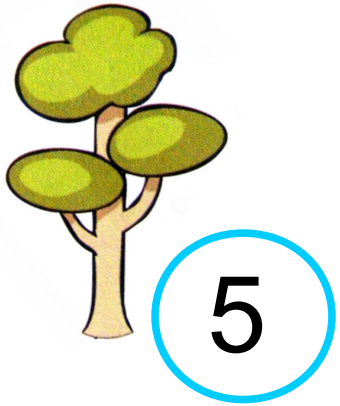

Derrière le cache, il y a

singes.

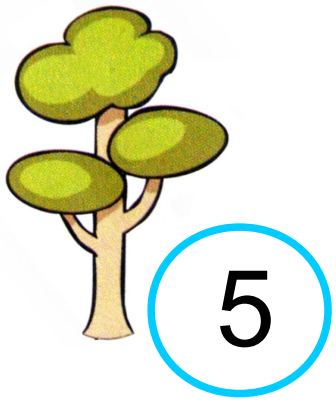

Derrière le cache, il y a

singes.

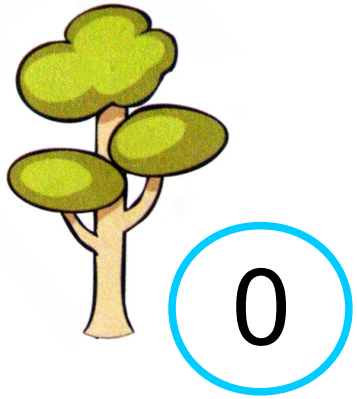

Derrière le cache, il y a

singe.

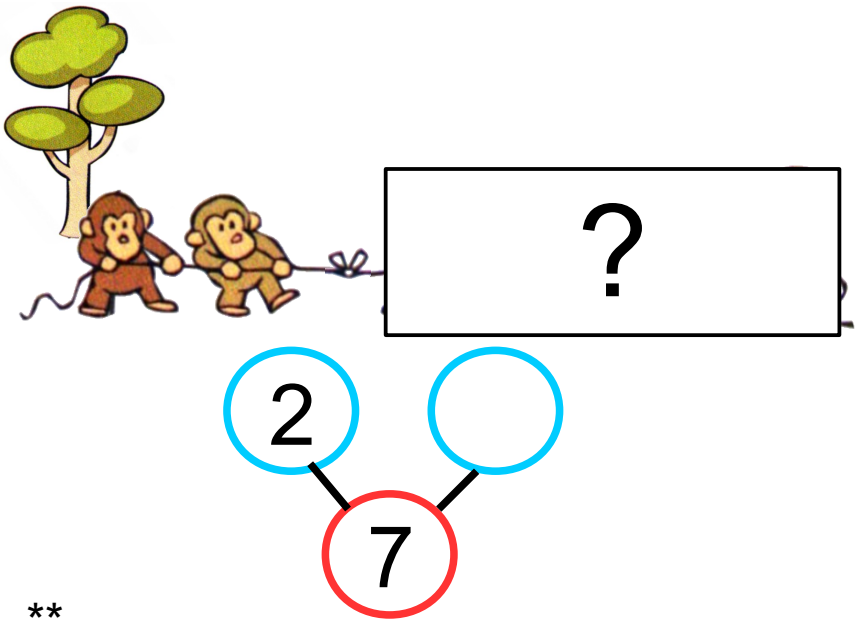

Combien derrière le cache ?

**

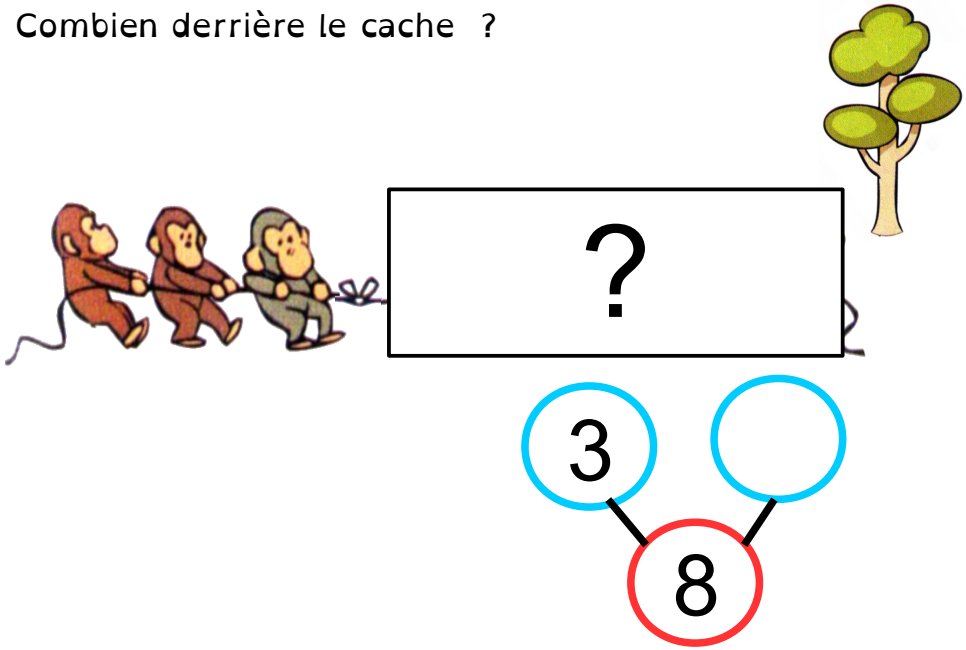

Nurvero

Combien derrière le cache ?

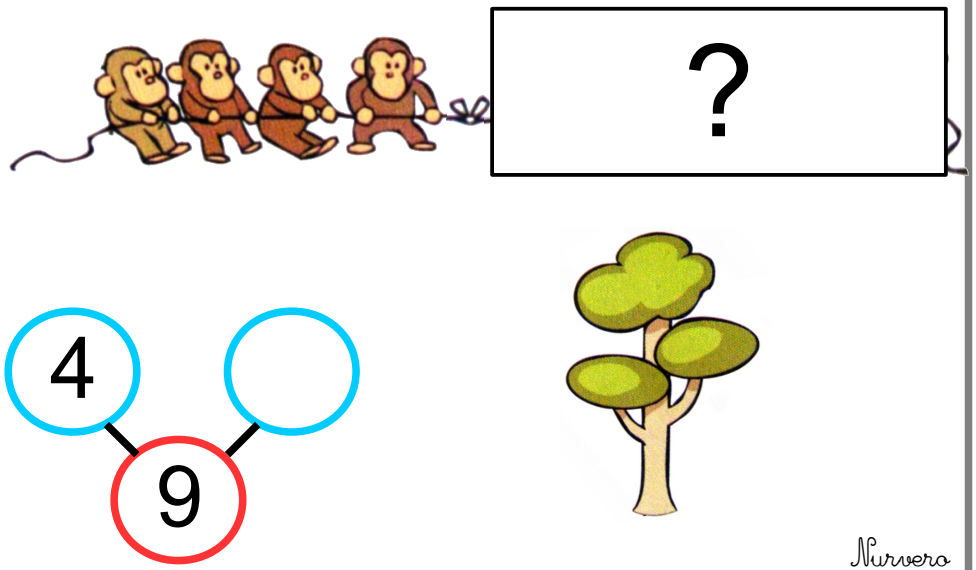

Nurvero

**

Combien derrière le cache ?

**

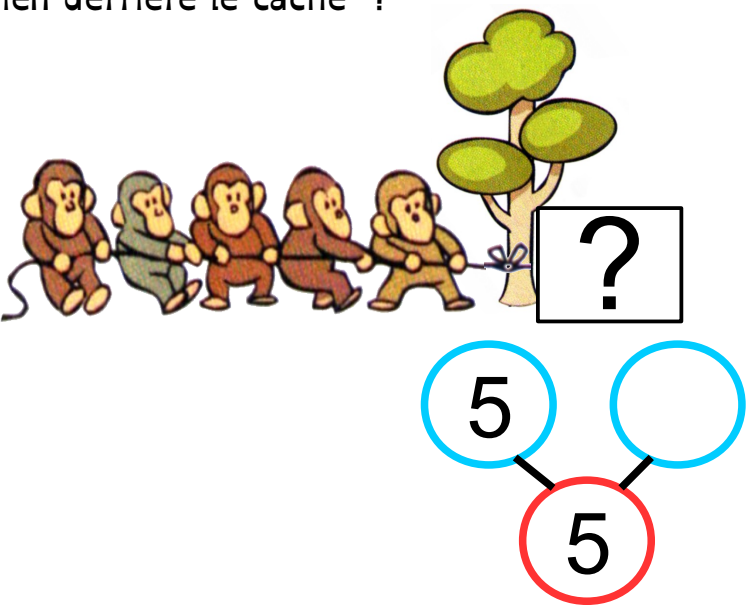

Nurvero

Combien derrière le cache ?

Nurvero

*

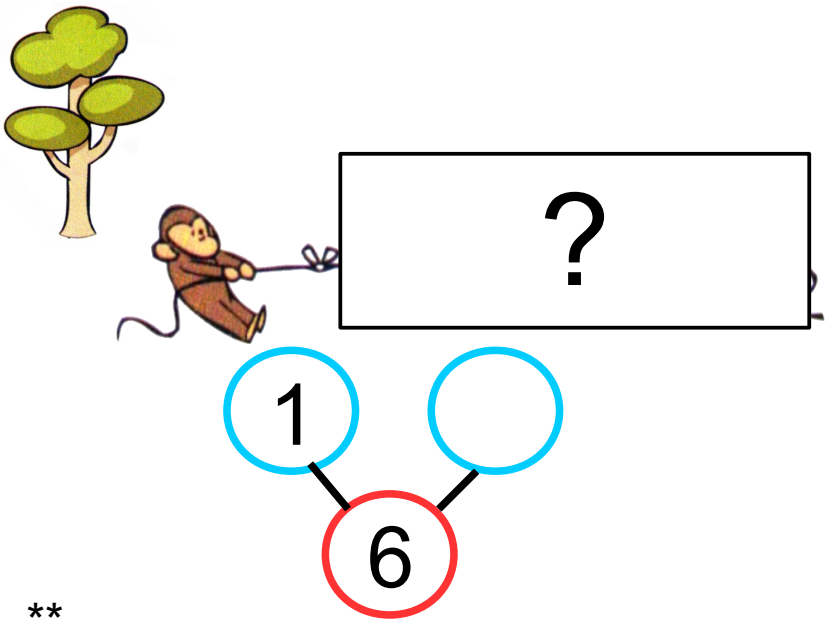

Combien derrière le cache ?

**

Nurvero

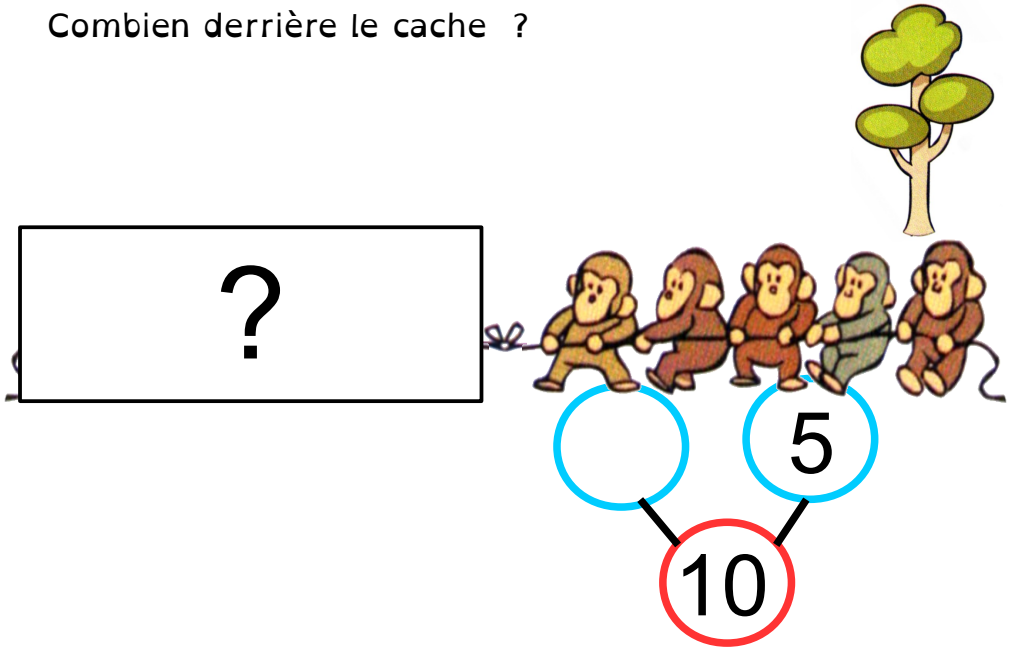

Combien derrière le cache ?

Nurvero

**

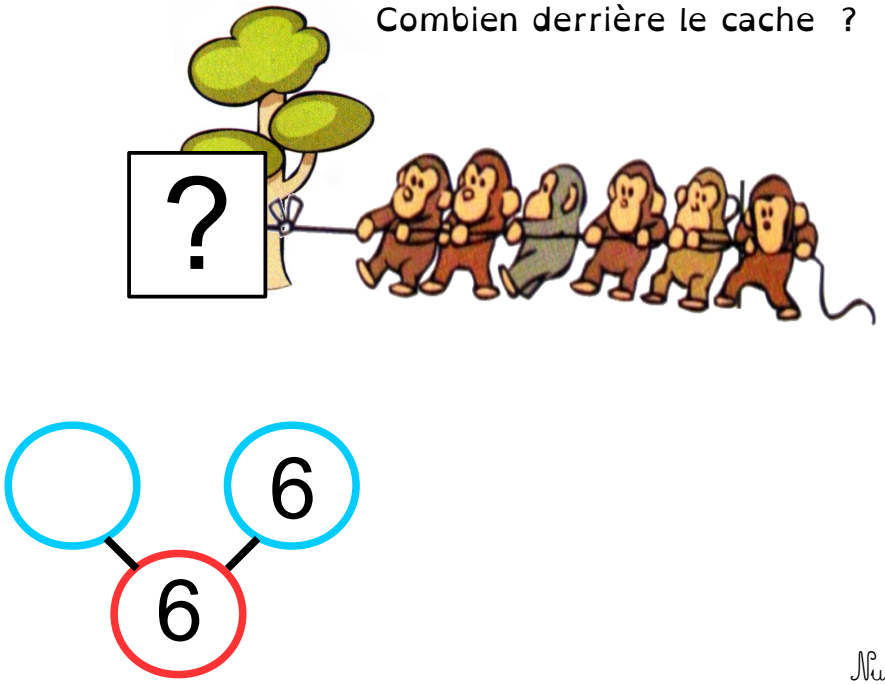

Combien derrière le cache ?

**

Nurvero

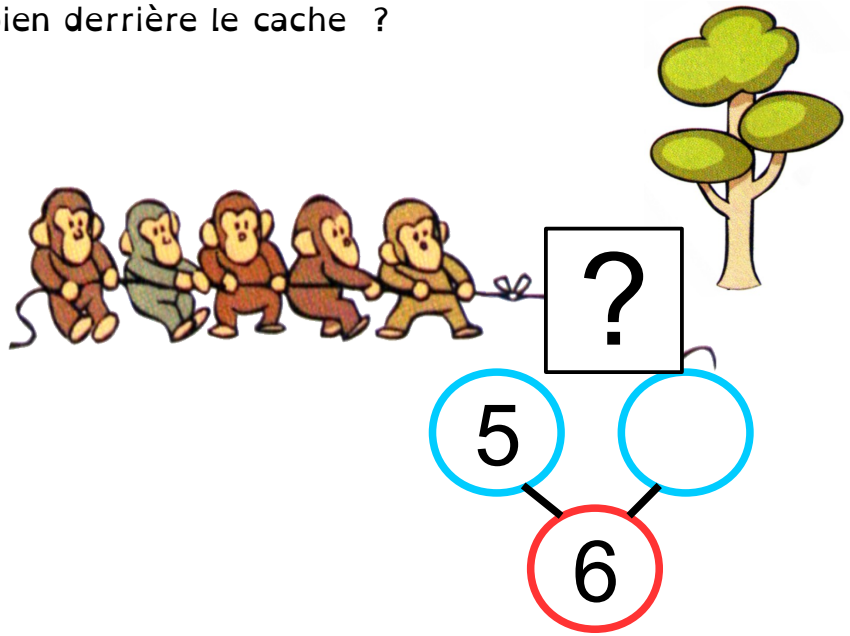

Combien derrière le cache ?

Nurvero

**

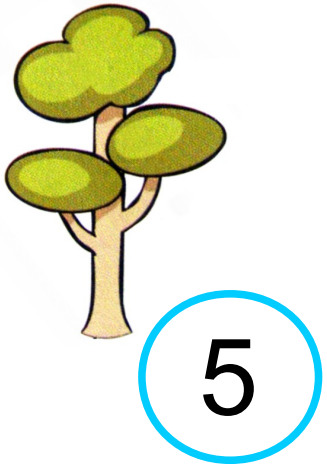

Derrière le cache, il y a

singes.

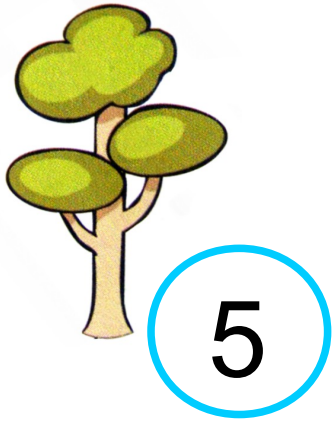

Derrière le cache, il y a

singes.

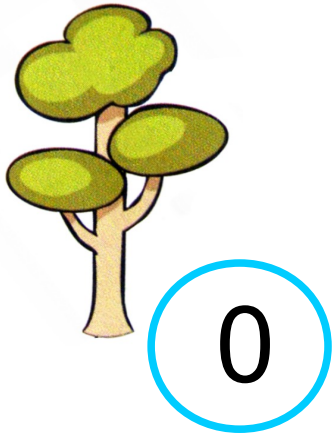

Derrière le cache, il y a

singe.

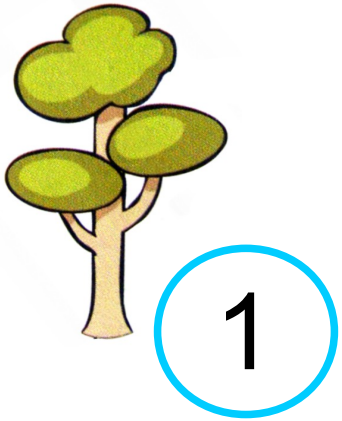

Derrière le cache, il y a

singe.

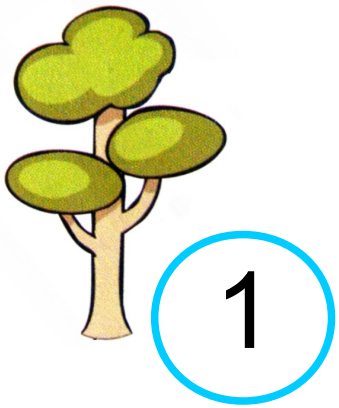

Derrière le cache, il y a

singe.

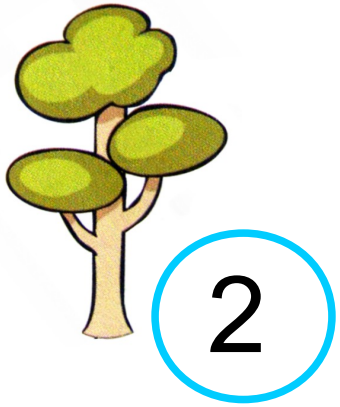

Derrière le cache, il y a

singe.

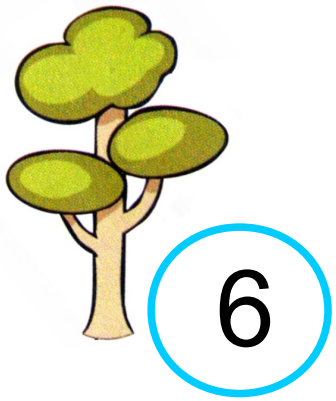

Derrière le cache, il y a

singes.

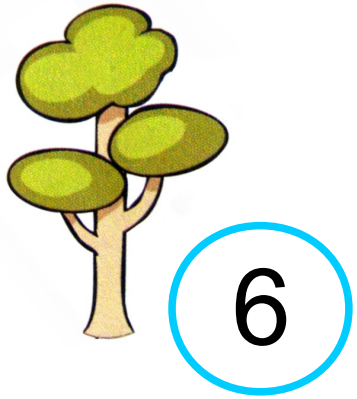

Derrière le cache, il y a

singes.

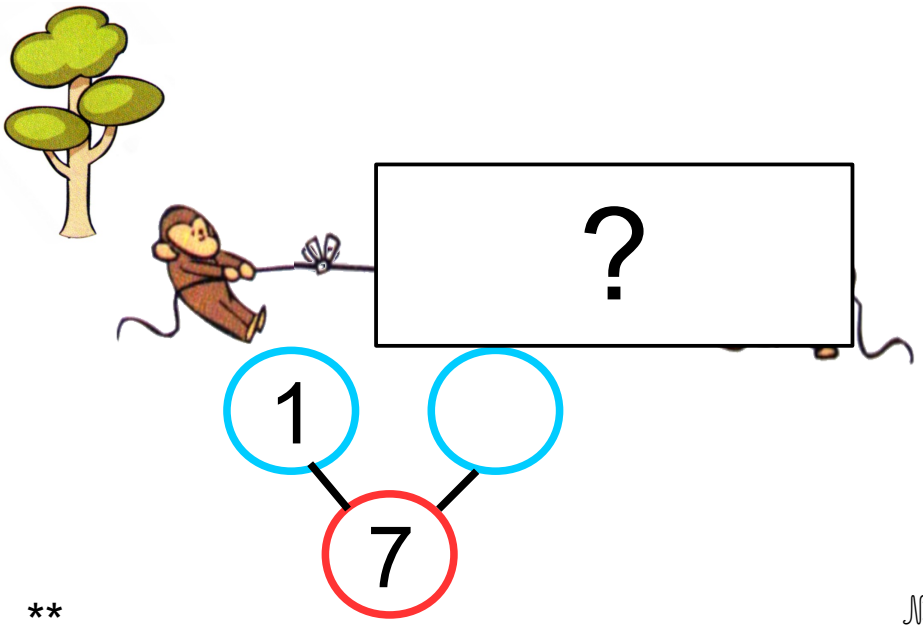

Combien derrière le cache ?

**

Nurvero

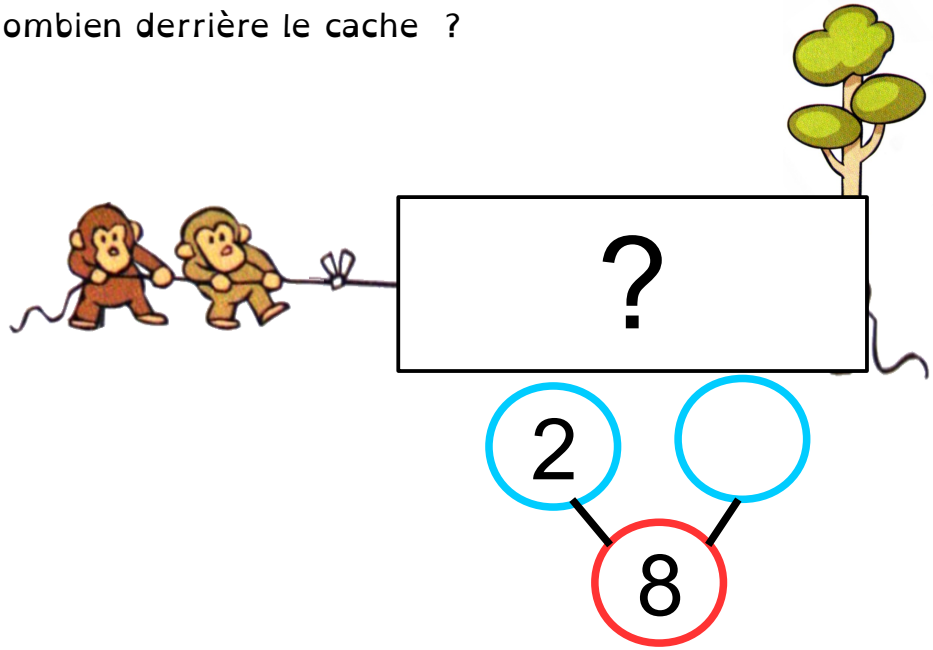

Combien derrière le cache ?

Nurvero

**

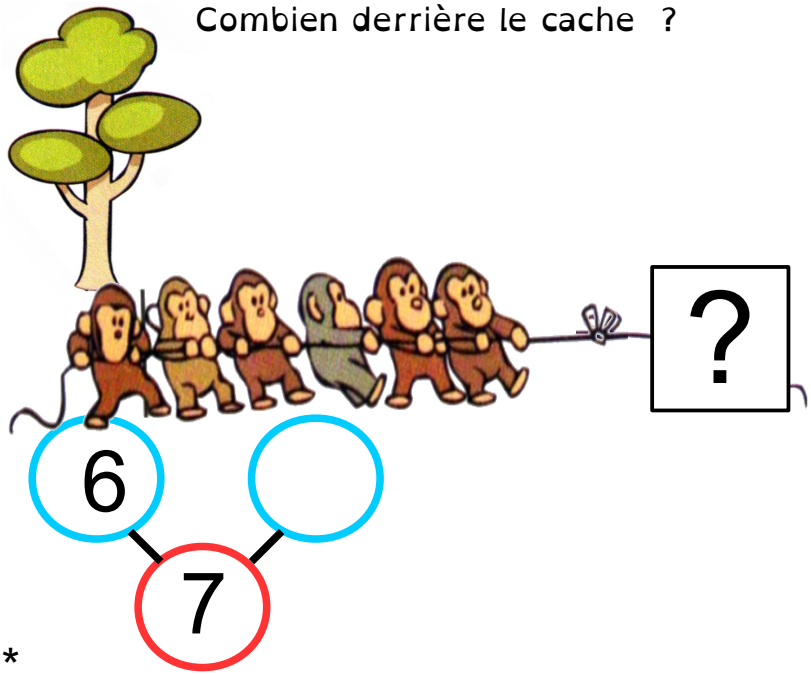

Combien derrière le cache ?

**

Nurvero

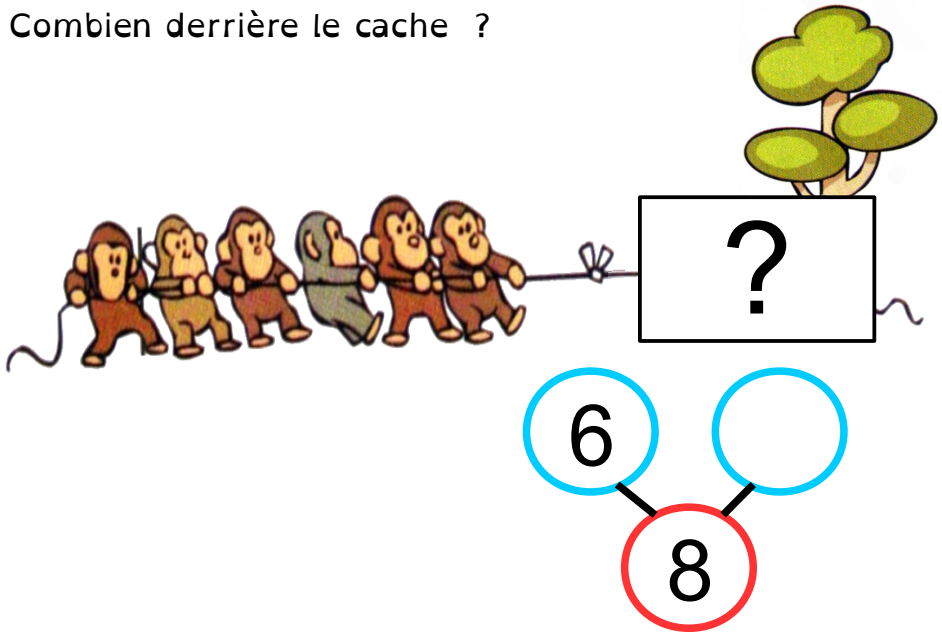

Combien derrière le cache ?

Nurvero

**

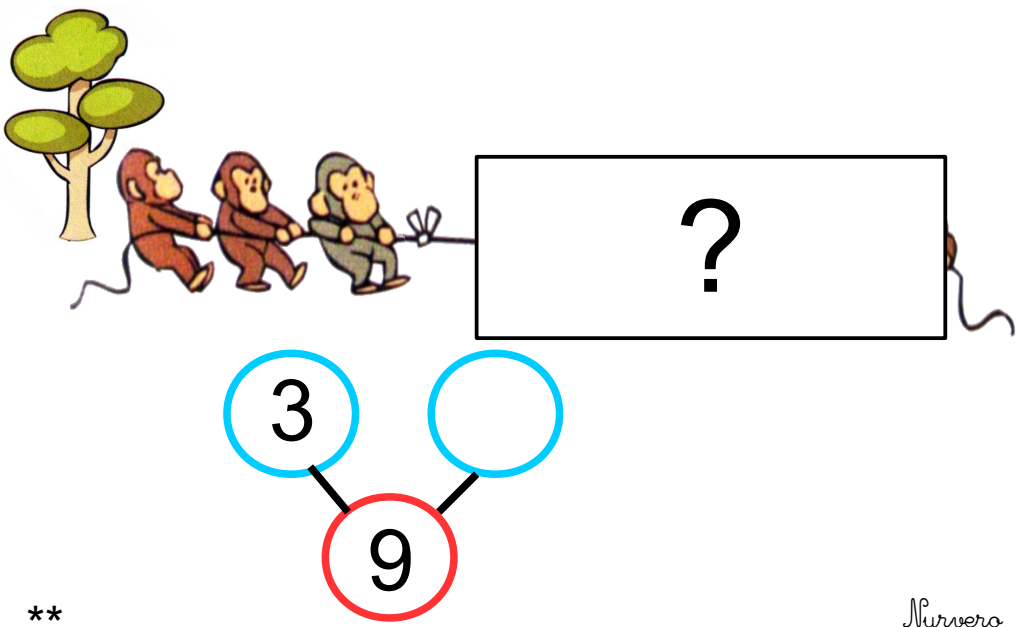

Combien derrière le cache ?

**

Nurvero

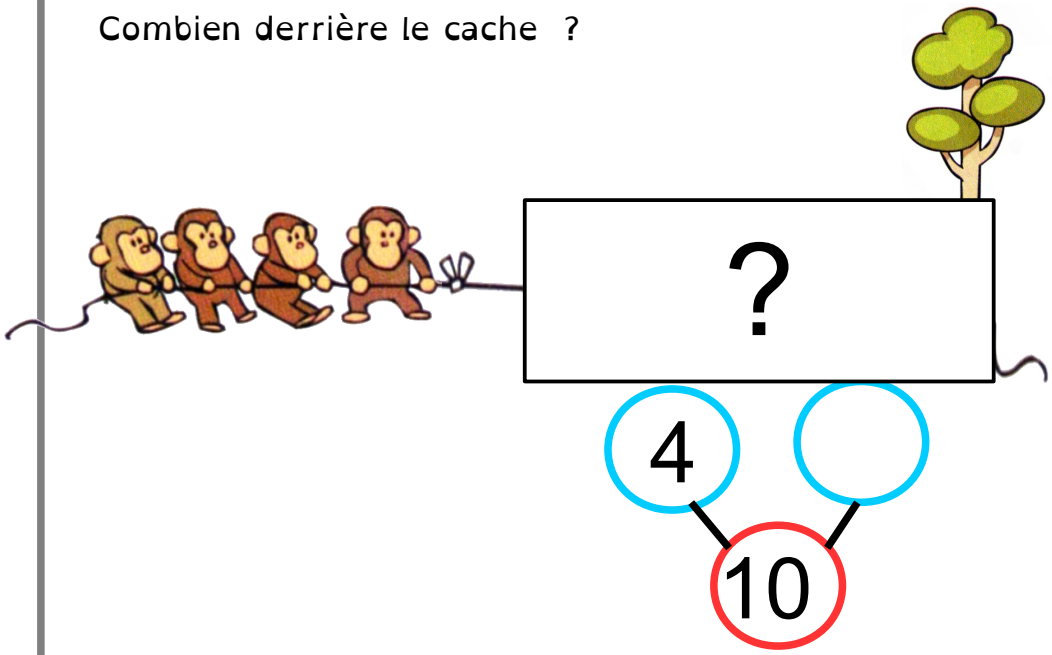

Combien derrière le cache ?

Nurvero

**

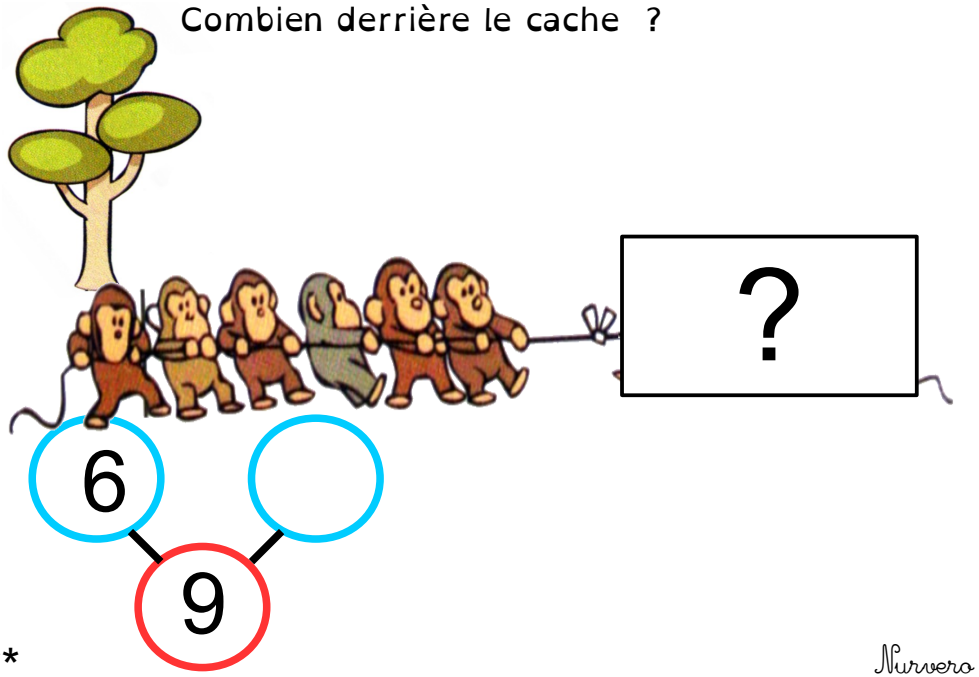

Combien derrière le cache ?

**

Nurvero

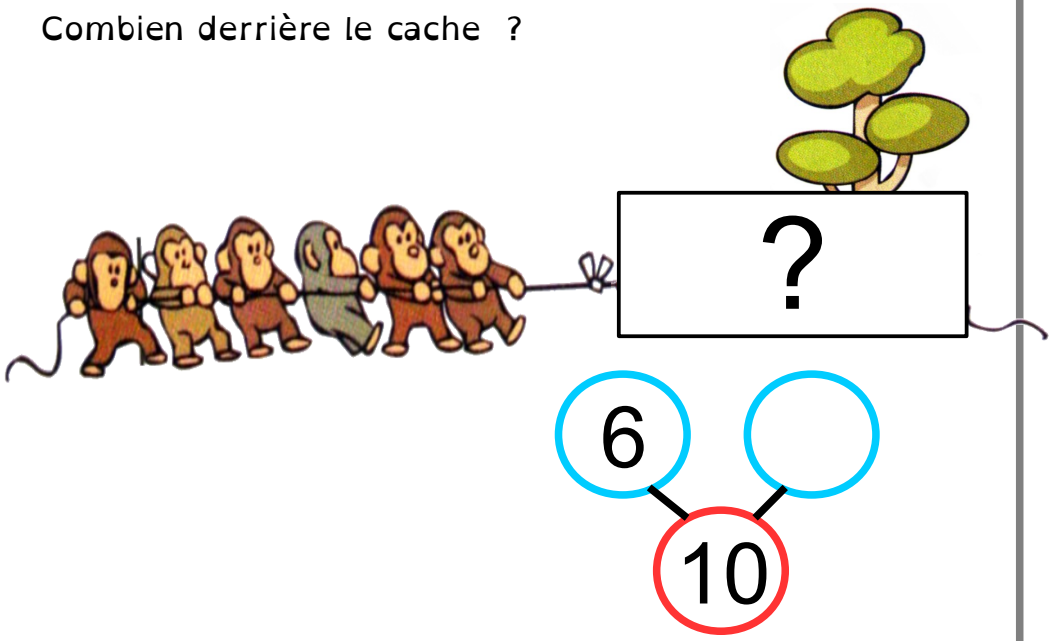

Combien derrière le cache ?

Nurvero

**

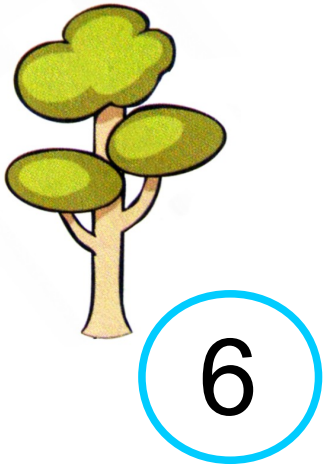

Derrière le cache, il y a

singes.

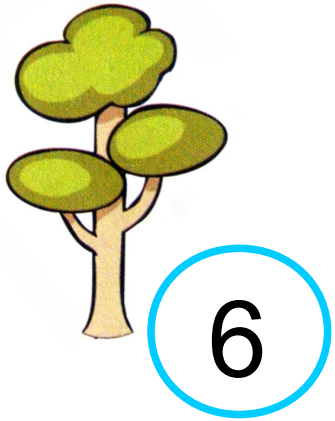

Derrière le cache, il y a

singes.

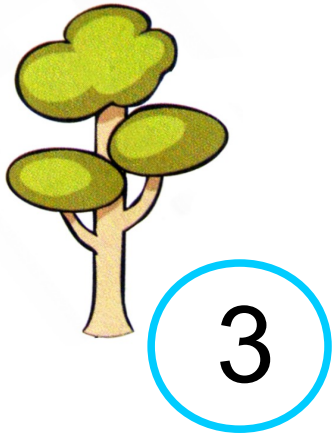

Derrière le cache, il y a

singes.

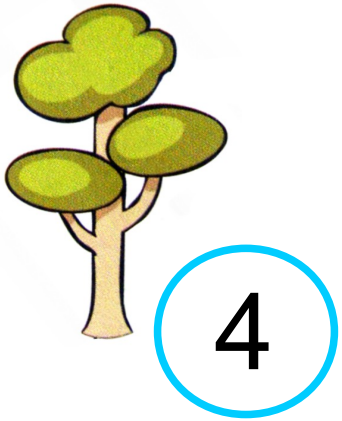

Derrière le cache, il y a

singes.

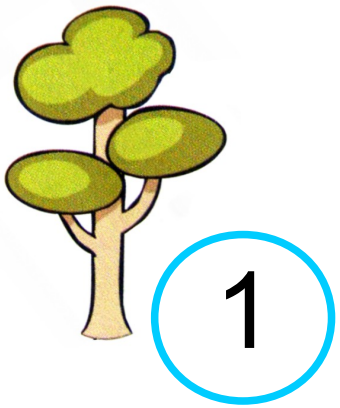

Derrière le cache, il y a

singe.

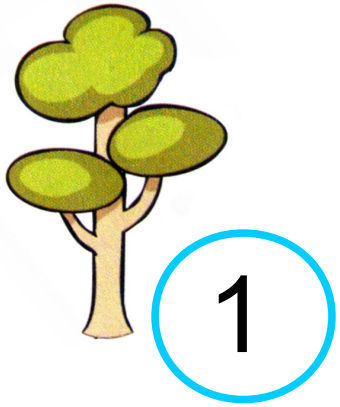

Derrière le cache, il y a

singe.

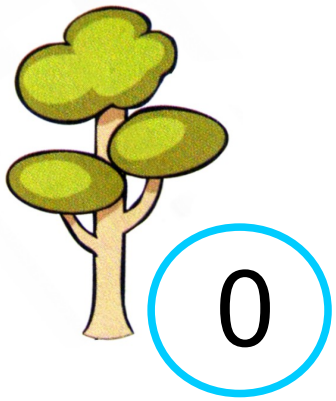

Derrière le cache, il y a

singe.

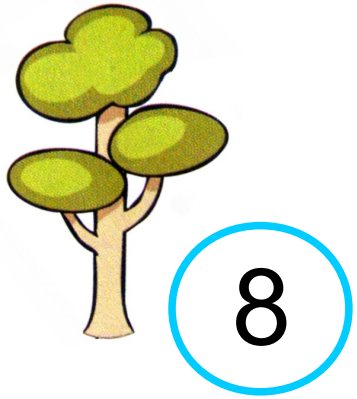

Derrière le cache, il y a

singes.

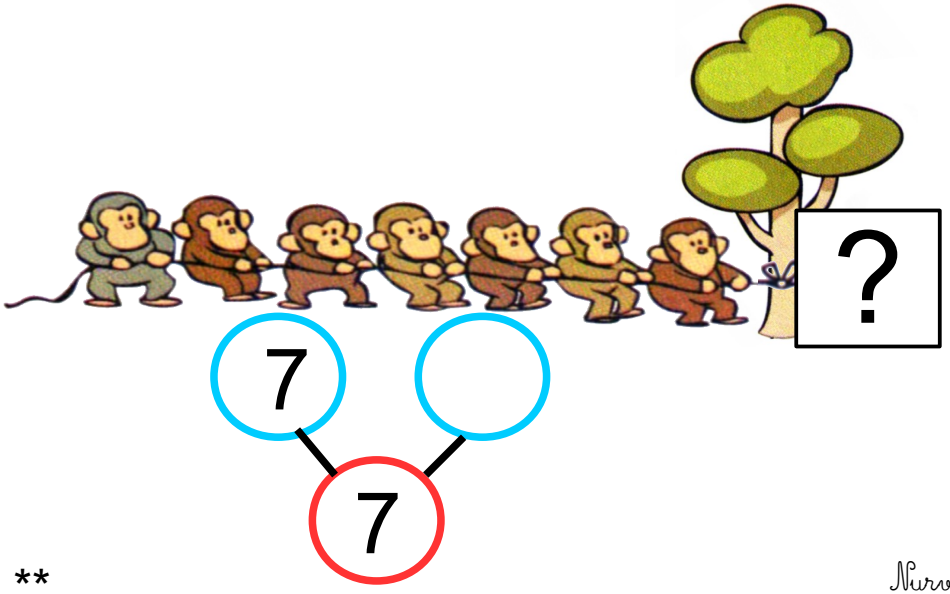

Combien derrière le cache ?

**

Nurvero

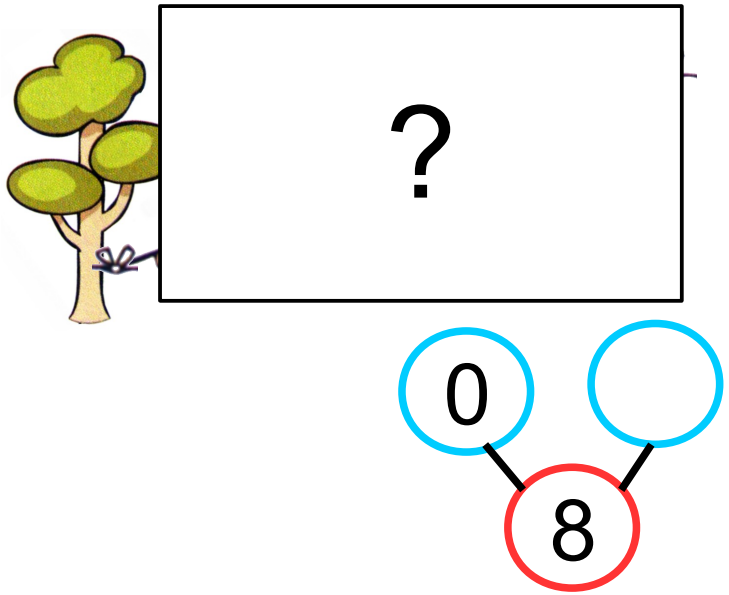

Combien derrière le cache ?

Nurvero

**

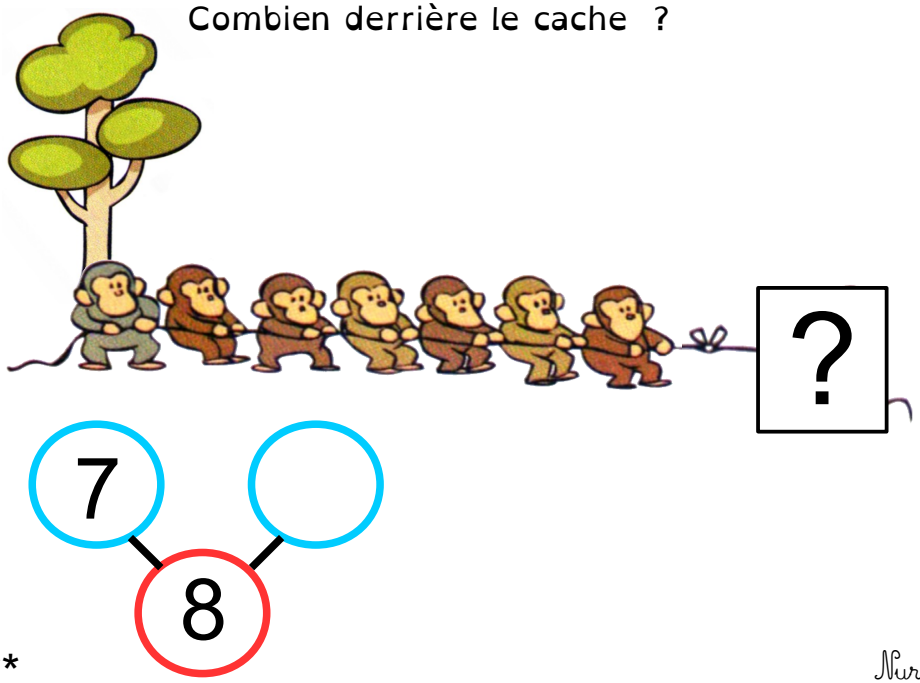

Combien derrière le cache ?

**

Nurvero

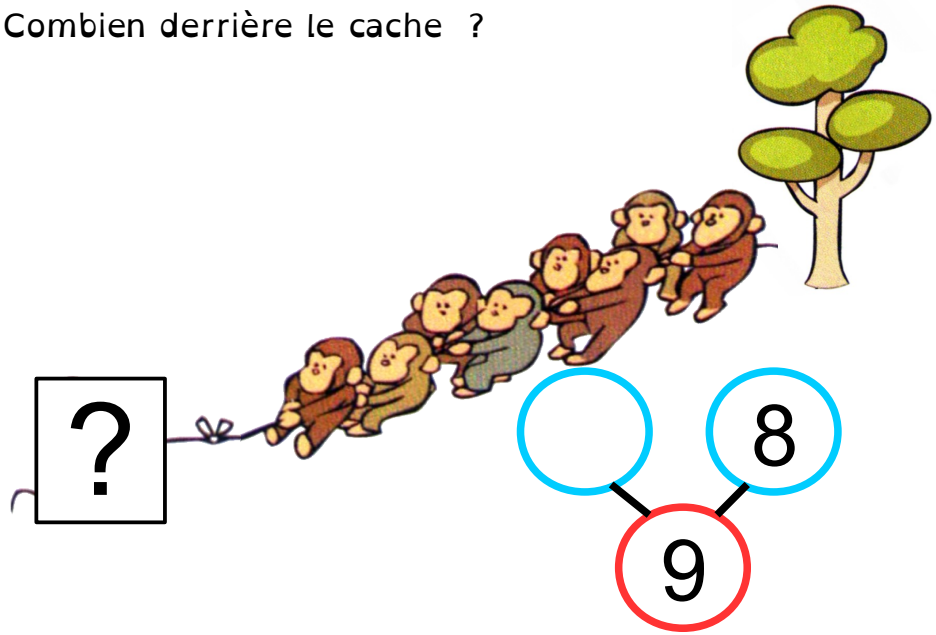

Combien derrière le cache ?

Nurvero

**

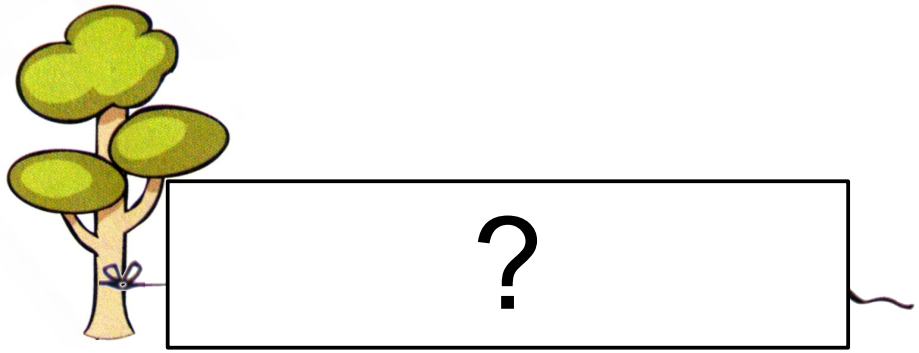

Combien derrière le cache ?

0 ◯

7

**

Nurvero

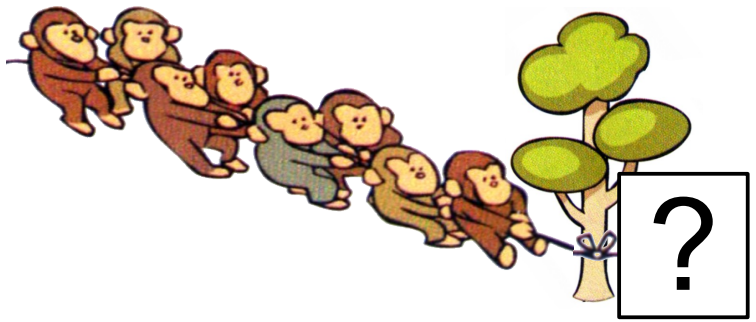

Combien derrière le cache ?

8 ◯

8

Nurvero

**

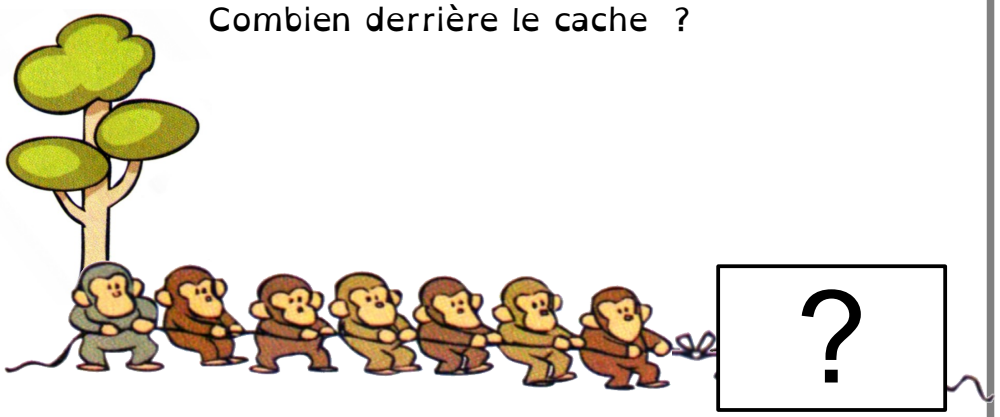

Combien derrière le cache ?

7 ◯

9

**

Nurvero

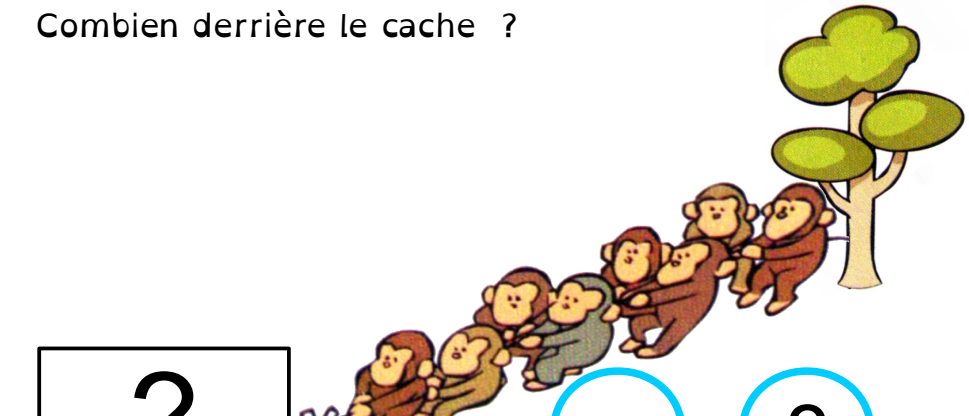

Combien derrière le cache ?

◯ 8

10

Nurvero

**

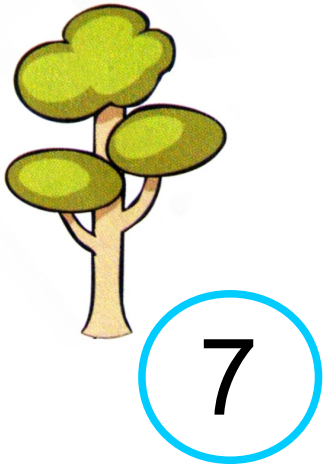

Derrière le cache, il y a

singes.

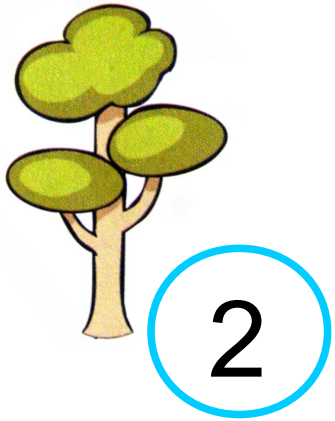

Derrière le cache, il y a

singes.

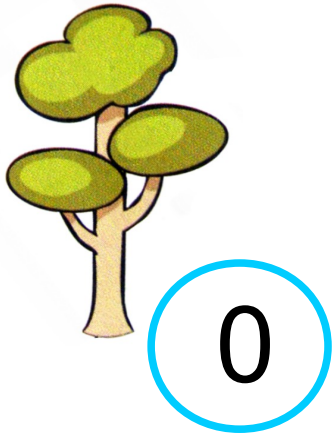

Derrière le cache, il y a

singe.

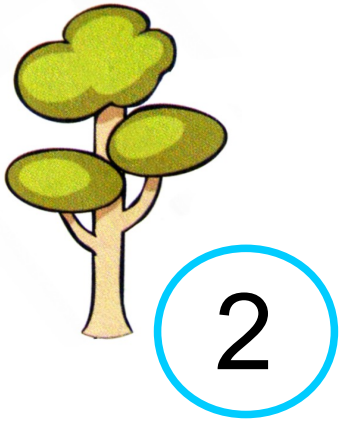

Derrière le cache, il y a

singes.

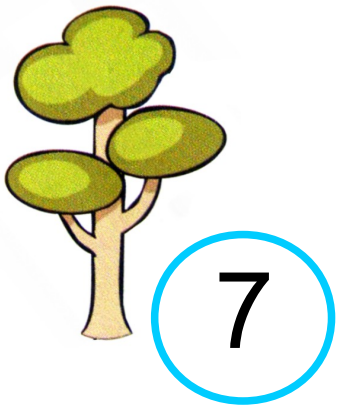

Derrière le cache, il y a

singes.

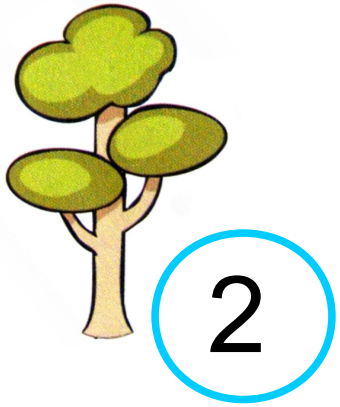

Derrière le cache, il y a

singes.

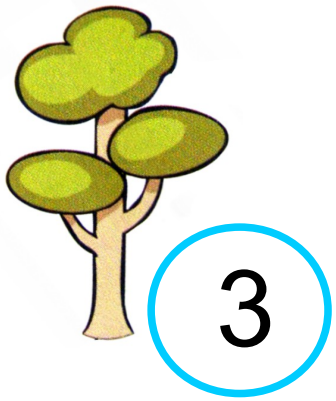

Derrière le cache, il y a

singes.

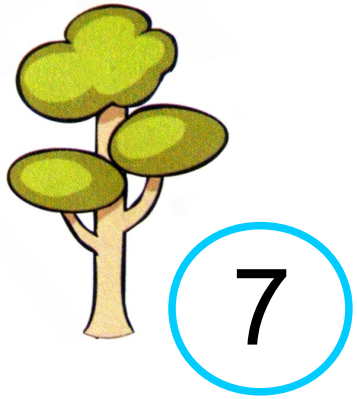

Derrière le cache, il y a

singes.

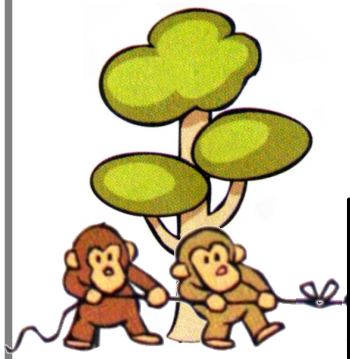

Combien derrière le cache ?

?

2 9

**

Nurvero

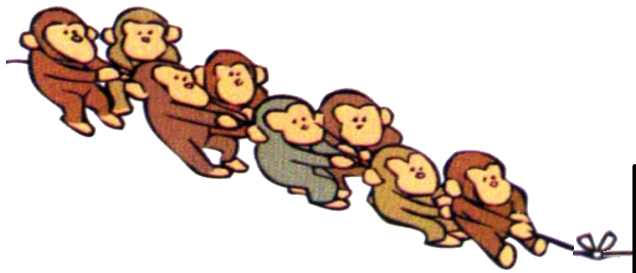

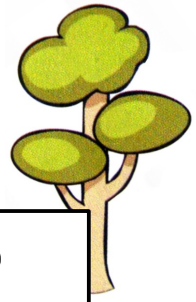

Combien derrière le cache ?

?

8 10

Nurvero

**

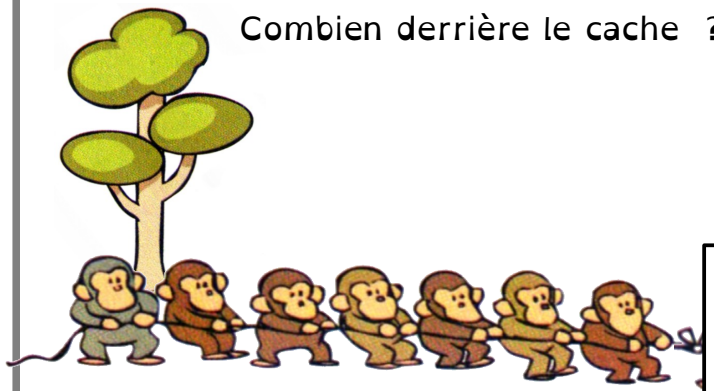

Combien derrière le cache ?

?

7 10

**

Nurvero

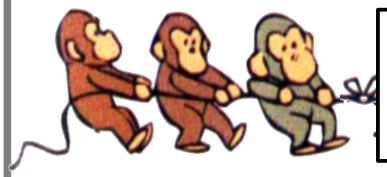

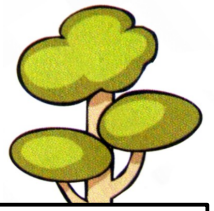

Combien derrière le cache ?

?

3 10

Nurvero

**

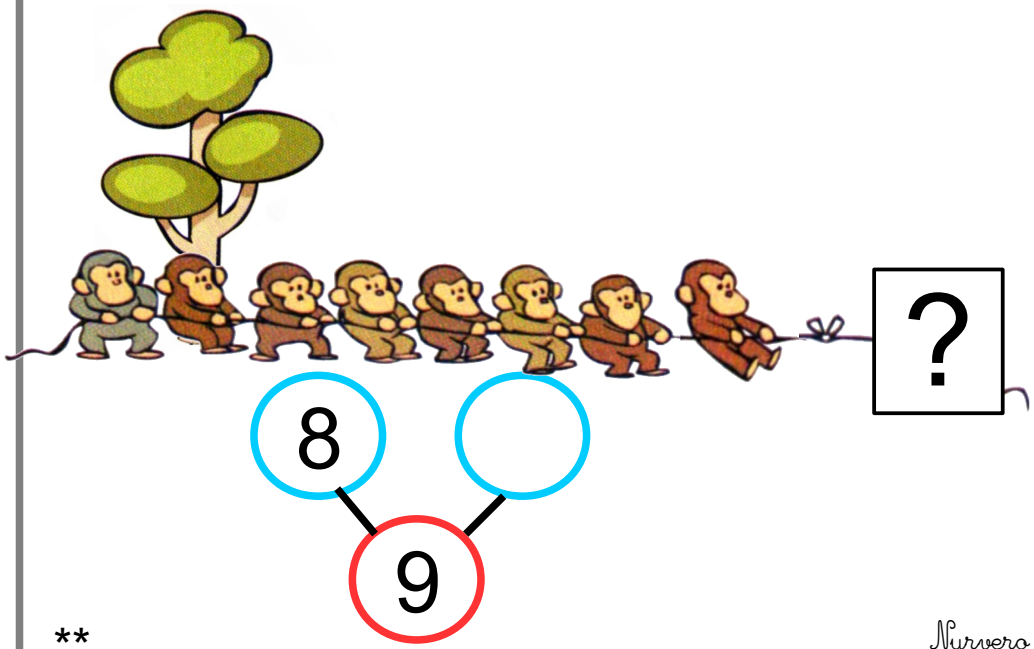

Combien derrière le cache ?

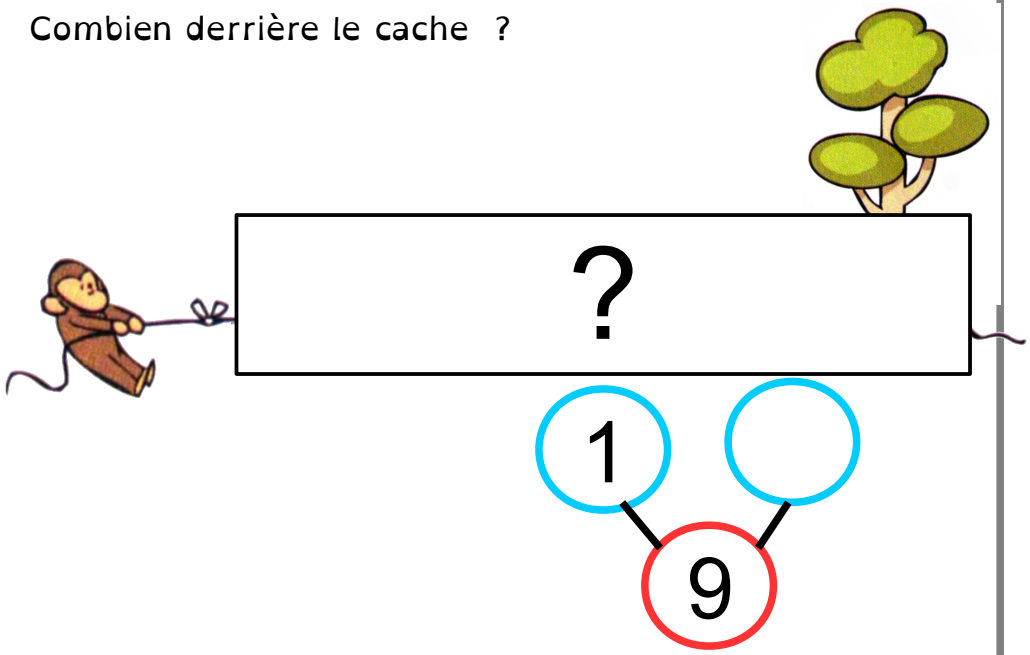

8 9

**

Nurvero

Combien derrière le cache ?

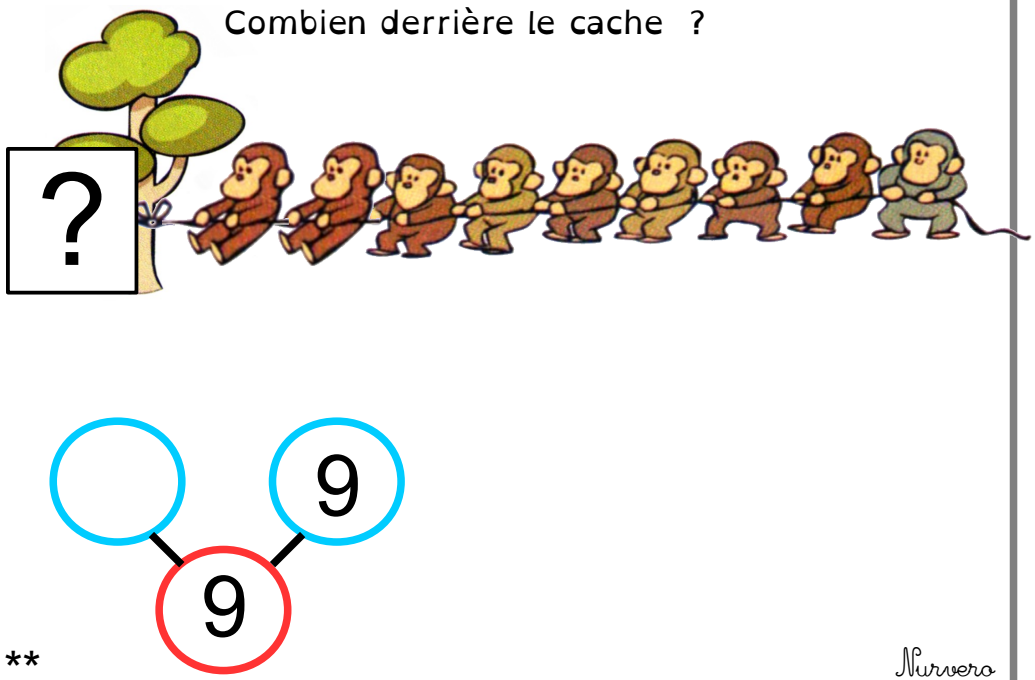

1 9

Nurvero

**

Combien derrière le cache ?

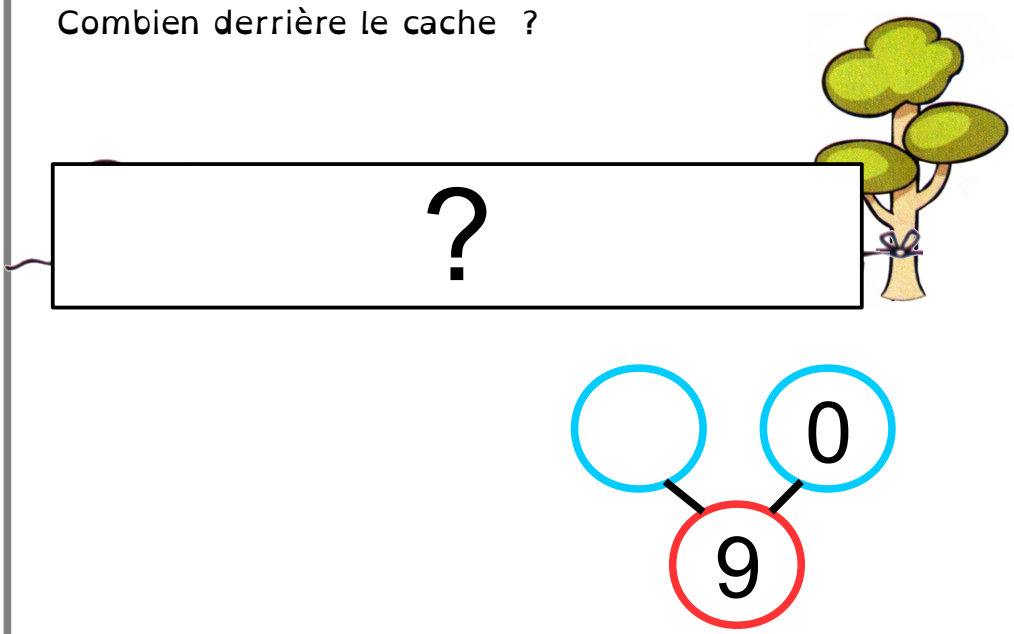

9 9

**

Nurvero

Combien derrière le cache ?

0 9

Nurvero

**

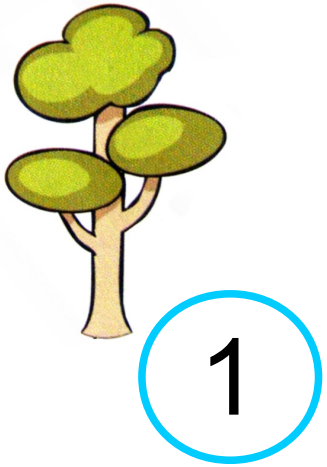

Derrière le cache, il y a

singe.

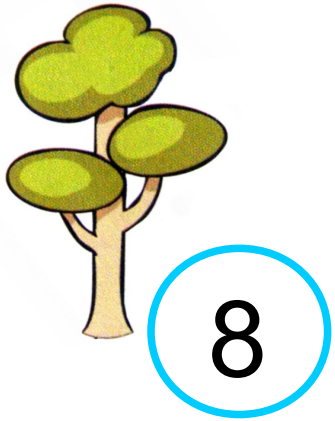

Derrière le cache, il y a

singes.

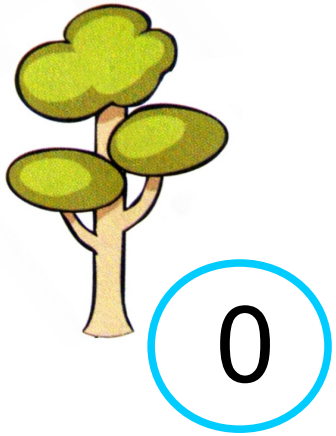

Derrière le cache, il y a

singe.

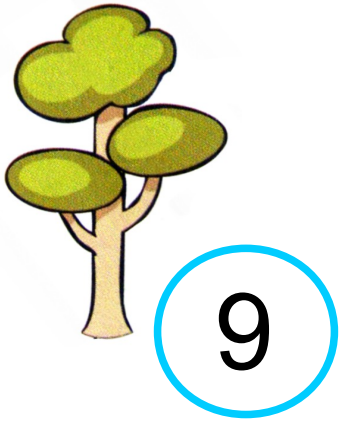

Derrière le cache, il y a

singes.