Compléments à 10

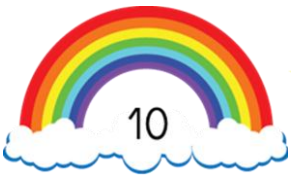

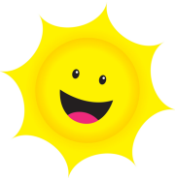

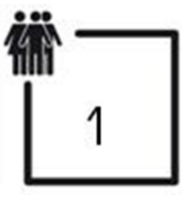

Règle : Trouve les arcs et les soleils qui vont ensemble.

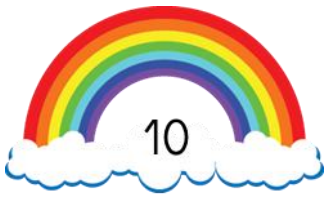 6 + __ = 10	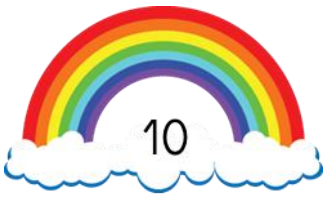 1 + __ = 10	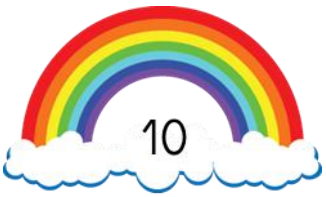 5 + __ = 10	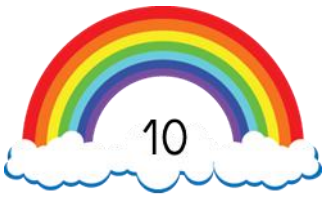 7 + __ = 10
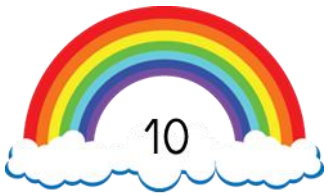 4 + __ = 10	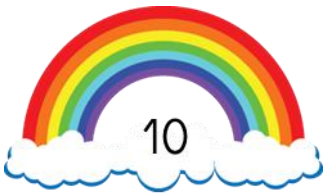 8 + __ = 10	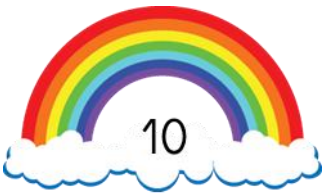 0 + __ = 10	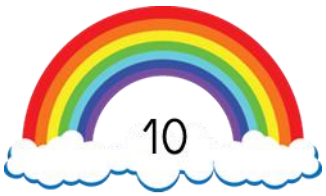 2 + __ = 10
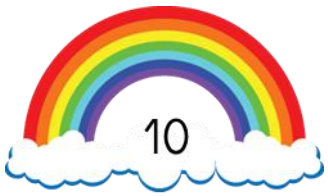 9 + __ = 10	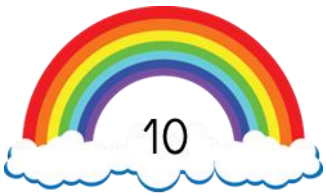 3 + __ = 10	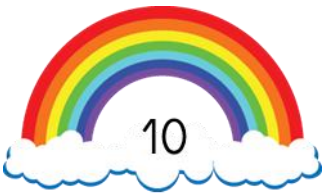 10 + __ = 10	*challenge* 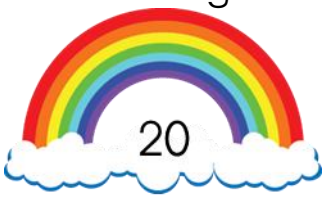 9 + __ = 20

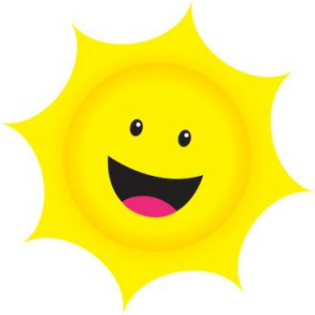 5	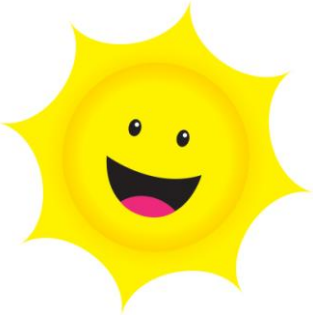 2	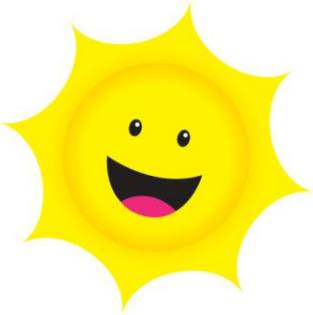 11	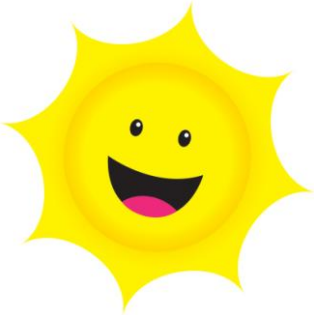 3
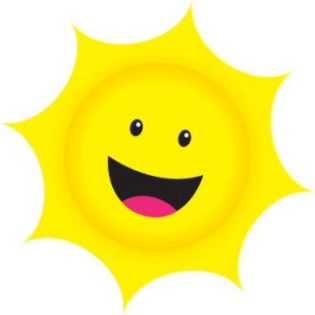 10	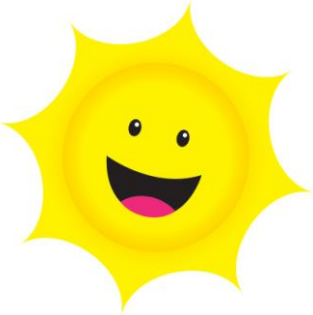 0	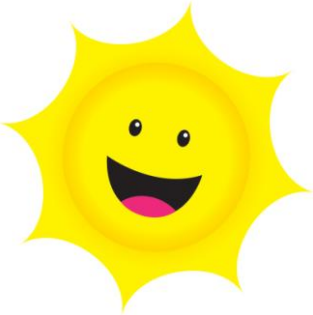 4	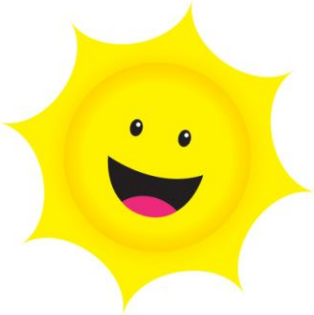 7
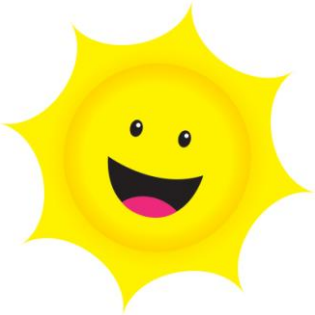 9	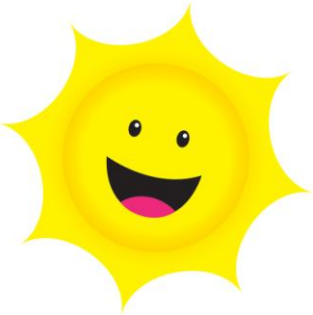 6	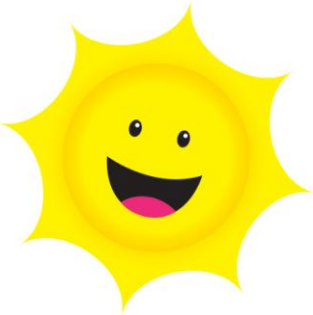 1	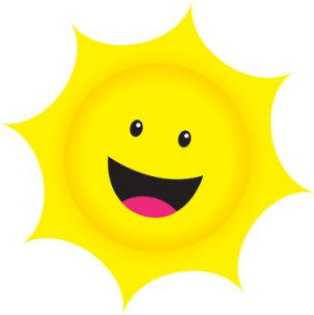 8