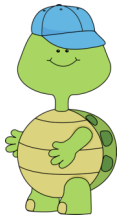

Mathématiques

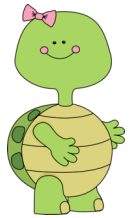

Ecrire des nombres sur une droite numérique

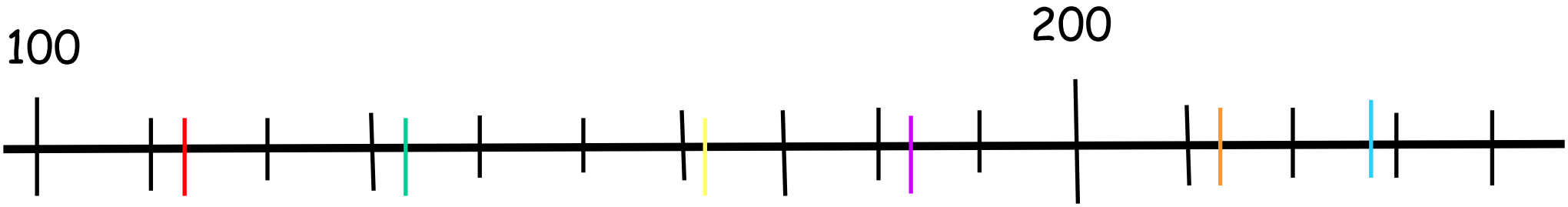

162	113	183	228	132	212

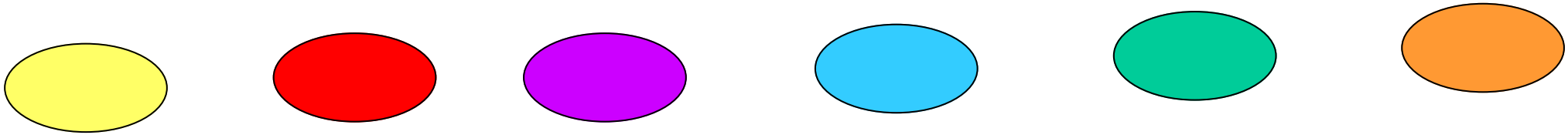

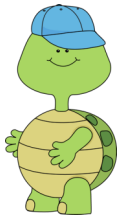

Mathématiques

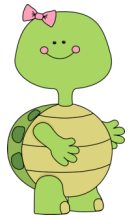

Ecrire des nombres sur une droite numérique

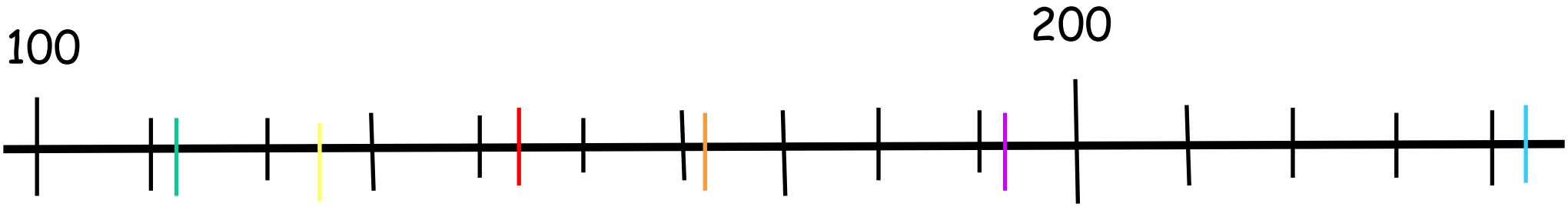

144	111	125	243	161	191

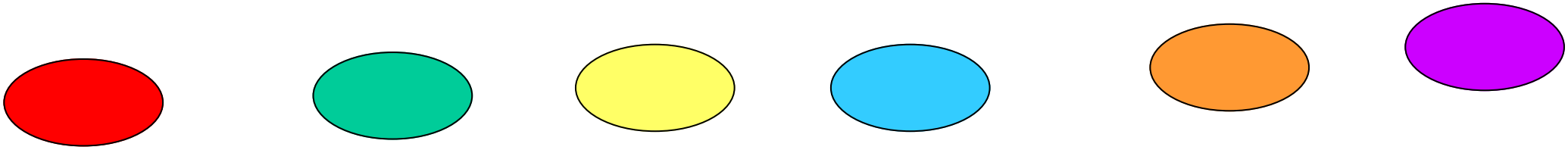

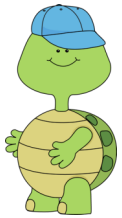

Mathématiques

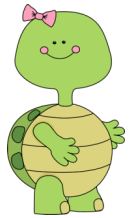

Ecrire des nombres sur une droite numérique

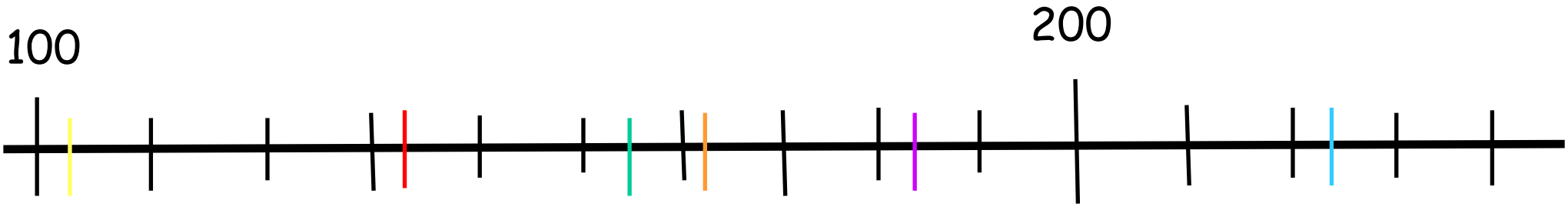

155	103	132	181	162	224

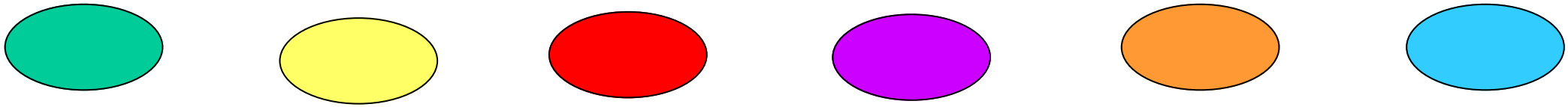

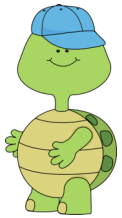

Mathématiques

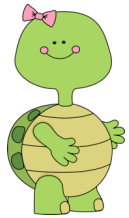

Ecrire des nombres sur une droite numérique

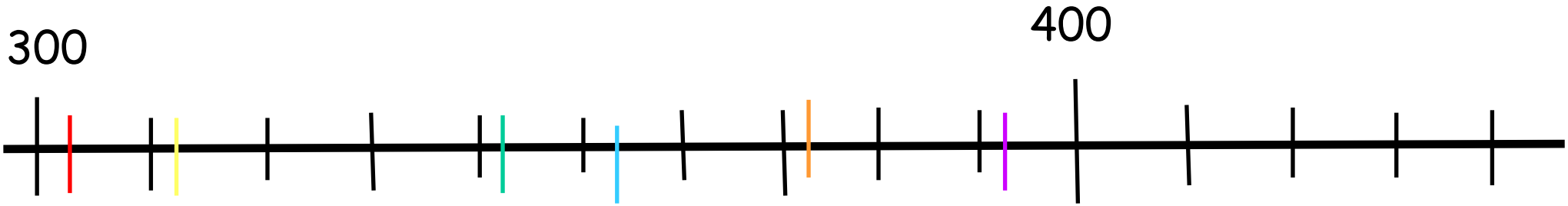

353	304	372	313	342	392

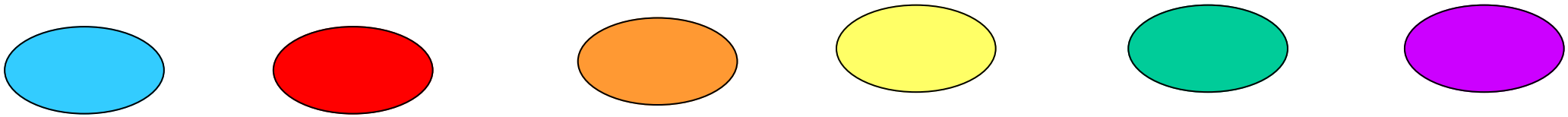

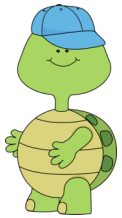

Mathématiques

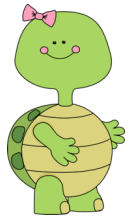

Ecrire des nombres sur une droite numérique

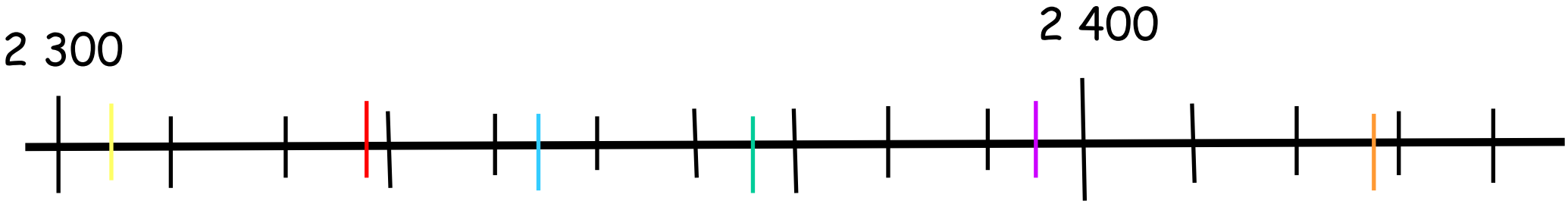

2 428	2 395	2 343	2 305	2 329	2 366

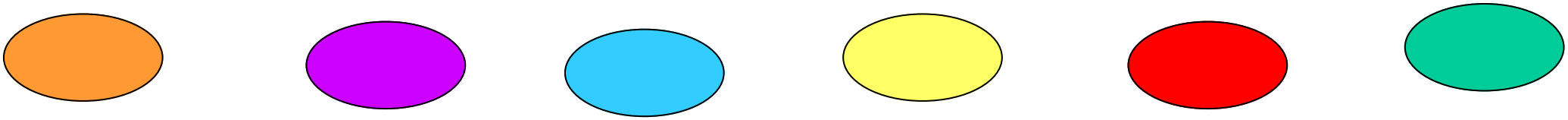

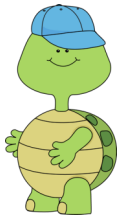

Mathématiques

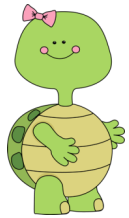

Ecrire des nombres sur une droite numérique

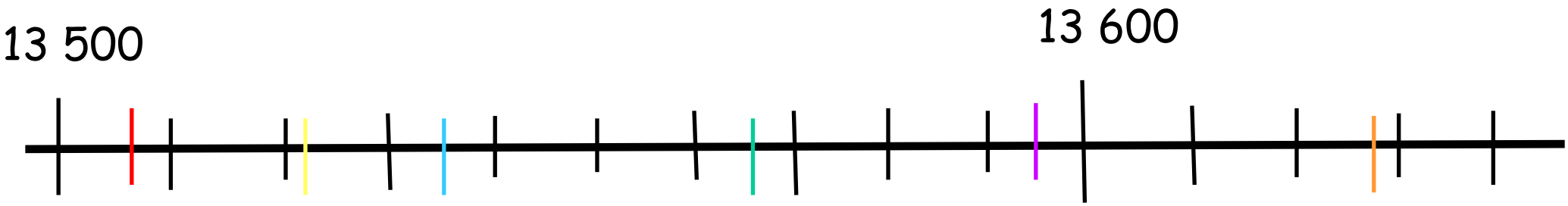

13 595	13 535	13 628	13 507	13 565	13 621

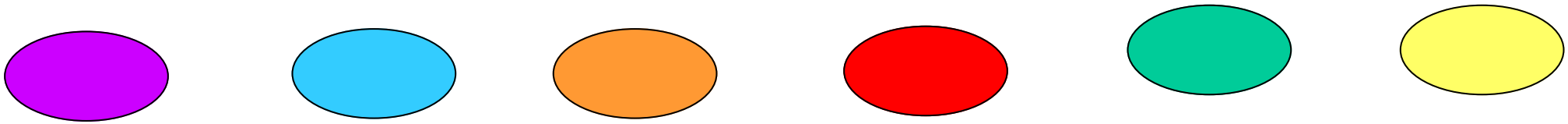