Calcule les aires de ces polygones et range-les de la plus petite à la plus grande :

A

B

C

D

E

F

G

... < ... < ... < ... = ... < ... < ...