DÉNOMBREMENT : FAIRE DES PAQUETS DE 10

Combien y a-t-il de formes ?

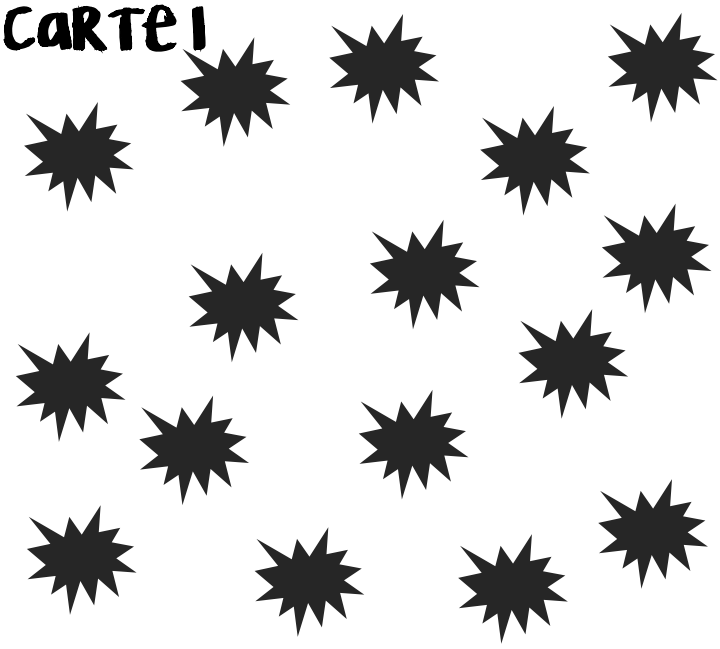

CARTE 1

TOTAL → _____

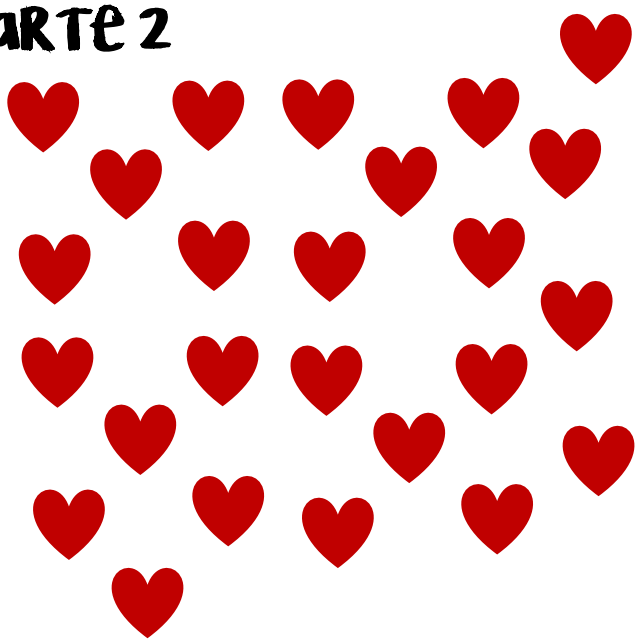

CARTE 2

TOTAL → _____

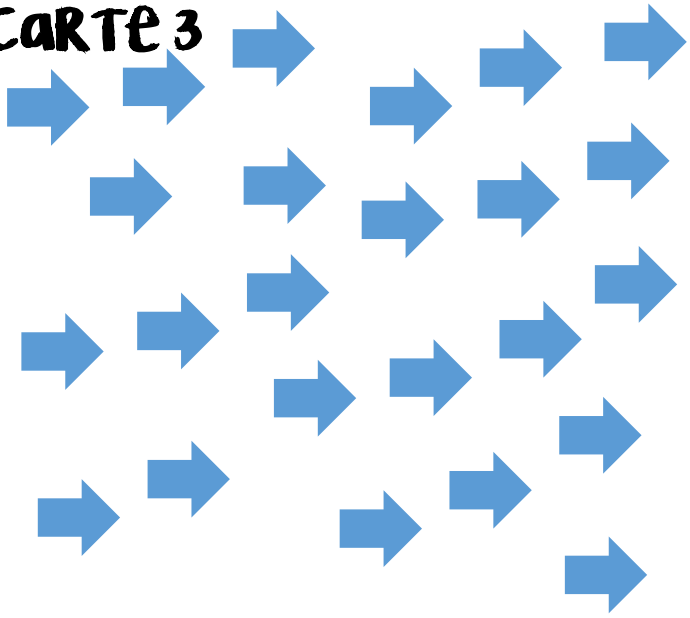

CARTE 3

TOTAL → _____

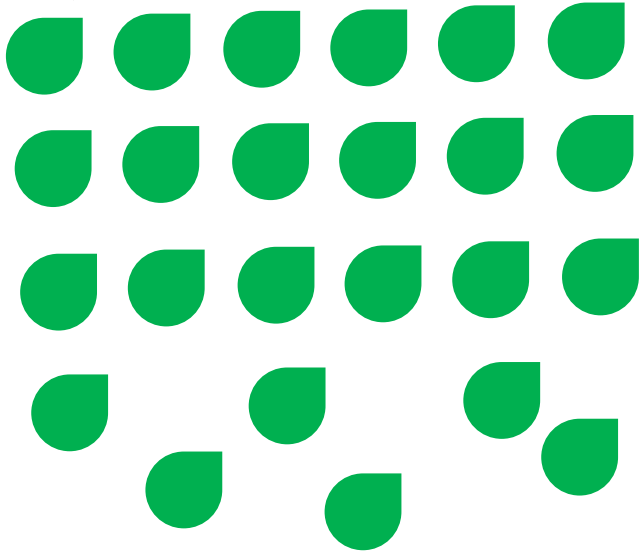

CARTE 4

TOTAL → _____

DÉNOMBREMENT : FAIRE DES PAQUETS DE 10

Combien y a-t-il de formes ?

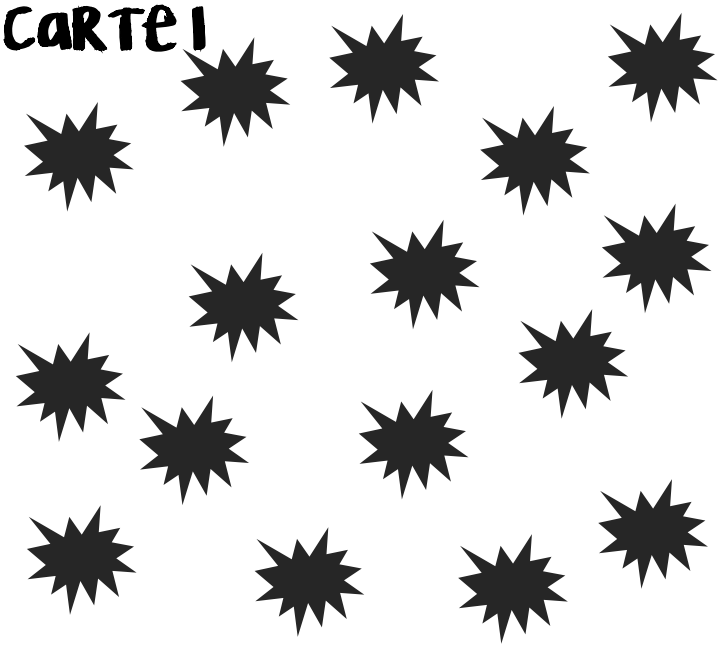

CARTE 1

TOTAL → _____

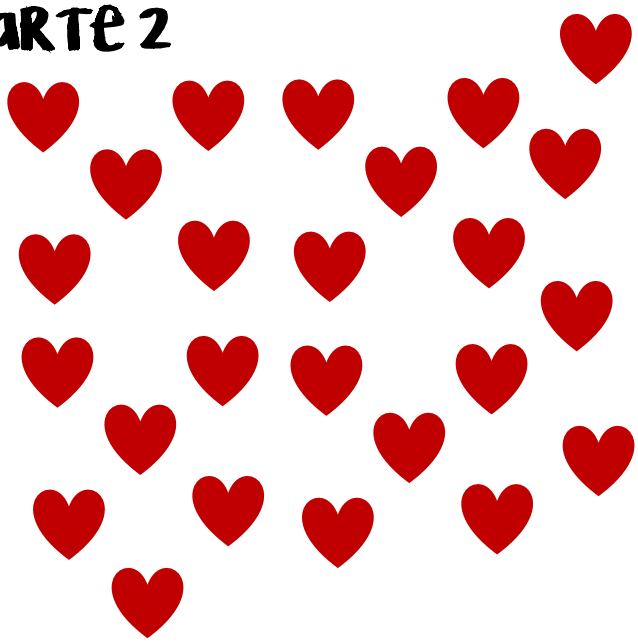

CARTE 2

TOTAL → _____

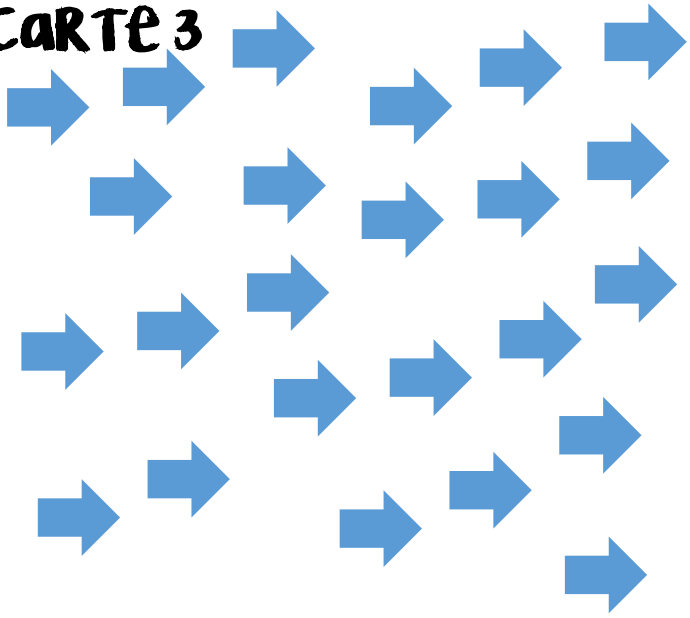

CARTE 3

TOTAL → _____

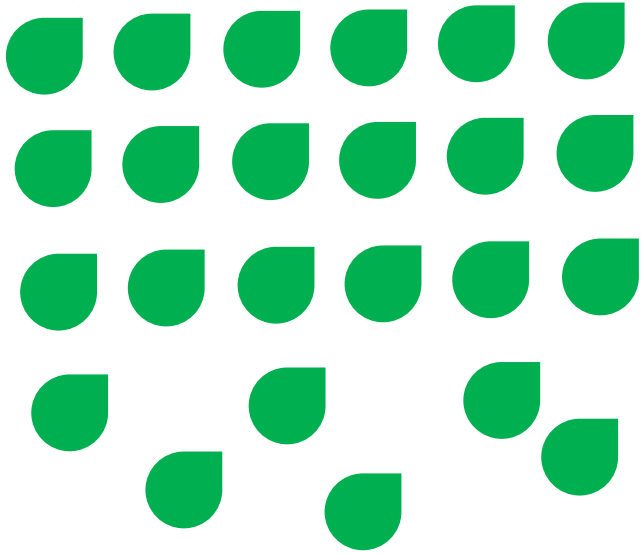

CARTE 4

TOTAL → _____