L'addition / Soustraction
Sous l'angle
Tout et Parties

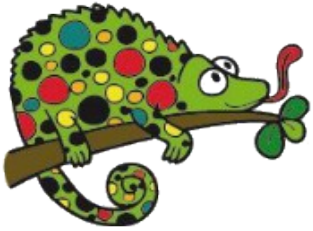

Compléter des boîtes de Singapour

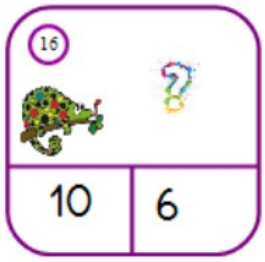

En haut, le tout. En bas : les parties

10 + 6 = ?

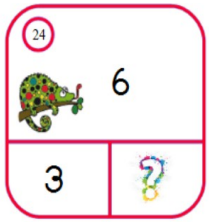

3 + ? =6

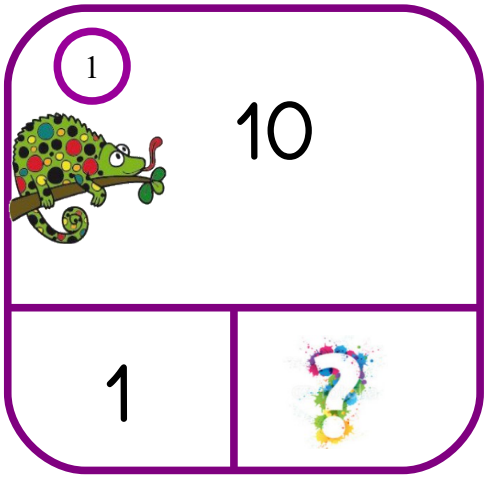

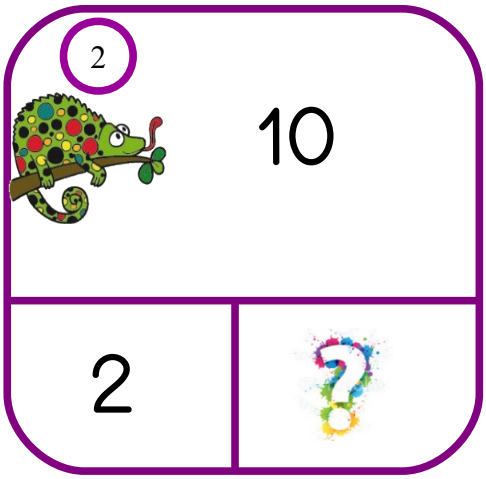

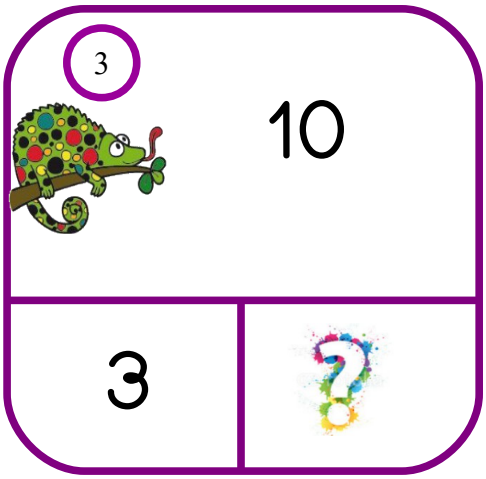

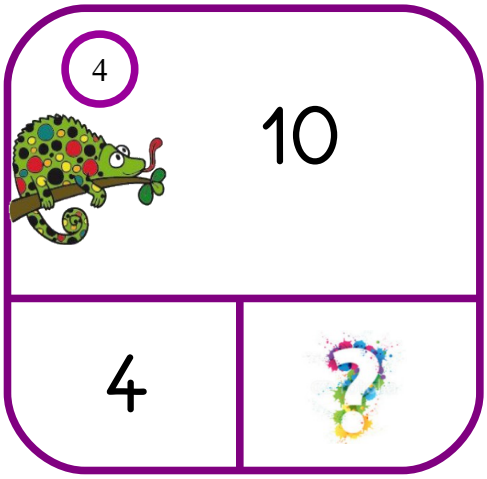

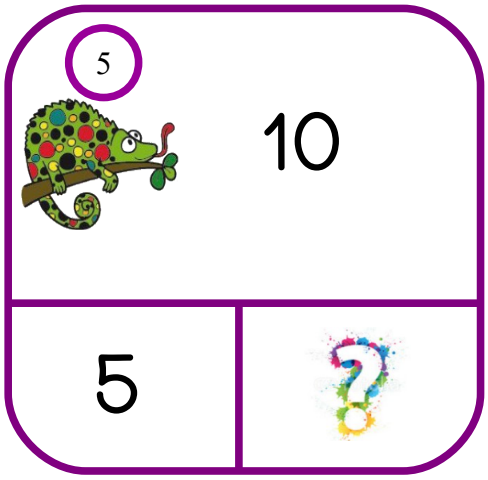

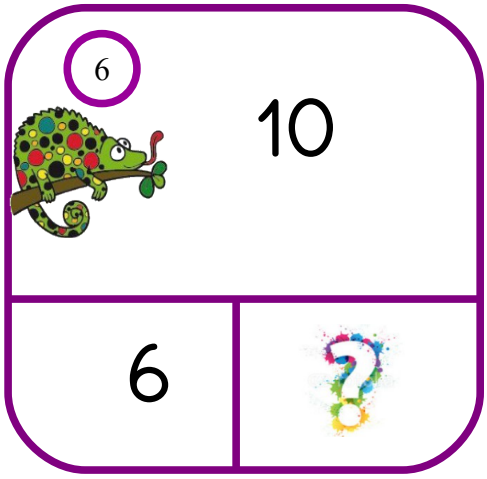

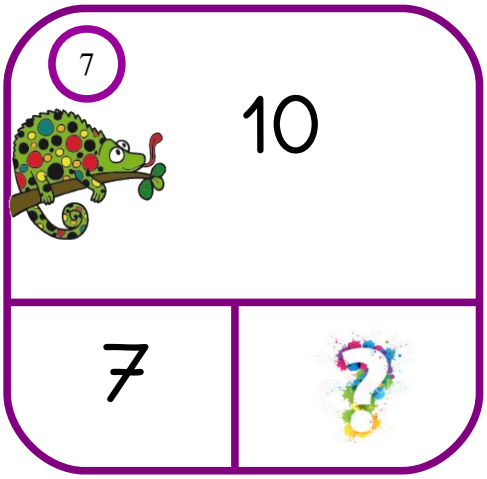

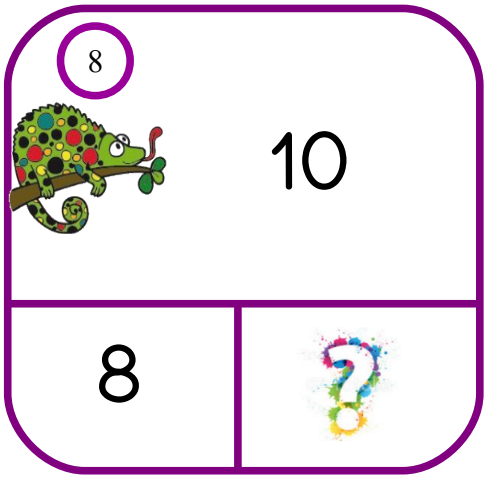

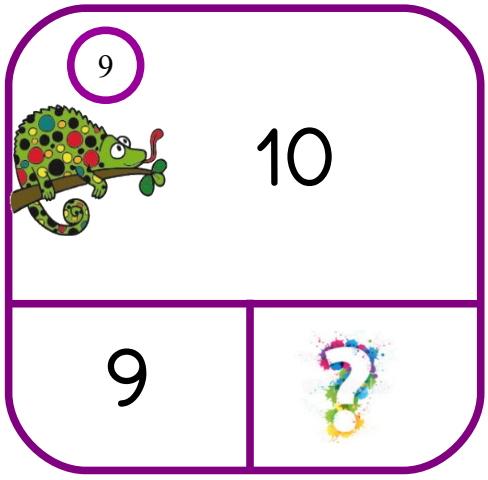

10

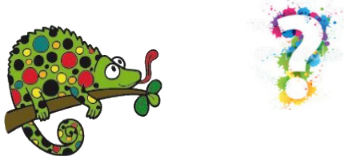

10	8

11

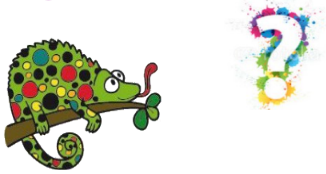

10	11

12

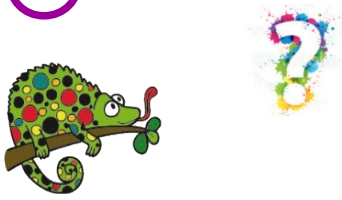

10	3

13

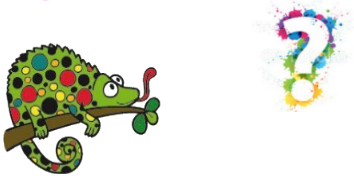

10	12

14

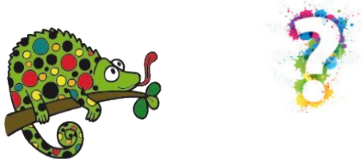

10	4

15

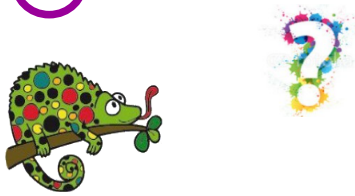

10	5

16

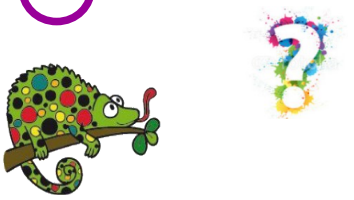

10	6

17

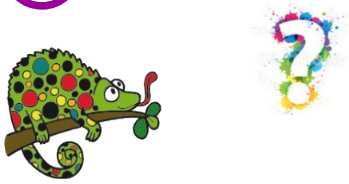

10	7

18

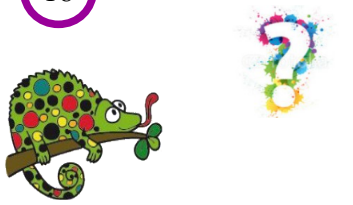

10	8

19

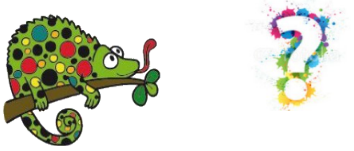

10	9

20

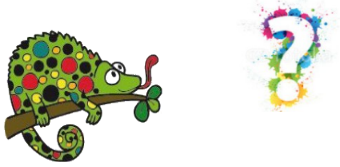

10	0

21

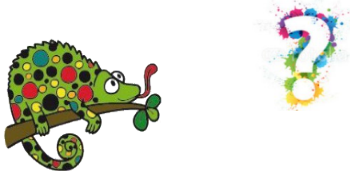

10	10

22	23	24
2	4	6
1	2	3
25	26	27
8	10	12
4	5	6
28	29	30
14	16	18
7	8	9
31	32	33
20	40	50
10	20	25

34

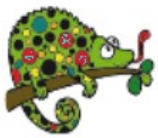

59

37 | ?

35

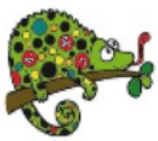

46

24 | ?

36

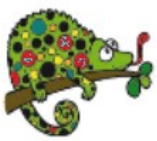

35

15 | ?

37

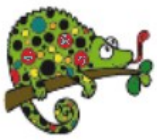

36

12 | ?

38

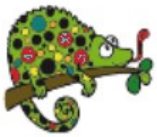

29

14 | ?

39

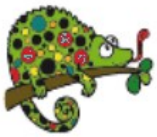

67

25 | ?

40

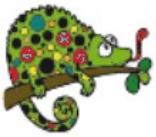

?

14 | 12

41

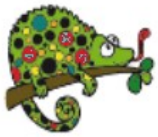

?

41 | 34

42

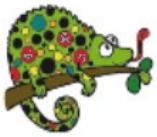

?

25 | 61

43

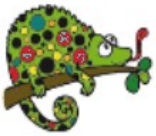

?

50 | 47

44

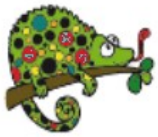

?

33 | 34

45

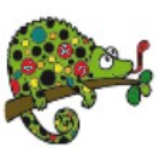

?

9 | 41