Les doubles

1.

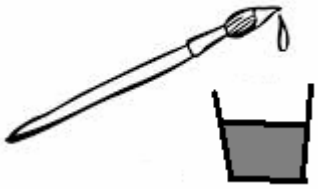

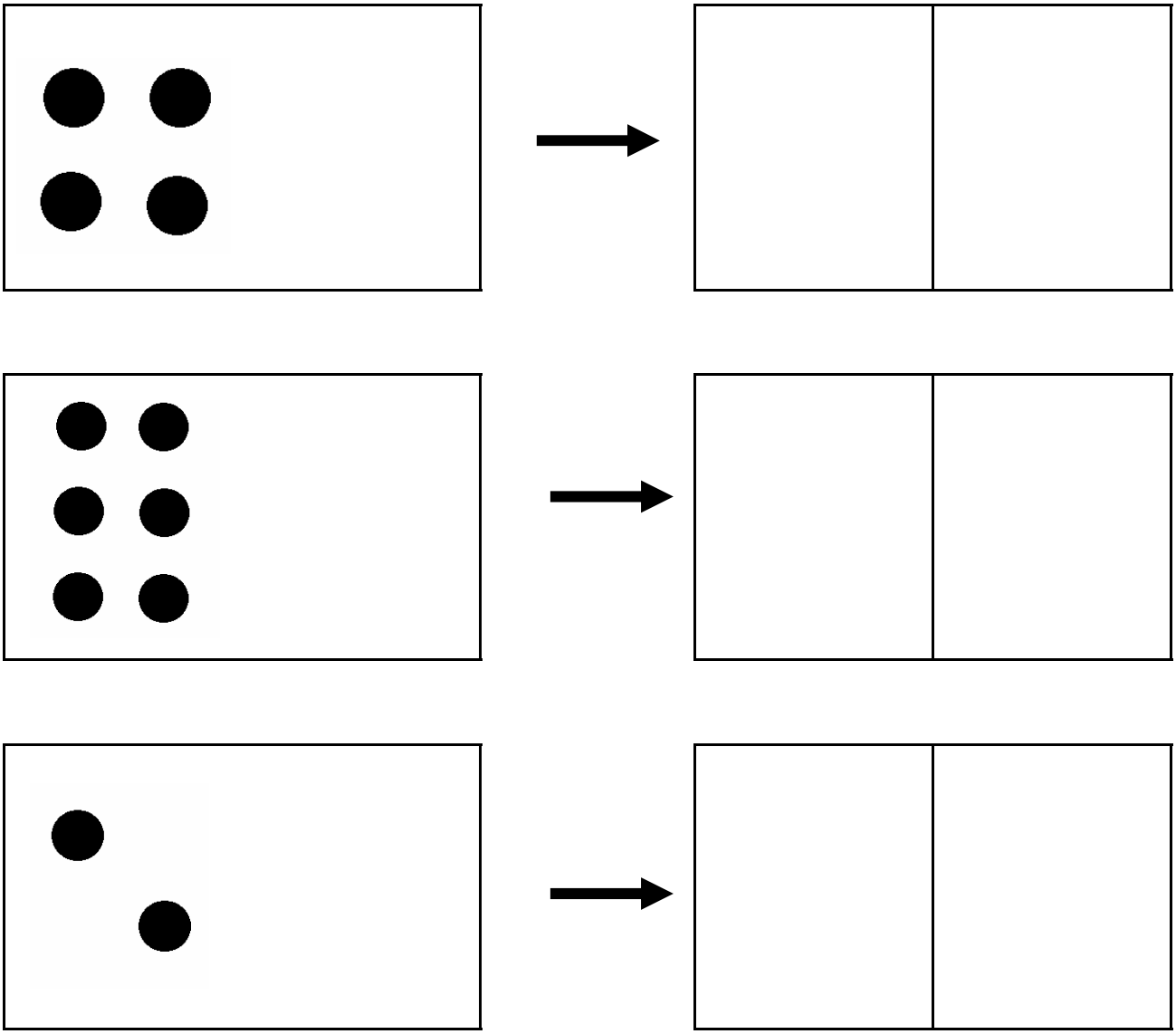

Les tâches de peinture: dessine les points après le pliage

2. écris le nombre de points après le pliage en faisant un calcul

5 → ☐

1 → ☐

10 → ☐

7 → ☐

3 → ☐

3.

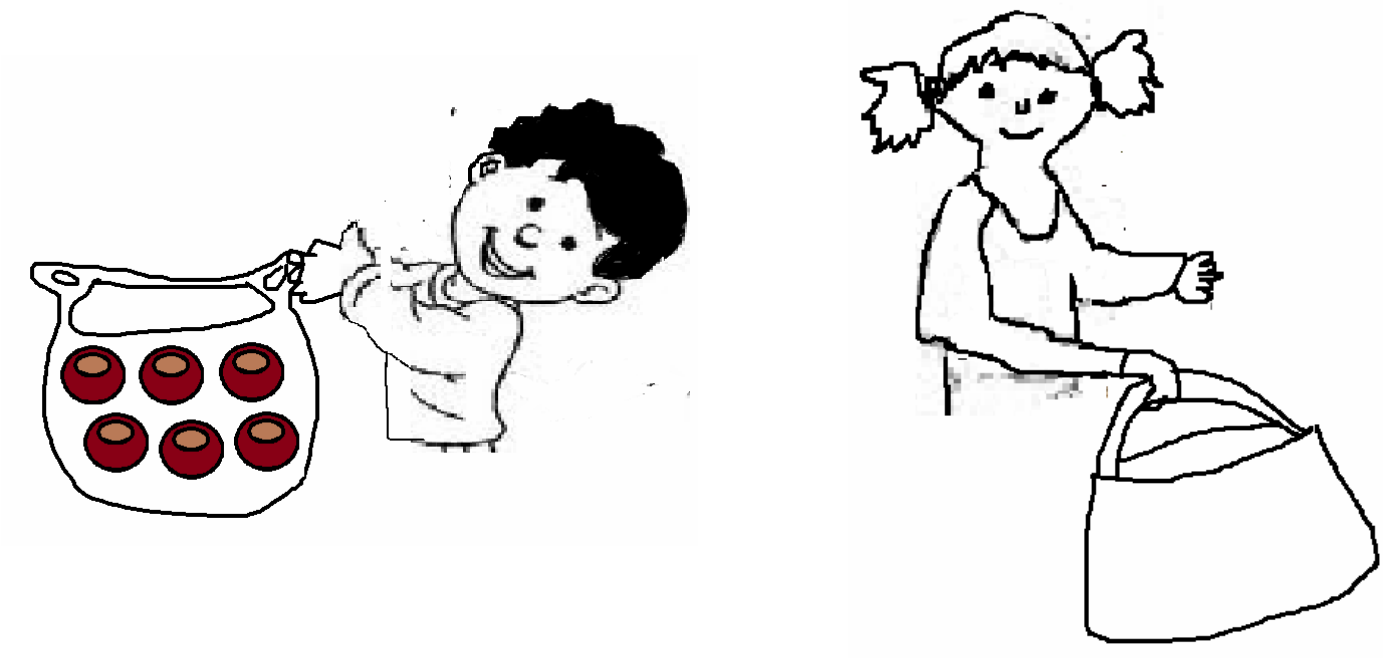

Problème

Dans la forêt, Ali ramasse 6 marrons. Il les met dans un sachet. Lola, elle, ramasse le double de marrons, elle les met dans un panier.

Dessine les marrons de Lola .

4. calcule et colorie les doubles

2+2=	5+8=	6+6=
8+8=	3+3=	9+7=
10+2=	10+10=	7+7=
9+5=	7+3=	4+3=