	A	B	C	D	E
1		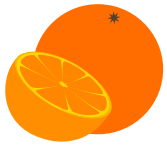			
2					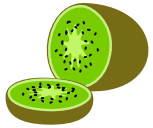
3				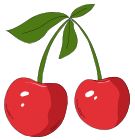	
4	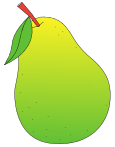	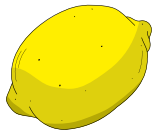			
5					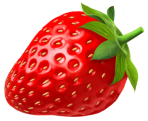

	A	B	C	D	E
1		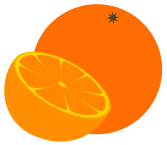			
2					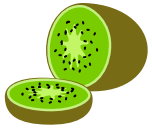
3				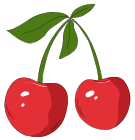	
4	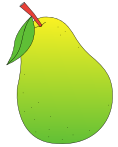	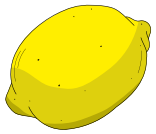			
5					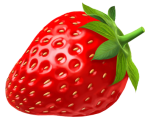

Dans quelle case se trouve 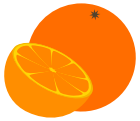 ?

(C;1)	**(B;1)**	**(B;2)**

Dans quelle case se trouve 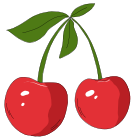 ?

(D;3)	**(D;2)**	**(E;5)**

Audymaikresse

	A	B	C	D	E
1		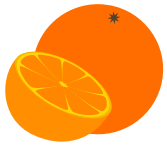			
2					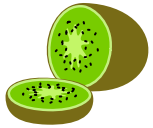
3				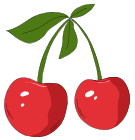	
4	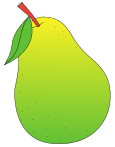	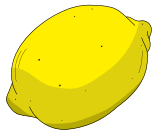			
5					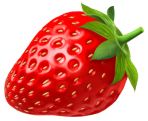

Dans quelle case se trouve 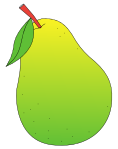 ?

(E;2)	**(B;4)**	**(A;4)**

	A	B	C	D	E
1		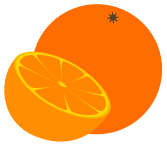			
2					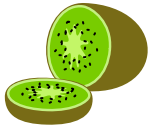
3				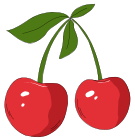	
4	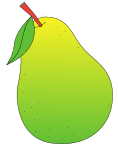	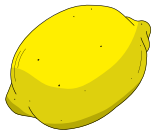			
5					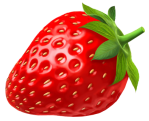

Dans quelle case se trouve 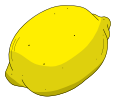 ?

(B;4)	**(B;1)**	**(C;3)**

Audymaikresse

	A	B	C	D	E
1		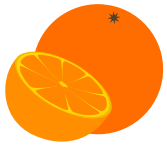			
2					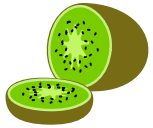
3				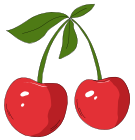	
4	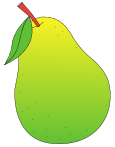	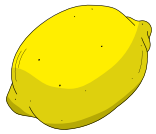			
5					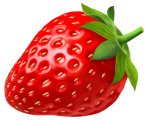

	A	B	C	D	E
1		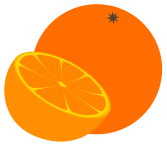			
2					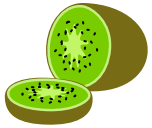
3				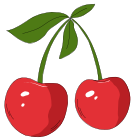	
4	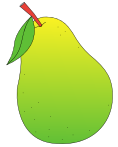	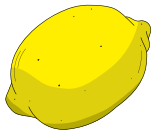			
5					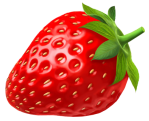

Dans quelle case se trouve 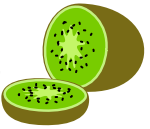 ?

(A;4)	**(E;2)**	**(E;1)**

Dans quelle case se trouve 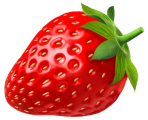 ?

(D;4)	**(D;3)**	**(E;5)**

Audymaikresse

	A	B	C	D	E
1				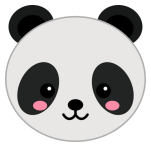	
2	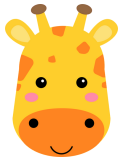		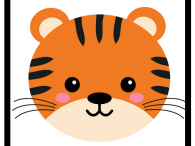		
3					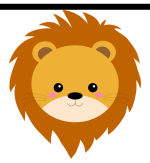
4		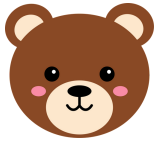			
5				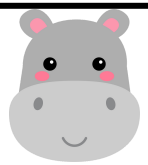	

Dans quelle case se trouve 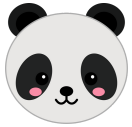 ?

(D;5)	**(E;1)**	**(D;1)**

	A	B	C	D	E
1				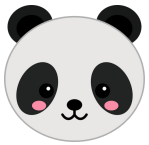	
2	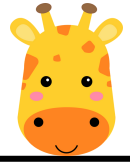		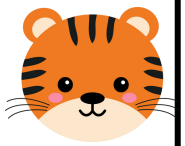		
3					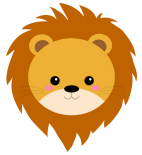
4		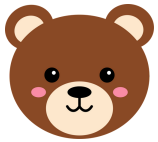			
5				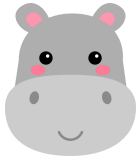	

Dans quelle case se trouve 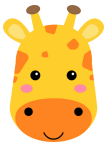 ?

(A;4)	**(A;2)**	**(C;2)**

Audymaikresse

	A	B	C	D	E
1				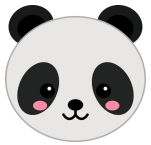	
2	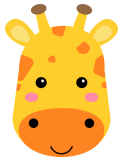		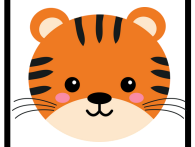		
3					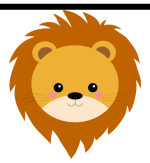
4		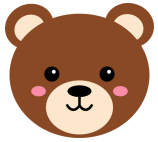			
5				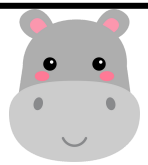	

Dans quelle case se trouve 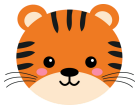 ?

(B;4)	**(E;3)**	**(C;2)**

	A	B	C	D	E
1				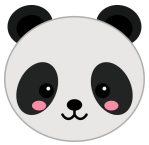	
2	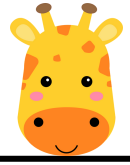		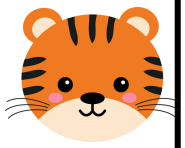		
3					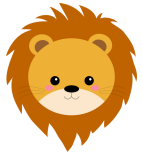
4		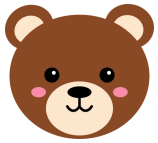			
5				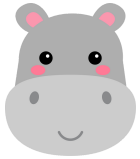	

Dans quelle case se trouve 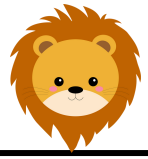 ?

(E;3)	**(C;2)**	**(B;4)**

Audymaikresse

	A	B	C	D	E
1				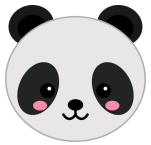	
2	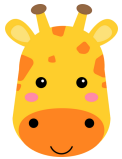		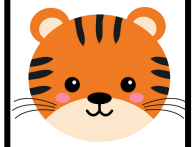		
3					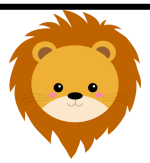
4		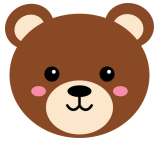			
5				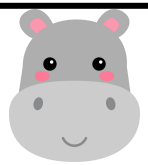	

Dans quelle case se trouve 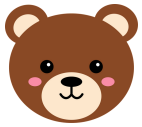 ?

(B;4)	**(A;2)**	**(E;3)**

	A	B	C	D	E
1				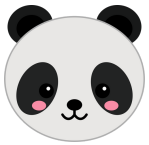	
2	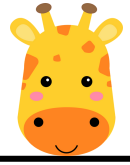		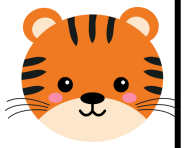		
3					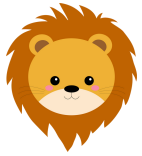
4		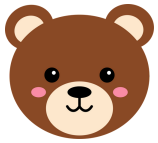			
5				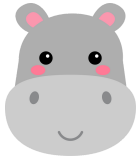	

Dans quelle case se trouve 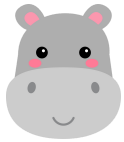 ?

(D;1)	**(D;5)**	**(E;5)**

Audymaikresse

	A	B	C	D	E
1					
2					
3					
4					
5					

Dans quelle case se trouve ?		
(E;1)	(B;3)	(D;1)

	A	B	C	D	E
1					
2					
3					
4					
5					

Dans quelle case se trouve ?		
(B;3)	(B;2)	(E;5)

Audymaikresse

	A	B	C	D	E
1					
2					
3					
4					
5					

Dans quelle case se trouve ?

(E;1)	**(B;3)**	**(B;2)**

	A	B	C	D	E
1					
2					
3					
4					
5					

Dans quelle case se trouve ?

(B;3)	**(D;4)**	**(A;4)**

Audymaikresse

	A	B	C	D	E
1					
2					
3					
4					
5					

Dans quelle case se trouve ?

(B;3)	**(D;3)**	**(D;4)**

	A	B	C	D	E
1					
2					
3					
4					
5					

Dans quelle case se trouve ?

(B;2)	**(E;5)**	**(D;4)**

Audymaikresse

	A	B	C	D	E
1					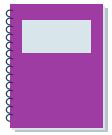
2	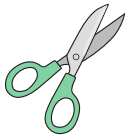				
3			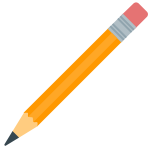		
4				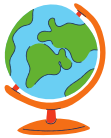	
5	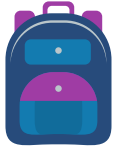				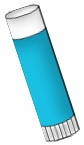

Que trouve-t-on en **(D;4)** ?

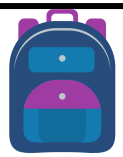	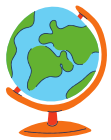	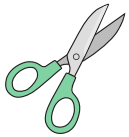

	A	B	C	D	E
1					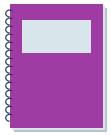
2	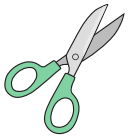				
3			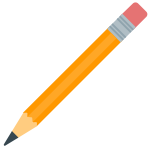		
4				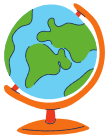	
5	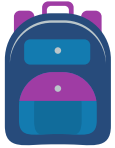				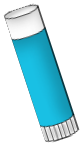

Que trouve-t-on en **(E;5)** ?

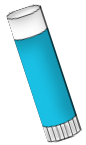	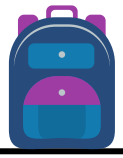	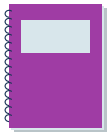

Audymaikresse

	A	B	C	D	E
1					
2					
3					
4					
5					

Que trouve-t-on en **(A;2)** ?

	A	B	C	D	E
1					
2					
3					
4					
5					

Que trouve-t-on en **(E;1)** ?

Audymaikresse

	A	B	C	D	E
1					
2					
3					
4					
5					

Que trouve-t-on en **(A;5)** ?

	A	B	C	D	E
1					
2					
3					
4					
5					

Que trouve-t-on en **(C;3)** ?

Audymaikresse

	A	B	C	D	E
1				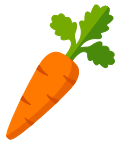	
2		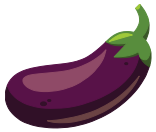			
3					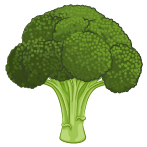
4	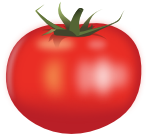	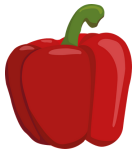			
5			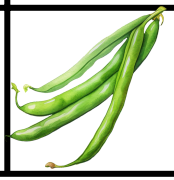		

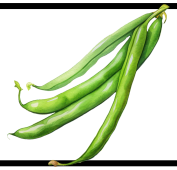

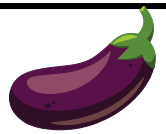

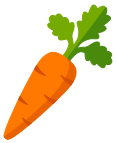

Que trouve-t-on en **(D;1)** ?

	A	B	C	D	E
1				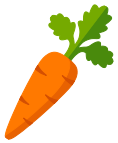	
2		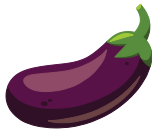			
3					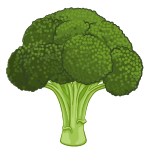
4	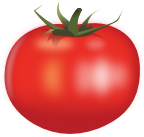	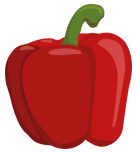			
5			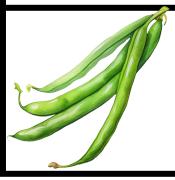		

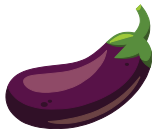

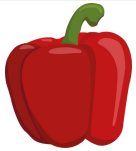

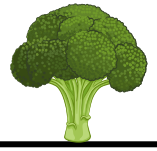

Que trouve-t-on en **(B;2)** ?

Audymaikresse

	A	B	C	D	E
1				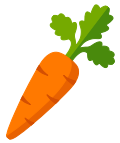	
2		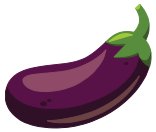			
3					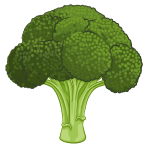
4	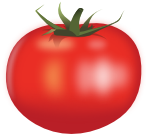	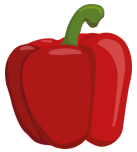			
5			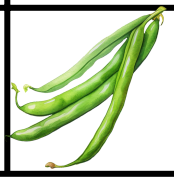		

Que trouve-t-on en **(E;3)** ?

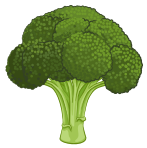	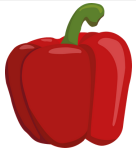	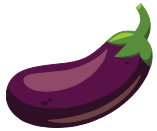

	A	B	C	D	E
1				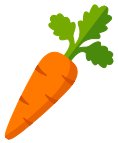	
2		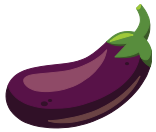			
3					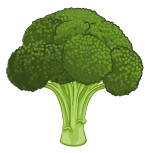
4	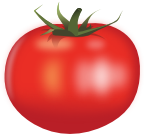	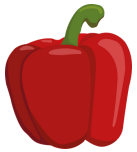			
5			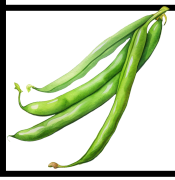		

Que trouve-t-on en **(A;4)** ?

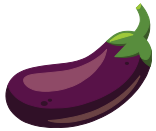	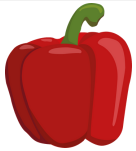	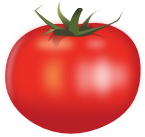

Audymaikresse

	A	B	C	D	E
1				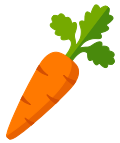	
2		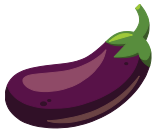			
3					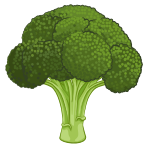
4	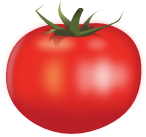	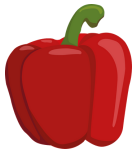			
5			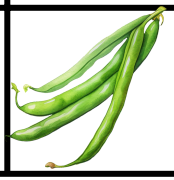		

Que trouve-t-on en **(B;4)** ?

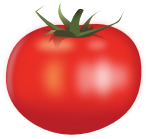 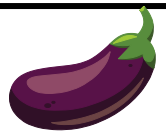 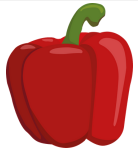

	A	B	C	D	E
1				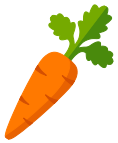	
2		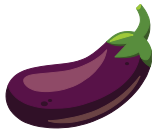			
3					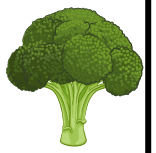
4	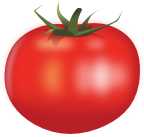	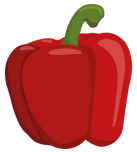			
5			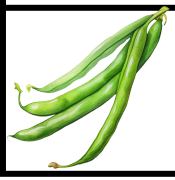		

Que trouve-t-on en **(C;5)** ?

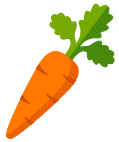 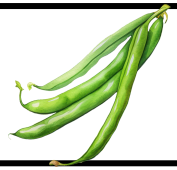 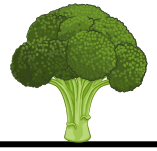

Audymaikresse

	A	B	C	D	E
1	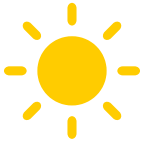				
2				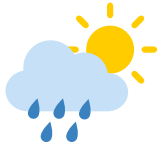	
3			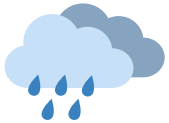		
4	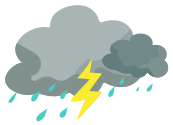				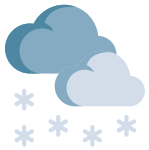
5		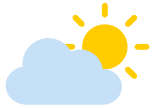			

Que trouve-t-on en **(A;1)** ?

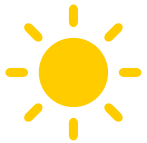 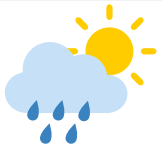 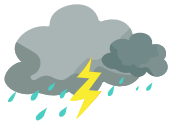

	A	B	C	D	E
1	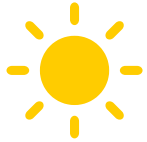				
2				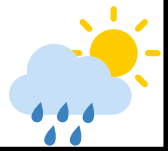	
3			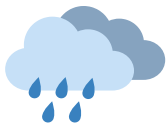		
4	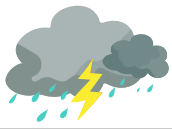				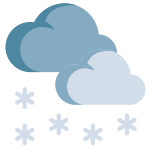
5		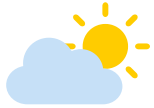			

Que trouve-t-on en **(D;2)** ?

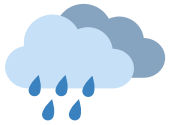 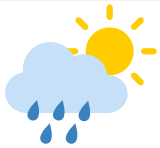 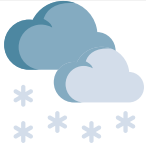

Audymaikresse

	A	B	C	D	E
1					
2					
3					
4					
5					

Que trouve-t-on en **(A;4)** ?

	A	B	C	D	E
1					
2					
3					
4					
5					

Que trouve-t-on en **(C;3)** ?

Audymaikresse

	A	B	C	D	E
1					
2					
3					
4					
5					

Que trouve-t-on en **(E;4)** ?

	A	B	C	D	E
1					
2					
3					
4					
5					

Que trouve-t-on en **(B;5)** ?

Audymaikresse

Code la position de chaque élément.

	A	B	C	D	E
1					
2					
3					
4					
5					

(;)	(;)	(;)
(;)	(;)	(;)

Code la position de chaque élément.

	A	B	C	D	E
1				△	
2		□			
3				☆	
4		○			
5	⬡				*

△(;)	□(;)	○(;)
*(;)	☆(;)	⬡(;)

Audymaikresse

Code la position de chaque élément.

	A	B	C	D	E
1					
2					
3					
4					
5					

(;)	(;)	(;)
(;)	(;)	(;)

Code la position de chaque élément.

	A	B	C	D	E
1		*			
2			△		
3					○
4		☆		⬡	
5			□		

△(;)	□(;)	○(;)
*(;)	☆(;)	⬡(;)

Audymaikresse

Code la position de chaque élément.

	A	B	C	D	E
1					
2					
3					
4					
5					

(;)	(;)	(;)
(;)	(;)	(;)

Code la position de chaque élément.

	A	B	C	D	E
1					
2					
3					
4					
5					

(;)	(;)	(;)
(;)	(;)	(;)

Audymaikresse

Code la position de chaque élément.

	A	B	C	D	E
1					
2					
3					
4					
5					

(;)	(;)	(;)
(;)	(;)	(;)

Code la position de chaque élément.

	A	B	C	D	E
1					
2					
3					
4					
5					

(;)	(;)	(;)
(;)	(;)	(;)

Audymaikresse

(A ; 3)	(D ; 4)	(C ; 2)
(B ; 5)	(B ; 1)	(E ; 3)

△(D ; 1)	□(B ; 2)	○(B ; 4)
*(E ; 5)	☆(D ; 3)	⬡(A ; 5)

Audymaikresse

(E ; 1)	(A ; 2)	(D ; 5)
(A ; 3)	(C ; 4)	(E ; 2)

△(C ; 2)	□(C ; 5)	○(E ; 3)
*(B ; 2)	☆(B ; 4)	⬡(D ; 4)

Audymaikresse

(A ; 4)	(E ; 2)	(C ; 1)
(D ; 5)	(B ; 3)	(A ; 2)

(D ; 4)	(A ; 2)	(B ; 5)
(E ; 1)	(E ; 5)	(C ; 3)

Audymaikresse

(E ; 2)	(B ; 4)	(E ; 4)
(B ; 2)	(D ; 1)	(C ; 5)

(C ; 4)	(A ; 5)	(D ; 2)
(E ; 5)	(A ; 3)	(B ; 1)

Audymaikresse