Maths Période 4
Chercher toutes les solutions

1

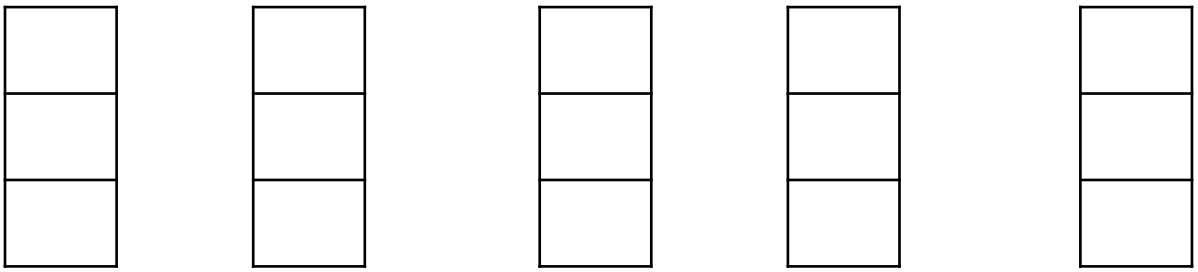

Colle les gommettes pour former des tours toutes différentes.

2

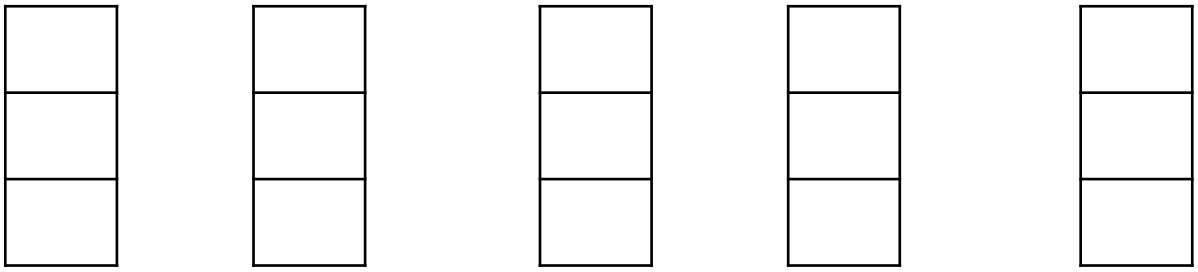

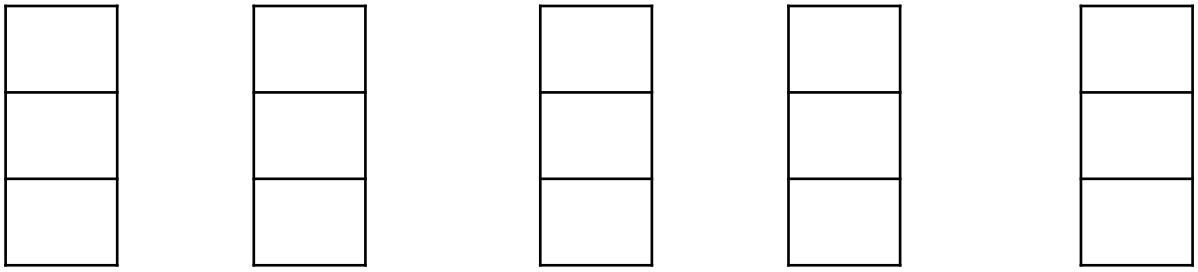

Colorie les tours pour qu'elles soient toutes différentes.

http://maitresseautableau.eklablog.com/

Maths Période 4
Dénombrer jusqu'à 10

1

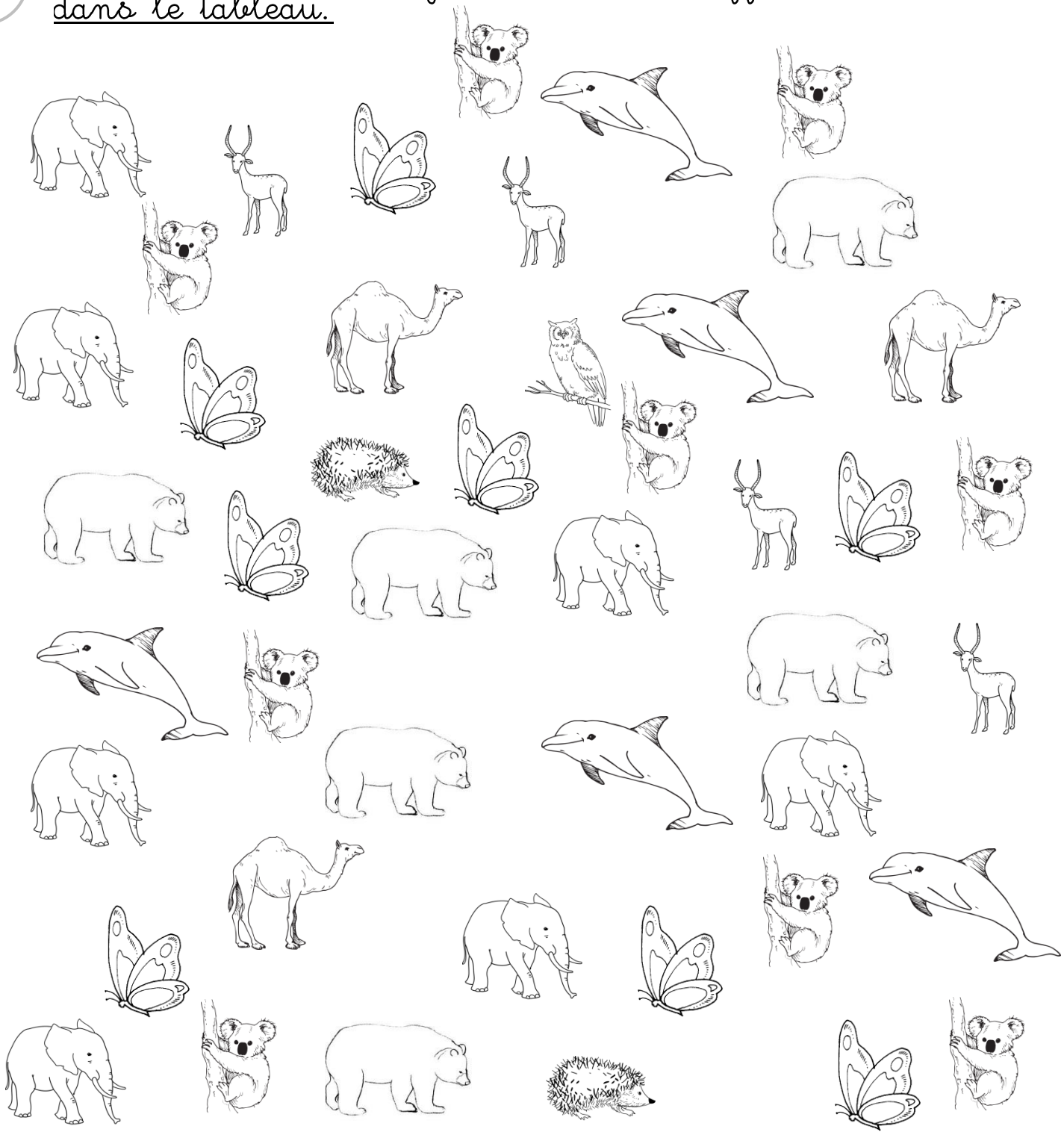

Dénombre tous les objets et note le chiffre dans le tableau.

http://maitresseautableau.eklablog.com/

Maths Période 4
L'écriture chiffrée jusqu'à 10

1

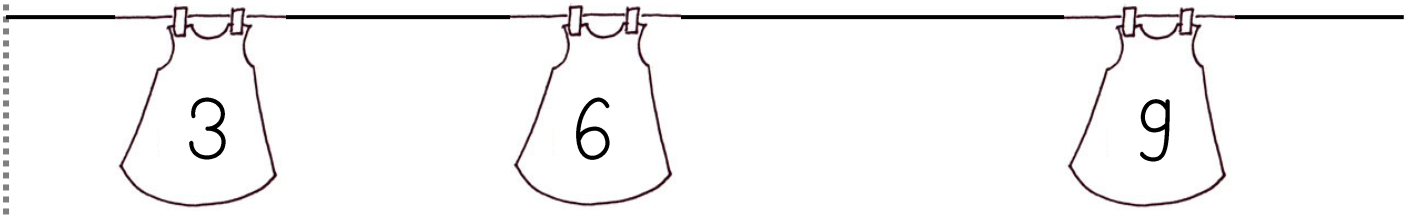

Place les maillots au bon endroit.

colle

2 Complète les bandes des maillots.

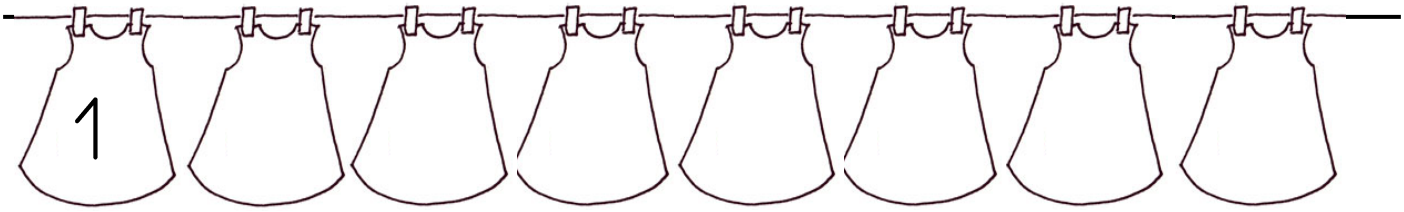

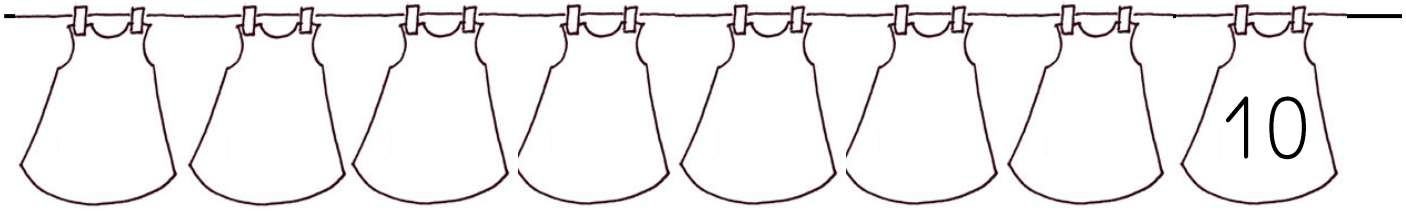

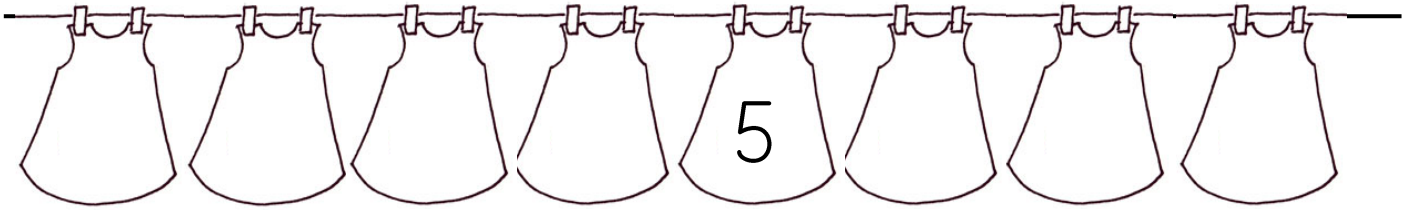

http://maitresseautableau.eklablog.com/

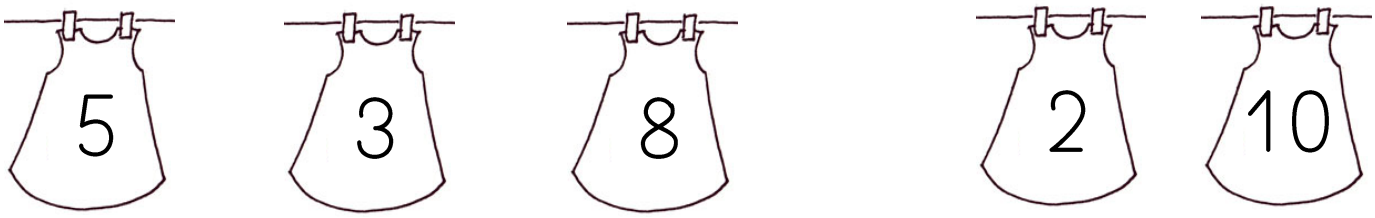

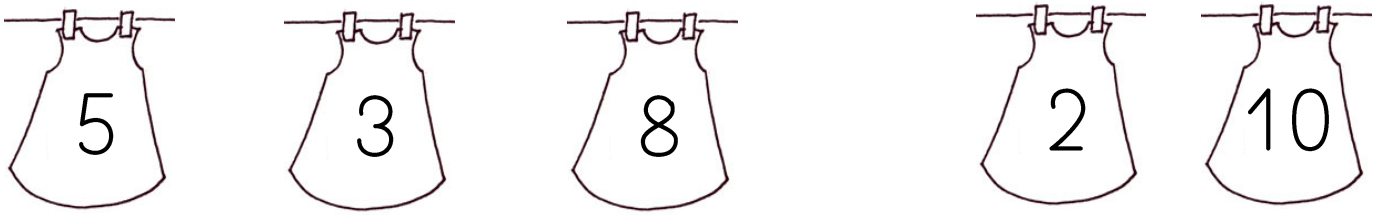

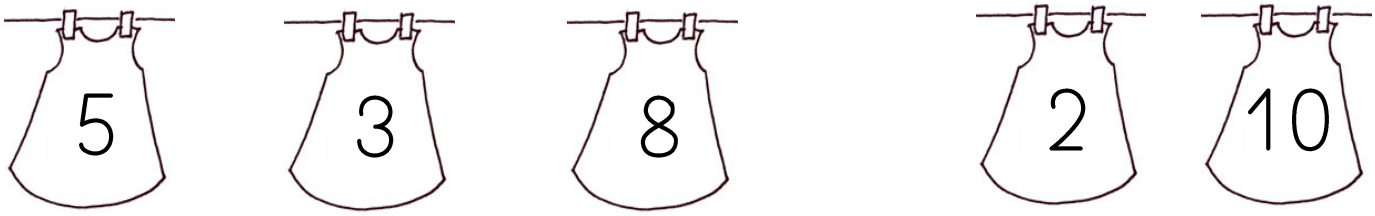

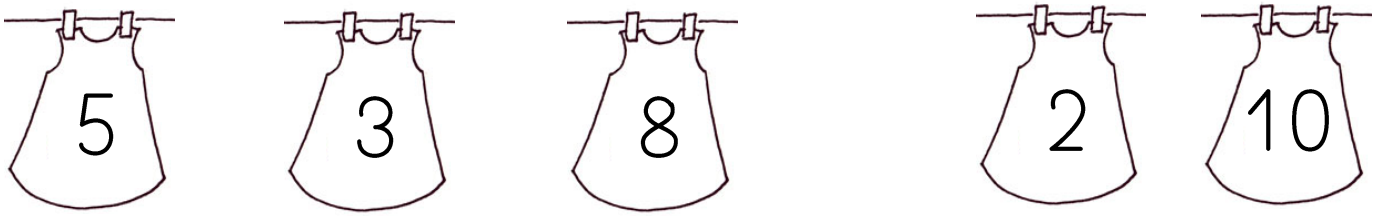

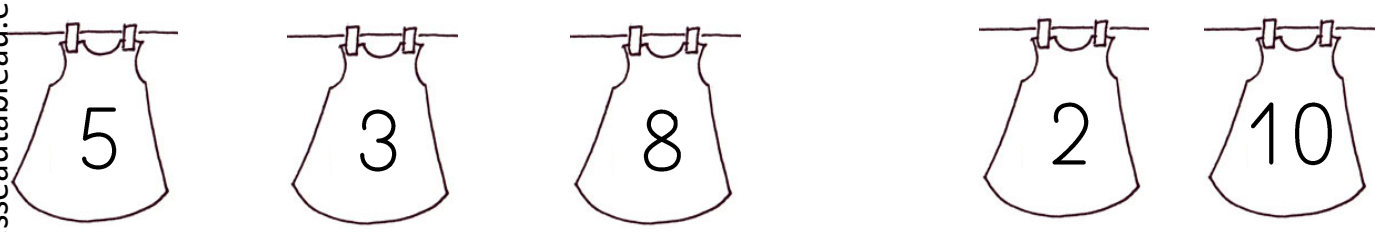

http://maitresseautableau.eklablog.com/

Maths Période 4
L'écriture chiffrée jusqu'à 10

1

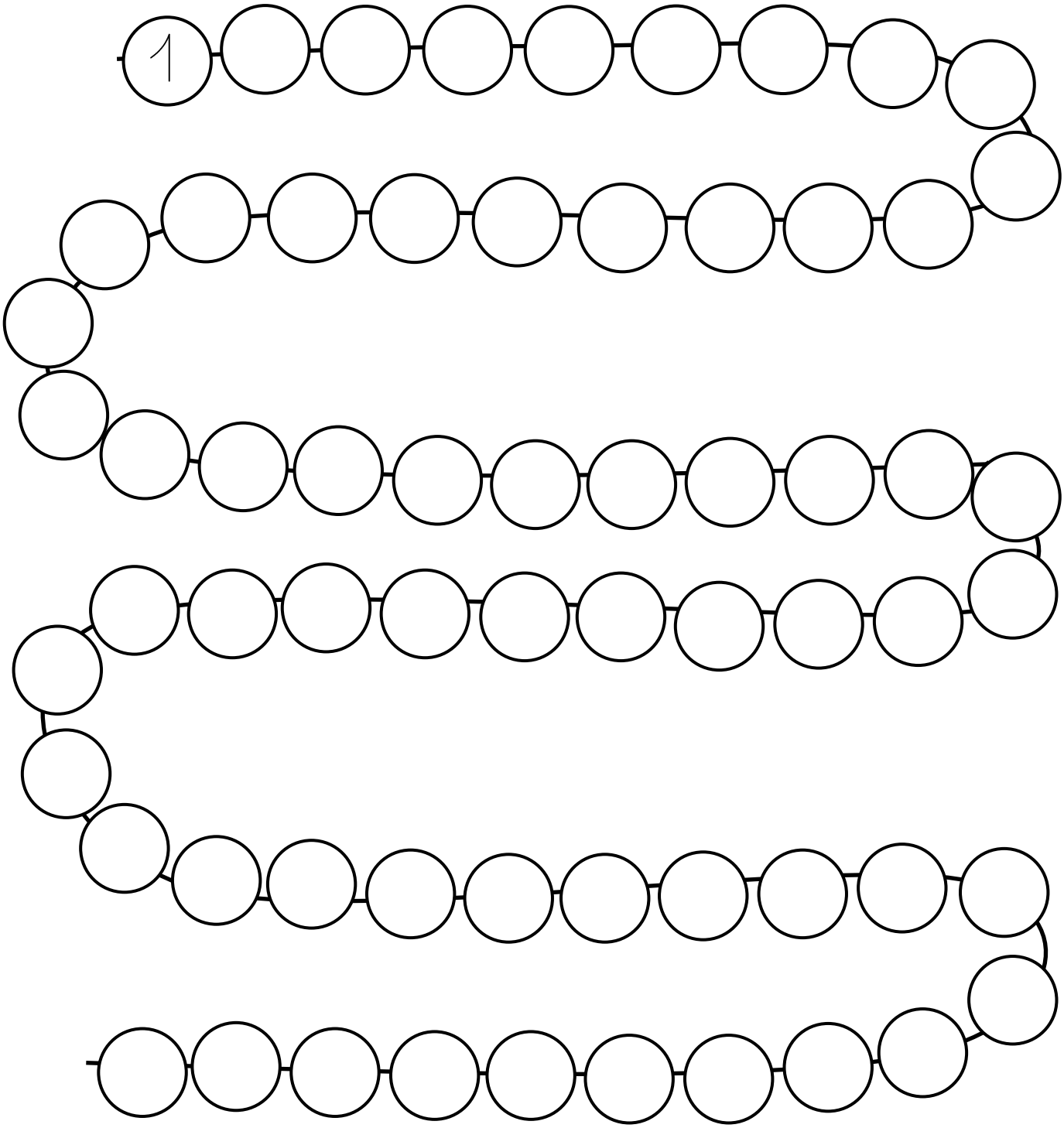

Ecris les nombres que tu connais.

http://maitresseautableau.eklablog.com/

Maths Période 4
Petits calculs

1

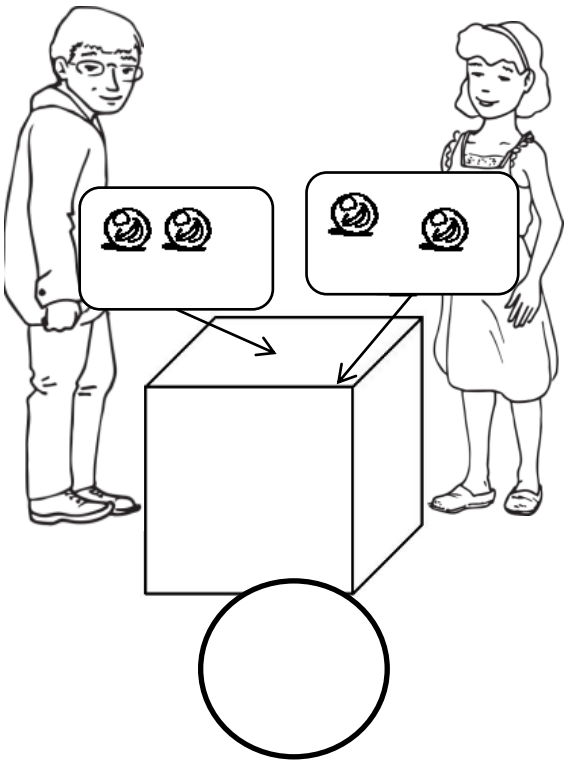

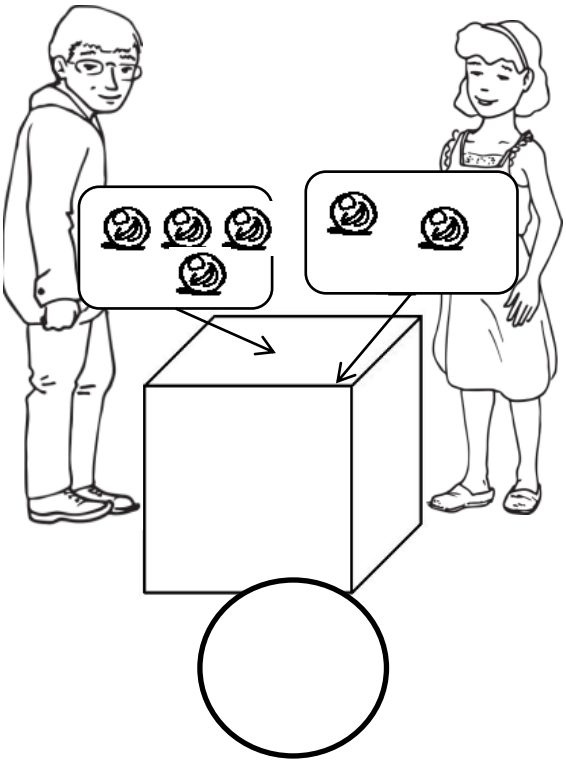

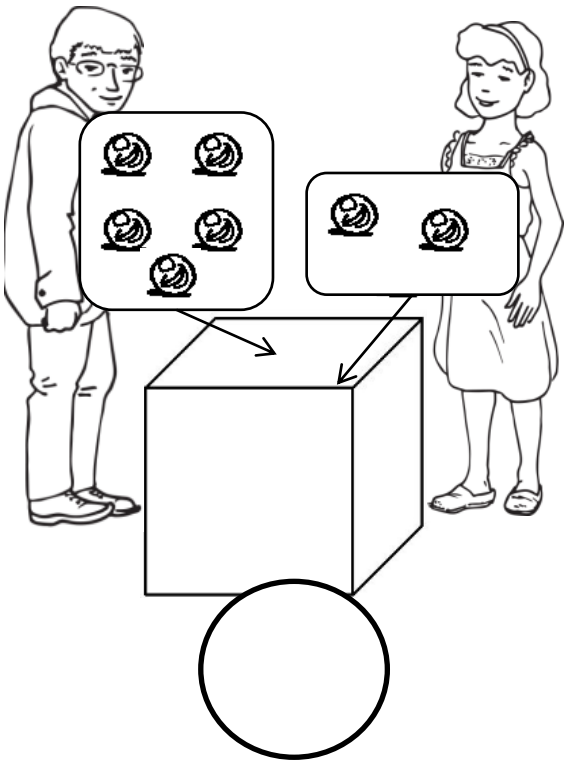

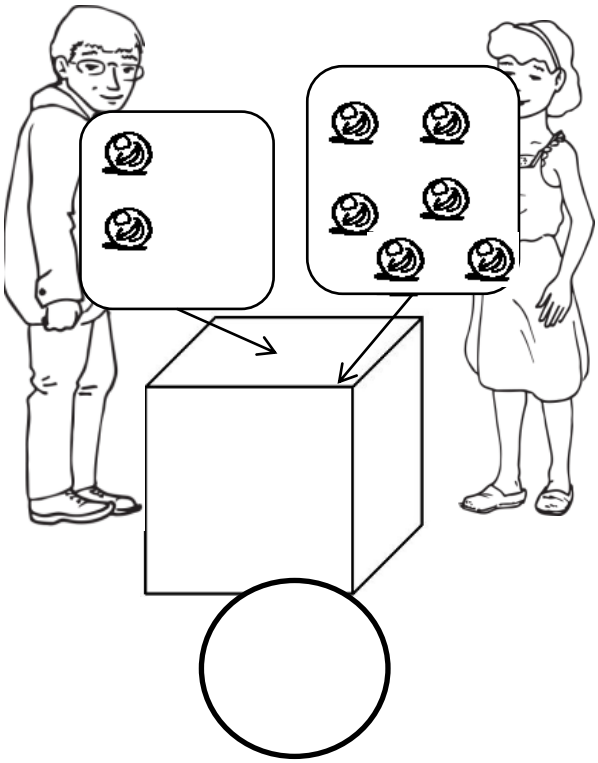

Dessine le nombre total de billes dans la boite et écris le chiffre.

http://maitresseautableau.eklablog.com/

Maths Période 4
Petits calculs

1

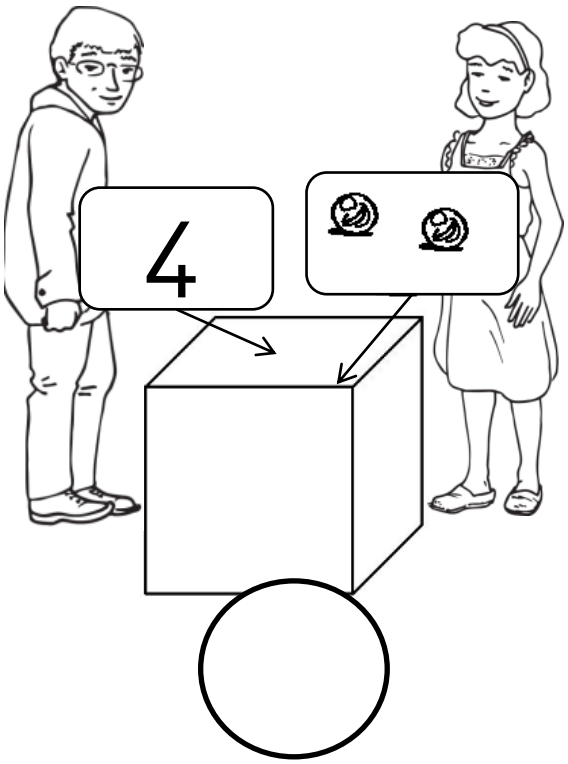

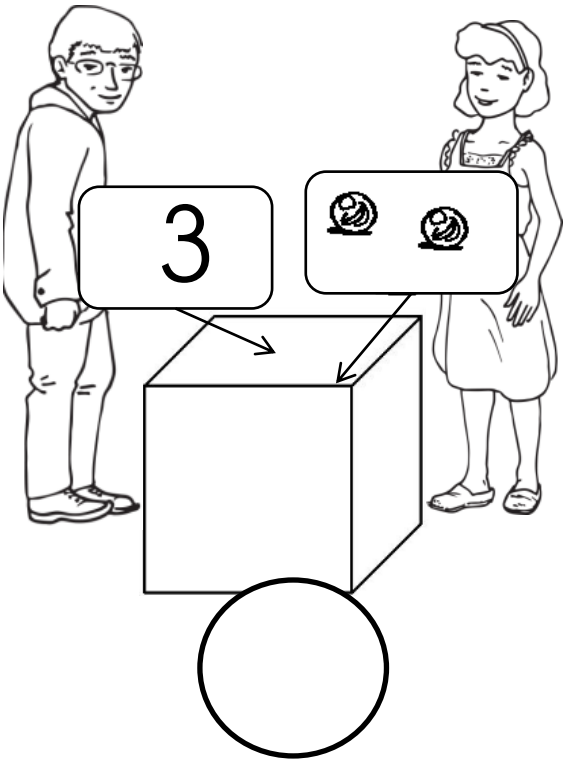

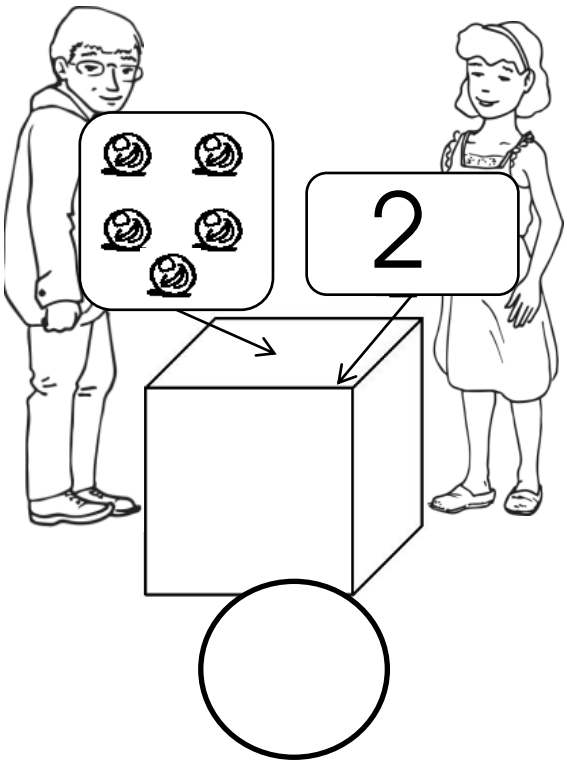

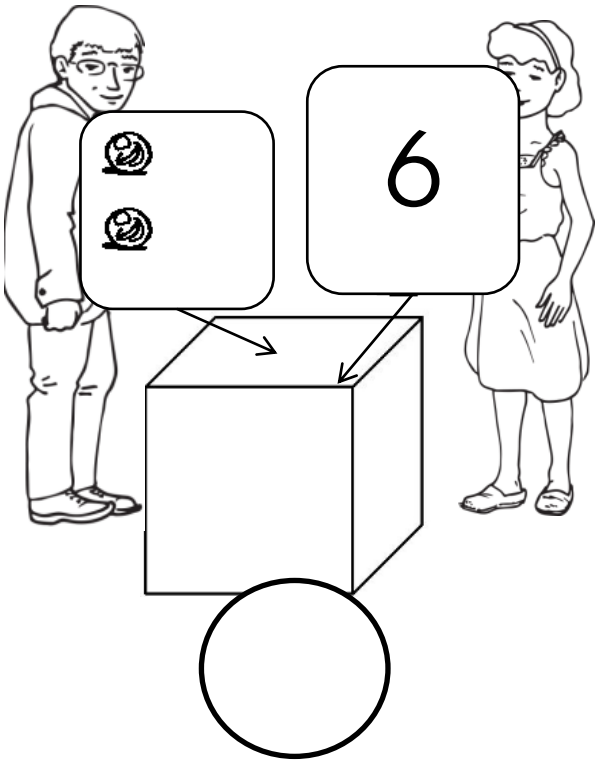

Dessine le nombre total de billes dans la boite et écris le chiffre.

http://maitresseautableau.eklablog.com/

Maths Période 4
Petits calculs

1

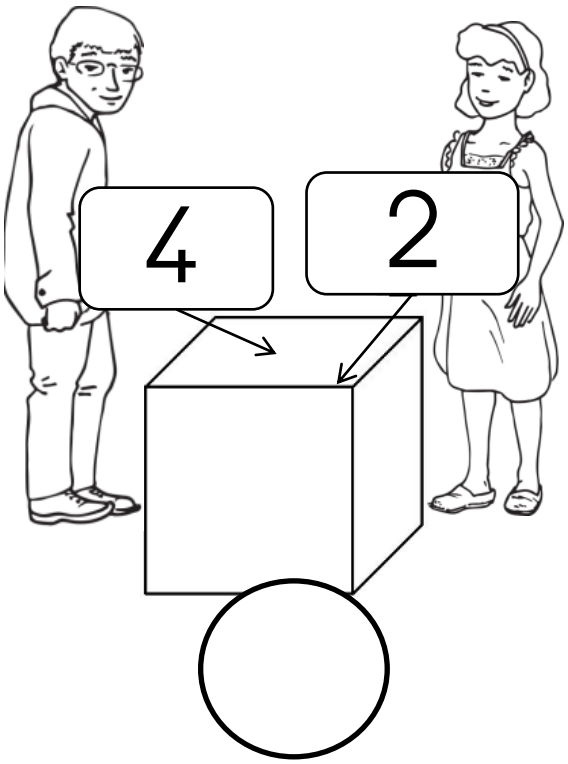

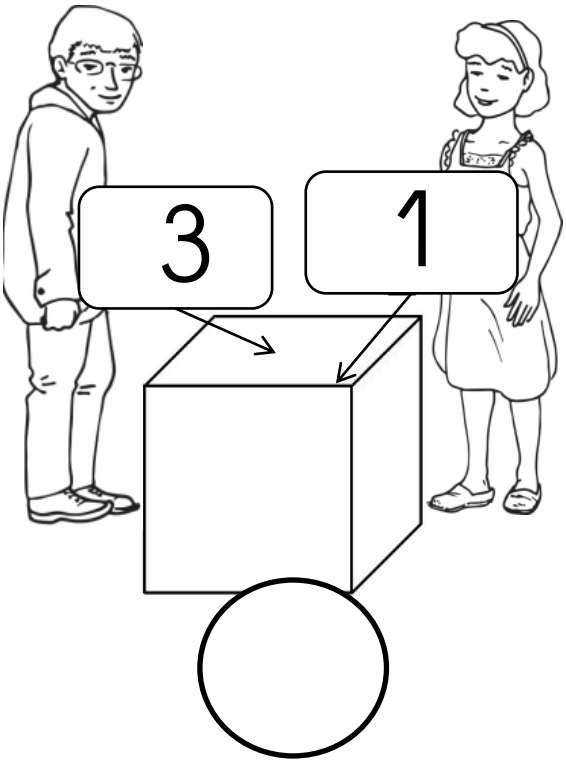

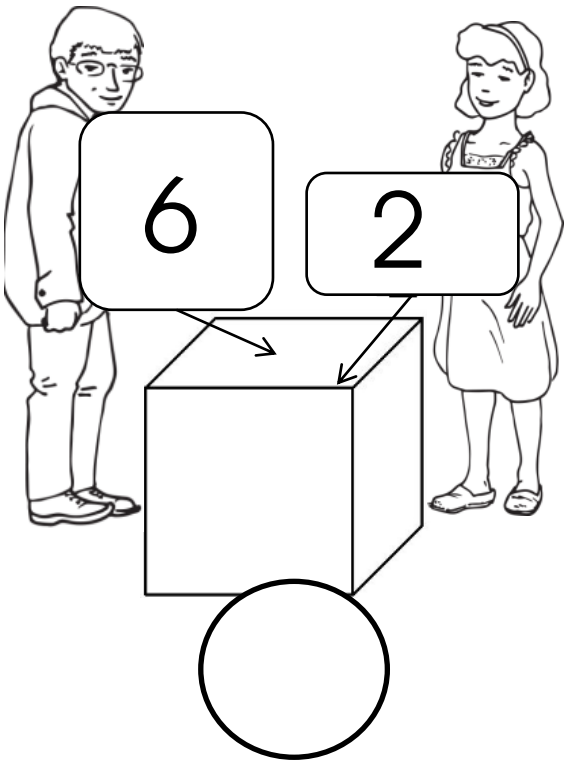

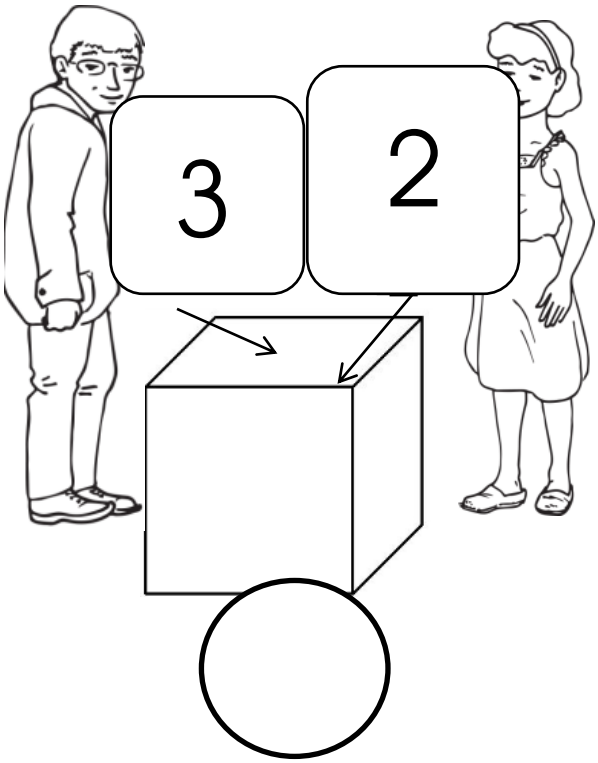

Dessine le nombre total de billes dans la boite et écris le chiffre.

http://maitresseautableau.eklablog.com/

Maths Période 4
Suites numériques

1 Ecris les nombres du plus petit au plus grand.

9 5 3 1

8 4 9 2

2

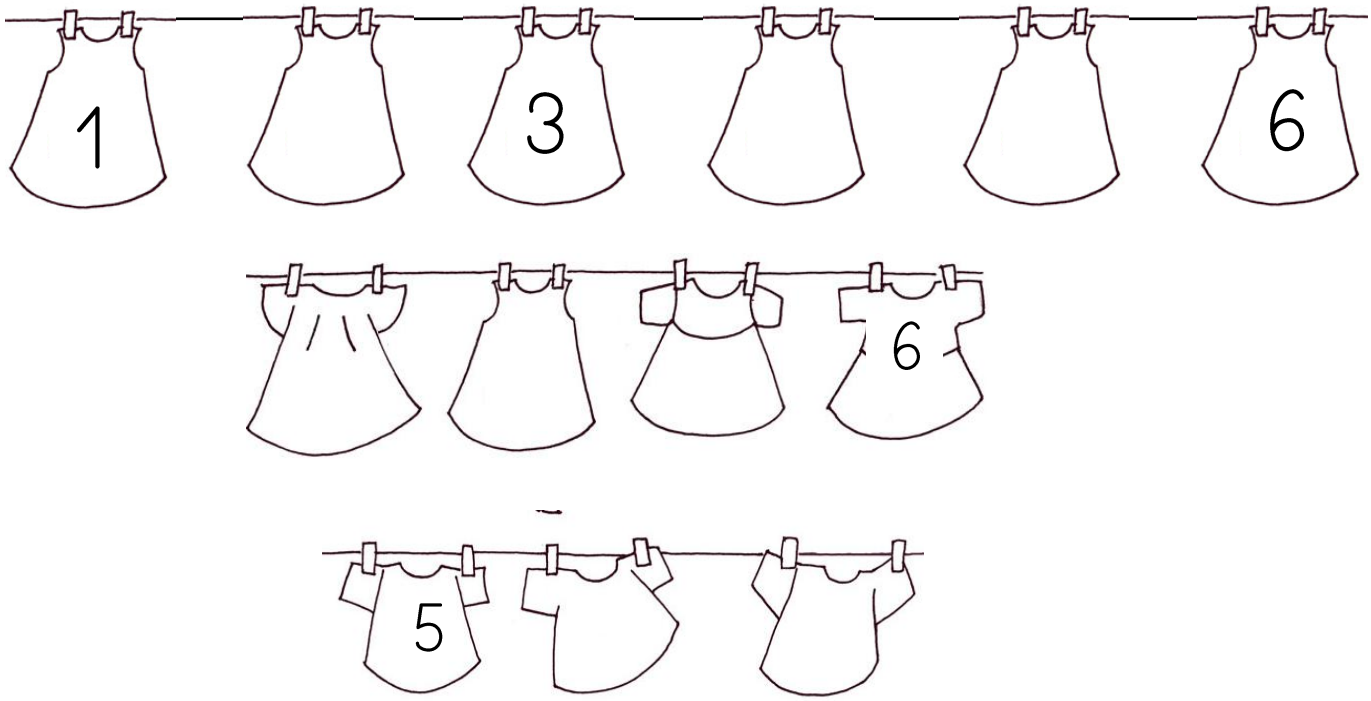

Complète les vêtements sur les cordes à linge.

3 Colorie le nombre d'objets demandé.

8	
5	
7	

http://maitresseautableau.eklablog.com/

Maths Période 4
Décomposition du 7

1

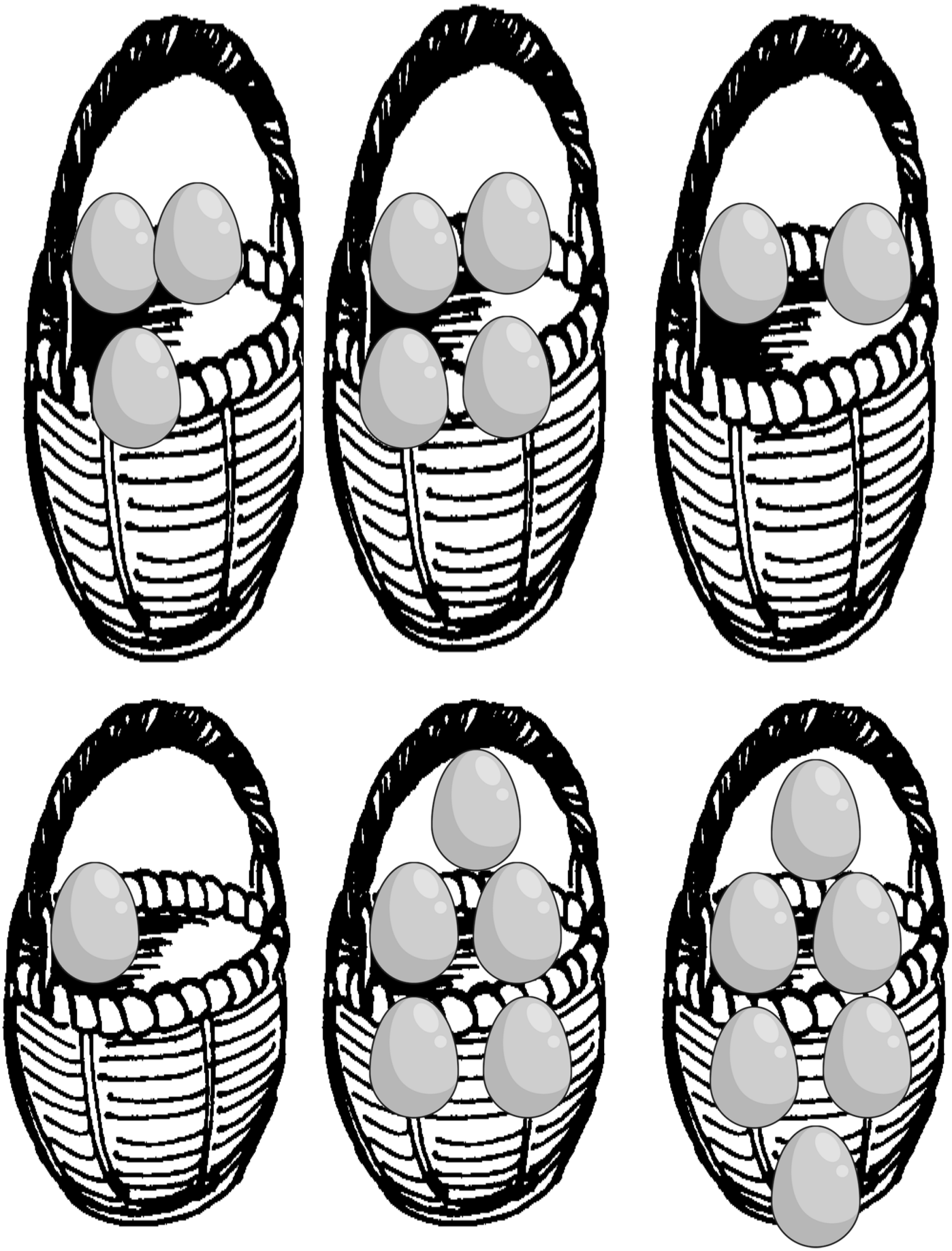

Il y a 7 œufs dans chaque panier, complète..

http://maitresseautableau.eklablog.com/

Maths Période 4
Décomposition du 7

1

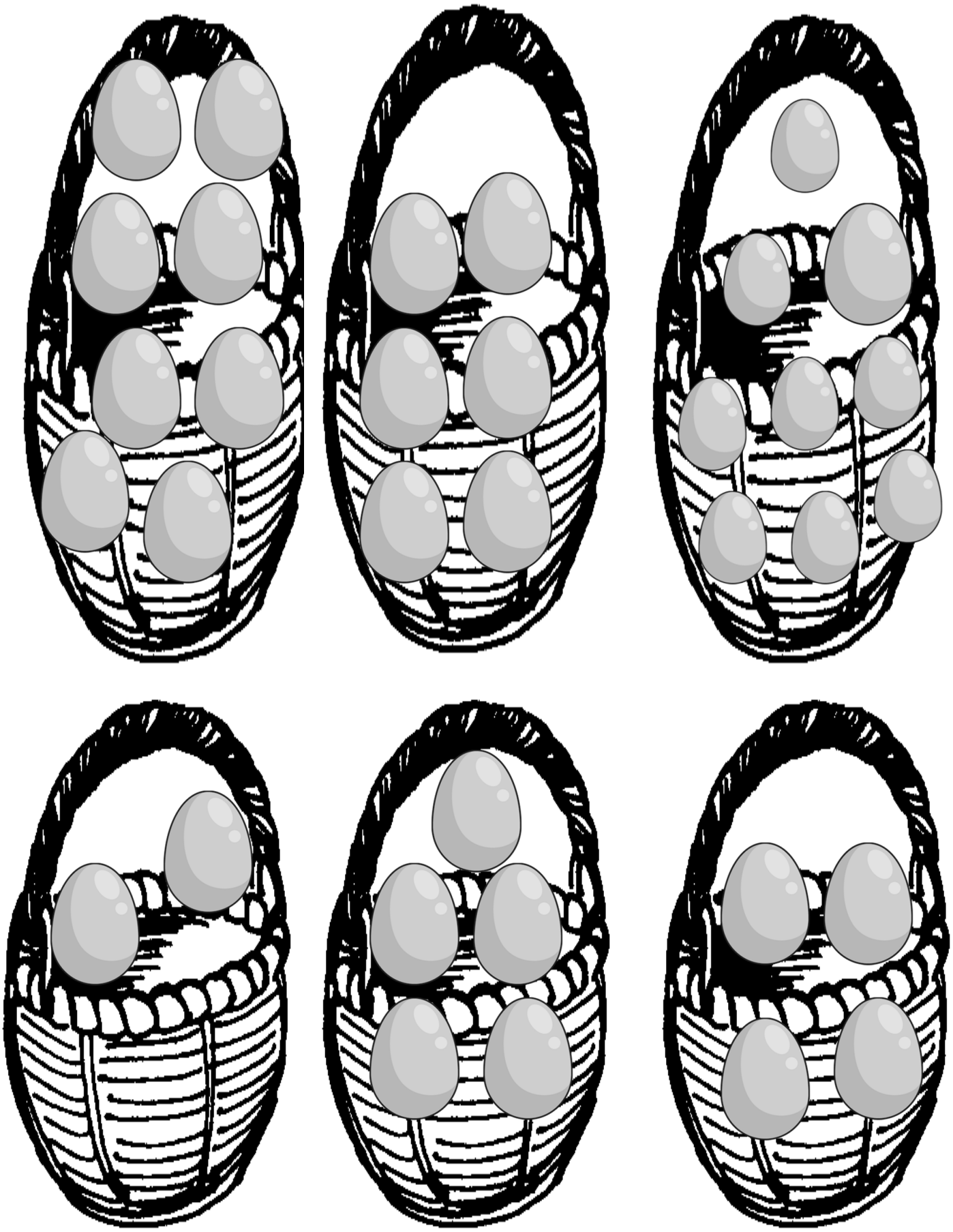

Il y a 7 œufs dans chaque panier, complète ou barre..

http://maitresseautableau.eklablog.com/

Maths Période 4
Décomposition du 7

1

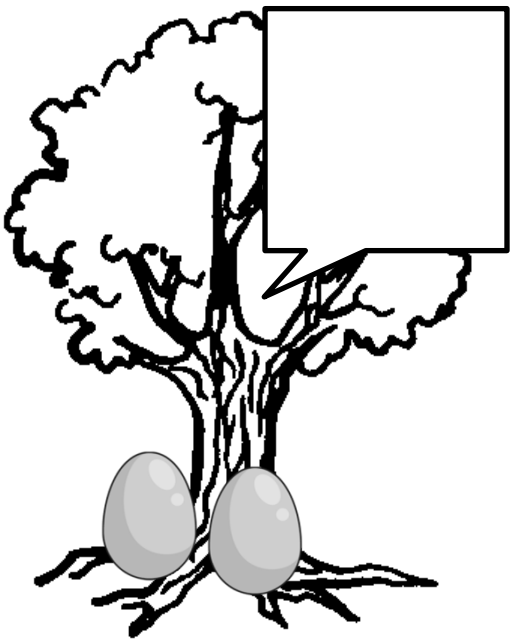

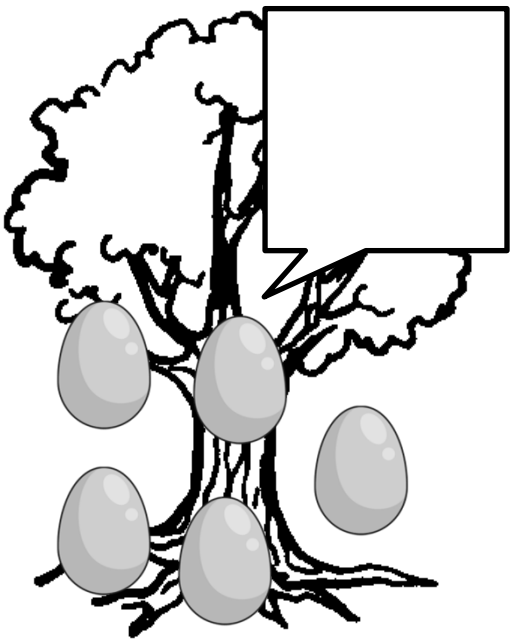

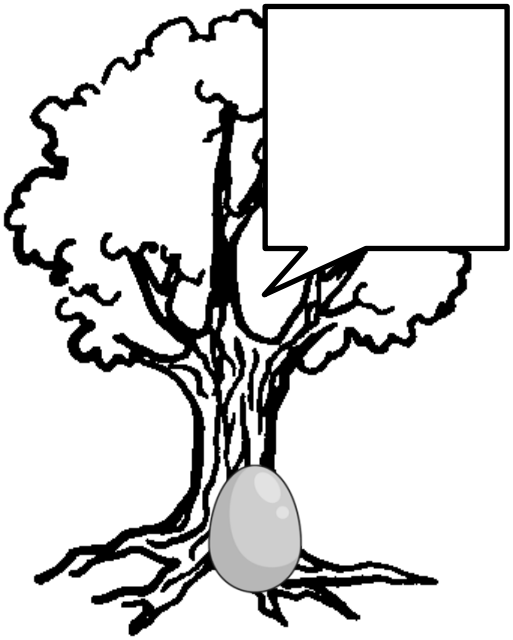

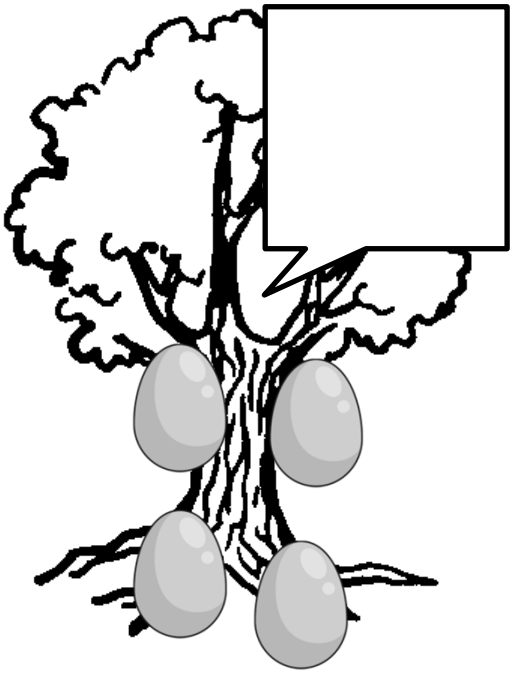

En tout il y a 7 œufs, écris le nombre d'œufs caché derrière l'arbre

http://maitresseautableau.eklablog.com/