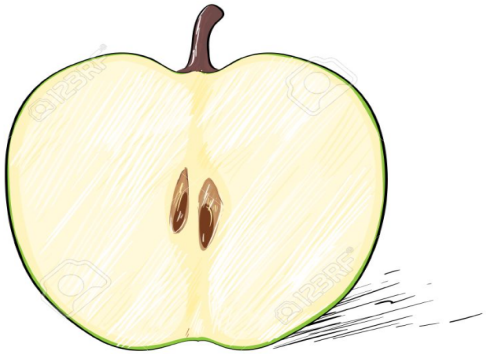

la moitié de 2 ?

2	4	1

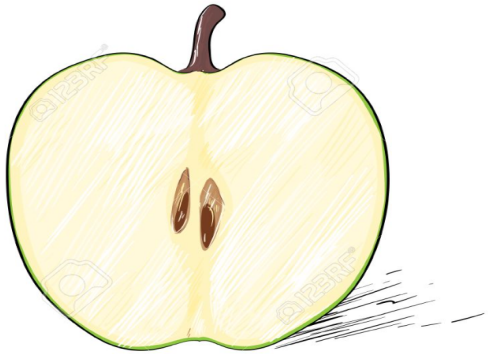

la moitié de 4 ?

3	2	1

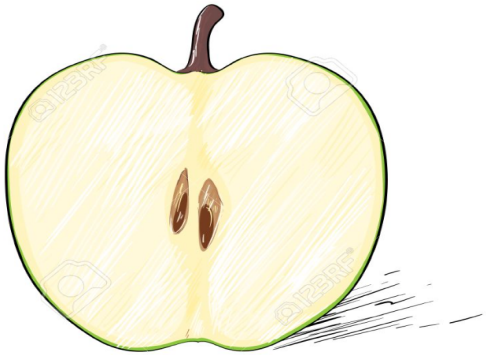

la moitié de 6 ?

3	4	2

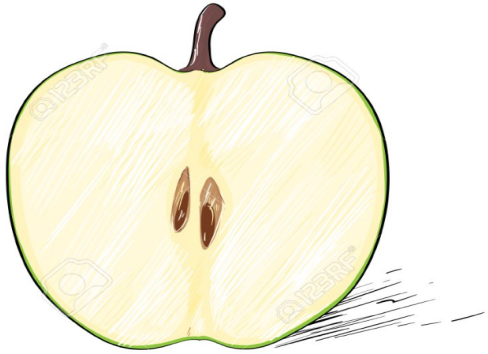

la moitié de 8 ?

4	5	6

http://laclassedegayanne.eklablog.com

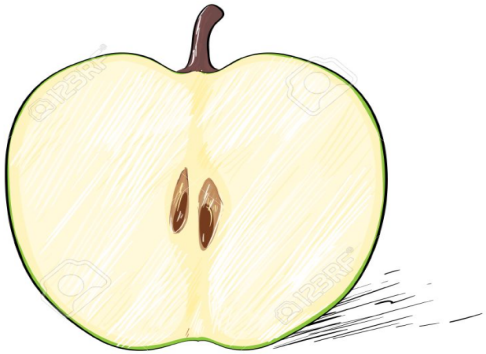

la moitié de 10 ?

5	3	6

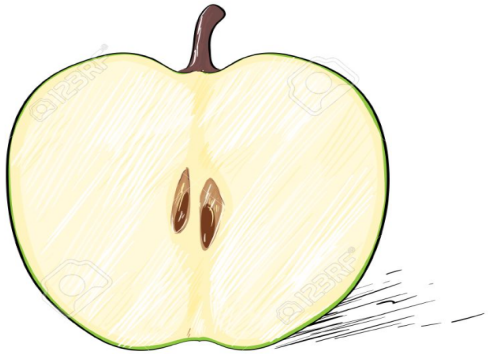

la moitié de 12 ?

7	4	6

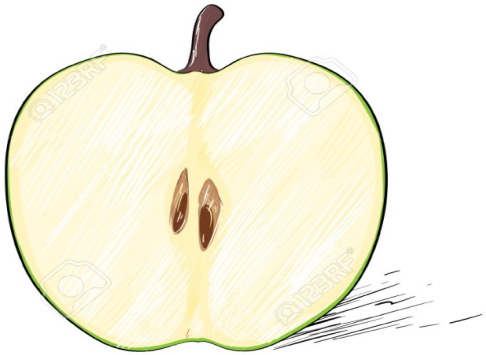

la moitié de 14 ?

7	8	5

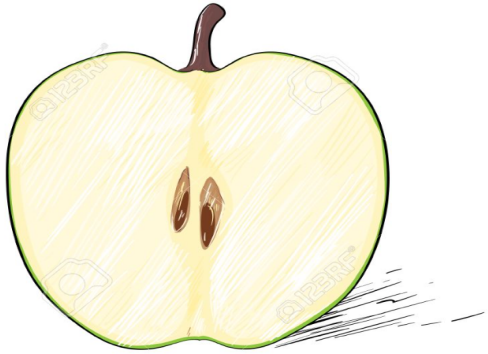

la moitié de 16 ?

7	6	8

http://laclassedegayanne.eklablog.com

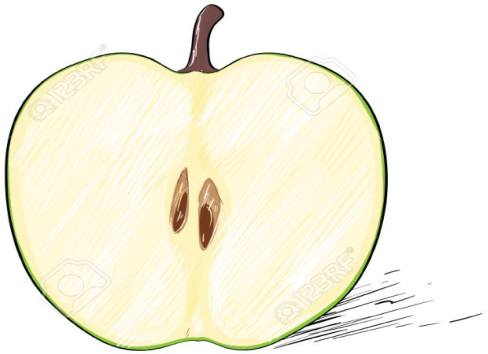

la moitié de 18 ?

9	8	10

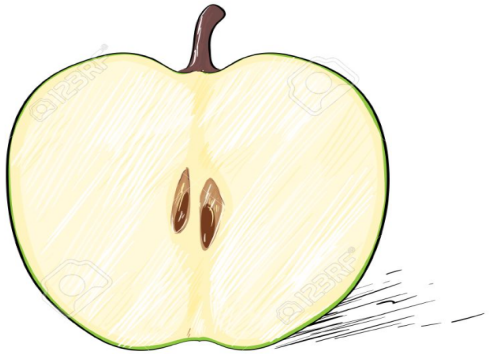

la moitié de 20 ?

10	11	9

http://laclassedegayanne.dklablog.com