Prénom : _____ Date : _____

Les nombres de 0 à 10

1.

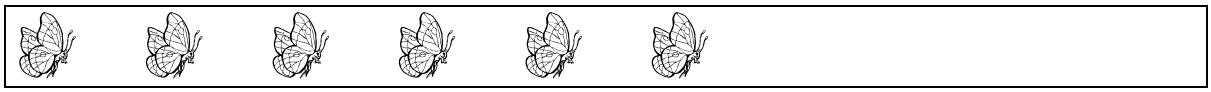

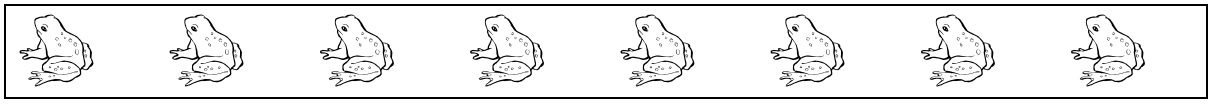

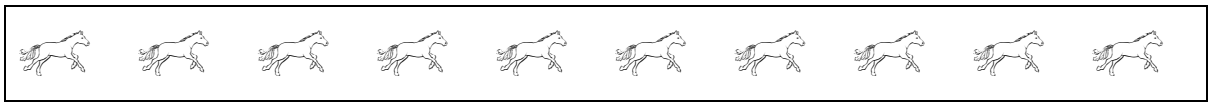

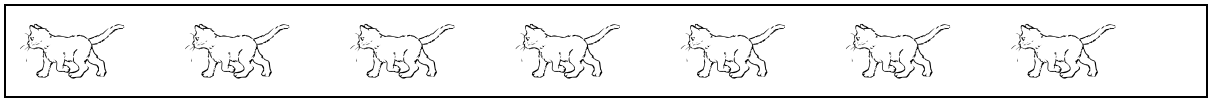

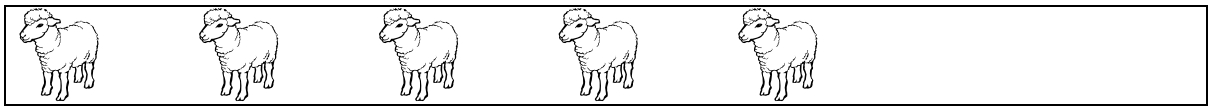

Dénombre les collections.

2. Ecris les nombres en chiffres.

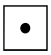

1

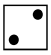

2

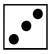

3

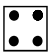

4

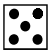

5

http://lescoccinelles.free.fr

3. Associe les collections qui ont le même nombre d'objets.

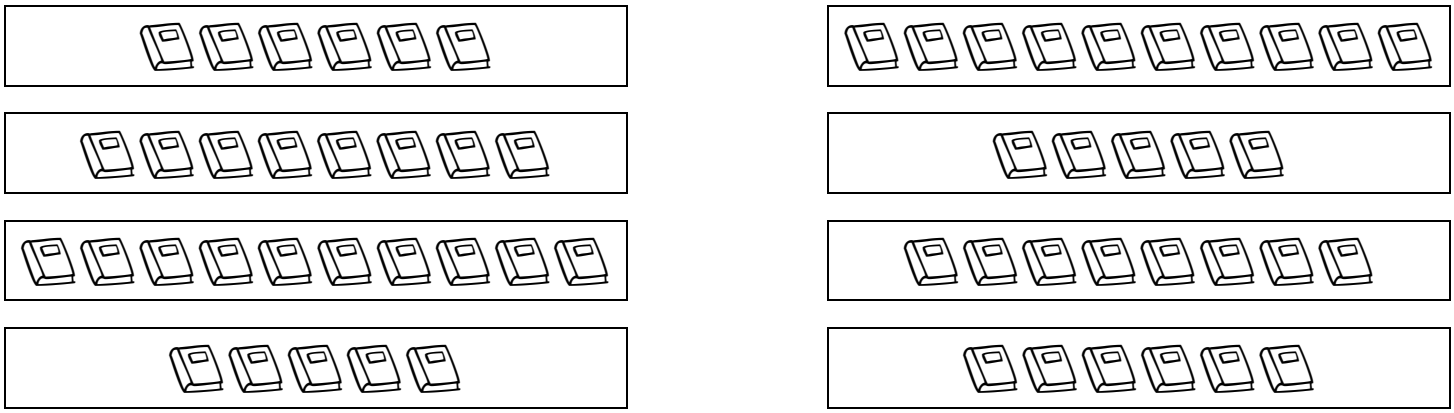

4.

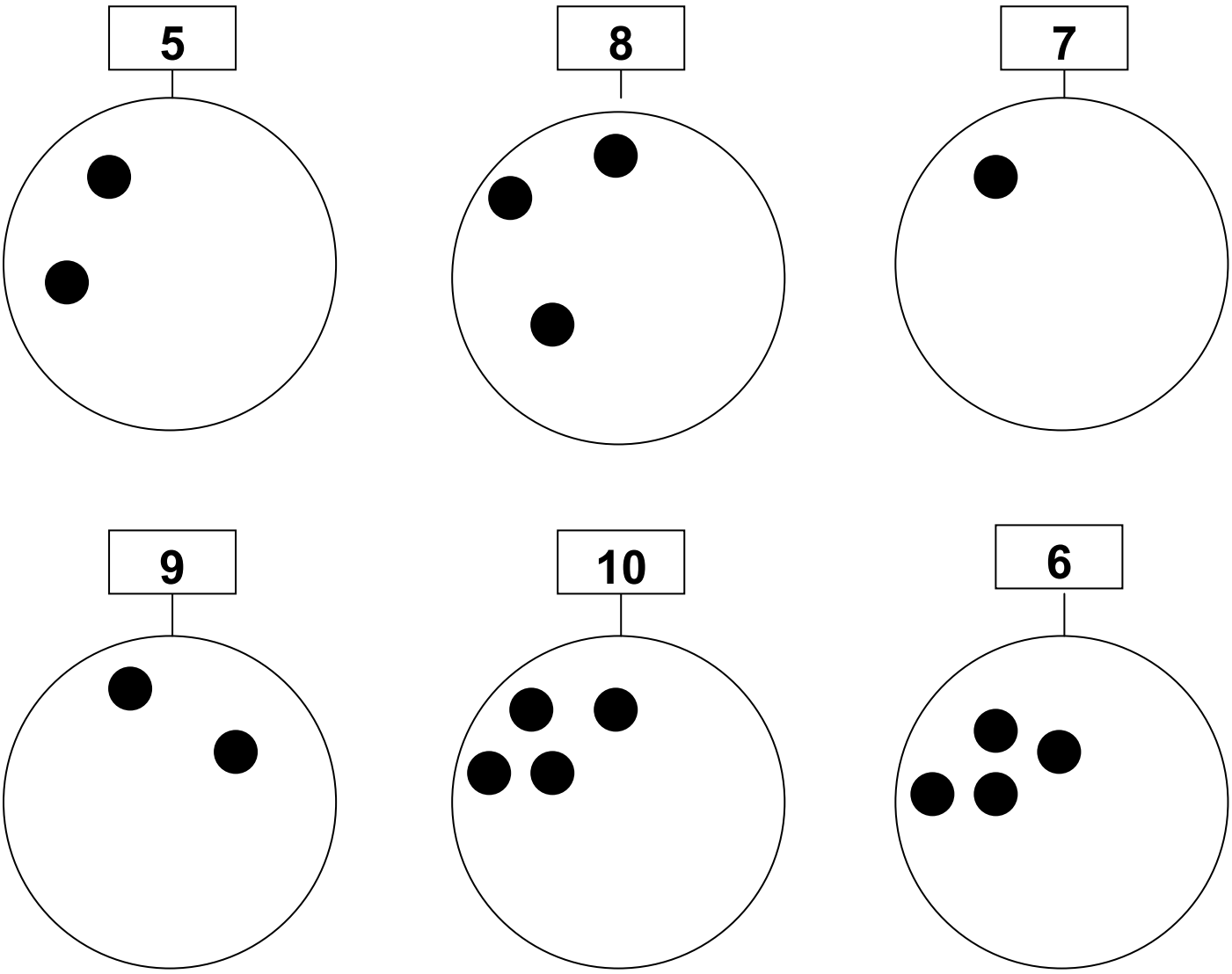

Complète les collections.