je calcule	je fais la preuve
54 - 47 = ...	
83 - 74 = ...	
56 - 38 = ...	
90 - 71 = ...	