


Comment faire 3 ?



A vertical line on the right side of the page, with three horizontal lines extending from it to the left, creating a writing area.

Comment faire 4 ?



A vertical line on the right side of the page is connected to four horizontal lines, creating a writing area for the answer.

Comment faire 5 ?



A vertical line on the right side of the page is connected to a series of six horizontal lines, creating a writing area for the answer to the question above.

Comment faire 6 ?




A vertical line on the right side of the page, with seven horizontal lines extending from it to the left, creating a series of empty rectangular boxes for writing.

Comment faire 7 ?







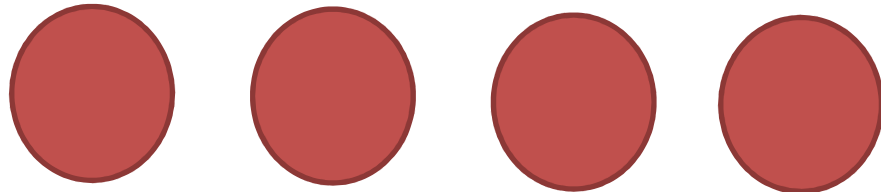
Comment faire 8 ?



Comment faire 9 ?



A vertical line on the left side of the page is followed by ten horizontal lines, creating a series of empty rectangular boxes for writing.

	$0+4$
	$1+3$
	$2+2$
	$3+1$
	$4+0$

Comment faire 4 ?



$4+0$

$3+1$

$2+2$

$1+3$

$0+4$