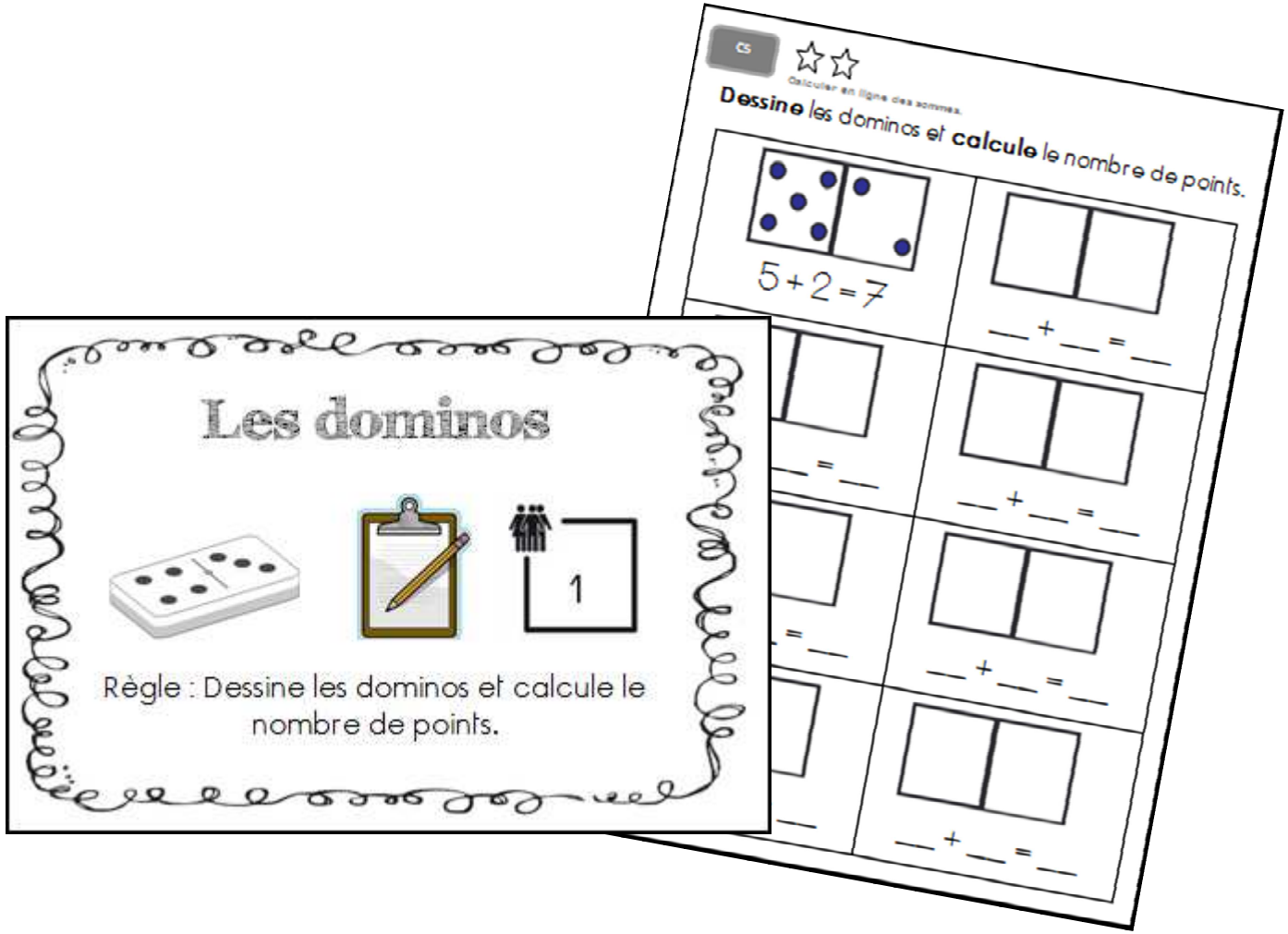
Les dominos
1
Règle : Dessine les dominos et calcule le nombre de points.
CS
Calculer en ligne des sommes.
Dessine les dominos et calcule le nombre de points.
5 + 2 = 7

Les dominos

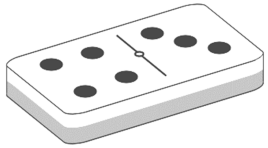

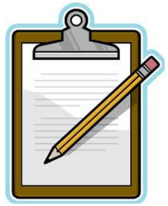

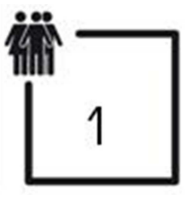

Règle : Dessine les dominos et calcule le nombre de points.

C5 ☆☆

Calculer en ligne des sommes.

Dessine les dominos et **calcule** le nombre de points.

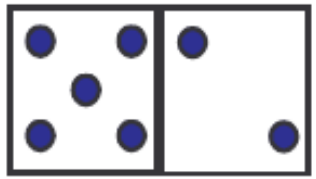 5 + 2 = 7	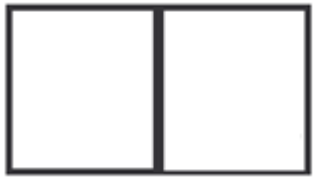 __ + __ = __
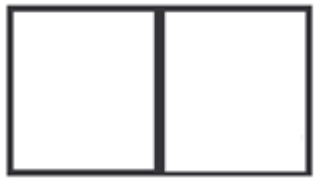 __ + __ = __	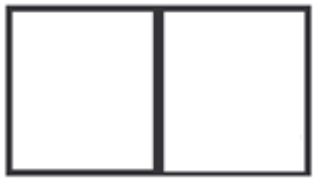 __ + __ = __
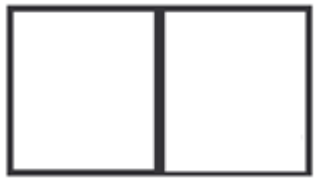 __ + __ = __	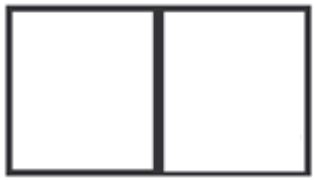 __ + __ = __
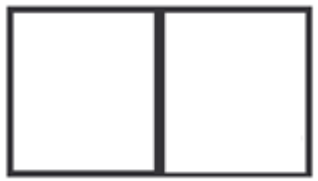 __ + __ = __	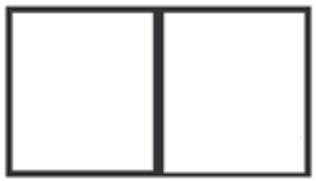 __ + __ = __

C5 ☆☆

Calculer en ligne des sommes.

Dessine les dominos et **calcule** le nombre de points.

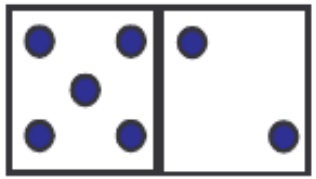 5 + 2 = 7	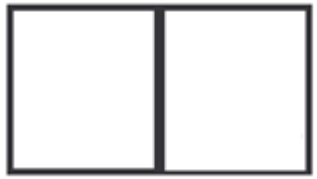 __ + __ = __
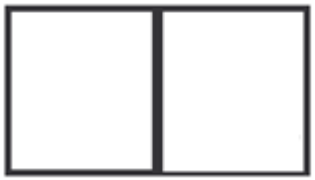 __ + __ = __	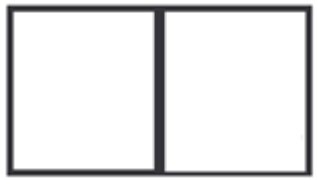 __ + __ = __
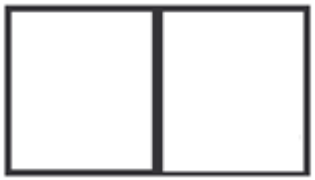 __ + __ = __	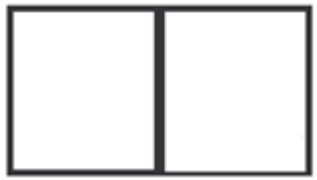 __ + __ = __
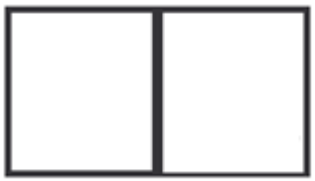 __ + __ = __	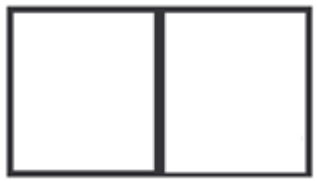 __ + __ = __