CM1 NUMERATION	Les fractions

Colorie la partie de chaque disque qui correspond à la fraction indiquée

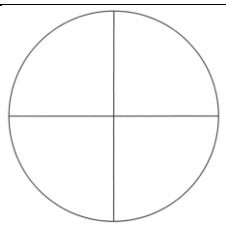	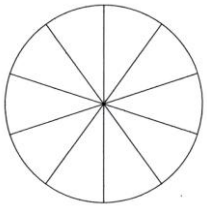	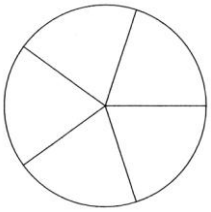	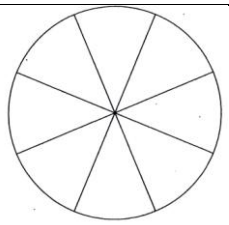
$\frac{3}{4}$	$\frac{7}{10}$	$\frac{2}{5}$	$\frac{6}{8}$

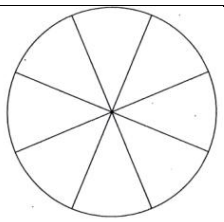	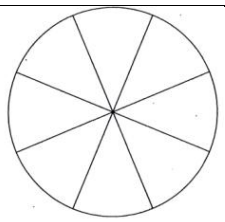	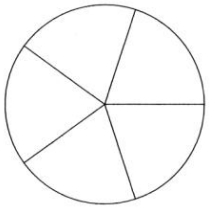	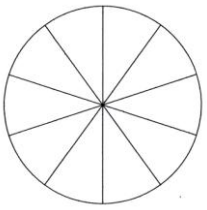
$\frac{7}{8}$	$\frac{1}{8}$	$\frac{4}{5}$	$\frac{3}{10}$

Ecris la fraction qui correspond aux parts coloriées

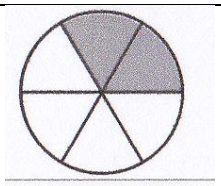	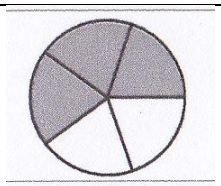	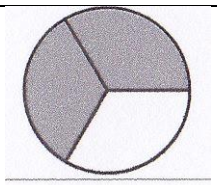	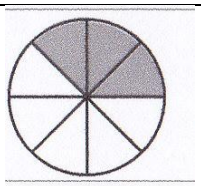	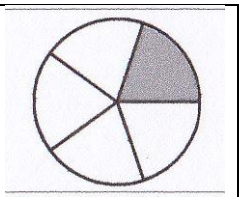
—	—	—	—	—

©chezdavid.eklablog.com

CM1 NUMERATION	Les fractions

Colorie la partie de chaque disque qui correspond à la fraction indiquée

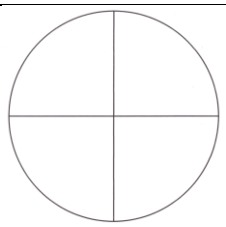	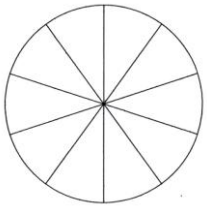	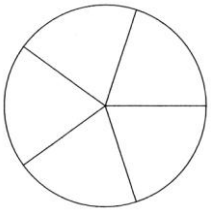	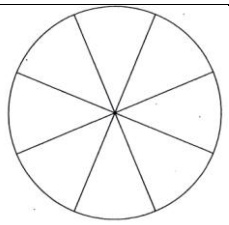
$\frac{3}{4}$	$\frac{7}{10}$	$\frac{2}{5}$	$\frac{6}{8}$

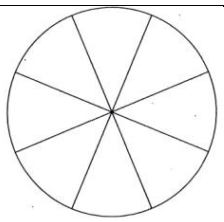	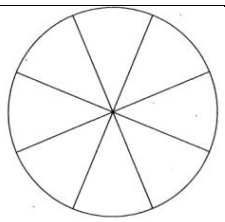	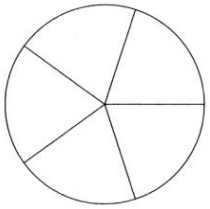	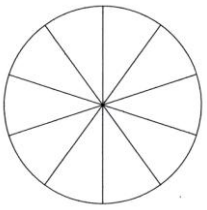
$\frac{7}{8}$	$\frac{1}{8}$	$\frac{4}{5}$	$\frac{3}{10}$

Ecris la fraction qui correspond aux parts coloriées

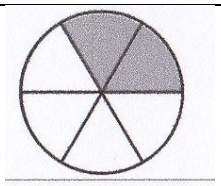	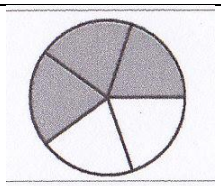	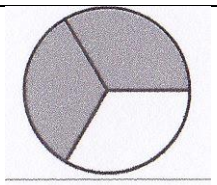	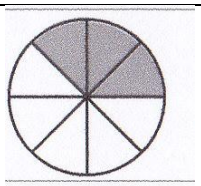	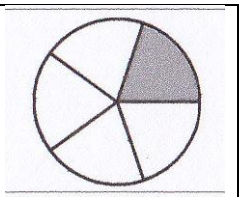
—	—	—	—	—

©chezdavid.eklablog.com