

1

A bar graph with four red bars, each 10 units high. To the right of the bars are six blue squares arranged in a 3x2 grid.

2

treize

3

$20 + 6$

4

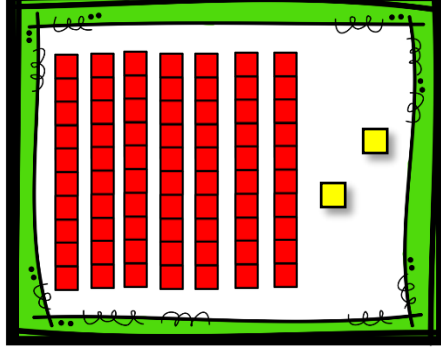

Two blue dice. The left die shows 5 dots and the right die shows 1 dot.

5

$10 - 7$

6


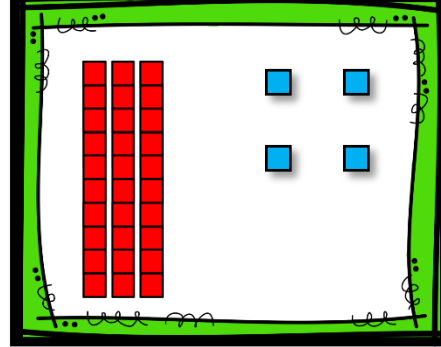

A 10x10 grid of blue squares.



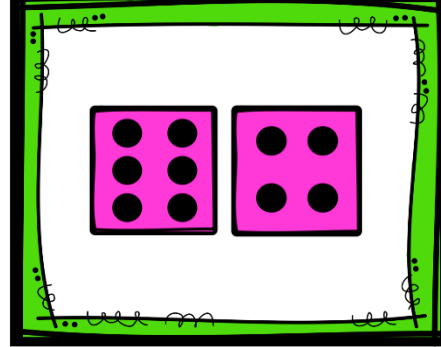
$$40 + 7$$




$$100 + 20 + 6$$

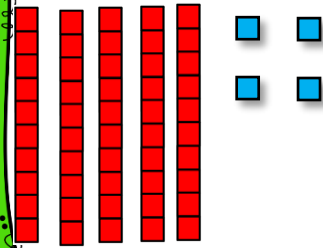


soixante-huit







$$40 + 10$$



quarante et un




$$12 - 2$$

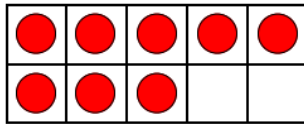






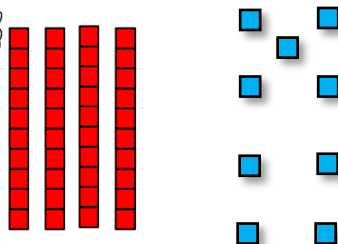

$$30 - 10$$





quatre-vingt-douze



$$80 + 4$$



$$8 + 8$$

 48	 13
 26	 7
 3	 100
 72	 47
 126	 34
 68	 10
 50	 54
 41	 10
 12	 107
 20	 92
 8	 84
 49	 16



Prénom :

Ecris le nombre représenté dans la case qui correspond.

1	2	3	4
5	6	7	8
9	10	11	12
13	14	15	16
17	18	19	20
21	22	23	24